Reading Time on Analog Clocks (E)

Name: _____ Date: _____

Read each time and write it in the space under the clock.

1. 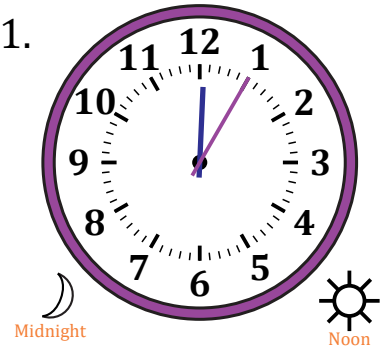

_____

2. 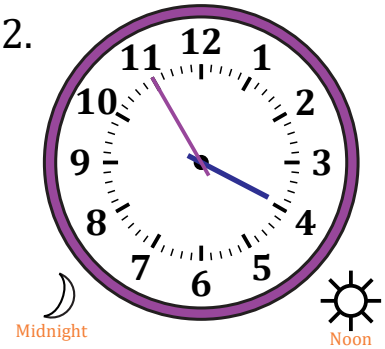

_____

3. 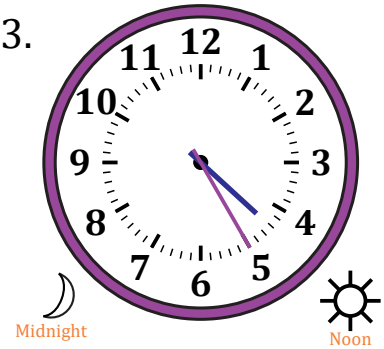

_____

4. 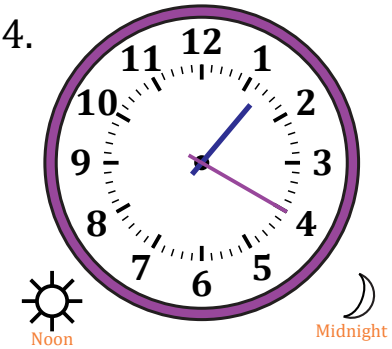

_____

5. 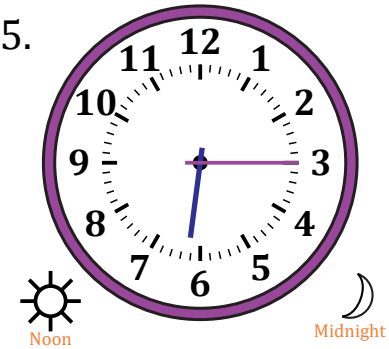

_____

6. 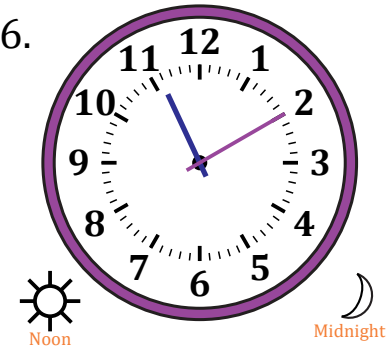

_____

7. 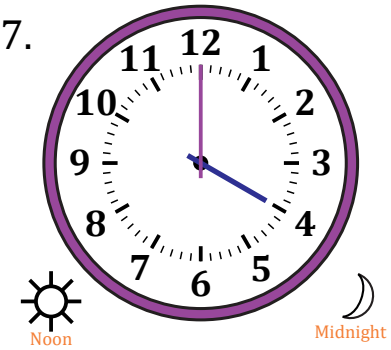

_____

8. 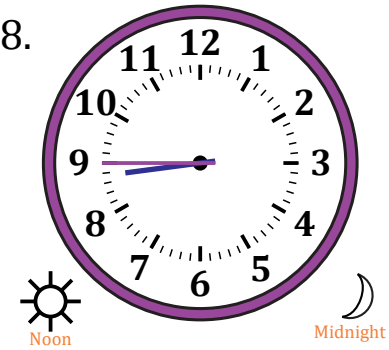

_____

9. 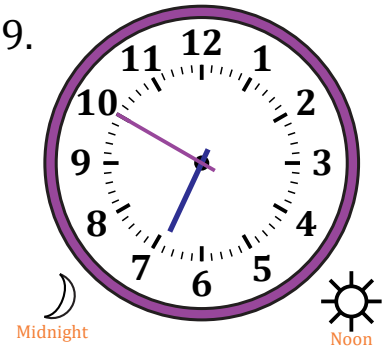

_____

10. 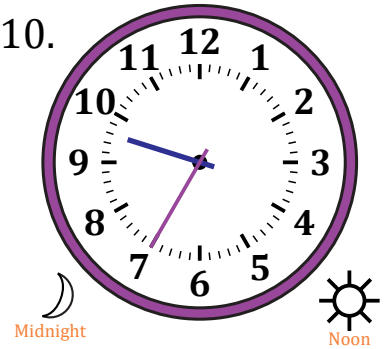

_____

11. 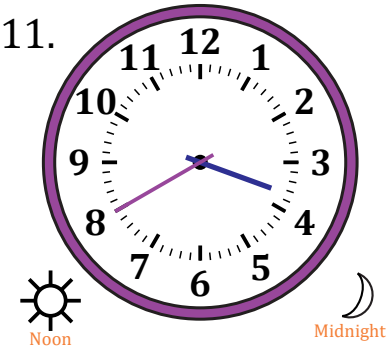

_____

12. 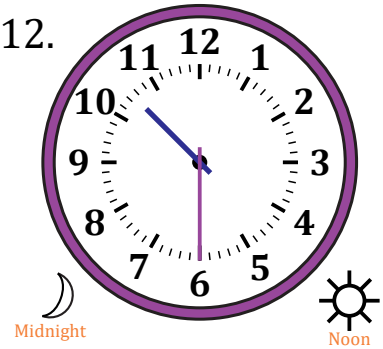

_____

Reading Time on Analog Clocks (E) Answers

Name: _____ Date: _____

Read each time and write it in the space under the clock.

1. 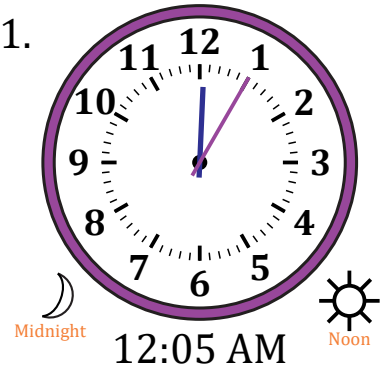

12:05 AM

2. 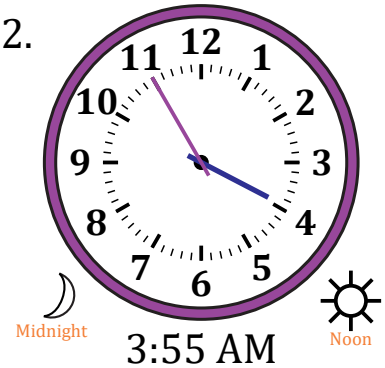

3:55 AM

3. 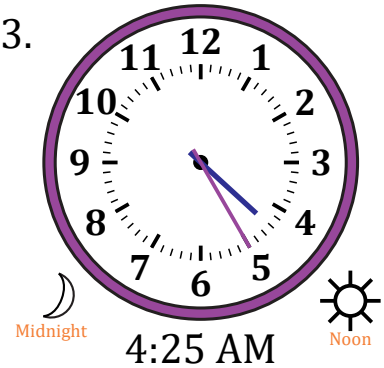

4:25 AM

4. 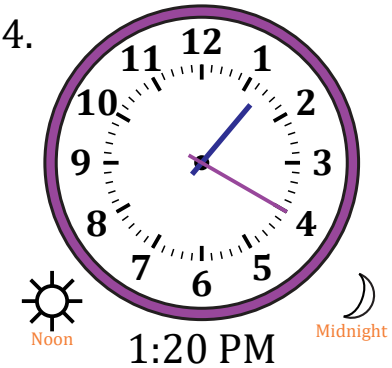

1:20 PM

5. 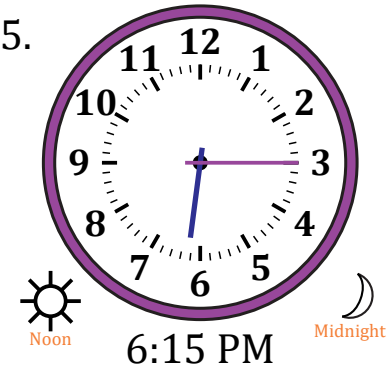

6:15 PM

6. 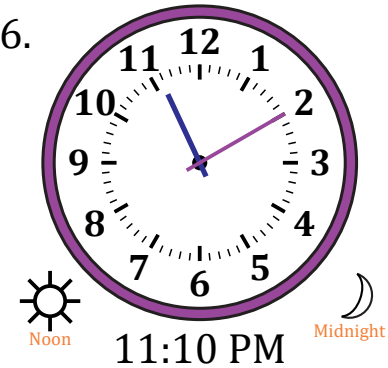

11:10 PM

7. 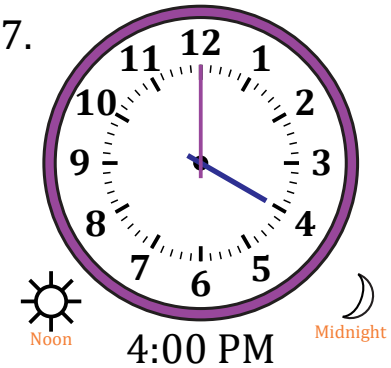

4:00 PM

8. 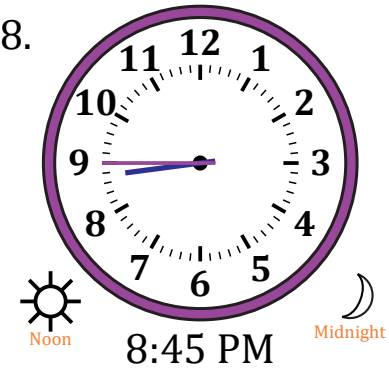

8:45 PM

9. 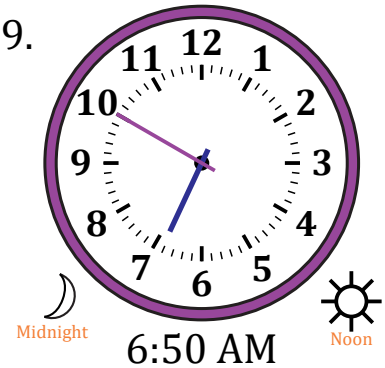

6:50 AM

10. 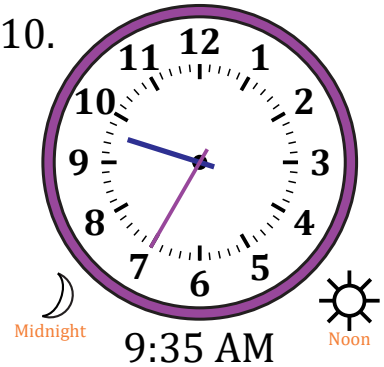

9:35 AM

11. 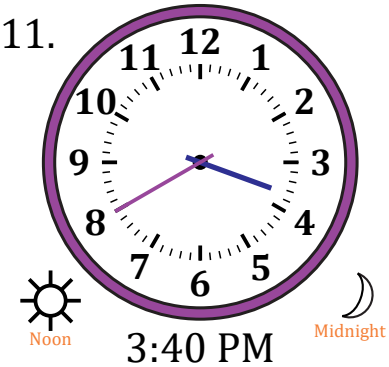

3:40 PM

12. 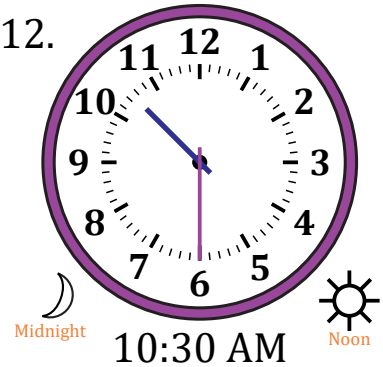

10:30 AM