# Reading Time on Analog Clocks (F)

Name: _____ Date: _____

Read each time and write it in the space under the clock.

1.
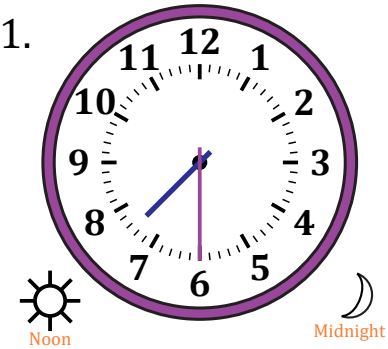

_____

2.
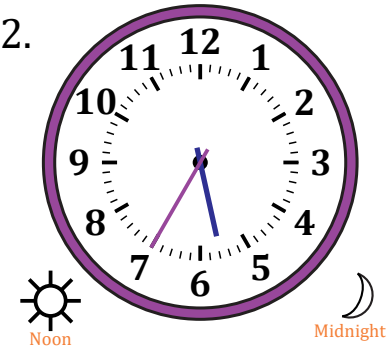

_____

3.
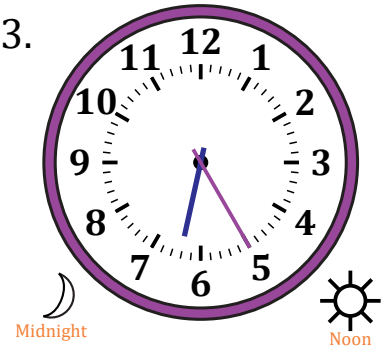

_____

4.
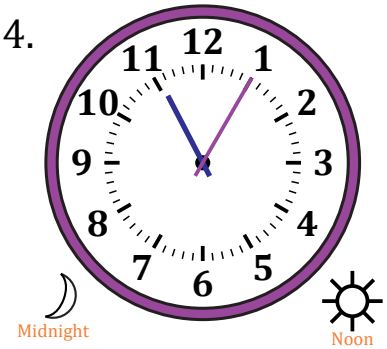

_____

5.
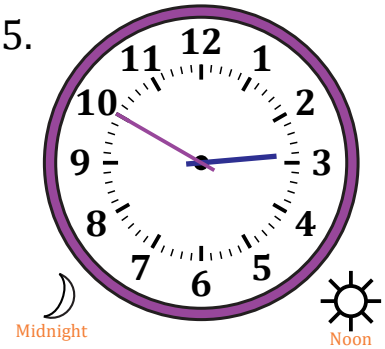

_____

6.
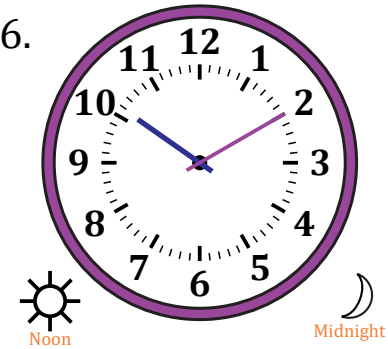

_____

7.
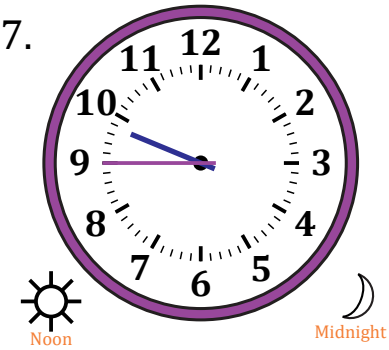

_____

8.
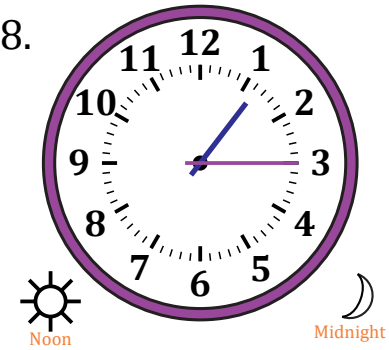

_____

9.
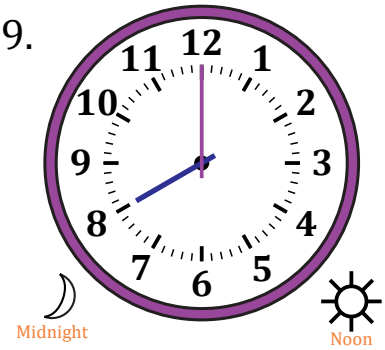

_____

10.
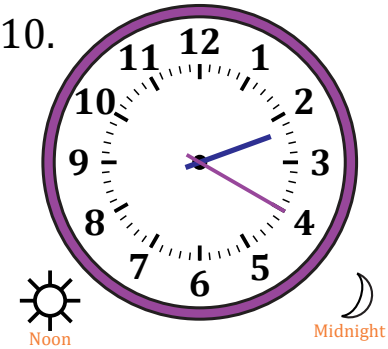

_____

11.
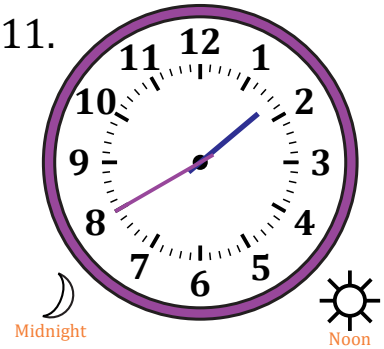

_____

12.
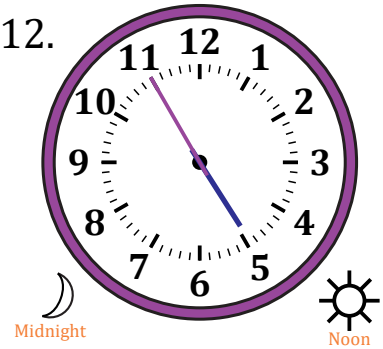

_____

# Reading Time on Analog Clocks (F) Answers

Name: _____ Date: _____

Read each time and write it in the space under the clock.

1. 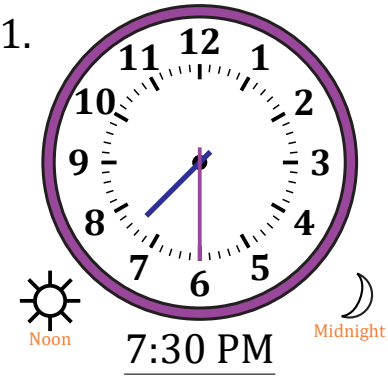

7:30 PM

2. 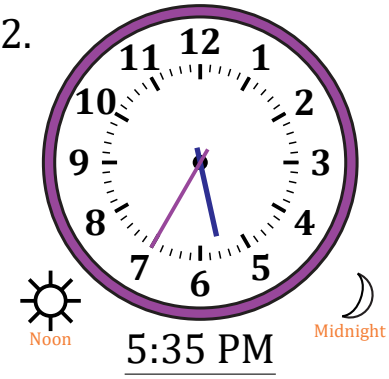

5:35 PM

3. 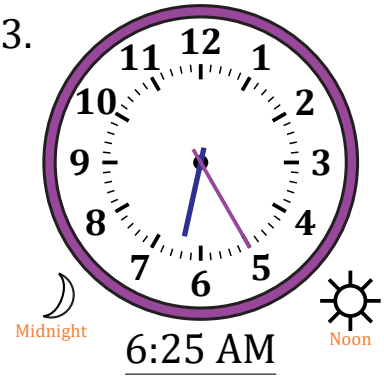

6:25 AM

4. 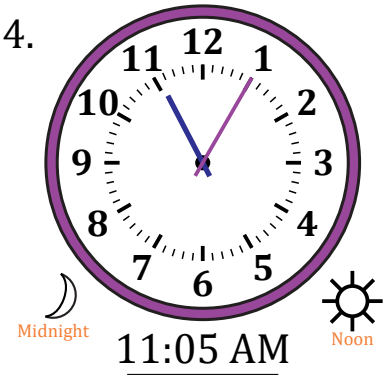

11:05 AM

5. 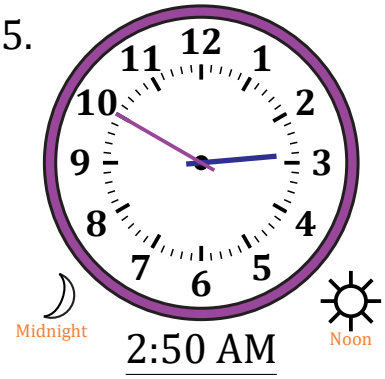

2:50 AM

6. 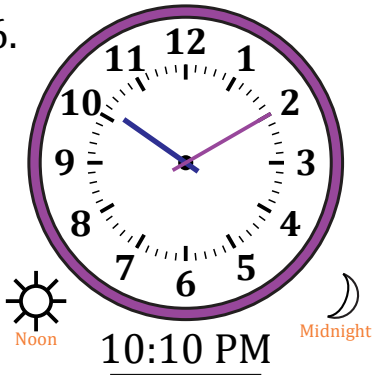

10:10 PM

7. 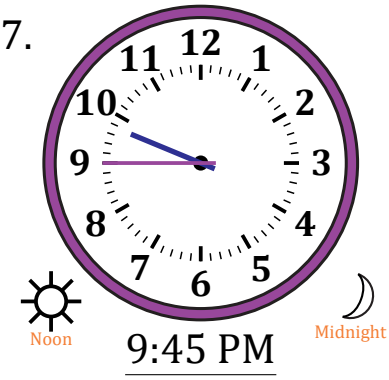

9:45 PM

8. 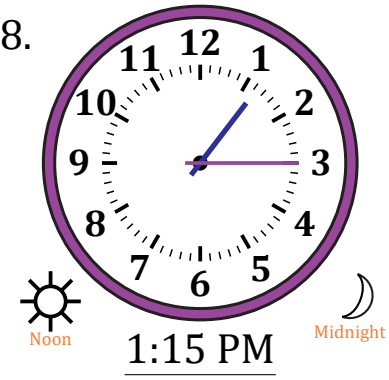

1:15 PM

9. 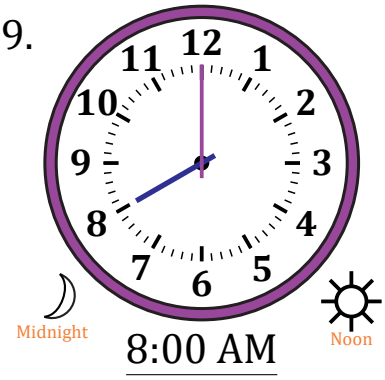

8:00 AM

10. 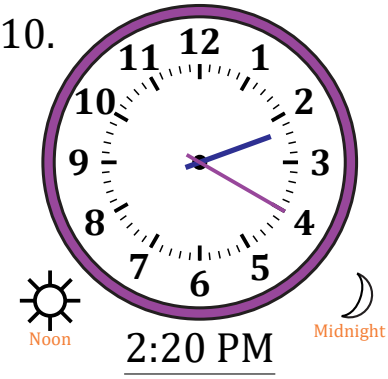

2:20 PM

11. 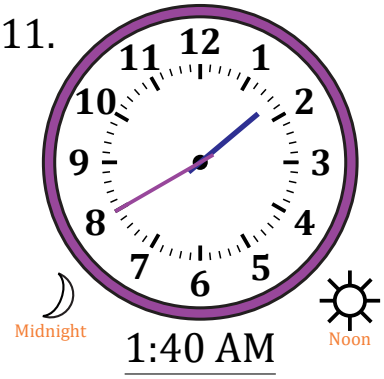

1:40 AM

12. 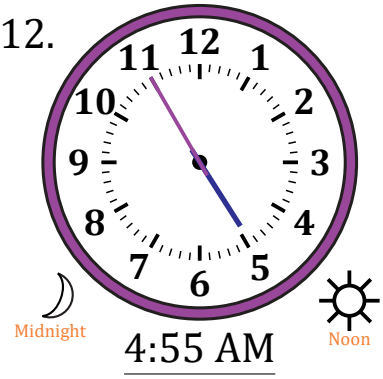

4:55 AM