Reading Time on Analog Clocks (G)

Name: _____ Date: _____

Read each time and write it in the space under the clock.

1.
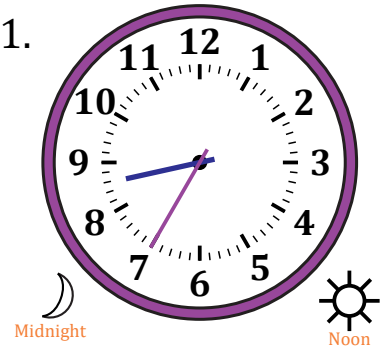

_____

2.
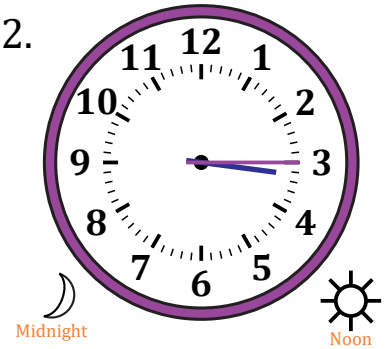

_____

3.
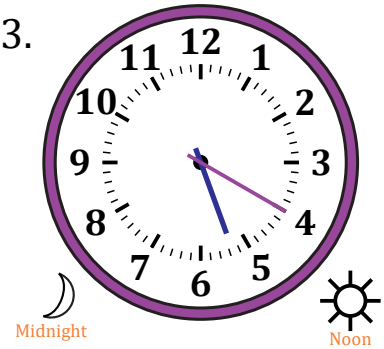

_____

4.
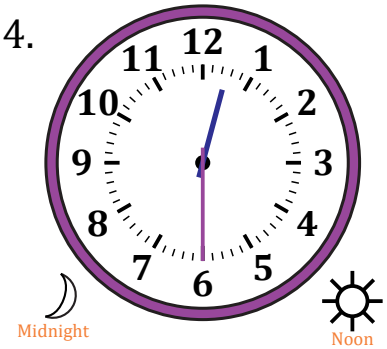

_____

5.
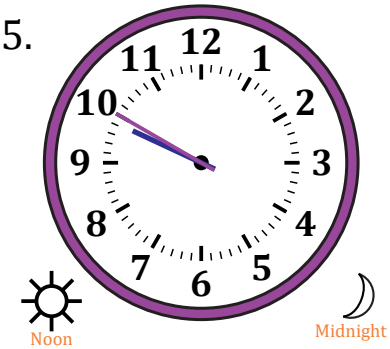

_____

6.
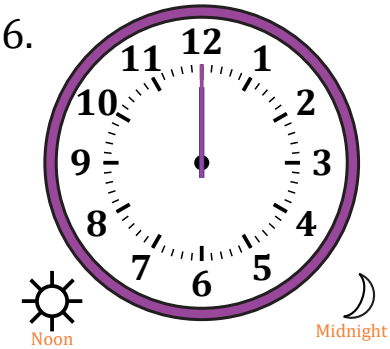

_____

7.
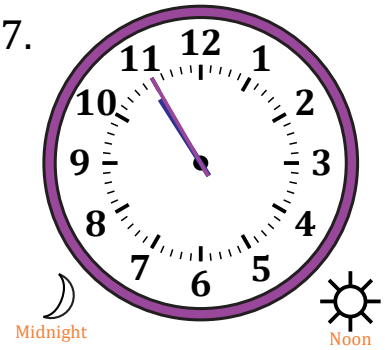

_____

8.
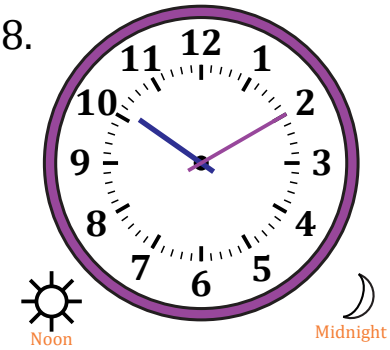

_____

9.
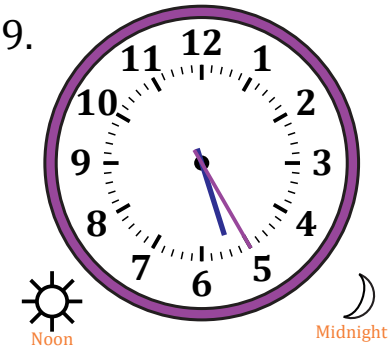

_____

10.
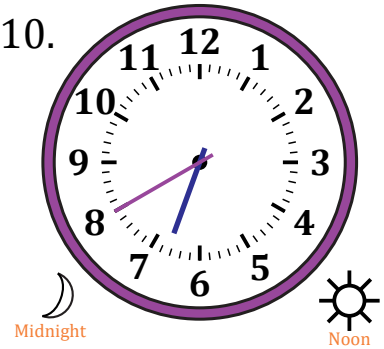

_____

11.
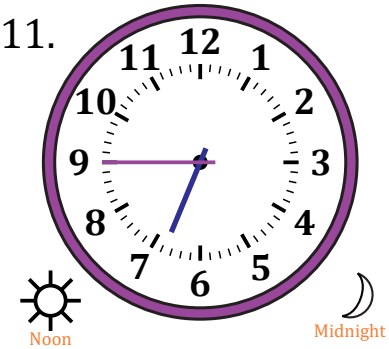

_____

12.
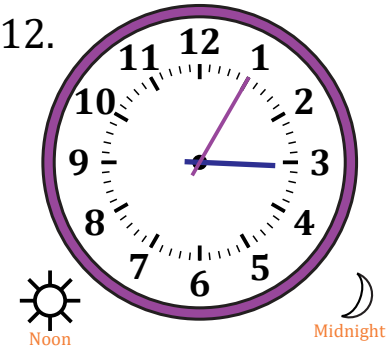

_____

Reading Time on Analog Clocks (G) Answers

Name: _____ Date: _____

Read each time and write it in the space under the clock.

1. 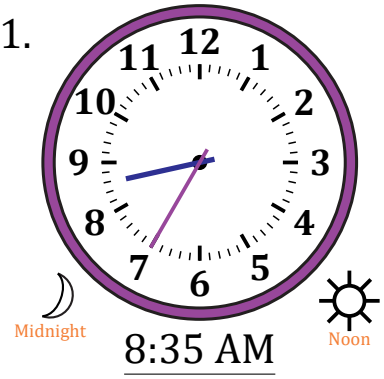

8:35 AM

2. 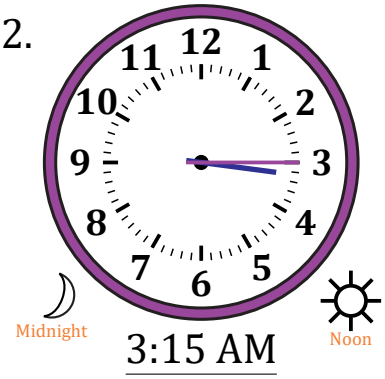

3:15 AM

3. 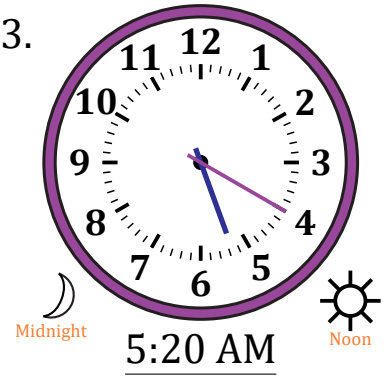

5:20 AM

4. 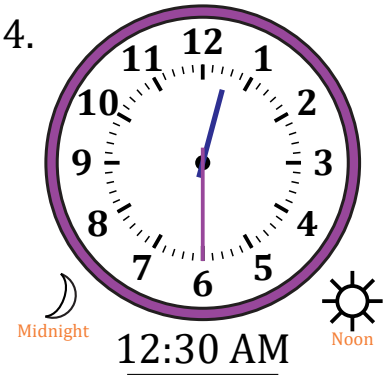

12:30 AM

5. 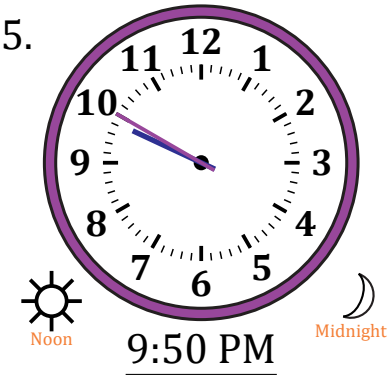

9:50 PM

6. 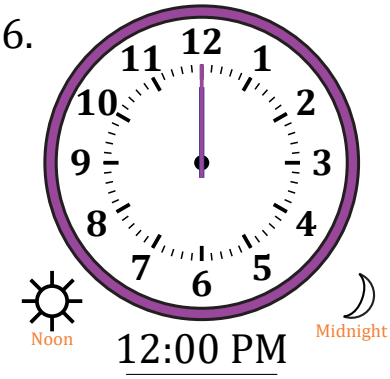

12:00 PM

7. 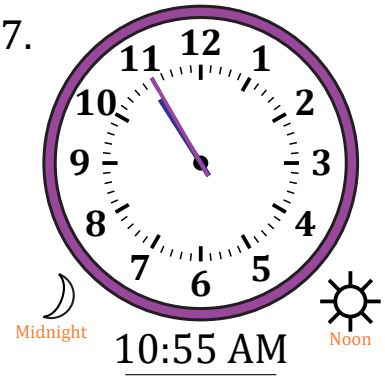

10:55 AM

8. 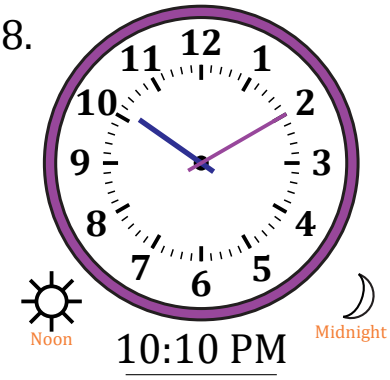

10:10 PM

9. 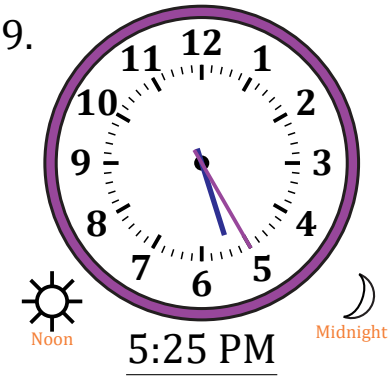

5:25 PM

10. 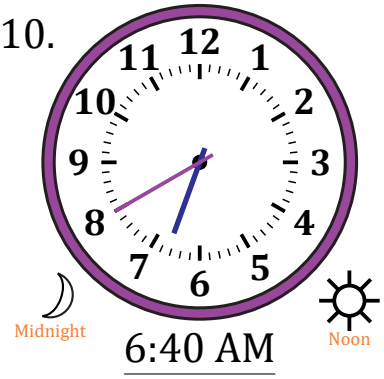

6:40 AM

11. 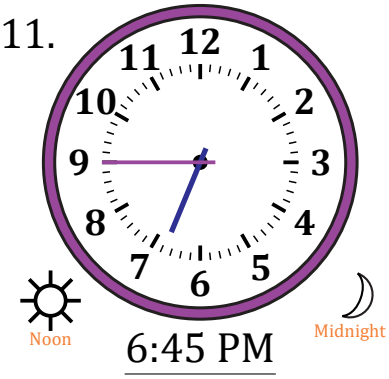

6:45 PM

12. 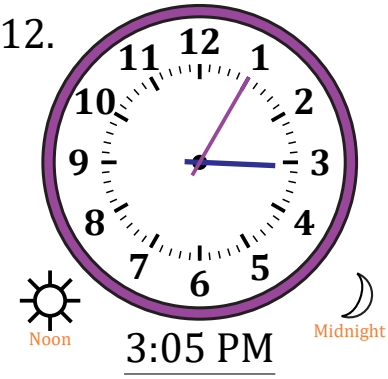

3:05 PM