Reading Time on Analog Clocks (J)

Name: _____ Date: _____

Read each time and write it in the space under the clock.

1.
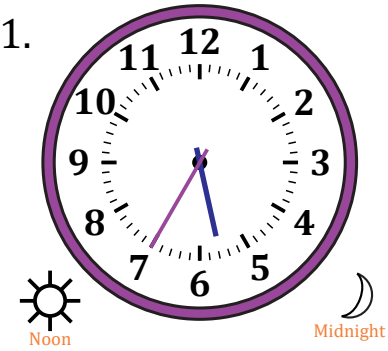

_____

2.
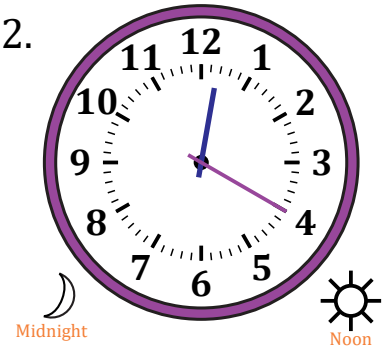

_____

3.
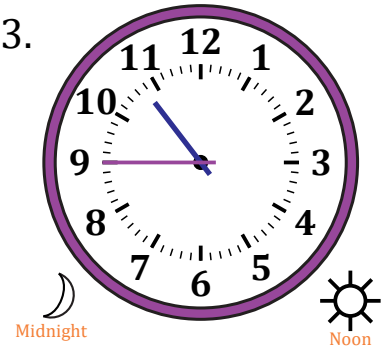

_____

4.
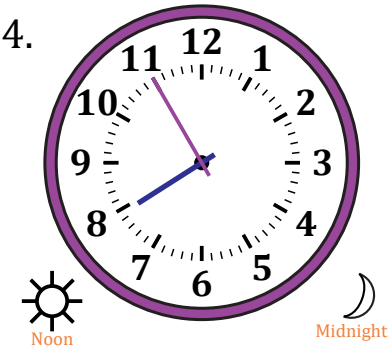

_____

5.
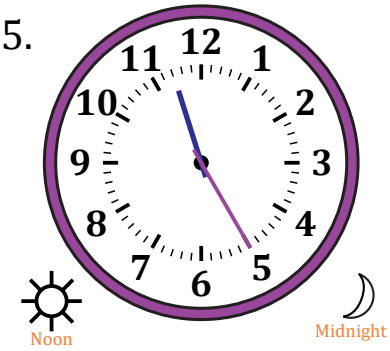

_____

6.
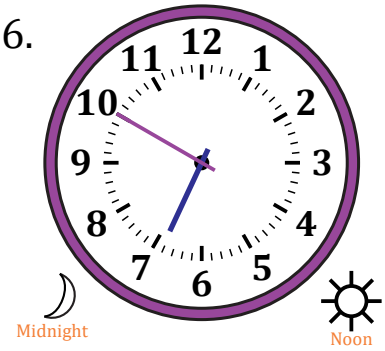

_____

7.
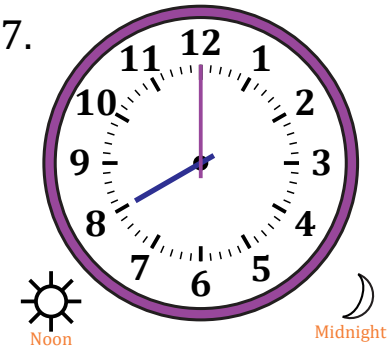

_____

8.
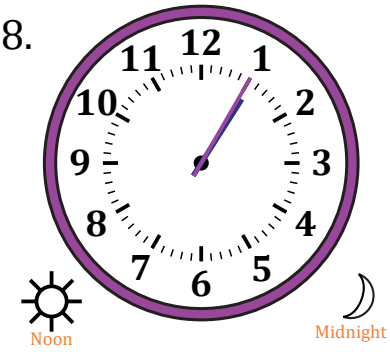

_____

9.
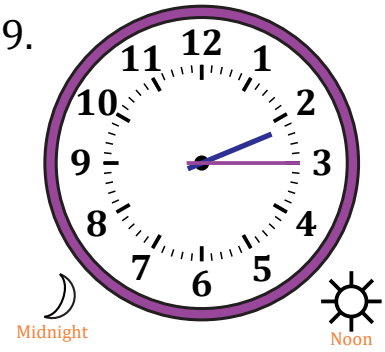

_____

10.
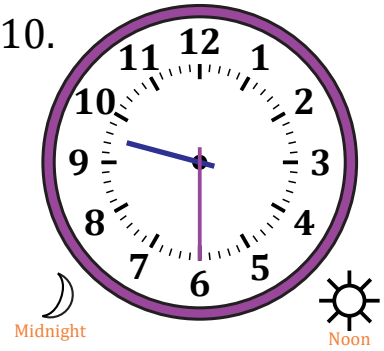

_____

11.
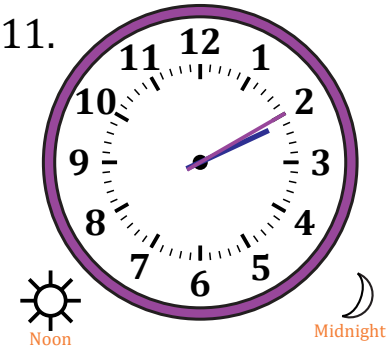

_____

12.
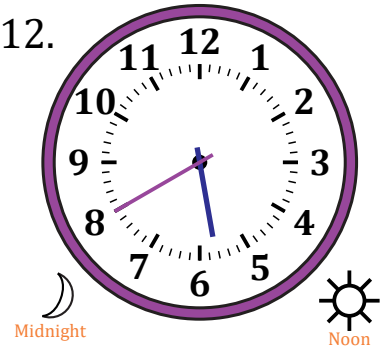

_____

Reading Time on Analog Clocks (J) Answers

Name: _____ Date: _____

Read each time and write it in the space under the clock.

1. 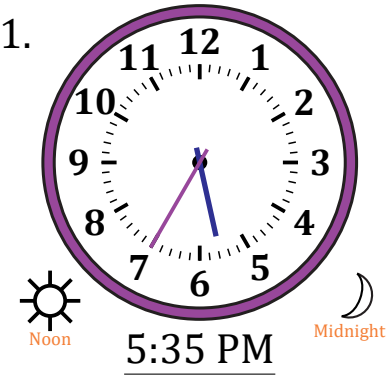

5:35 PM

2. 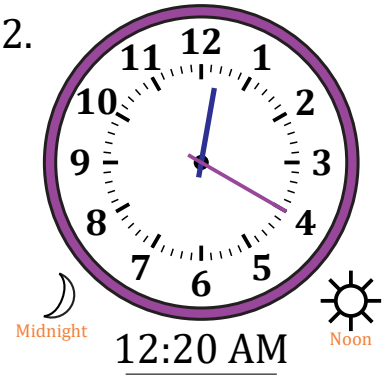

12:20 AM

3. 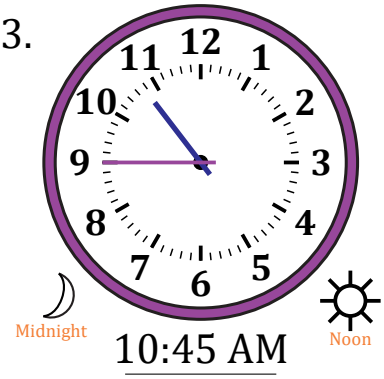

10:45 AM

4. 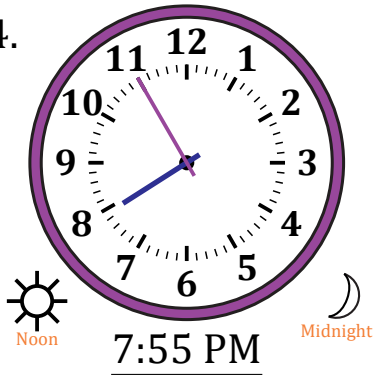

7:55 PM

5. 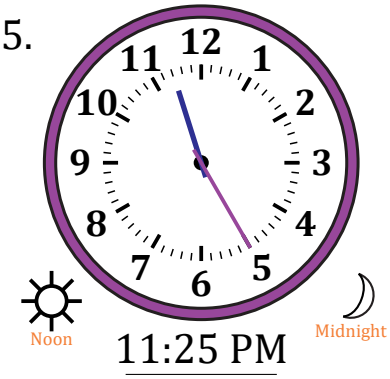

11:25 PM

6. 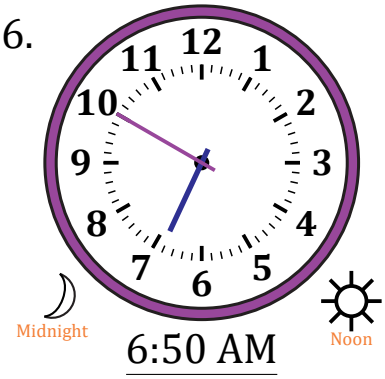

6:50 AM

7. 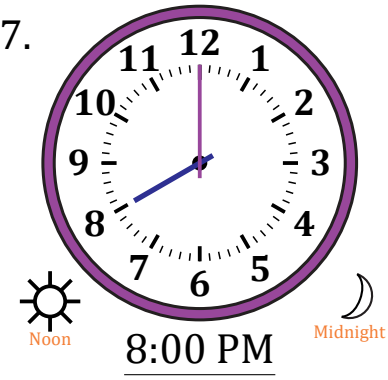

8:00 PM

8. 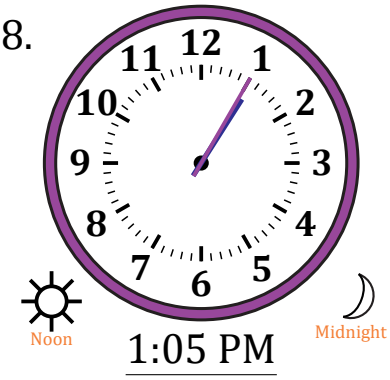

1:05 PM

9. 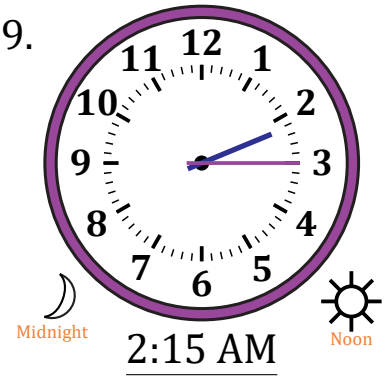

2:15 AM

10. 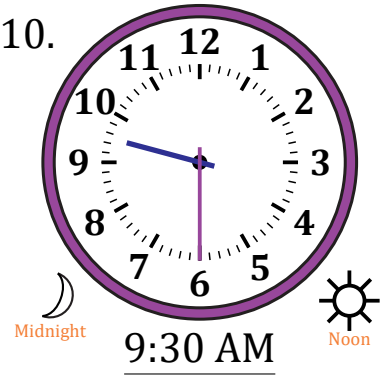

9:30 AM

11. 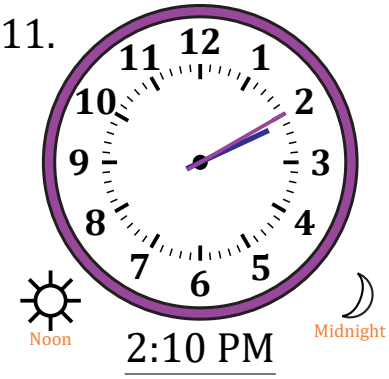

2:10 PM

12. 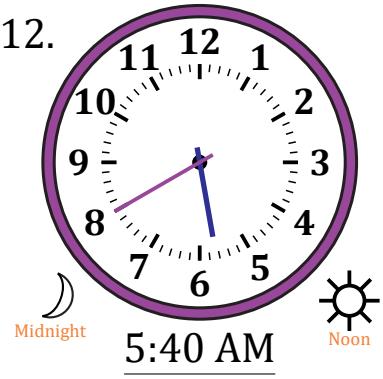

5:40 AM