Reading Time on Analog Clocks (A)

Name: _____ Date: _____

Read each time and write it in the space under the clock.

1.
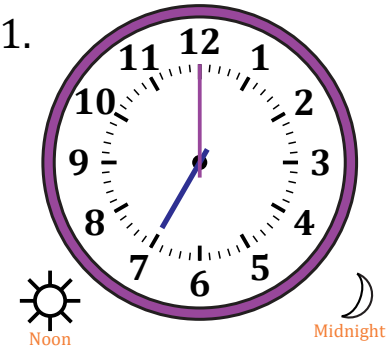

_____

2.
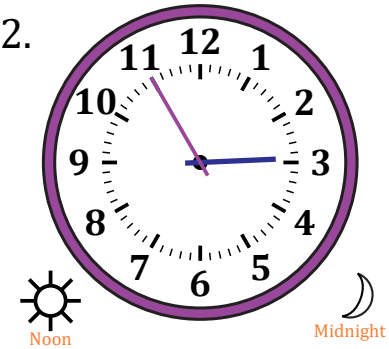

_____

3.
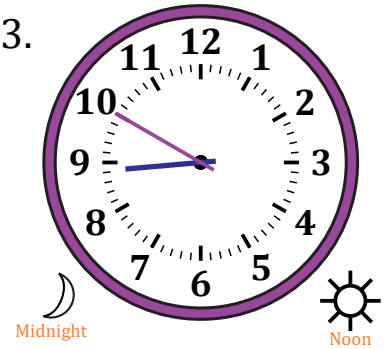

_____

4.
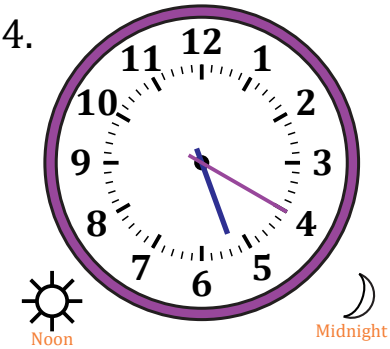

_____

5.
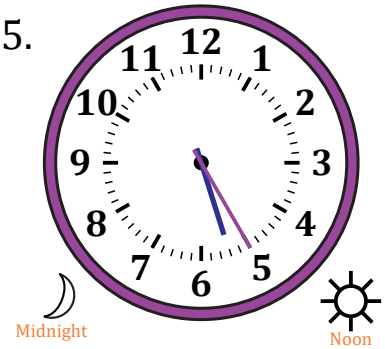

_____

6.
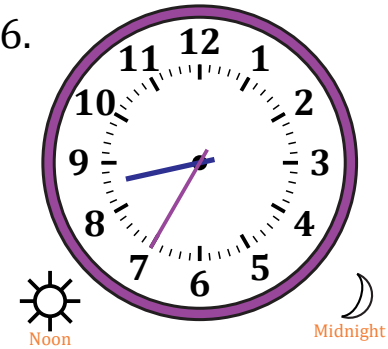

_____

7.
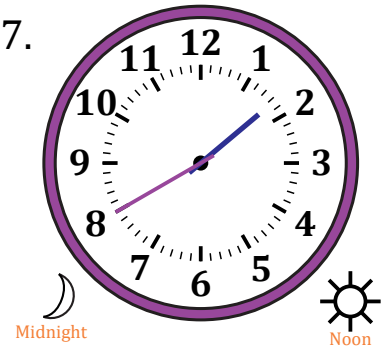

_____

8.
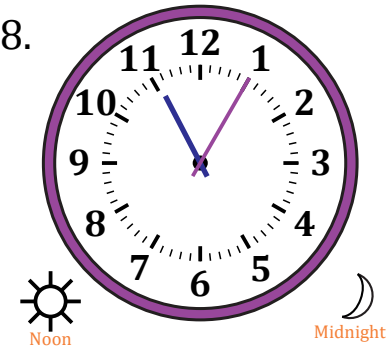

_____

9.
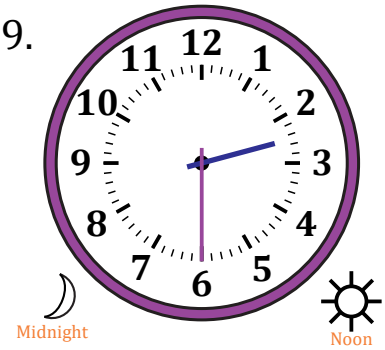

_____

10.
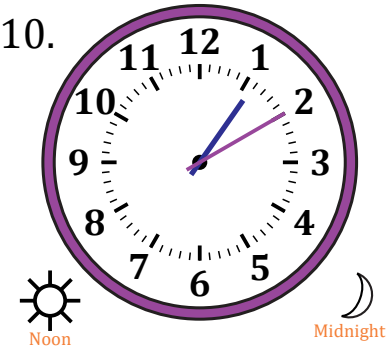

_____

11.
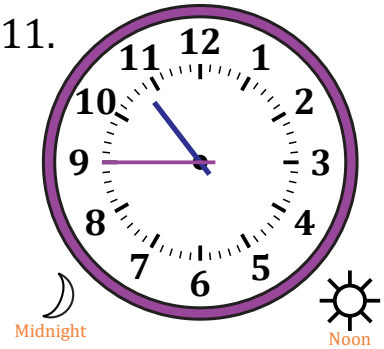

_____

12.
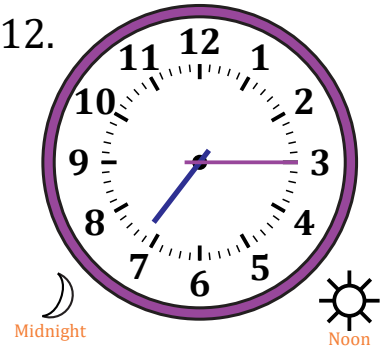

_____

Reading Time on Analog Clocks (A) Answers

Name: _____ Date: _____

Read each time and write it in the space under the clock.

1. 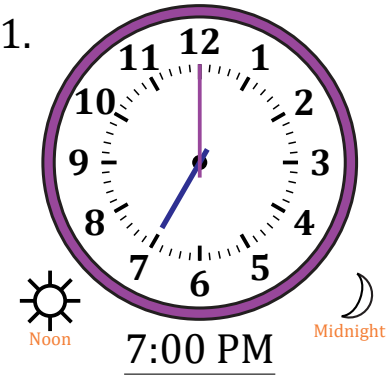

7:00 PM

2. 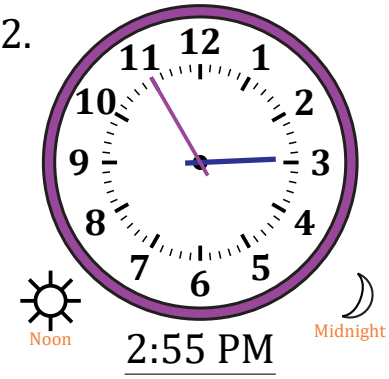

2:55 PM

3. 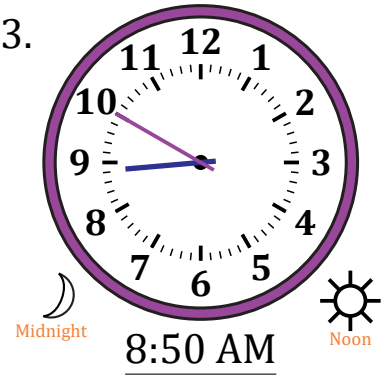

8:50 AM

4. 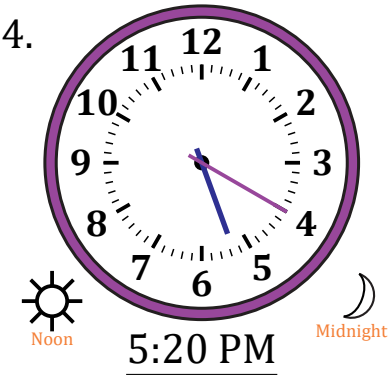

5:20 PM

5. 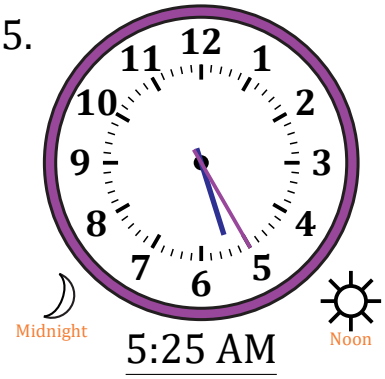

5:25 AM

6. 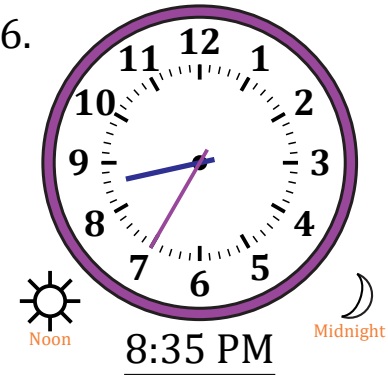

8:35 PM

7. 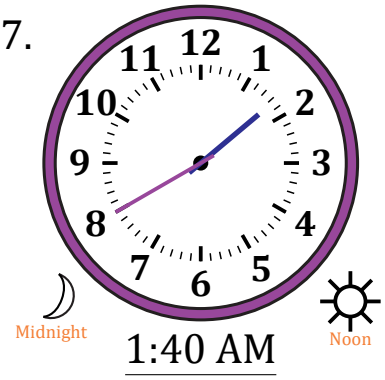

1:40 AM

8. 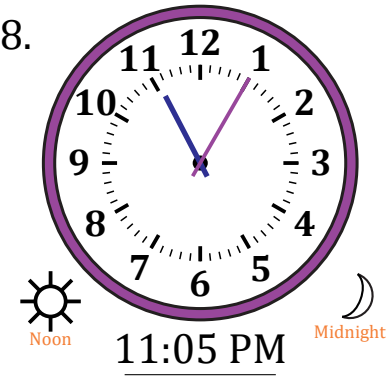

11:05 PM

9. 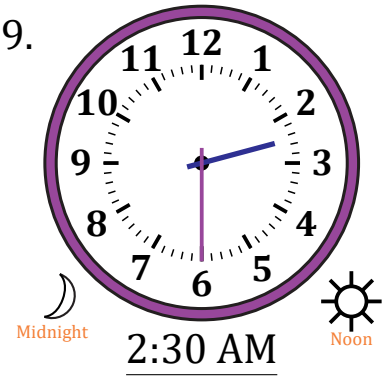

2:30 AM

10. 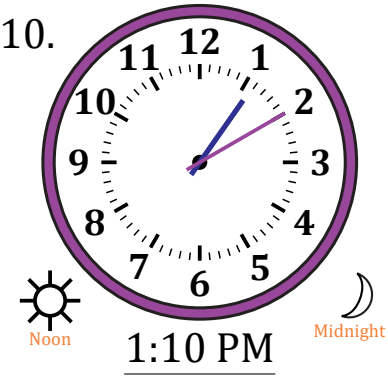

1:10 PM

11. 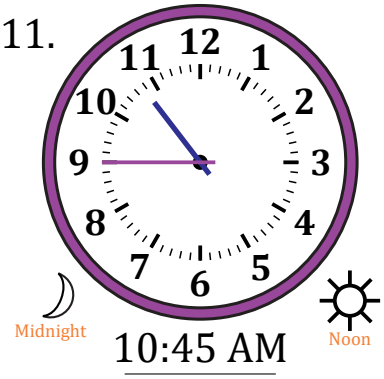

10:45 AM

12. 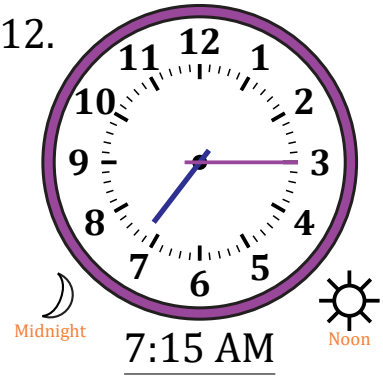

7:15 AM

Reading Time on Analog Clocks (B)

Name: _____ Date: _____

Read each time and write it in the space under the clock.

1.
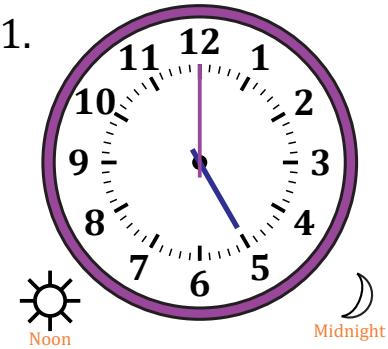

_____

2.
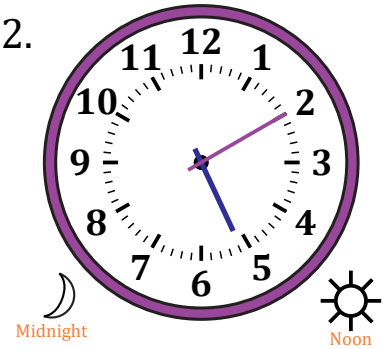

_____

3.
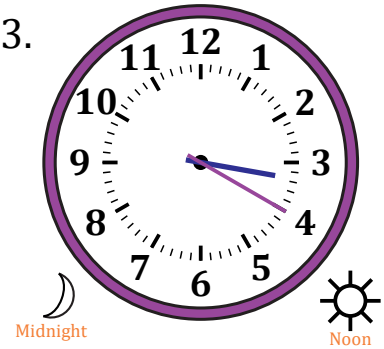

_____

4.
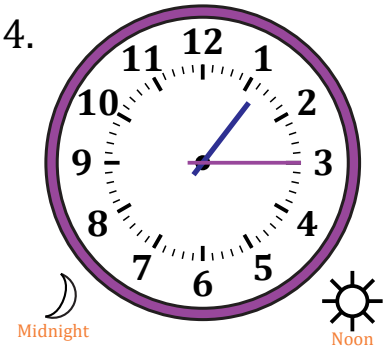

_____

5.
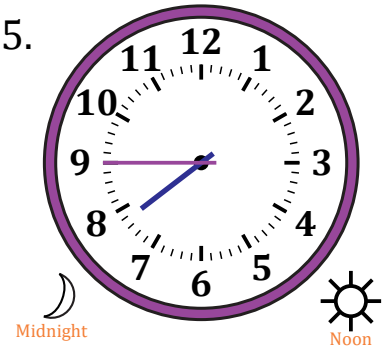

_____

6.
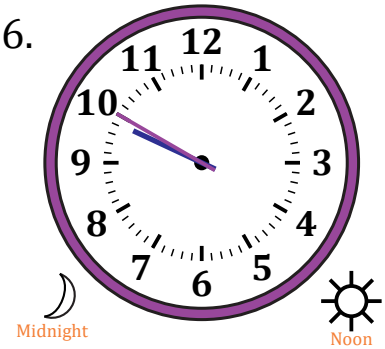

_____

7.
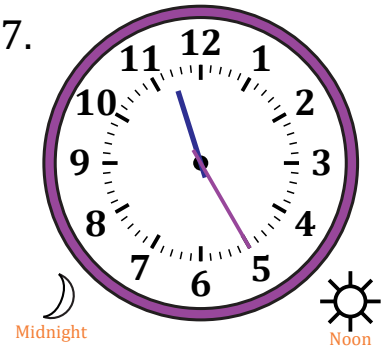

_____

8.
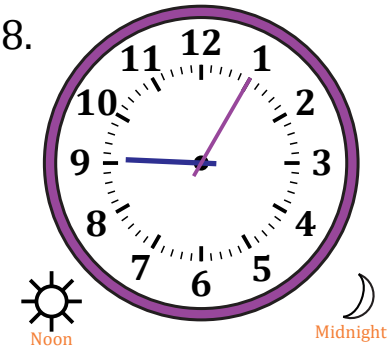

_____

9.
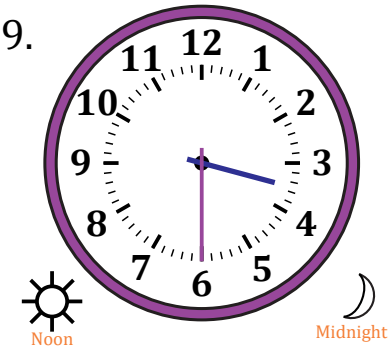

_____

10.
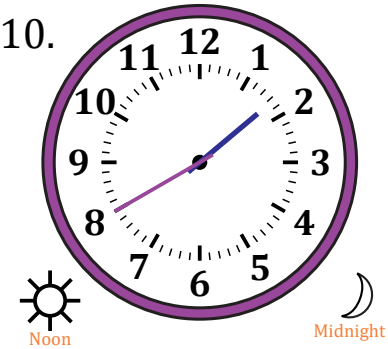

_____

11.
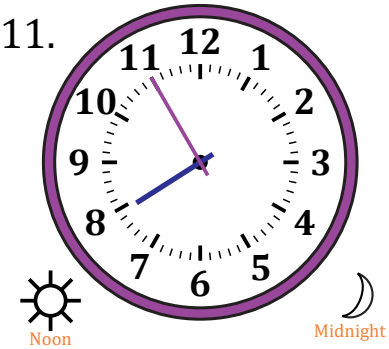

_____

12.
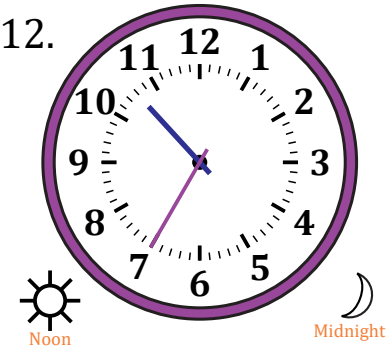

_____

Reading Time on Analog Clocks (B) Answers

Name: _____ Date: _____

Read each time and write it in the space under the clock.

1. 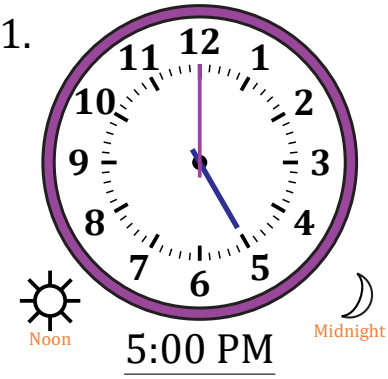

5:00 PM

2. 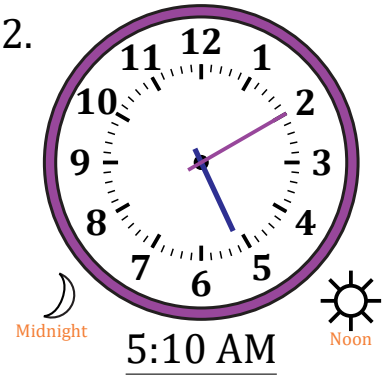

5:10 AM

3. 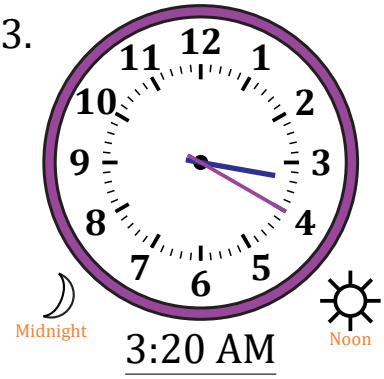

3:20 AM

4. 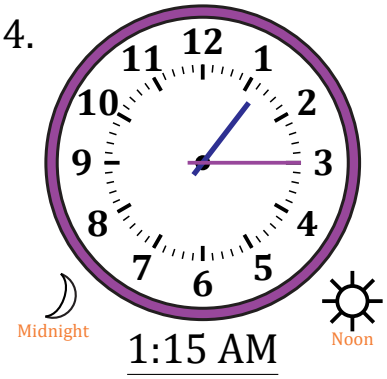

1:15 AM

5. 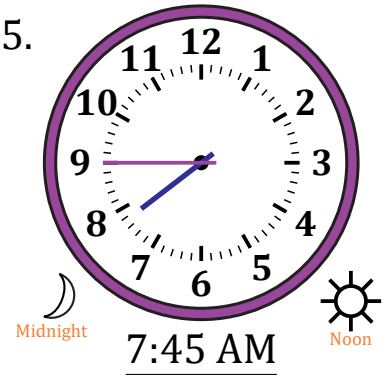

7:45 AM

6. 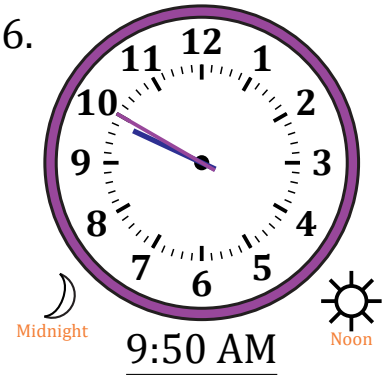

9:50 AM

7. 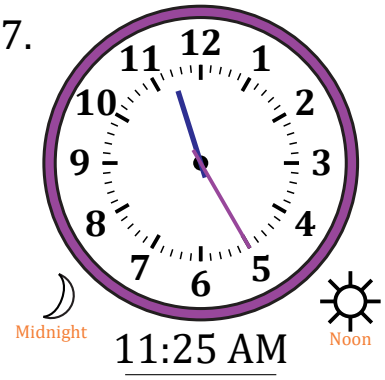

11:25 AM

8. 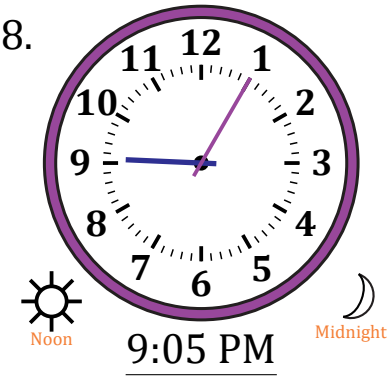

9:05 PM

9. 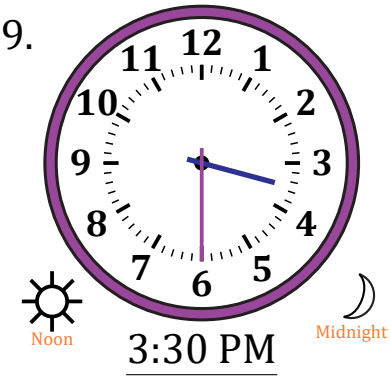

3:30 PM

10. 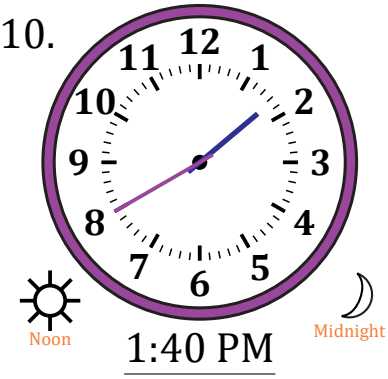

1:40 PM

11. 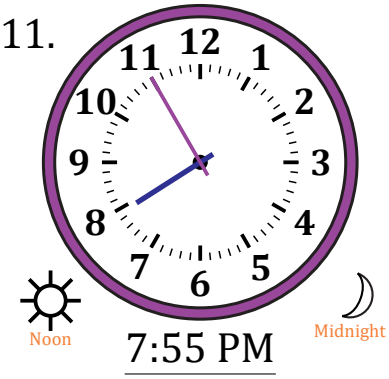

7:55 PM

12. 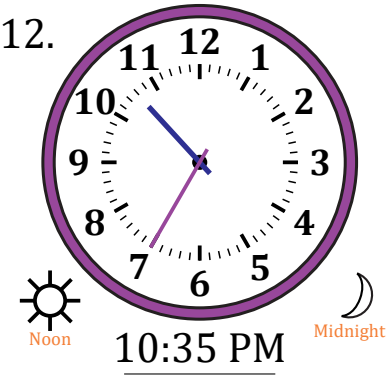

10:35 PM

Reading Time on Analog Clocks (C)

Name: _____ Date: _____

Read each time and write it in the space under the clock.

1. 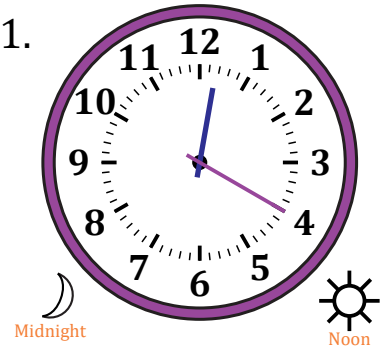

_____

2. 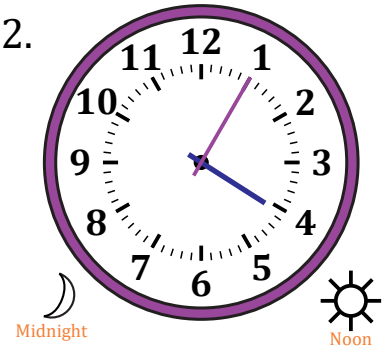

_____

3. 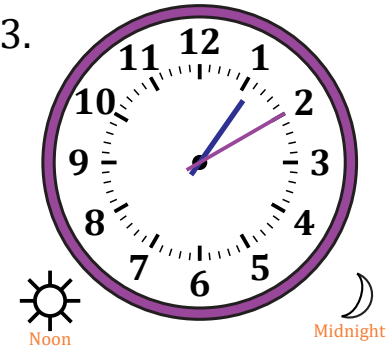

_____

4. 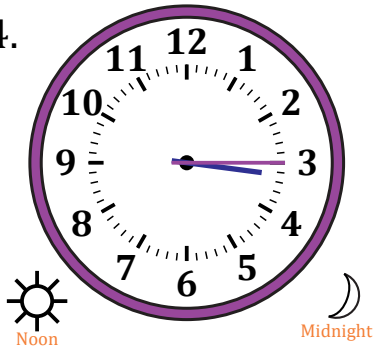

_____

5. 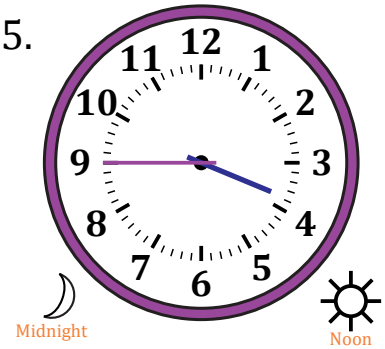

_____

6. 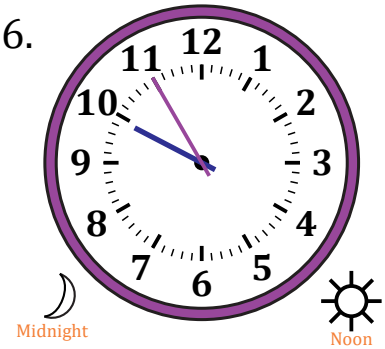

_____

7. 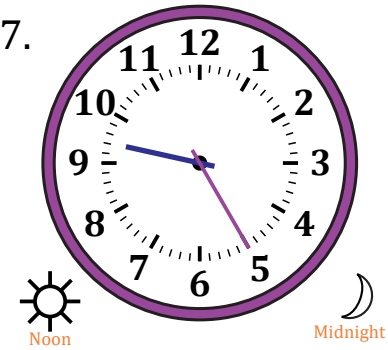

_____

8. 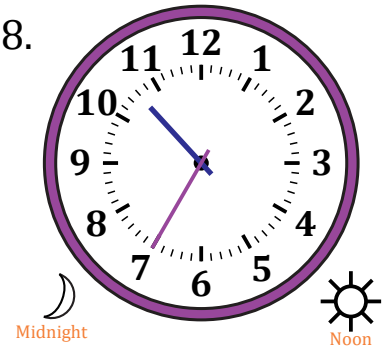

_____

9. 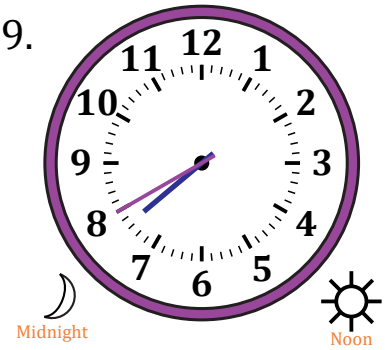

_____

10. 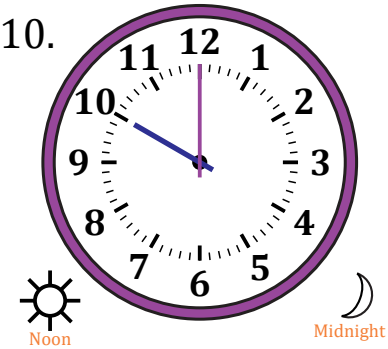

_____

11. 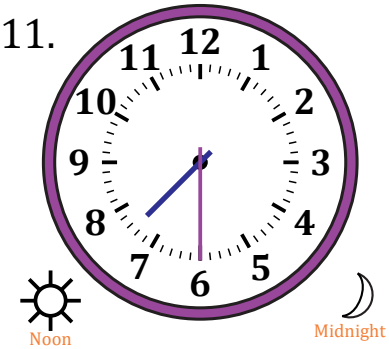

_____

12. 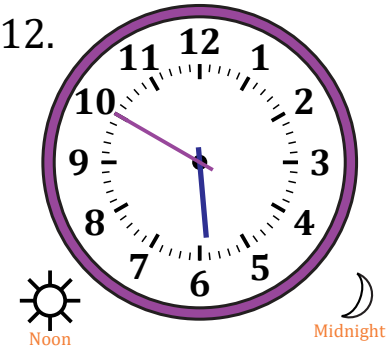

_____

Reading Time on Analog Clocks (C) Answers

Name: _____ Date: _____

Read each time and write it in the space under the clock.

1. 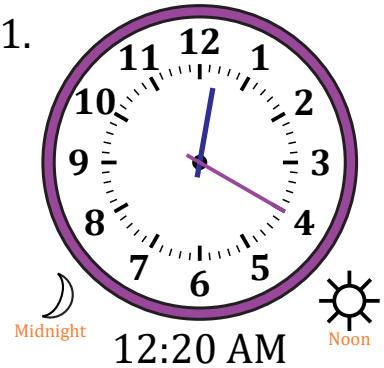

12:20 AM

2. 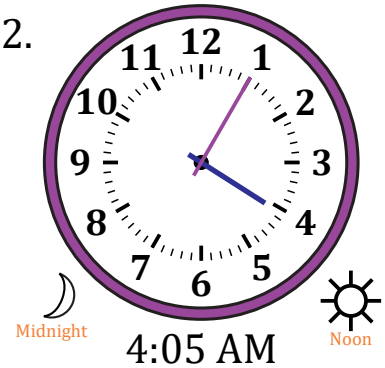

4:05 AM

3. 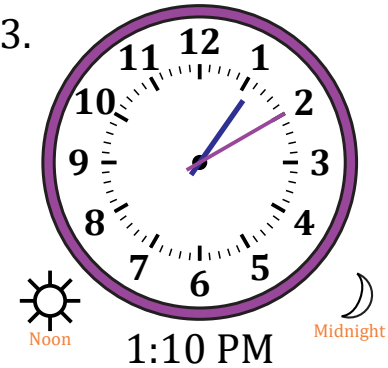

1:10 PM

4. 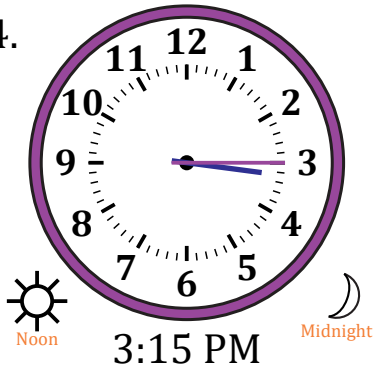

3:15 PM

5. 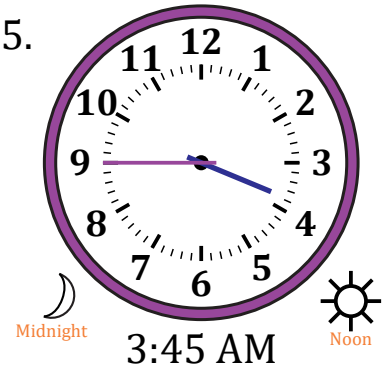

3:45 AM

6. 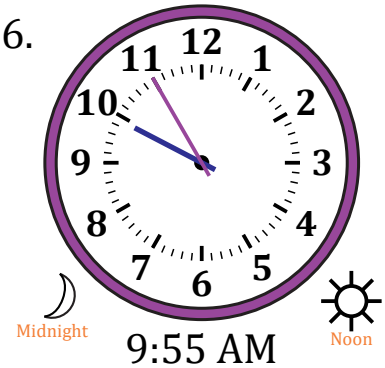

9:55 AM

7. 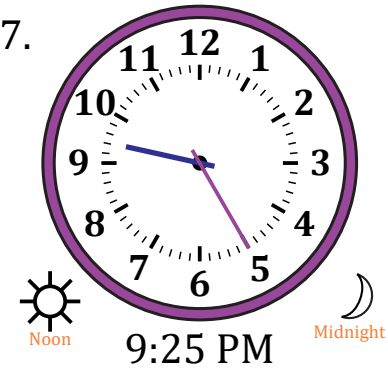

9:25 PM

8. 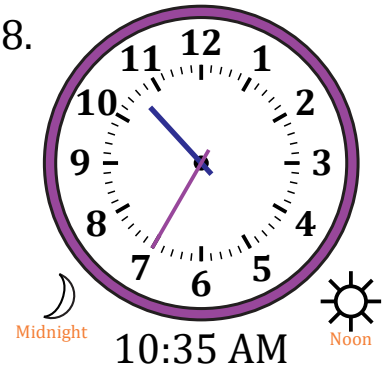

10:35 AM

9. 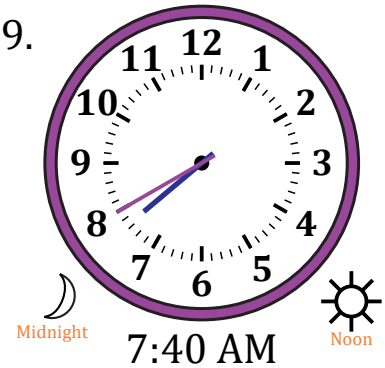

7:40 AM

10. 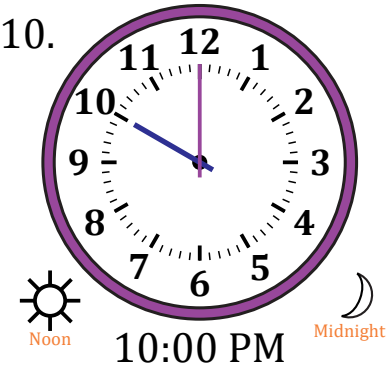

10:00 PM

11. 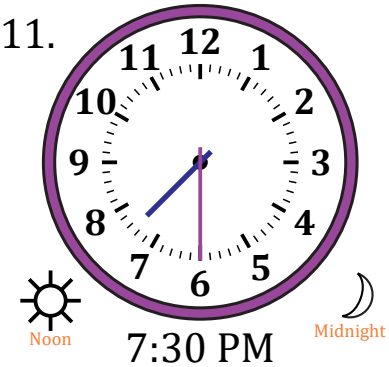

7:30 PM

12. 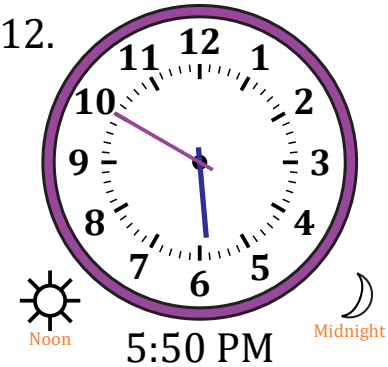

5:50 PM

Reading Time on Analog Clocks (D)

Name: _____ Date: _____

Read each time and write it in the space under the clock.

1. 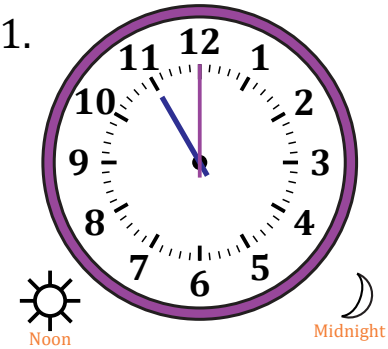

_____

2. 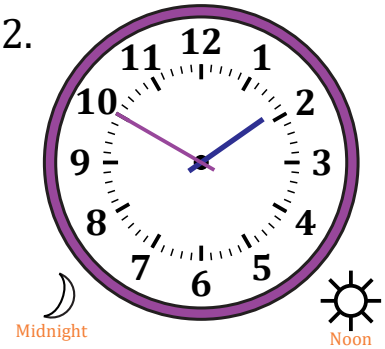

_____

3. 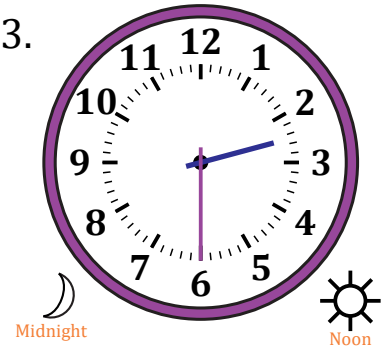

_____

4. 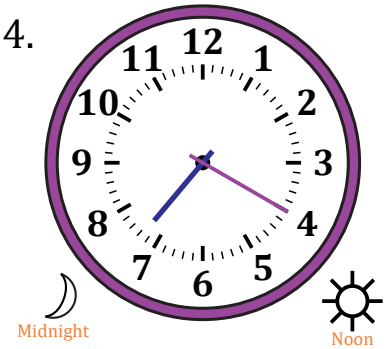

_____

5. 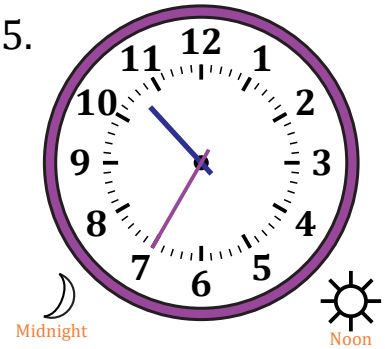

_____

6. 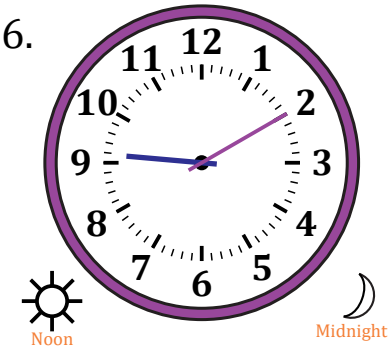

_____

7. 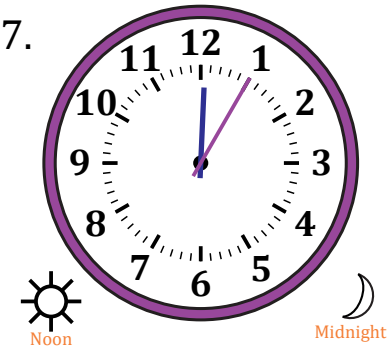

_____

8. 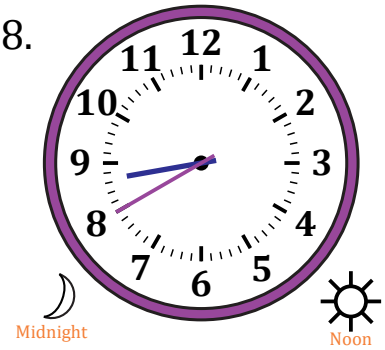

_____

9. 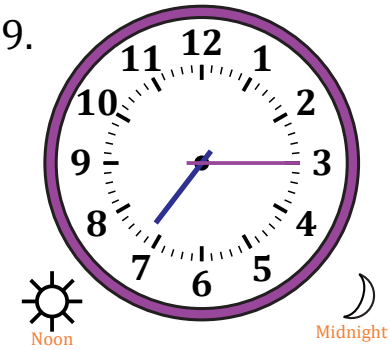

_____

10. 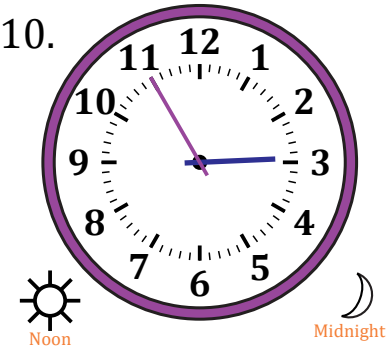

_____

11. 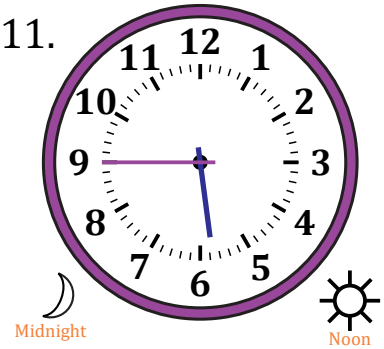

_____

12. 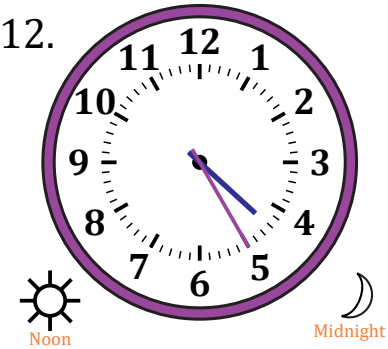

_____

Reading Time on Analog Clocks (D) Answers

Name: _____ Date: _____

Read each time and write it in the space under the clock.

1. 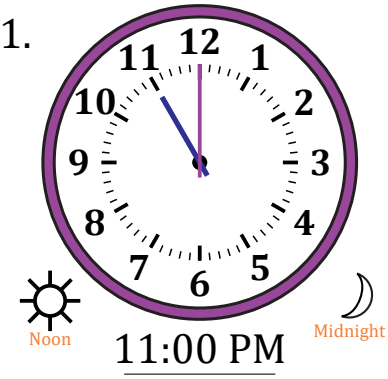

11:00 PM

2. 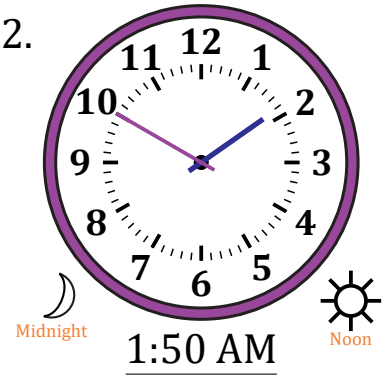

1:50 AM

3. 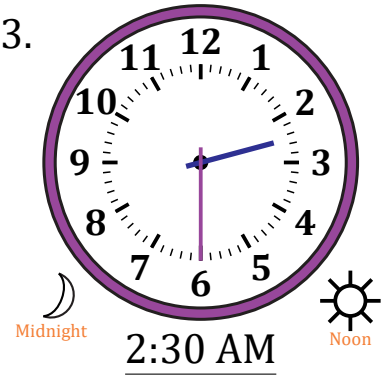

2:30 AM

4. 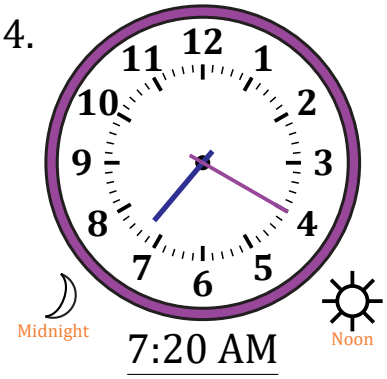

7:20 AM

5. 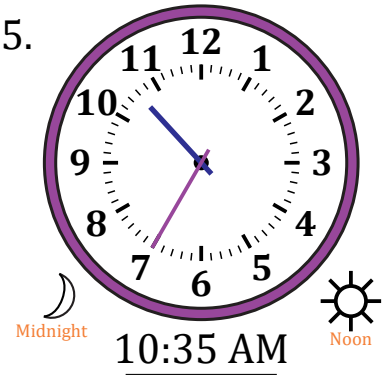

10:35 AM

6. 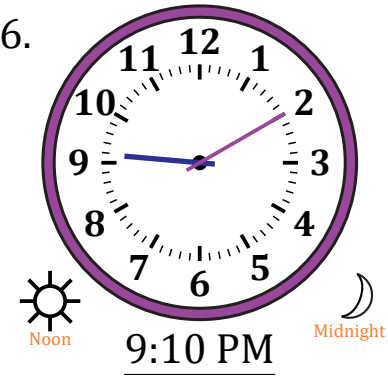

9:10 PM

7. 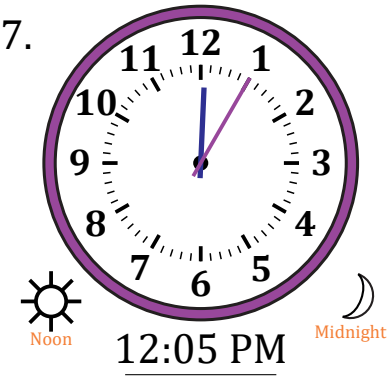

12:05 PM

8. 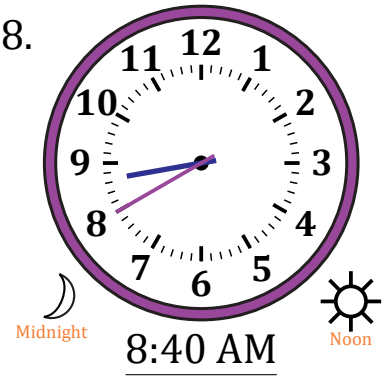

8:40 AM

9. 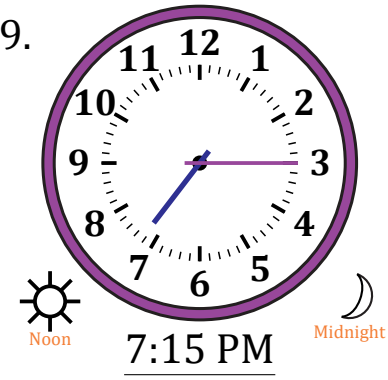

7:15 PM

10. 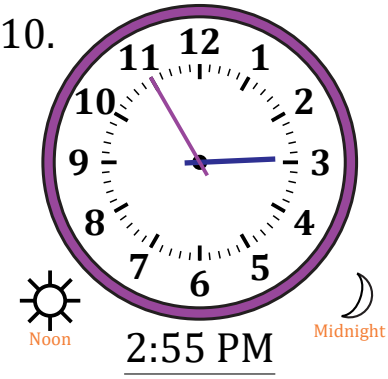

2:55 PM

11. 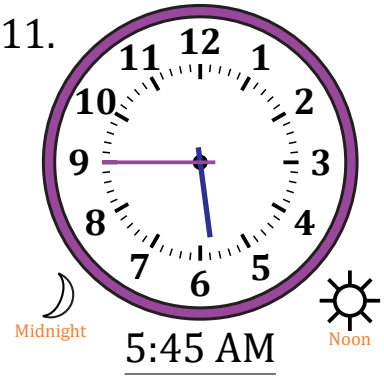

5:45 AM

12. 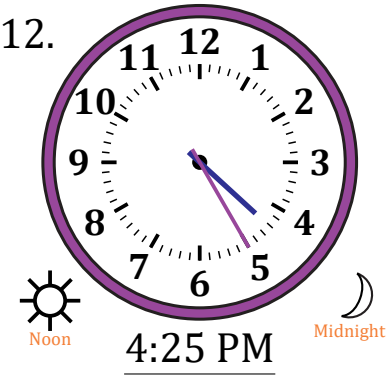

4:25 PM

Reading Time on Analog Clocks (E)

Name: _____ Date: _____

Read each time and write it in the space under the clock.

1. 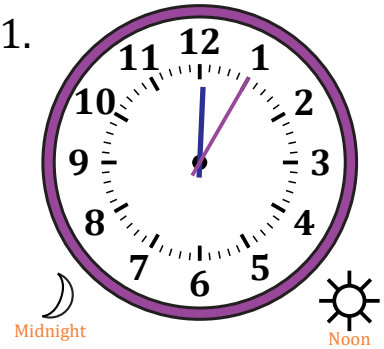

_____

2. 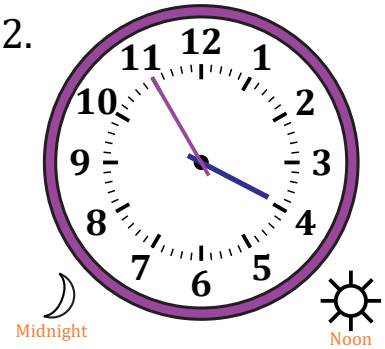

_____

3. 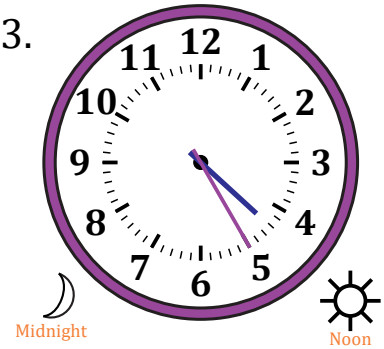

_____

4. 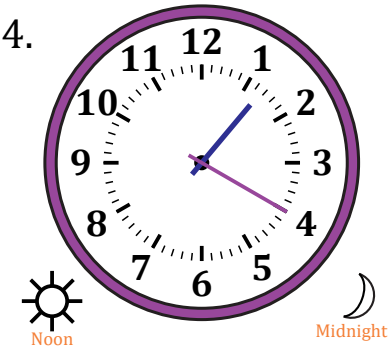

_____

5. 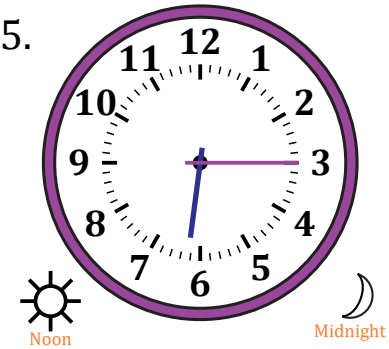

_____

6. 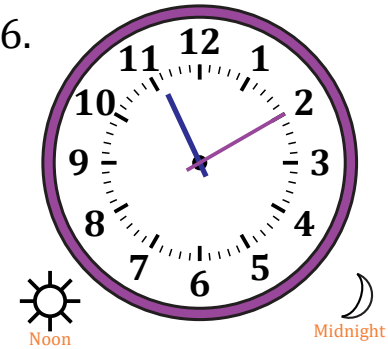

_____

7. 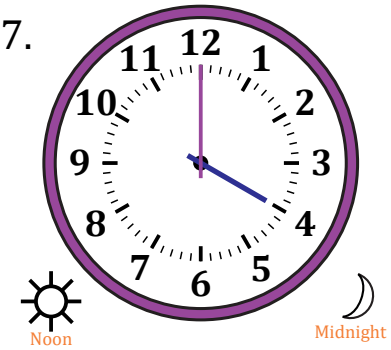

_____

8. 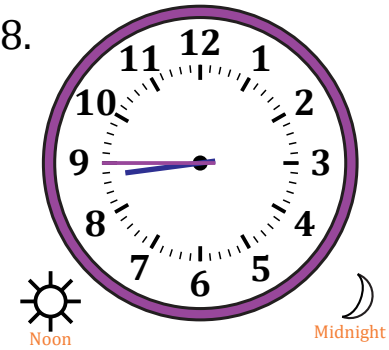

_____

9. 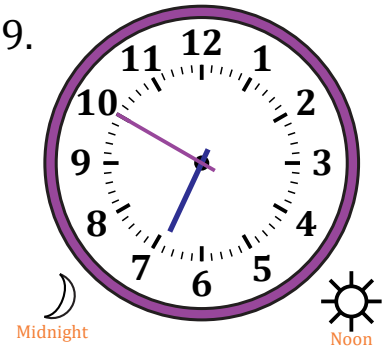

_____

10. 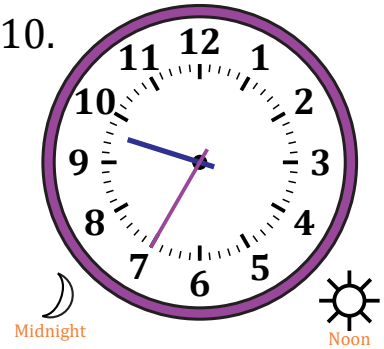

_____

11. 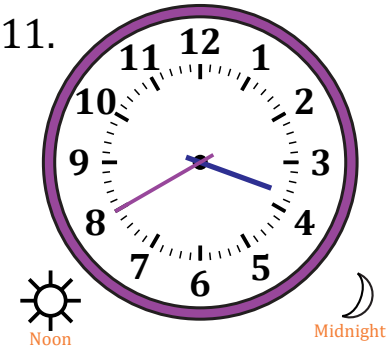

_____

12. 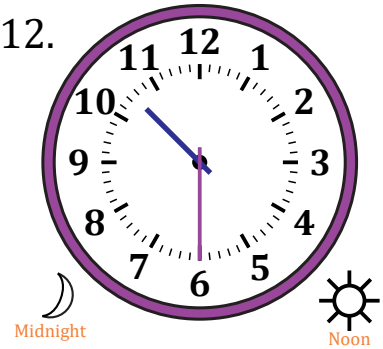

_____

Reading Time on Analog Clocks (E) Answers

Name: _____ Date: _____

Read each time and write it in the space under the clock.

1. 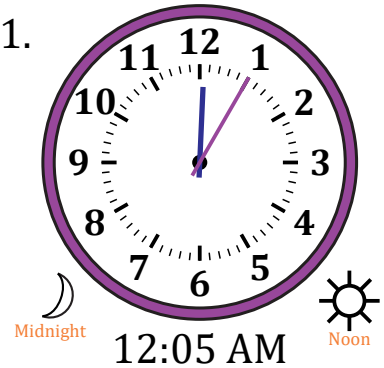

12:05 AM

2. 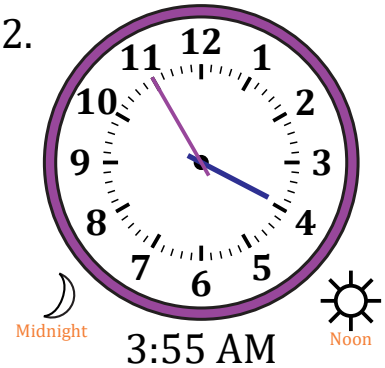

3:55 AM

3. 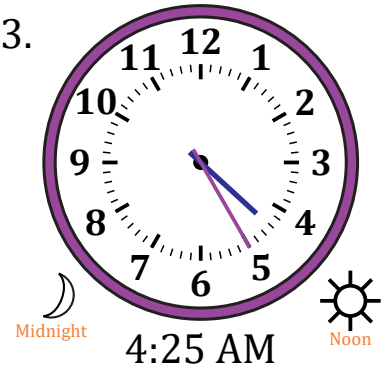

4:25 AM

4. 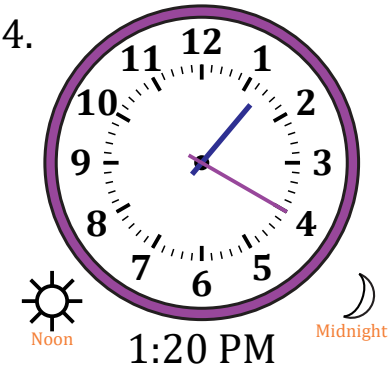

1:20 PM

5. 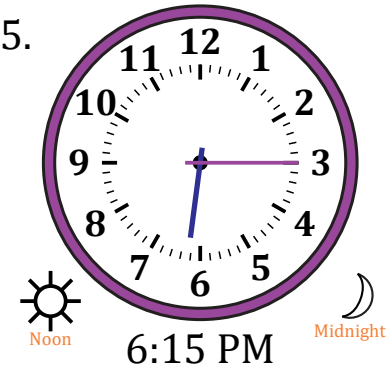

6:15 PM

6. 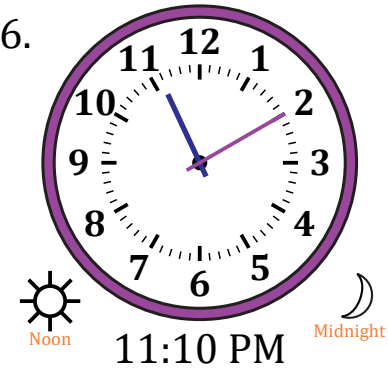

11:10 PM

7. 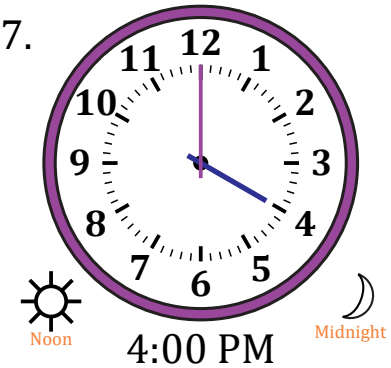

4:00 PM

8. 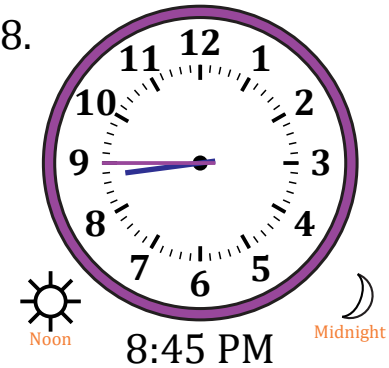

8:45 PM

9. 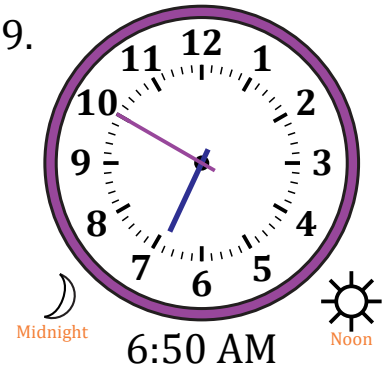

6:50 AM

10. 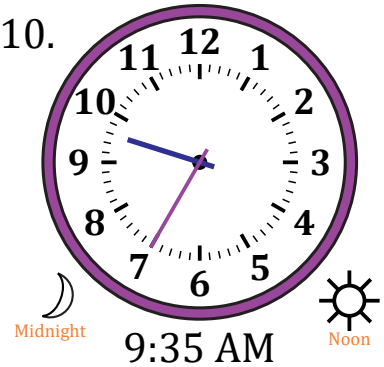

9:35 AM

11. 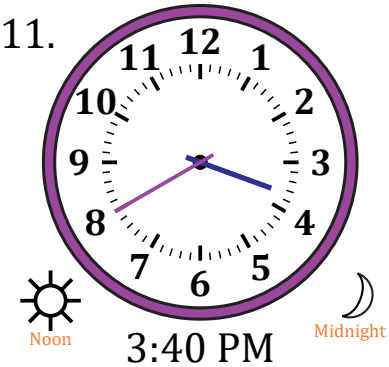

3:40 PM

12. 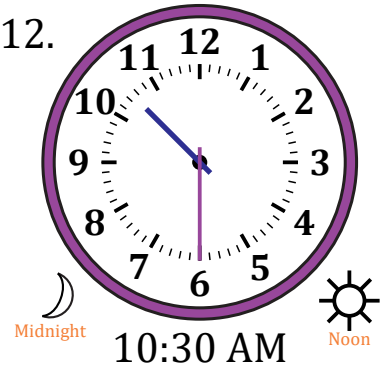

10:30 AM

Reading Time on Analog Clocks (F)

Name: _____ Date: _____

Read each time and write it in the space under the clock.

1.
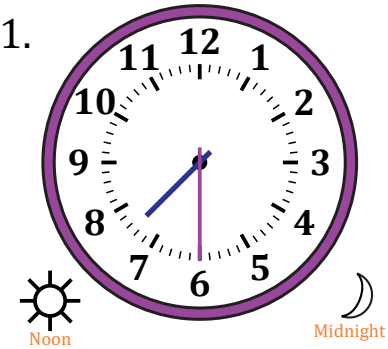

_____

2.
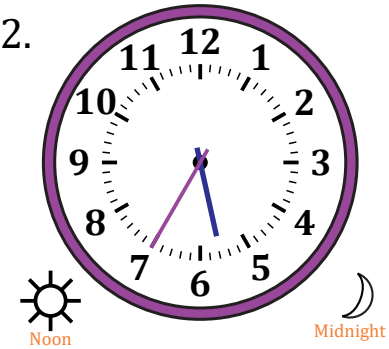

_____

3.
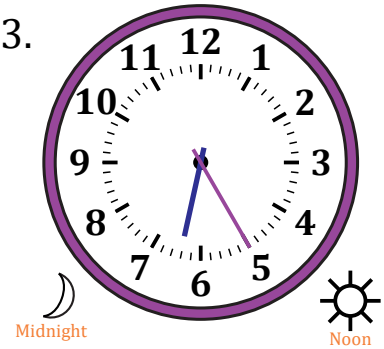

_____

4.
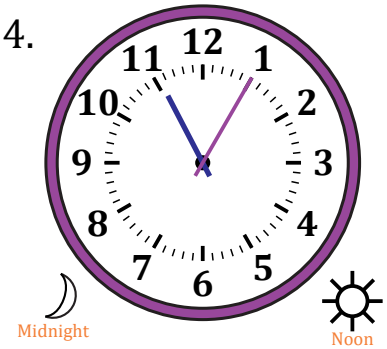

_____

5.
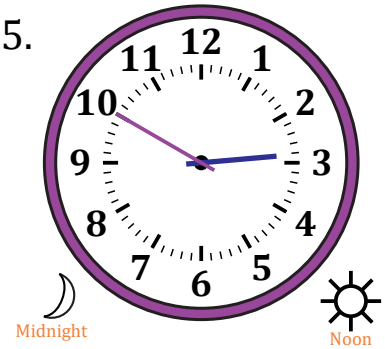

_____

6.
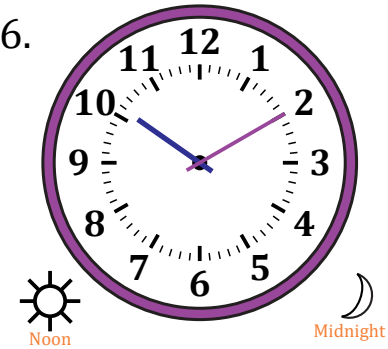

_____

7.
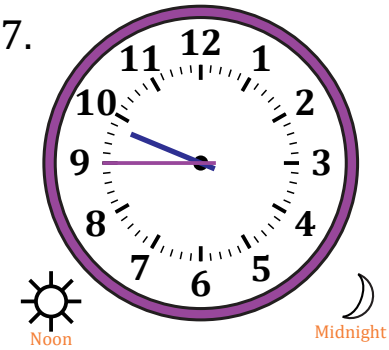

_____

8.
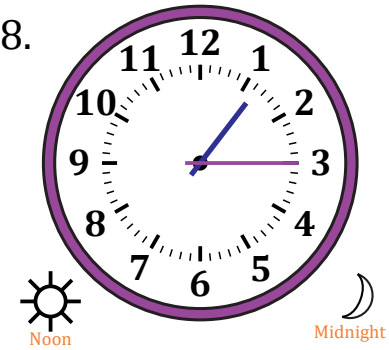

_____

9.
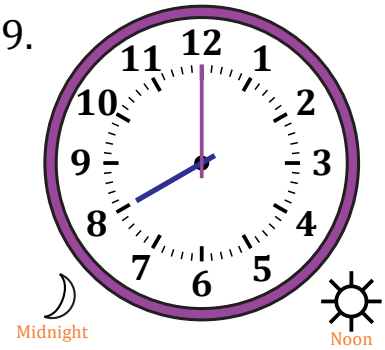

_____

10.
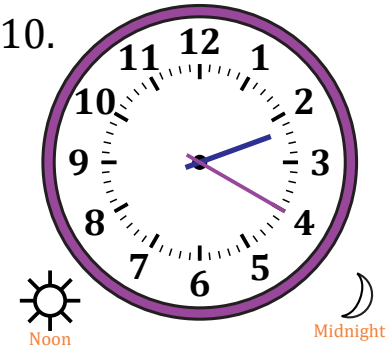

_____

11.
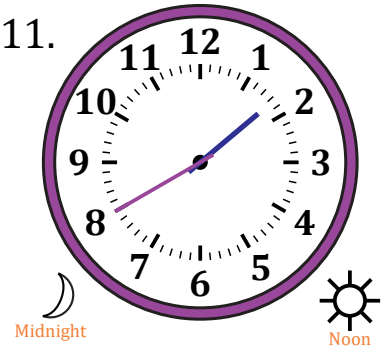

_____

12.
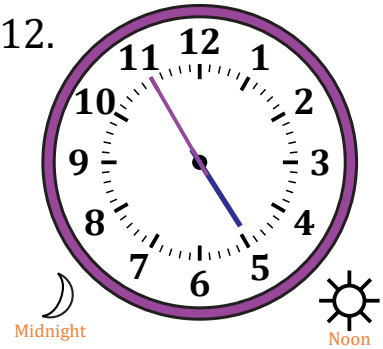

_____

Reading Time on Analog Clocks (F) Answers

Name: _____ Date: _____

Read each time and write it in the space under the clock.

1. 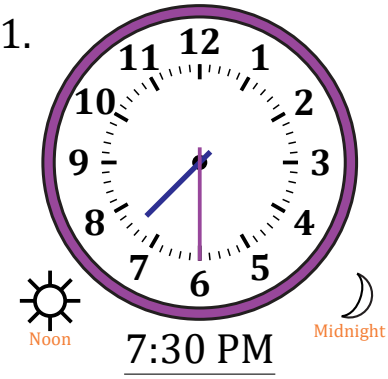

7:30 PM

2. 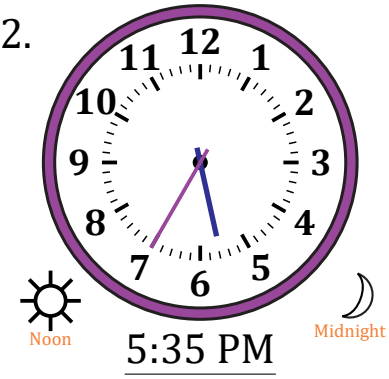

5:35 PM

3. 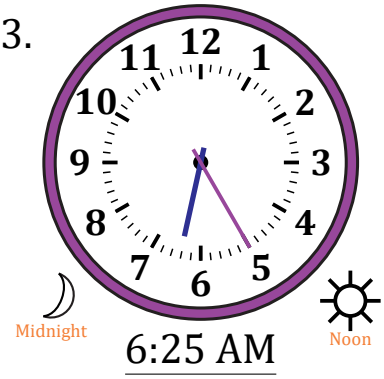

6:25 AM

4. 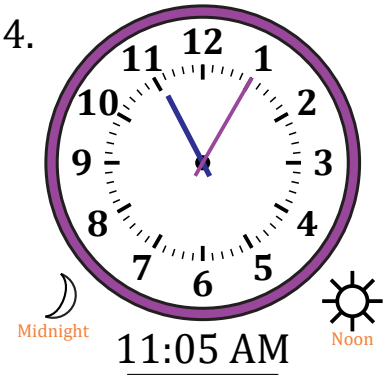

11:05 AM

5. 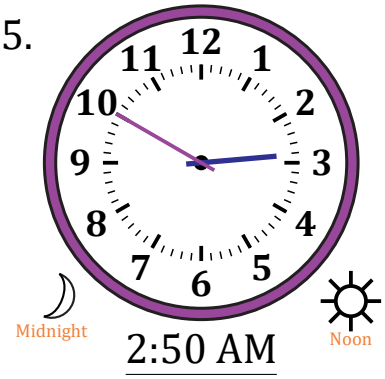

2:50 AM

6. 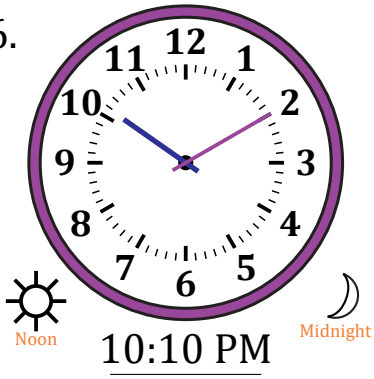

10:10 PM

7. 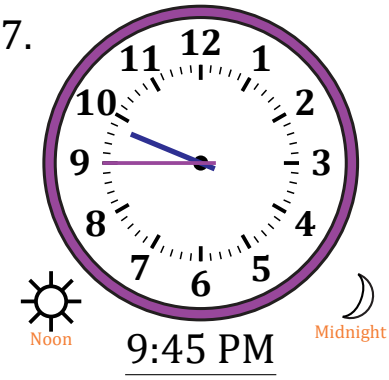

9:45 PM

8. 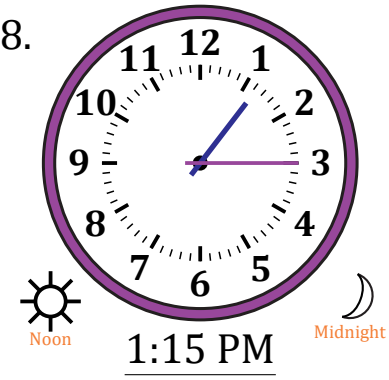

1:15 PM

9. 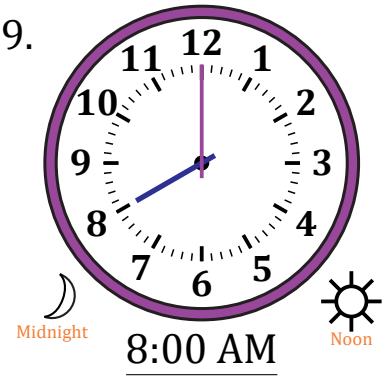

8:00 AM

10. 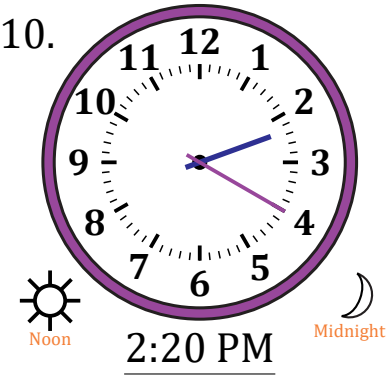

2:20 PM

11. 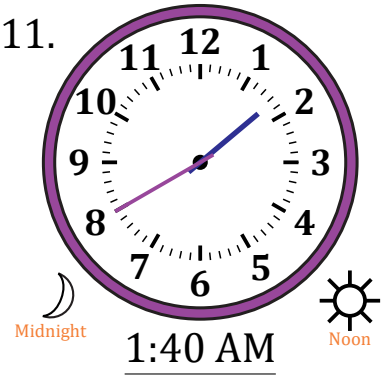

1:40 AM

12. 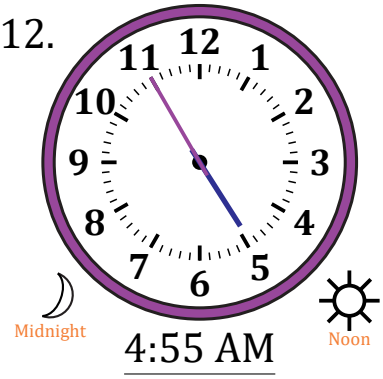

4:55 AM

Reading Time on Analog Clocks (G)

Name: _____ Date: _____

Read each time and write it in the space under the clock.

1.
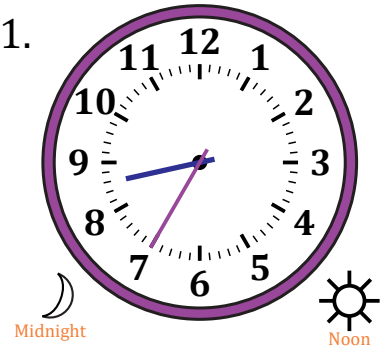

_____

2.
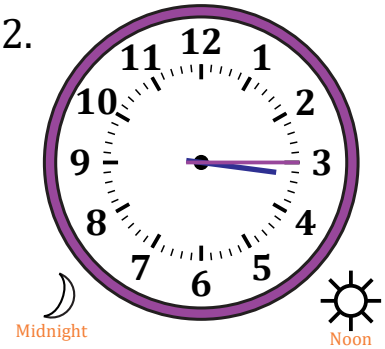

_____

3.
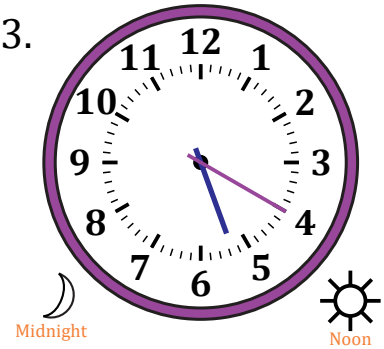

_____

4.
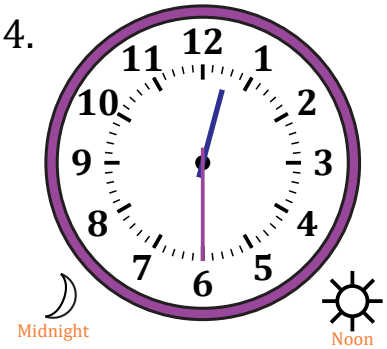

_____

5.
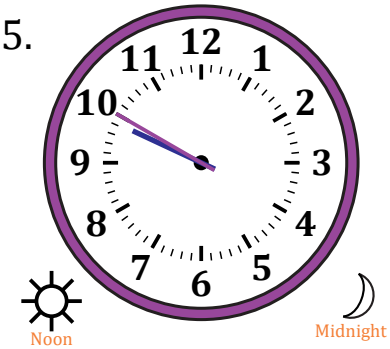

_____

6.
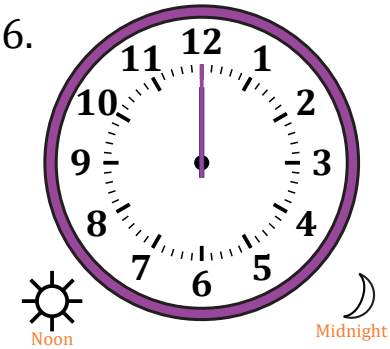

_____

7.
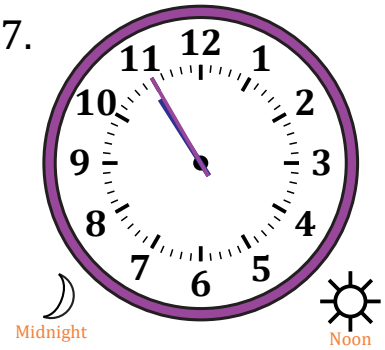

_____

8.
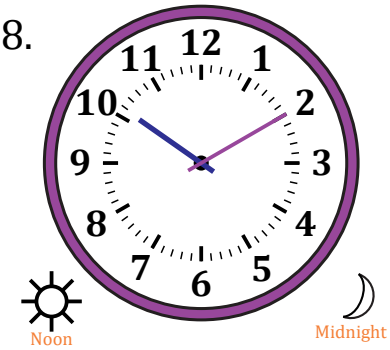

_____

9.
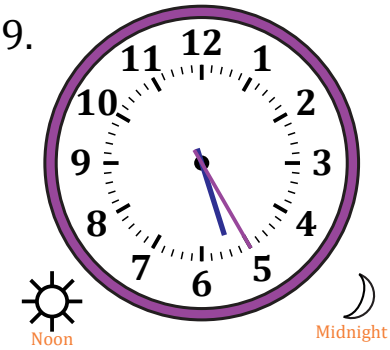

_____

10.
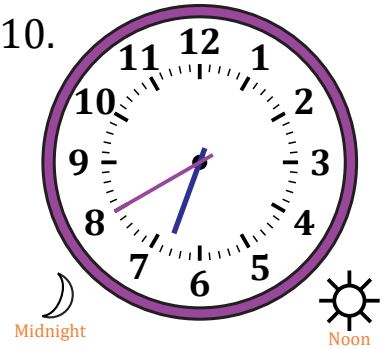

_____

11.
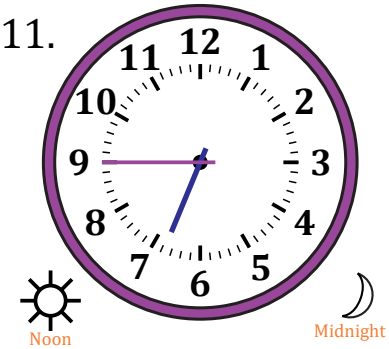

_____

12.
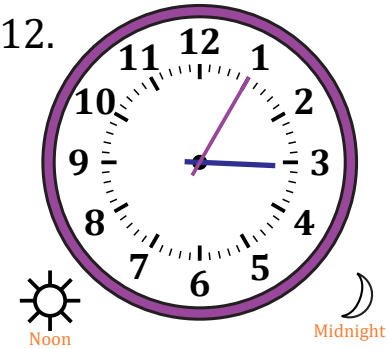

_____

Reading Time on Analog Clocks (G) Answers

Name: _____ Date: _____

Read each time and write it in the space under the clock.

1. 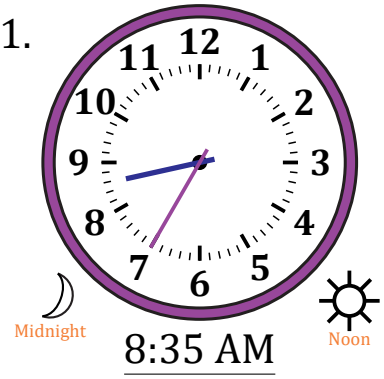

8:35 AM

2. 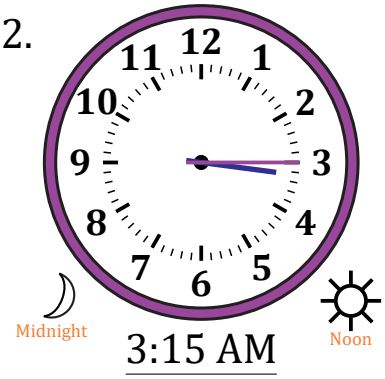

3:15 AM

3. 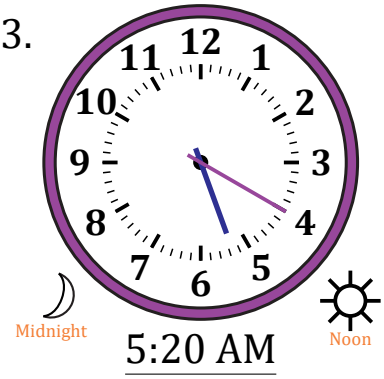

5:20 AM

4. 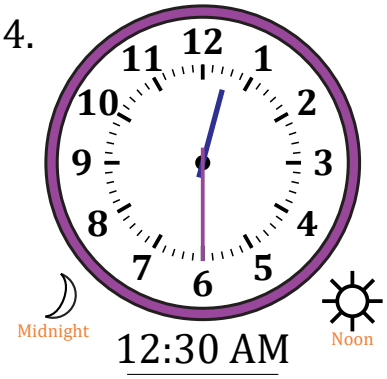

12:30 AM

5. 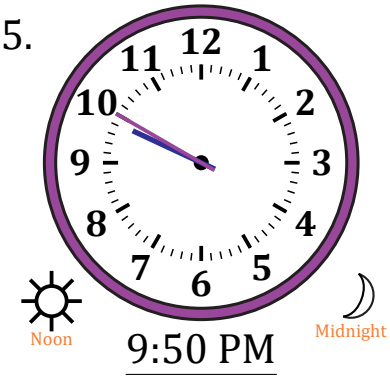

9:50 PM

6. 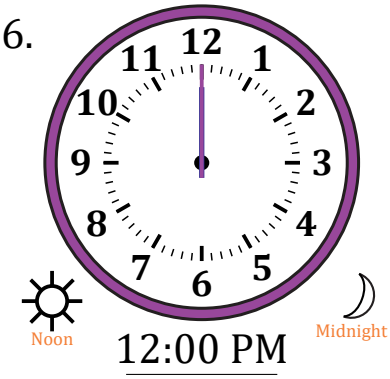

12:00 PM

7. 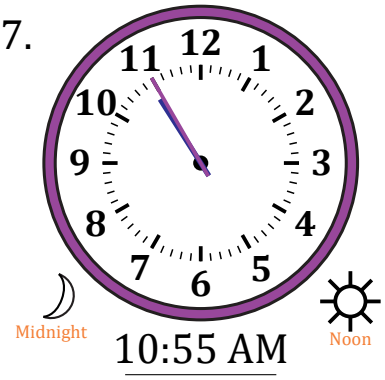

10:55 AM

8. 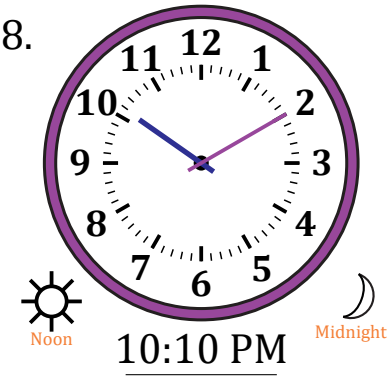

10:10 PM

9. 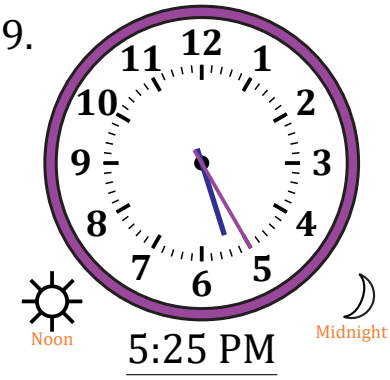

5:25 PM

10. 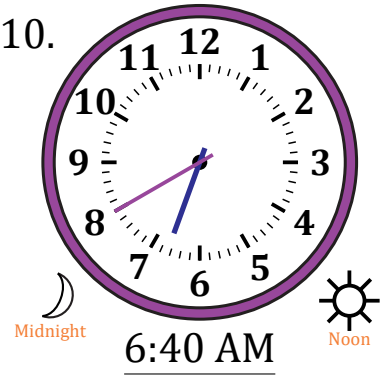

6:40 AM

11. 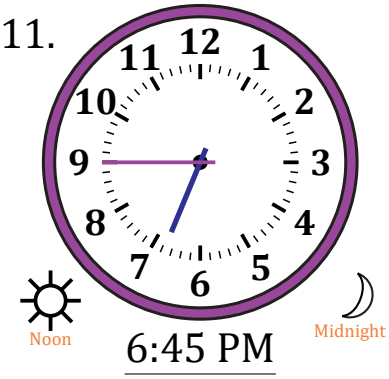

6:45 PM

12. 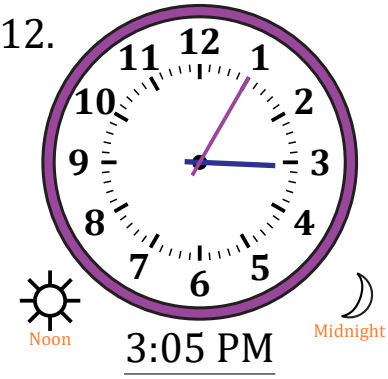

3:05 PM

Reading Time on Analog Clocks (H)

Name: _____ Date: _____

Read each time and write it in the space under the clock.

1.
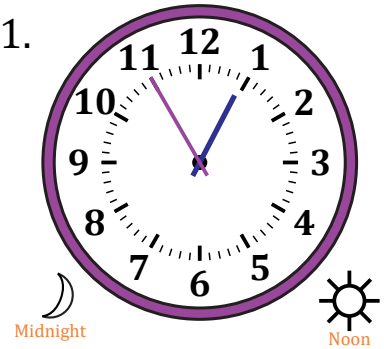

_____

2.
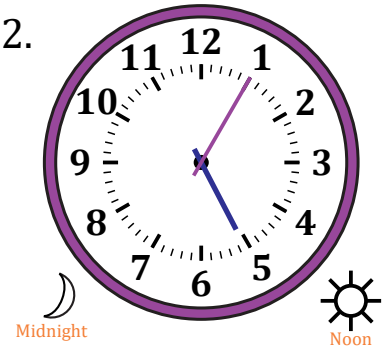

_____

3.
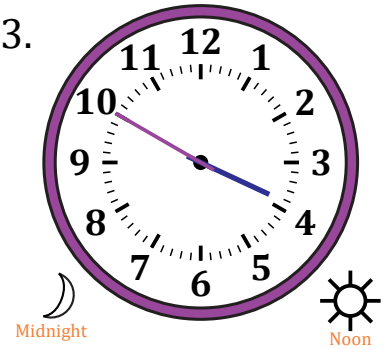

_____

4.
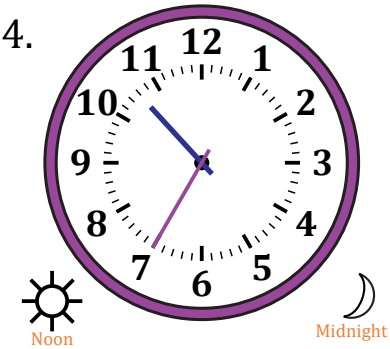

_____

5.
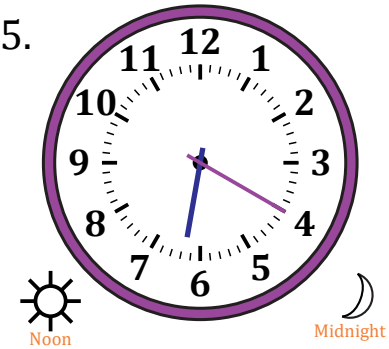

_____

6.
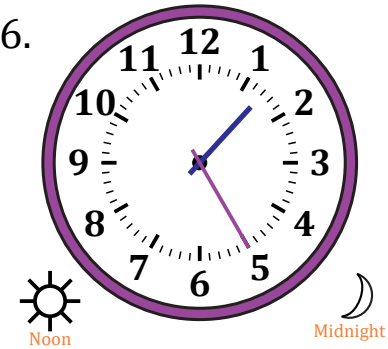

_____

7.
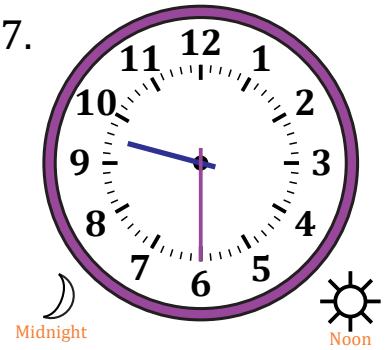

_____

8.
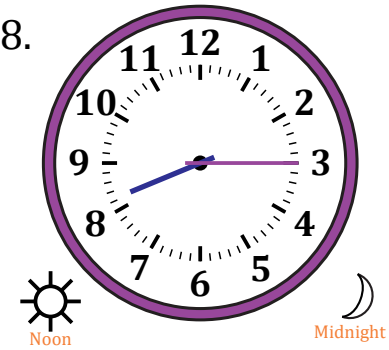

_____

9.
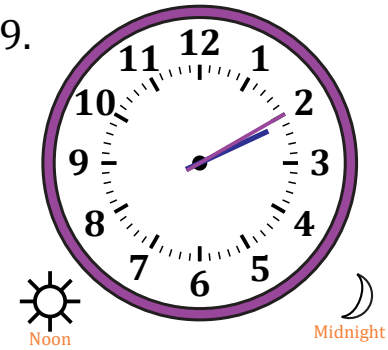

_____

10.
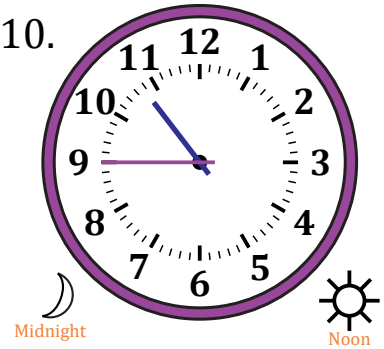

_____

11.
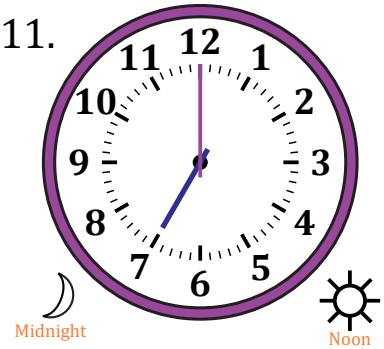

_____

12.
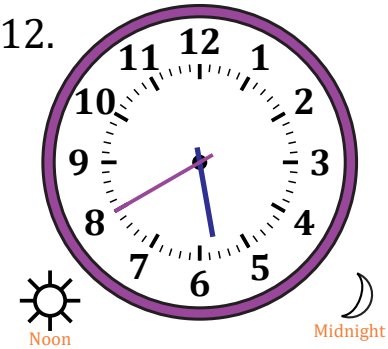

_____

Reading Time on Analog Clocks (H) Answers

Name: _____ Date: _____

Read each time and write it in the space under the clock.

1. 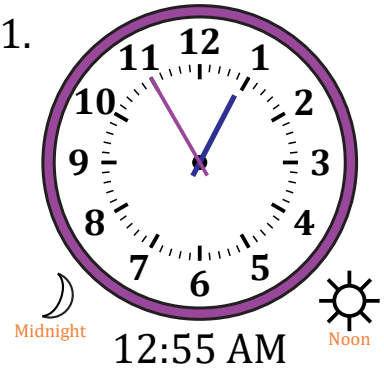

12:55 AM

2. 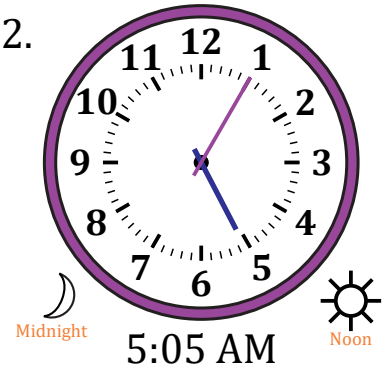

5:05 AM

3. 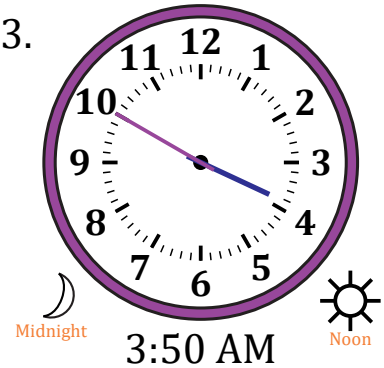

3:50 AM

4. 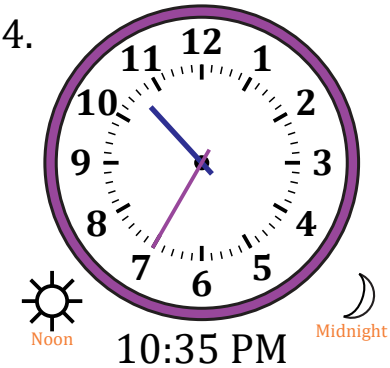

10:35 PM

5. 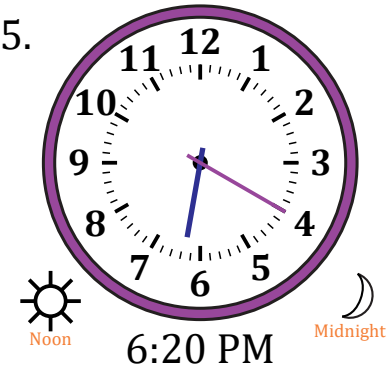

6:20 PM

6. 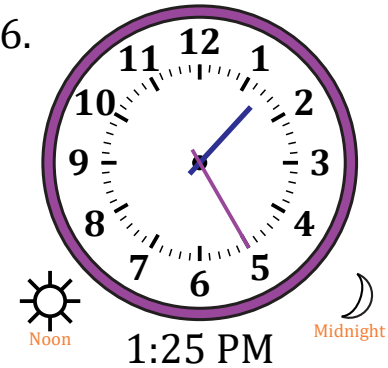

1:25 PM

7. 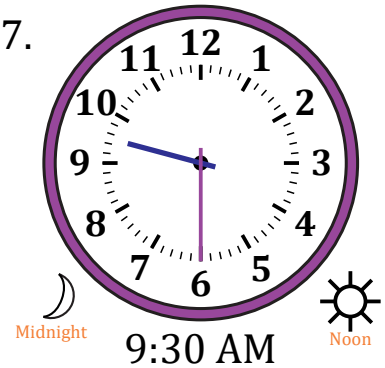

9:30 AM

8. 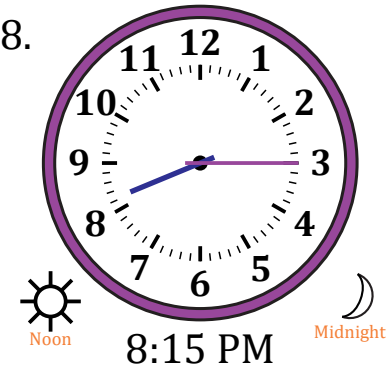

8:15 PM

9. 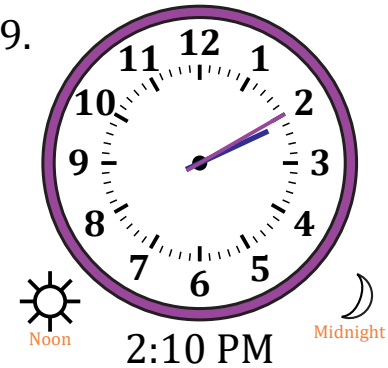

2:10 PM

10. 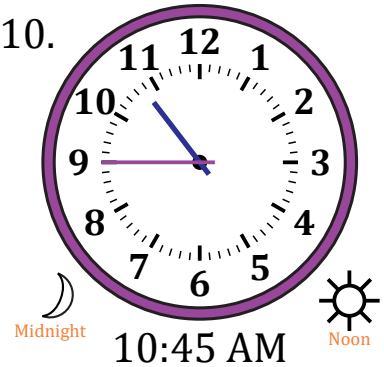

10:45 AM

11. 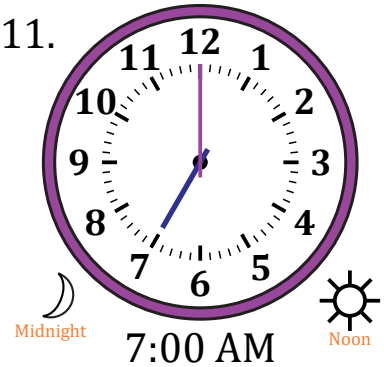

7:00 AM

12. 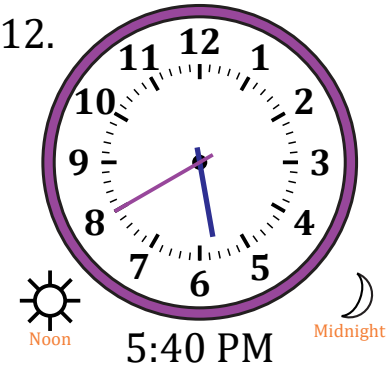

5:40 PM

Reading Time on Analog Clocks (I)

Name: _____ Date: _____

Read each time and write it in the space under the clock.

1. 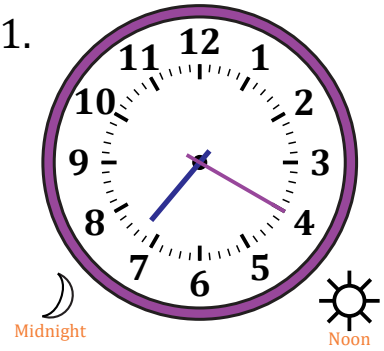

_____

2. 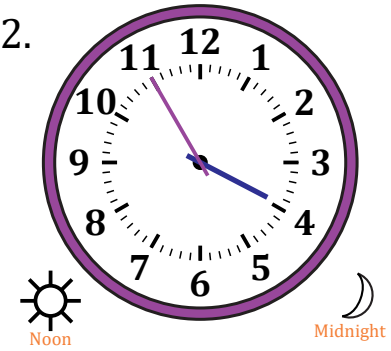

_____

3. 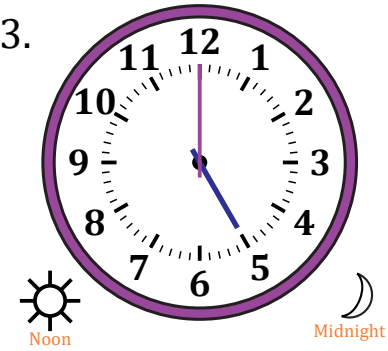

_____

4. 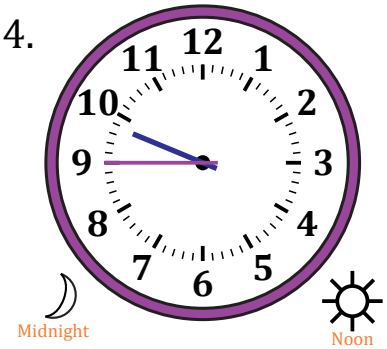

_____

5. 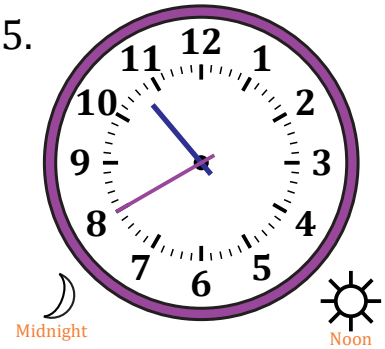

_____

6. 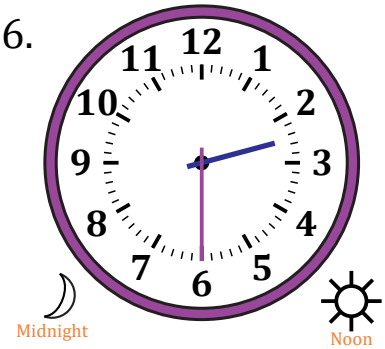

_____

7. 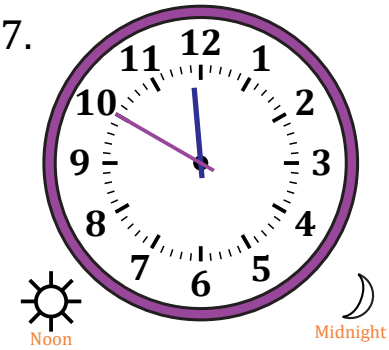

_____

8. 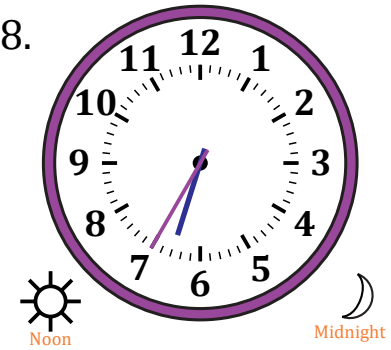

_____

9. 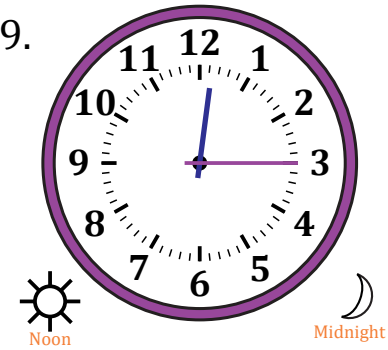

_____

10. 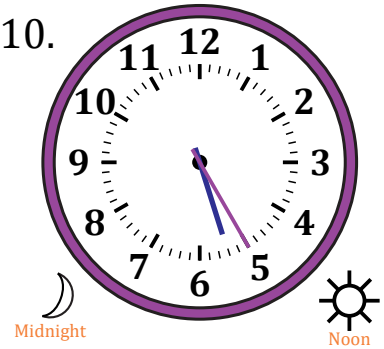

_____

11. 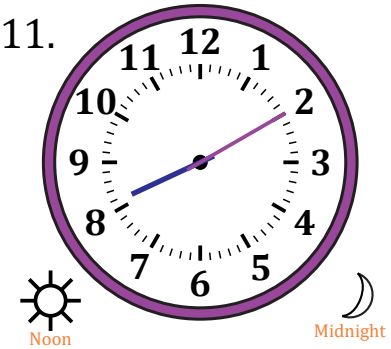

_____

12. 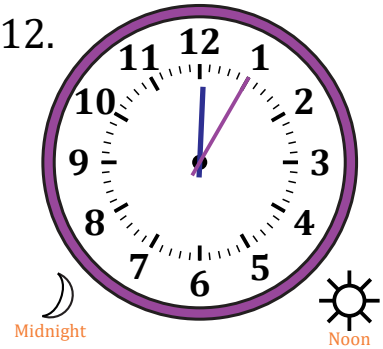

_____

Reading Time on Analog Clocks (I) Answers

Name: _____ Date: _____

Read each time and write it in the space under the clock.

1. 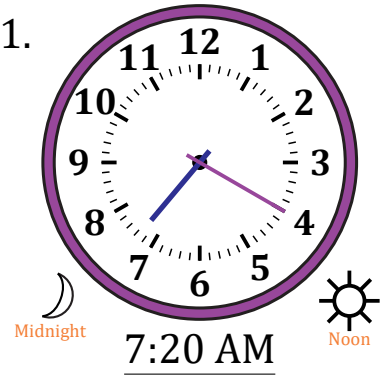

7:20 AM

2. 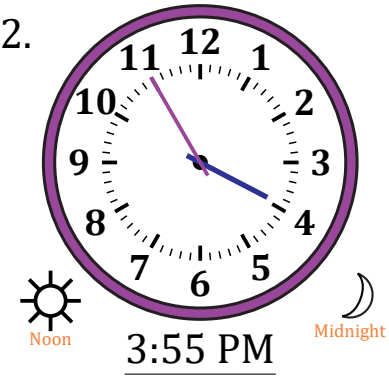

3:55 PM

3. 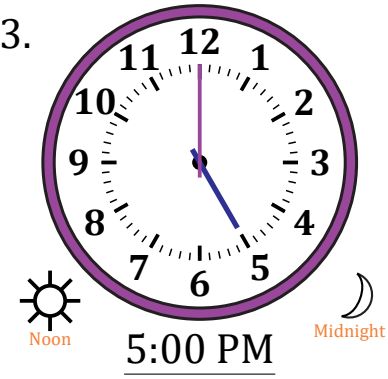

5:00 PM

4. 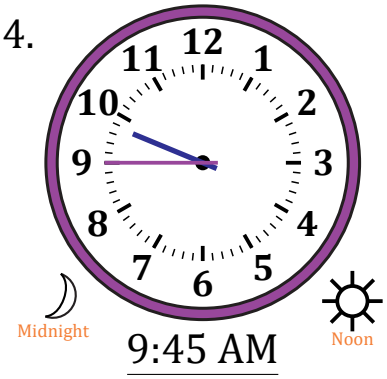

9:45 AM

5. 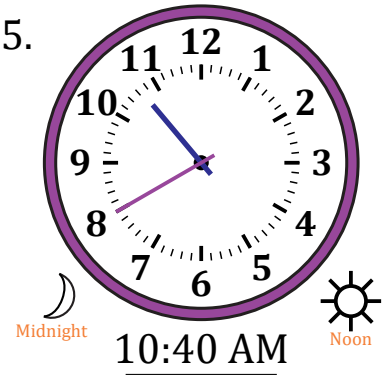

10:40 AM

6. 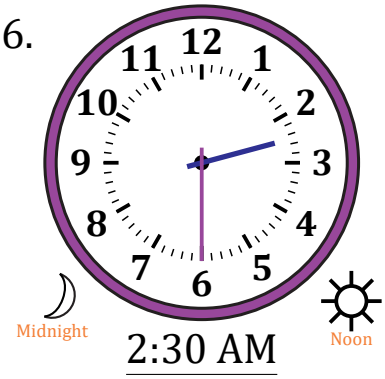

2:30 AM

7. 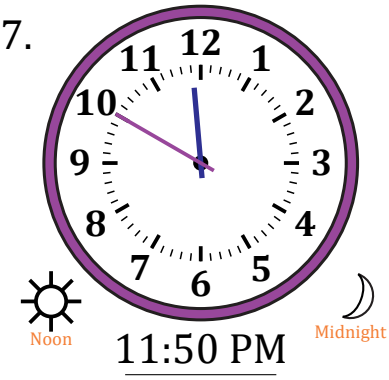

11:50 PM

8. 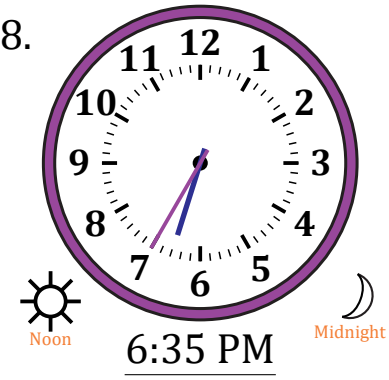

6:35 PM

9. 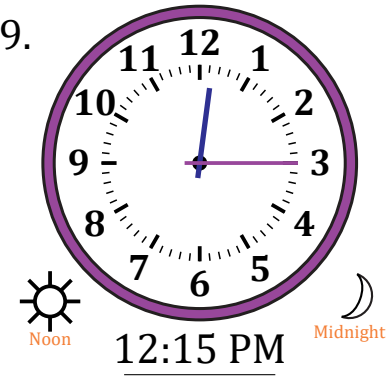

12:15 PM

10. 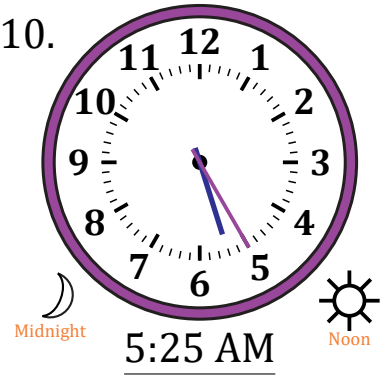

5:25 AM

11. 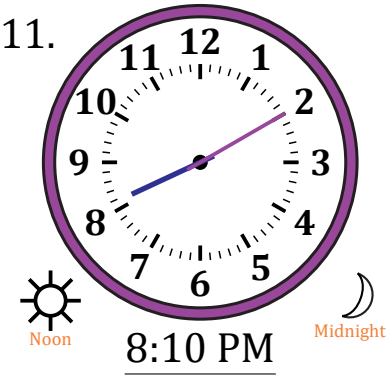

8:10 PM

12. 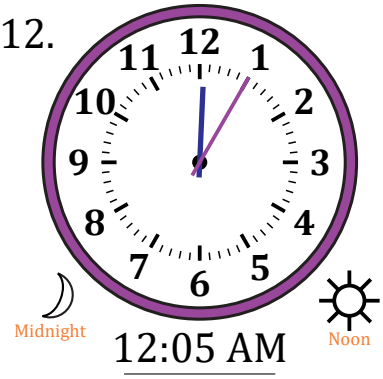

12:05 AM

Reading Time on Analog Clocks (J)

Name: _____ Date: _____

Read each time and write it in the space under the clock.

1.
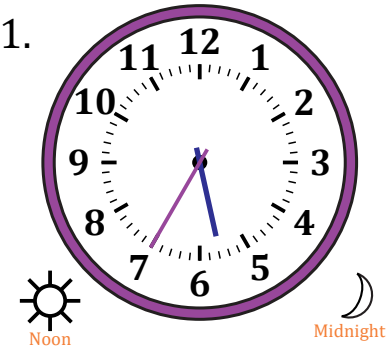

_____

2.
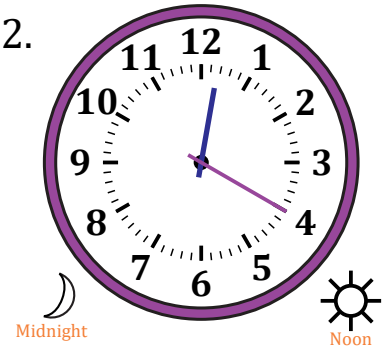

_____

3.
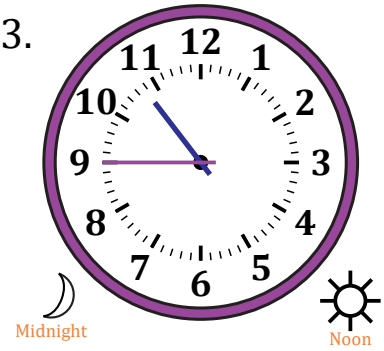

_____

4.
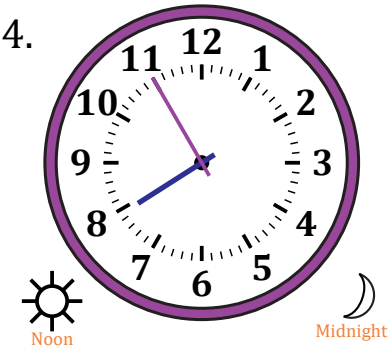

_____

5.
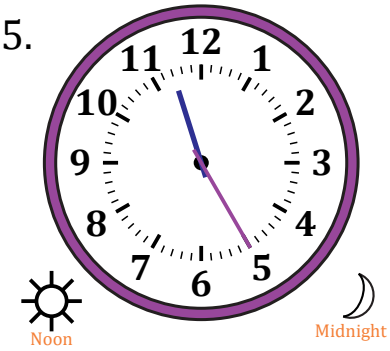

_____

6.
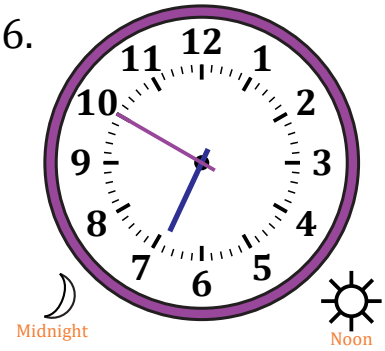

_____

7.
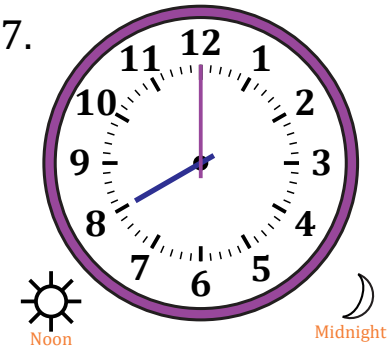

_____

8.
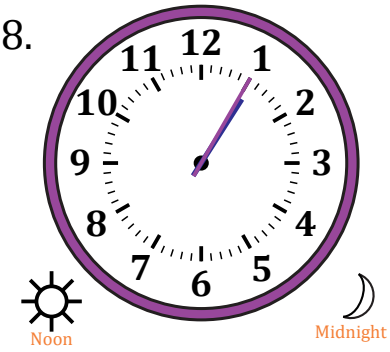

_____

9.
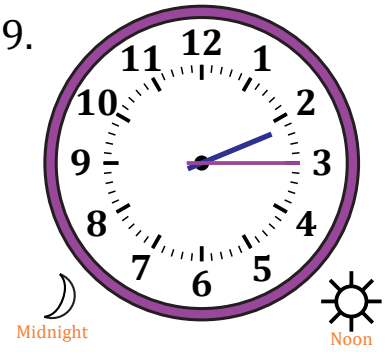

_____

10.
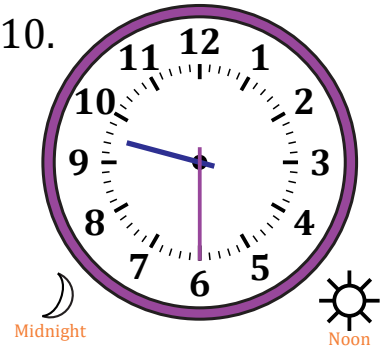

_____

11.
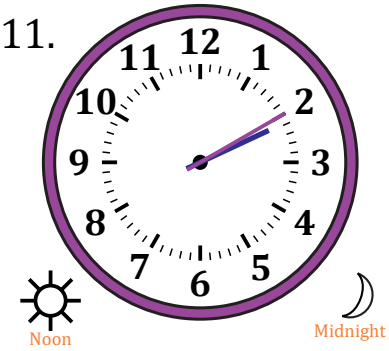

_____

12.
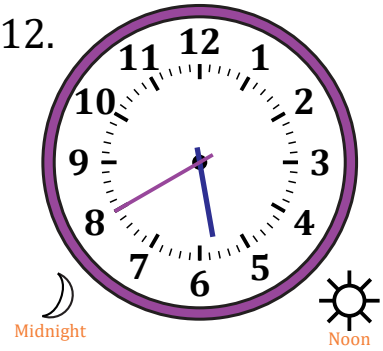

_____

Reading Time on Analog Clocks (J) Answers

Name: _____ Date: _____

Read each time and write it in the space under the clock.

1. 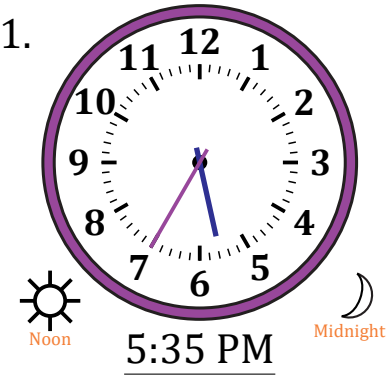

5:35 PM

2. 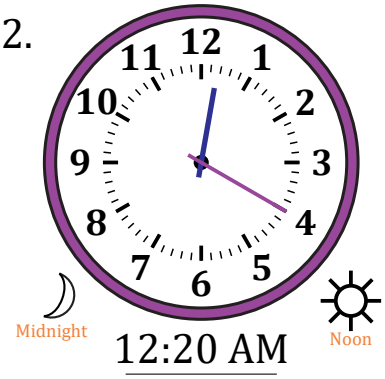

12:20 AM

3. 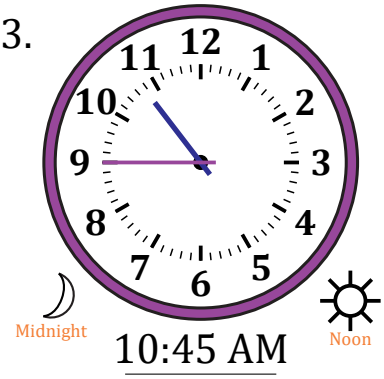

10:45 AM

4. 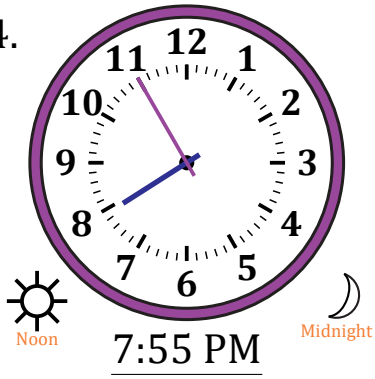

7:55 PM

5. 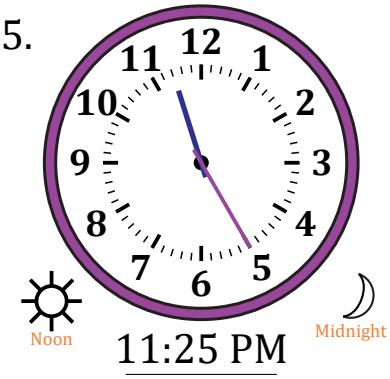

11:25 PM

6. 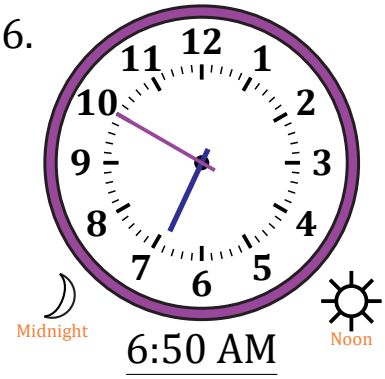

6:50 AM

7. 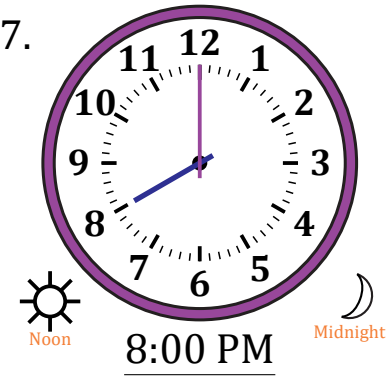

8:00 PM

8. 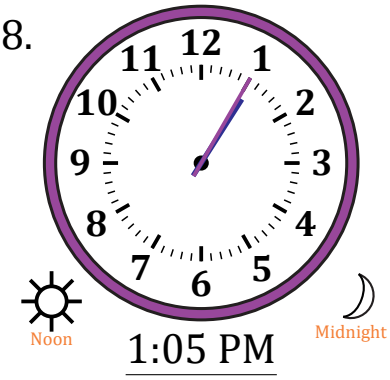

1:05 PM

9. 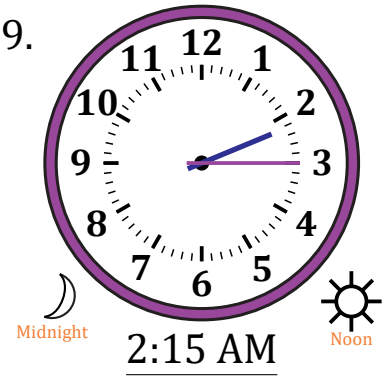

2:15 AM

10. 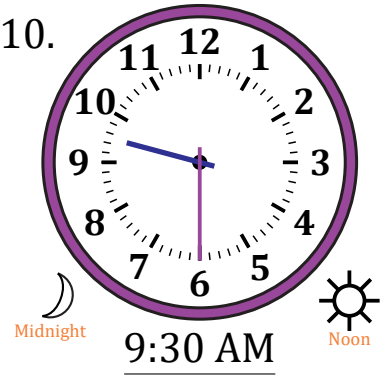

9:30 AM

11. 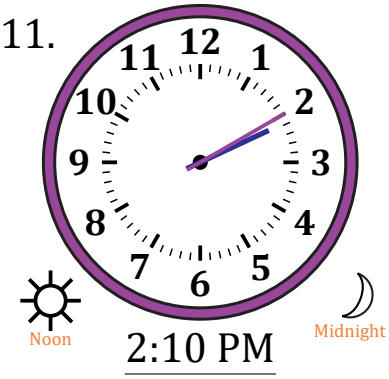

2:10 PM

12. 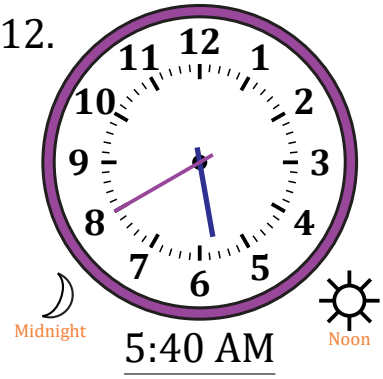

5:40 AM