Reading Time on Analog Clocks (B)

Name: _____ Date: _____

Read each time and write it in the space under the clock.

1.
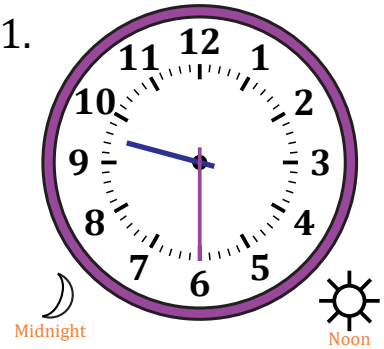

_____

2.
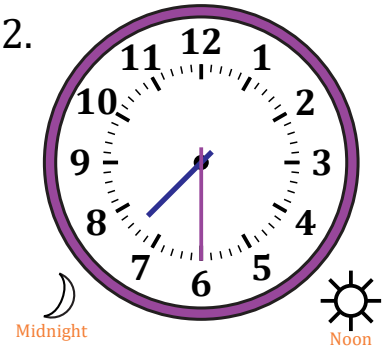

_____

3.
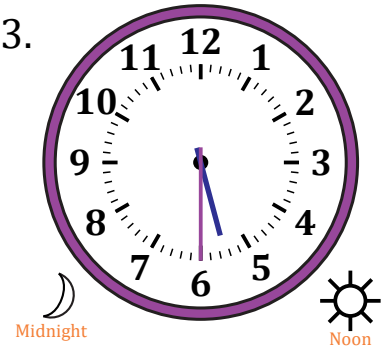

_____

4.
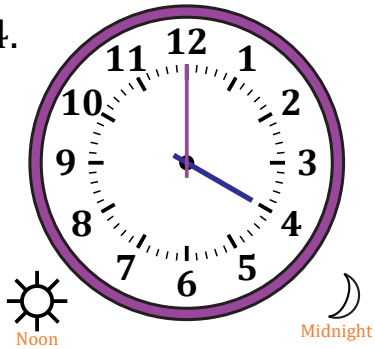

_____

5.
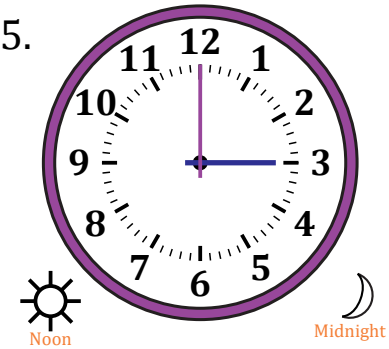

_____

6.
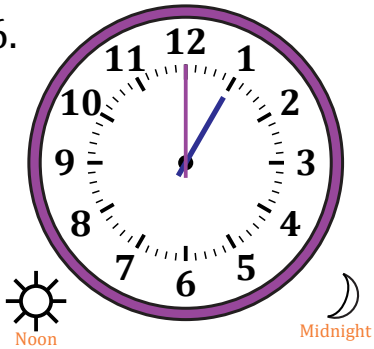

_____

7.
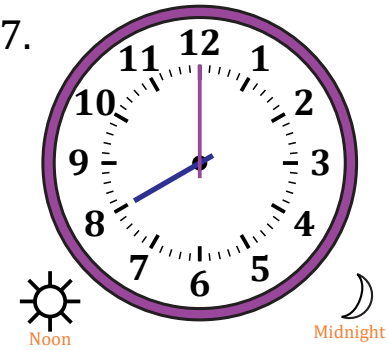

_____

8.
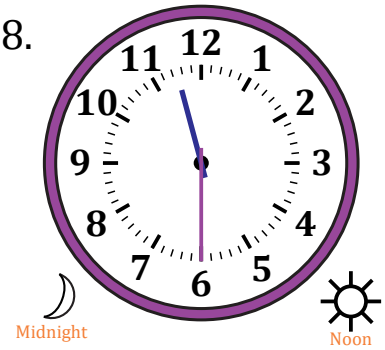

_____

9.
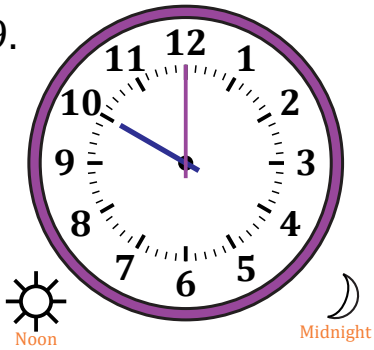

_____

10.
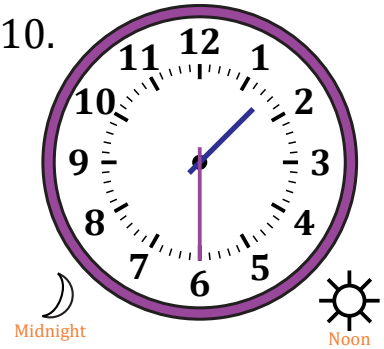

_____

11.
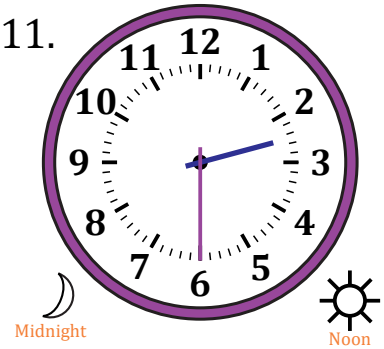

_____

12.
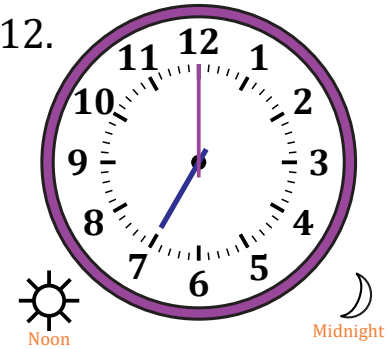

_____

Reading Time on Analog Clocks (B) Answers

Name: _____ Date: _____

Read each time and write it in the space under the clock.

1. 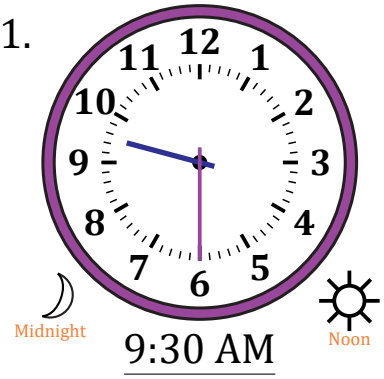

9:30 AM

2. 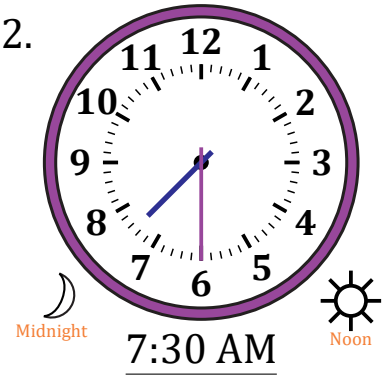

7:30 AM

3. 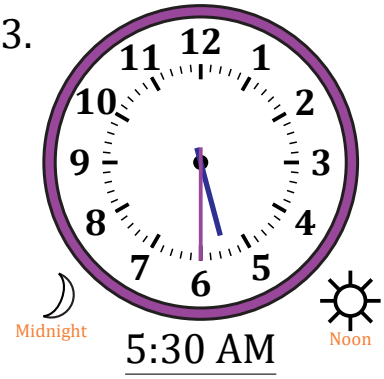

5:30 AM

4. 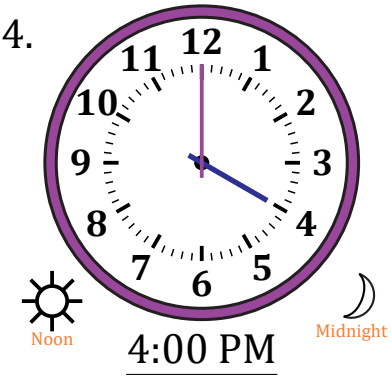

4:00 PM

5. 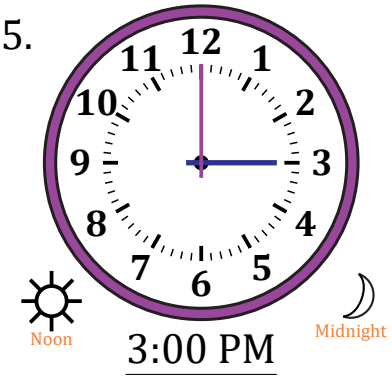

3:00 PM

6. 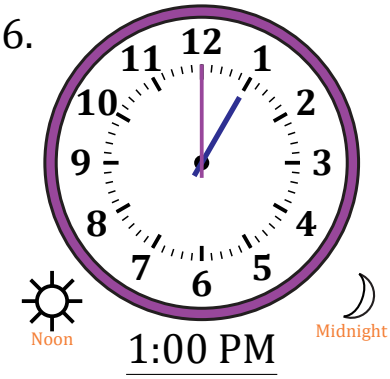

1:00 PM

7. 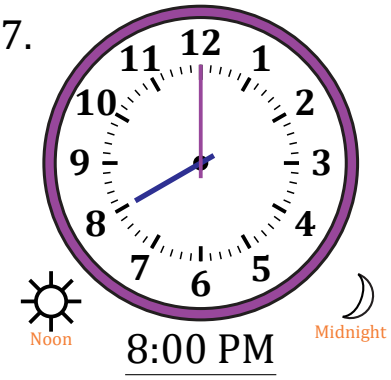

8:00 PM

8. 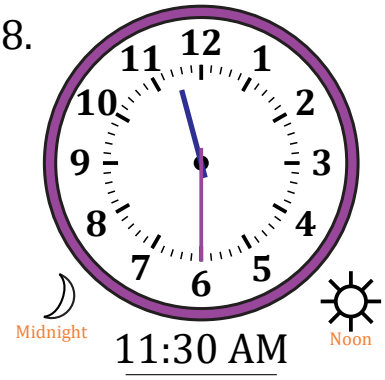

11:30 AM

9. 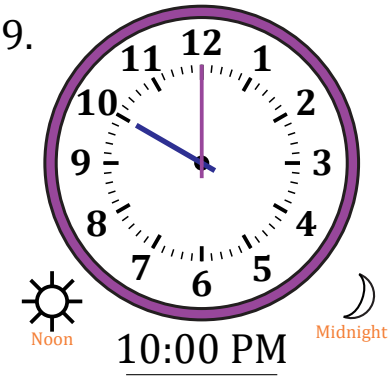

10:00 PM

10. 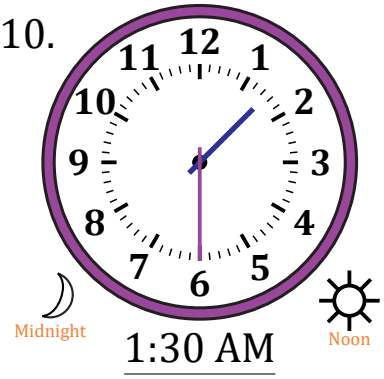

1:30 AM

11. 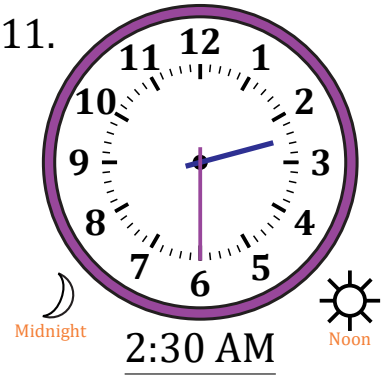

2:30 AM

12. 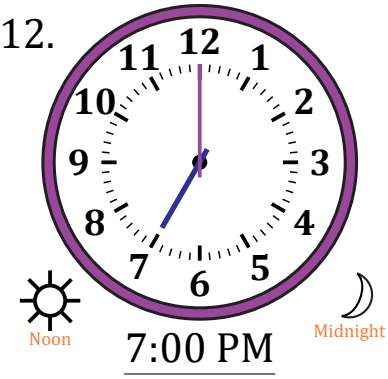

7:00 PM