Reading Time on Analog Clocks (G)

Name: _____ Date: _____

Read each time and write it in the space under the clock.

1. 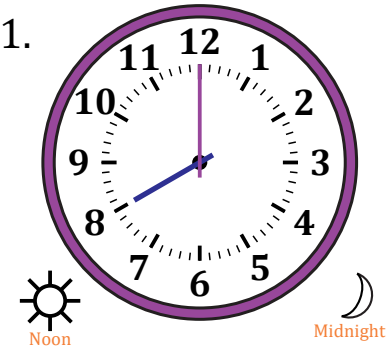

_____

2. 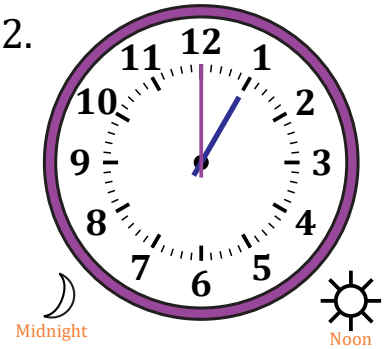

_____

3. 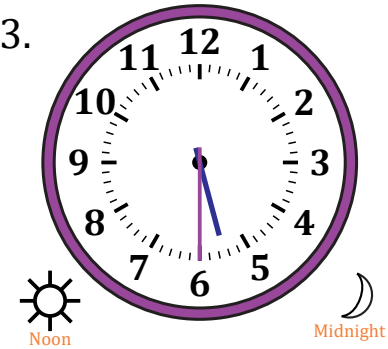

_____

4. 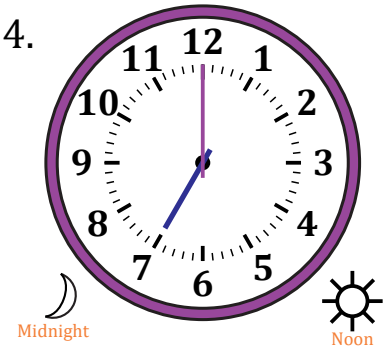

_____

5. 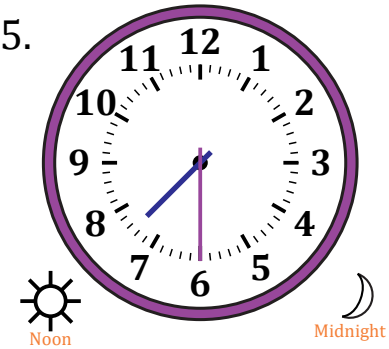

_____

6. 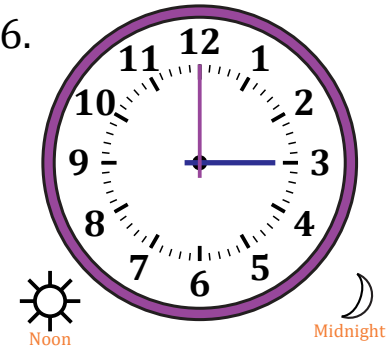

_____

7. 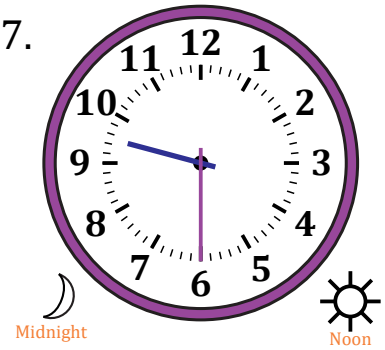

_____

8. 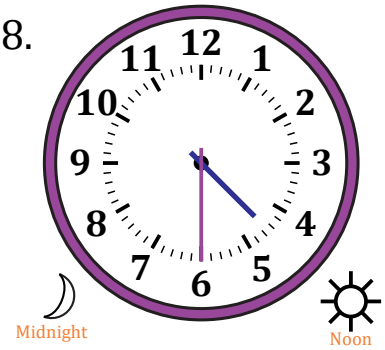

_____

9. 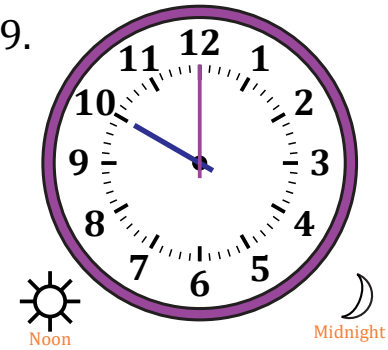

_____

10. 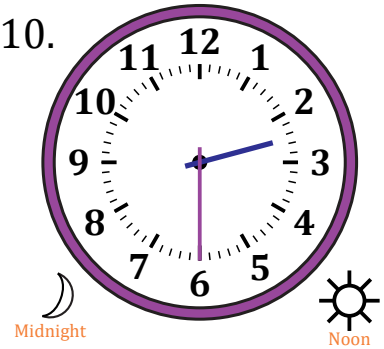

_____

11. 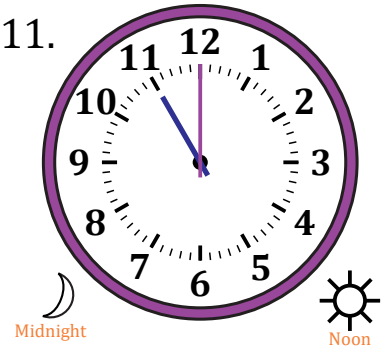

_____

12. 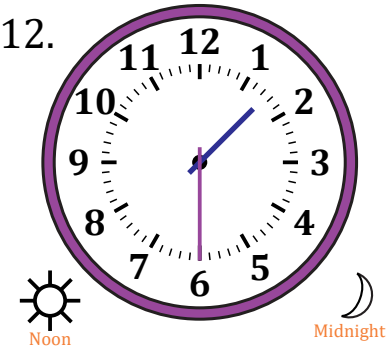

_____

Reading Time on Analog Clocks (G) Answers

Name: _____ Date: _____

Read each time and write it in the space under the clock.

1. 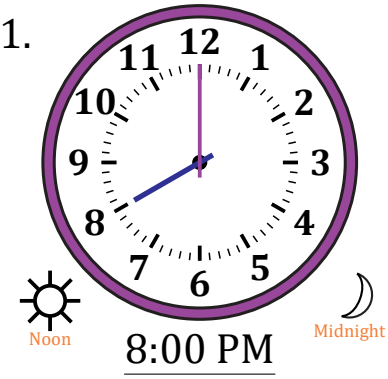

8:00 PM

2. 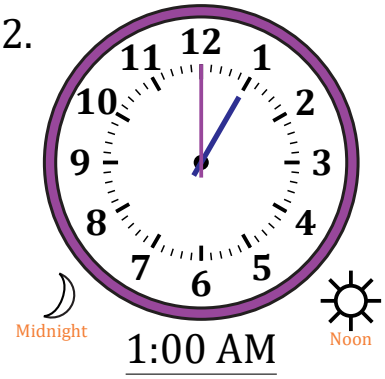

1:00 AM

3. 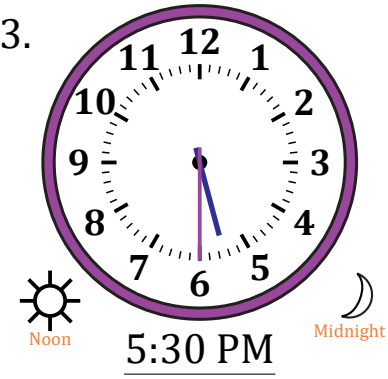

5:30 PM

4. 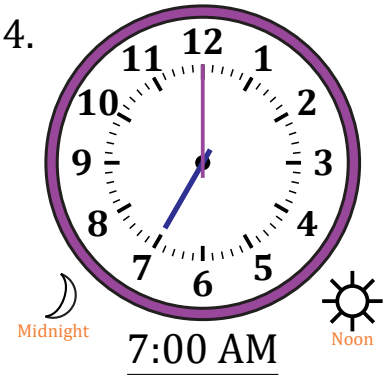

7:00 AM

5. 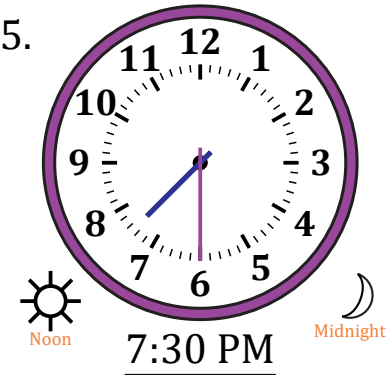

7:30 PM

6. 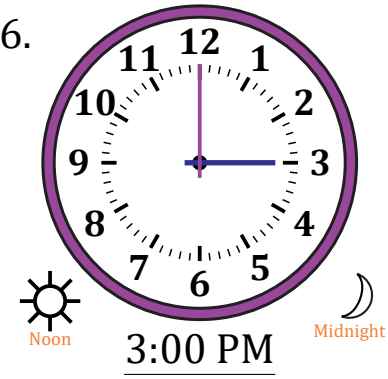

3:00 PM

7. 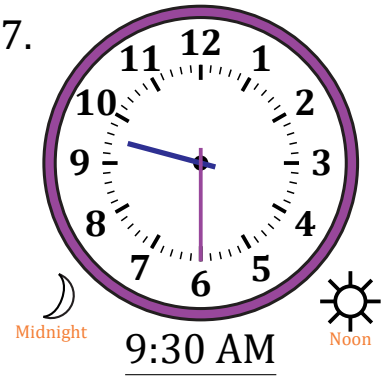

9:30 AM

8. 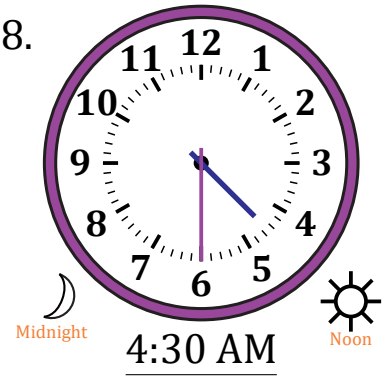

4:30 AM

9. 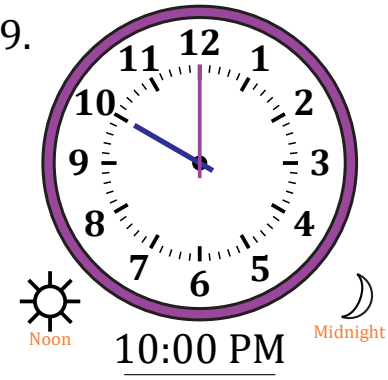

10:00 PM

10. 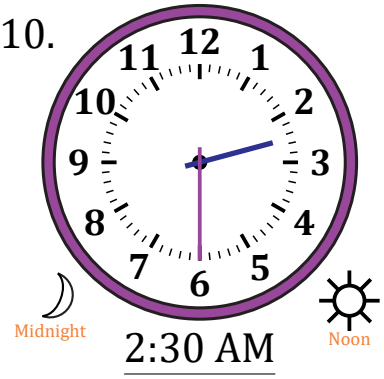

2:30 AM

11. 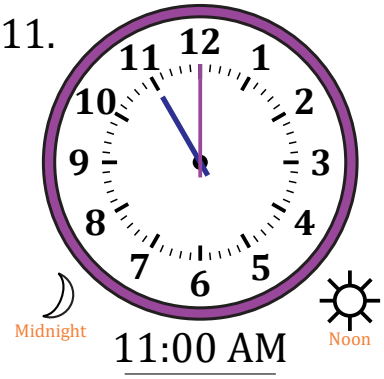

11:00 AM

12. 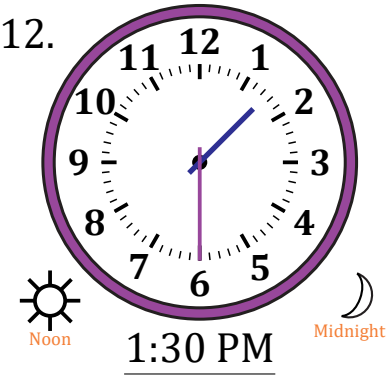

1:30 PM