Reading Time on Analog Clocks (A)

Name: _____ Date: _____

Read each time and write it in the space under the clock.

1. 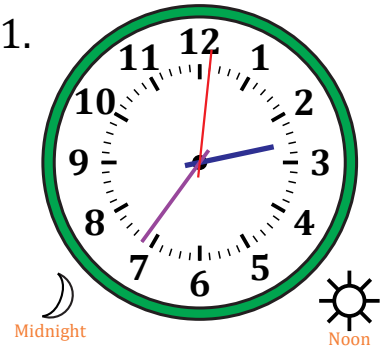

_____

2. 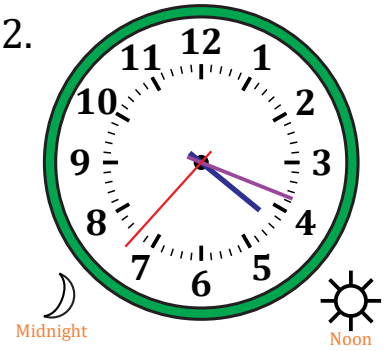

_____

3. 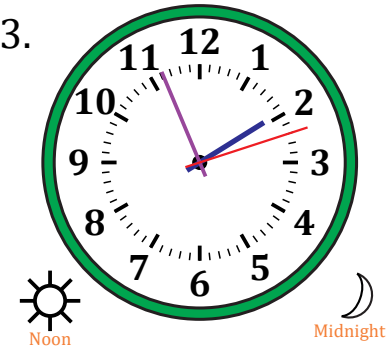

_____

4. 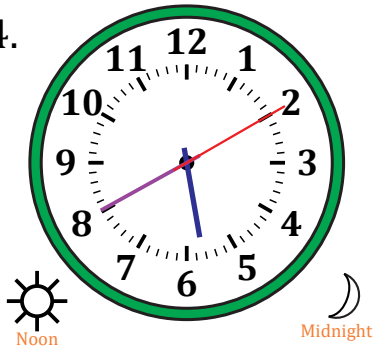

_____

5. 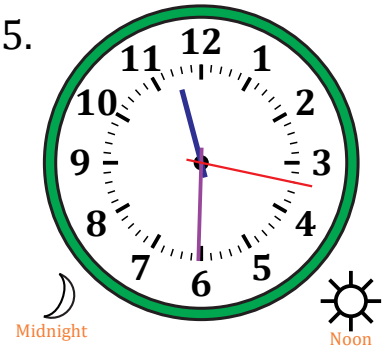

_____

6. 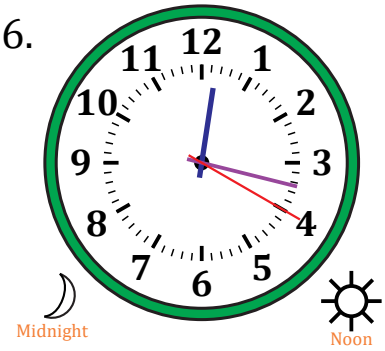

_____

7. 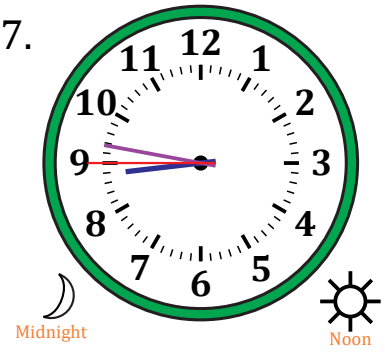

_____

8. 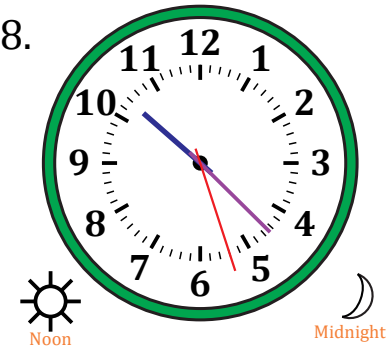

_____

9. 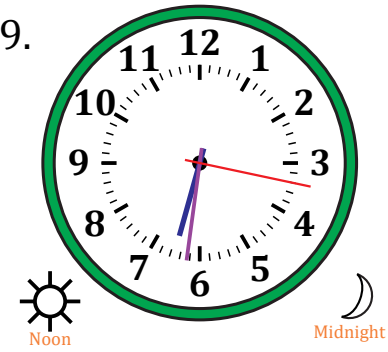

_____

10. 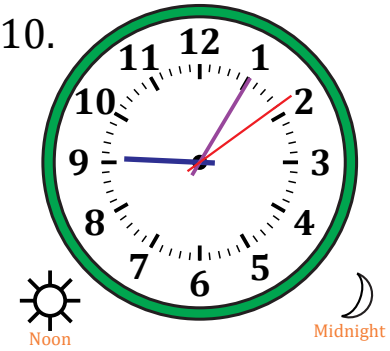

_____

11. 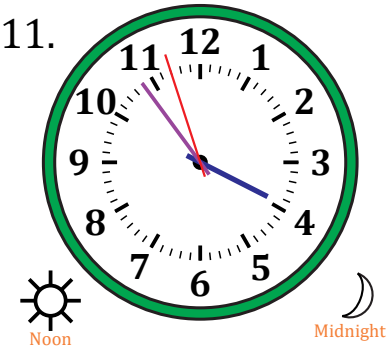

_____

12. 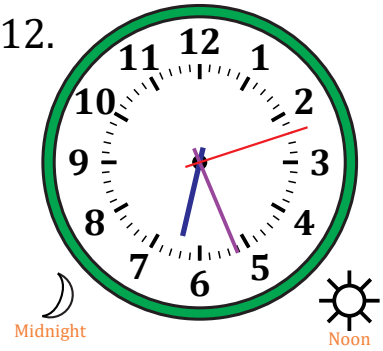

_____

Reading Time on Analog Clocks (A) Answers

Name: _____ Date: _____

Read each time and write it in the space under the clock.

1. 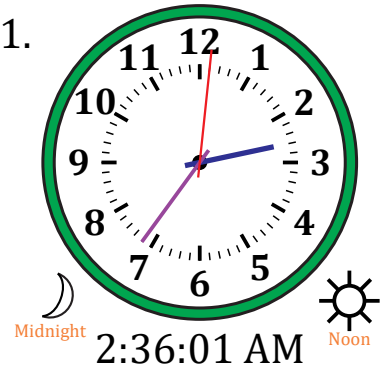

2:36:01 AM

2. 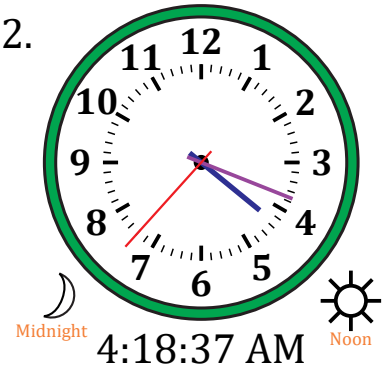

4:18:37 AM

3. 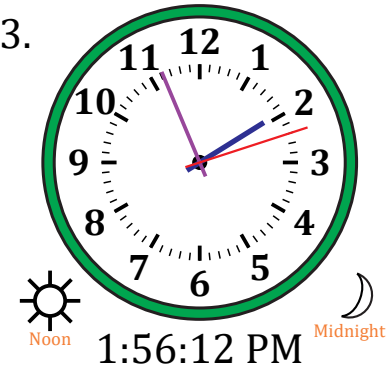

1:56:12 PM

4. 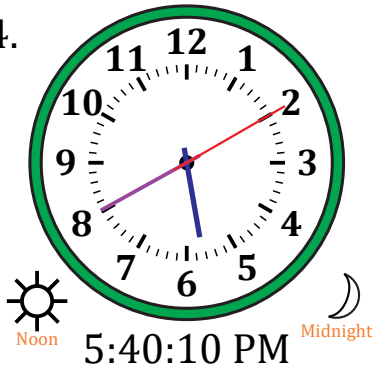

5:40:10 PM

5. 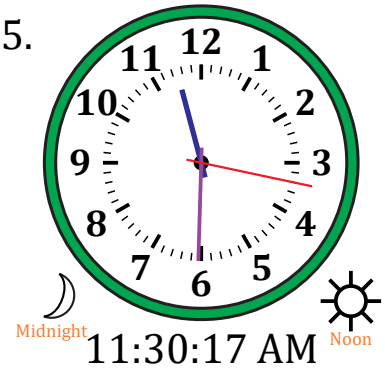

11:30:17 AM

6. 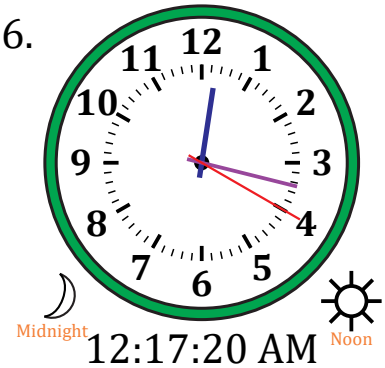

12:17:20 AM

7. 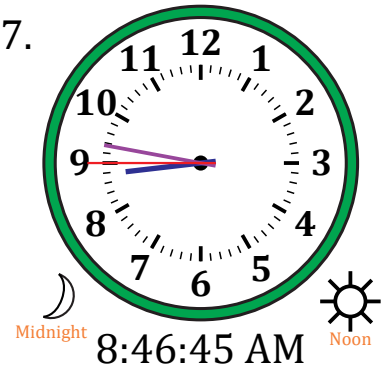

8:46:45 AM

8. 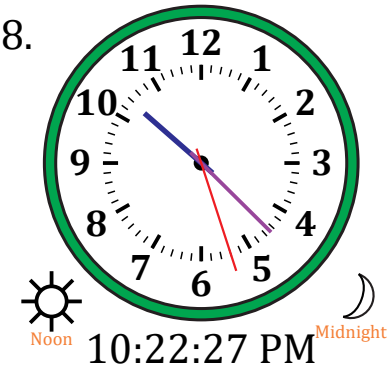

10:22:27 PM

9. 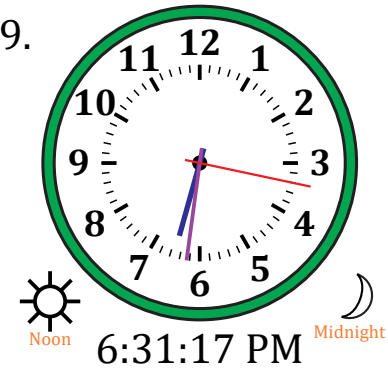

6:31:17 PM

10. 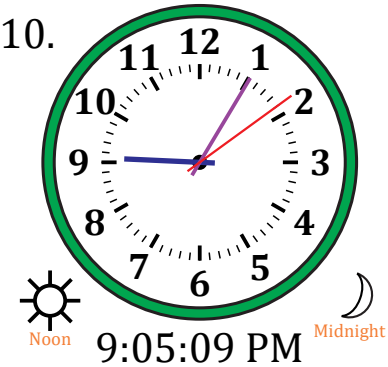

9:05:09 PM

11. 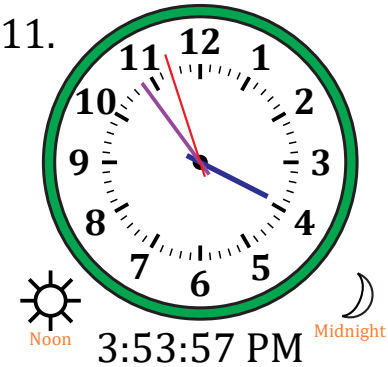

3:53:57 PM

12. 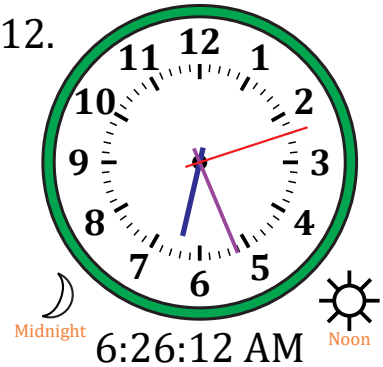

6:26:12 AM

Reading Time on Analog Clocks (B)

Name: _____ Date: _____

Read each time and write it in the space under the clock.

1.
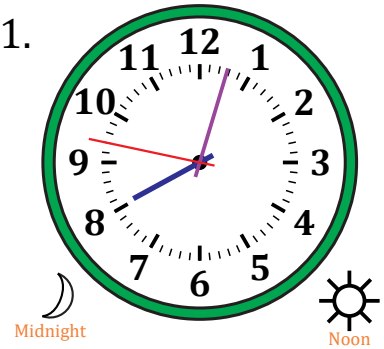

_____

2.
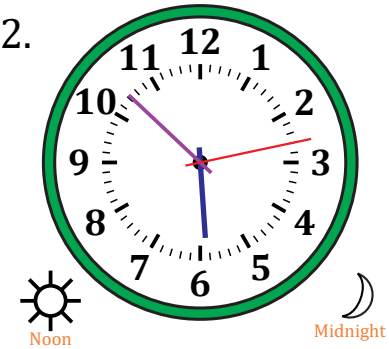

_____

3.
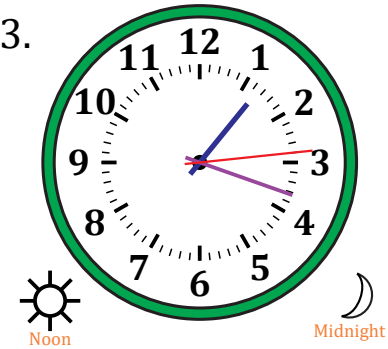

_____

4.
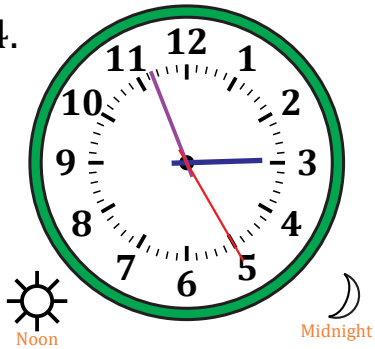

_____

5.
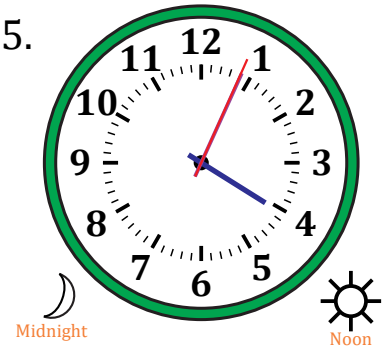

_____

6.
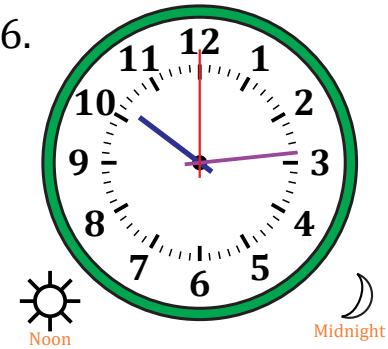

_____

7.
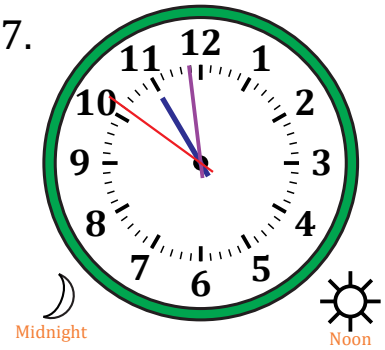

_____

8.
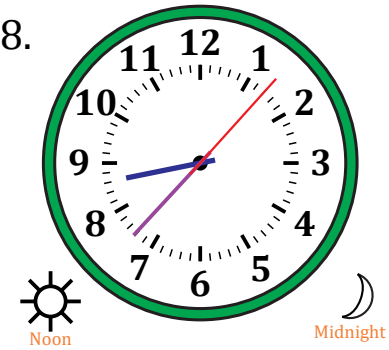

_____

9.
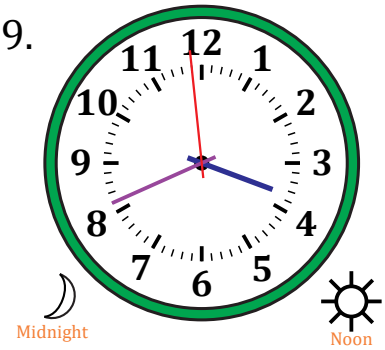

_____

10.
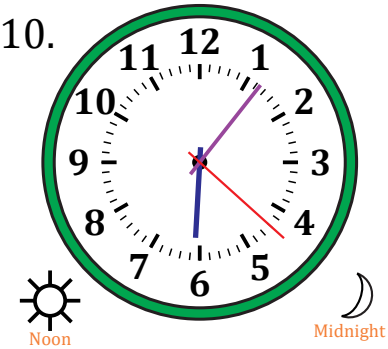

_____

11.
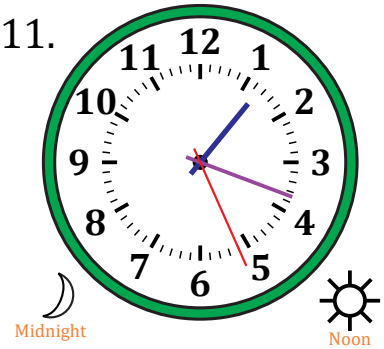

_____

12.
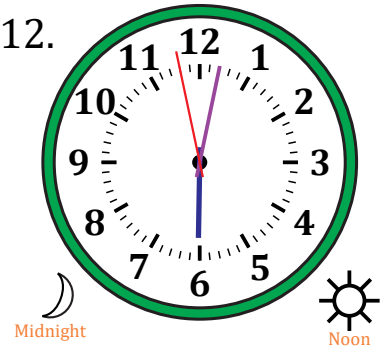

_____

Reading Time on Analog Clocks (B) Answers

Name: _____ Date: _____

Read each time and write it in the space under the clock.

1. 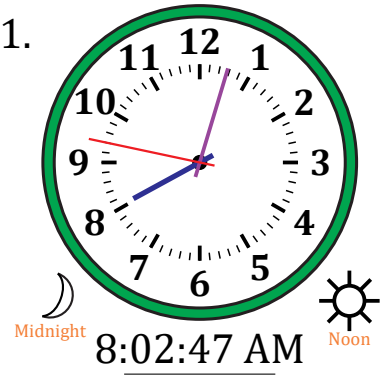

8:02:47 AM

2. 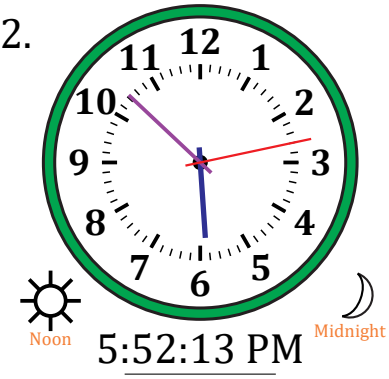

5:52:13 PM

3. 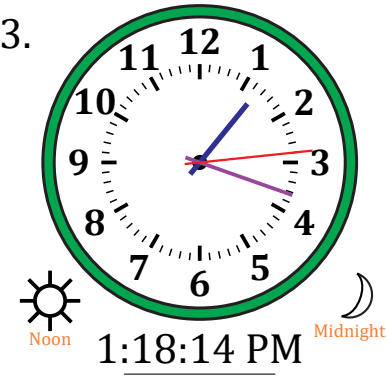

1:18:14 PM

4. 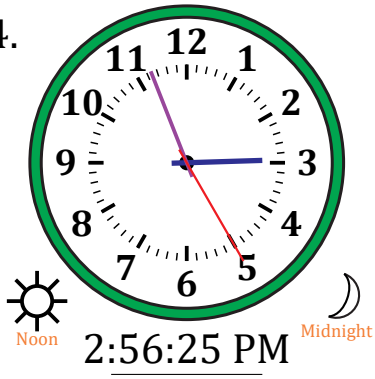

2:56:25 PM

5. 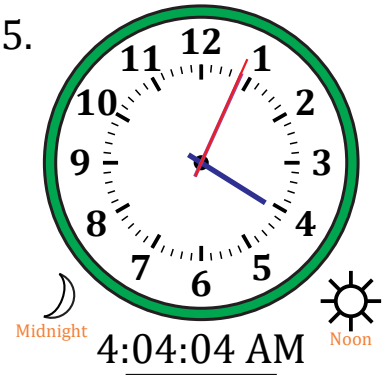

4:04:04 AM

6. 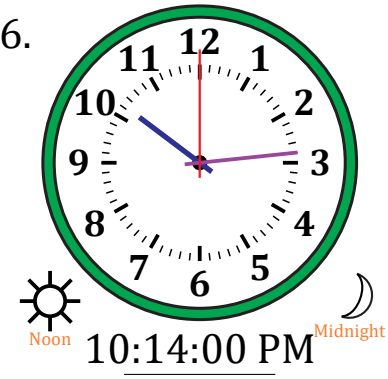

10:14:00 PM

7. 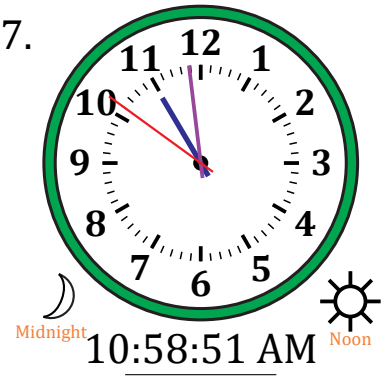

10:58:51 AM

8. 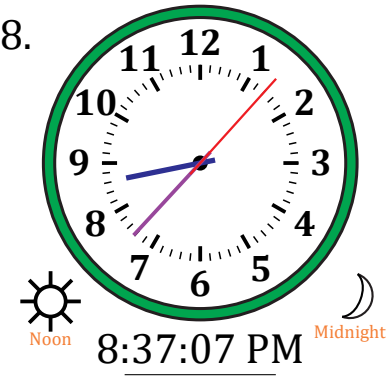

8:37:07 PM

9. 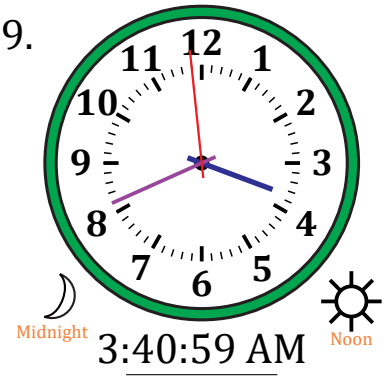

3:40:59 AM

10. 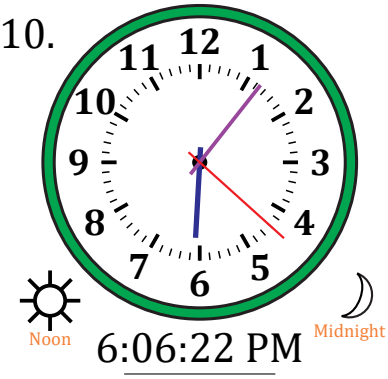

6:06:22 PM

11. 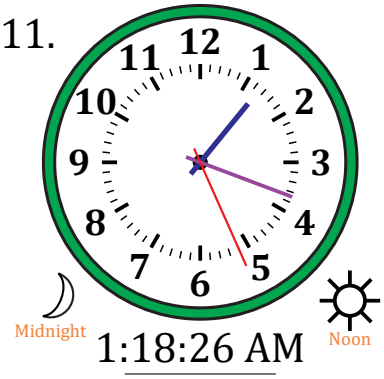

1:18:26 AM

12. 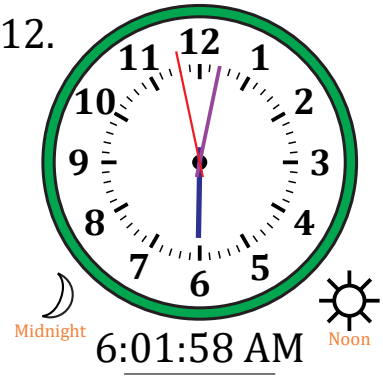

6:01:58 AM

Reading Time on Analog Clocks (C)

Name: _____ Date: _____

Read each time and write it in the space under the clock.

1.
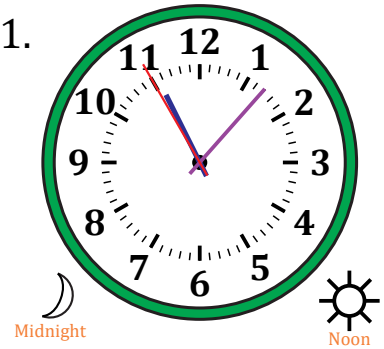

_____

2.
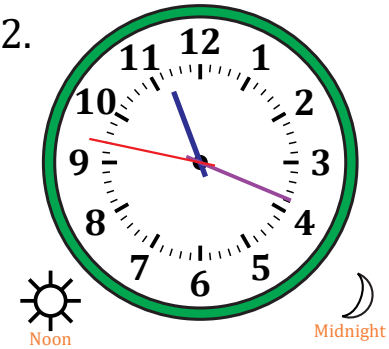

_____

3.
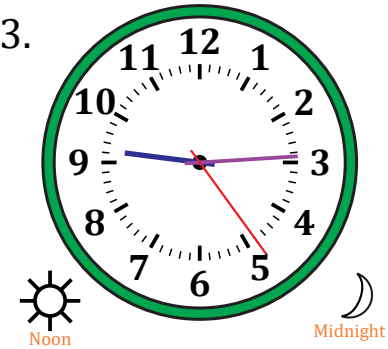

_____

4.
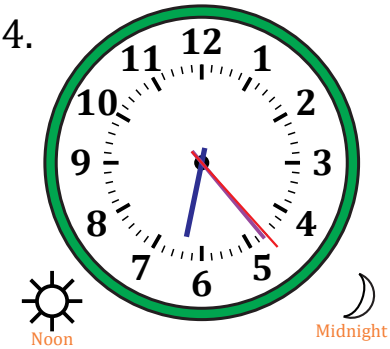

_____

5.
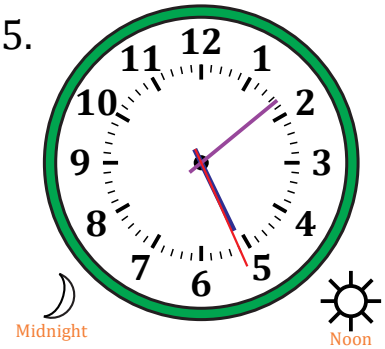

_____

6.
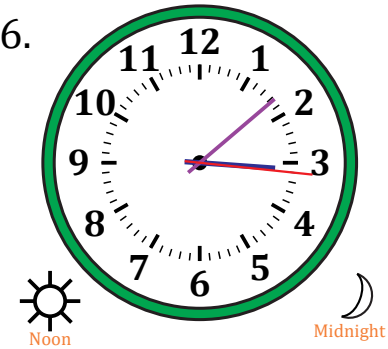

_____

7.
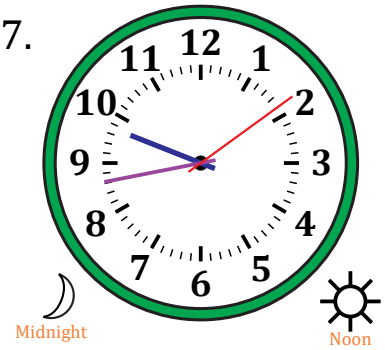

_____

8.
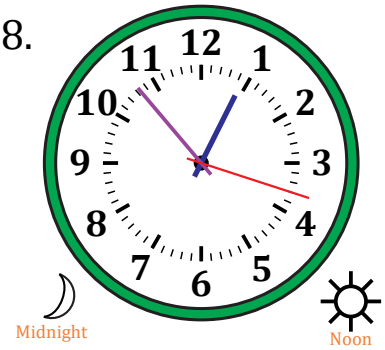

_____

9.
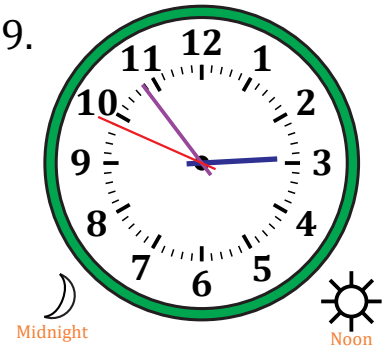

_____

10.
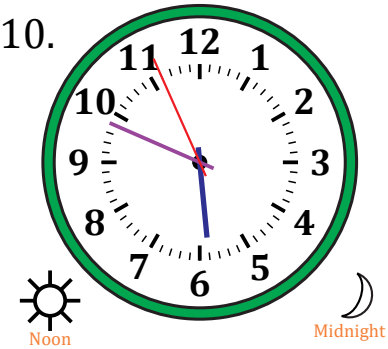

_____

11.
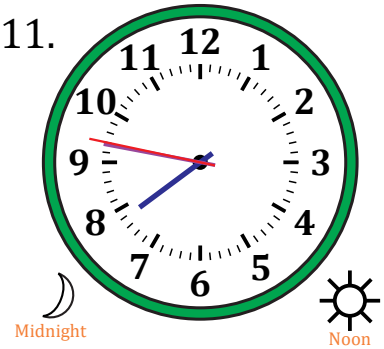

_____

12.
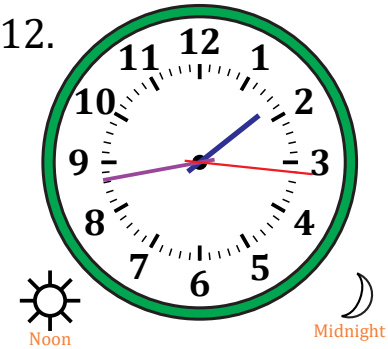

_____

Reading Time on Analog Clocks (C) Answers

Name: _____ Date: _____

Read each time and write it in the space under the clock.

1. 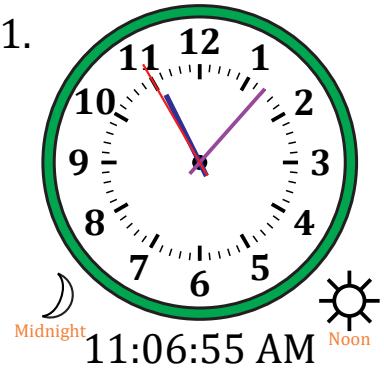

11:06:55 AM

2. 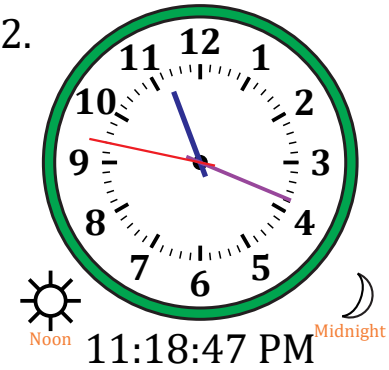

11:18:47 PM

3. 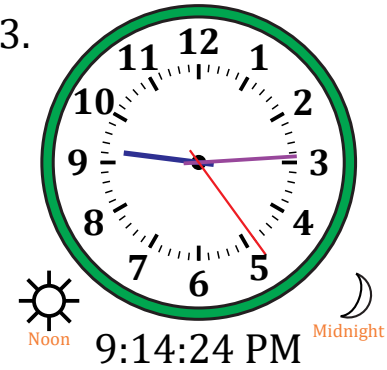

9:14:24 PM

4. 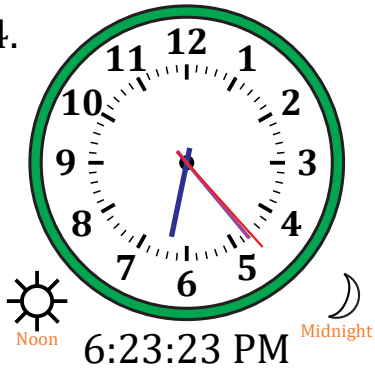

6:23:23 PM

5. 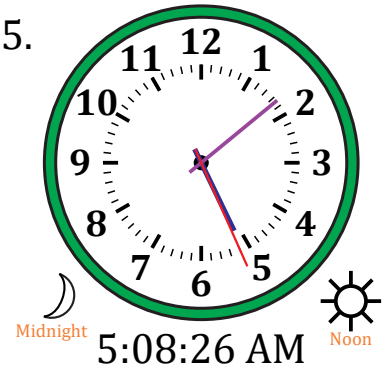

5:08:26 AM

6. 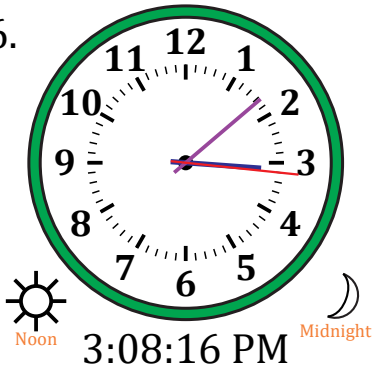

3:08:16 PM

7. 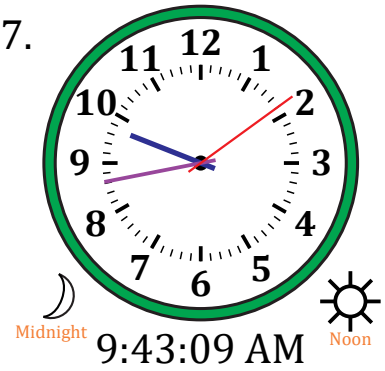

9:43:09 AM

8. 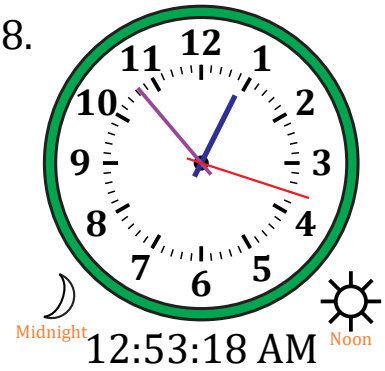

12:53:18 AM

9. 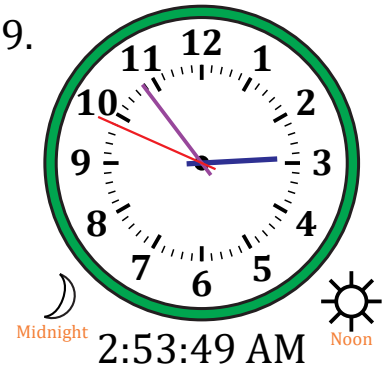

2:53:49 AM

10. 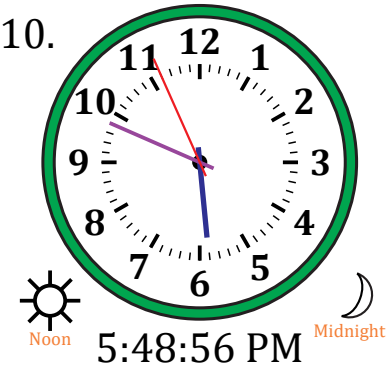

5:48:56 PM

11. 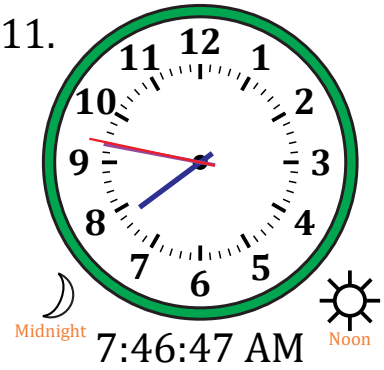

7:46:47 AM

12. 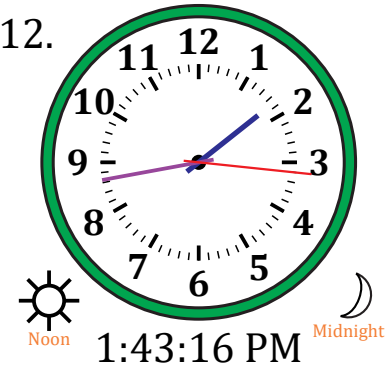

1:43:16 PM

Reading Time on Analog Clocks (D)

Name: _____ Date: _____

Read each time and write it in the space under the clock.

1.
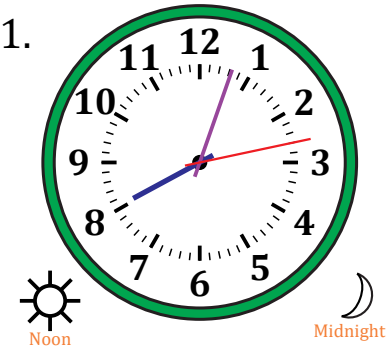

_____

2.
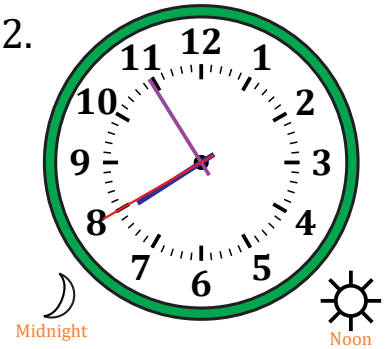

_____

3.
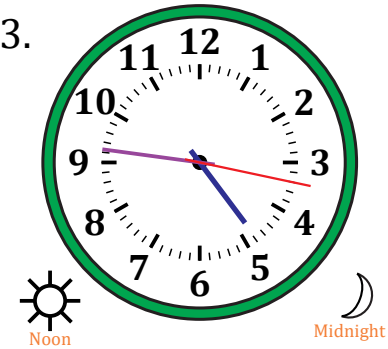

_____

4.
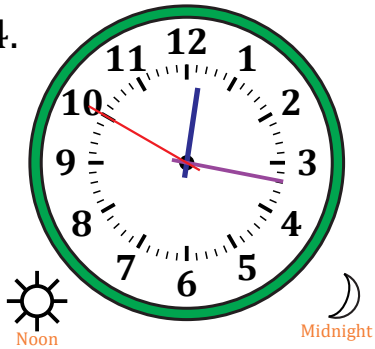

_____

5.
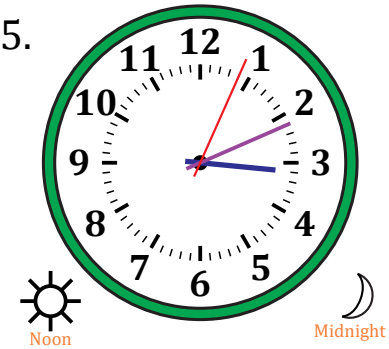

_____

6.
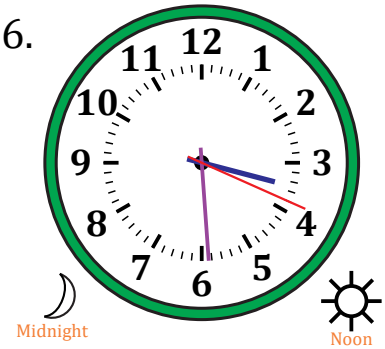

_____

7.
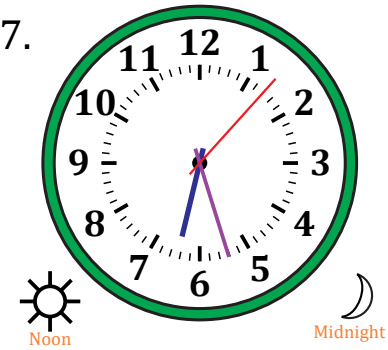

_____

8.
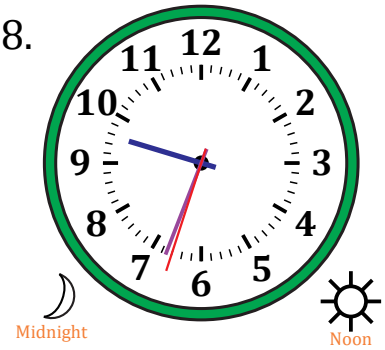

_____

9.
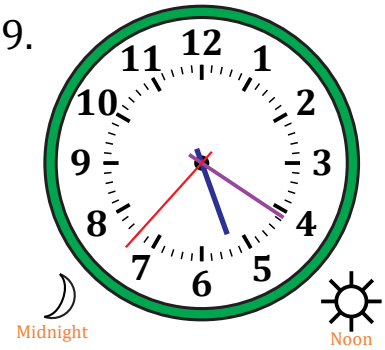

_____

10.
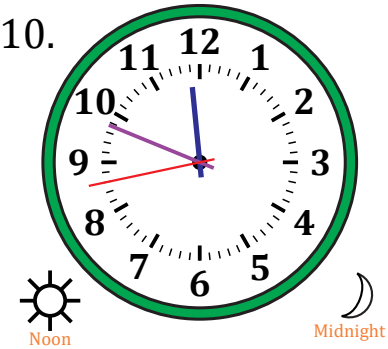

_____

11.
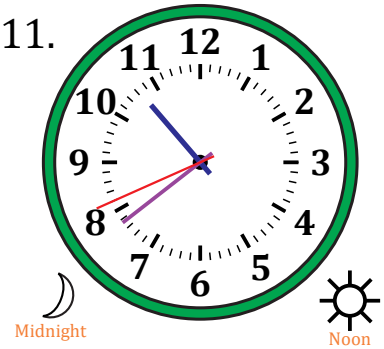

_____

12.
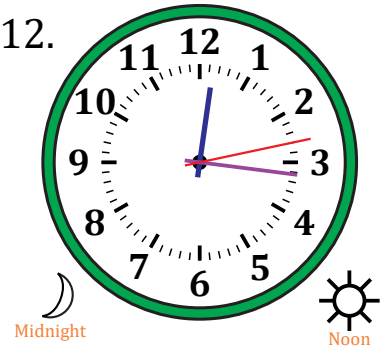

_____

Reading Time on Analog Clocks (D) Answers

Name: _____ Date: _____

Read each time and write it in the space under the clock.

1. 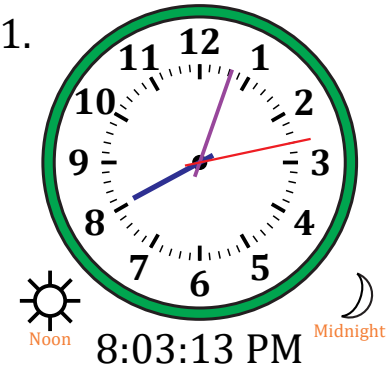

8:03:13 PM

2. 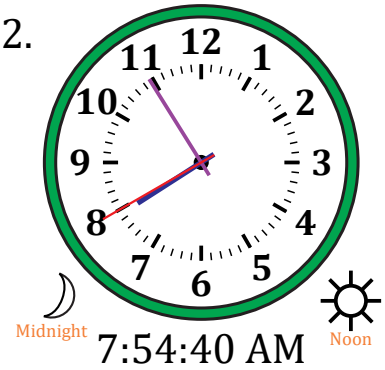

7:54:40 AM

3. 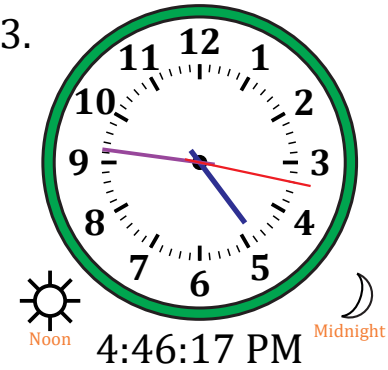

4:46:17 PM

4. 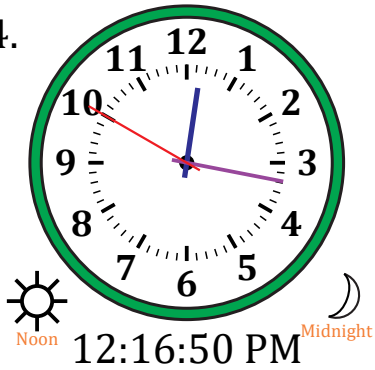

12:16:50 PM

5. 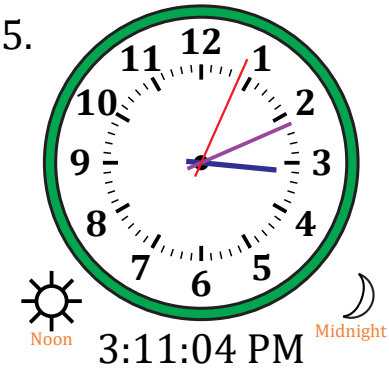

3:11:04 PM

6. 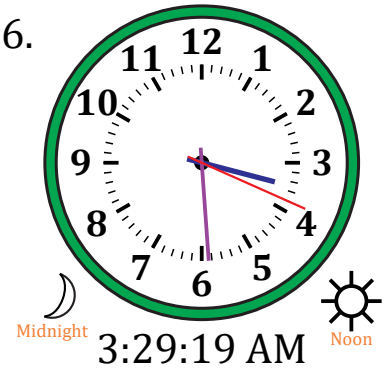

3:29:19 AM

7. 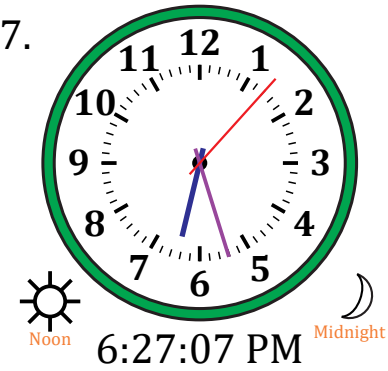

6:27:07 PM

8. 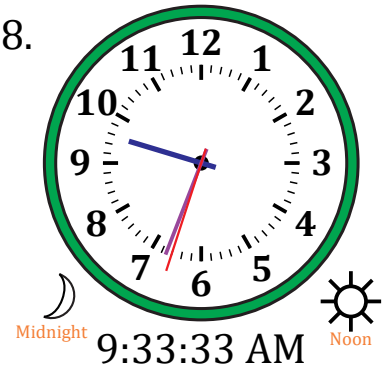

9:33:33 AM

9. 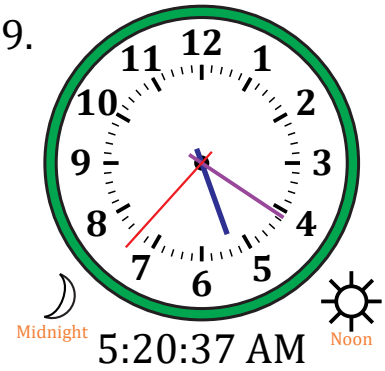

5:20:37 AM

10. 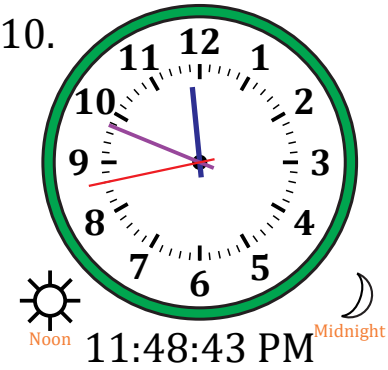

11:48:43 PM

11. 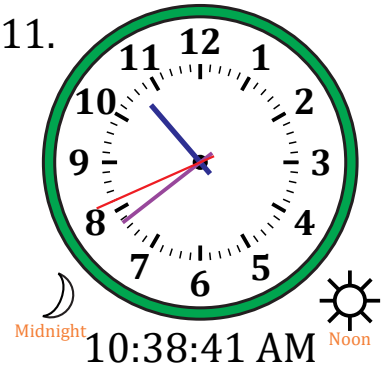

10:38:41 AM

12. 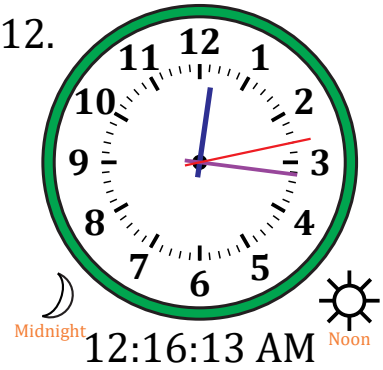

12:16:13 AM

Reading Time on Analog Clocks (E)

Name: _____ Date: _____

Read each time and write it in the space under the clock.

1.
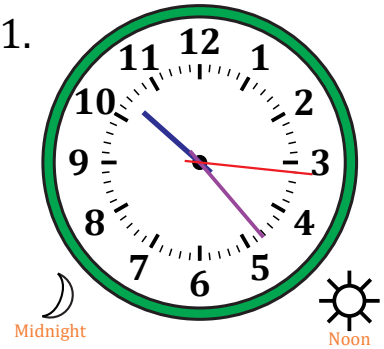

_____

2.
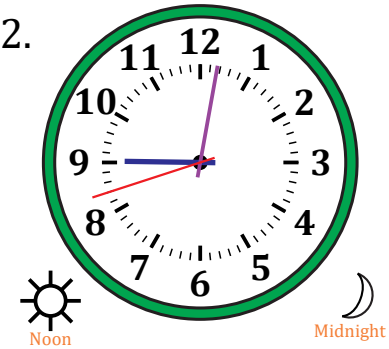

_____

3.
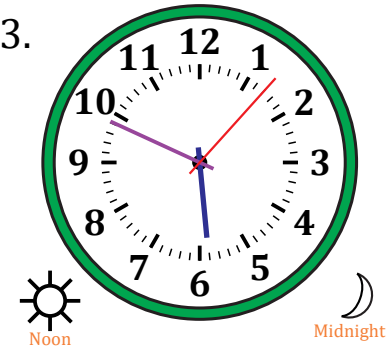

_____

4.
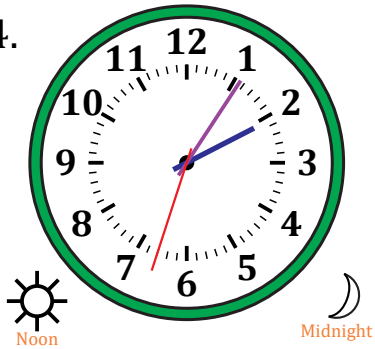

_____

5.
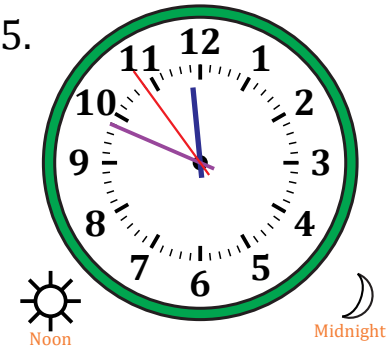

_____

6.
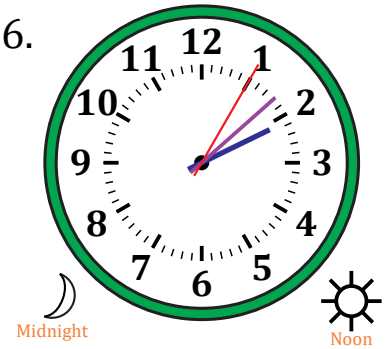

_____

7.
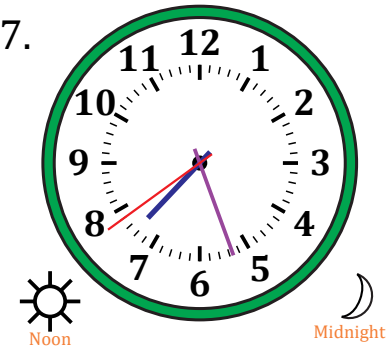

_____

8.
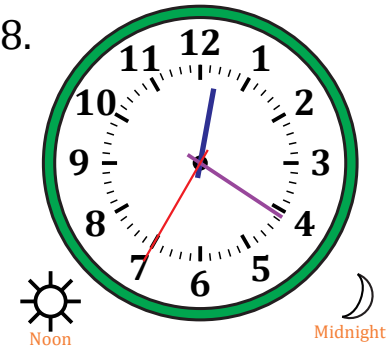

_____

9.
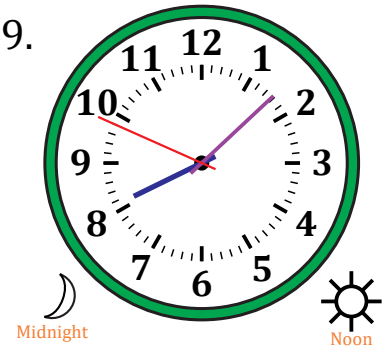

_____

10.
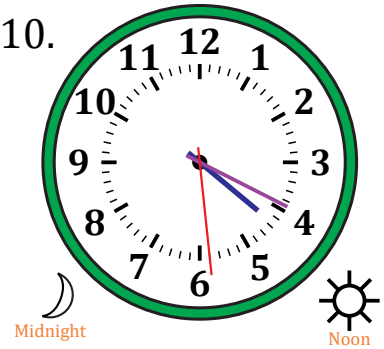

_____

11.
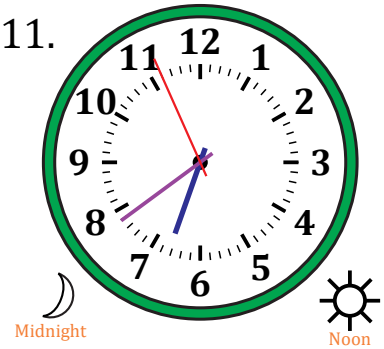

_____

12.
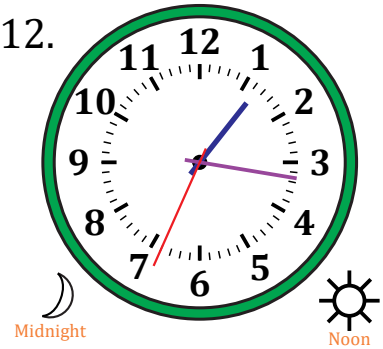

_____

Reading Time on Analog Clocks (E) Answers

Name: _____ Date: _____

Read each time and write it in the space under the clock.

1. 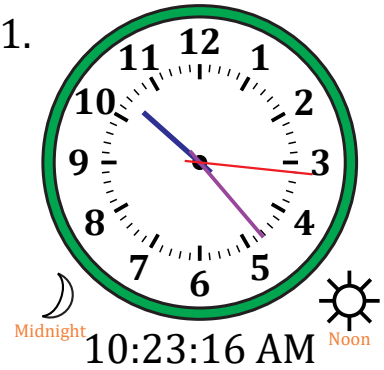

10:23:16 AM

2. 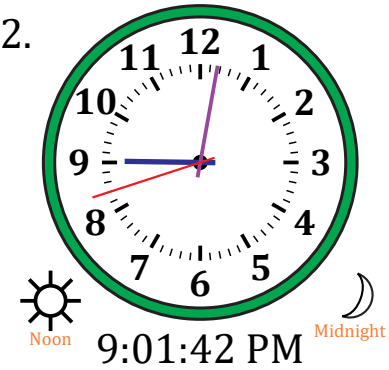

9:01:42 PM

3. 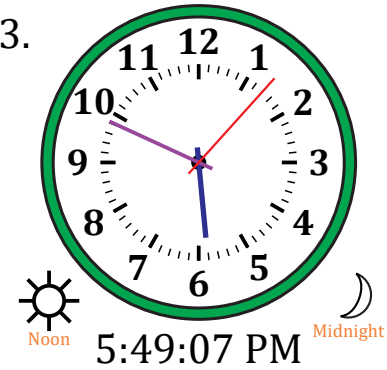

5:49:07 PM

4. 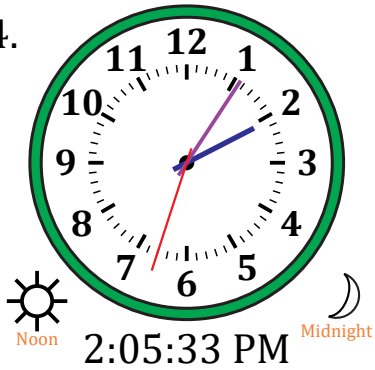

2:05:33 PM

5. 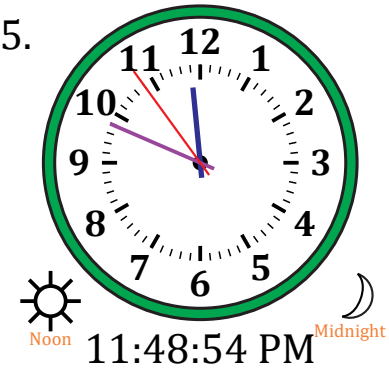

11:48:54 PM

6. 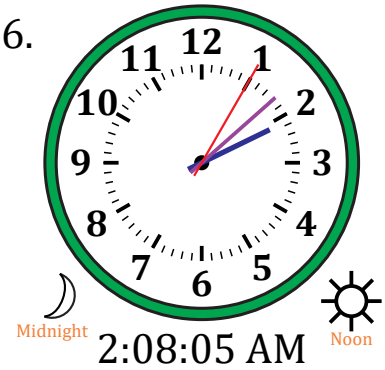

2:08:05 AM

7. 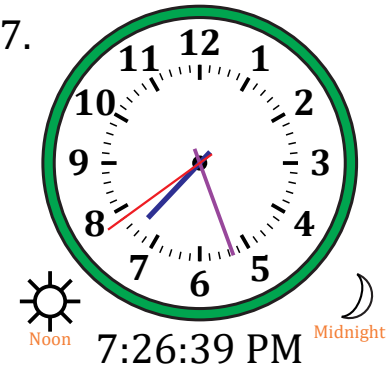

7:26:39 PM

8. 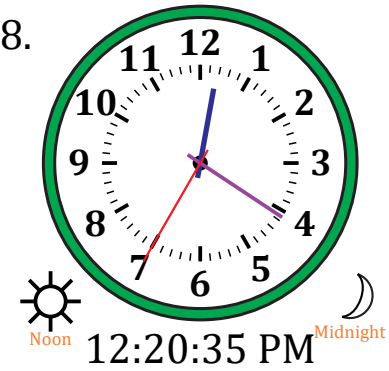

12:20:35 PM

9. 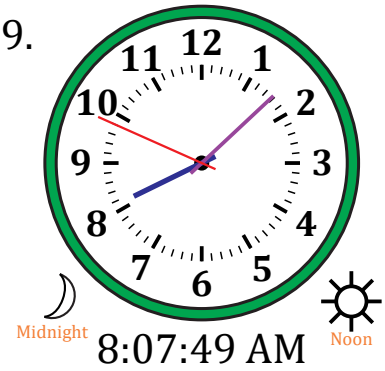

8:07:49 AM

10. 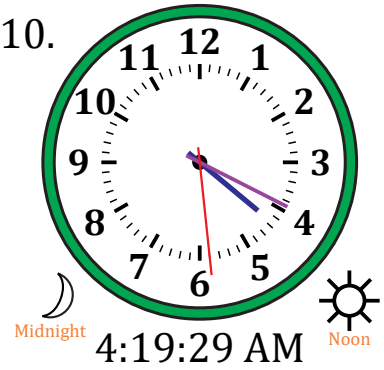

4:19:29 AM

11. 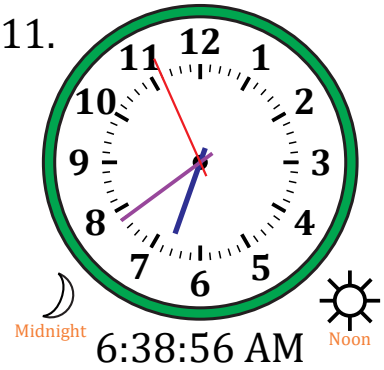

6:38:56 AM

12. 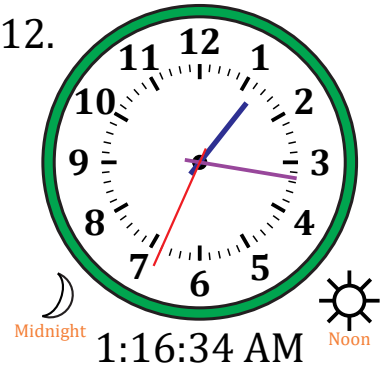

1:16:34 AM

Reading Time on Analog Clocks (F)

Name: _____ Date: _____

Read each time and write it in the space under the clock.

1.
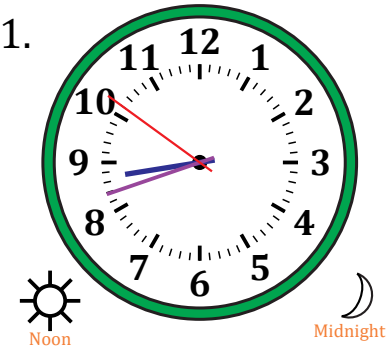

_____

2.
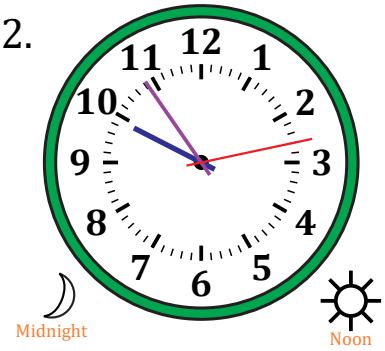

_____

3.
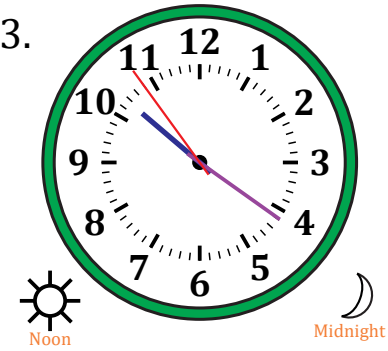

_____

4.
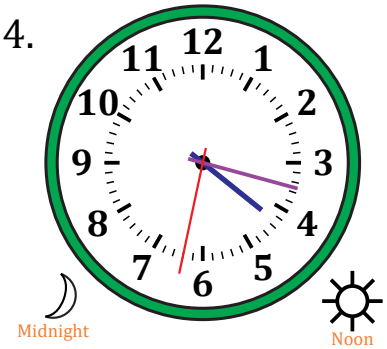

_____

5.
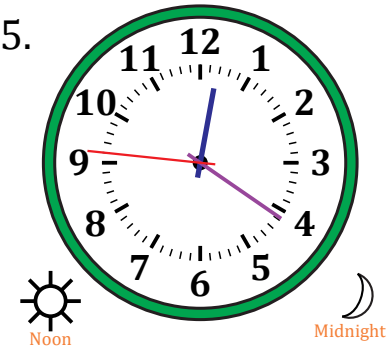

_____

6.
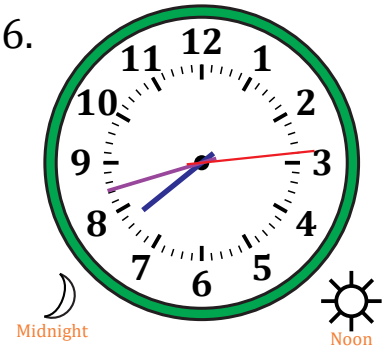

_____

7.
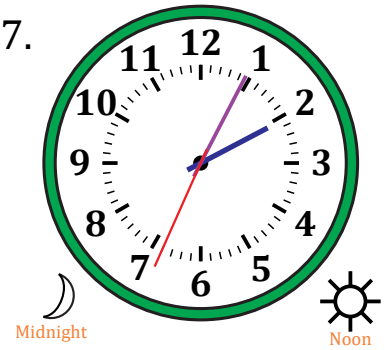

_____

8.
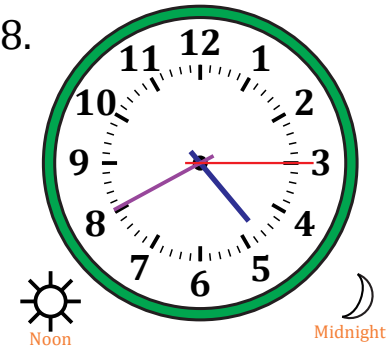

_____

9.
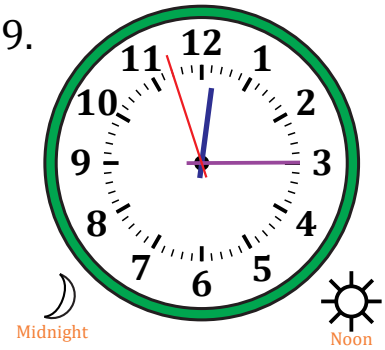

_____

10.
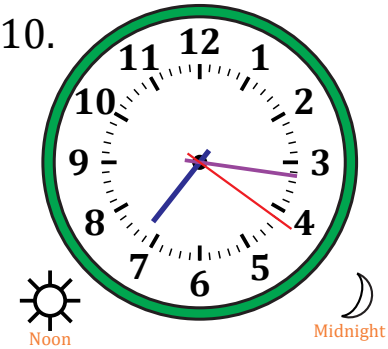

_____

11.
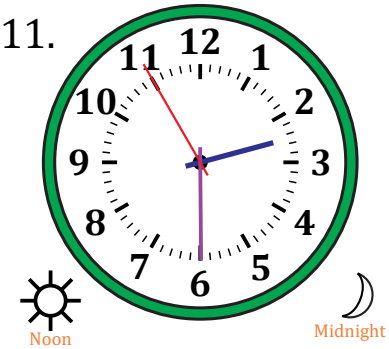

_____

12.
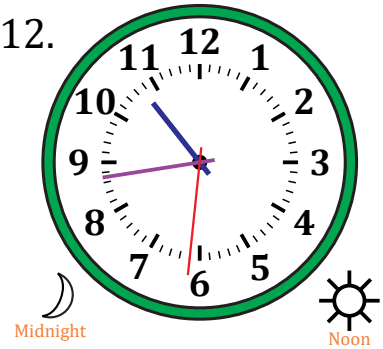

_____

Reading Time on Analog Clocks (F) Answers

Name: _____ Date: _____

Read each time and write it in the space under the clock.

1. 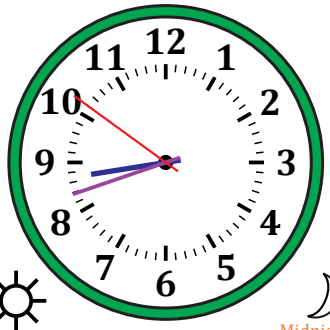

8:41:51 PM

2. 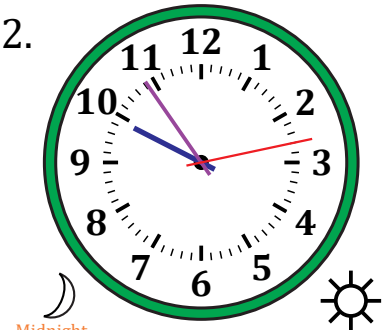

9:54:13 AM

3. 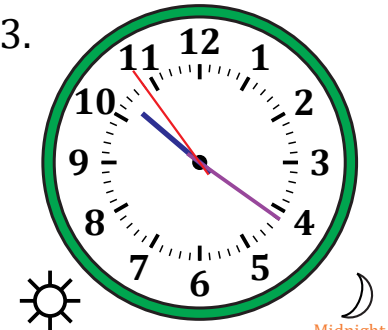

10:20:54 PM

4. 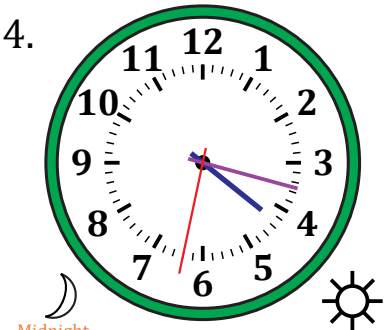

4:17:32 AM

5. 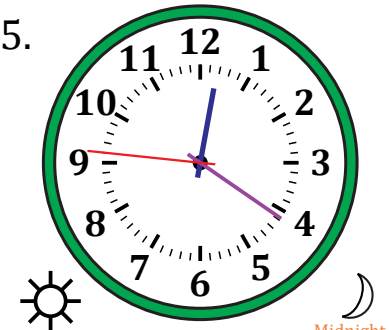

12:20:46 PM

6. 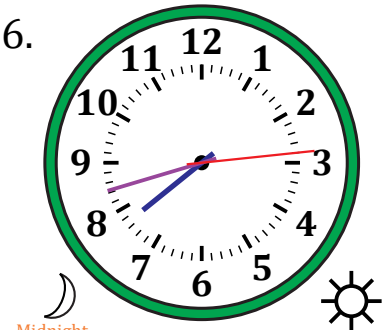

7:42:14 AM

7. 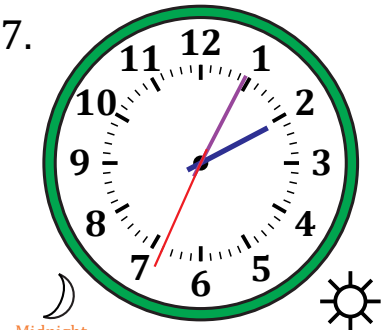

2:04:34 AM

8. 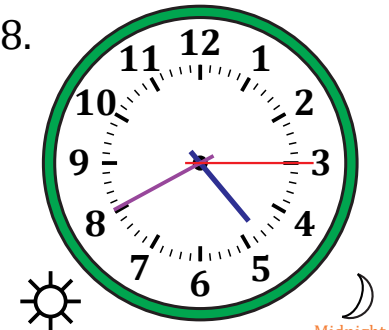

4:40:15 PM

9. 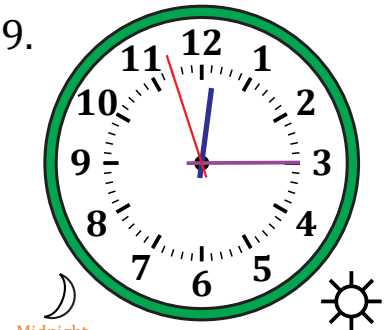

12:14:57 AM

10. 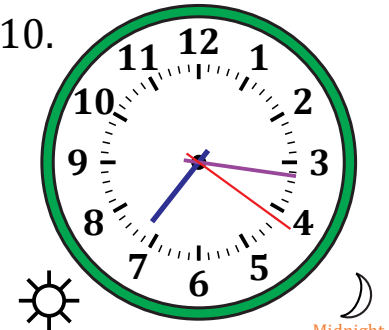

7:16:21 PM

11. 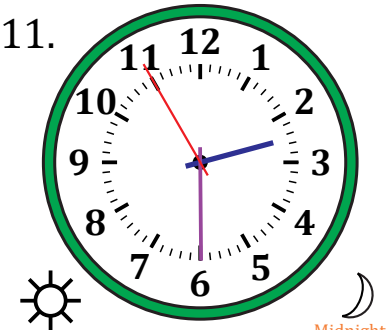

2:29:55 PM

12. 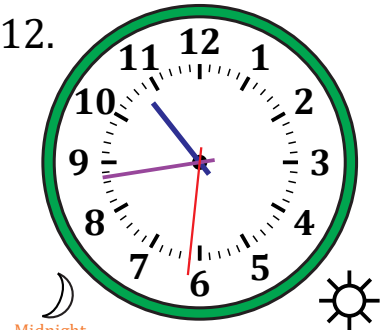

10:43:31 AM

Reading Time on Analog Clocks (G)

Name: _____ Date: _____

Read each time and write it in the space under the clock.

1.
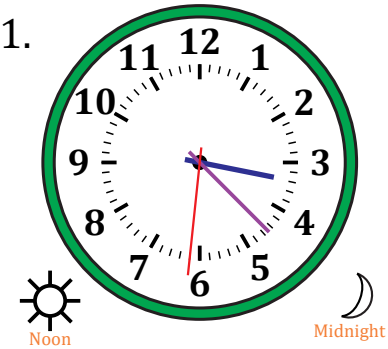

_____

2.
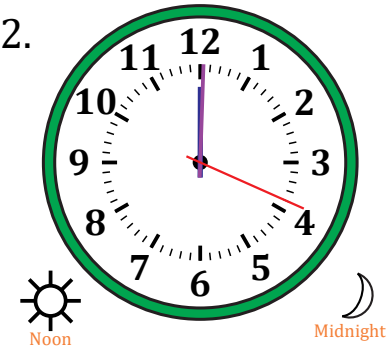

_____

3.
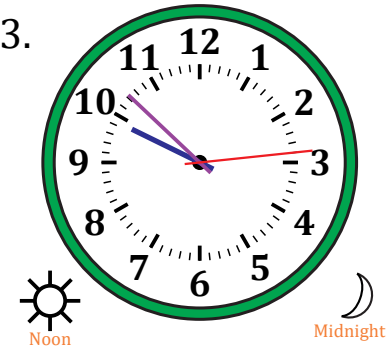

_____

4.
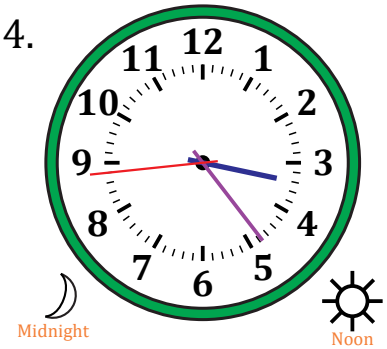

_____

5.
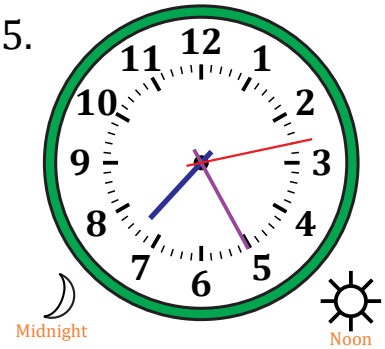

_____

6.
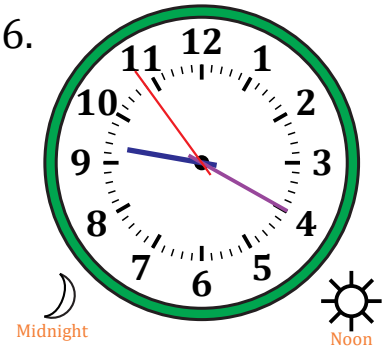

_____

7.
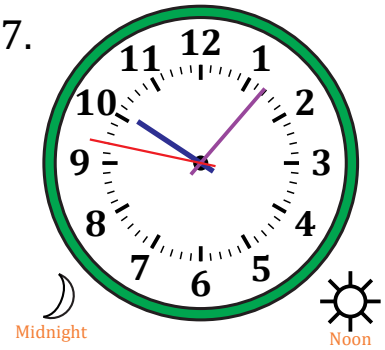

_____

8.
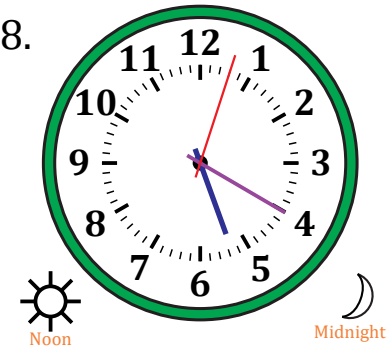

_____

9.
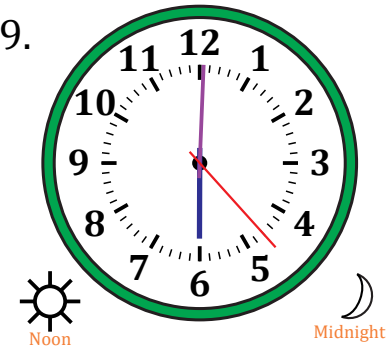

_____

10.
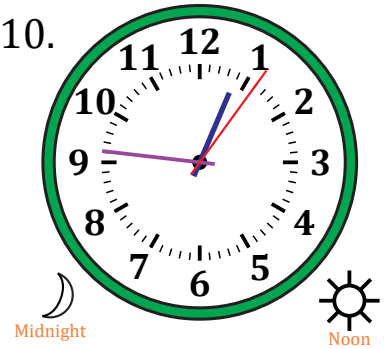

_____

11.
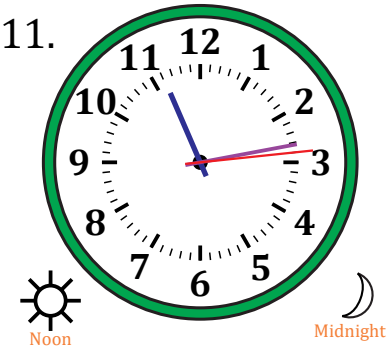

_____

12.
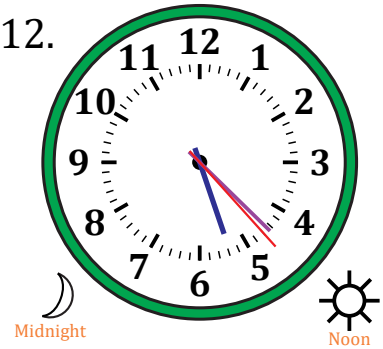

_____

Reading Time on Analog Clocks (G) Answers

Name: _____ Date: _____

Read each time and write it in the space under the clock.

1. 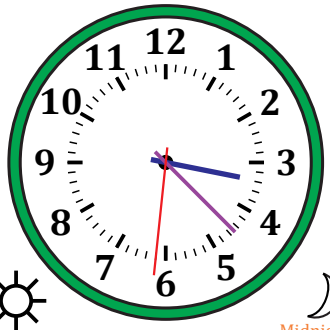

3:22:31 PM

2. 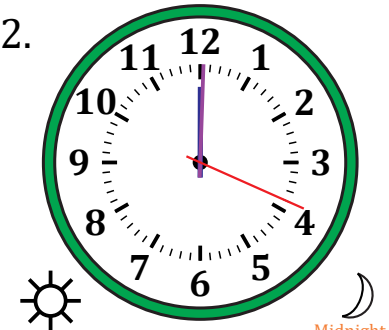

12:00:19 PM

3. 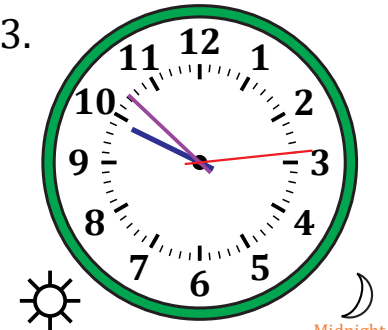

9:52:14 PM

4. 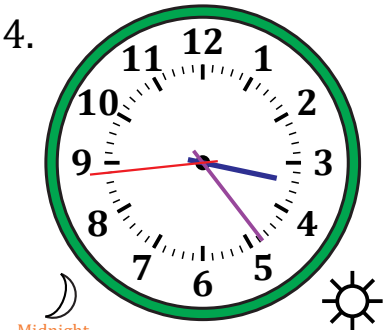

3:23:44 AM

5. 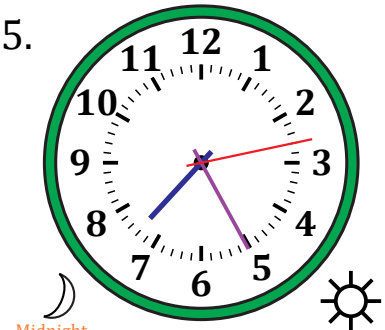

7:25:13 AM

6. 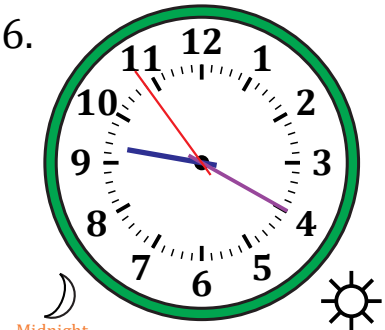

9:19:54 AM

7. 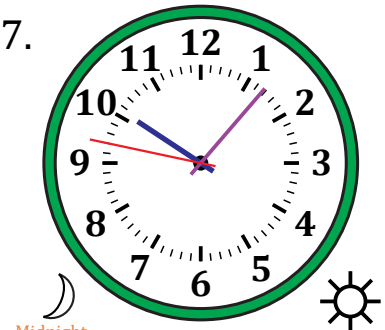

10:06:47 AM

8. 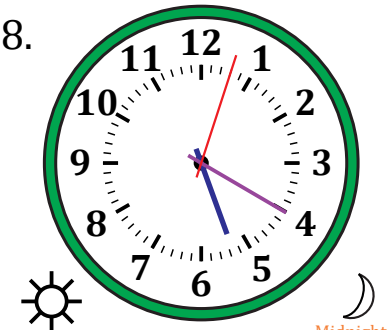

5:20:03 PM

9. 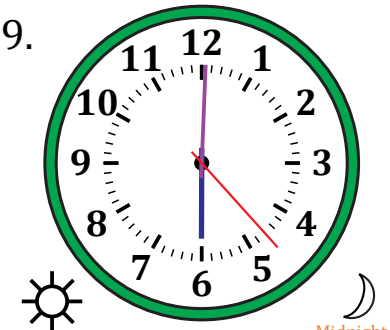

6:00:23 PM

10. 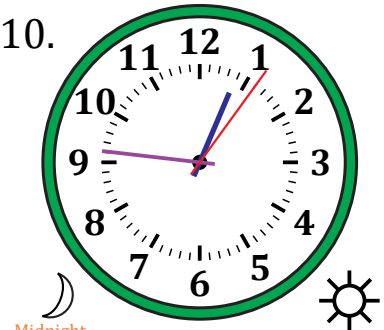

12:46:06 AM

11. 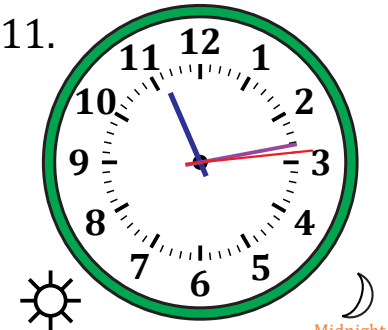

11:13:14 PM

12. 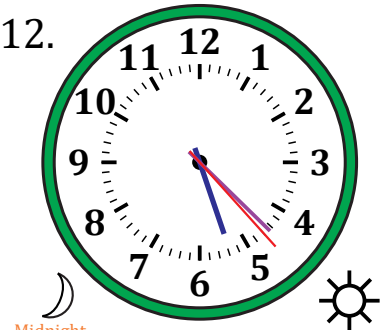

5:22:23 AM

Reading Time on Analog Clocks (H)

Name: _____ Date: _____

Read each time and write it in the space under the clock.

1.
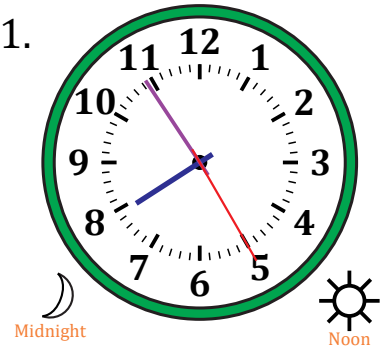

_____

2.
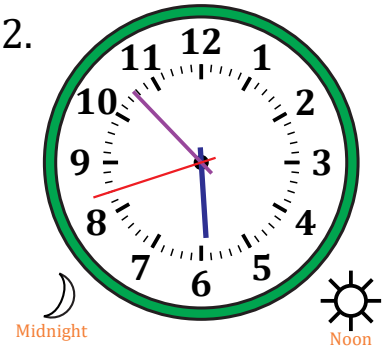

_____

3.
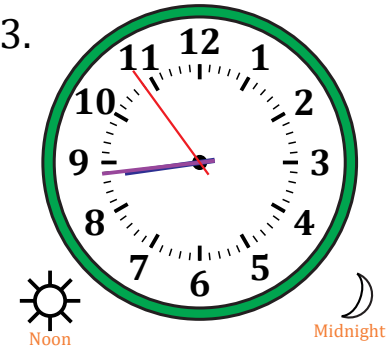

_____

4.
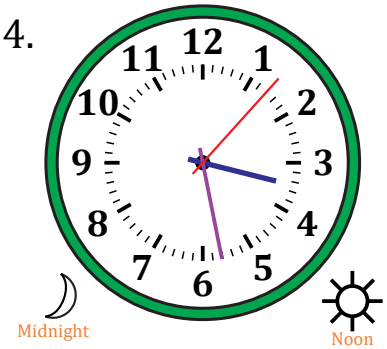

_____

5.
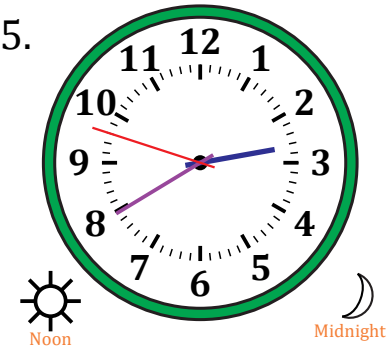

_____

6.
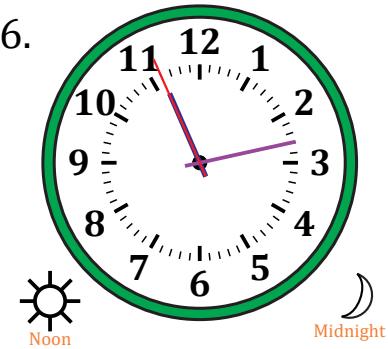

_____

7.
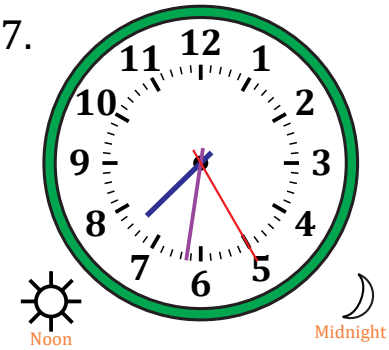

_____

8.
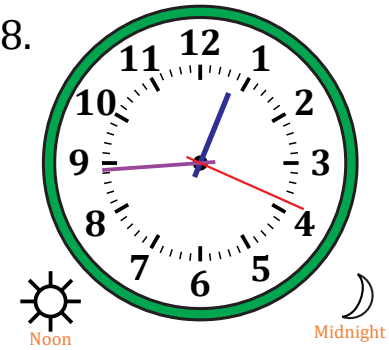

_____

9.
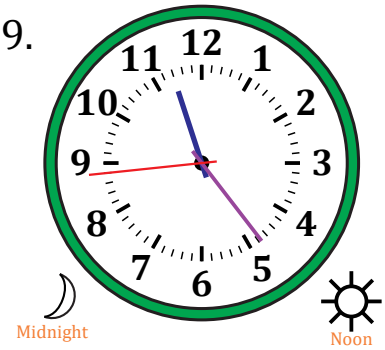

_____

10.
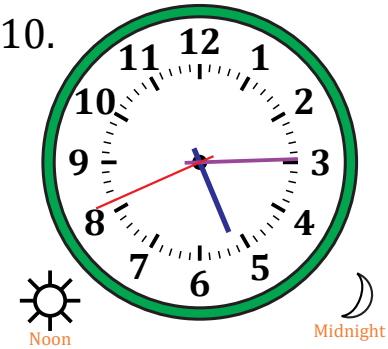

_____

11.
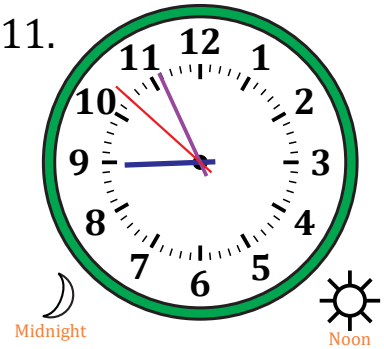

_____

12.
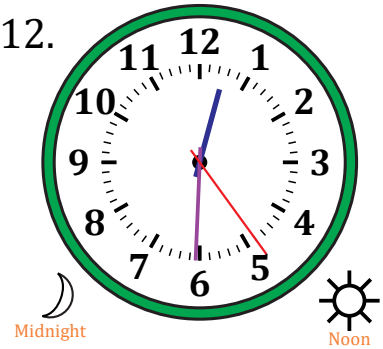

_____

Reading Time on Analog Clocks (H) Answers

Name: _____ Date: _____

Read each time and write it in the space under the clock.

1. 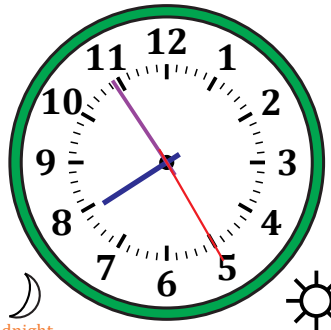

7:54:25 AM

2. 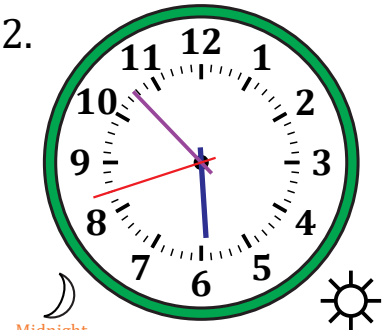

5:52:42 AM

3. 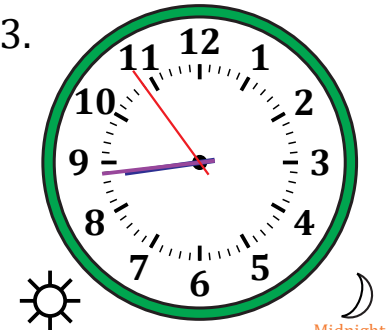

8:43:54 PM

4. 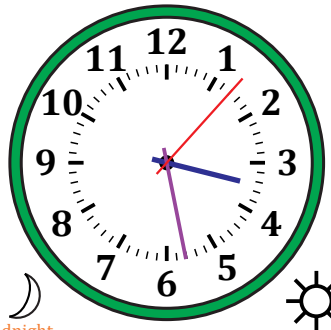

3:28:07 AM

5. 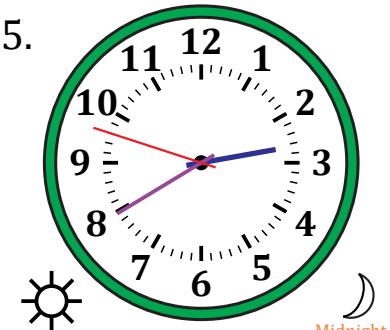

2:39:48 PM

6. 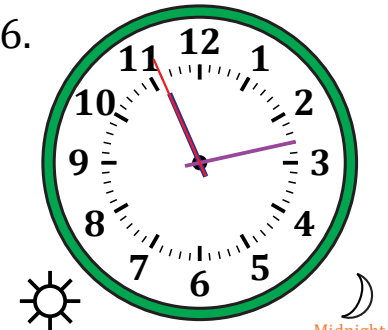

11:12:56 PM

7. 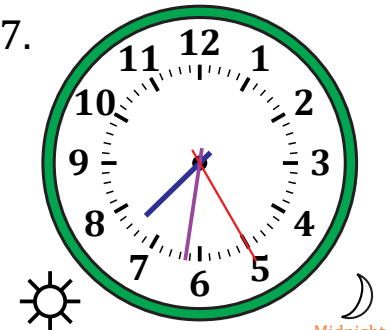

7:31:25 PM

8. 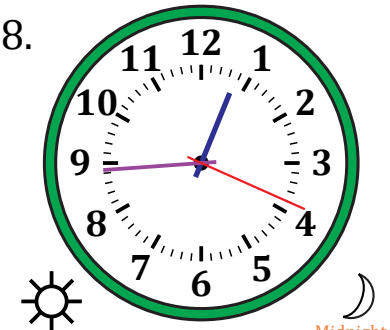

12:44:19 PM

9. 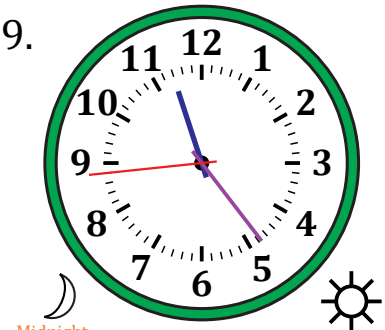

11:23:44 AM

10. 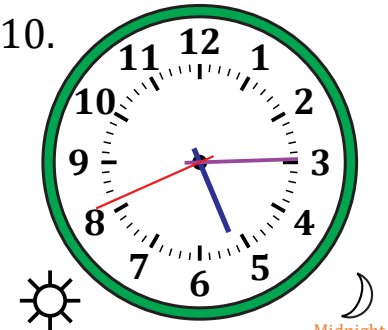

5:14:41 PM

11. 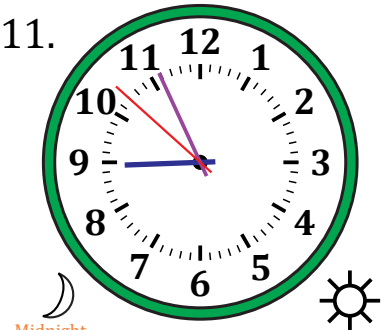

8:55:52 AM

12. 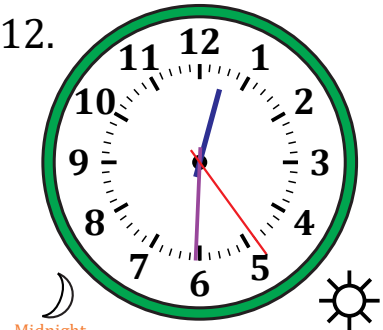

12:30:24 AM

Reading Time on Analog Clocks (I)

Name: _____ Date: _____

Read each time and write it in the space under the clock.

1.
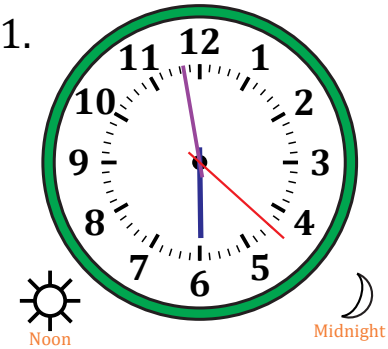

_____

2.
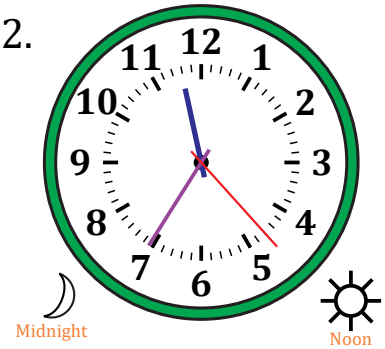

_____

3.
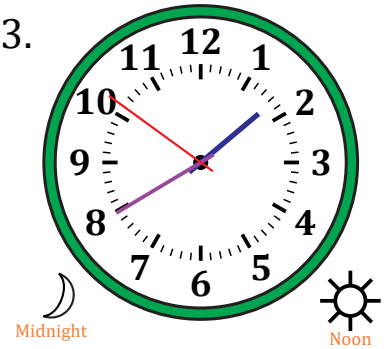

_____

4.
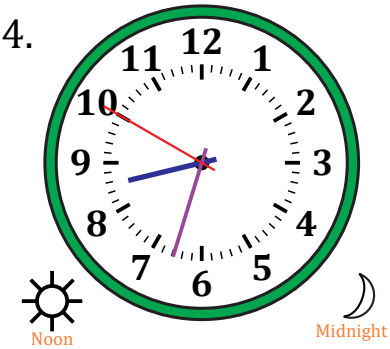

_____

5.
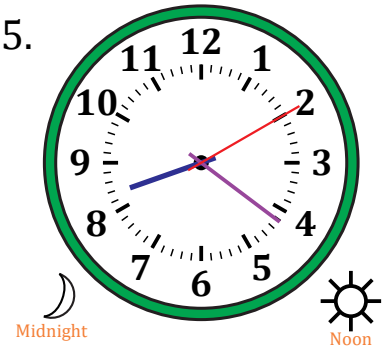

_____

6.
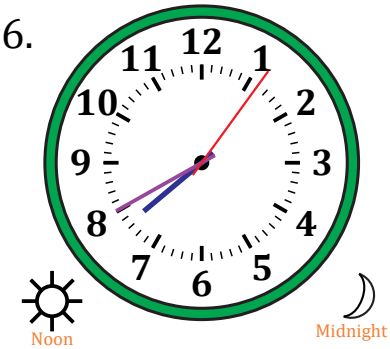

_____

7.
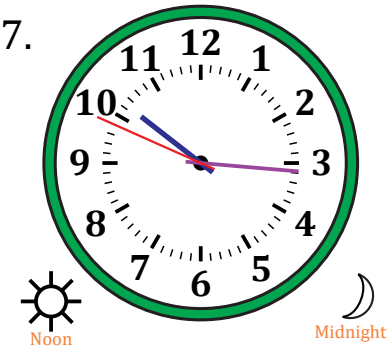

_____

8.
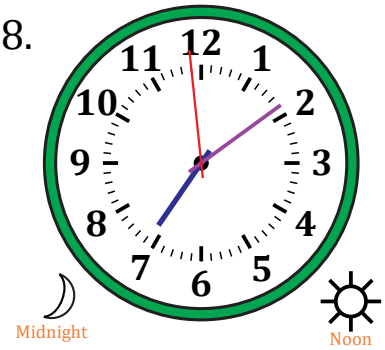

_____

9.
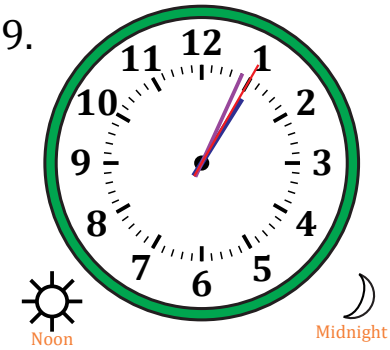

_____

10.
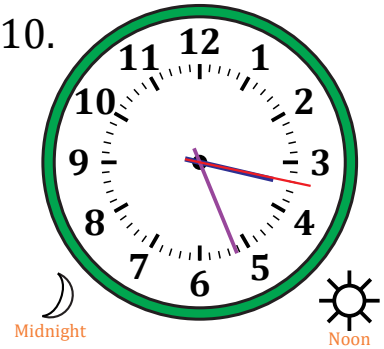

_____

11.
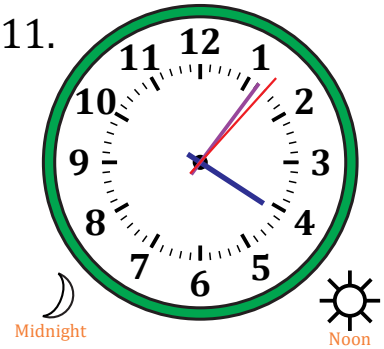

_____

12.
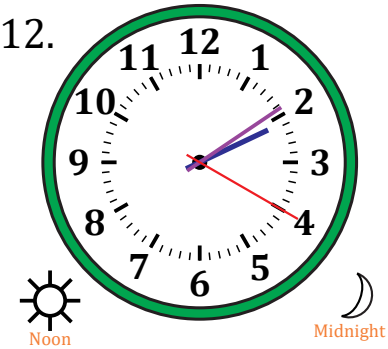

_____

Reading Time on Analog Clocks (I) Answers

Name: _____ Date: _____

Read each time and write it in the space under the clock.

1. 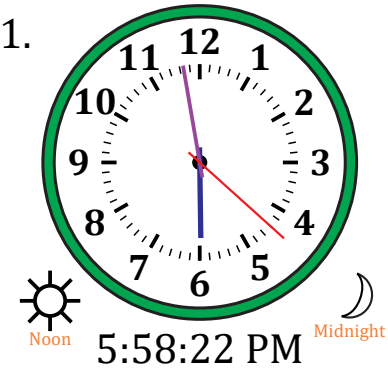

5:58:22 PM

2. 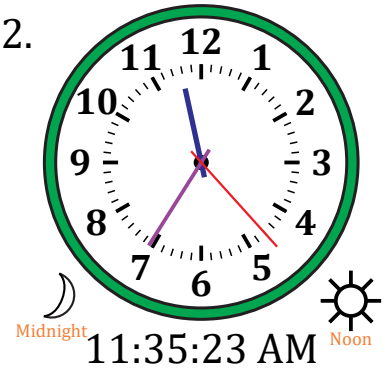

11:35:23 AM

3. 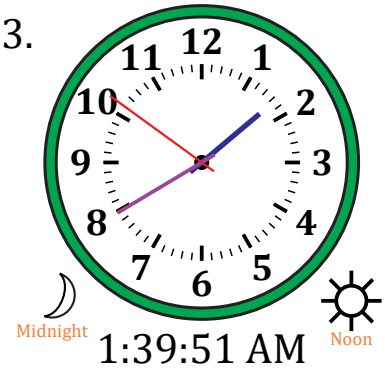

1:39:51 AM

4. 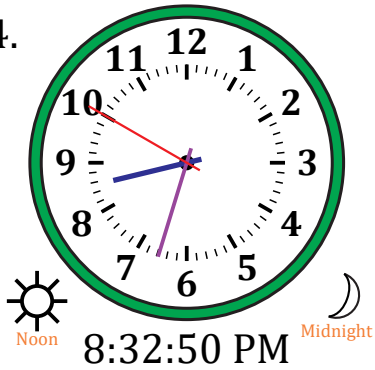

8:32:50 PM

5. 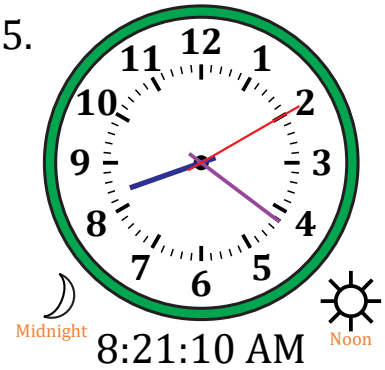

8:21:10 AM

6. 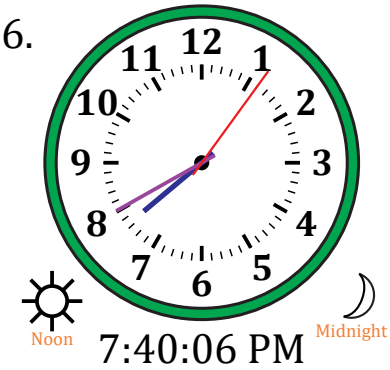

7:40:06 PM

7. 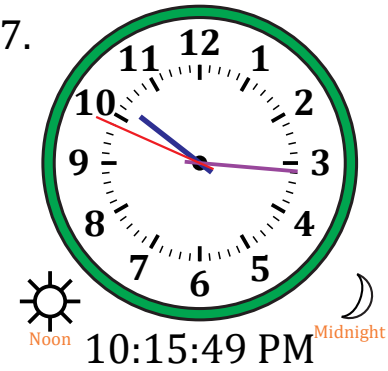

10:15:49 PM

8. 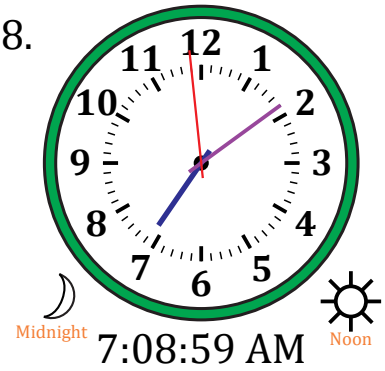

7:08:59 AM

9. 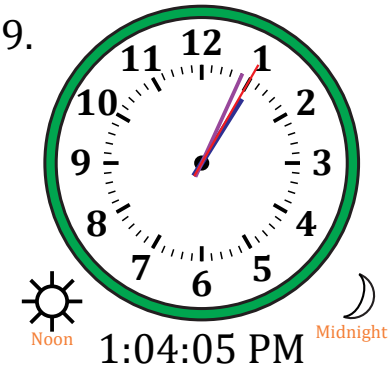

1:04:05 PM

10. 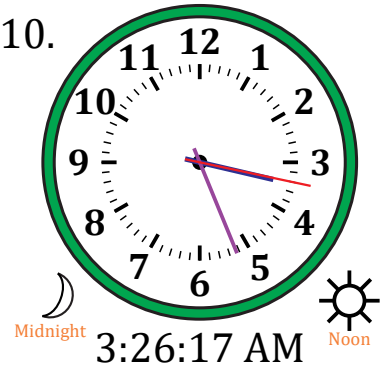

3:26:17 AM

11. 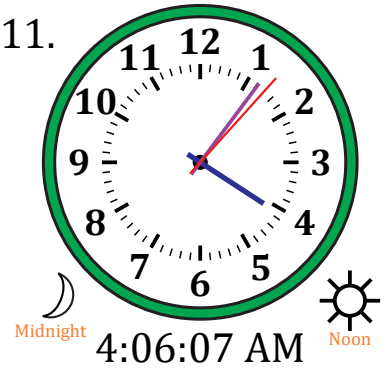

4:06:07 AM

12. 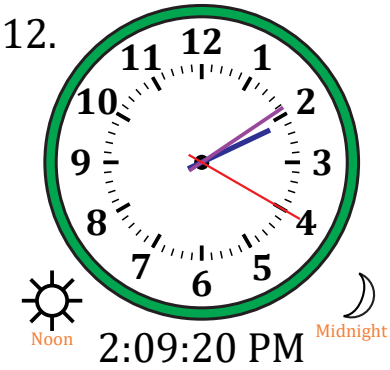

2:09:20 PM

Reading Time on Analog Clocks (J)

Name: _____ Date: _____

Read each time and write it in the space under the clock.

1.
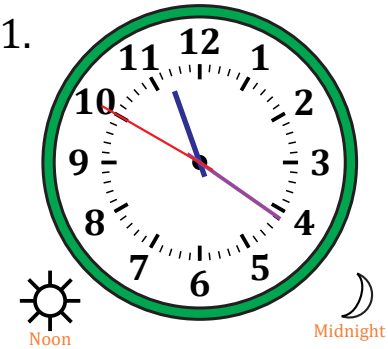

_____

2.
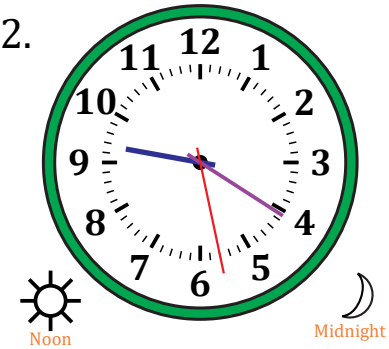

_____

3.
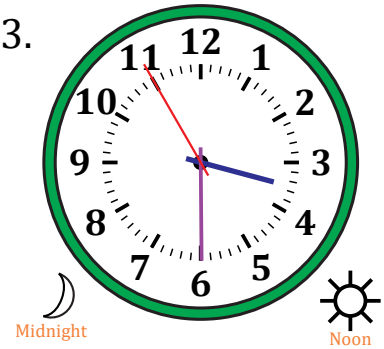

_____

4.
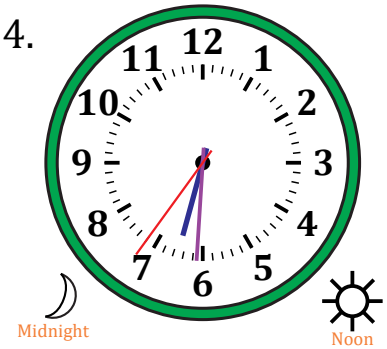

_____

5.
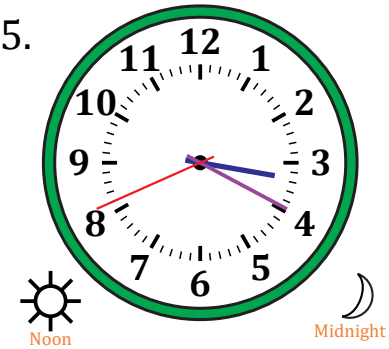

_____

6.
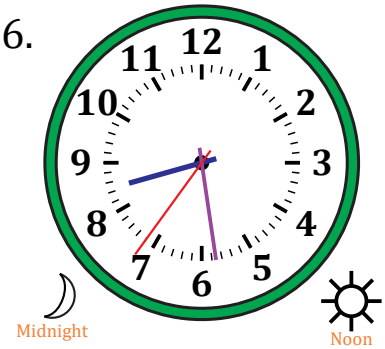

_____

7.
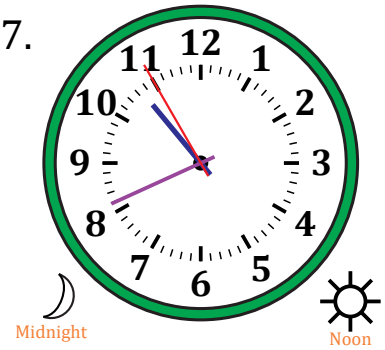

_____

8.
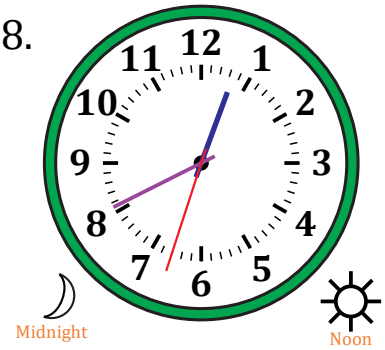

_____

9.
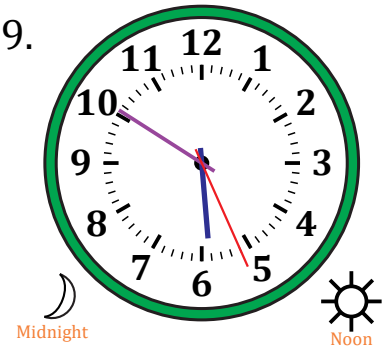

_____

10.
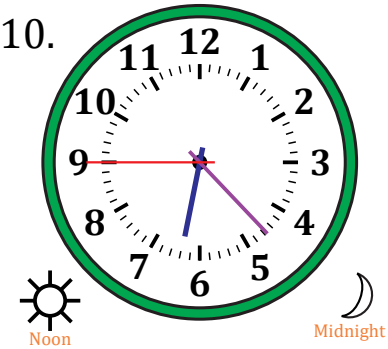

_____

11.
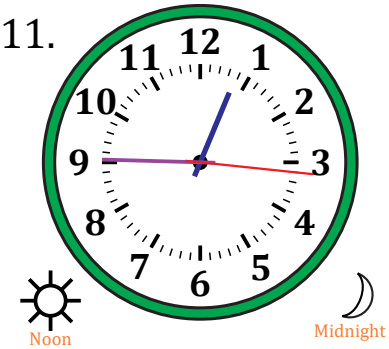

_____

12.
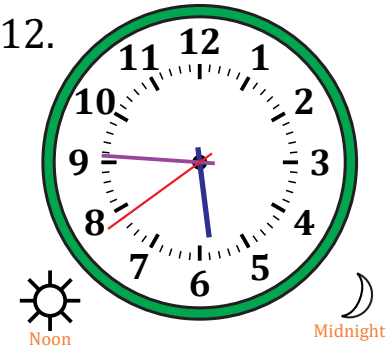

_____

Reading Time on Analog Clocks (J) Answers

Name: _____ Date: _____

Read each time and write it in the space under the clock.

1. 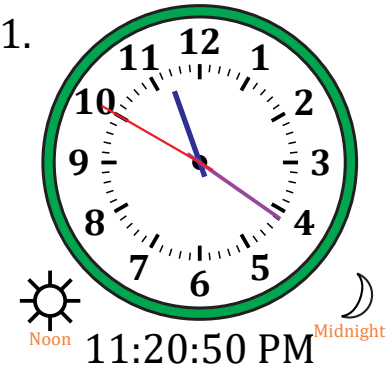

11:20:50 PM

2. 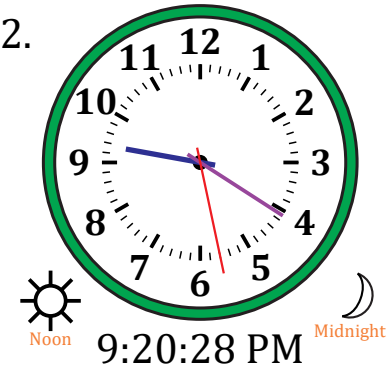

9:20:28 PM

3. 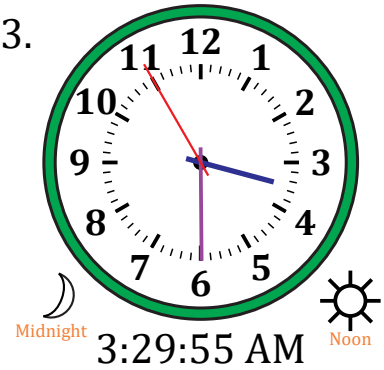

3:29:55 AM

4. 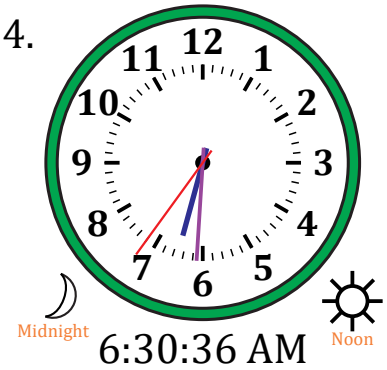

6:30:36 AM

5. 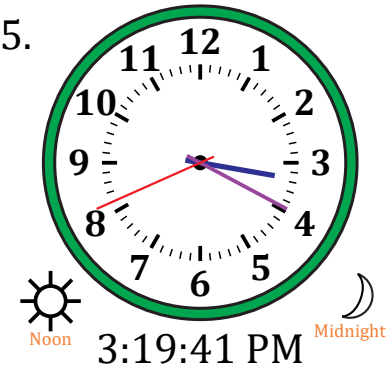

3:19:41 PM

6. 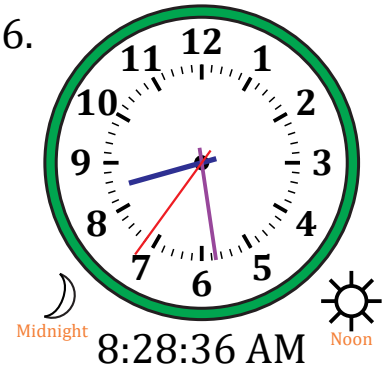

8:28:36 AM

7. 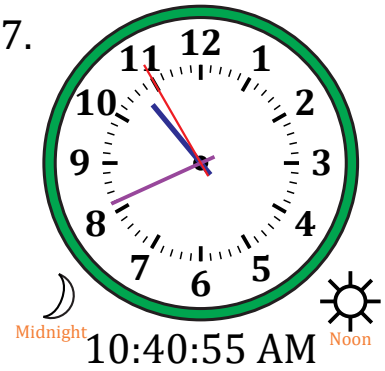

10:40:55 AM

8. 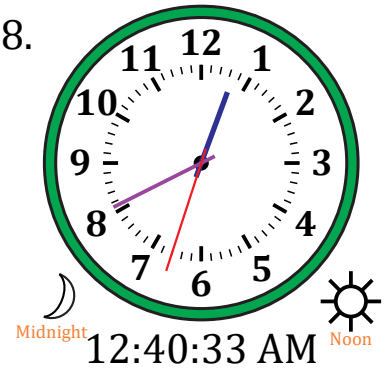

12:40:33 AM

9. 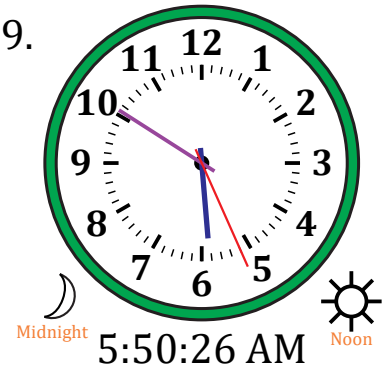

5:50:26 AM

10. 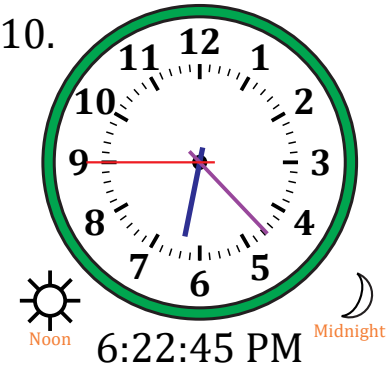

6:22:45 PM

11. 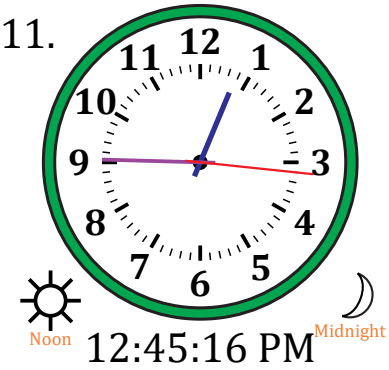

12:45:16 PM

12. 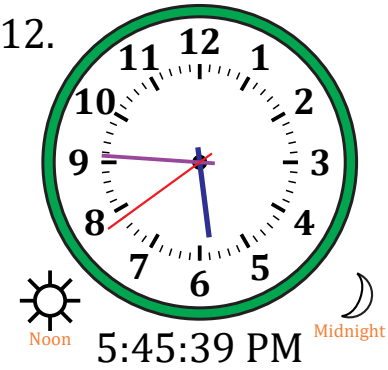

5:45:39 PM