

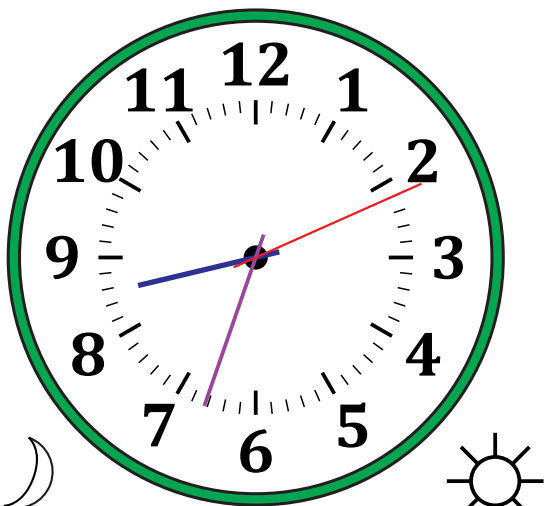
Reading Time on Analog Clocks (I)

Name: _____


Date: _____

Read each time and write it in the space under the clock.


1.




2.



3.



4.




Reading Time on Analog Clocks (I) Answers

Name: _____

Date: _____

Read each time and write it in the space under the clock.

1.

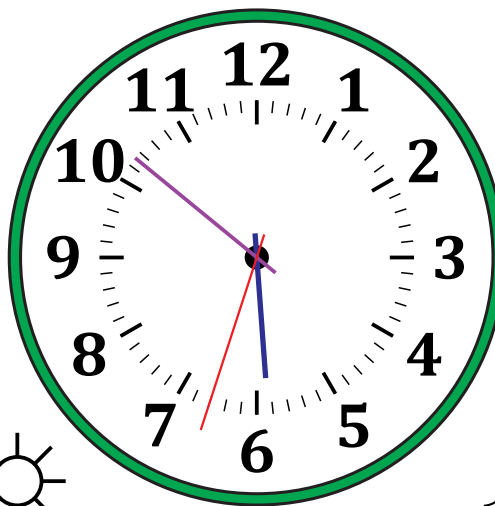


Midnight

8:33:11 AM

Noon

2.


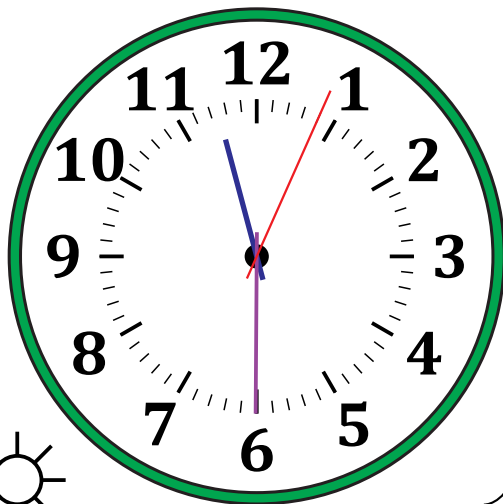


Noon

5:51:33 PM

Midnight

3.




Noon

11:30:04 PM



Midnight

4.



Midnight

3:35:10 AM



Noon