Reading Time on Analog Clocks (D)

Name: _____ Date: _____

Read each time and write it in the space under the clock.

1. 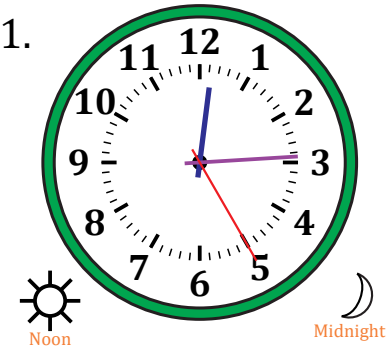

_____

2. 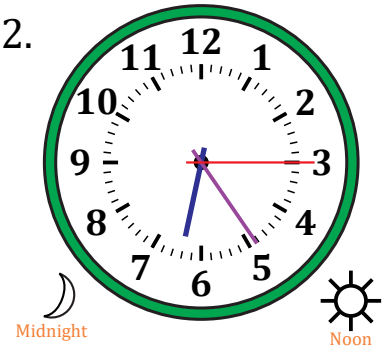

_____

3. 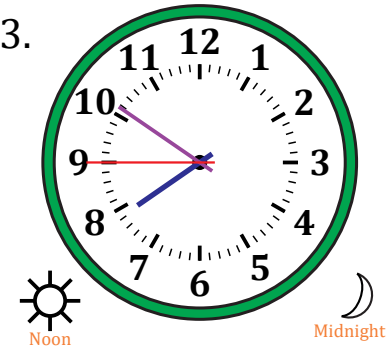

_____

4. 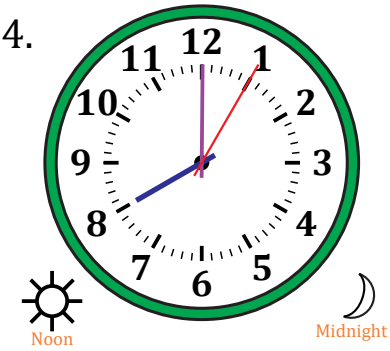

_____

5. 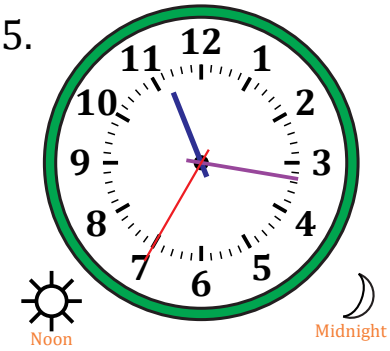

_____

6. 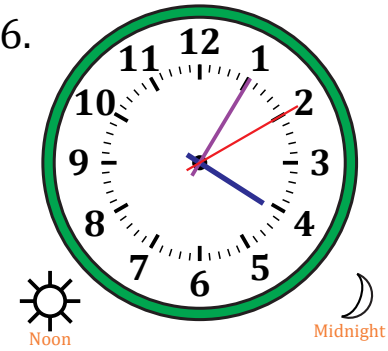

_____

7. 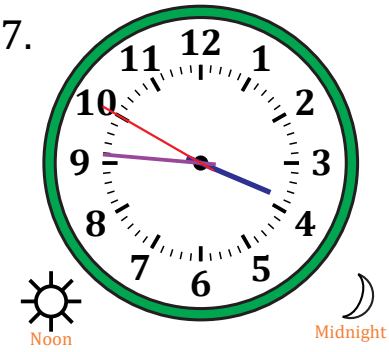

_____

8. 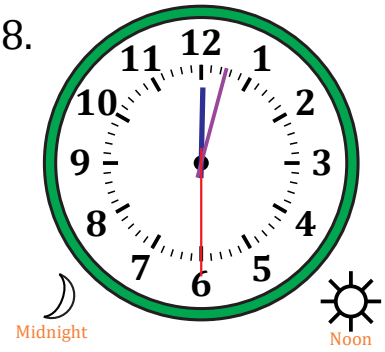

_____

9. 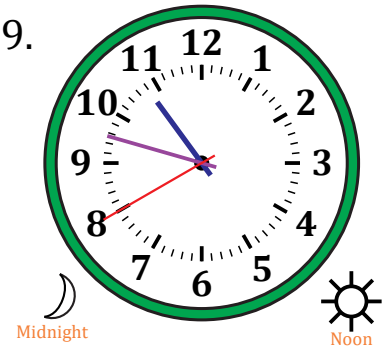

_____

10. 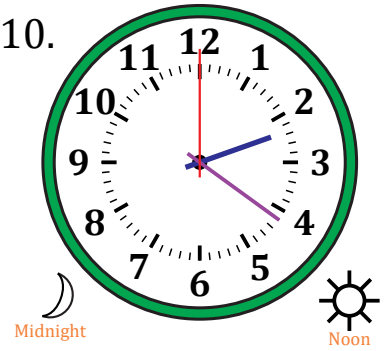

_____

11. 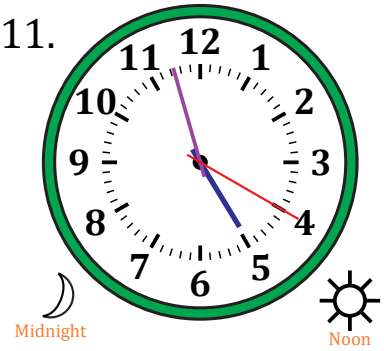

_____

12. 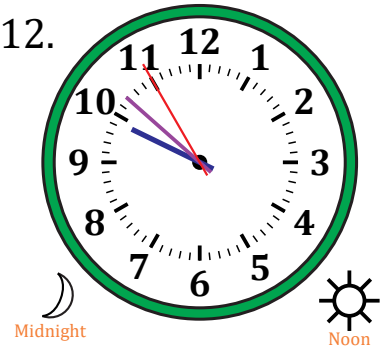

_____