Reading Time on Analog Clocks (I)

Name: _____ Date: _____

Read each time and write it in the space under the clock.

1.
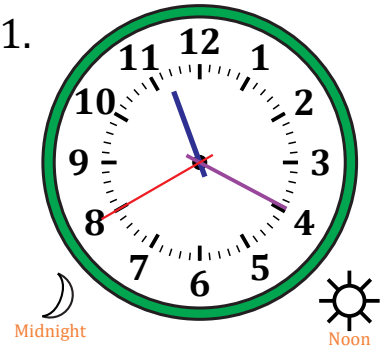

_____

2.
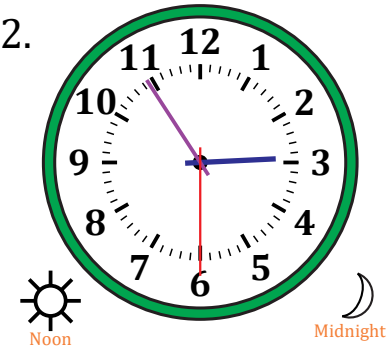

_____

3.
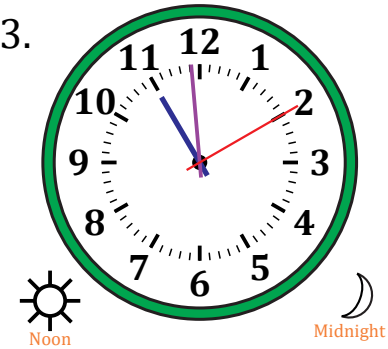

_____

4.
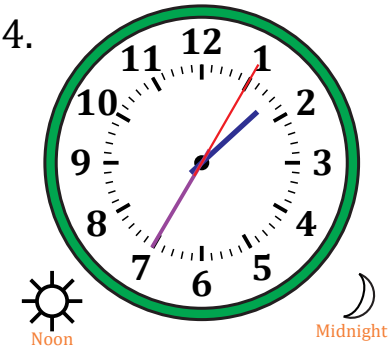

_____

5.
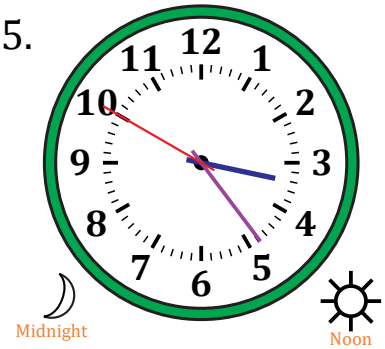

_____

6.
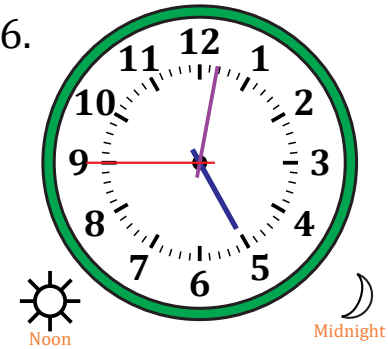

_____

7.
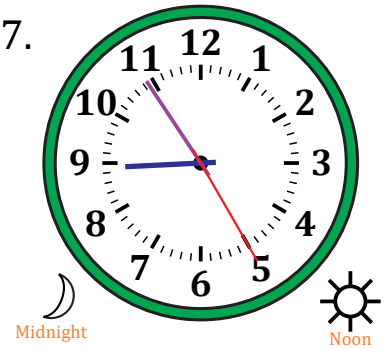

_____

8.
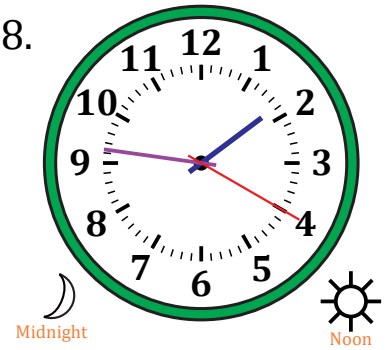

_____

9.
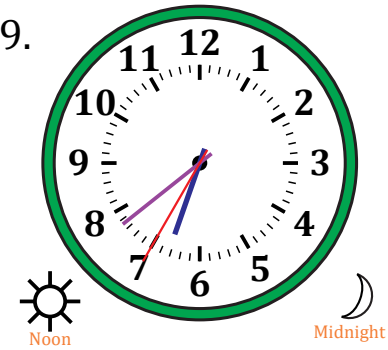

_____

10.
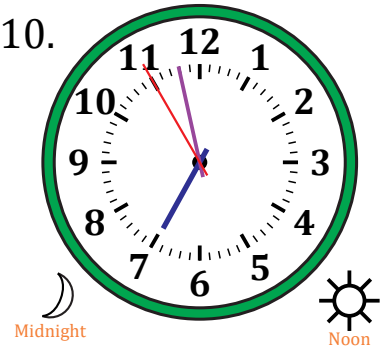

_____

11.
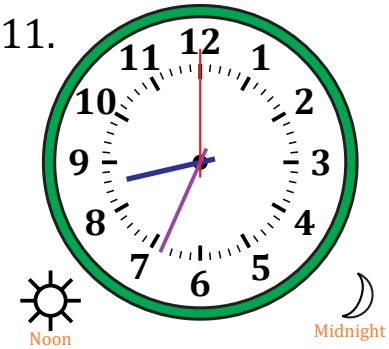

_____

12.
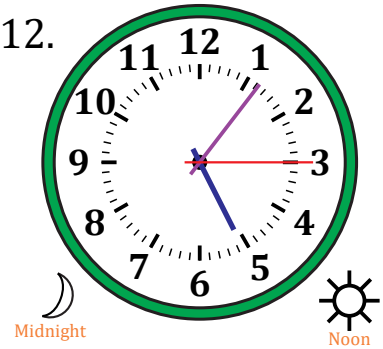

_____

Reading Time on Analog Clocks (I) Answers

Name: _____ Date: _____

Read each time and write it in the space under the clock.

1.
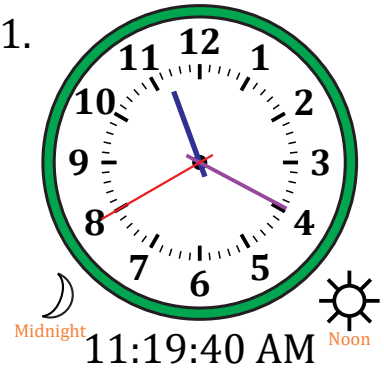

11:19:40 AM

2.
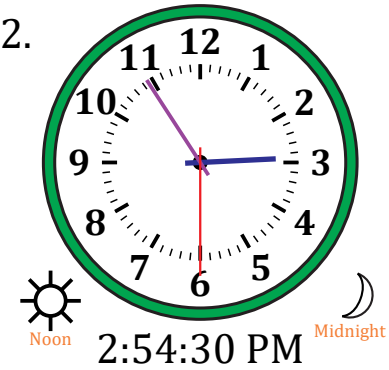

2:54:30 PM

3.
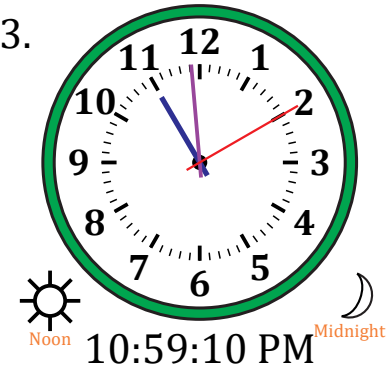

10:59:10 PM

4.
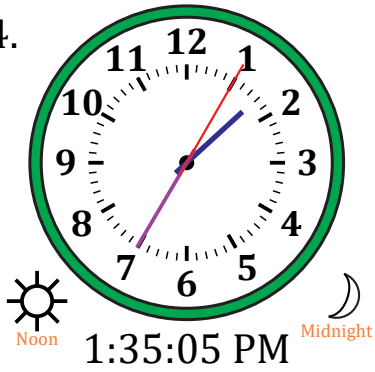

1:35:05 PM

5.
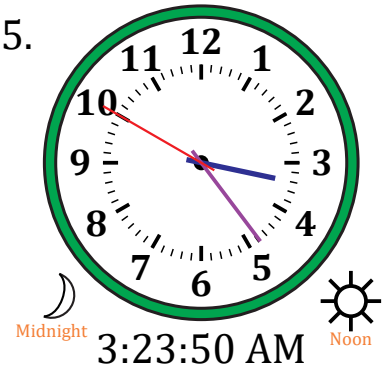

3:23:50 AM

6.
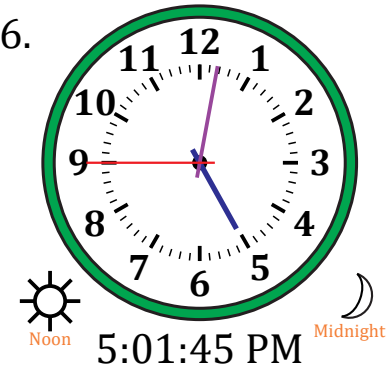

5:01:45 PM

7.
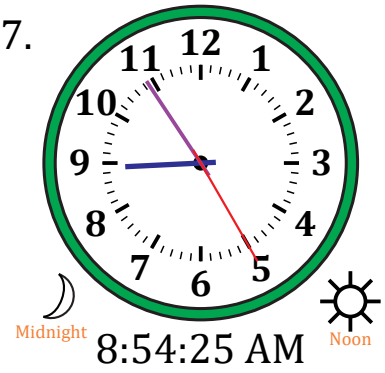

8:54:25 AM

8.
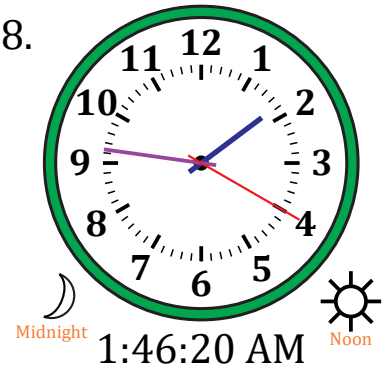

1:46:20 AM

9.
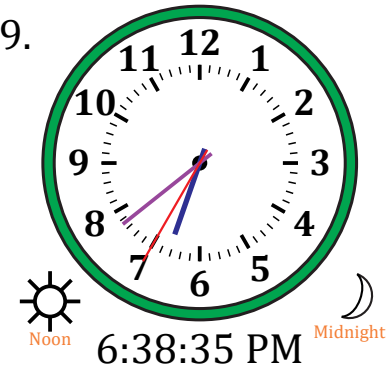

6:38:35 PM

10.
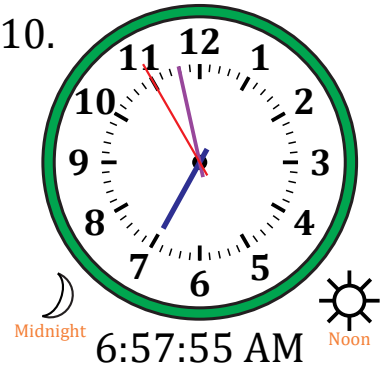

6:57:55 AM

11.
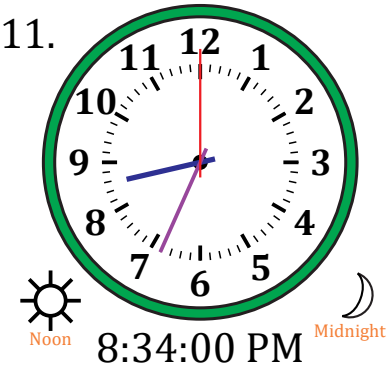

8:34:00 PM

12.
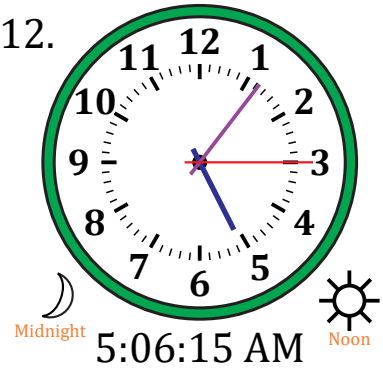

5:06:15 AM