


Reading Time on Analog Clocks (I)

Name: _____

Date: _____

Read each time and write it in the space under the clock.


1.



Midnight

Noon

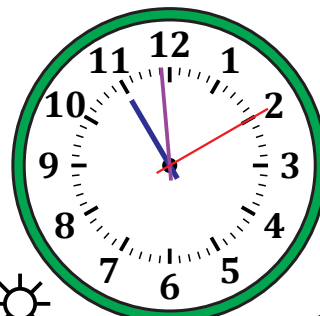
2.



Noon

Midnight


3.



Noon

Midnight


4.



Noon

Midnight

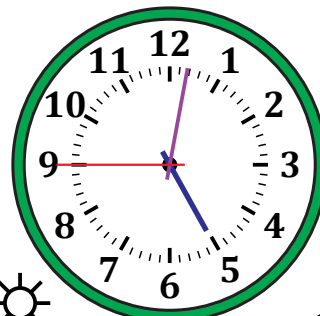
5.



Midnight

Noon


6.



Noon

Midnight


7.



Midnight

Noon


8.



Midnight

Noon


9.



Noon

Midnight

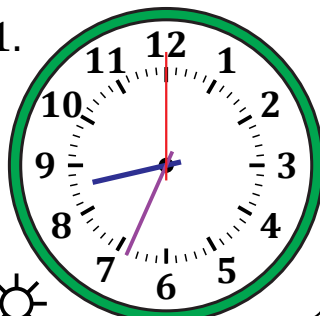
10.



Midnight

Noon


11.



Noon

Midnight

12.



Midnight

Noon
