


Reading Time on Analog Clocks (A)

Name: _____

Date: _____

Read each time and write it in the space under the clock.

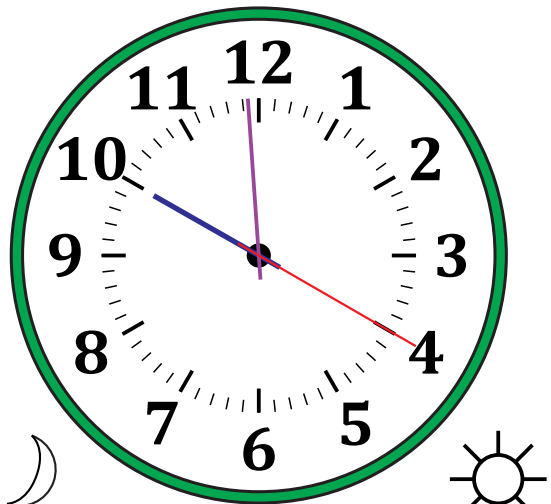
1.



Midnight

Noon


2.



Midnight

Noon

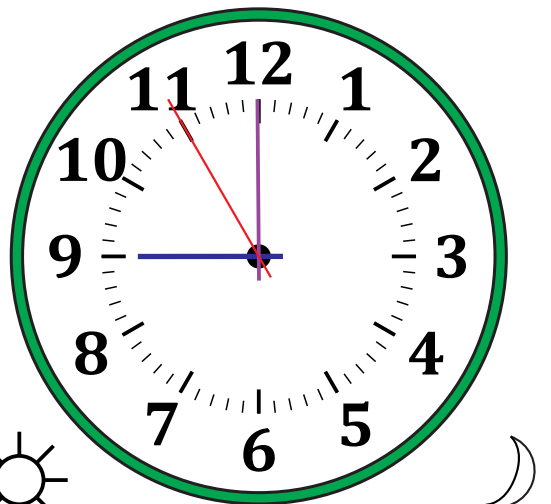
3.



Noon

Midnight

4.



Noon

Midnight


Reading Time on Analog Clocks (A) Answers

Name: _____

Date: _____

Read each time and write it in the space under the clock.

1.

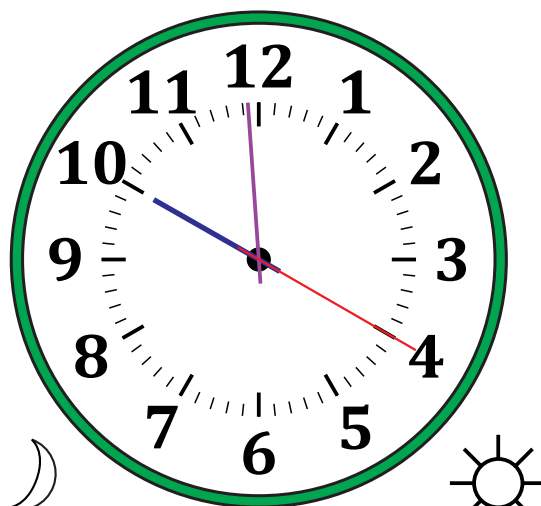


Midnight

Noon

1:41:10 AM

2.




Midnight

Noon

9:59:20 AM

3.

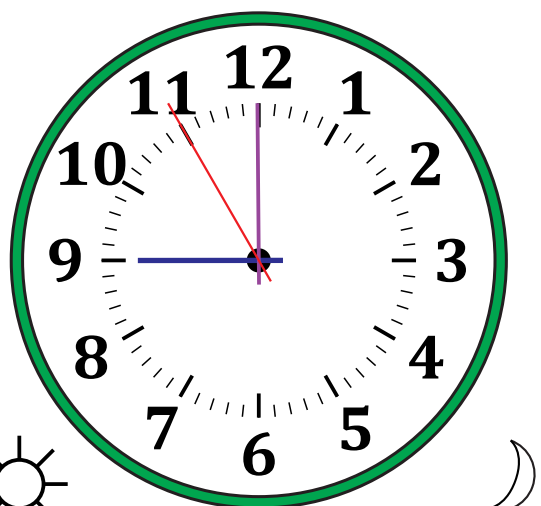


Noon

Midnight

4:28:35 PM

4.



Noon

Midnight

8:59:55 PM