

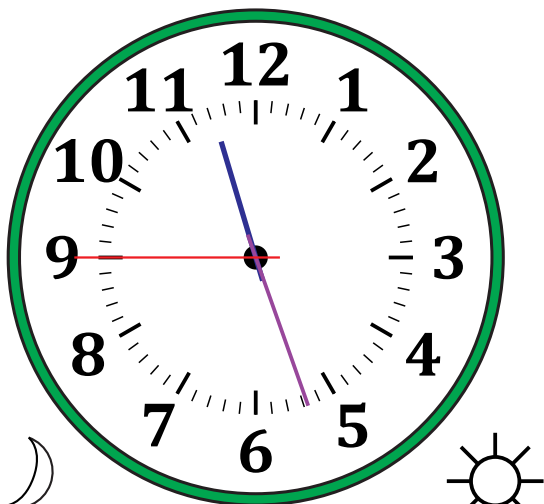
Reading Time on Analog Clocks (E)

Name: _____


Date: _____

Read each time and write it in the space under the clock.


1.



2.



3.



4.

