Reading Time on Analog Clocks (A)

Name: _____ Date: _____

Read each time and write it in the space under the clock.

1. 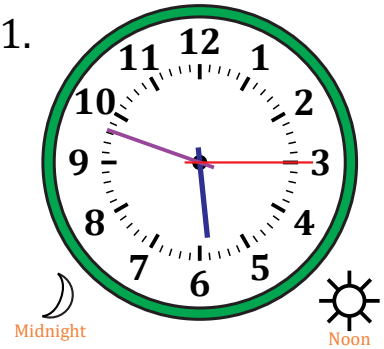

_____

2. 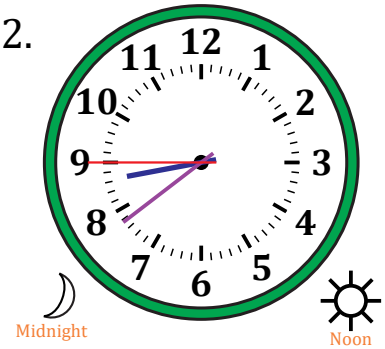

_____

3. 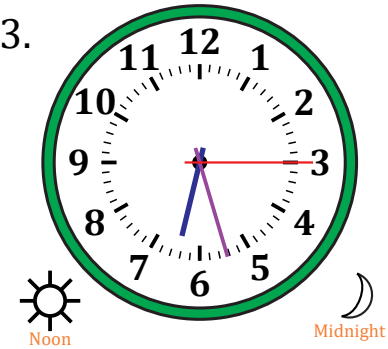

_____

4. 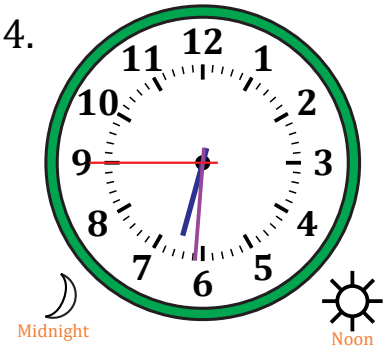

_____

5. 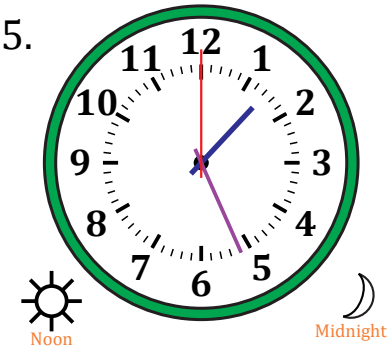

_____

6. 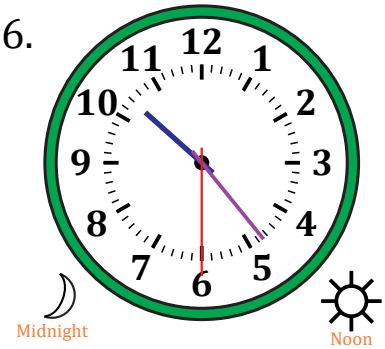

_____

7. 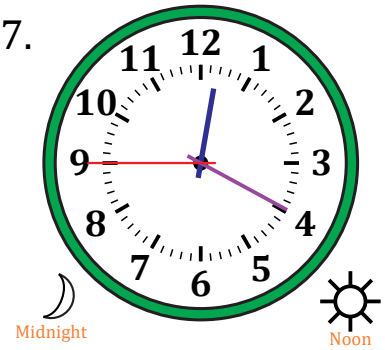

_____

8. 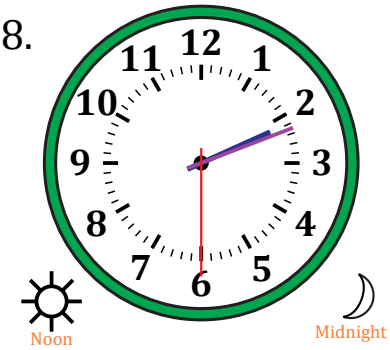

_____

9. 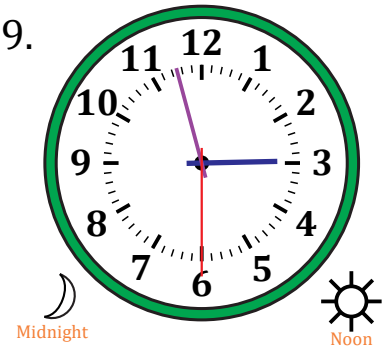

_____

10. 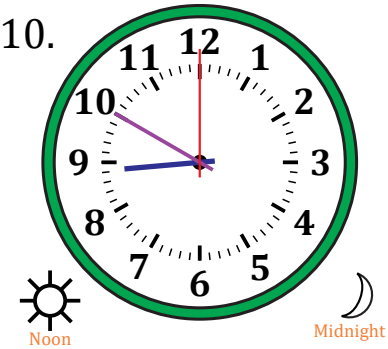

_____

11. 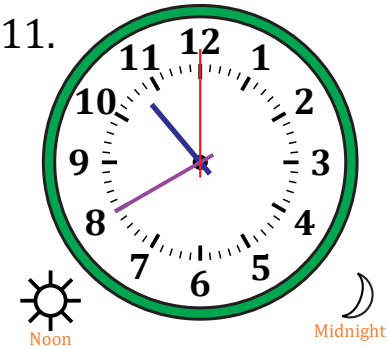

_____

12. 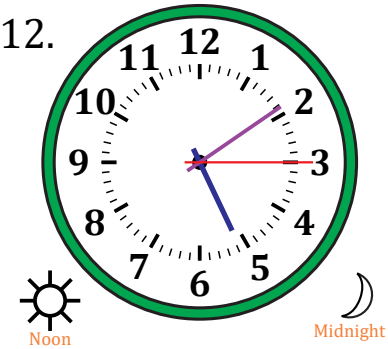

_____

Reading Time on Analog Clocks (A) Answers

Name: _____ Date: _____

Read each time and write it in the space under the clock.

1.
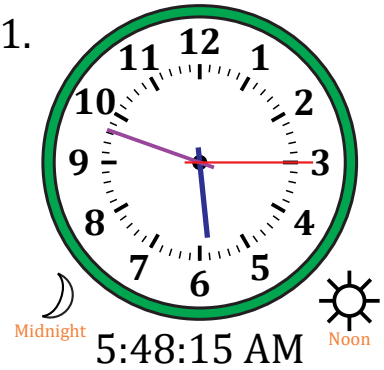

5:48:15 AM

2.
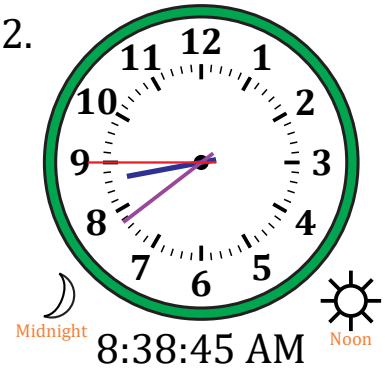

8:38:45 AM

3.
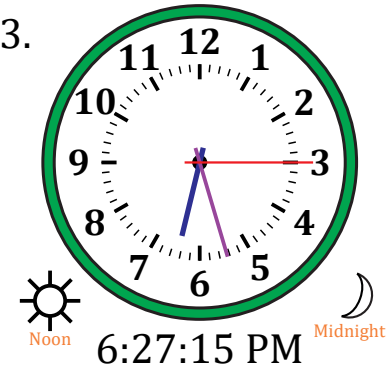

6:27:15 PM

4.
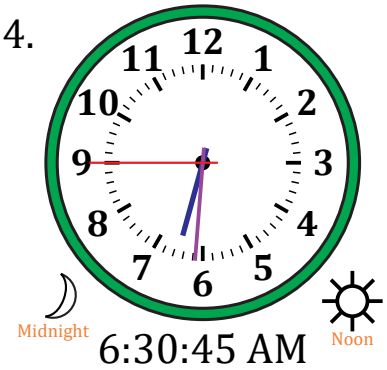

6:30:45 AM

5.
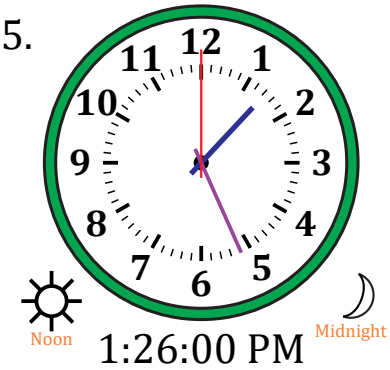

1:26:00 PM

6.
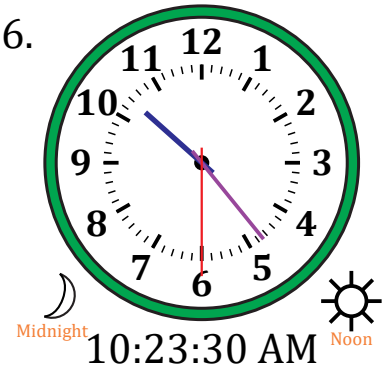

10:23:30 AM

7.
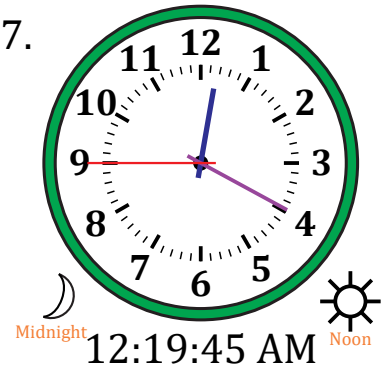

12:19:45 AM

8.
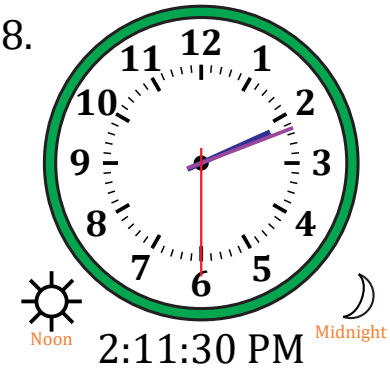

2:11:30 PM

9.
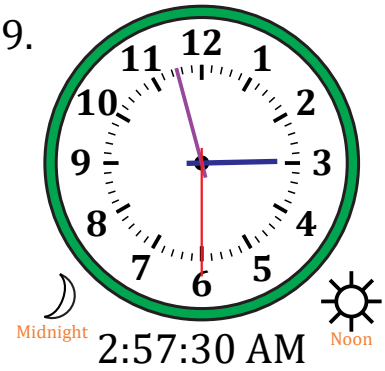

2:57:30 AM

10.
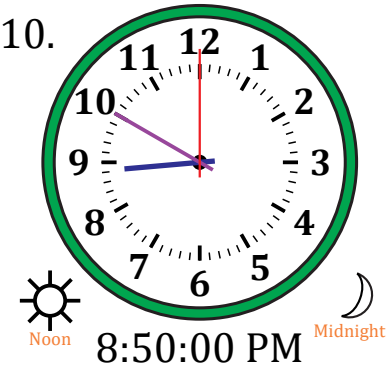

8:50:00 PM

11.
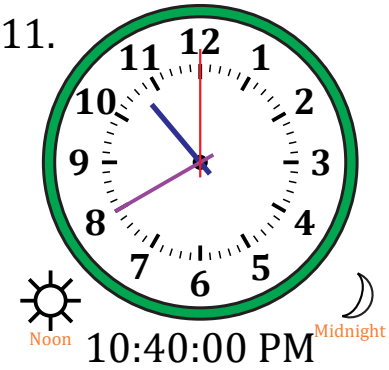

10:40:00 PM

12.
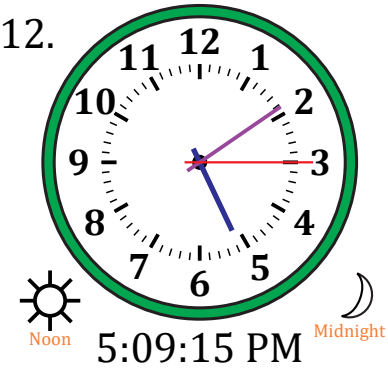

5:09:15 PM

Reading Time on Analog Clocks (B)

Name: _____ Date: _____

Read each time and write it in the space under the clock.

1.
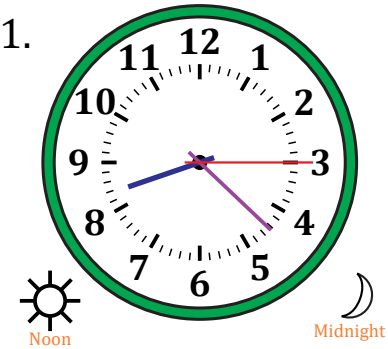

_____

2.
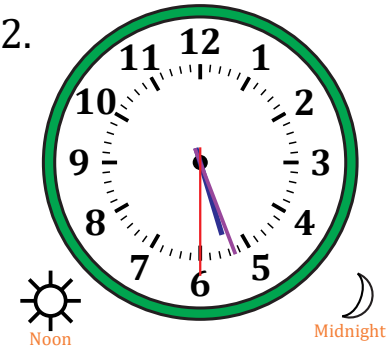

_____

3.
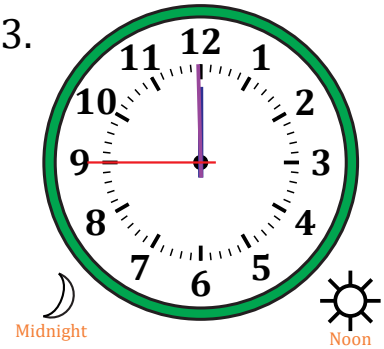

_____

4.
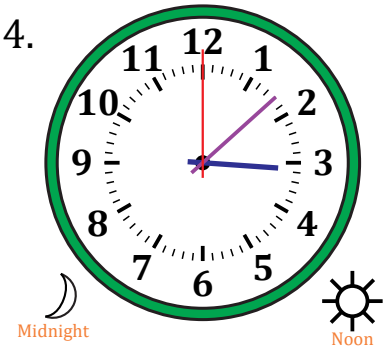

_____

5.
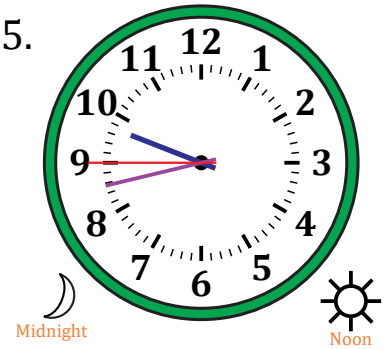

_____

6.
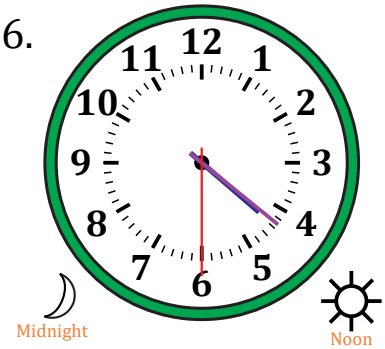

_____

7.
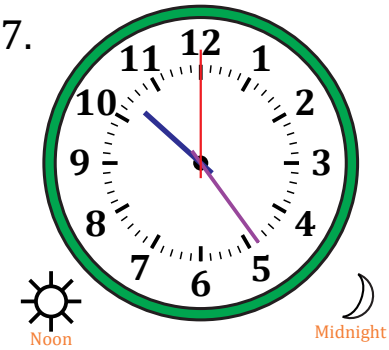

_____

8.
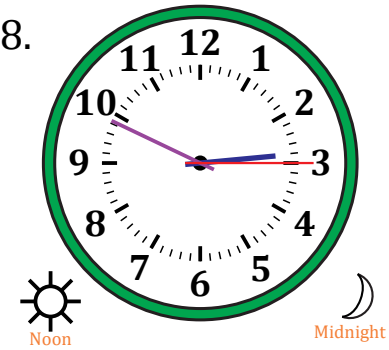

_____

9.
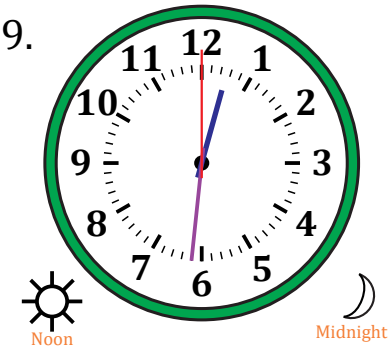

_____

10.
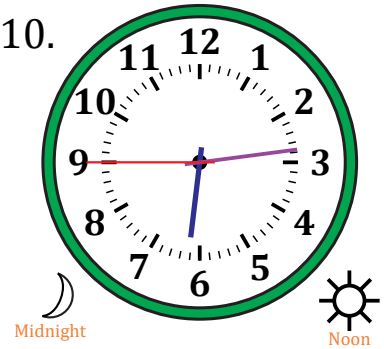

_____

11.
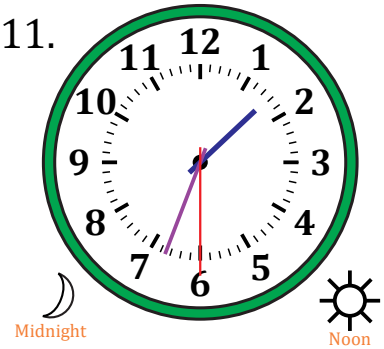

_____

12.
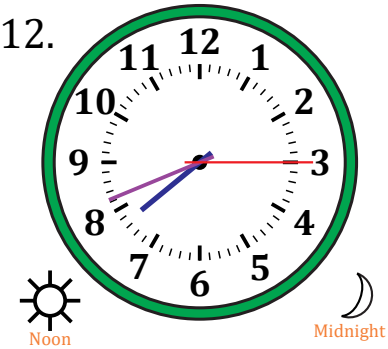

_____

Reading Time on Analog Clocks (B) Answers

Name: _____ Date: _____

Read each time and write it in the space under the clock.

1. 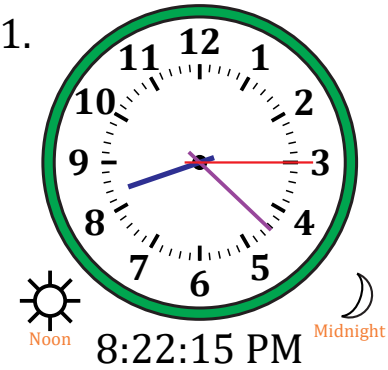

8:22:15 PM

2. 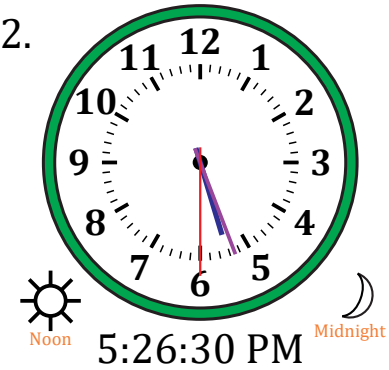

5:26:30 PM

3. 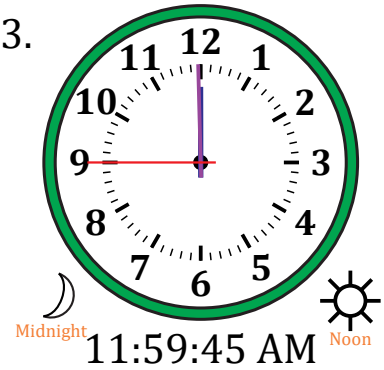

11:59:45 AM

4. 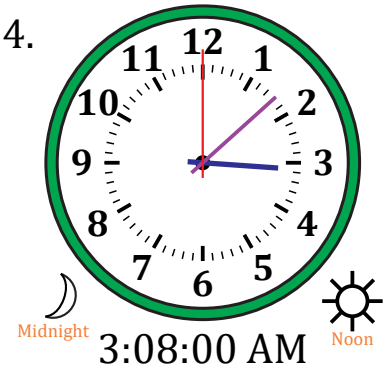

3:08:00 AM

5. 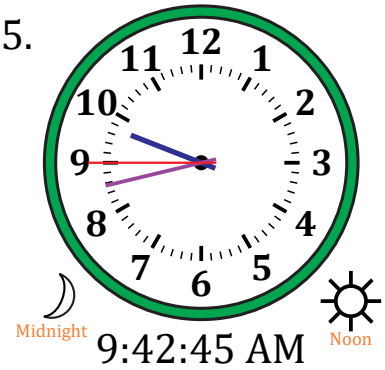

9:42:45 AM

6. 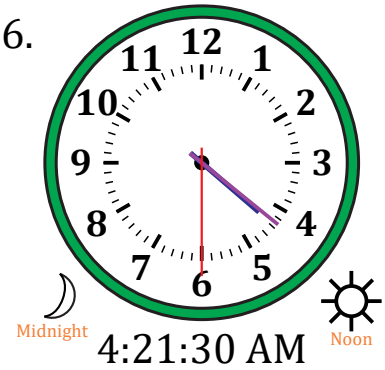

4:21:30 AM

7. 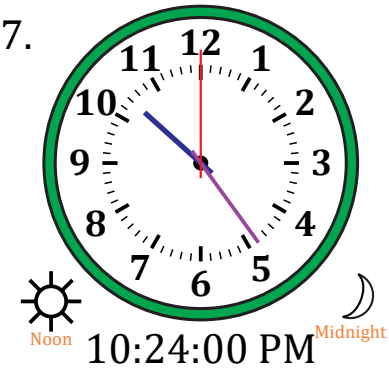

10:24:00 PM

8. 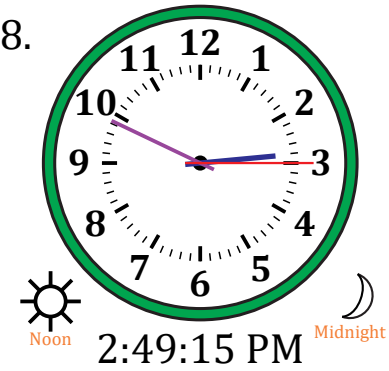

2:49:15 PM

9. 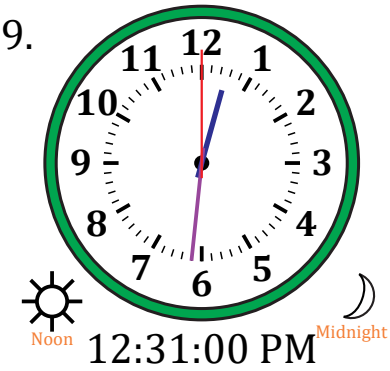

12:31:00 PM

10. 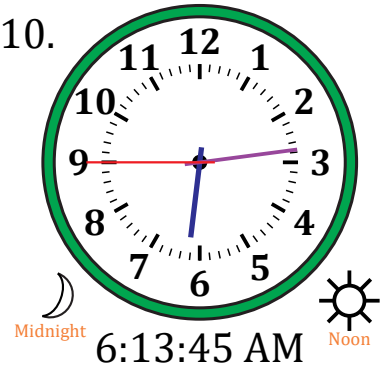

6:13:45 AM

11. 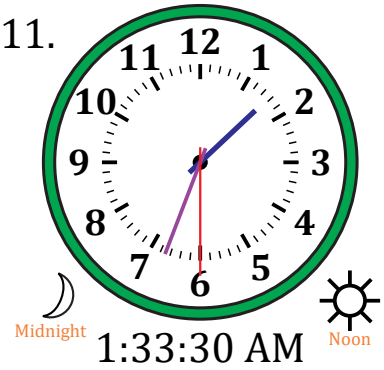

1:33:30 AM

12. 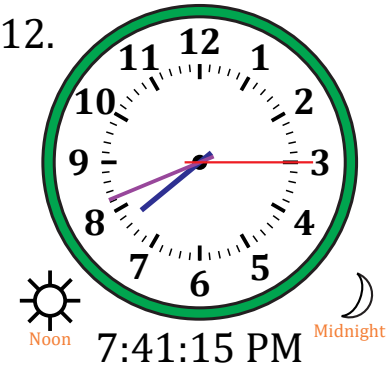

7:41:15 PM

Reading Time on Analog Clocks (C)

Name: _____ Date: _____

Read each time and write it in the space under the clock.

1.
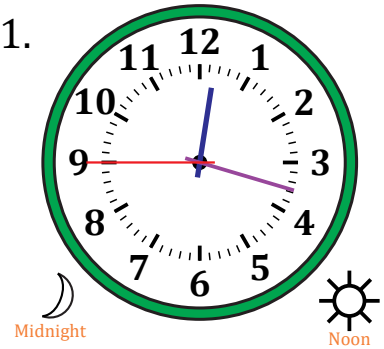

_____

2.
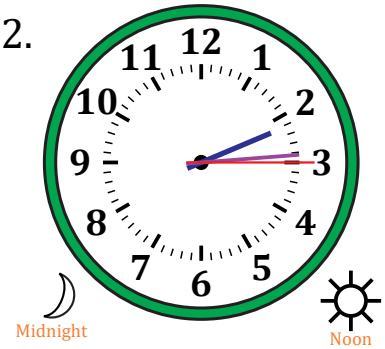

_____

3.
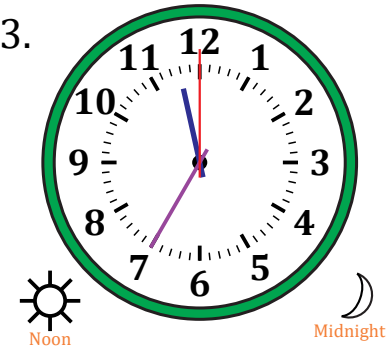

_____

4.
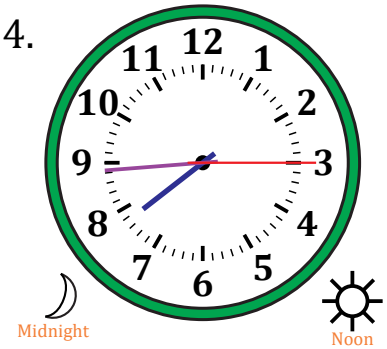

_____

5.
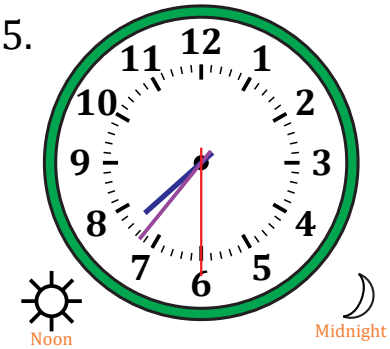

_____

6.
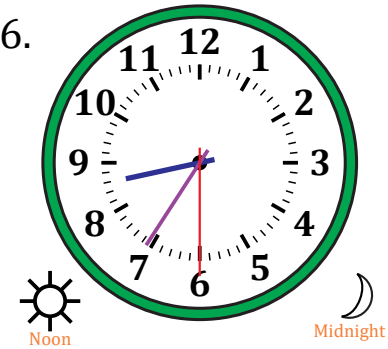

_____

7.
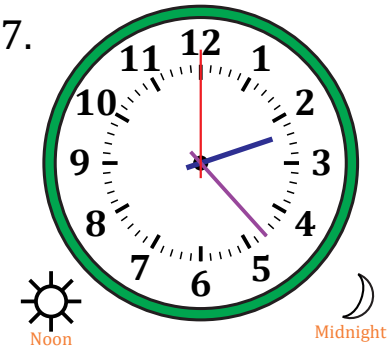

_____

8.
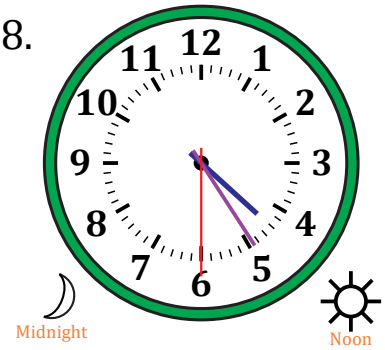

_____

9.
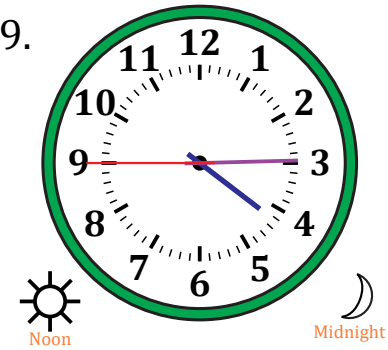

_____

10.
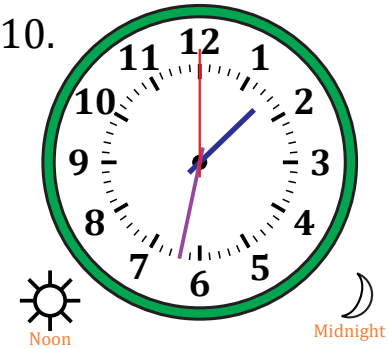

_____

11.
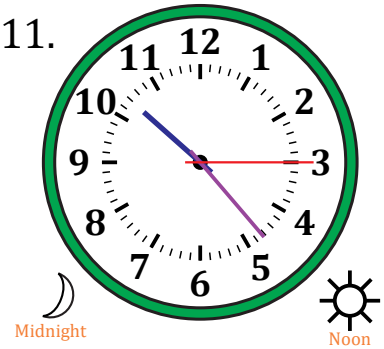

_____

12.
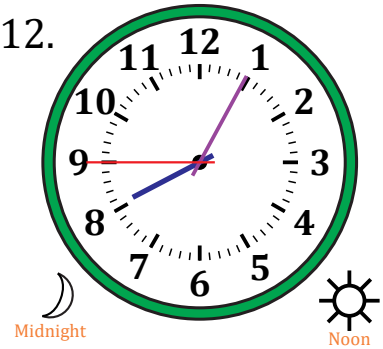

_____

Reading Time on Analog Clocks (C) Answers

Name: _____ Date: _____

Read each time and write it in the space under the clock.

1. 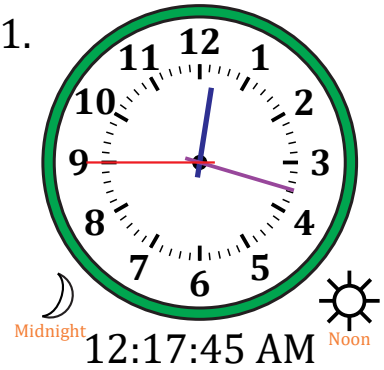

12:17:45 AM

2. 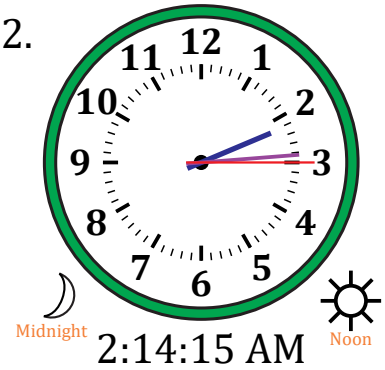

2:14:15 AM

3. 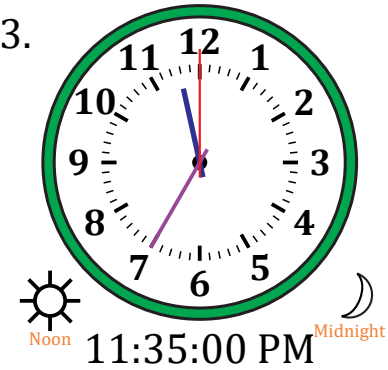

11:35:00 PM

4. 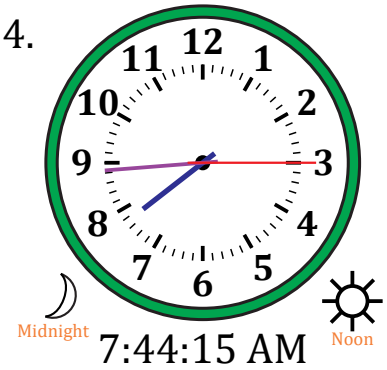

7:44:15 AM

5. 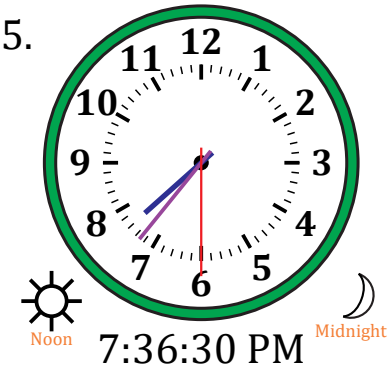

7:36:30 PM

6. 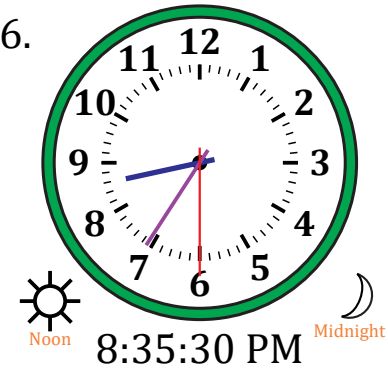

8:35:30 PM

7. 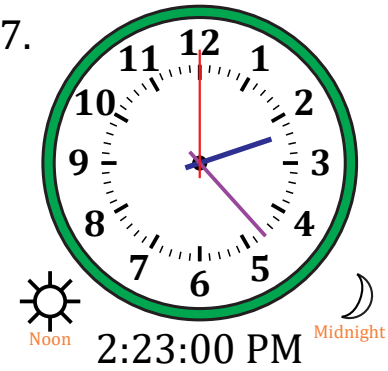

2:23:00 PM

8. 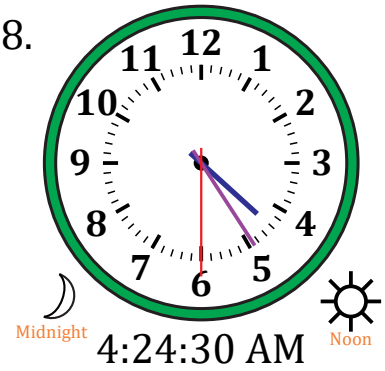

4:24:30 AM

9. 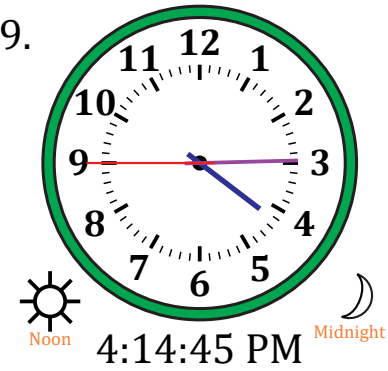

4:14:45 PM

10. 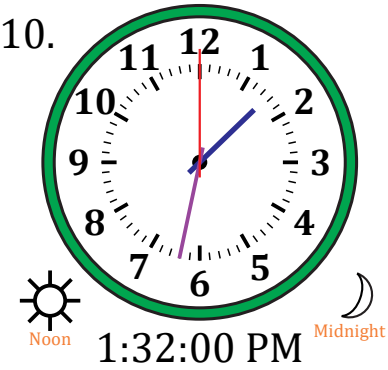

1:32:00 PM

11. 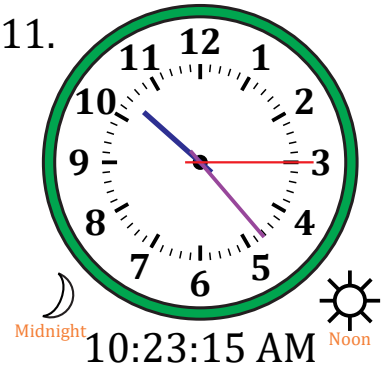

10:23:15 AM

12. 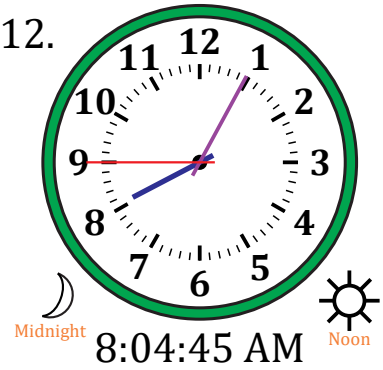

8:04:45 AM

Reading Time on Analog Clocks (D)

Name: _____ Date: _____

Read each time and write it in the space under the clock.

1.
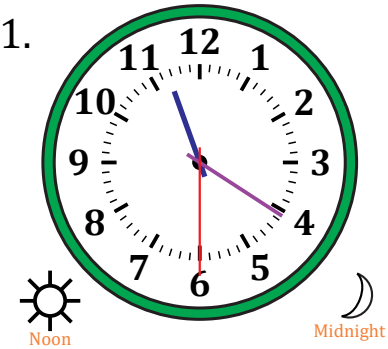

_____

2.
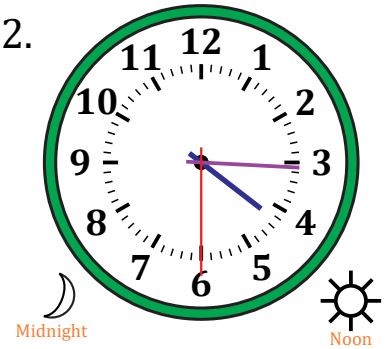

_____

3.
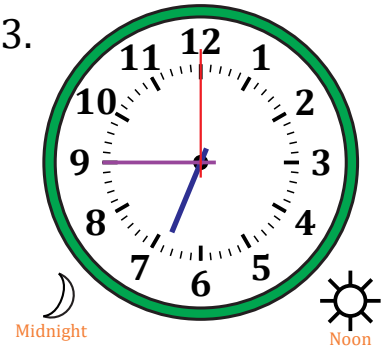

_____

4.
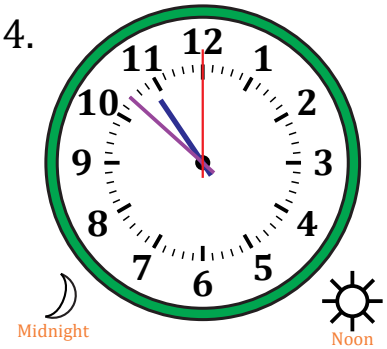

_____

5.
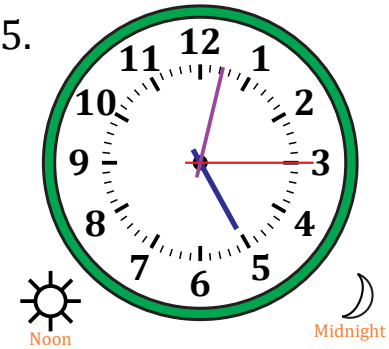

_____

6.
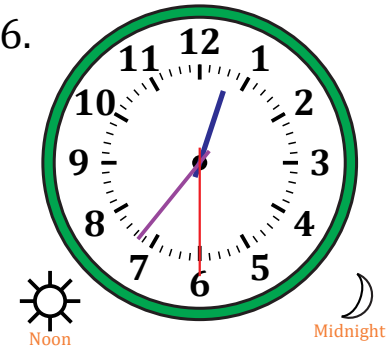

_____

7.
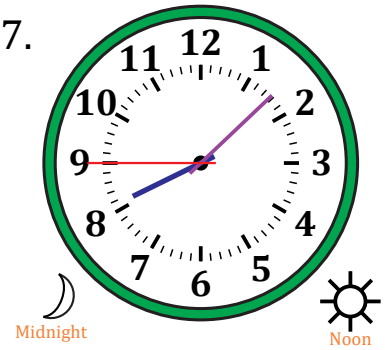

_____

8.
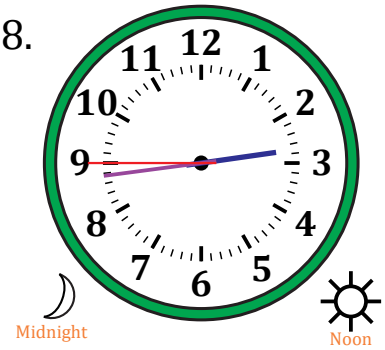

_____

9.
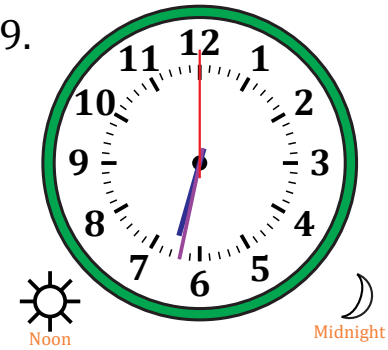

_____

10.
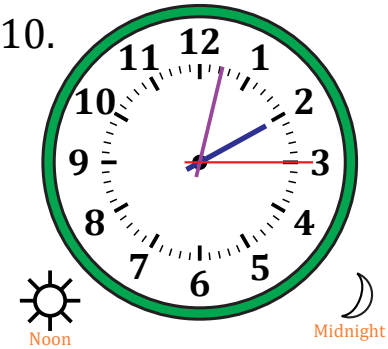

_____

11.
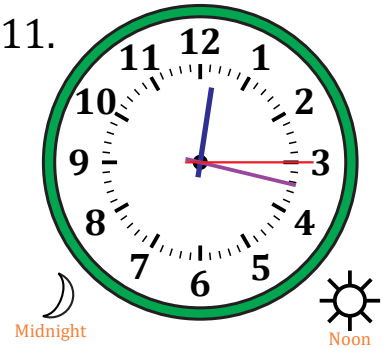

_____

12.
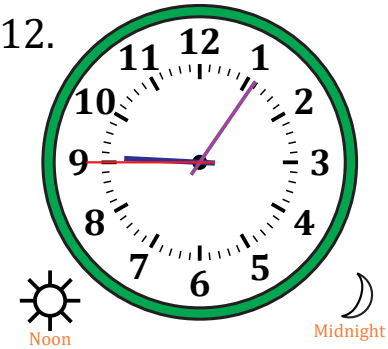

_____

Reading Time on Analog Clocks (D) Answers

Name: _____ Date: _____

Read each time and write it in the space under the clock.

1. 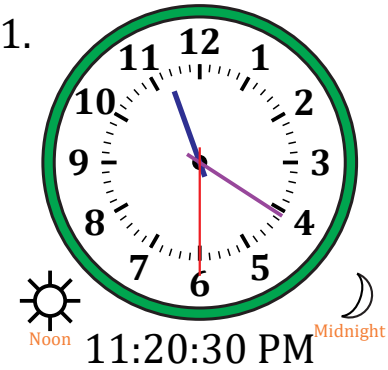

11:20:30 PM

2. 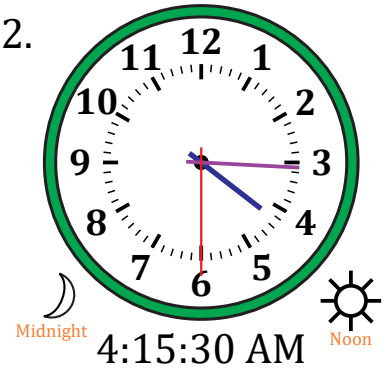

4:15:30 AM

3. 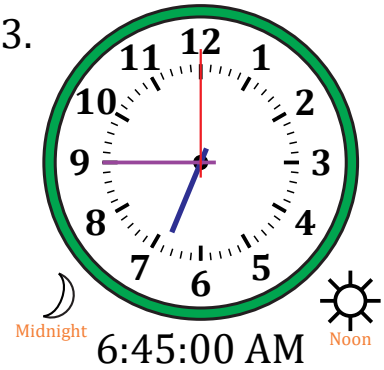

6:45:00 AM

4. 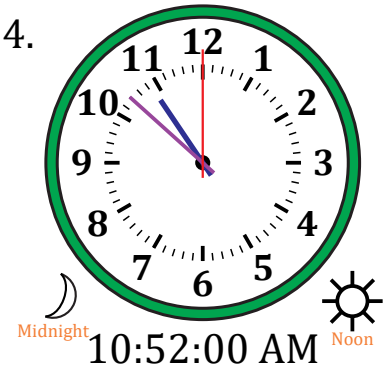

10:52:00 AM

5. 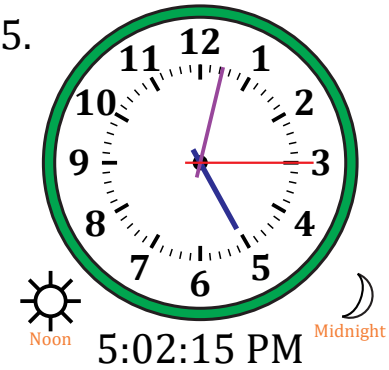

5:02:15 PM

6. 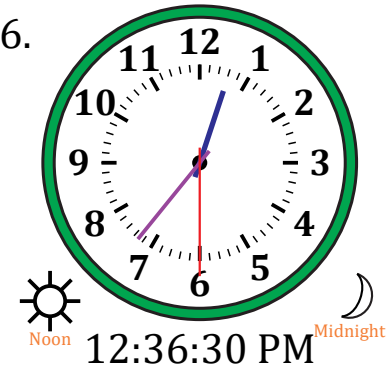

12:36:30 PM

7. 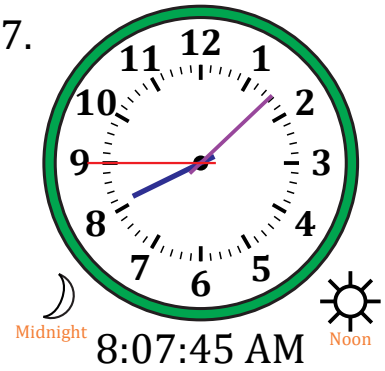

8:07:45 AM

8. 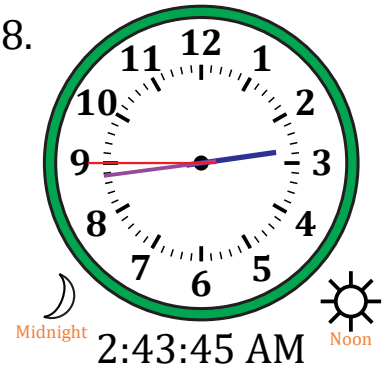

2:43:45 AM

9. 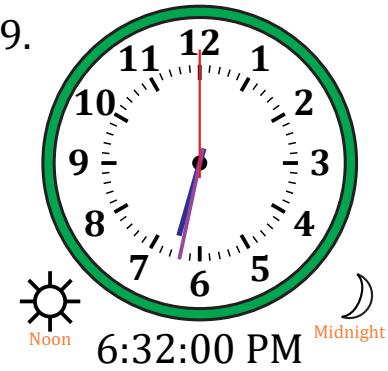

6:32:00 PM

10. 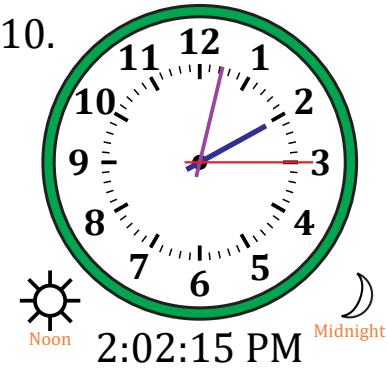

2:02:15 PM

11. 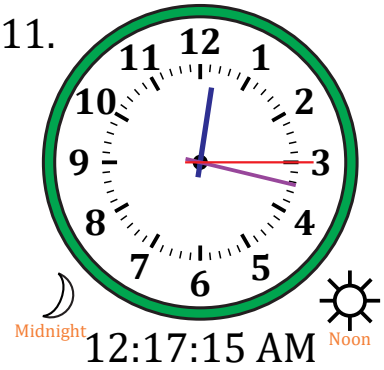

12:17:15 AM

12. 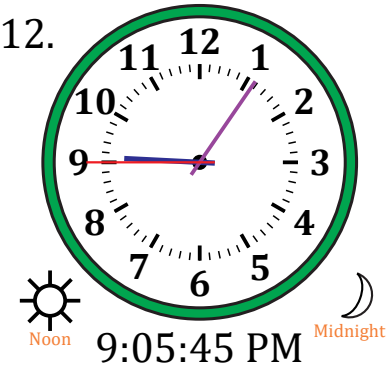

9:05:45 PM

Reading Time on Analog Clocks (E)

Name: _____ Date: _____

Read each time and write it in the space under the clock.

1.
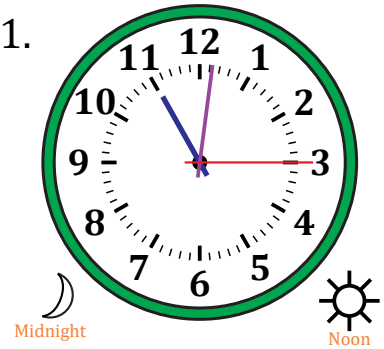

_____

2.
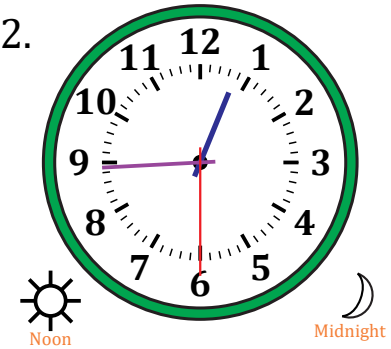

_____

3.
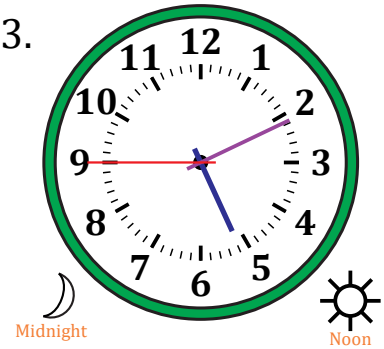

_____

4.
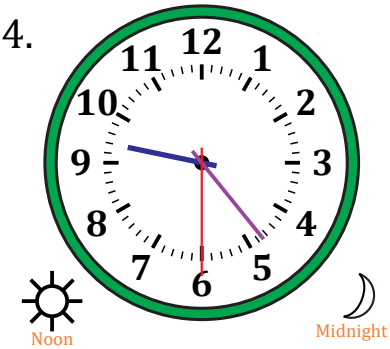

_____

5.
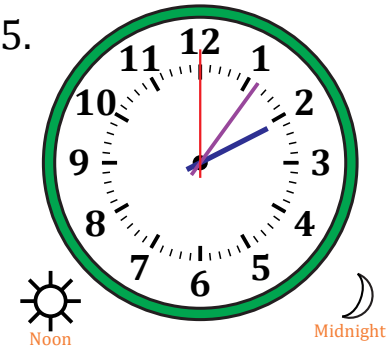

_____

6.
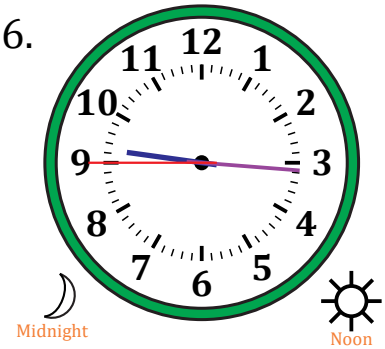

_____

7.
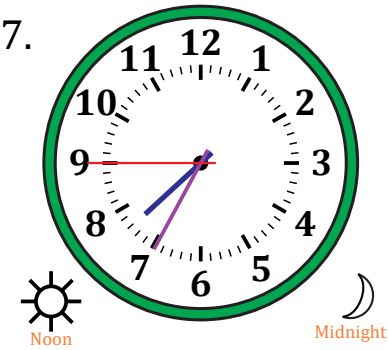

_____

8.
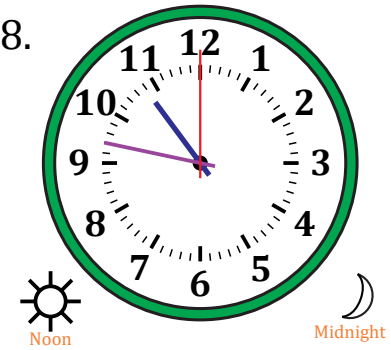

_____

9.
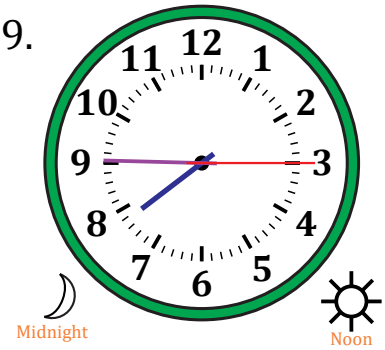

_____

10.
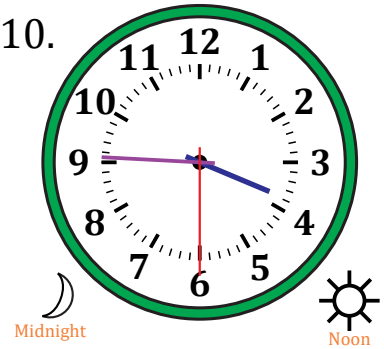

_____

11.
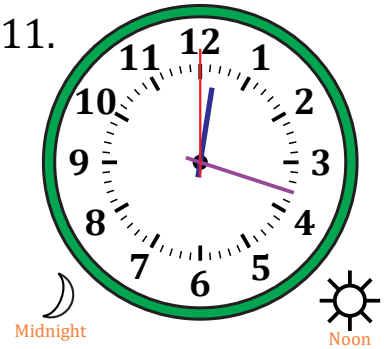

_____

12.
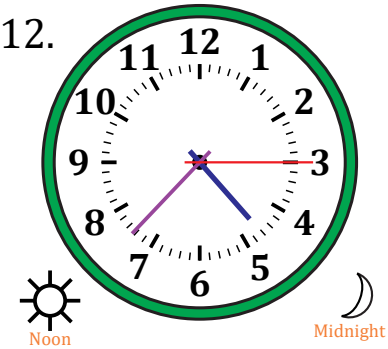

_____

Reading Time on Analog Clocks (E) Answers

Name: _____ Date: _____

Read each time and write it in the space under the clock.

1. 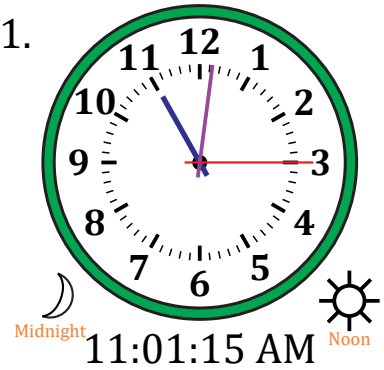

11:01:15 AM

2. 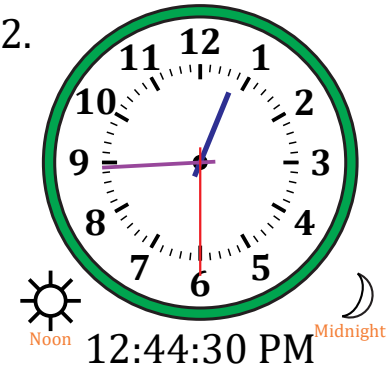

12:44:30 PM

3. 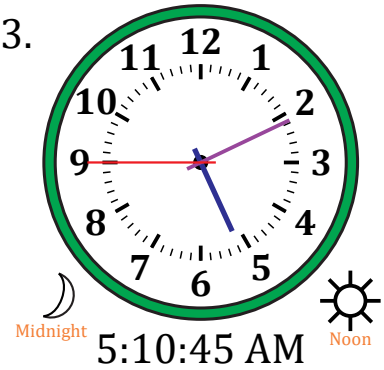

5:10:45 AM

4. 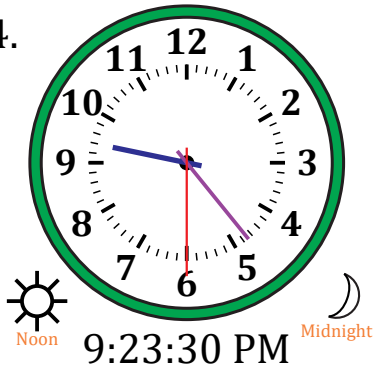

9:23:30 PM

5. 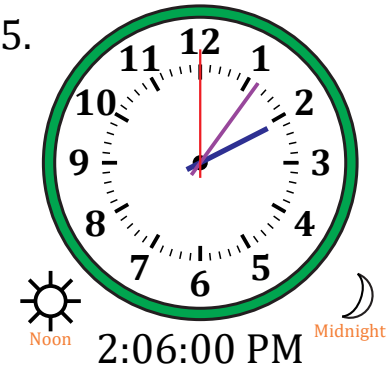

2:06:00 PM

6. 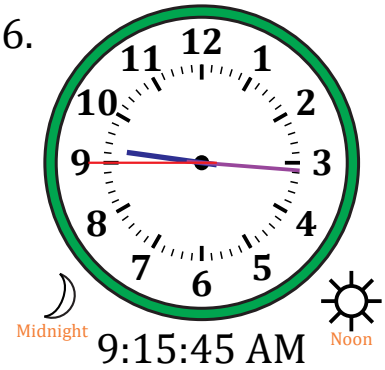

9:15:45 AM

7. 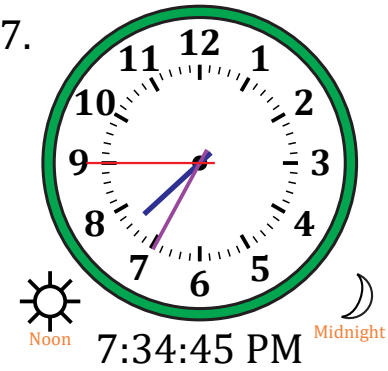

7:34:45 PM

8. 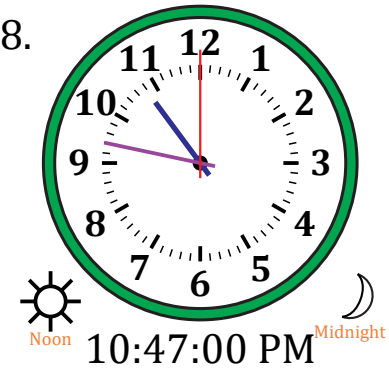

10:47:00 PM

9. 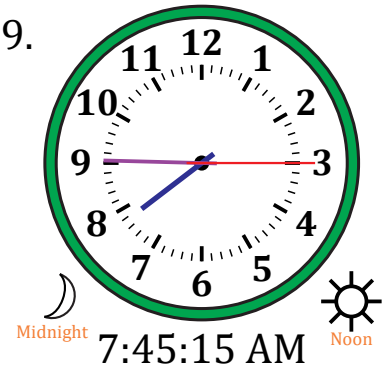

7:45:15 AM

10. 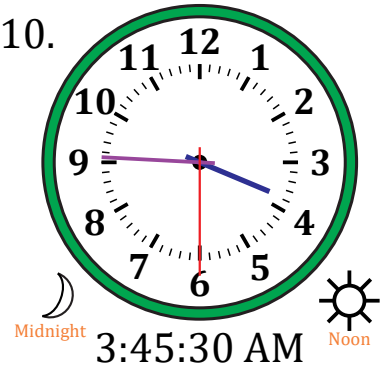

3:45:30 AM

11. 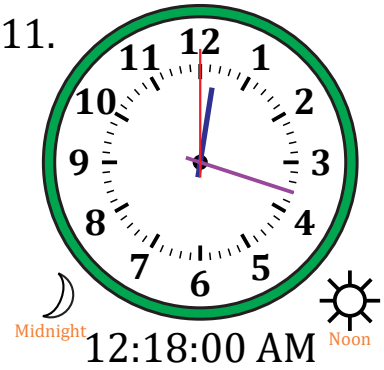

12:18:00 AM

12. 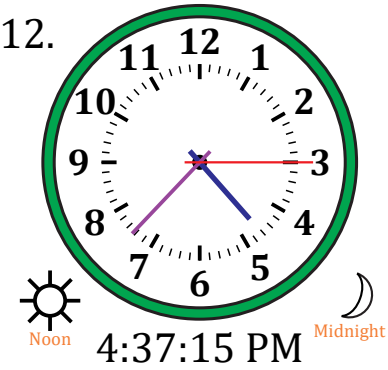

4:37:15 PM

Reading Time on Analog Clocks (F)

Name: _____ Date: _____

Read each time and write it in the space under the clock.

1.
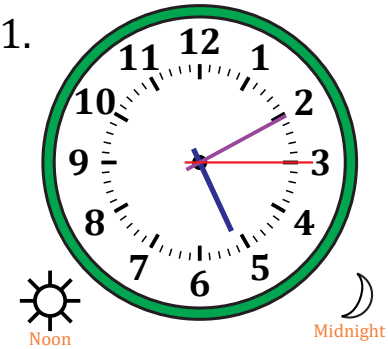

_____

2.
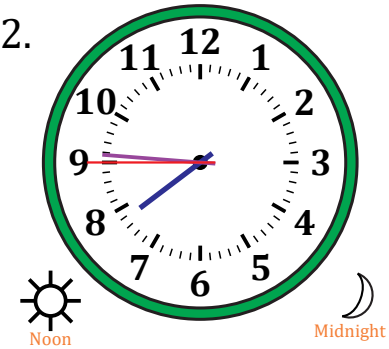

_____

3.
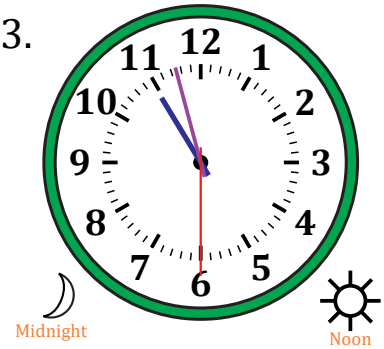

_____

4.
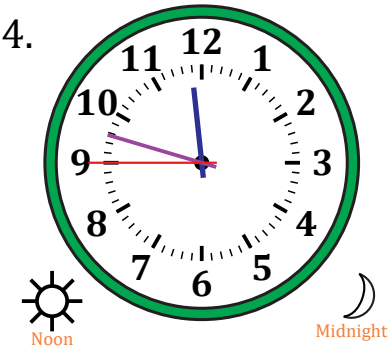

_____

5.
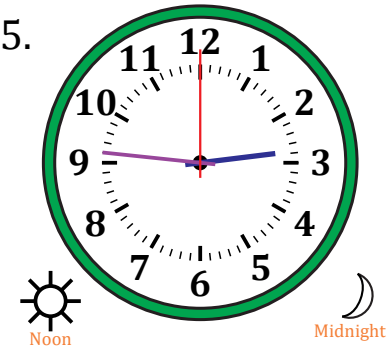

_____

6.
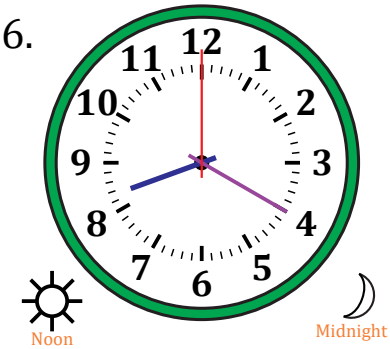

_____

7.
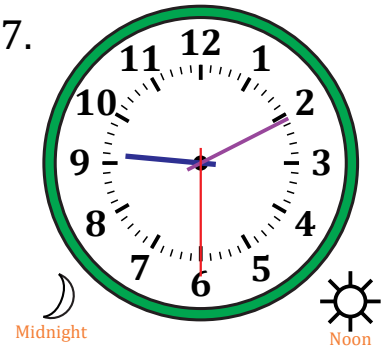

_____

8.
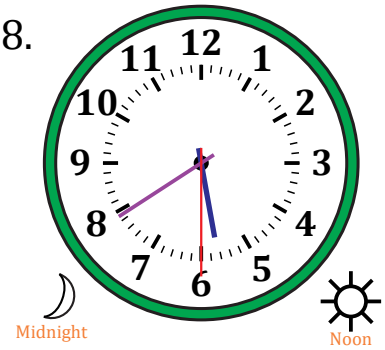

_____

9.
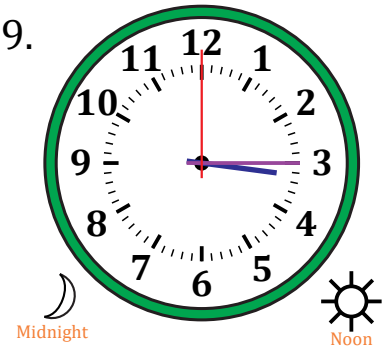

_____

10.
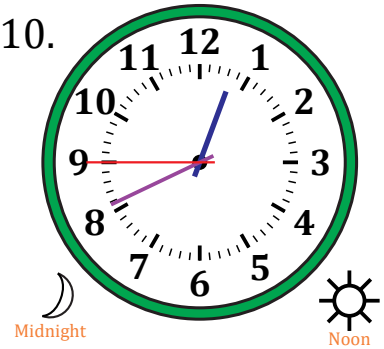

_____

11.
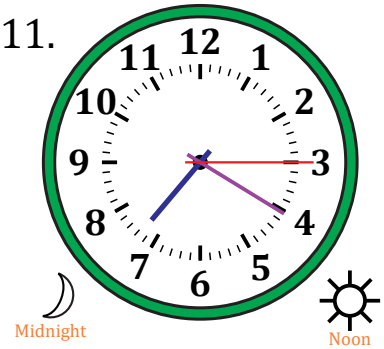

_____

12.
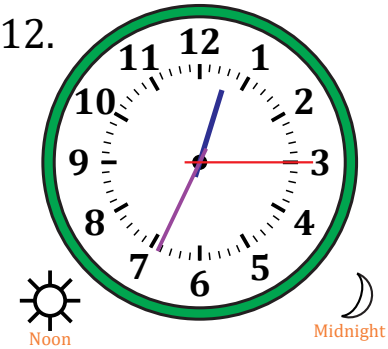

_____

Reading Time on Analog Clocks (F) Answers

Name: _____ Date: _____

Read each time and write it in the space under the clock.

1. 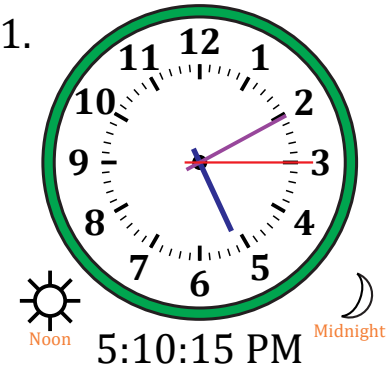

5:10:15 PM

2. 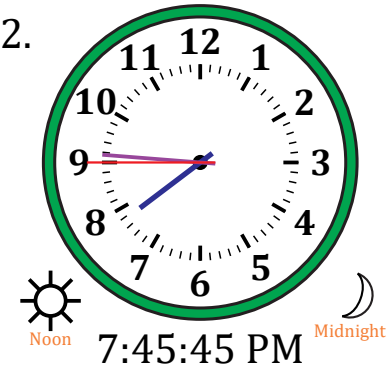

7:45:45 PM

3. 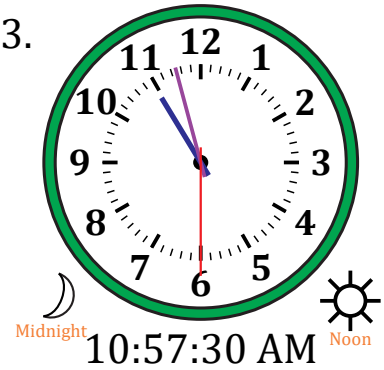

10:57:30 AM

4. 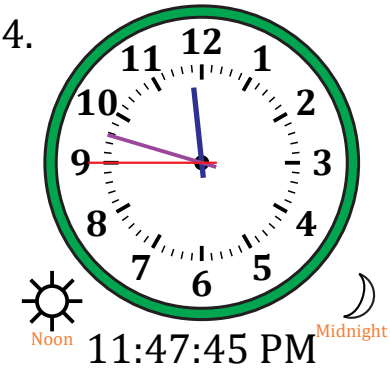

11:47:45 PM

5. 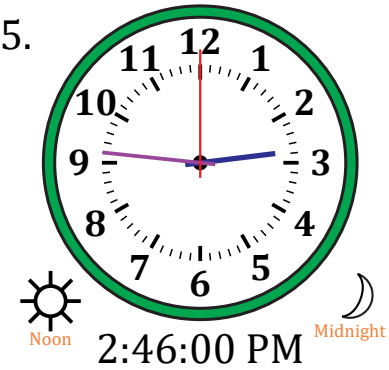

2:46:00 PM

6. 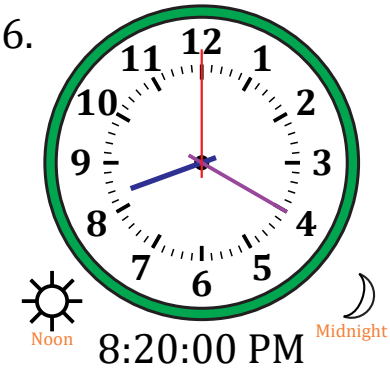

8:20:00 PM

7. 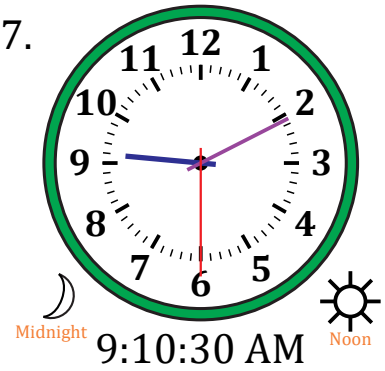

9:10:30 AM

8. 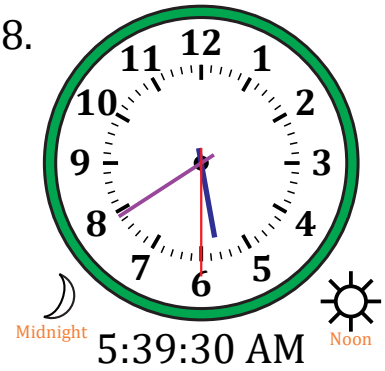

5:39:30 AM

9. 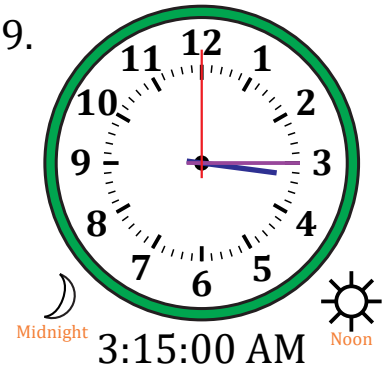

3:15:00 AM

10. 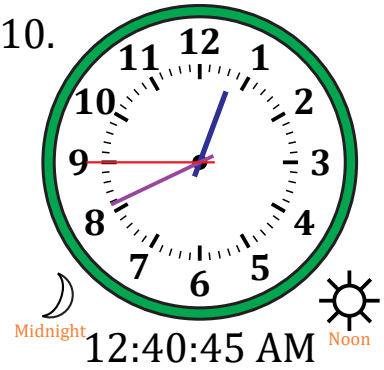

12:40:45 AM

11. 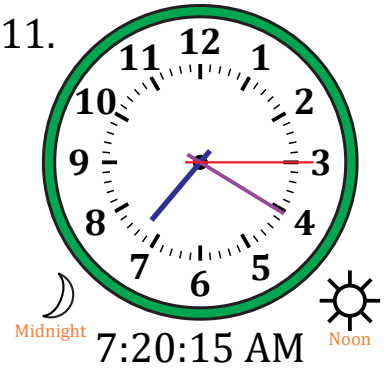

7:20:15 AM

12. 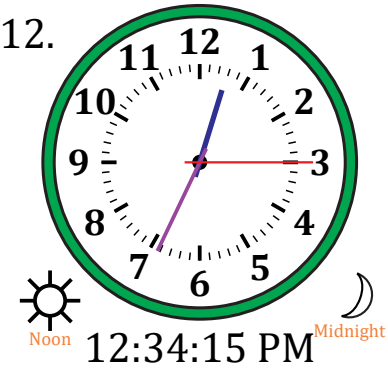

12:34:15 PM

Reading Time on Analog Clocks (G)

Name: _____ Date: _____

Read each time and write it in the space under the clock.

1.
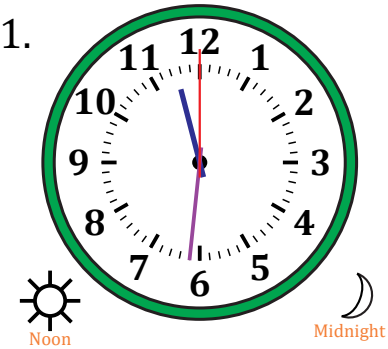

_____

2.
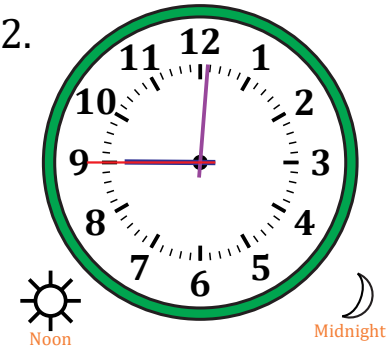

_____

3.
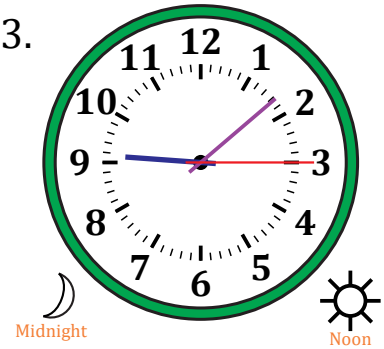

_____

4.
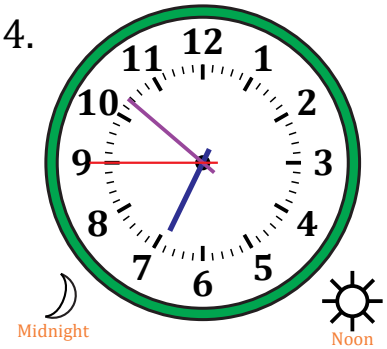

_____

5.
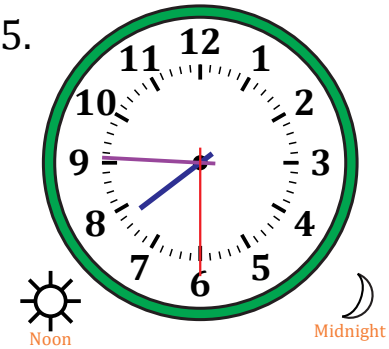

_____

6.
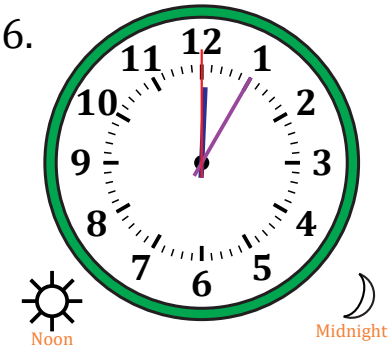

_____

7.
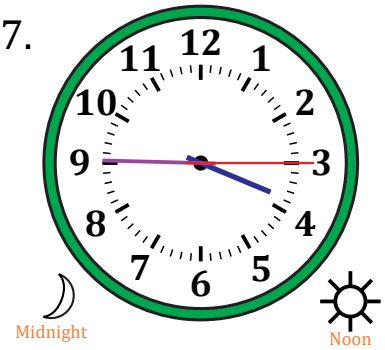

_____

8.
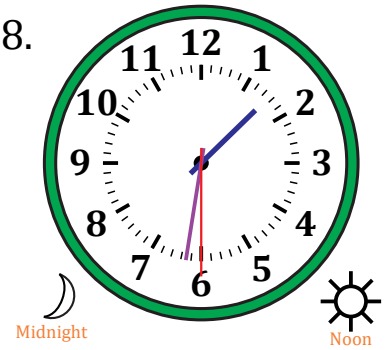

_____

9.
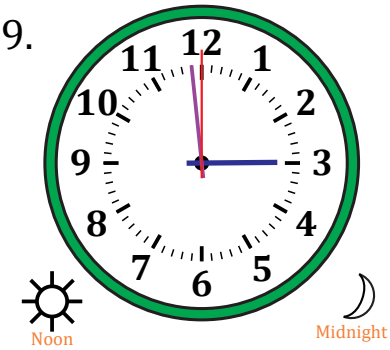

_____

10.
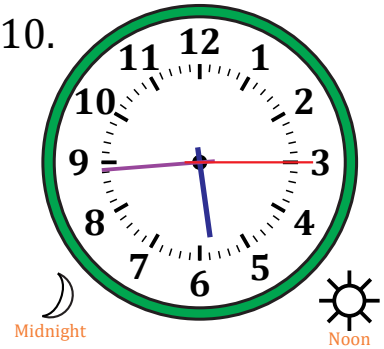

_____

11.
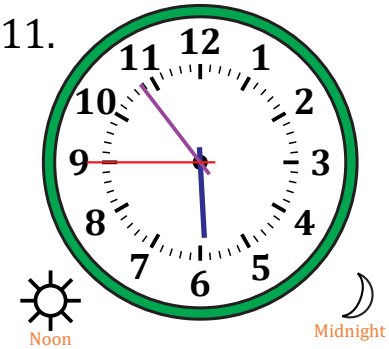

_____

12.
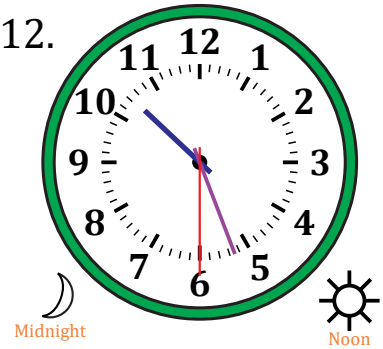

_____

Reading Time on Analog Clocks (G) Answers

Name: _____ Date: _____

Read each time and write it in the space under the clock.

1. 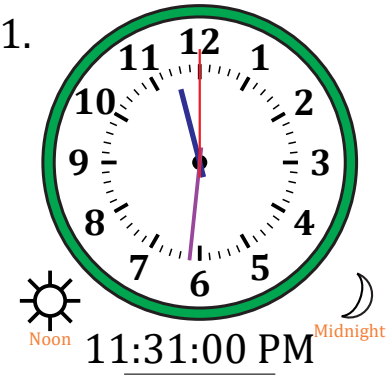

11:31:00 PM

2. 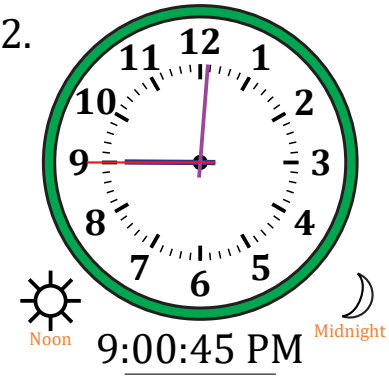

9:00:45 PM

3. 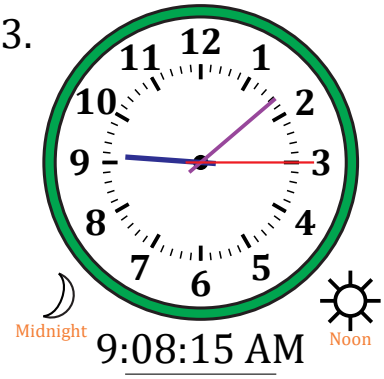

9:08:15 AM

4. 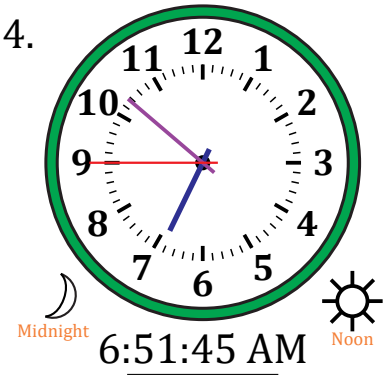

6:51:45 AM

5. 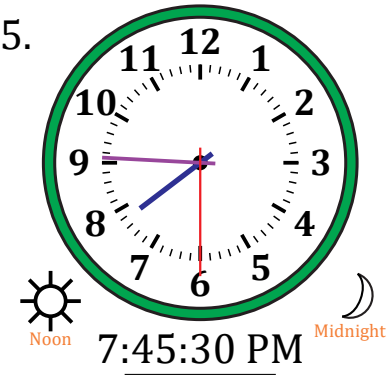

7:45:30 PM

6. 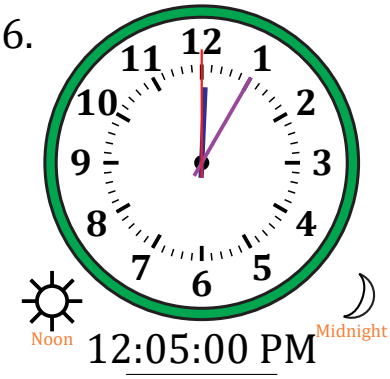

12:05:00 PM

7. 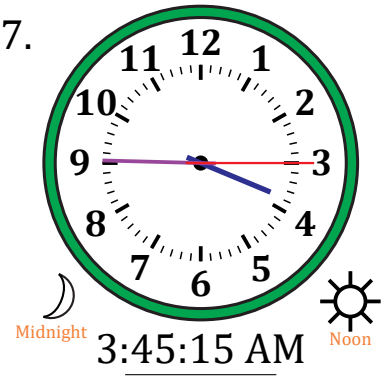

3:45:15 AM

8. 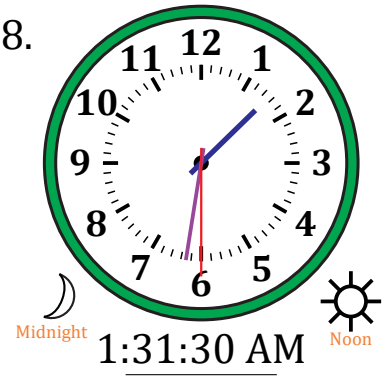

1:31:30 AM

9. 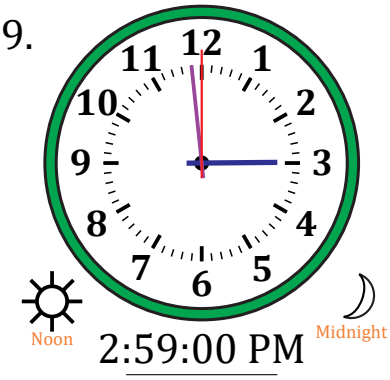

2:59:00 PM

10. 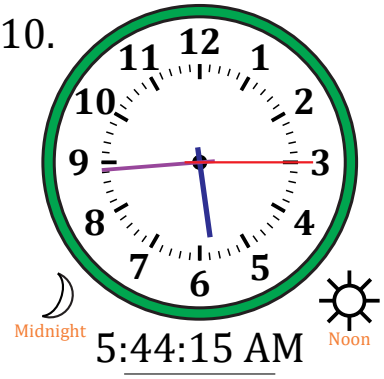

5:44:15 AM

11. 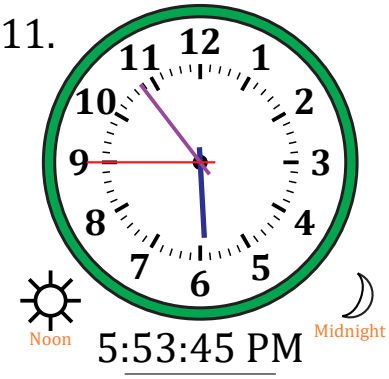

5:53:45 PM

12. 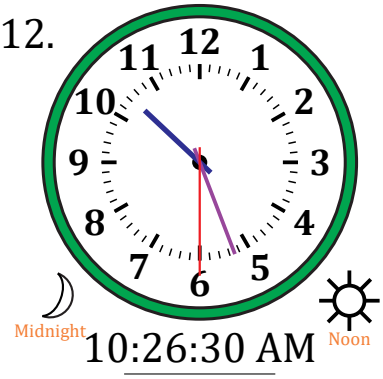

10:26:30 AM

Reading Time on Analog Clocks (H)

Name: _____ Date: _____

Read each time and write it in the space under the clock.

1.
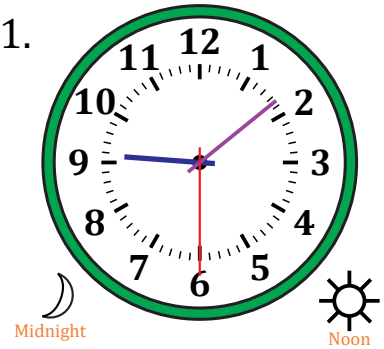

_____

2.
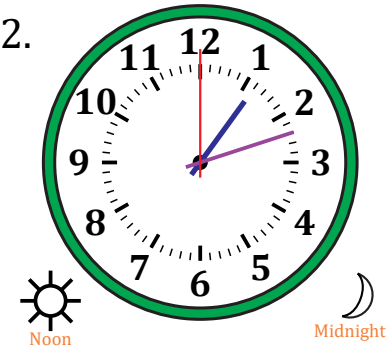

_____

3.
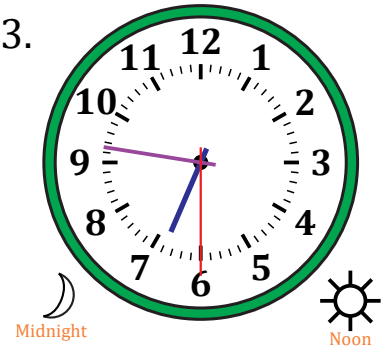

_____

4.
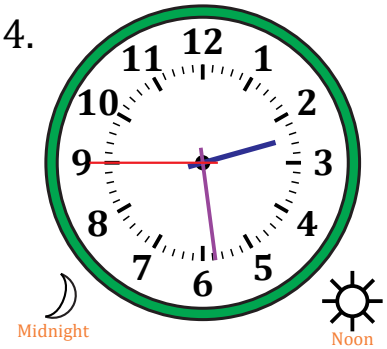

_____

5.
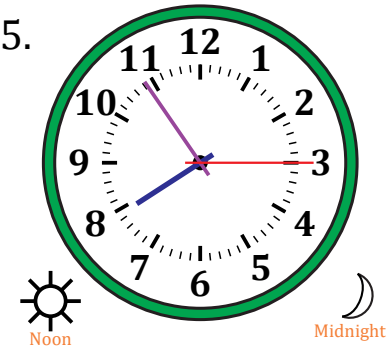

_____

6.
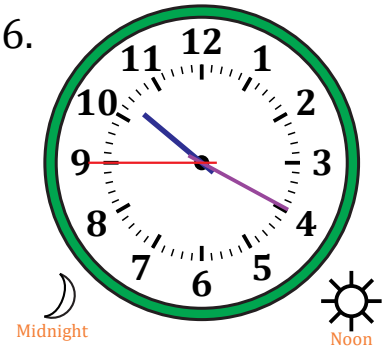

_____

7.
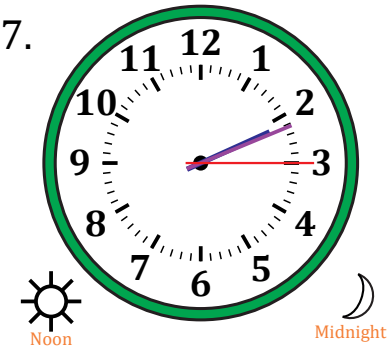

_____

8.
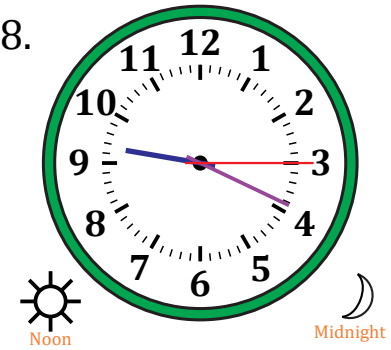

_____

9.
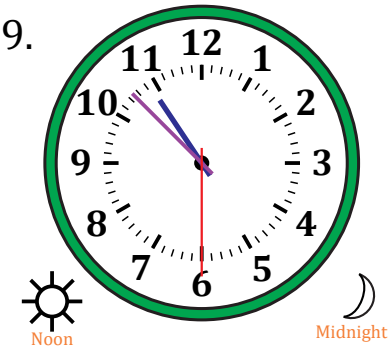

_____

10.
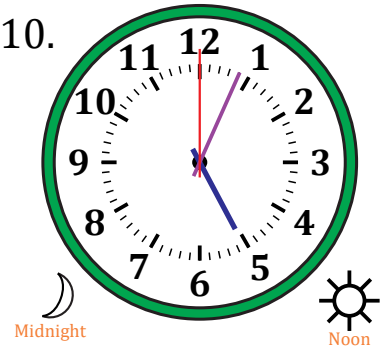

_____

11.
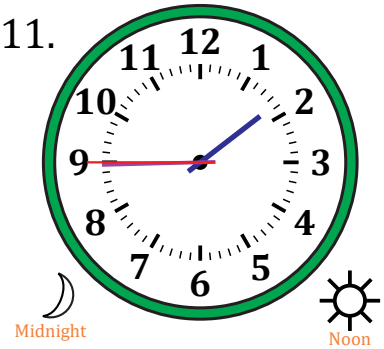

_____

12.
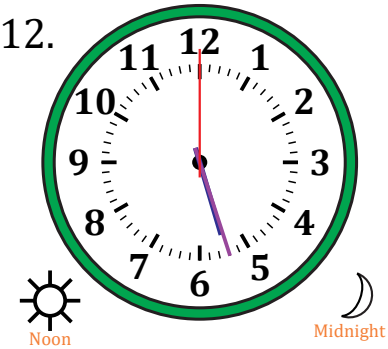

_____

Reading Time on Analog Clocks (H) Answers

Name: _____ Date: _____

Read each time and write it in the space under the clock.

1. 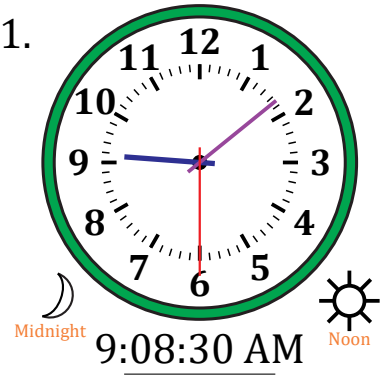

9:08:30 AM

2. 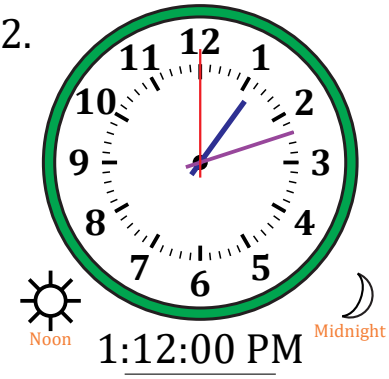

1:12:00 PM

3. 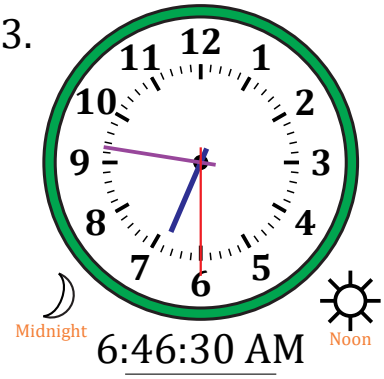

6:46:30 AM

4. 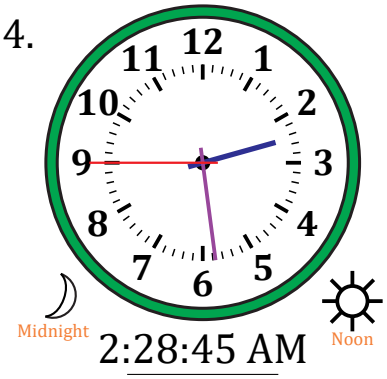

2:28:45 AM

5. 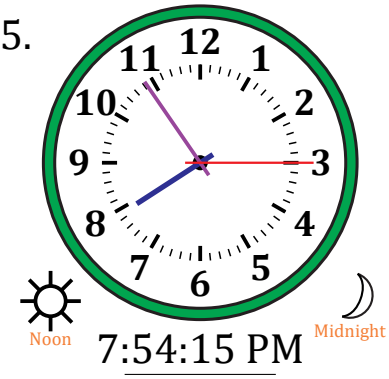

7:54:15 PM

6. 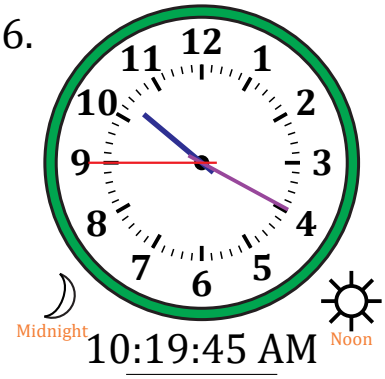

10:19:45 AM

7. 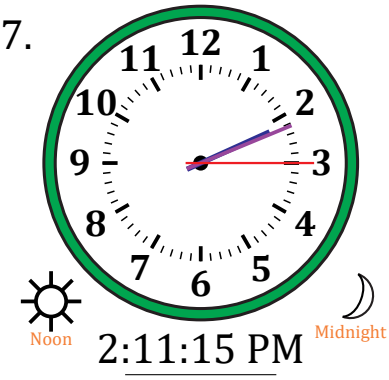

2:11:15 PM

8. 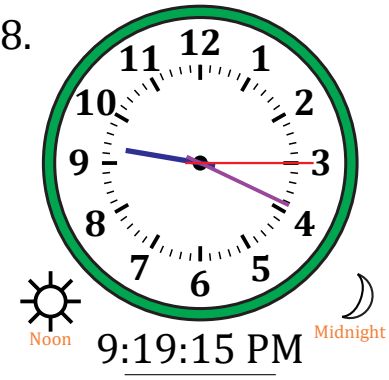

9:19:15 PM

9. 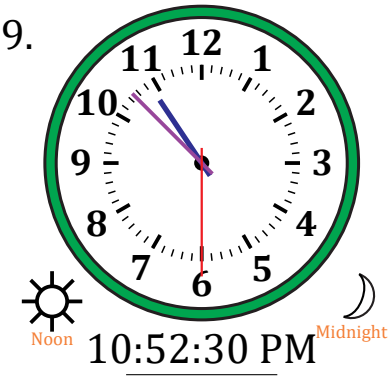

10:52:30 PM

10. 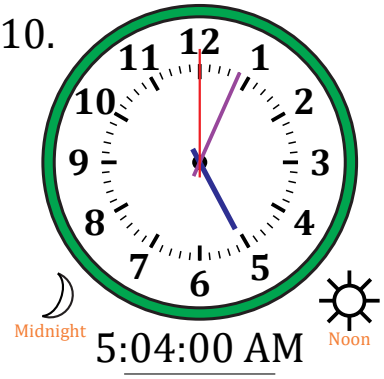

5:04:00 AM

11. 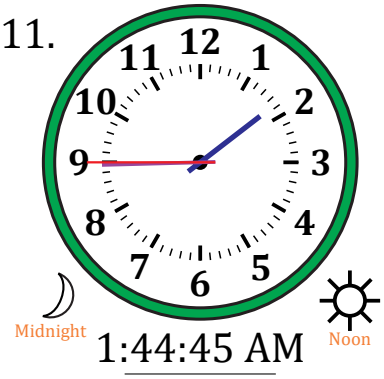

1:44:45 AM

12. 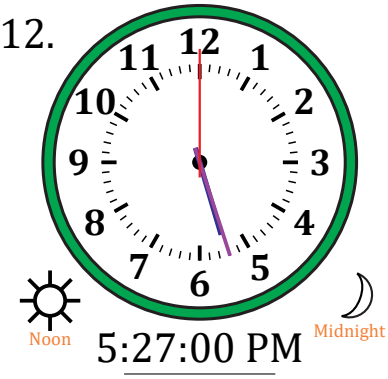

5:27:00 PM

Reading Time on Analog Clocks (I)

Name: _____ Date: _____

Read each time and write it in the space under the clock.

1.
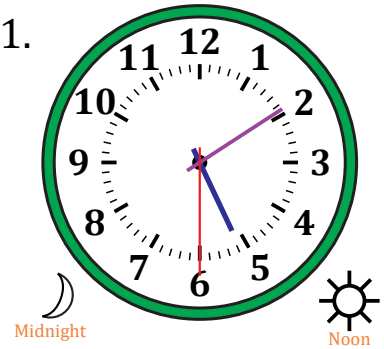

_____

2.
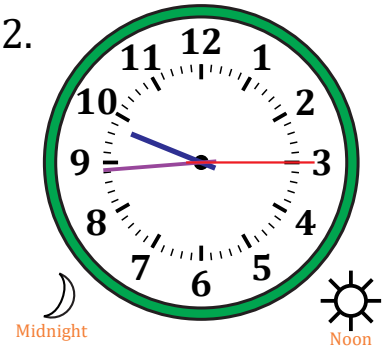

_____

3.
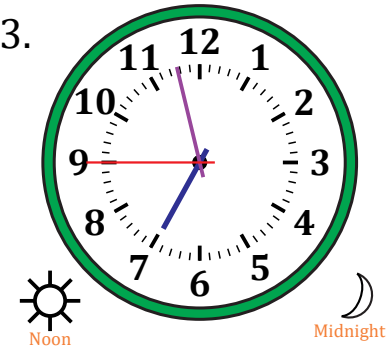

_____

4.
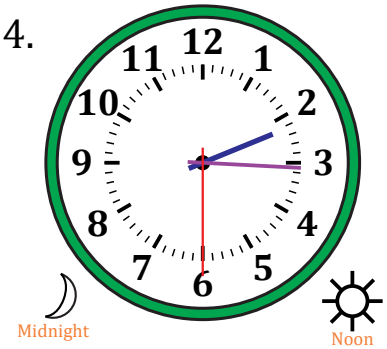

_____

5.
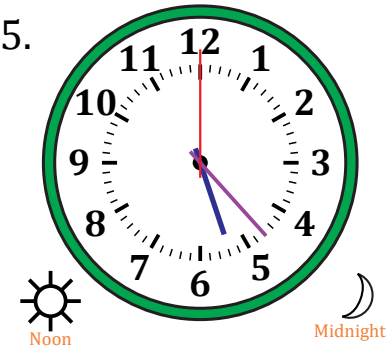

_____

6.
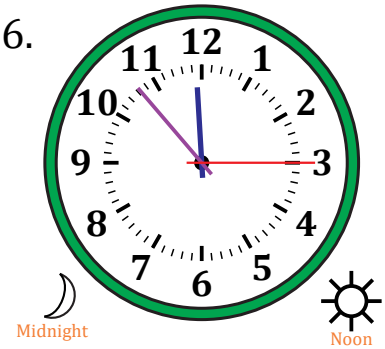

_____

7.
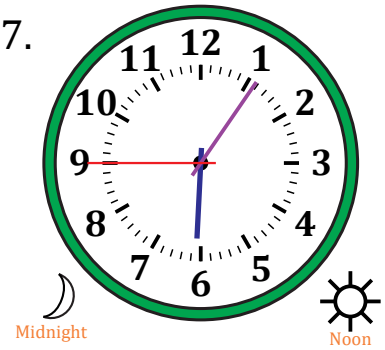

_____

8.
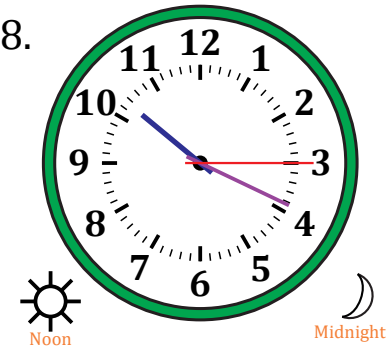

_____

9.
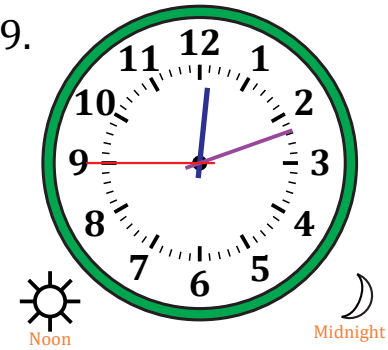

_____

10.
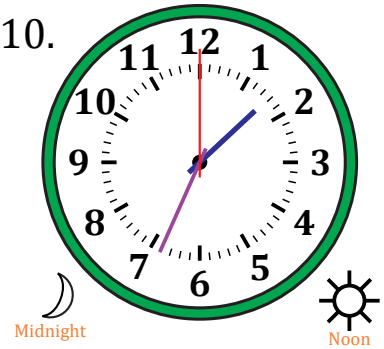

_____

11.
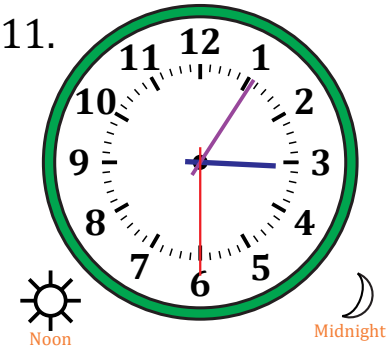

_____

12.
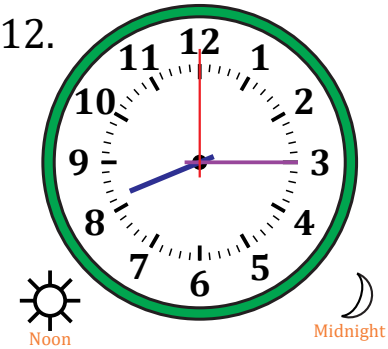

_____

Reading Time on Analog Clocks (I) Answers

Name: _____ Date: _____

Read each time and write it in the space under the clock.

1. 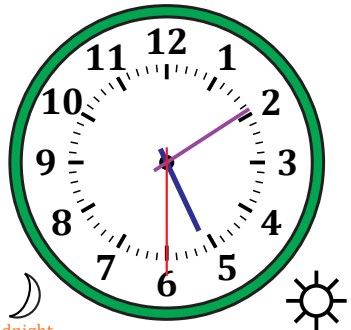

5:09:30 AM

2. 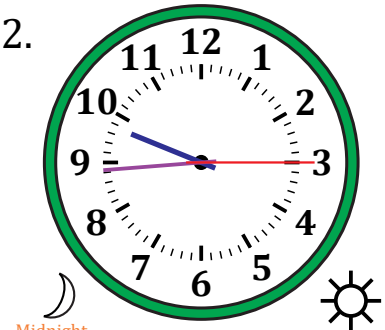

9:44:15 AM

3. 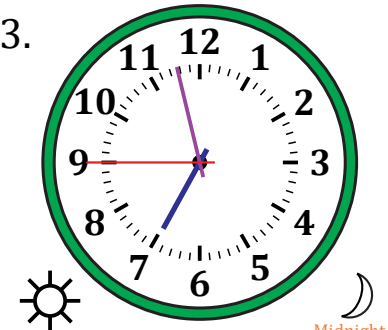

6:57:45 PM

4. 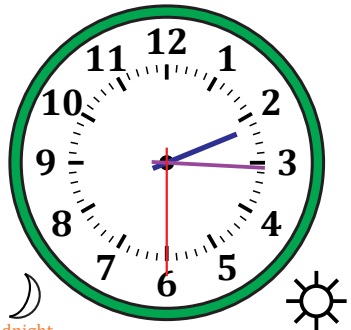

2:15:30 AM

5. 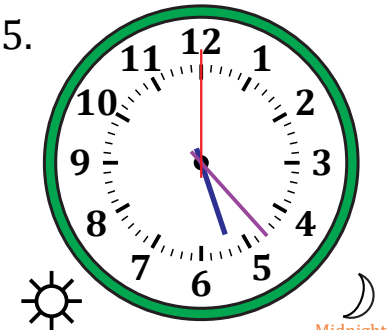

5:23:00 PM

6. 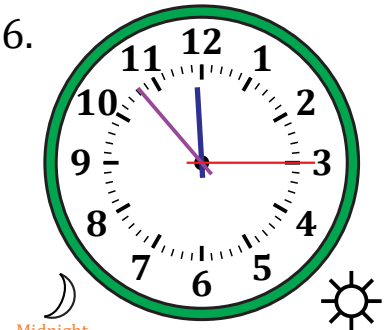

11:53:15 AM

7. 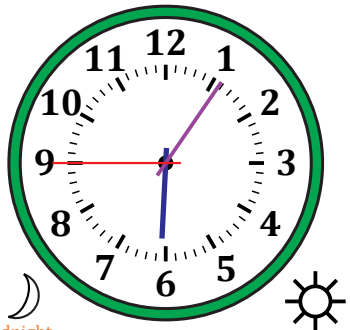

6:05:45 AM

8. 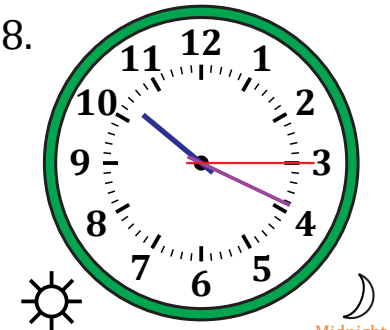

10:19:15 PM

9. 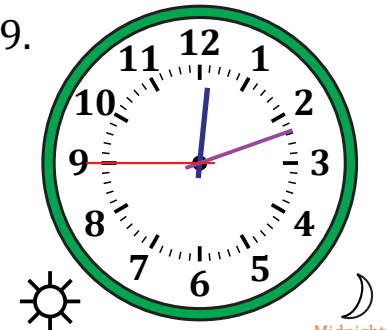

12:11:45 PM

10. 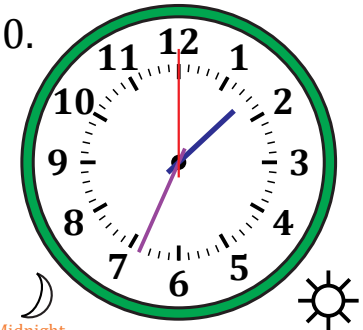

1:34:00 AM

11. 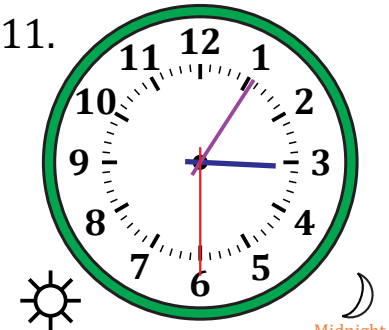

3:05:30 PM

12. 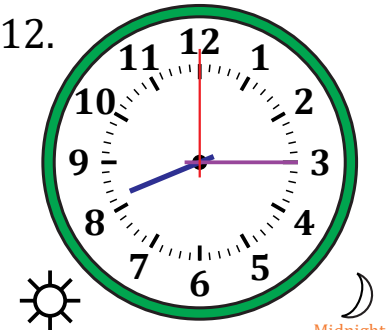

8:15:00 PM

Reading Time on Analog Clocks (J)

Name: _____ Date: _____

Read each time and write it in the space under the clock.

1.
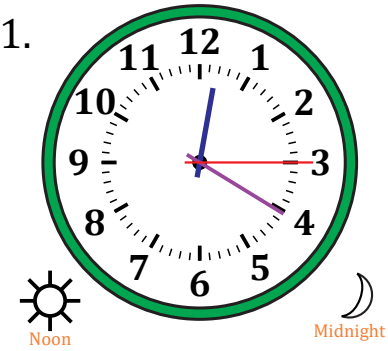

_____

2.
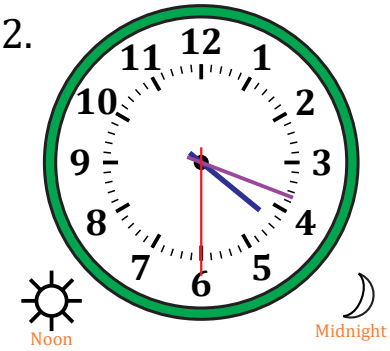

_____

3.
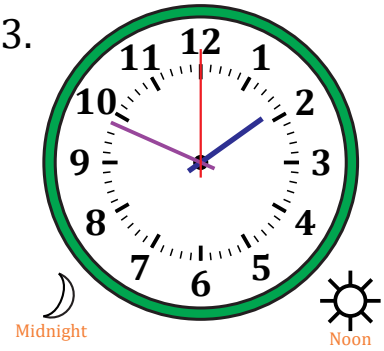

_____

4.
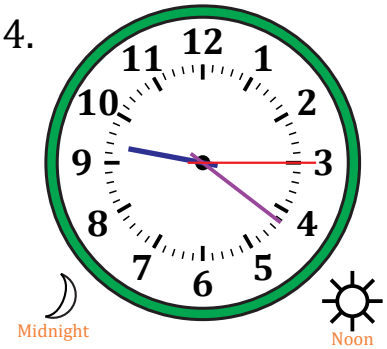

_____

5.
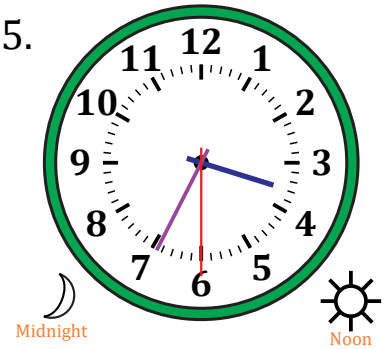

_____

6.
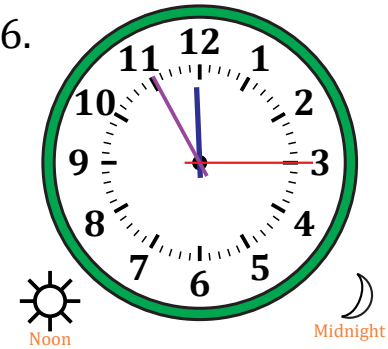

_____

7.
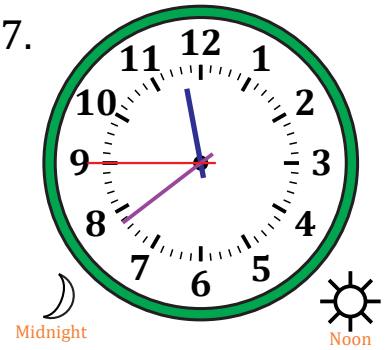

_____

8.
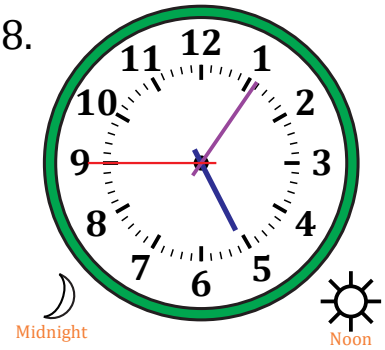

_____

9.
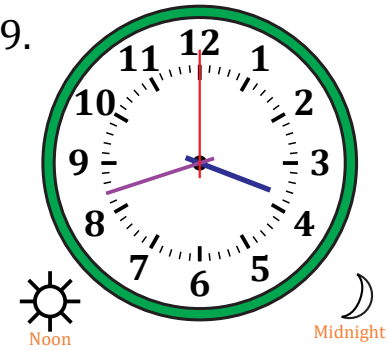

_____

10.
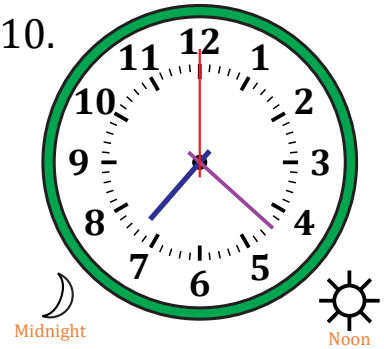

_____

11.
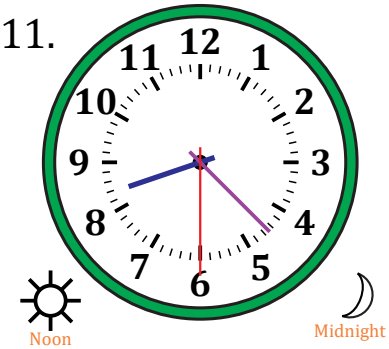

_____

12.
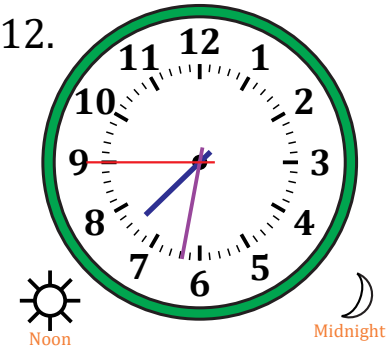

_____

Reading Time on Analog Clocks (J) Answers

Name: _____ Date: _____

Read each time and write it in the space under the clock.

1.
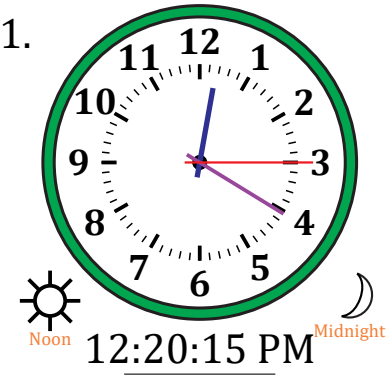

12:20:15 PM

2.
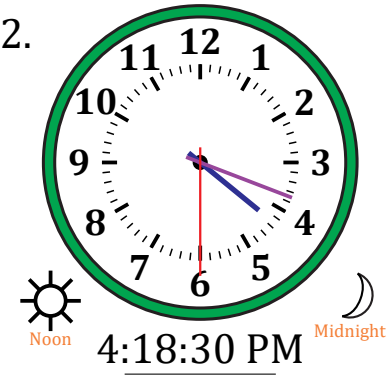

4:18:30 PM

3.
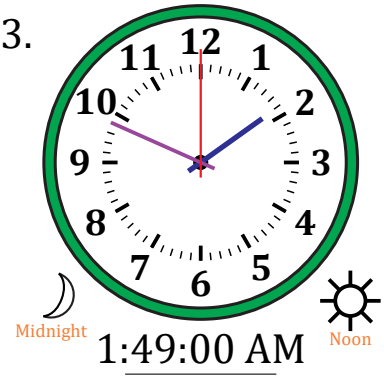

1:49:00 AM

4.
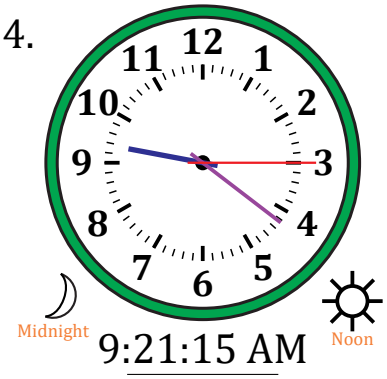

9:21:15 AM

5.
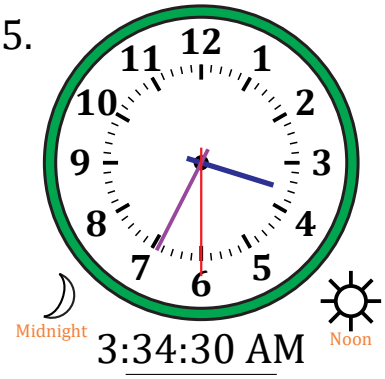

3:34:30 AM

6.
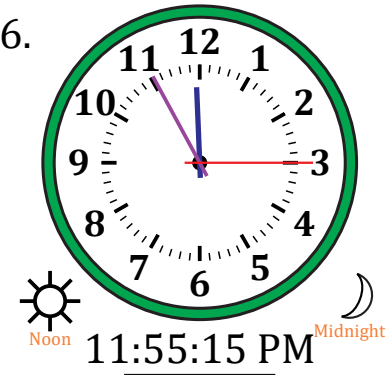

11:55:15 PM

7.
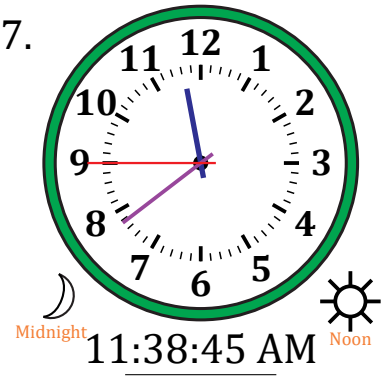

11:38:45 AM

8.
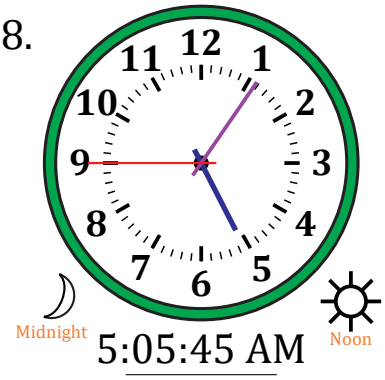

5:05:45 AM

9.
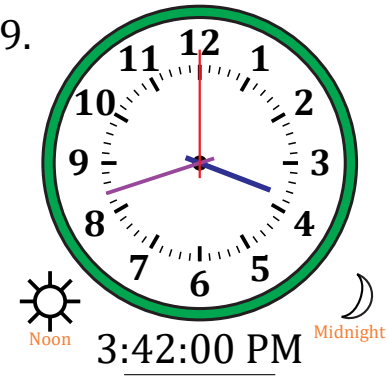

3:42:00 PM

10.
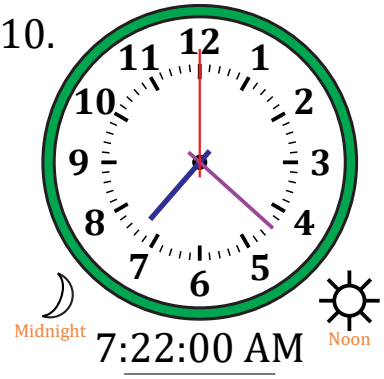

7:22:00 AM

11.
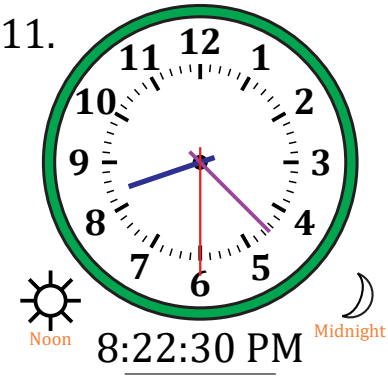

8:22:30 PM

12.
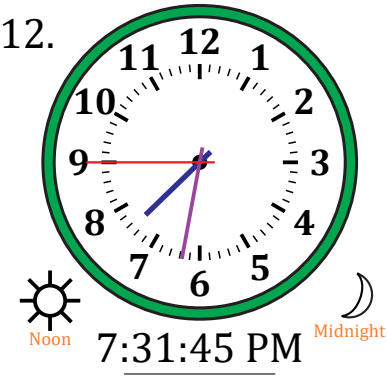

7:31:45 PM