Reading Time on Analog Clocks (A)

Name: _____ Date: _____

Read each time and write it in the space under the clock.

1.

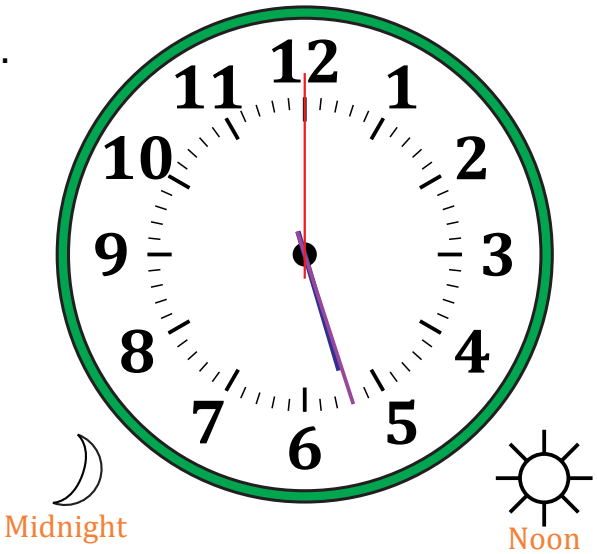

_____

2.

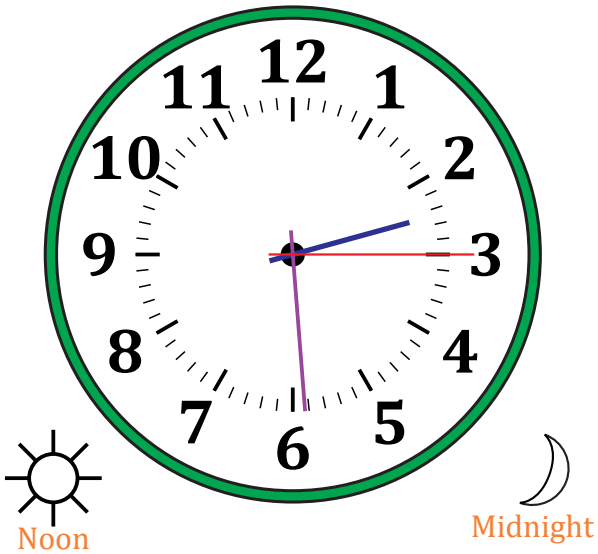

_____

3.

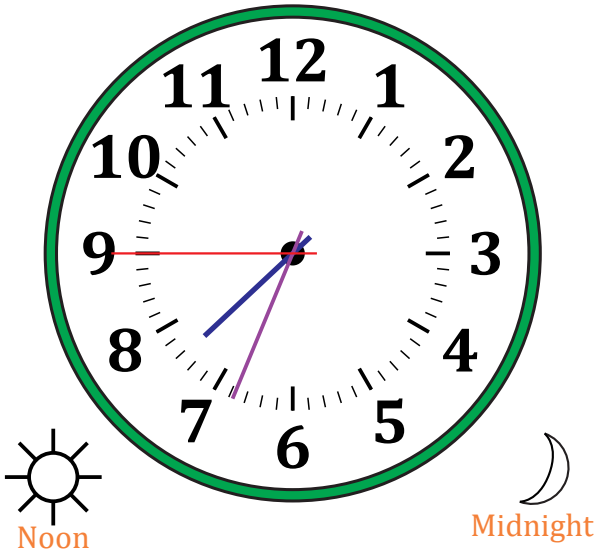

_____

4.

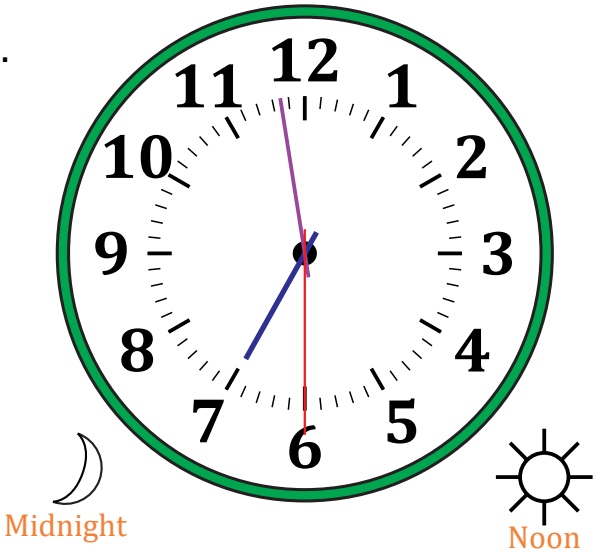

_____

Reading Time on Analog Clocks (A) Answers

Name: _____ Date: _____

Read each time and write it in the space under the clock.

1.

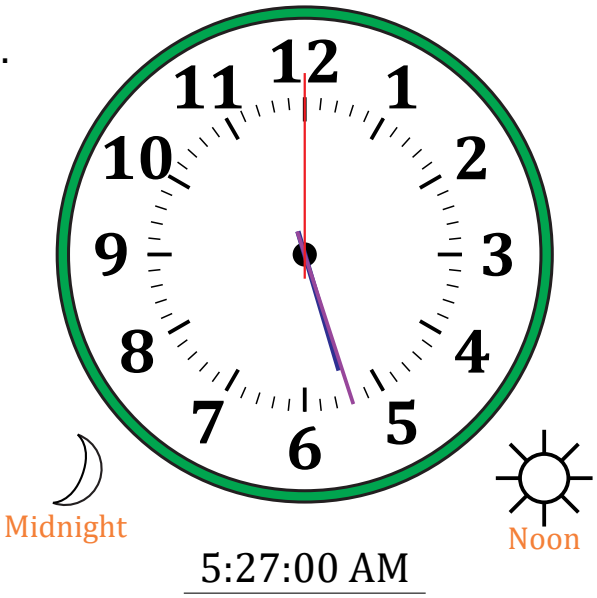

5:27:00 AM

2.

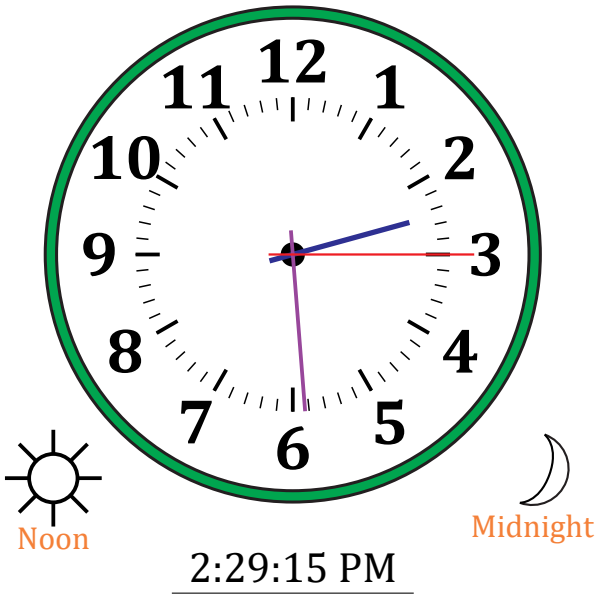

2:29:15 PM

3.

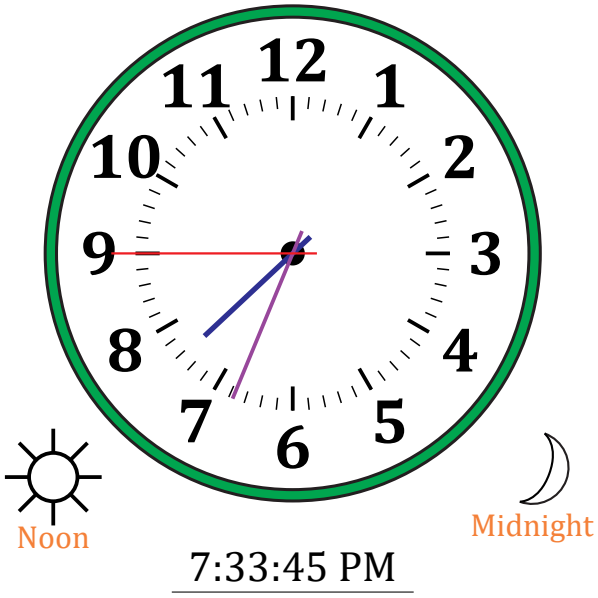

7:33:45 PM

4.

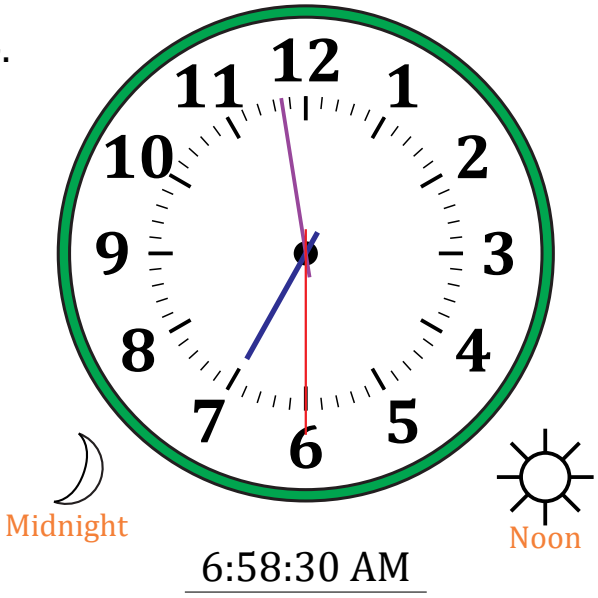

6:58:30 AM

Reading Time on Analog Clocks (B)

Name: _____ Date: _____

Read each time and write it in the space under the clock.

1.

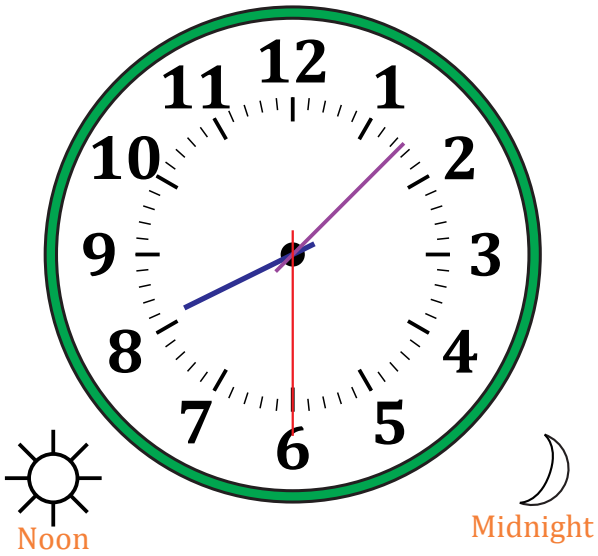

_____

2.

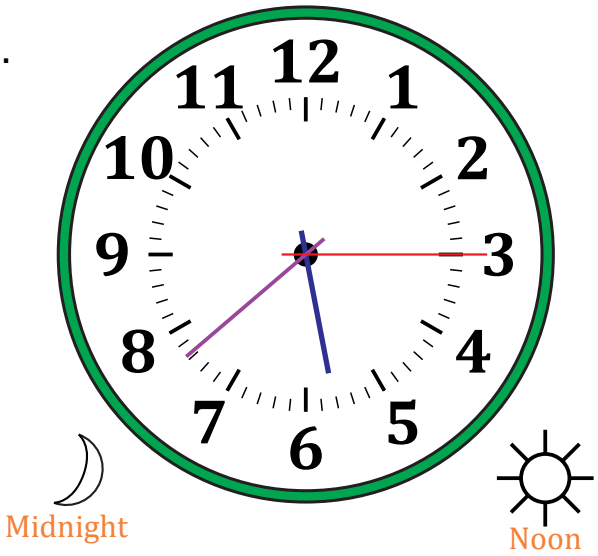

_____

3.

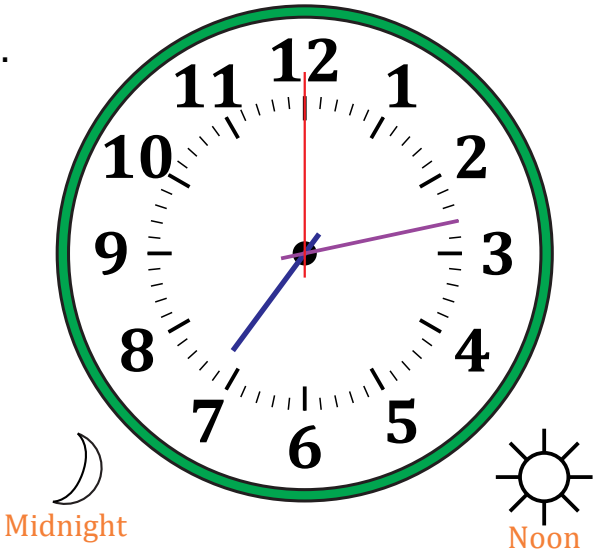

_____

4.

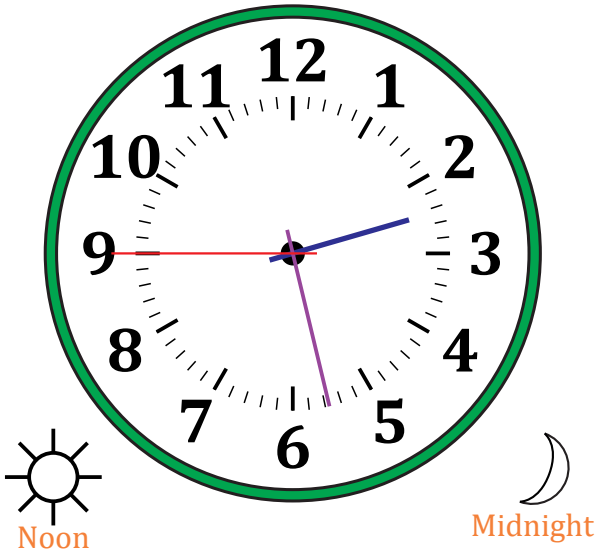

_____

Reading Time on Analog Clocks (B) Answers

Name: _____ Date: _____

Read each time and write it in the space under the clock.

1.

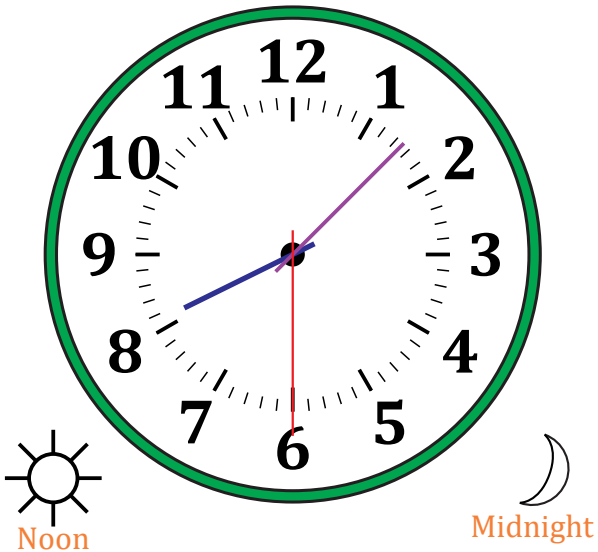

8:07:30 PM

2.

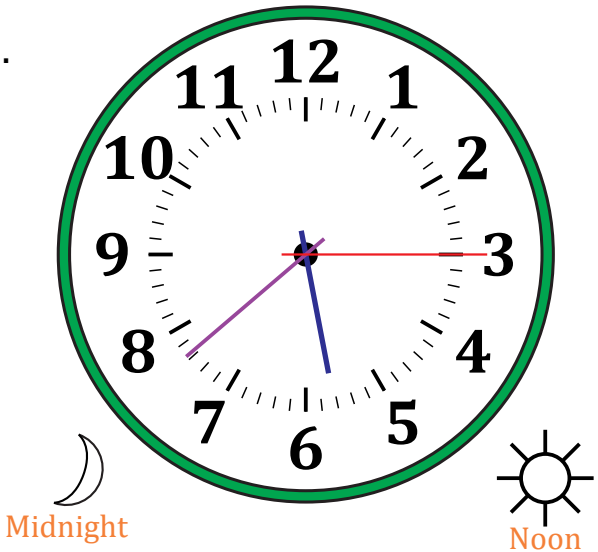

5:38:15 AM

3.

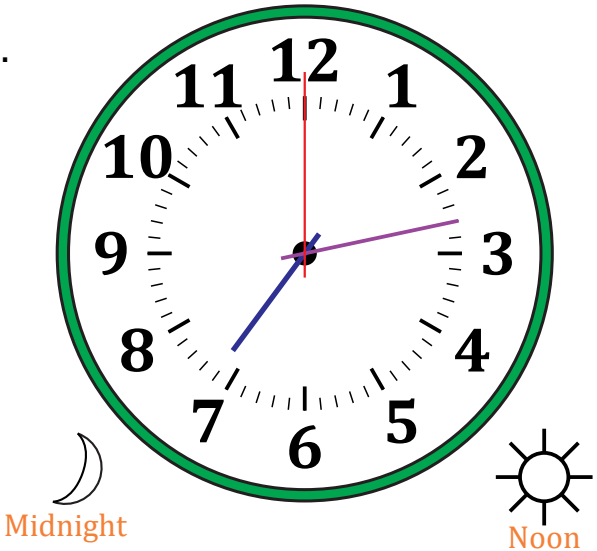

7:13:00 AM

4.

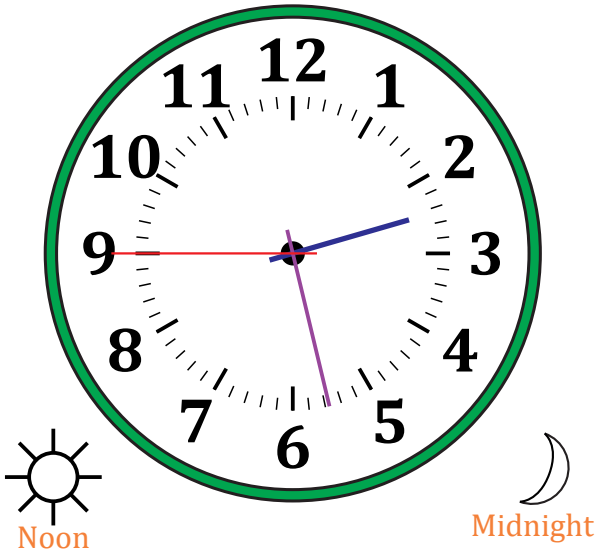

2:27:45 PM

Reading Time on Analog Clocks (C)

Name: _____ Date: _____

Read each time and write it in the space under the clock.

1.

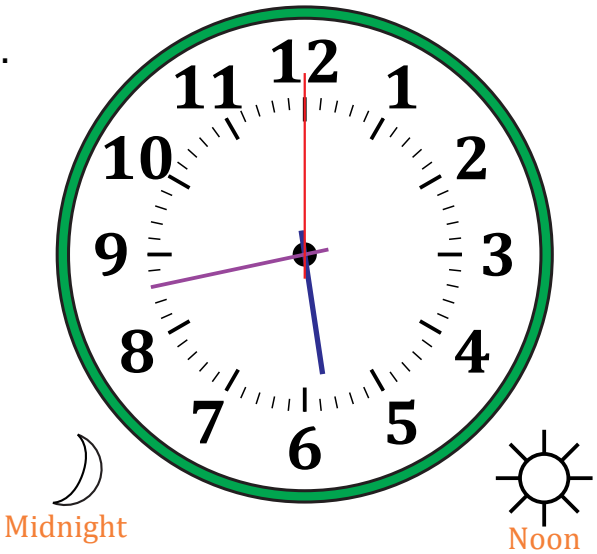

_____

2.

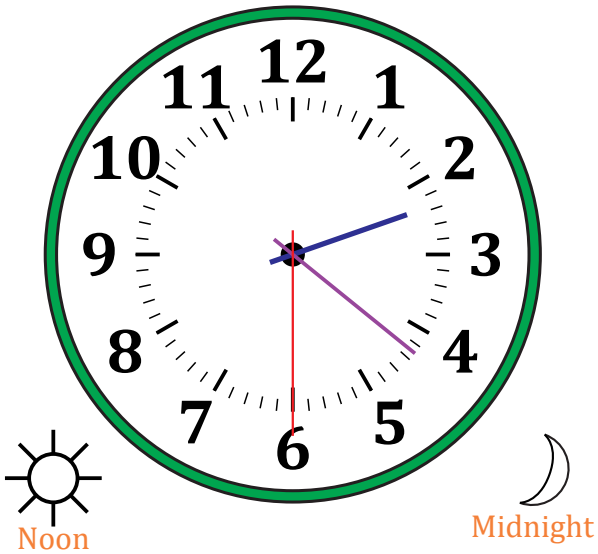

_____

3.

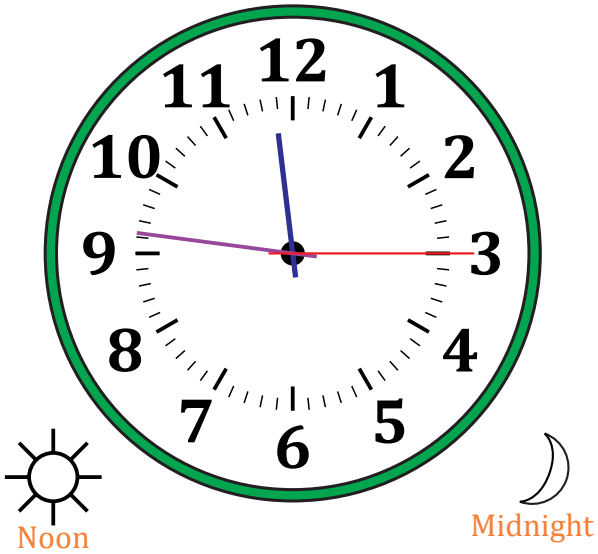

_____

4.

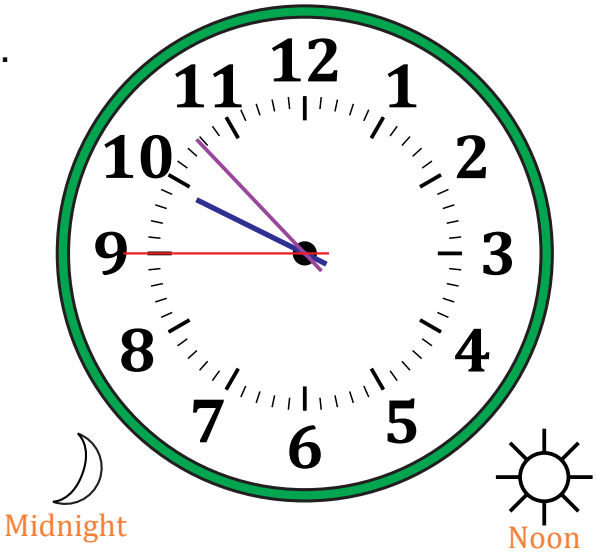

_____

Reading Time on Analog Clocks (C) Answers

Name: _____ Date: _____

Read each time and write it in the space under the clock.

1.

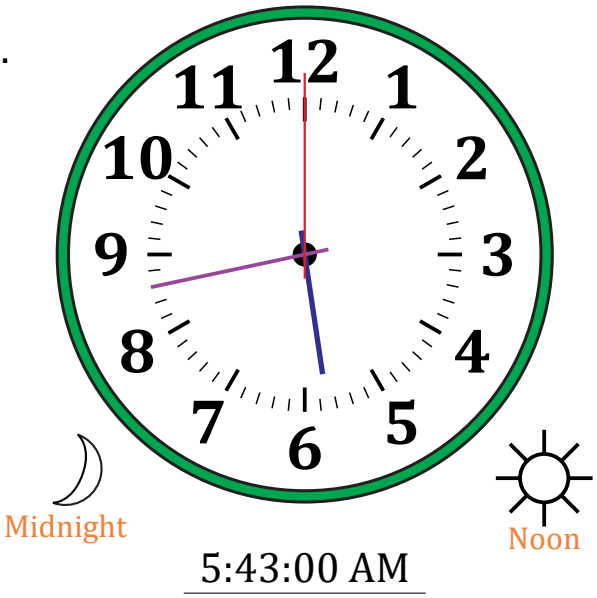

5:43:00 AM

2.

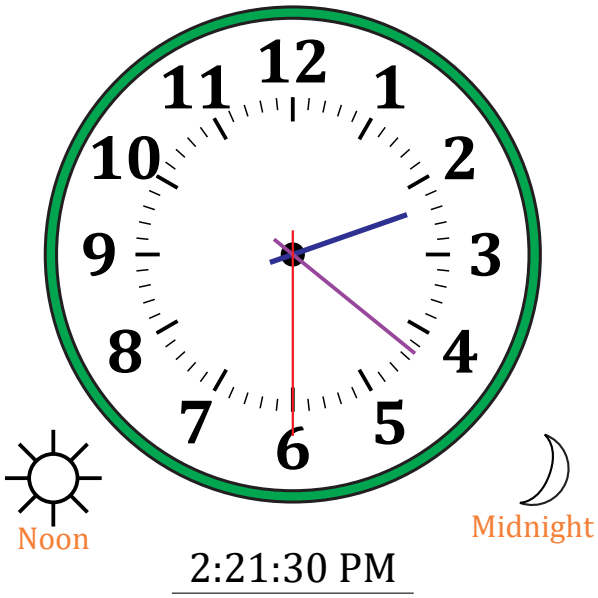

2:21:30 PM

3.

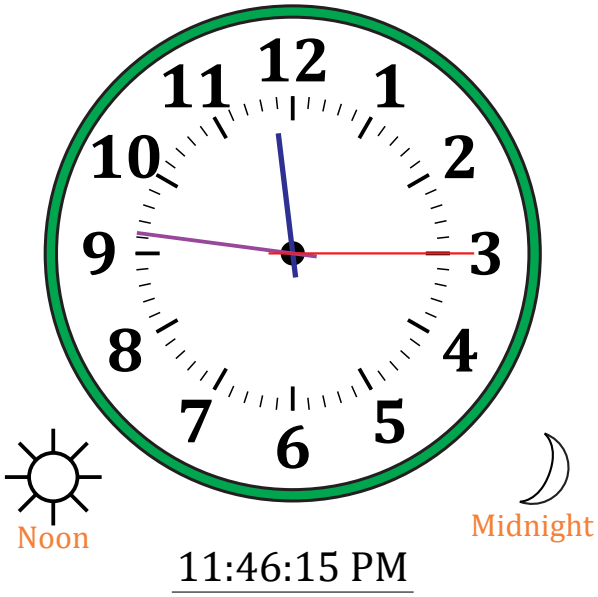

11:46:15 PM

4.

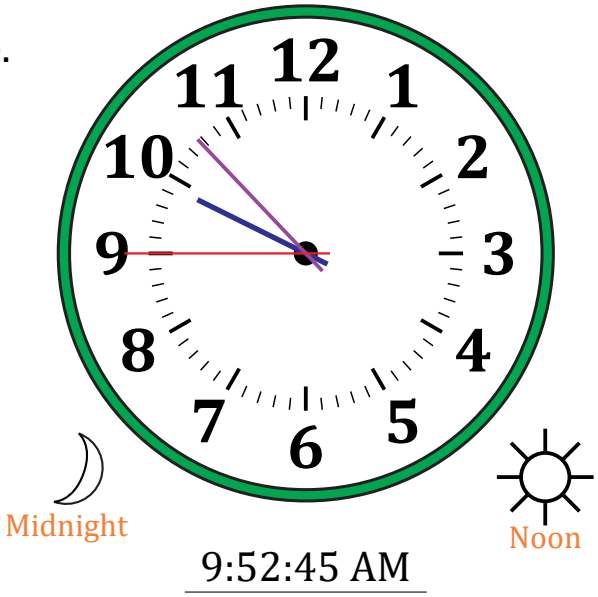

9:52:45 AM

Reading Time on Analog Clocks (D)

Name: _____ Date: _____

Read each time and write it in the space under the clock.

1.

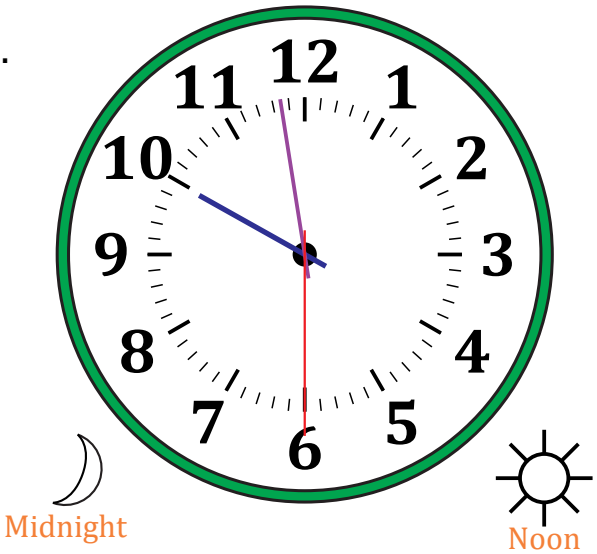

_____

2.

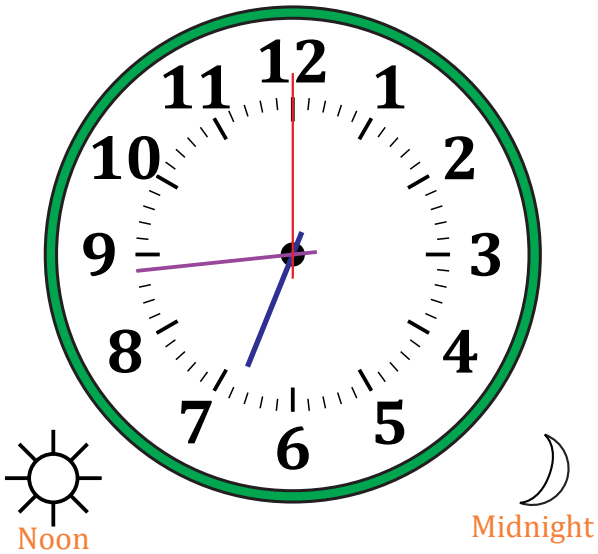

_____

3.

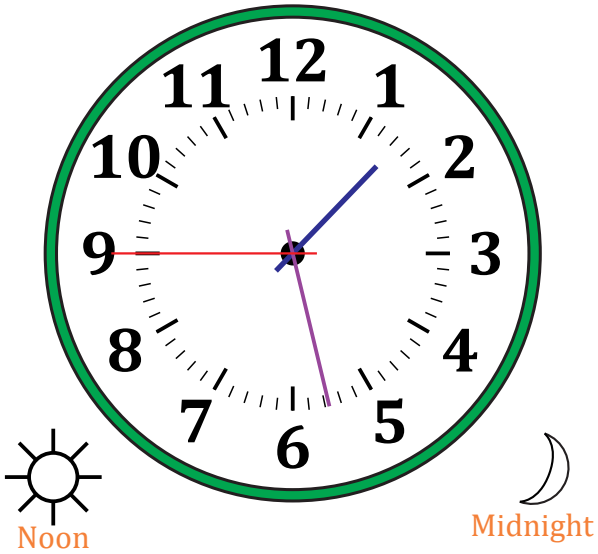

_____

4.

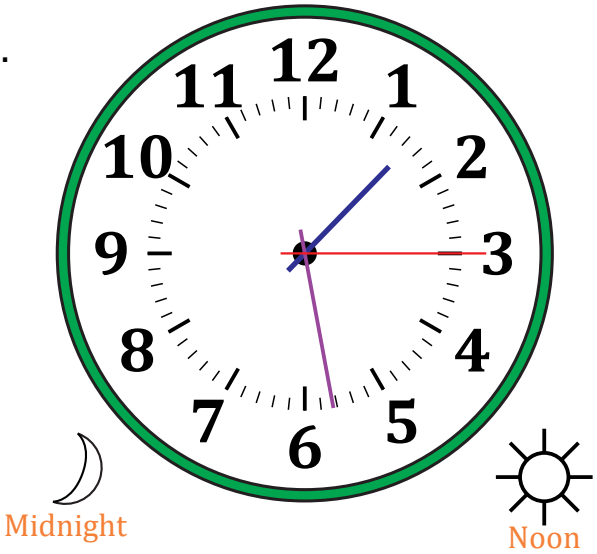

_____

Reading Time on Analog Clocks (D) Answers

Name: _____ Date: _____

Read each time and write it in the space under the clock.

1.

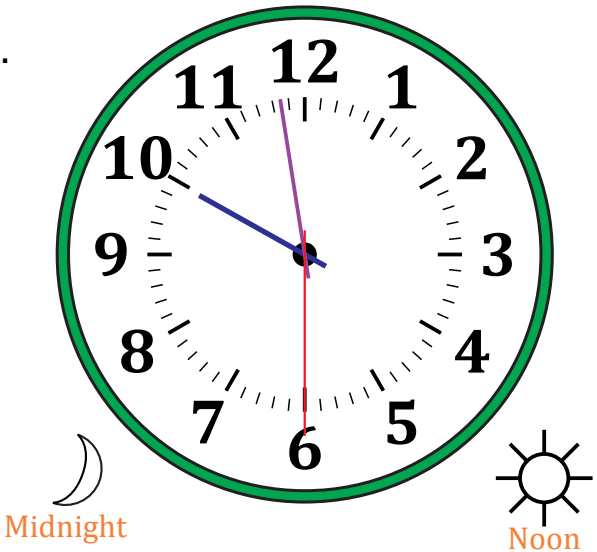

9:58:30 AM

2.

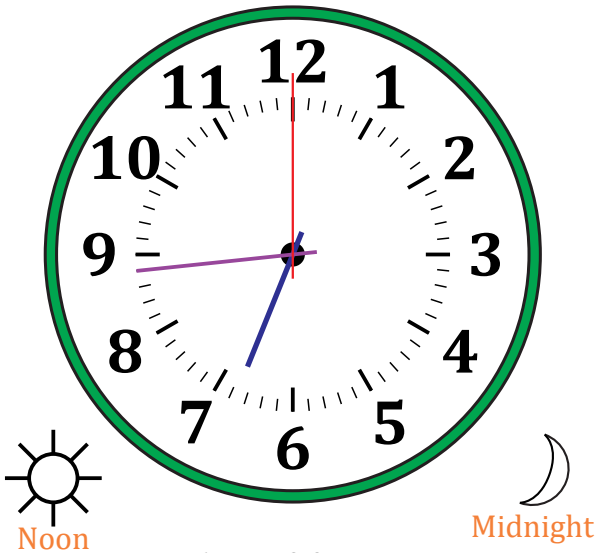

6:44:00 PM

3.

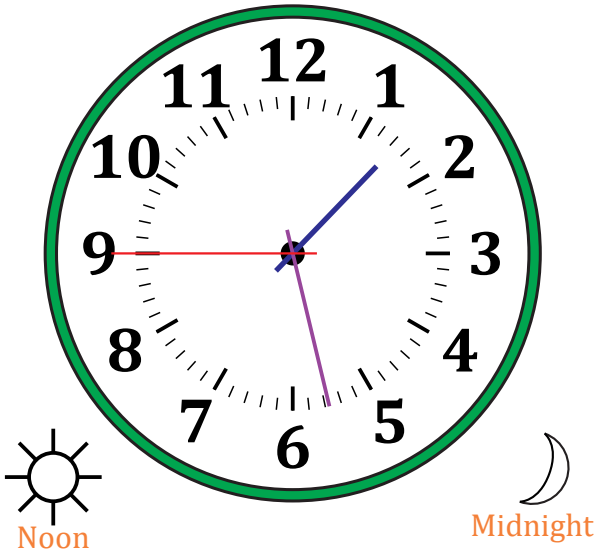

1:27:45 PM

4.

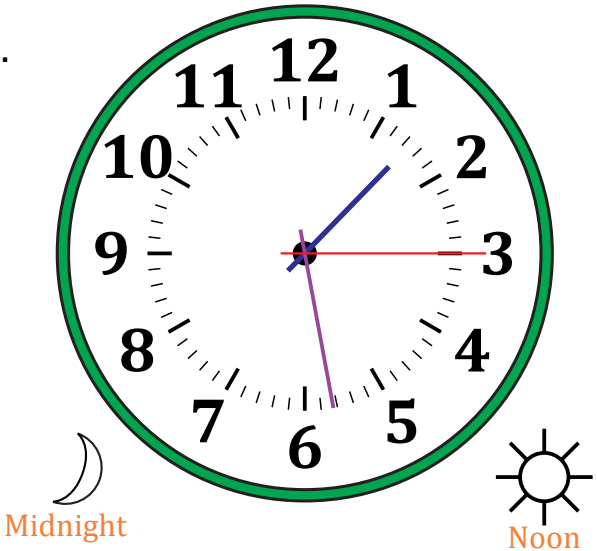

1:28:15 AM

Reading Time on Analog Clocks (E)

Name: _____ Date: _____

Read each time and write it in the space under the clock.

1.

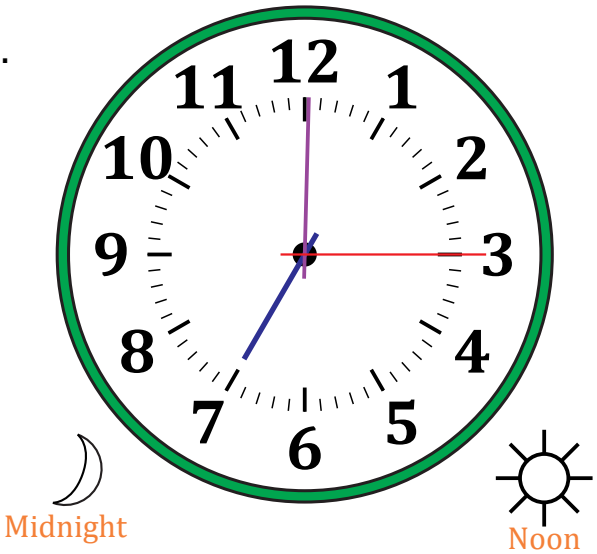

_____

2.

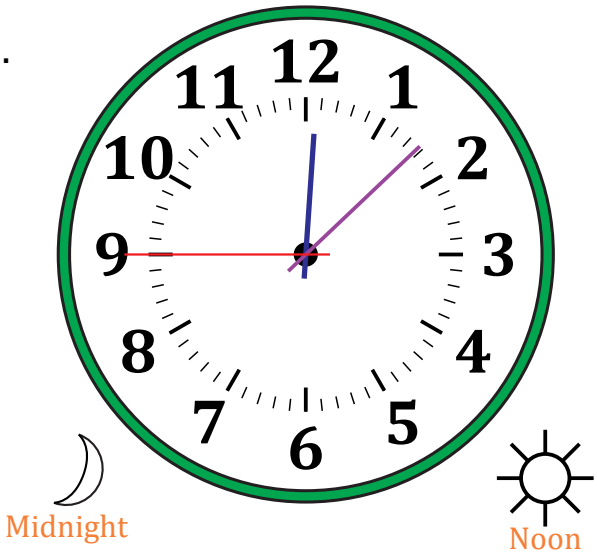

_____

3.

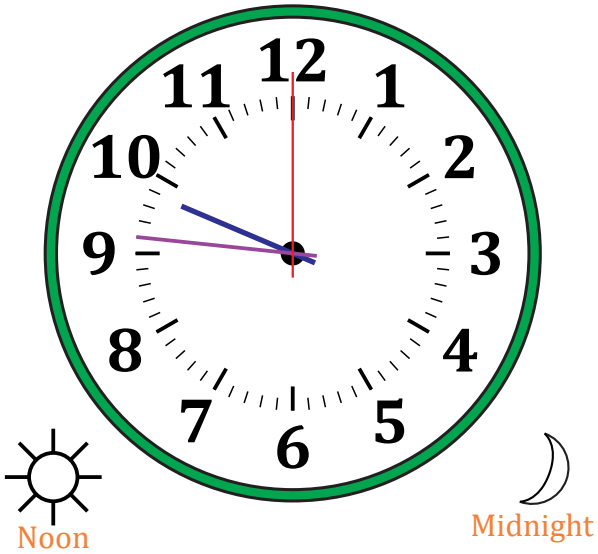

_____

4.

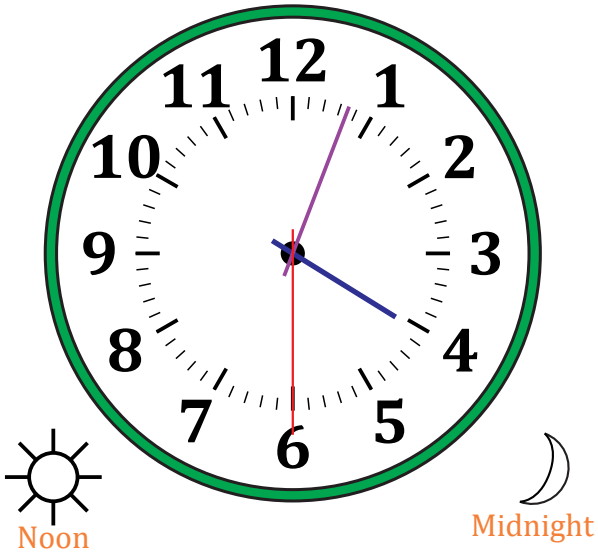

_____

Reading Time on Analog Clocks (E) Answers

Name: _____ Date: _____

Read each time and write it in the space under the clock.

1.

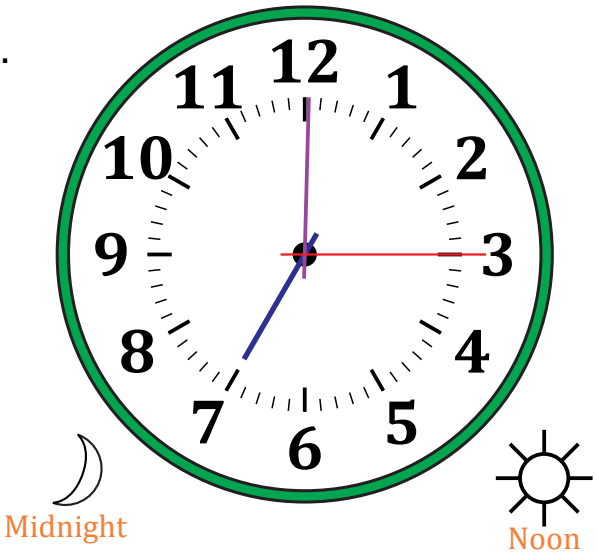

7:00:15 AM

2.

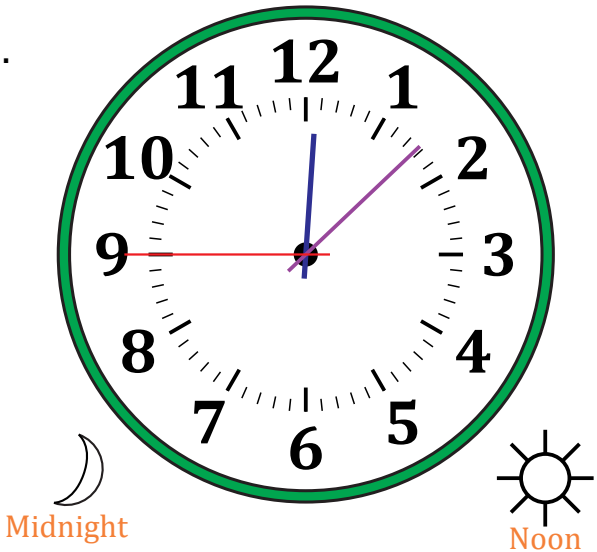

12:07:45 AM

3.

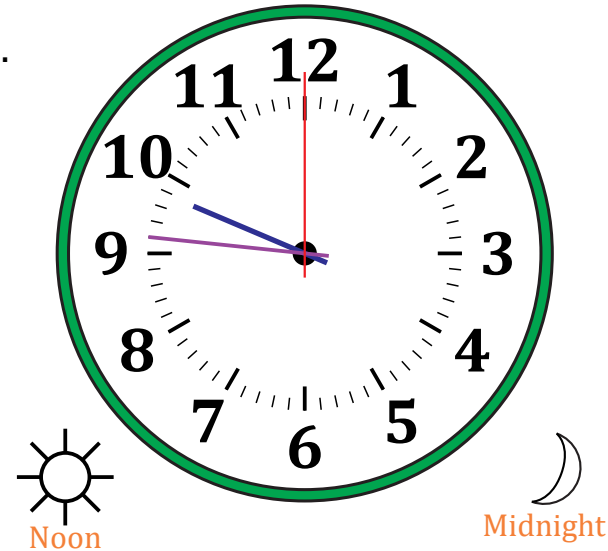

9:46:00 PM

4.

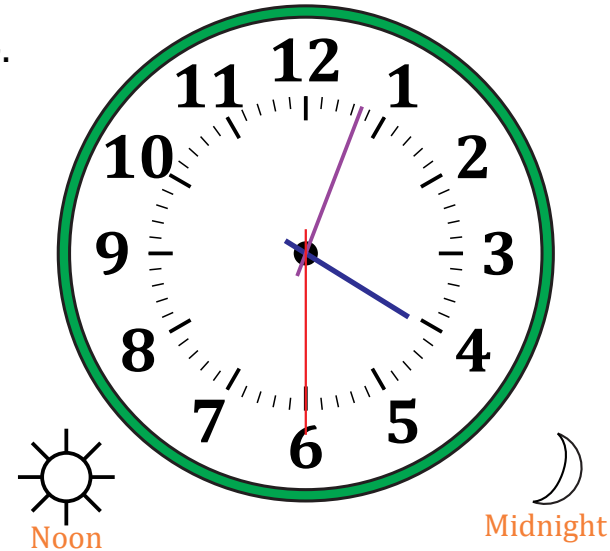

4:03:30 PM

Reading Time on Analog Clocks (F)

Name: _____ Date: _____

Read each time and write it in the space under the clock.

1.

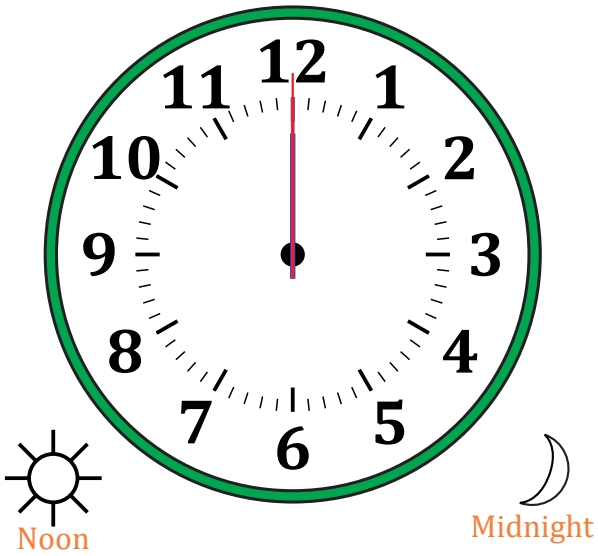

_____

2.

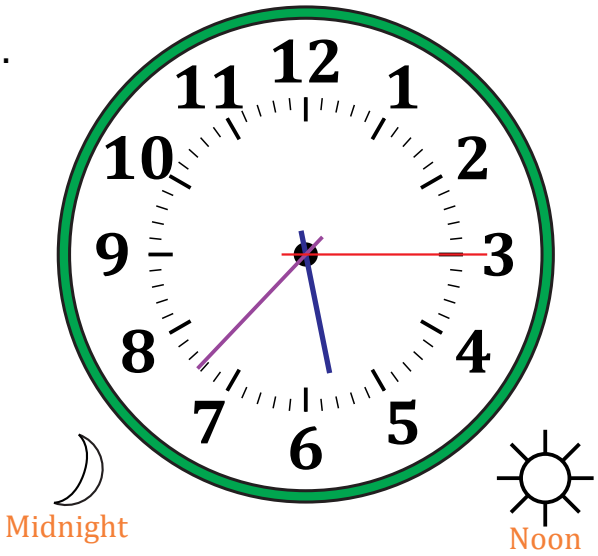

_____

3.

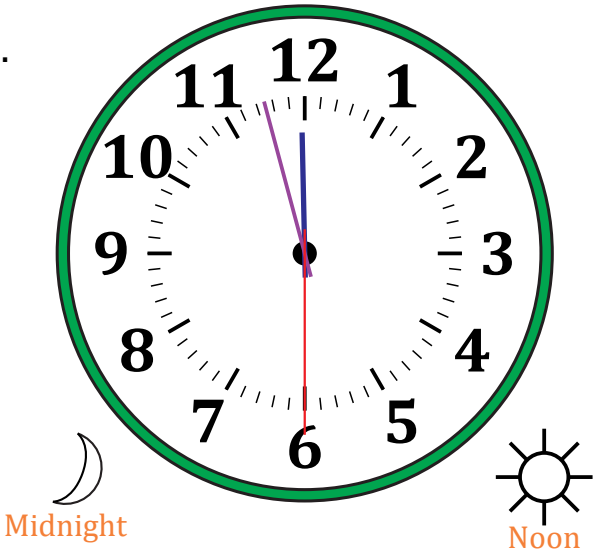

_____

4.

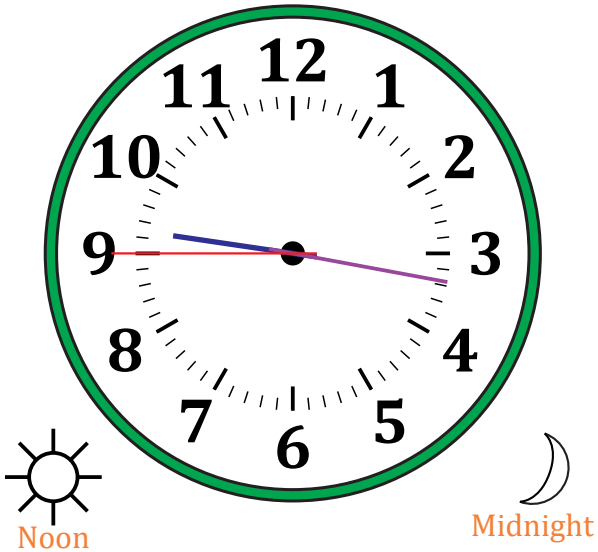

_____

Reading Time on Analog Clocks (F) Answers

Name: _____ Date: _____

Read each time and write it in the space under the clock.

1.

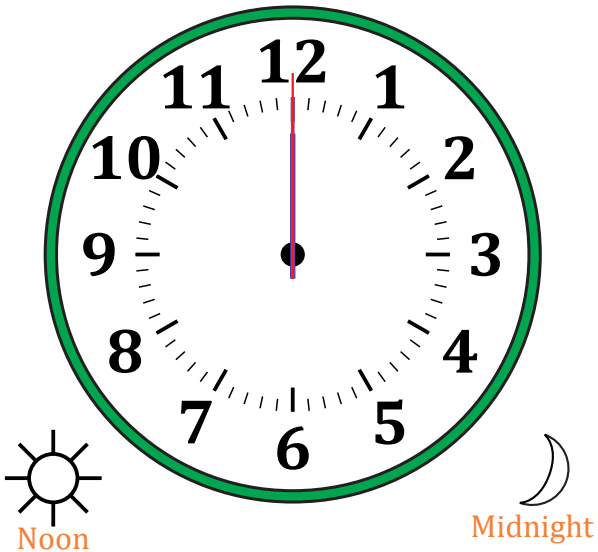

12:00:00 PM

2.

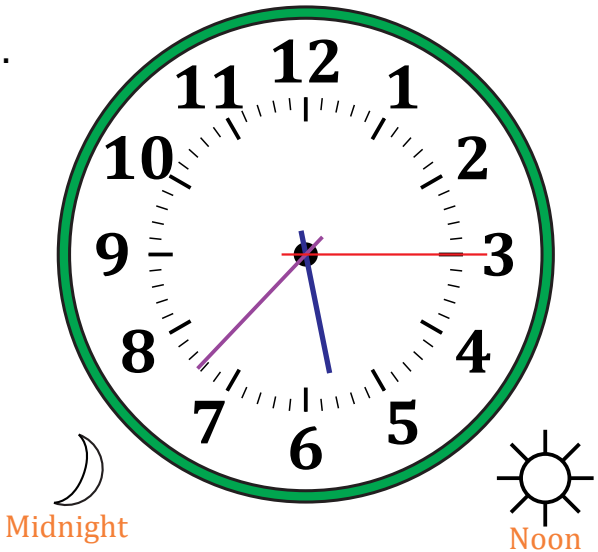

5:37:15 AM

3.

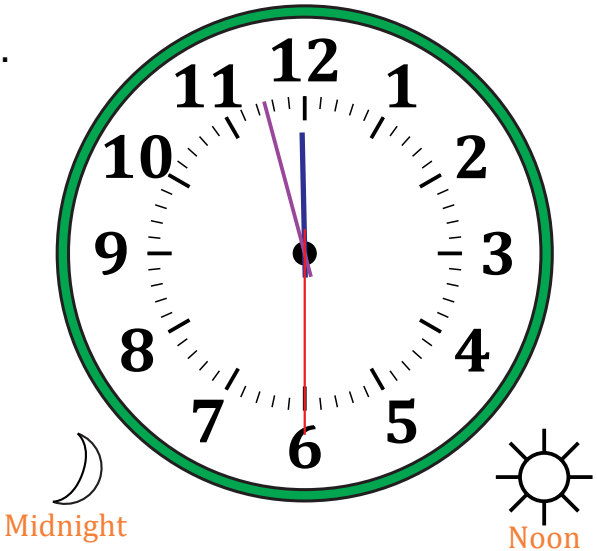

11:57:30 AM

4.

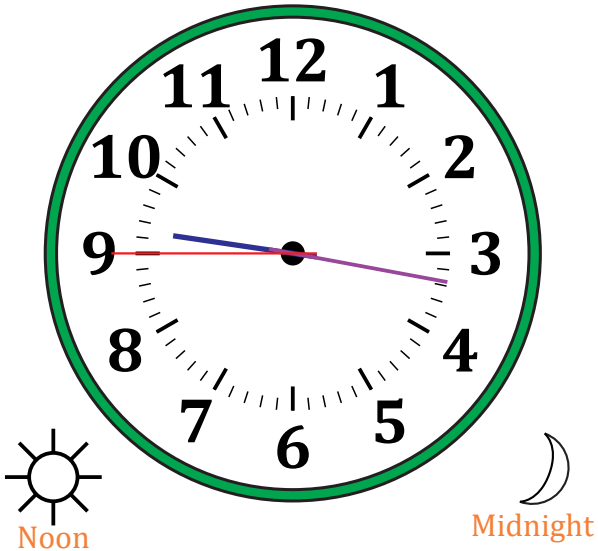

9:16:45 PM

Reading Time on Analog Clocks (G)

Name: _____ Date: _____

Read each time and write it in the space under the clock.

1.

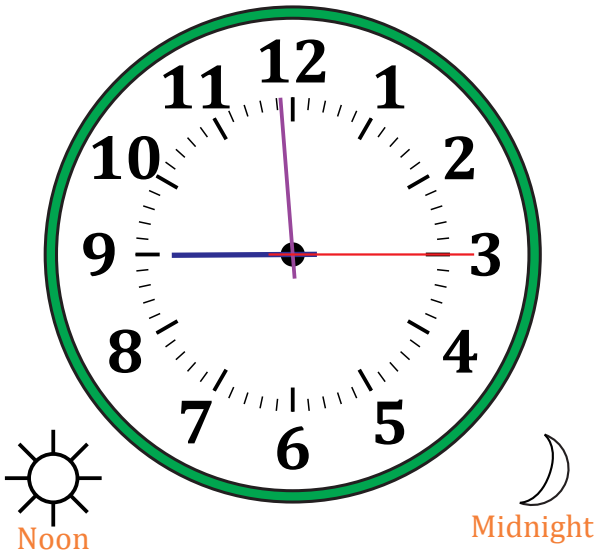

_____

2.

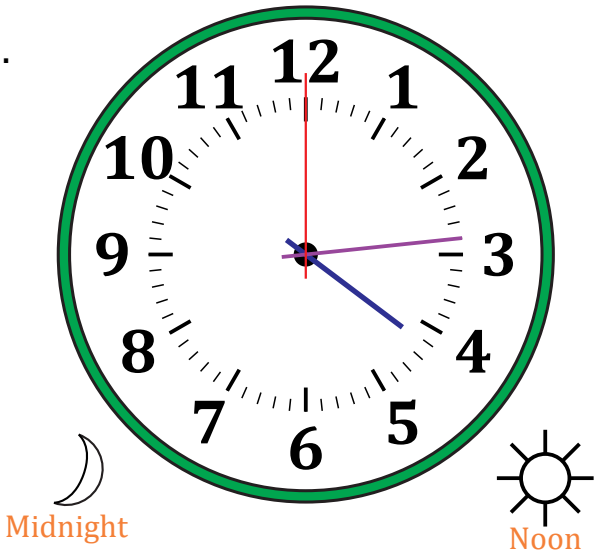

_____

3.

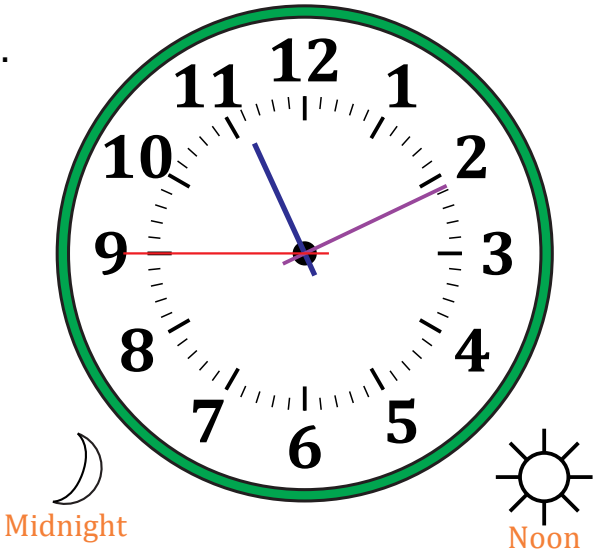

_____

4.

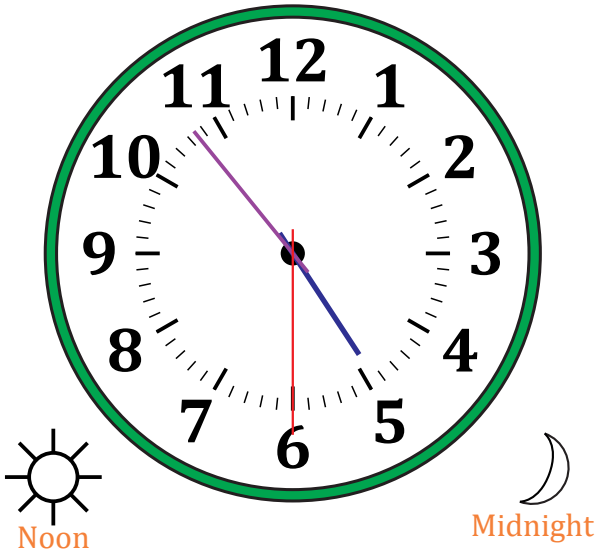

_____

Reading Time on Analog Clocks (G) Answers

Name: _____ Date: _____

Read each time and write it in the space under the clock.

1.

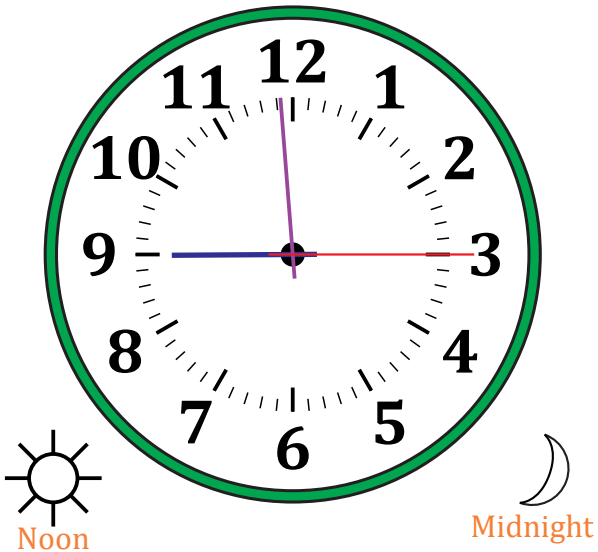

8:59:15 PM

2.

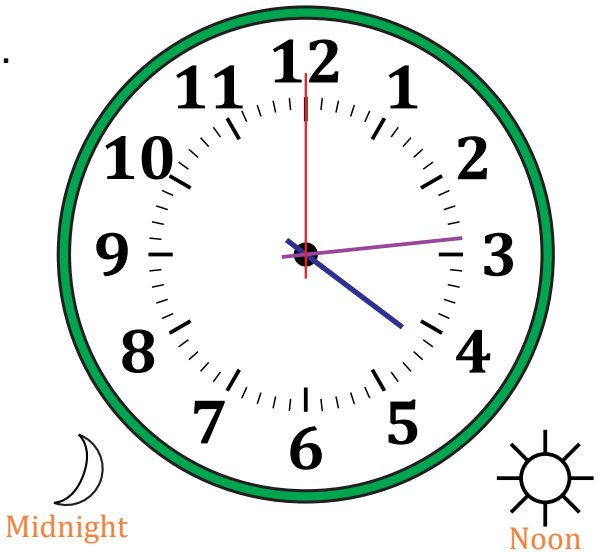

4:14:00 AM

3.

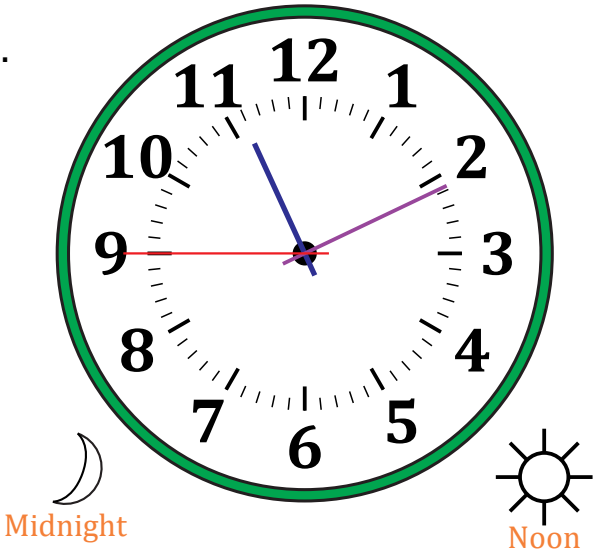

11:10:45 AM

4.

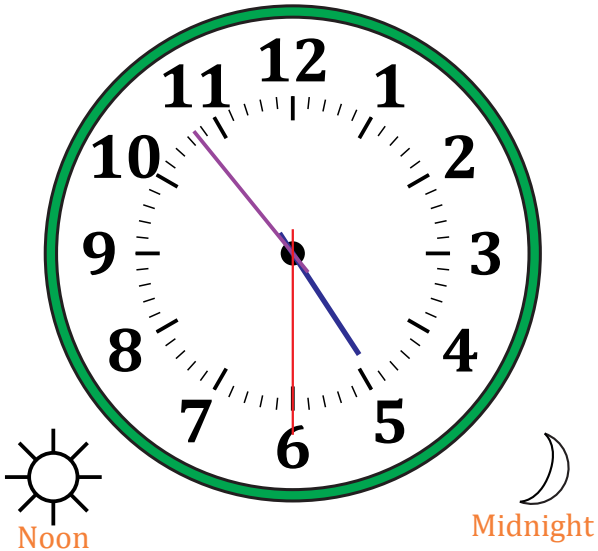

4:53:30 PM

Reading Time on Analog Clocks (H)

Name: _____ Date: _____

Read each time and write it in the space under the clock.

1.

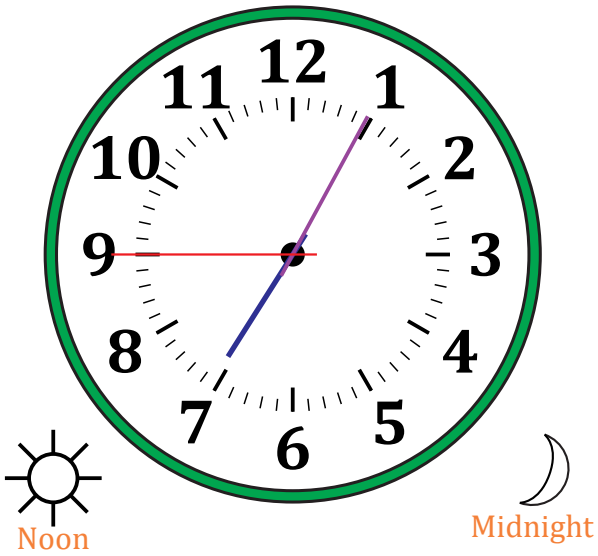

_____

2.

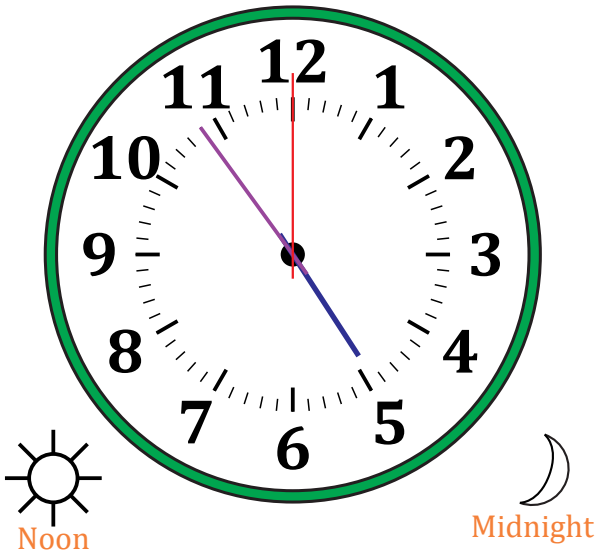

_____

3.

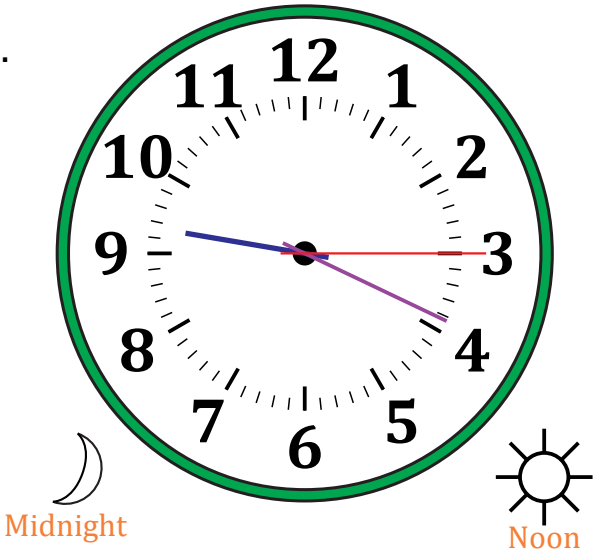

_____

4.

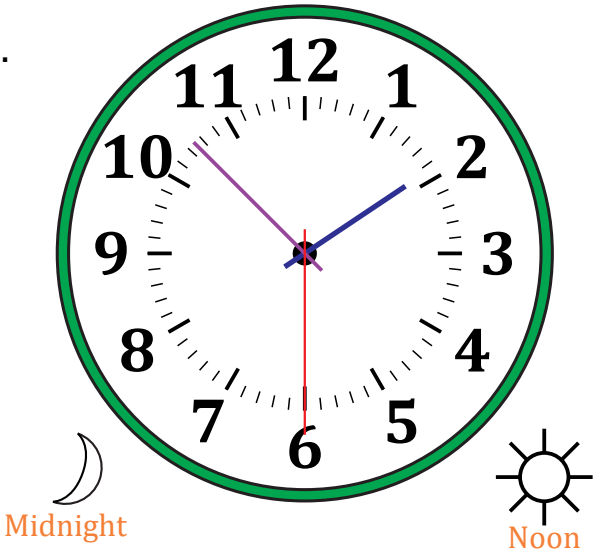

_____

Reading Time on Analog Clocks (H) Answers

Name: _____ Date: _____

Read each time and write it in the space under the clock.

1.

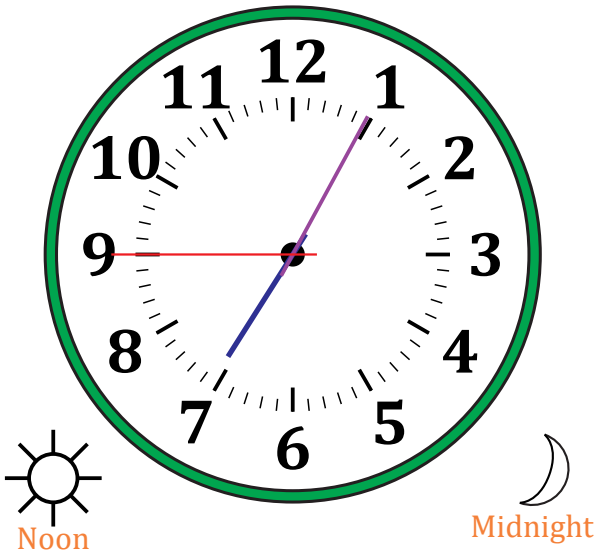

7:04:45 PM

2.

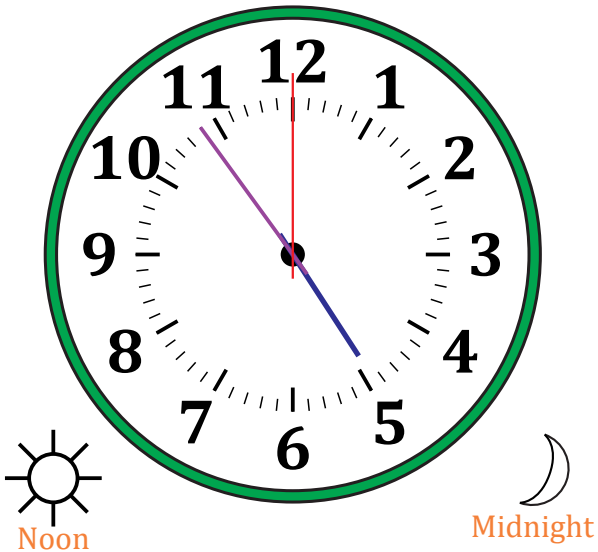

4:54:00 PM

3.

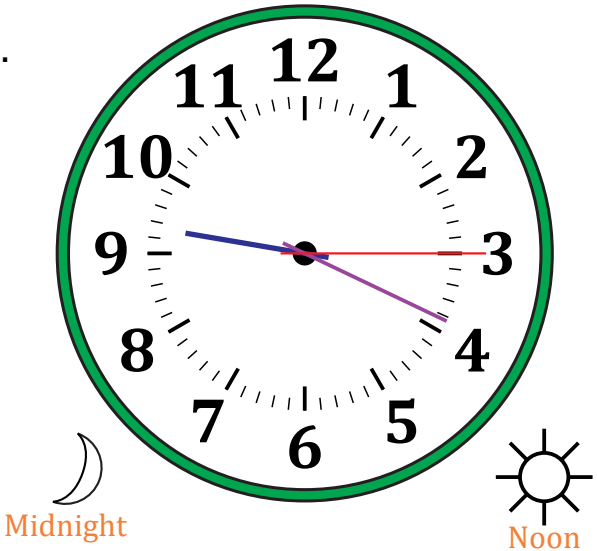

9:19:15 AM

4.

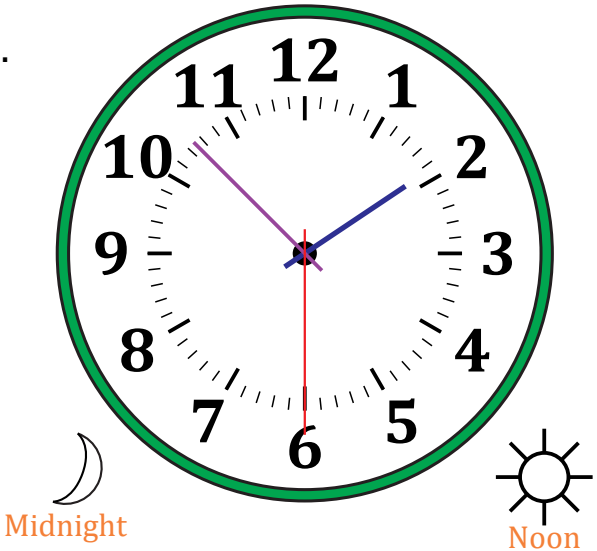

1:52:30 AM

Reading Time on Analog Clocks (I)

Name: _____ Date: _____

Read each time and write it in the space under the clock.

1.

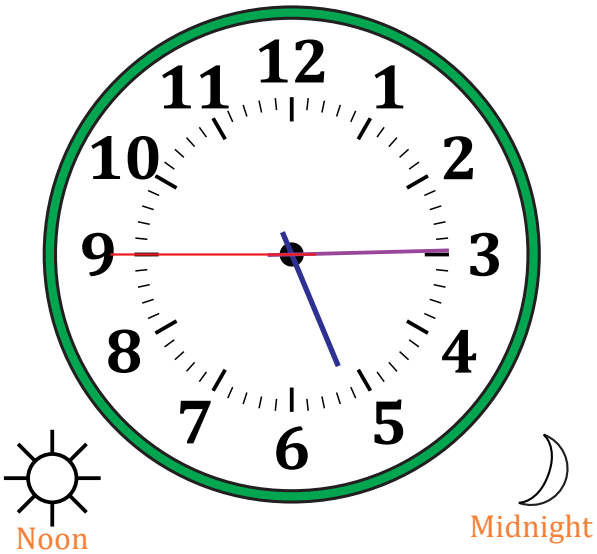

_____

2.

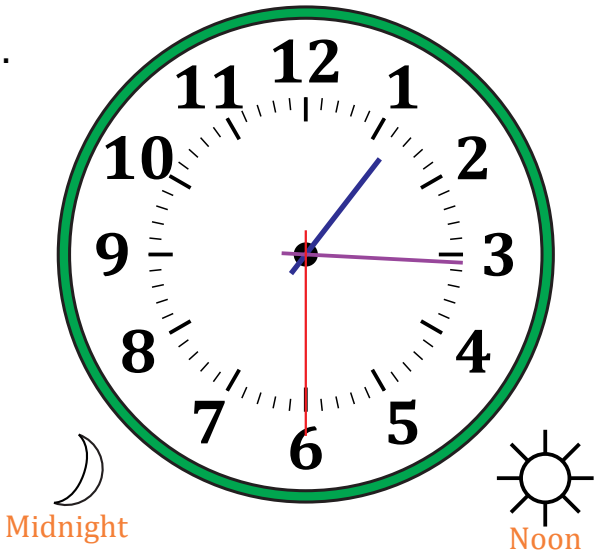

_____

3.

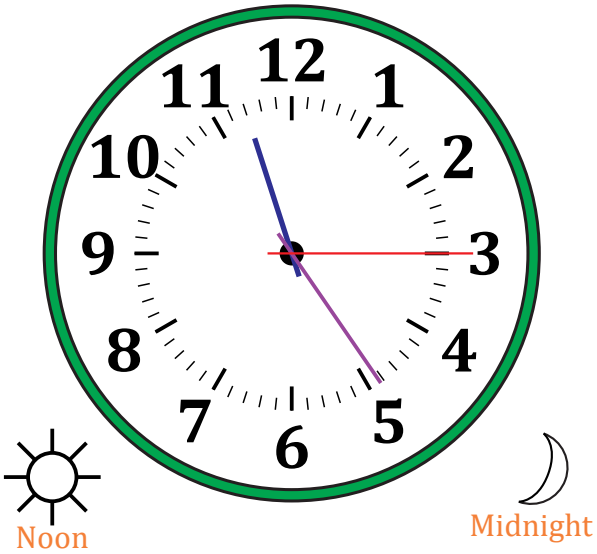

_____

4.

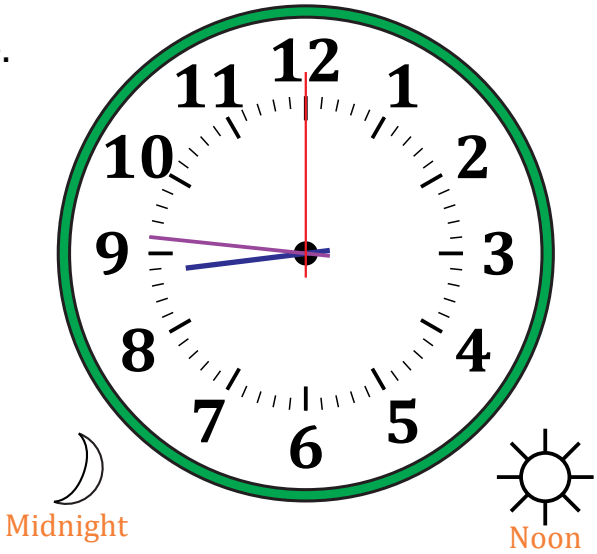

_____

Reading Time on Analog Clocks (I) Answers

Name: _____ Date: _____

Read each time and write it in the space under the clock.

1.

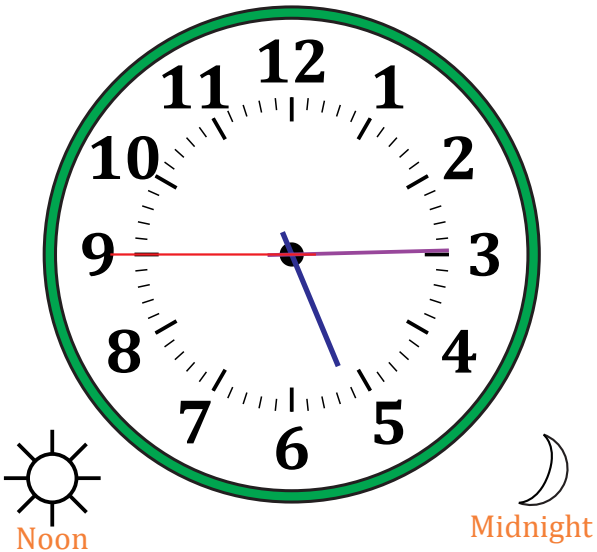

5:14:45 PM

2.

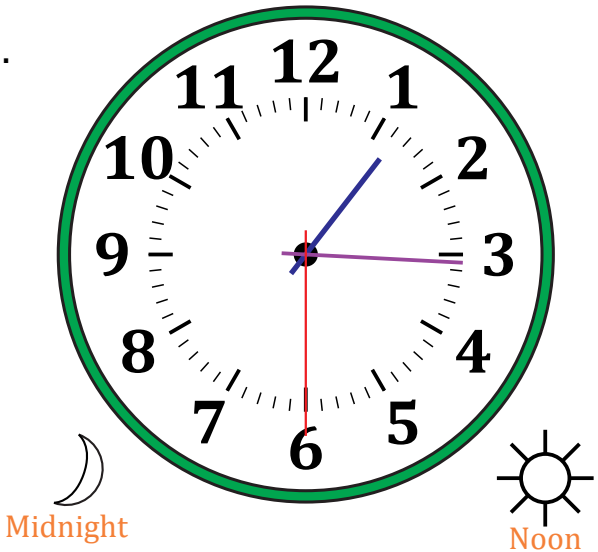

1:15:30 AM

3.

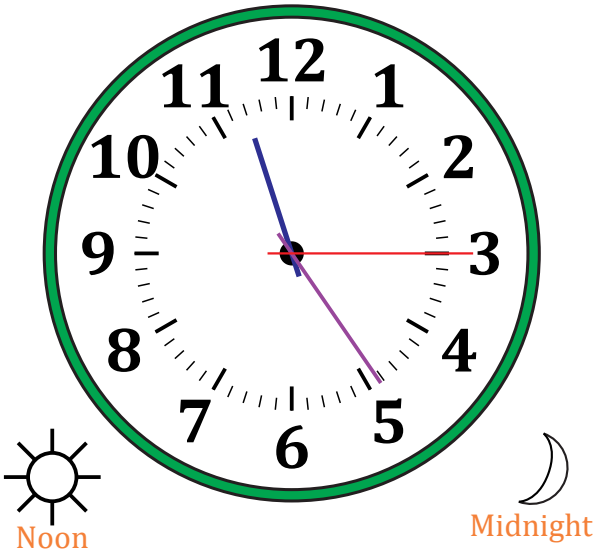

11:24:15 PM

4.

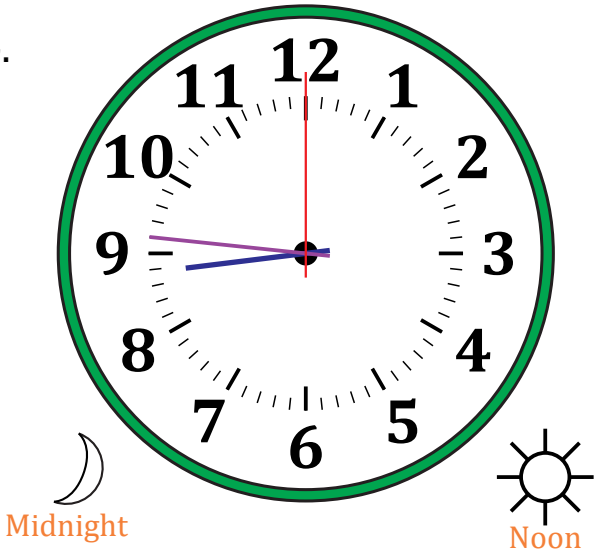

8:46:00 AM

Reading Time on Analog Clocks (J)

Name: _____ Date: _____

Read each time and write it in the space under the clock.

1.

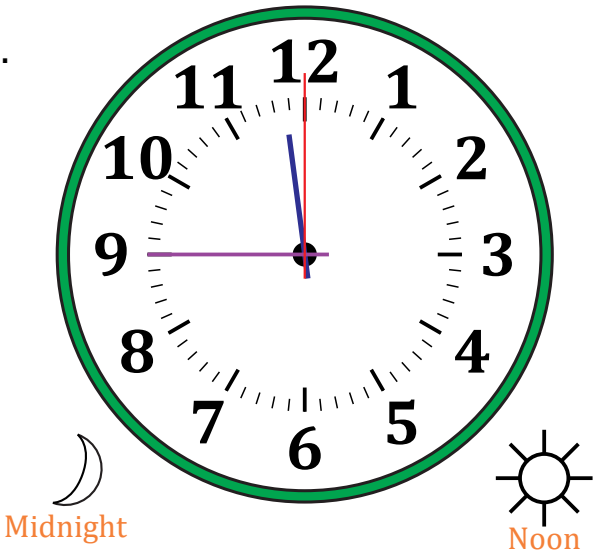

_____

2.

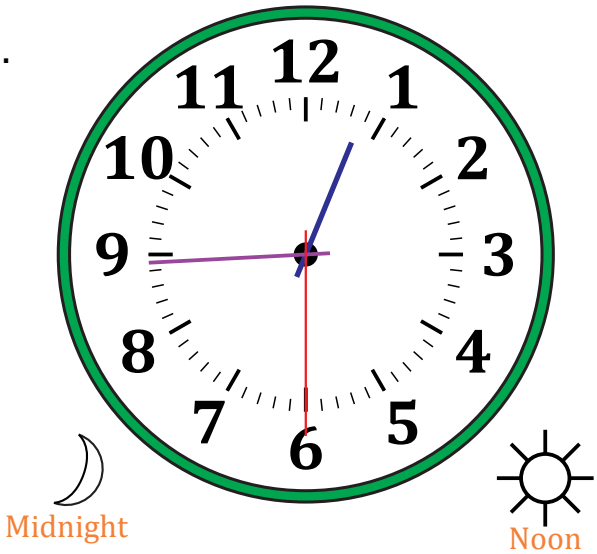

_____

3.

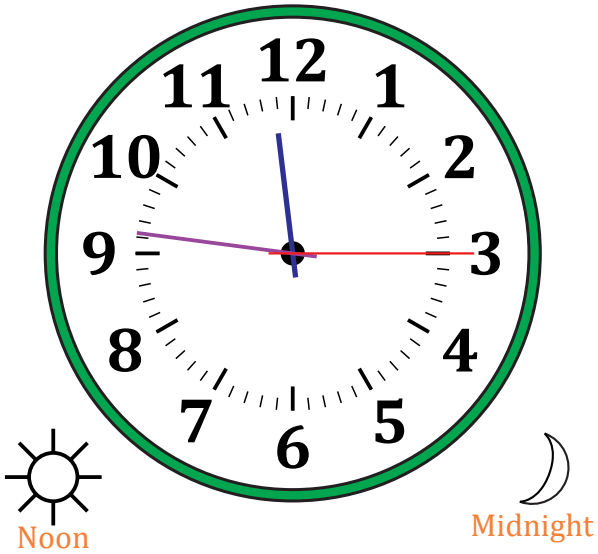

_____

4.

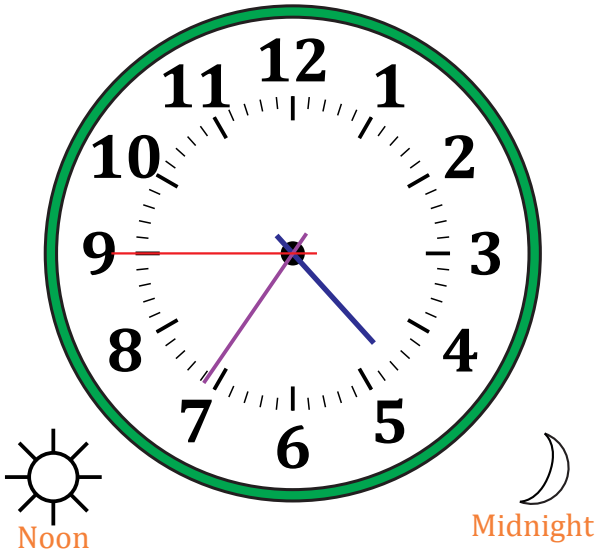

_____

Reading Time on Analog Clocks (J) Answers

Name: _____ Date: _____

Read each time and write it in the space under the clock.

1.

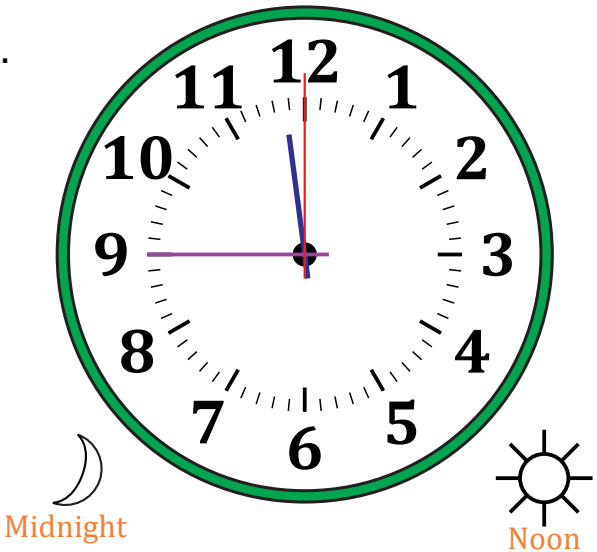

11:45:00 AM

2.

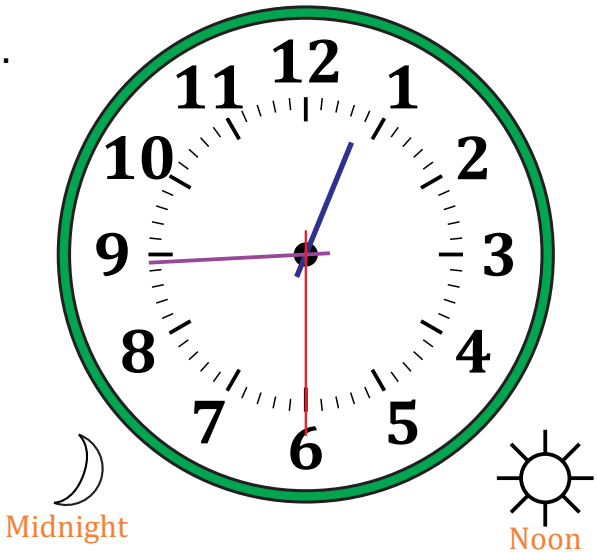

12:44:30 AM

3.

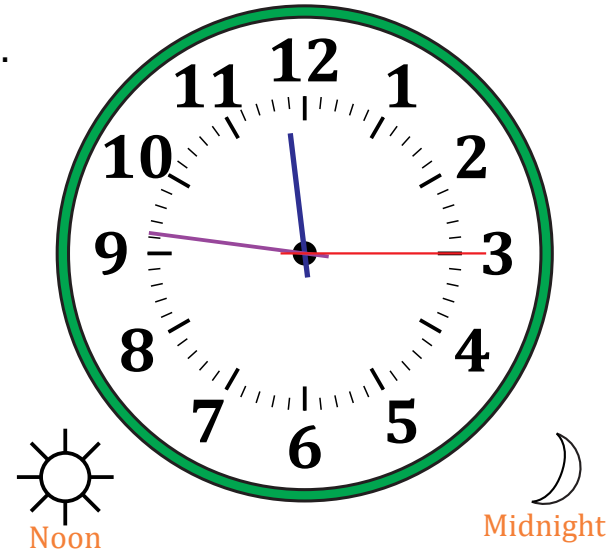

11:46:15 PM

4.

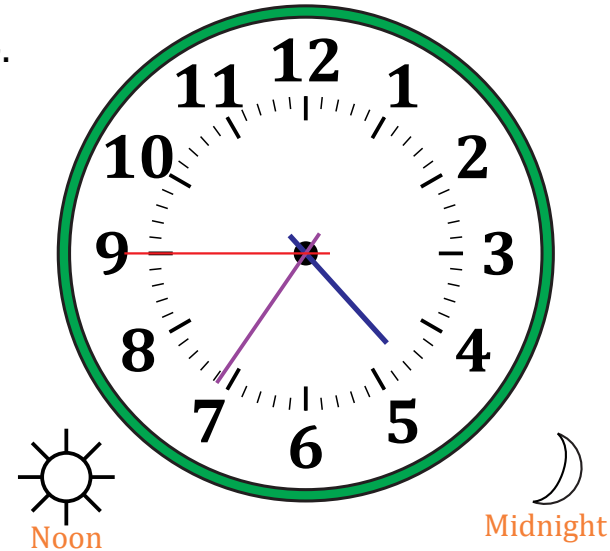

4:35:45 PM