# Reading Time on Analog Clocks (A)

Name: _____ Date: _____

Read each time and write it in the space under the clock.

1. 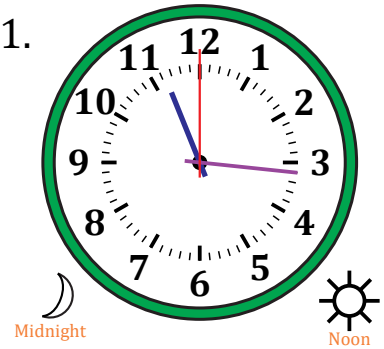

_____

2. 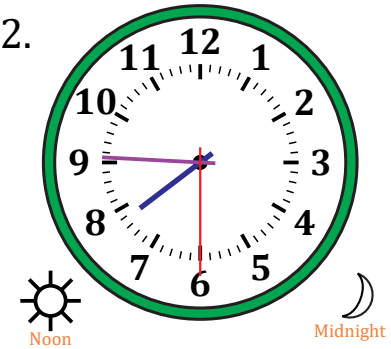

_____

3. 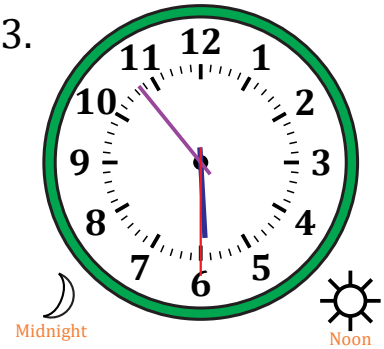

_____

4. 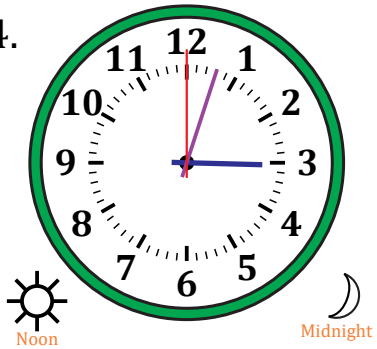

_____

5. 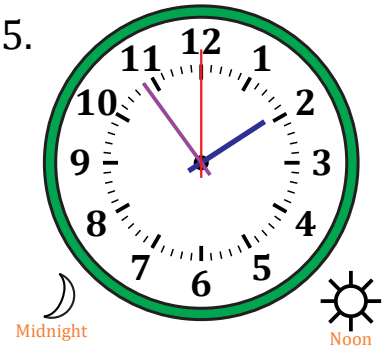

_____

6. 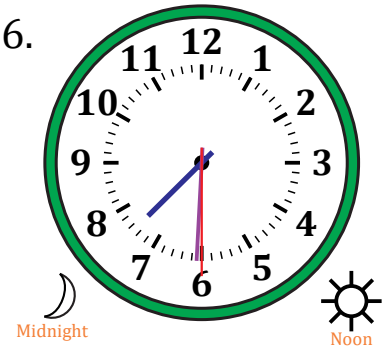

_____

7. 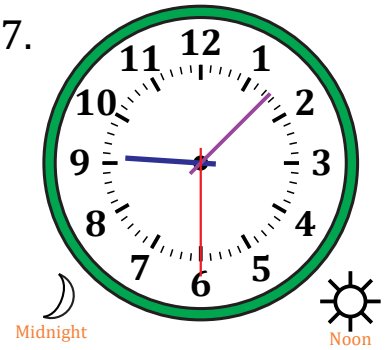

_____

8. 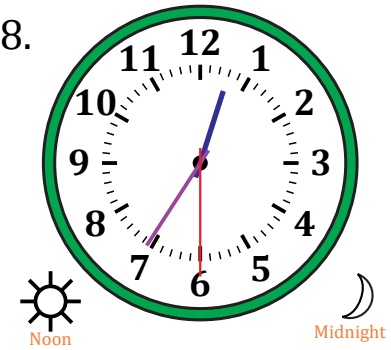

_____

9. 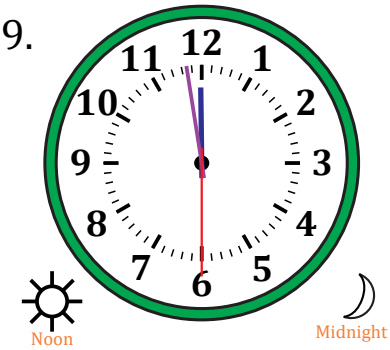

_____

10. 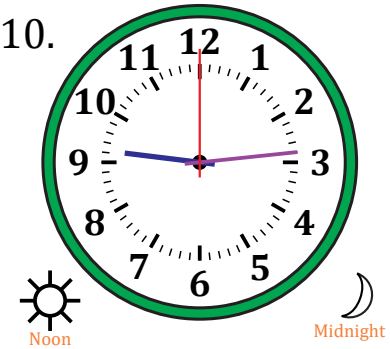

_____

11. 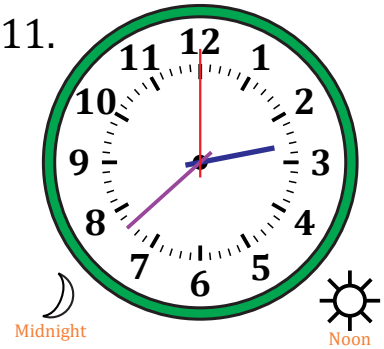

_____

12. 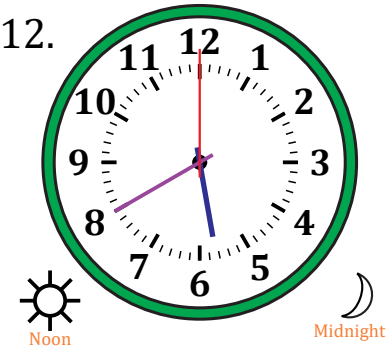

_____

# Reading Time on Analog Clocks (A) Answers

Name: _____ Date: _____

Read each time and write it in the space under the clock.

1. 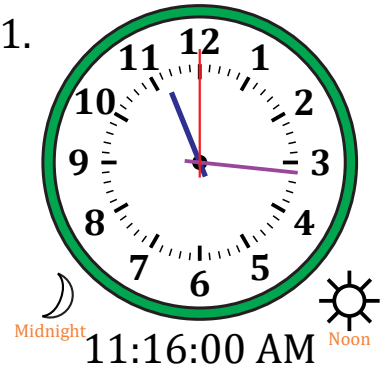

11:16:00 AM

2. 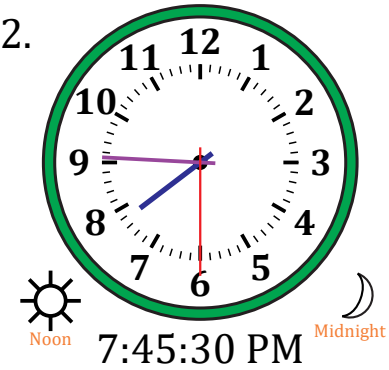

7:45:30 PM

3. 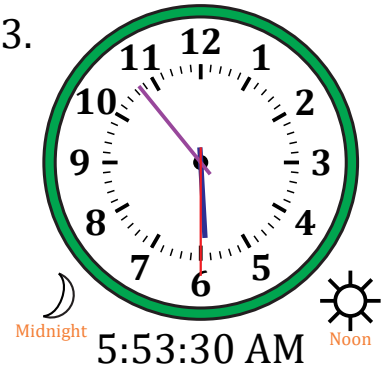

5:53:30 AM

4. 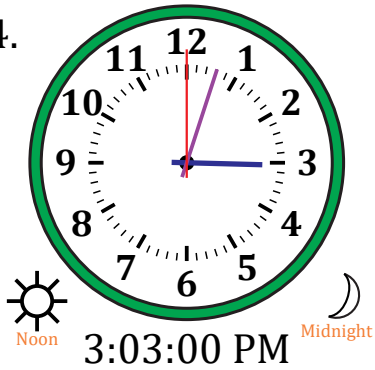

3:03:00 PM

5. 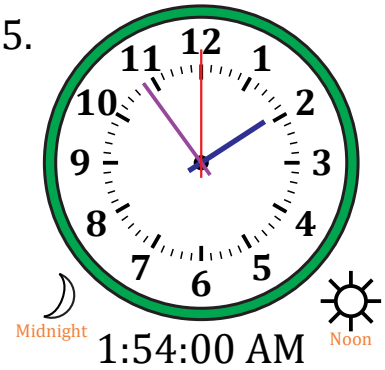

1:54:00 AM

6. 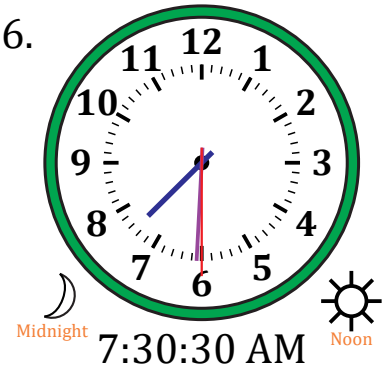

7:30:30 AM

7. 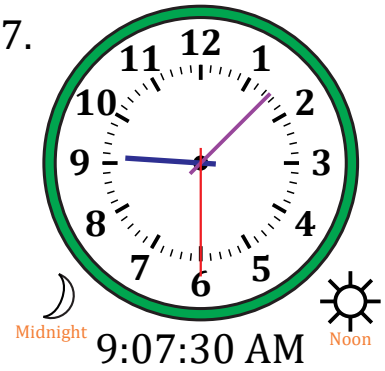

9:07:30 AM

8. 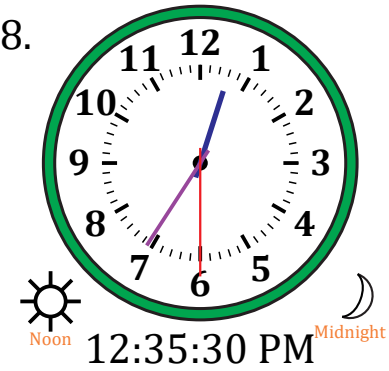

12:35:30 PM

9. 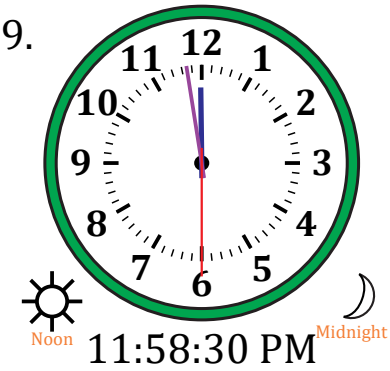

11:58:30 PM

10. 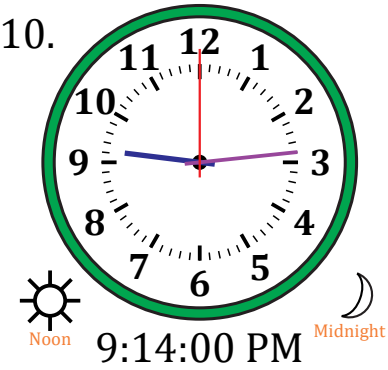

9:14:00 PM

11. 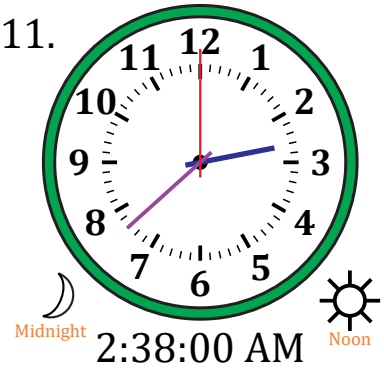

2:38:00 AM

12. 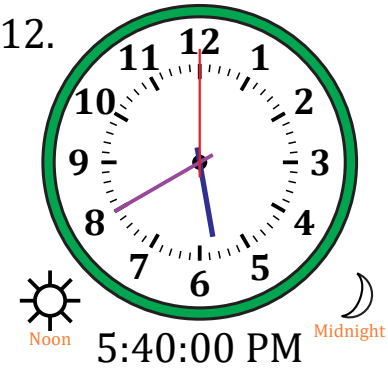

5:40:00 PM