Reading Time on Analog Clocks (B)

Name: _____ Date: _____

Read each time and write it in the space under the clock.

1.
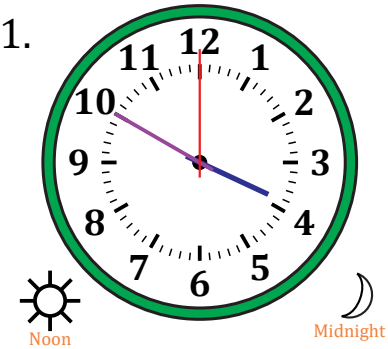

_____

2.
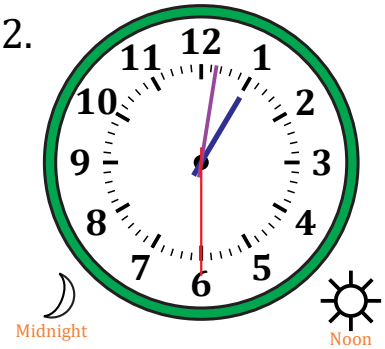

_____

3.
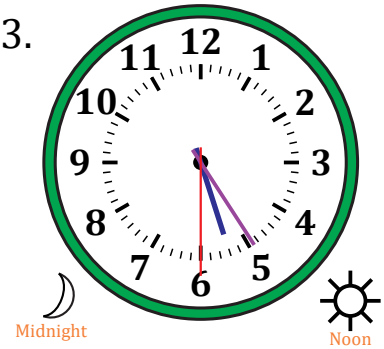

_____

4.
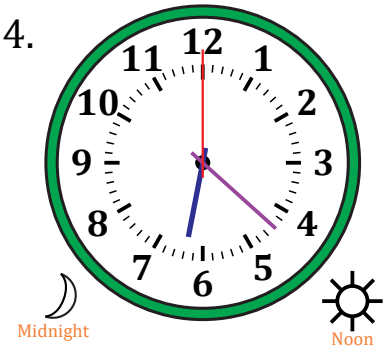

_____

5.
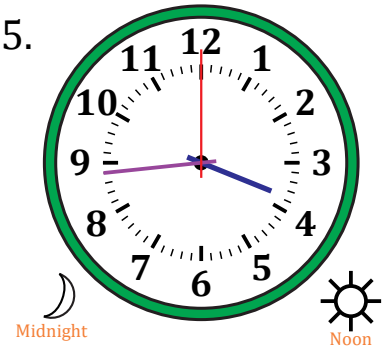

_____

6.
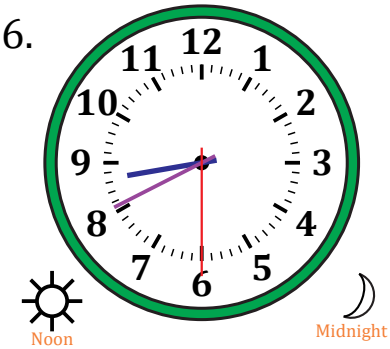

_____

7.
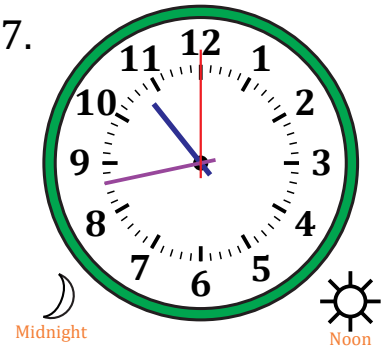

_____

8.
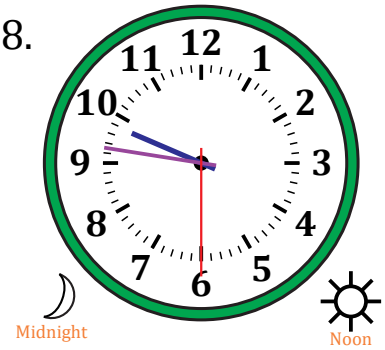

_____

9.
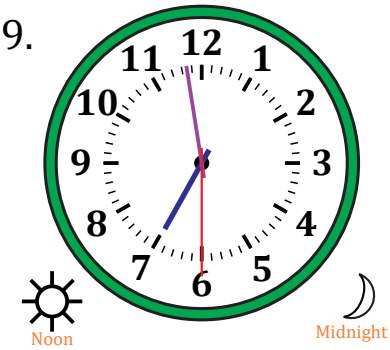

_____

10.
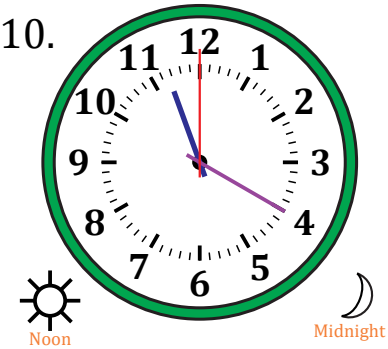

_____

11.
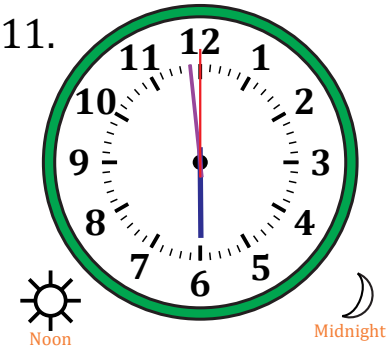

_____

12.
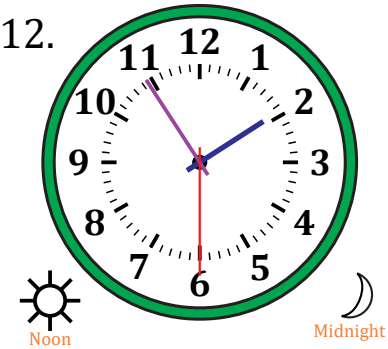

_____

Reading Time on Analog Clocks (B) Answers

Name: _____ Date: _____

Read each time and write it in the space under the clock.

1. 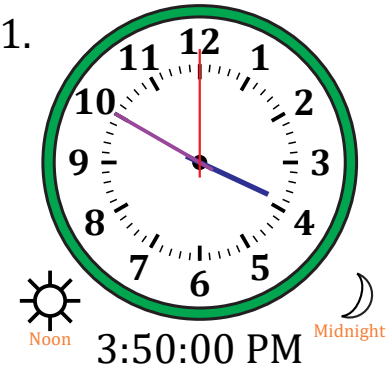

3:50:00 PM

2. 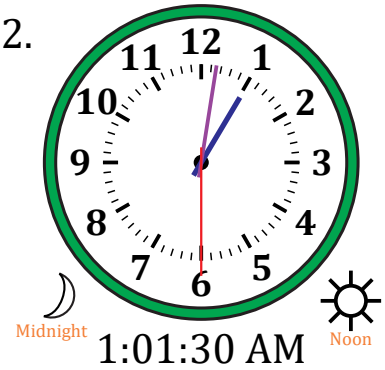

1:01:30 AM

3. 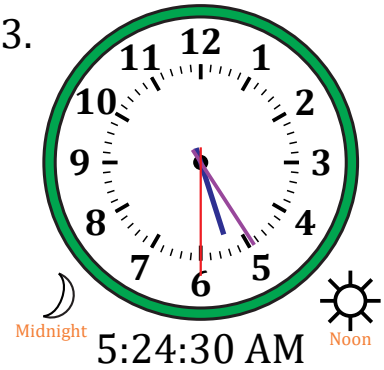

5:24:30 AM

4. 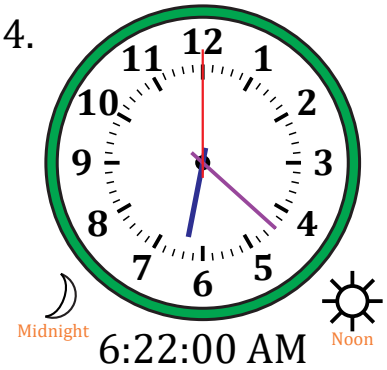

6:22:00 AM

5. 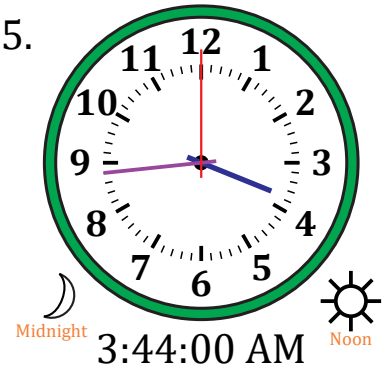

3:44:00 AM

6. 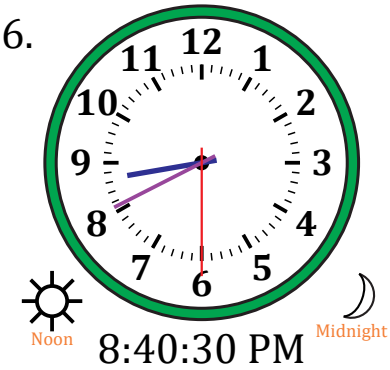

8:40:30 PM

7. 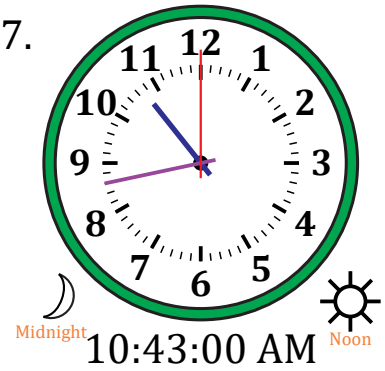

10:43:00 AM

8. 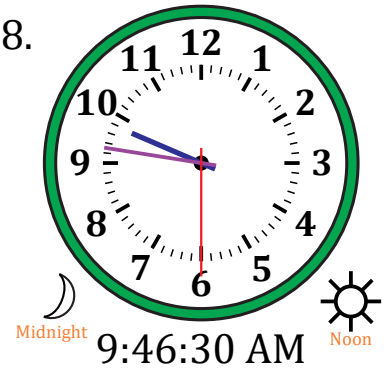

9:46:30 AM

9. 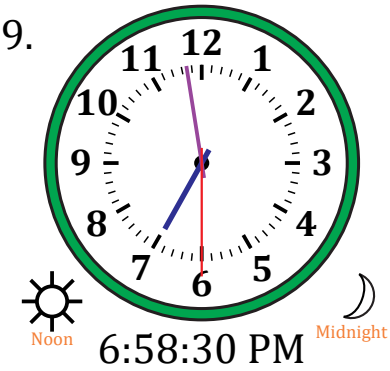

6:58:30 PM

10. 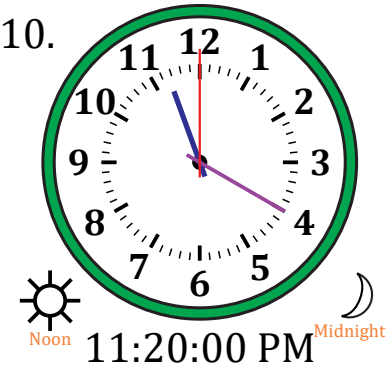

11:20:00 PM

11. 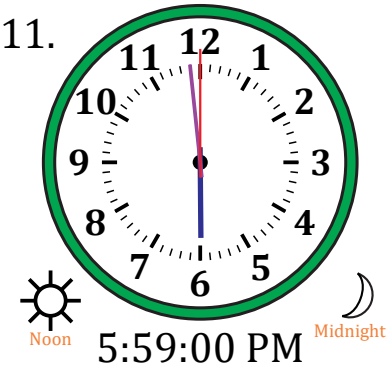

5:59:00 PM

12. 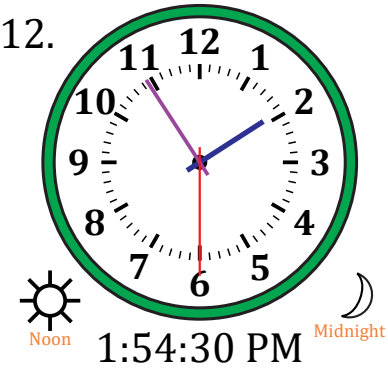

1:54:30 PM