

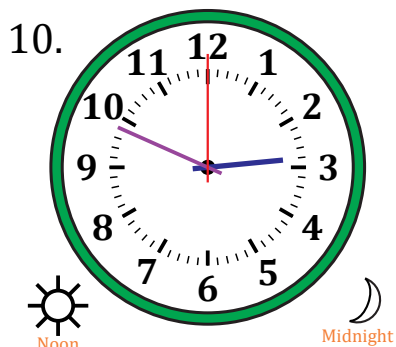




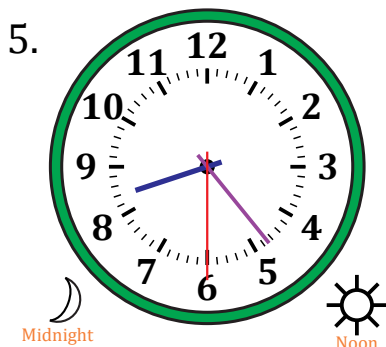





Reading Time on Analog Clocks (F)

Name: _____

Date: _____

Read each time and write it in the space under the clock.



Reading Time on Analog Clocks (F) Answers

Name: _____

Date: _____

Read each time and write it in the space under the clock.

