Reading Time on Analog Clocks (G)

Name: _____ Date: _____

Read each time and write it in the space under the clock.

1.
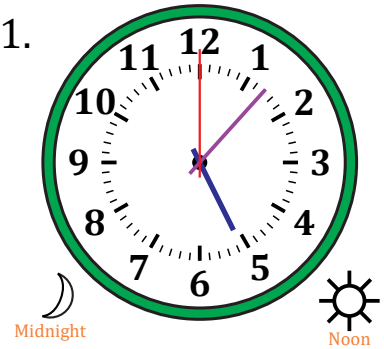

_____

2.
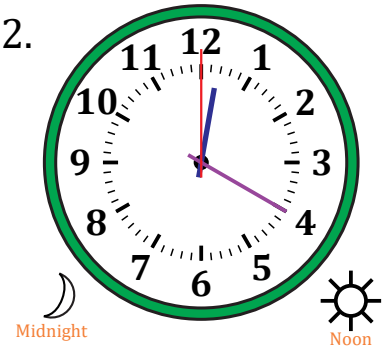

_____

3.
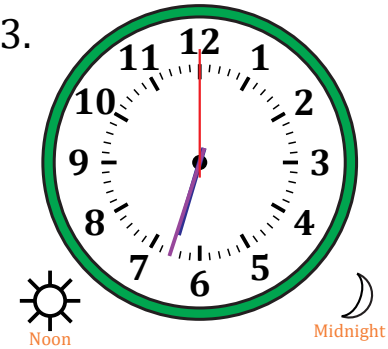

_____

4.
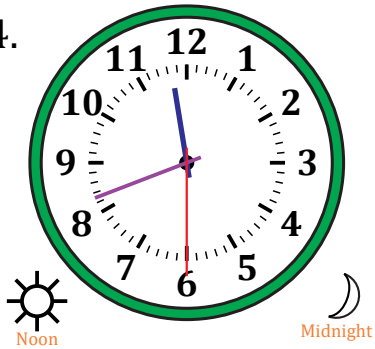

_____

5.
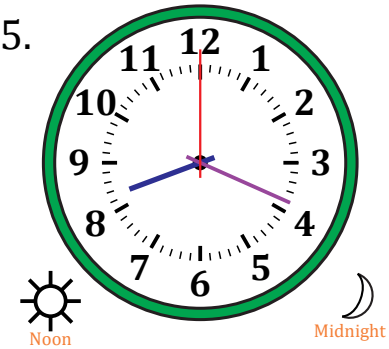

_____

6.
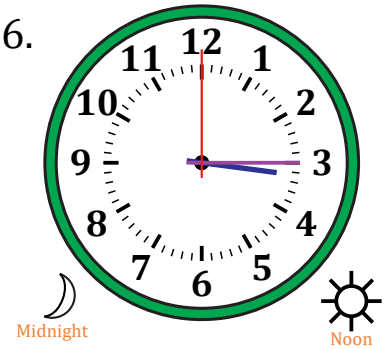

_____

7.
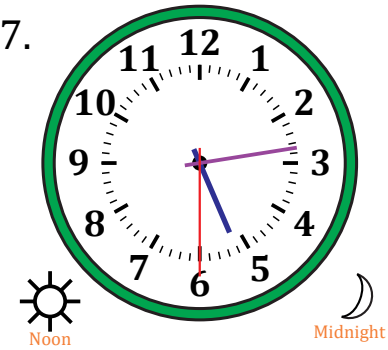

_____

8.
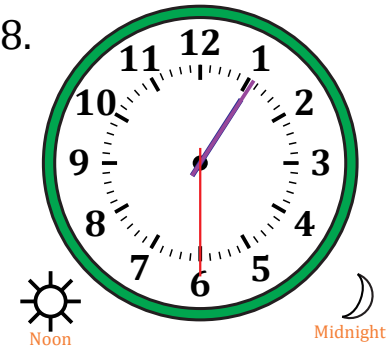

_____

9.
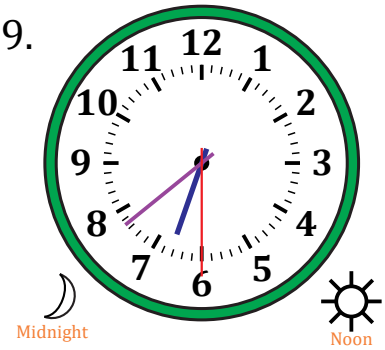

_____

10.
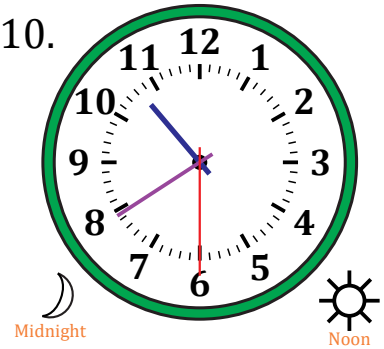

_____

11.
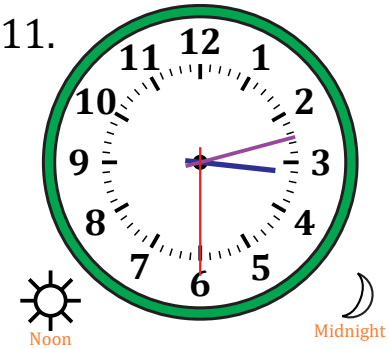

_____

12.
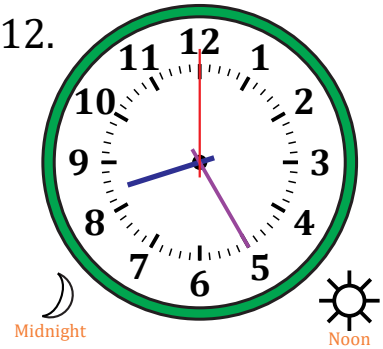

_____

Reading Time on Analog Clocks (G) Answers

Name: _____ Date: _____

Read each time and write it in the space under the clock.

1. 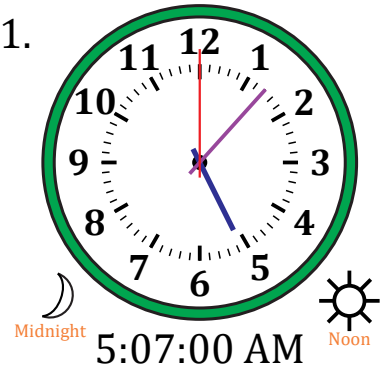

5:07:00 AM

2. 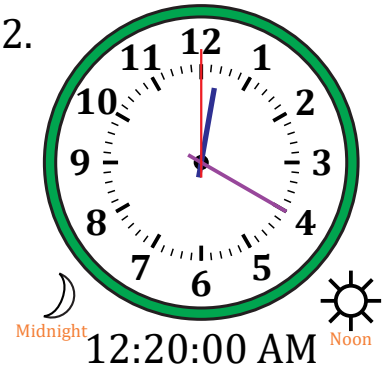

12:20:00 AM

3. 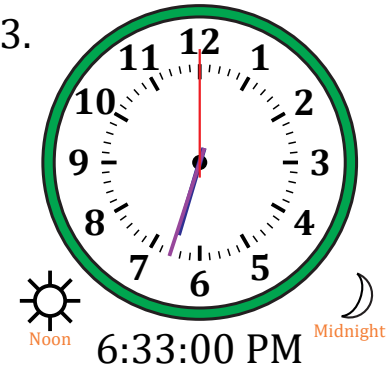

6:33:00 PM

4. 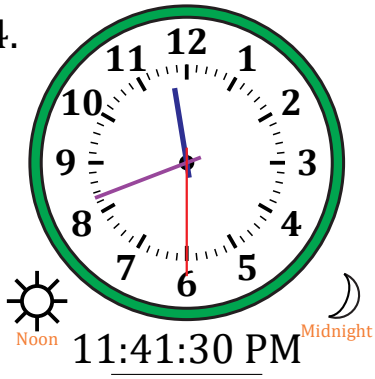

11:41:30 PM

5. 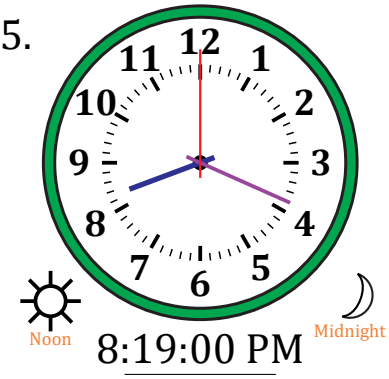

8:19:00 PM

6. 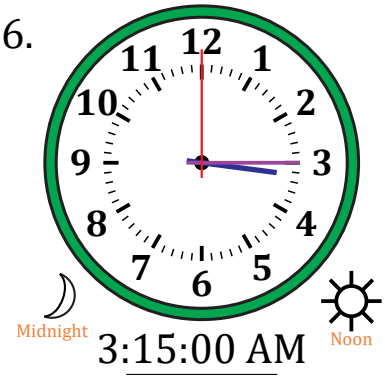

3:15:00 AM

7. 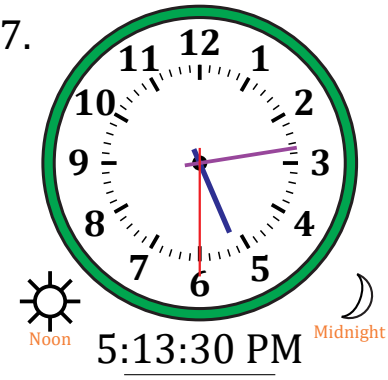

5:13:30 PM

8. 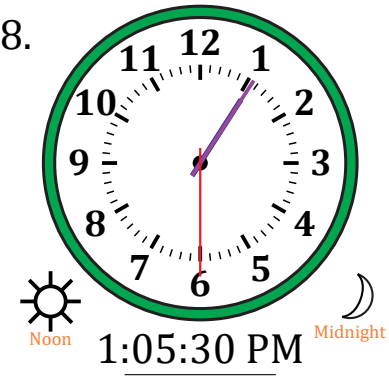

1:05:30 PM

9. 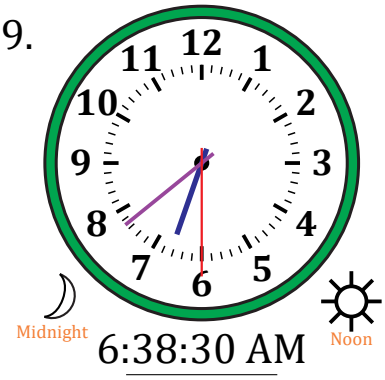

6:38:30 AM

10. 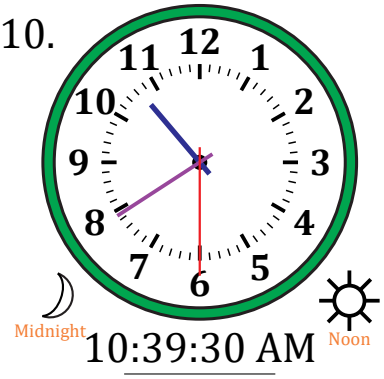

10:39:30 AM

11. 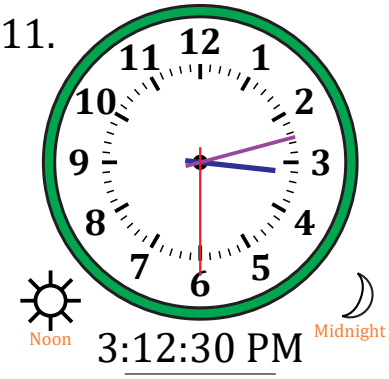

3:12:30 PM

12. 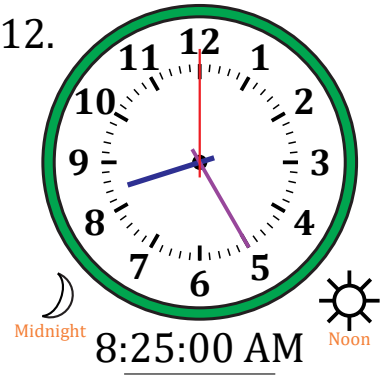

8:25:00 AM