# Reading Time on Analog Clocks (J)

Name: _____ Date: _____

Read each time and write it in the space under the clock.

1.

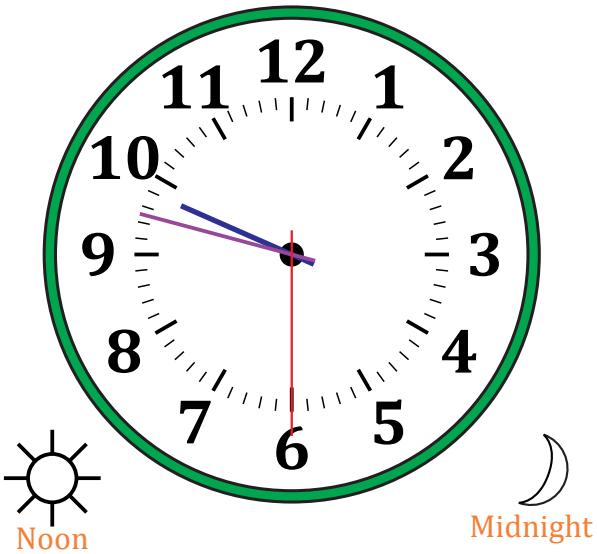


_____

2.

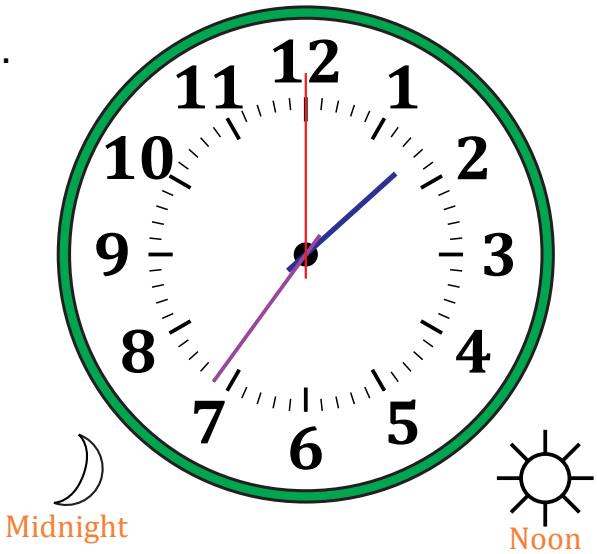


_____

3.

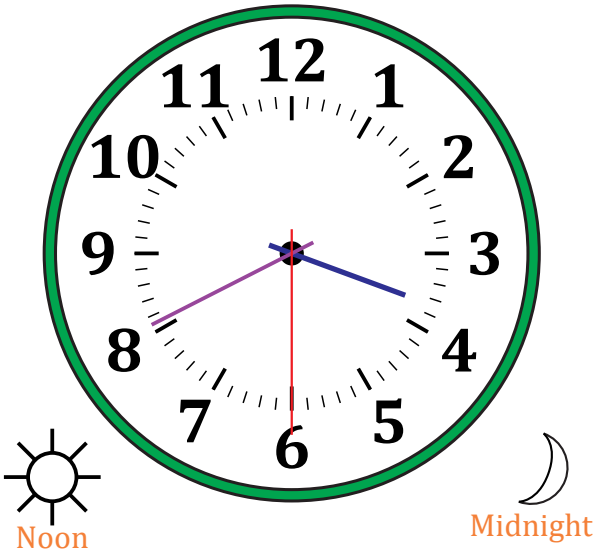


_____

4.

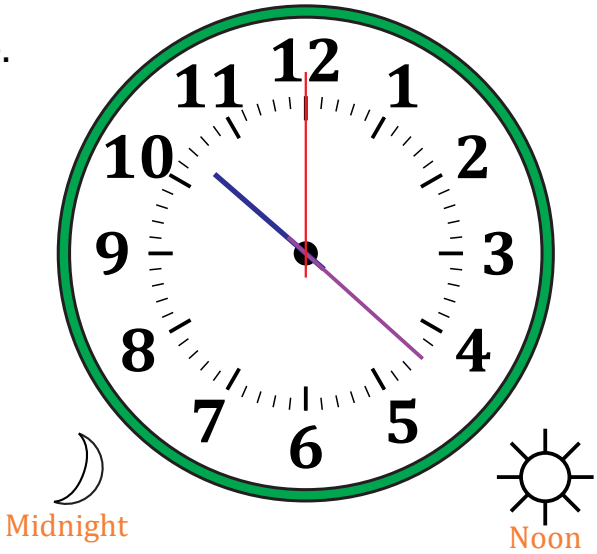


_____

# Reading Time on Analog Clocks (J) Answers

Name: _____ Date: _____

Read each time and write it in the space under the clock.

1.

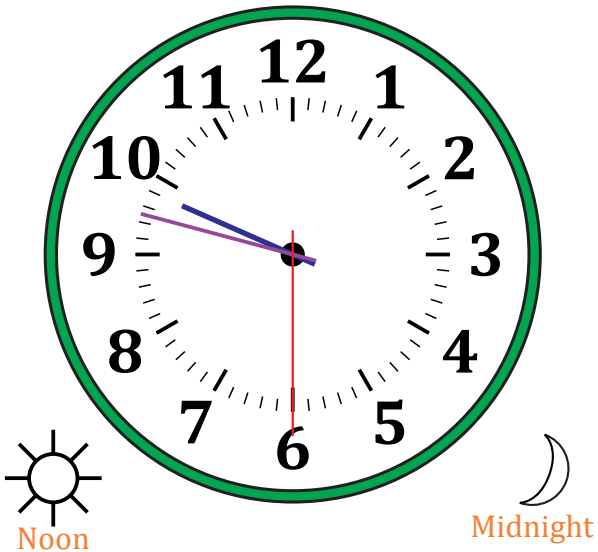


9:47:30 PM

2.

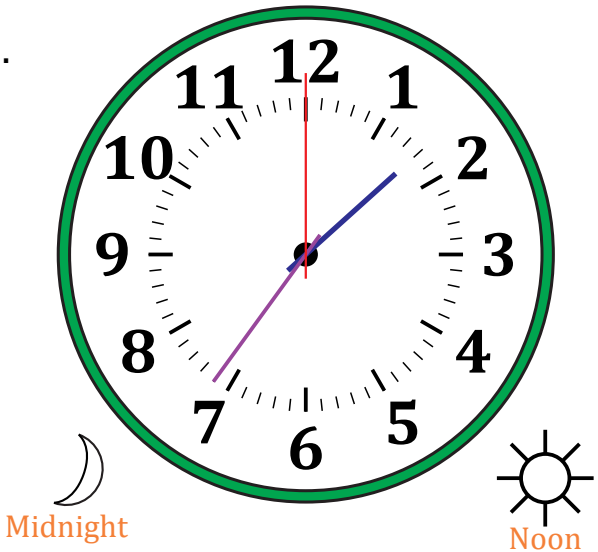


1:36:00 AM

3.

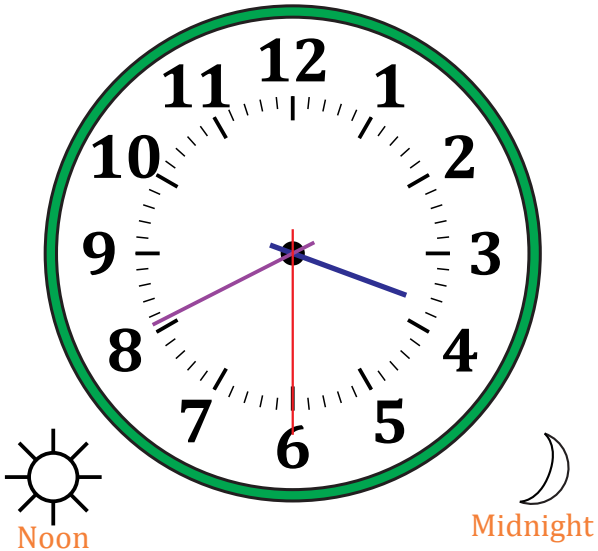


3:40:30 PM

4.

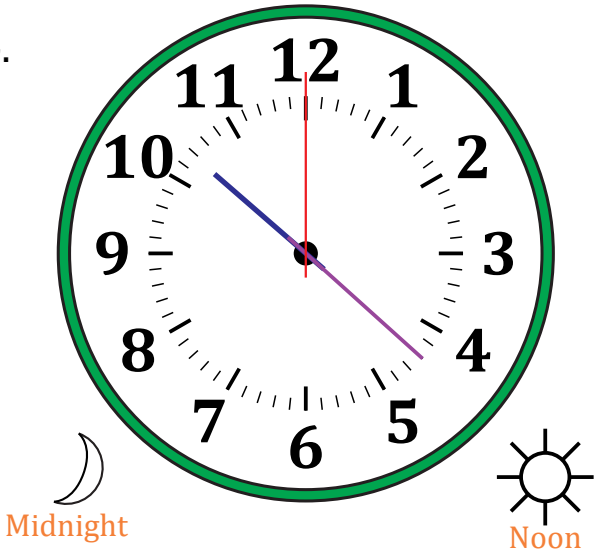


10:22:00 AM