Sketching Time on Analog Clocks (B)

Name: _____ Date: _____

Sketch each time on the clock face above it.

1. 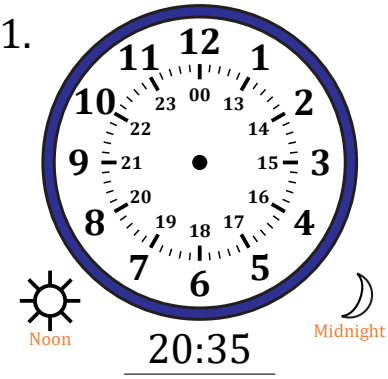

20:35

2. 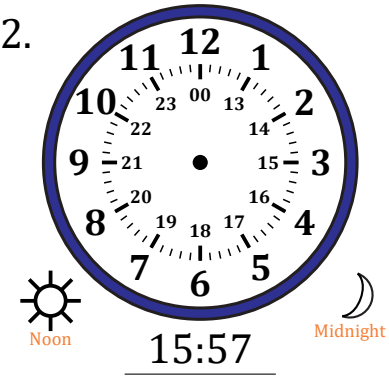

15:57

3. 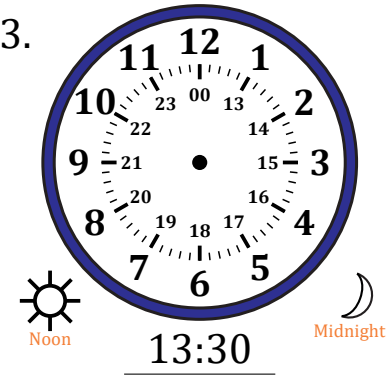

13:30

4. 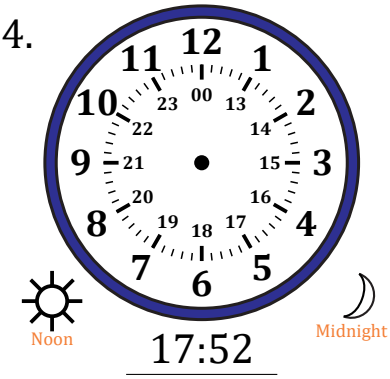

17:52

5. 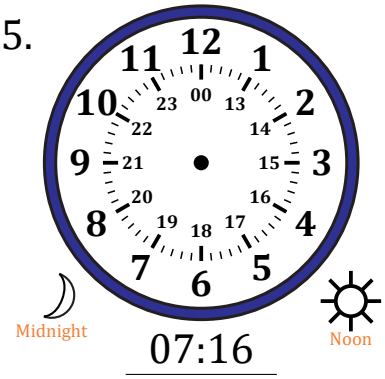

07:16

6. 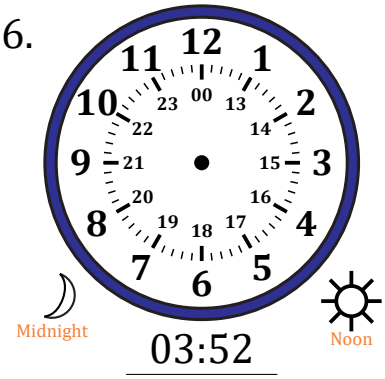

03:52

7. 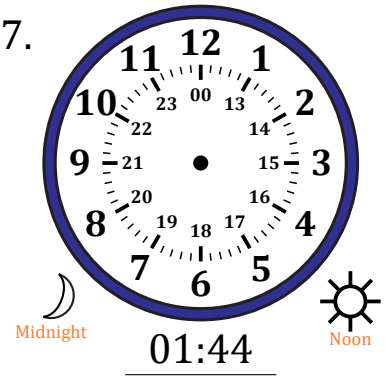

01:44

8. 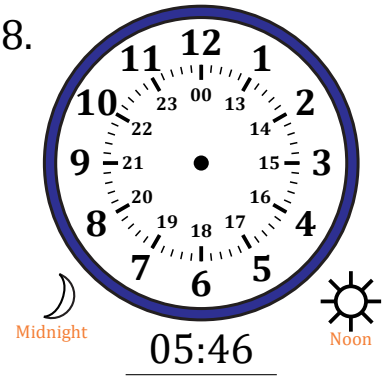

05:46

9. 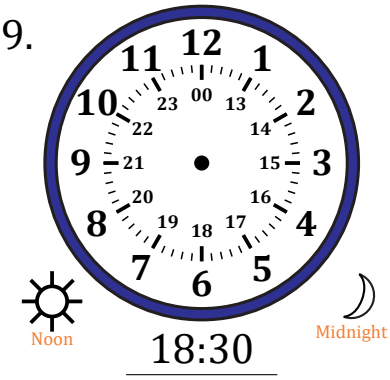

18:30

10. 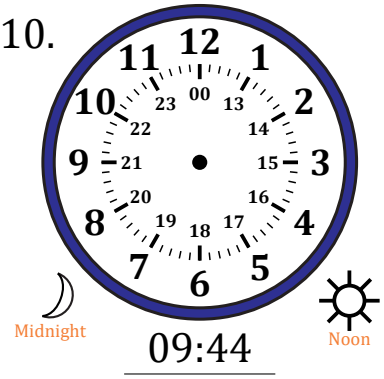

09:44

11. 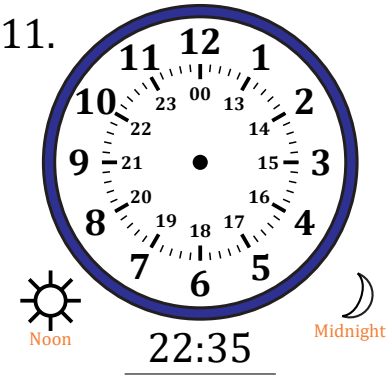

22:35

12. 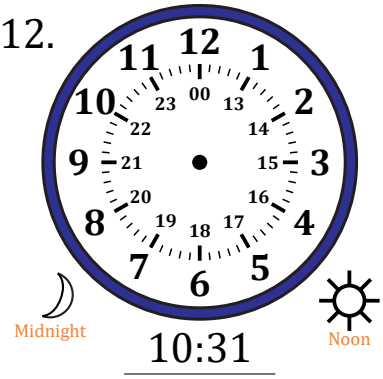

10:31

Sketching Time on Analog Clocks (B) Answers

Name: _____ Date: _____

Sketch each time on the clock face above it.

1. 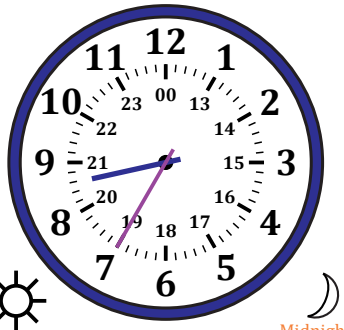

20:35

2. 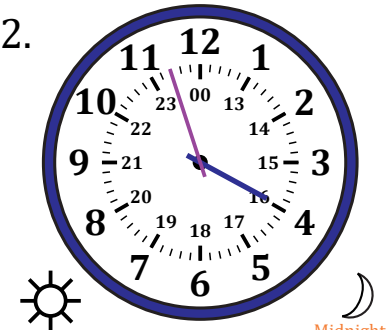

15:57

3. 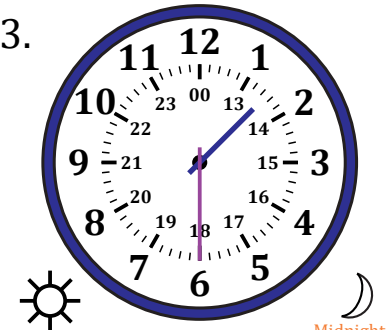

13:30

4. 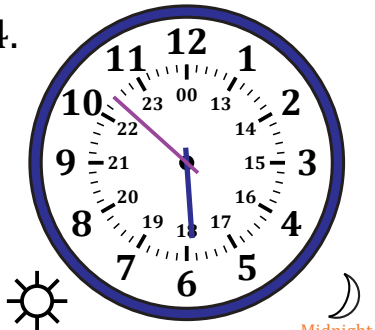

17:52

5. 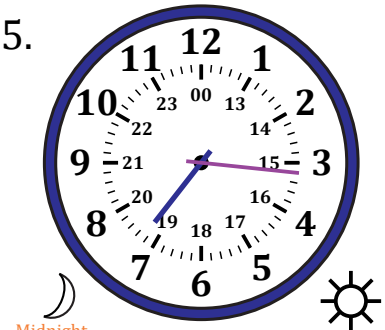

07:16

6. 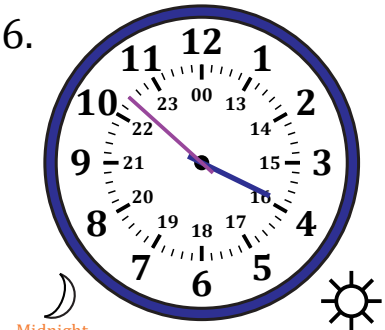

03:52

7. 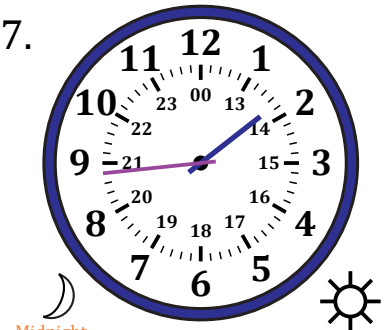

01:44

8. 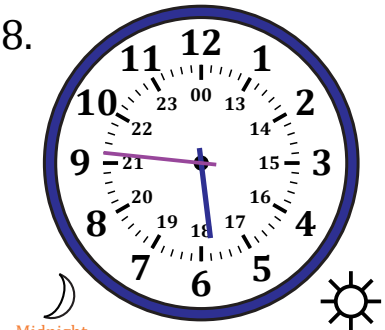

05:46

9. 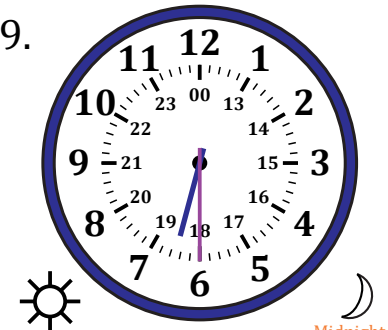

18:30

10. 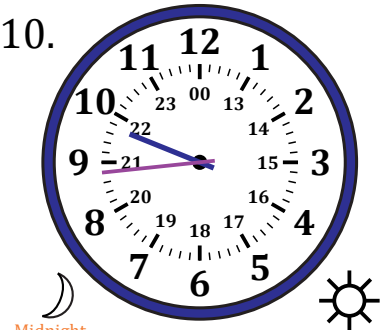

09:44

11. 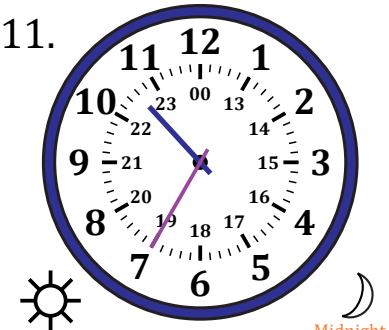

22:35

12. 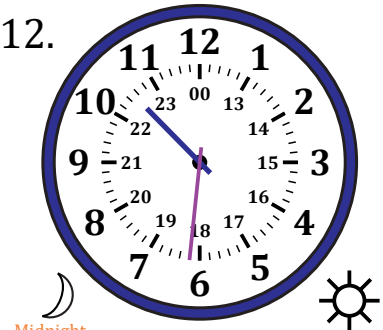

10:31