



Sketching Time on Analog Clocks (B)


Name: _____


Date: _____


Sketch each time on the clock face above it.


1. 
Noon 20:35 Midnight


2. 
Noon 15:57 Midnight


3. 
Noon 13:30 Midnight

4. 
Noon 17:52 Midnight


5. 
Midnight 07:16 Noon


6. 
Midnight 03:52 Noon


7. 
Midnight 01:44 Noon

8. 
Midnight 05:46 Noon

9. 
Noon 18:30 Midnight

10. 
Midnight 09:44 Noon

11. 
Noon 22:35 Midnight

12. 
Midnight 10:31 Noon