Sketching Time on Analog Clocks (C)

Name: _____ Date: _____

Sketch each time on the clock face above it.

1. 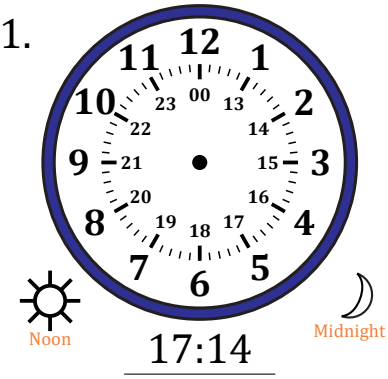

17:14

2. 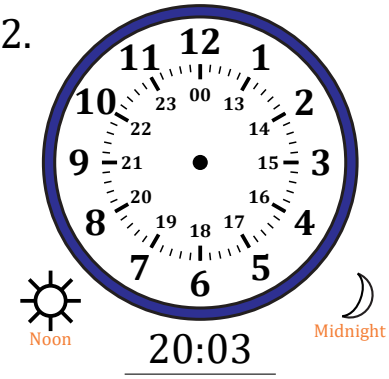

20:03

3. 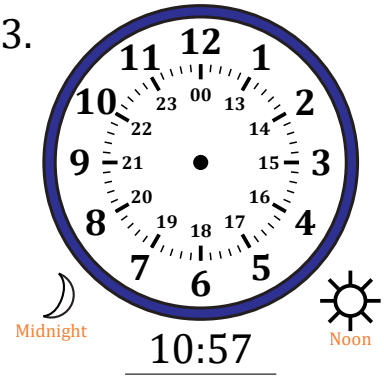

10:57

4. 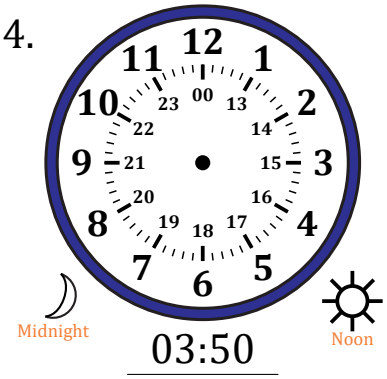

03:50

5. 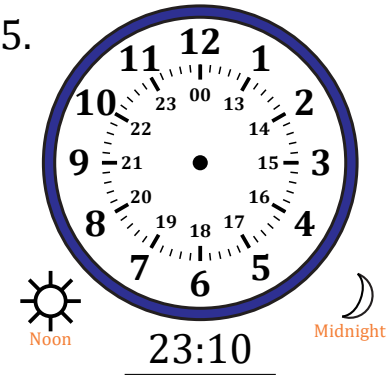

23:10

6. 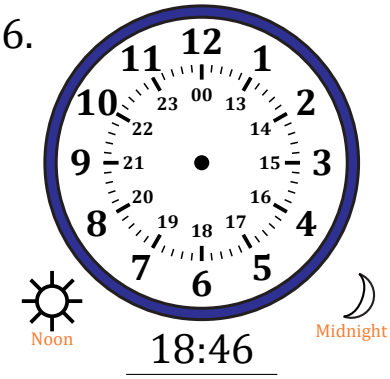

18:46

7. 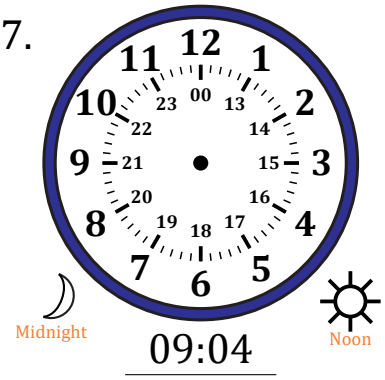

09:04

8. 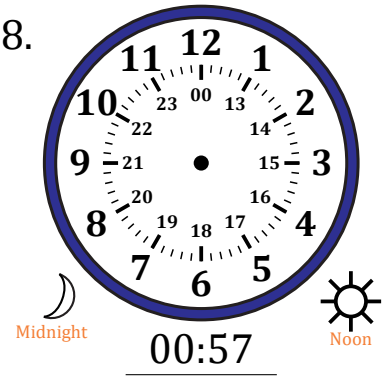

00:57

9. 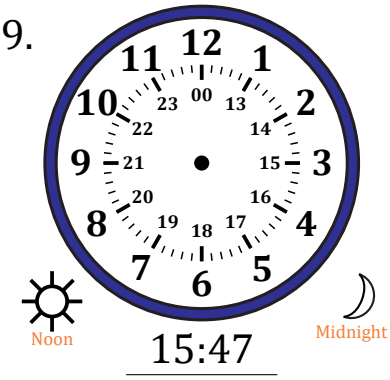

15:47

10. 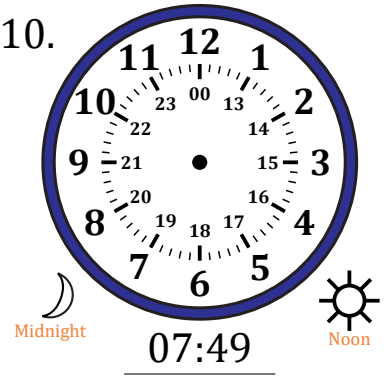

07:49

11. 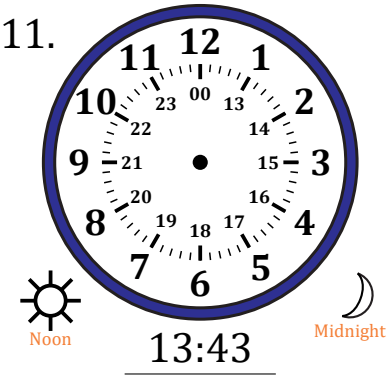

13:43

12. 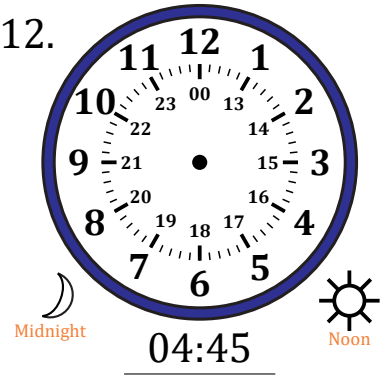

04:45