Sketching Time on Analog Clocks (F)

Name: _____ Date: _____

Sketch each time on the clock face above it.

1. 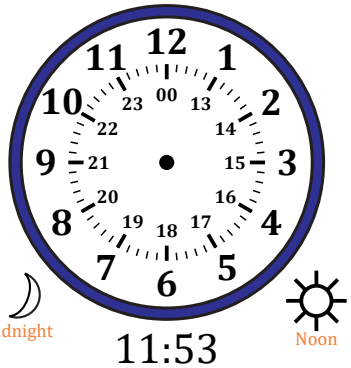

11:53

2. 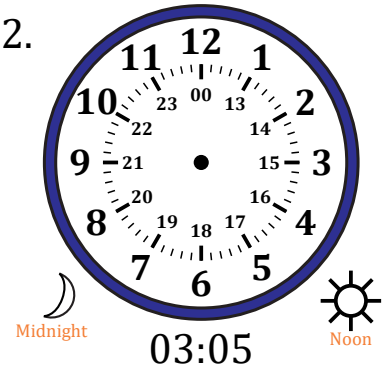

03:05

3. 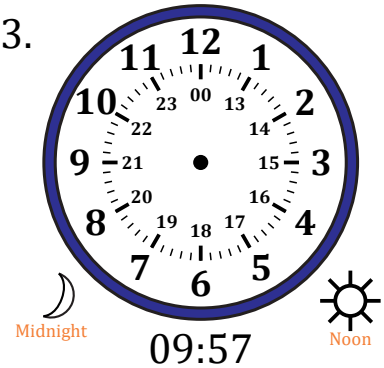

09:57

4. 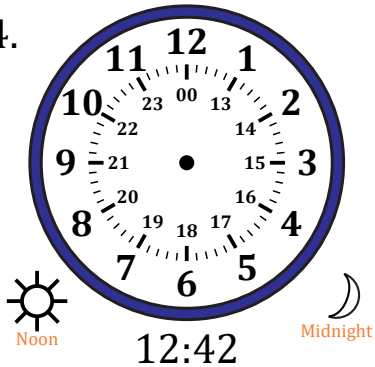

12:42

5. 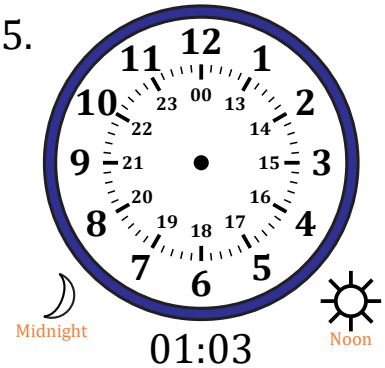

01:03

6. 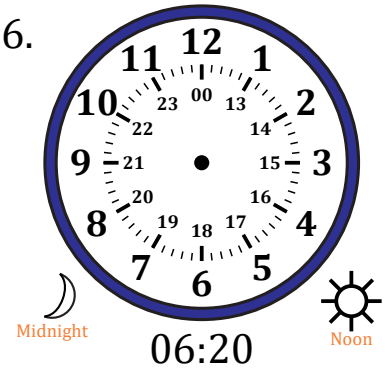

06:20

7. 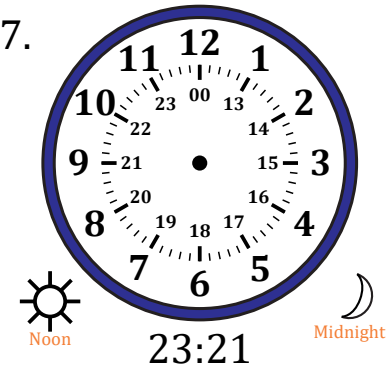

23:21

8. 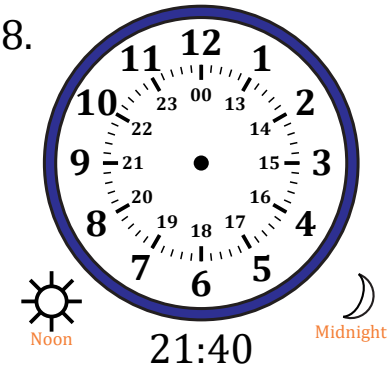

21:40

9. 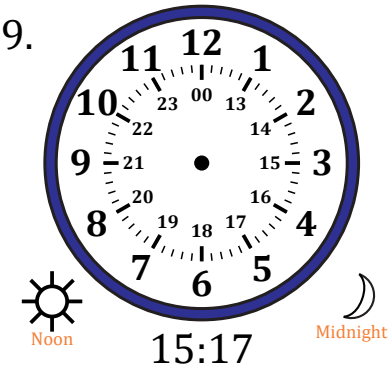

15:17

10. 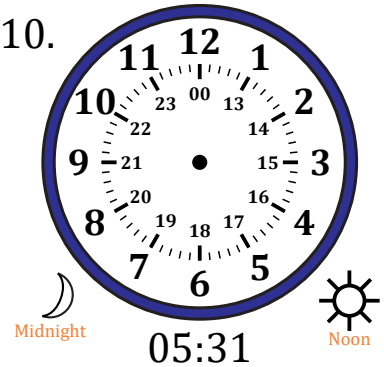

05:31

11. 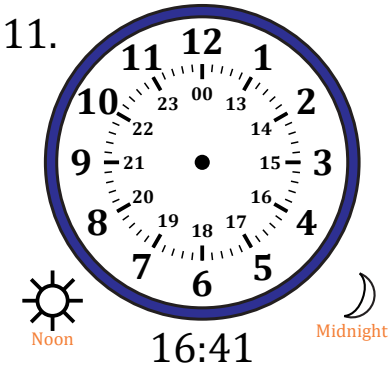

16:41

12. 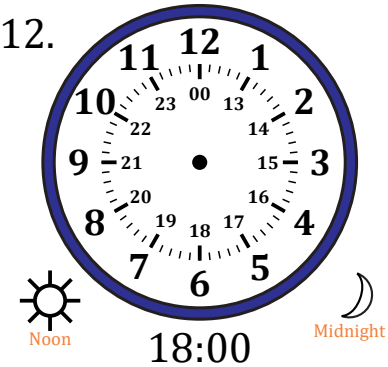

18:00

Sketching Time on Analog Clocks (F) Answers

Name: _____ Date: _____

Sketch each time on the clock face above it.

1. 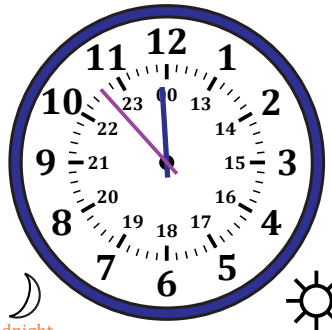

11:53

2. 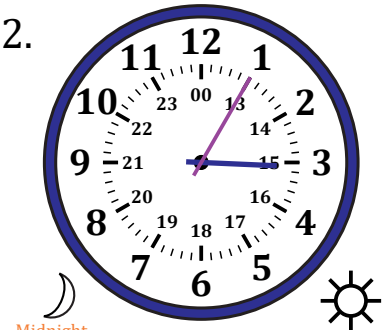

03:05

3. 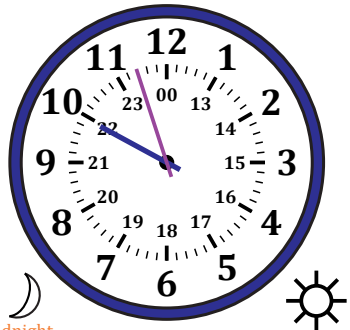

09:57

4. 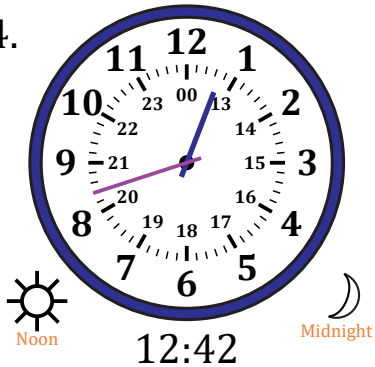

12:42

5. 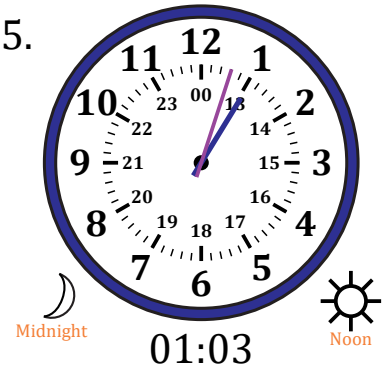

01:03

6. 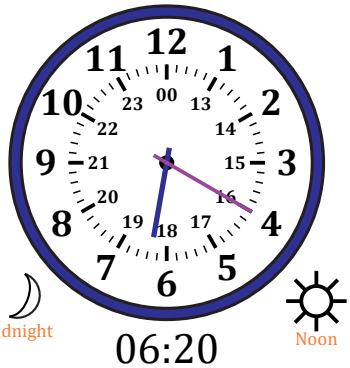

06:20

7. 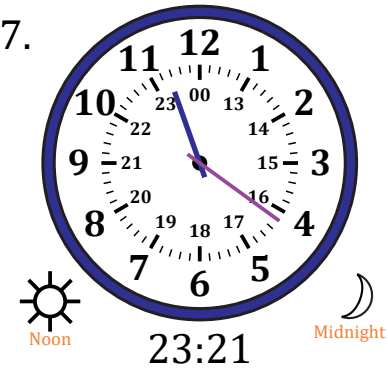

23:21

8. 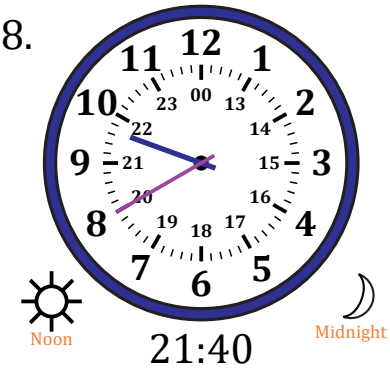

21:40

9. 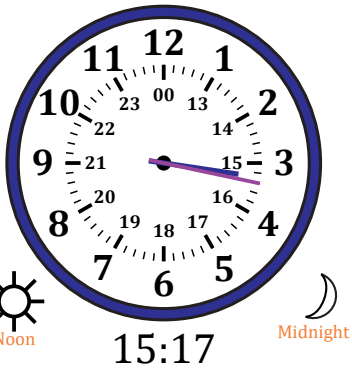

15:17

10. 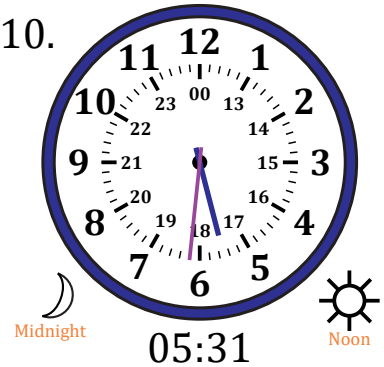

05:31

11. 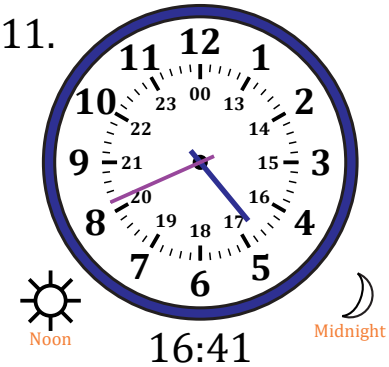

16:41

12. 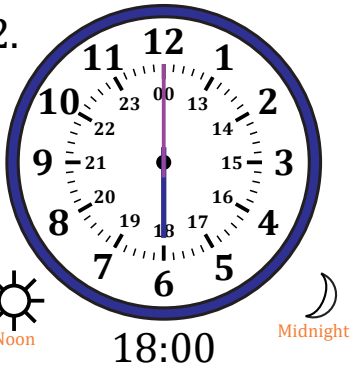

18:00