Sketching Time on Analog Clocks (G)

Name: _____ Date: _____

Sketch each time on the clock face above it.

1. 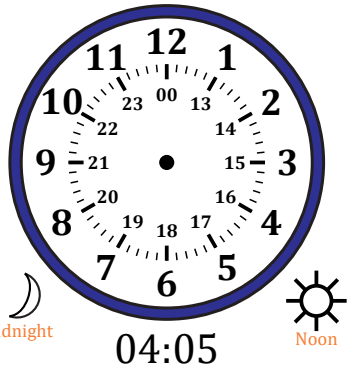

04:05

2. 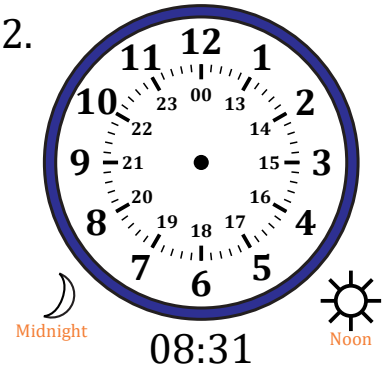

08:31

3. 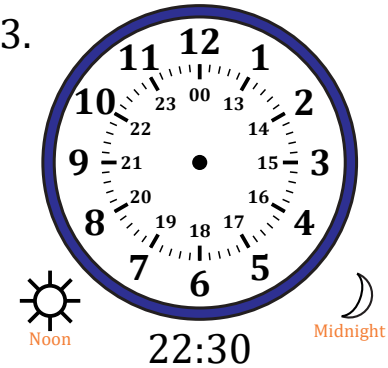

22:30

4. 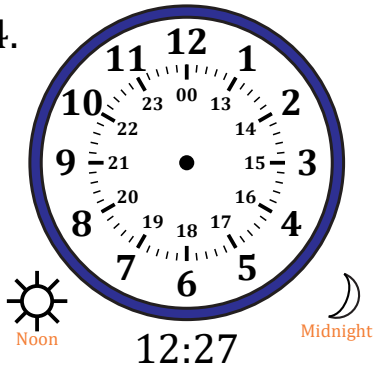

12:27

5. 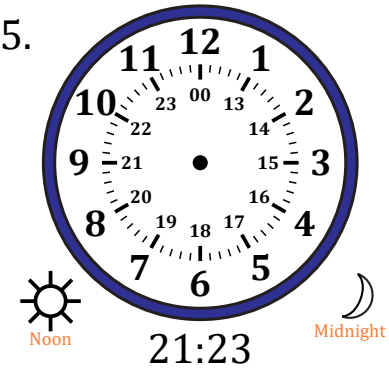

21:23

6. 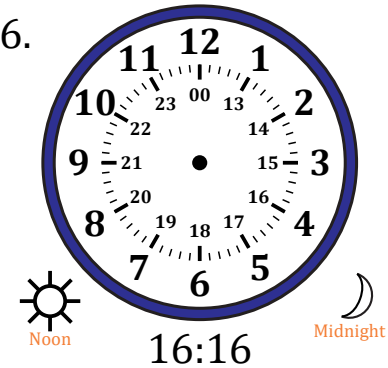

16:16

7. 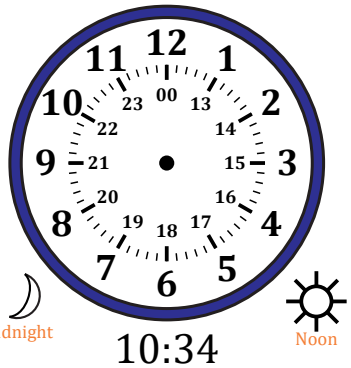

10:34

8. 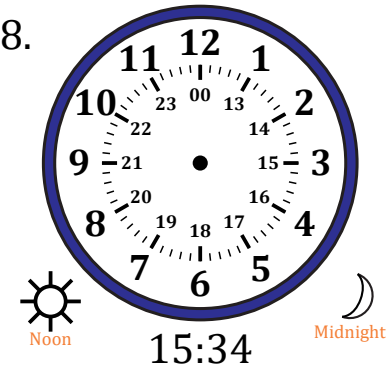

15:34

9. 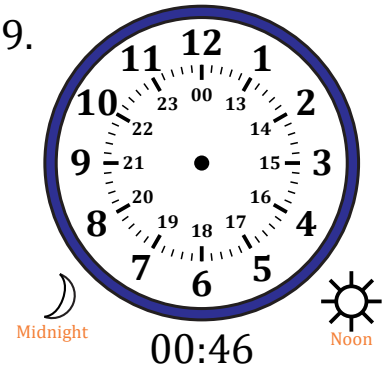

00:46

10. 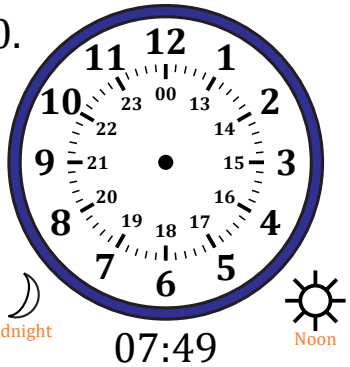

07:49

11. 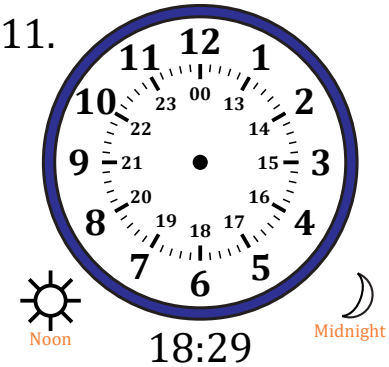

18:29

12. 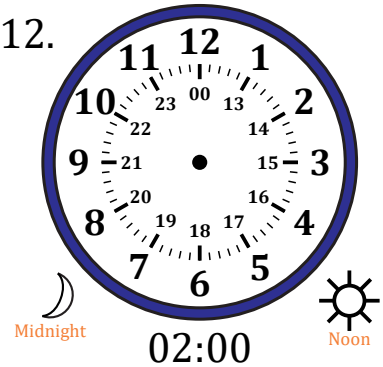

02:00

Sketching Time on Analog Clocks (G) Answers

Name: _____ Date: _____

Sketch each time on the clock face above it.

1. 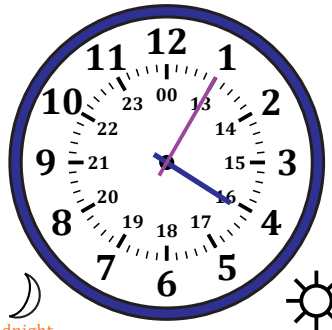

04:05

2. 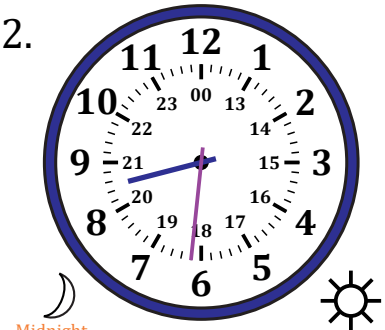

08:31

3. 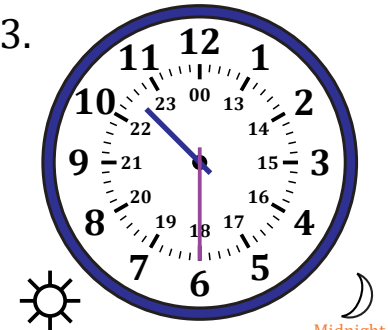

22:30

4. 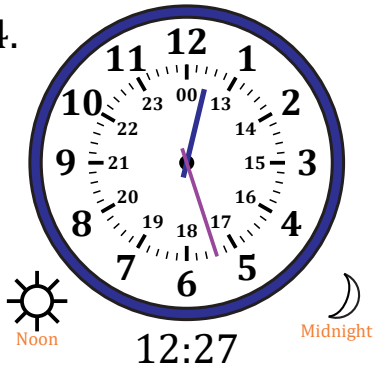

12:27

5. 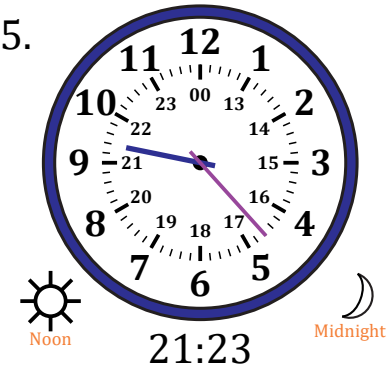

21:23

6. 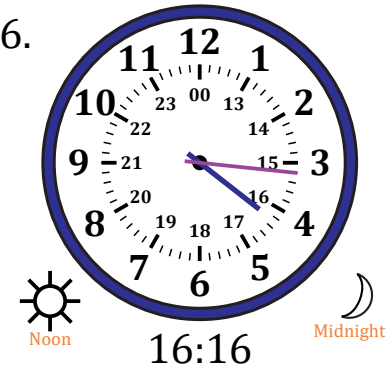

16:16

7. 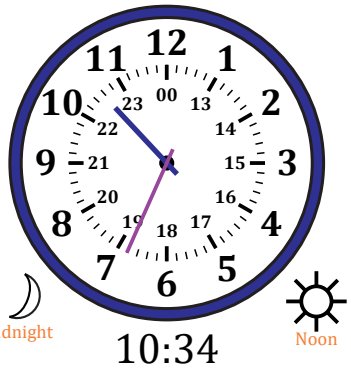

10:34

8. 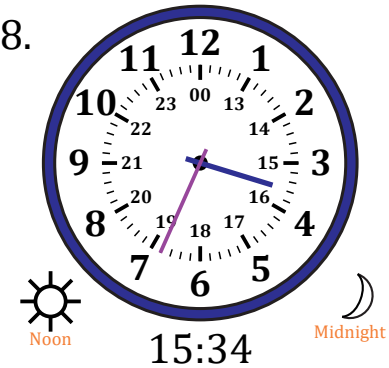

15:34

9. 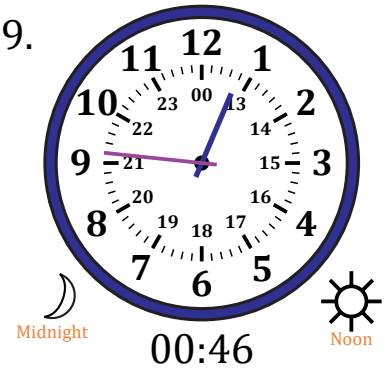

00:46

10. 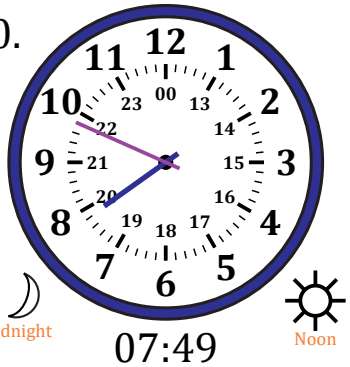

07:49

11. 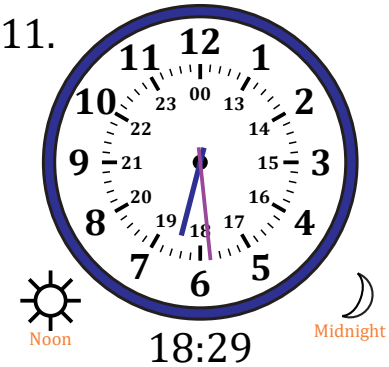

18:29

12. 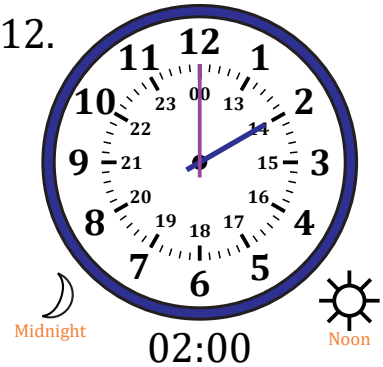

02:00