# Sketching Time on Analog Clocks (I)

Name: _____ Date: _____

Sketch each time on the clock face above it.

1. 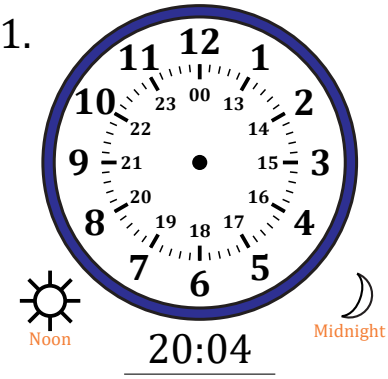

20:04

2. 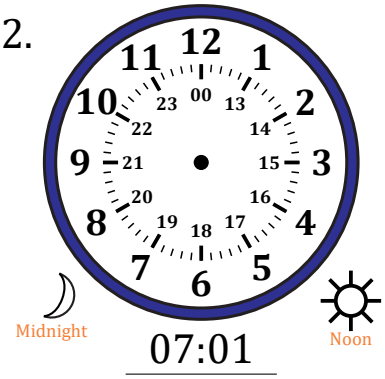

07:01

3. 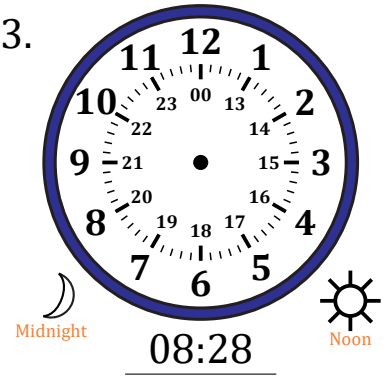

08:28

4. 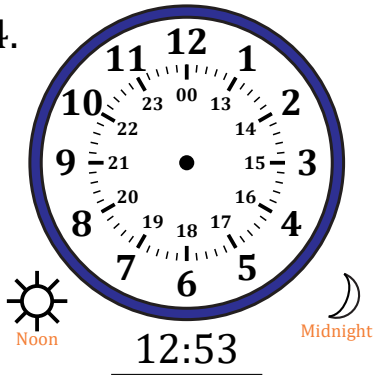

12:53

5. 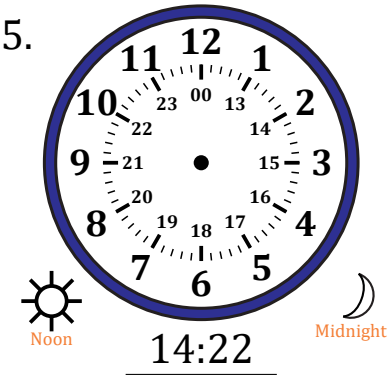

14:22

6. 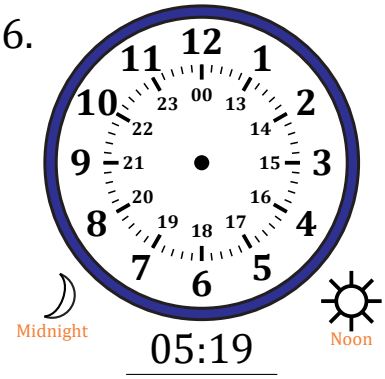

05:19

7. 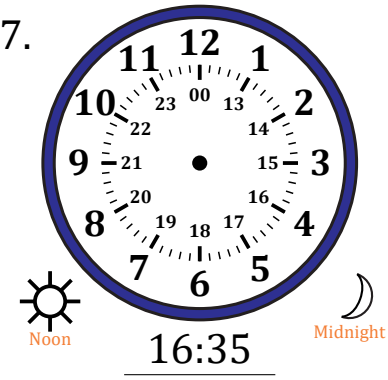

16:35

8. 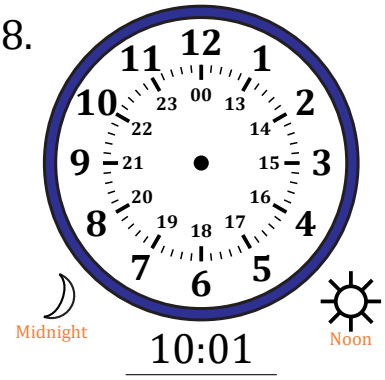

10:01

9. 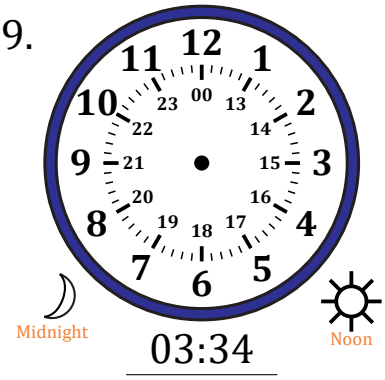

03:34

10. 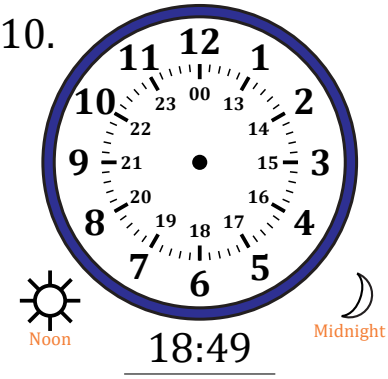

18:49

11. 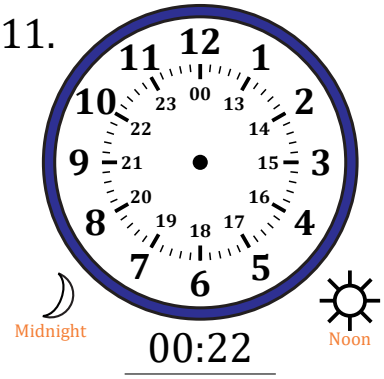

00:22

12. 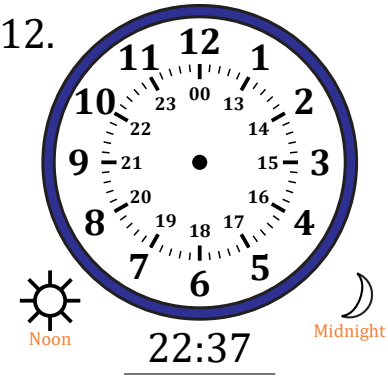

22:37

# Sketching Time on Analog Clocks (I) Answers

Name: _____ Date: _____

Sketch each time on the clock face above it.

1. 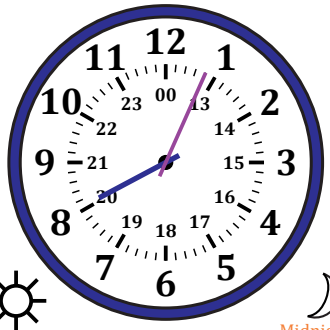

20:04

2. 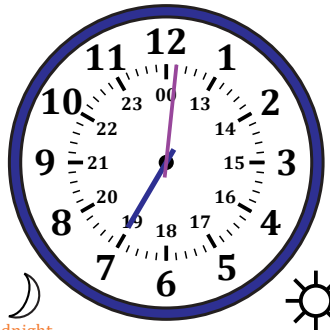

07:01

3. 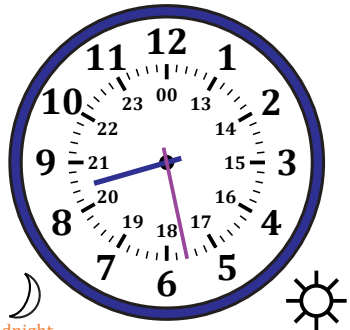

08:28

4. 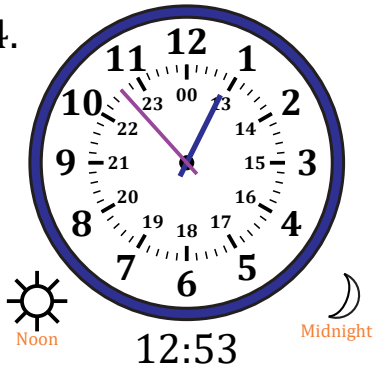

12:53

5. 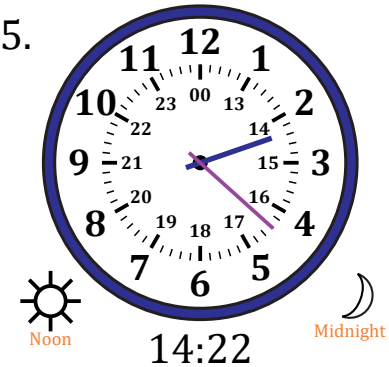

14:22

6. 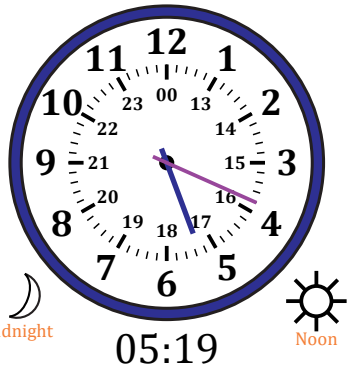

05:19

7. 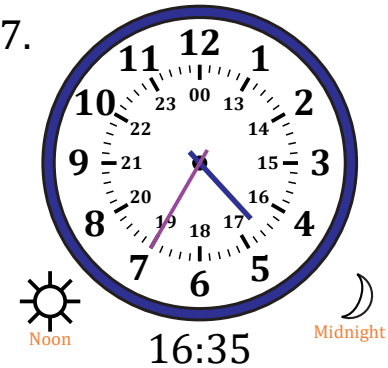

16:35

8. 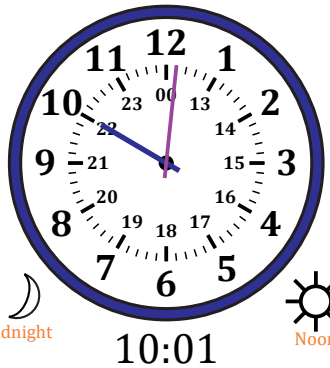

10:01

9. 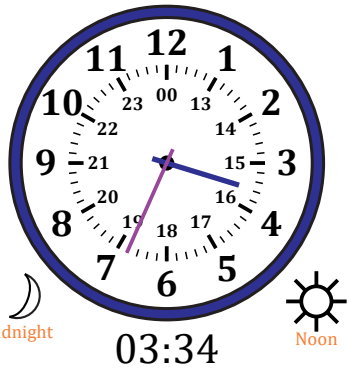

03:34

10. 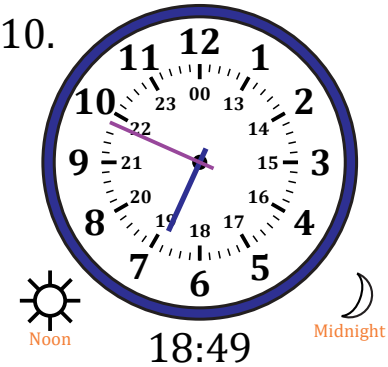

18:49

11. 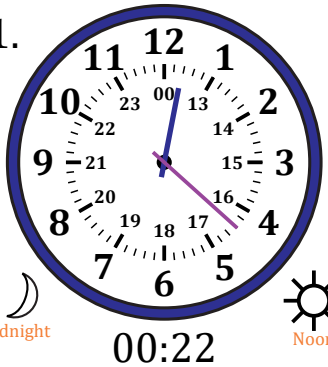

00:22

12. 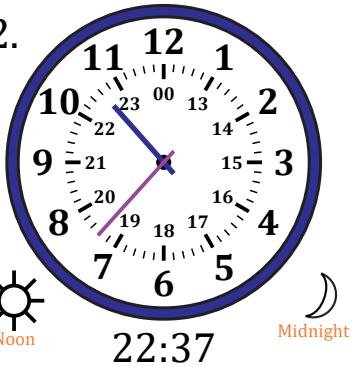

22:37