Sketching Time on Analog Clocks (A)

Name: _____ Date: _____

Sketch each time on the clock face above it.

1. 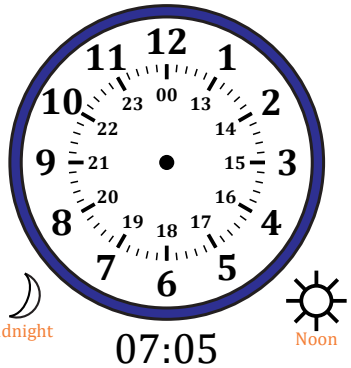

07:05

2. 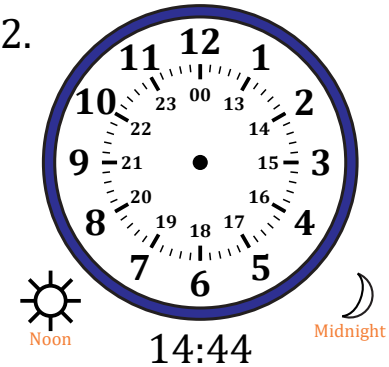

14:44

3. 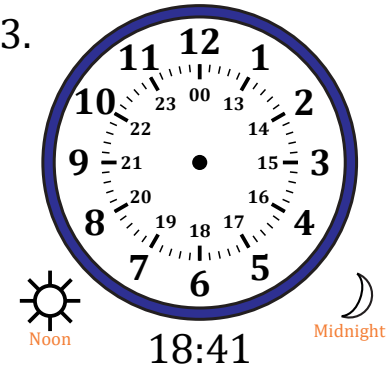

18:41

4. 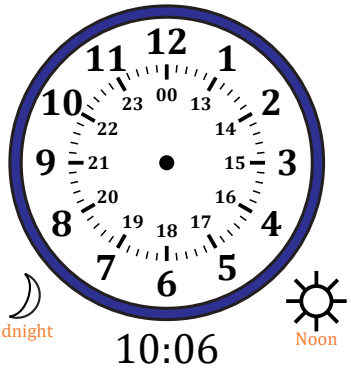

10:06

5. 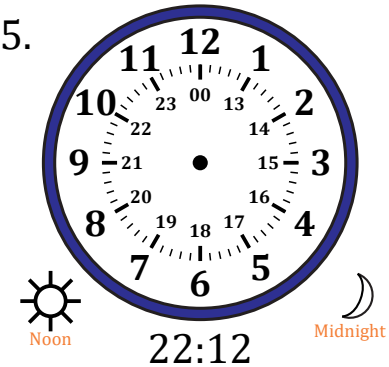

22:12

6. 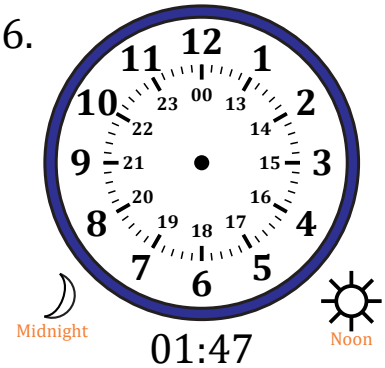

01:47

7. 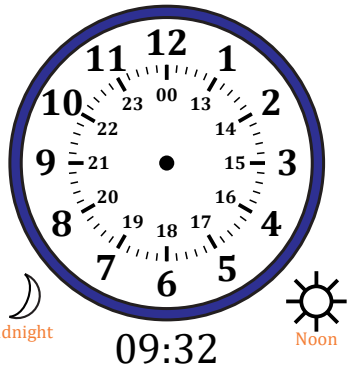

09:32

8. 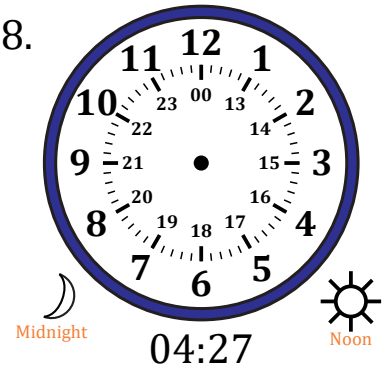

04:27

9. 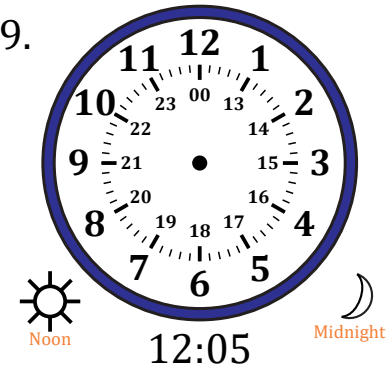

12:05

10. 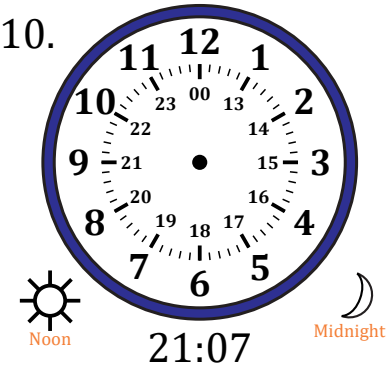

21:07

11. 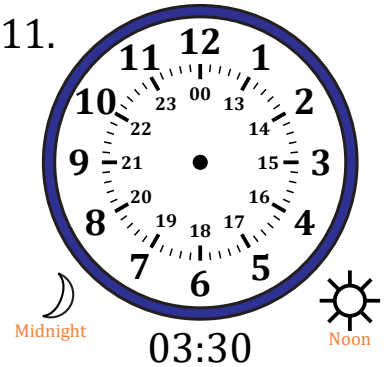

03:30

12. 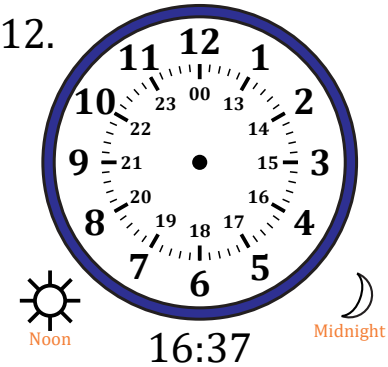

16:37

Sketching Time on Analog Clocks (A) Answers

Name: _____ Date: _____

Sketch each time on the clock face above it.

1. 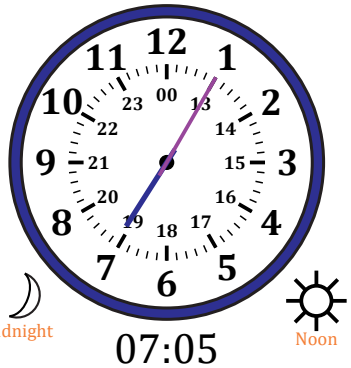

07:05

2. 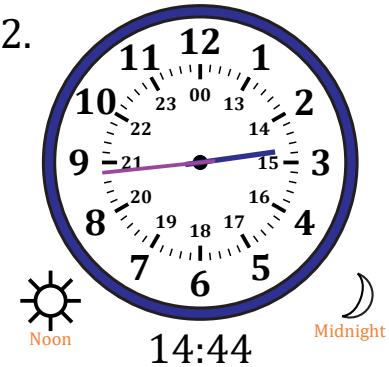

14:44

3. 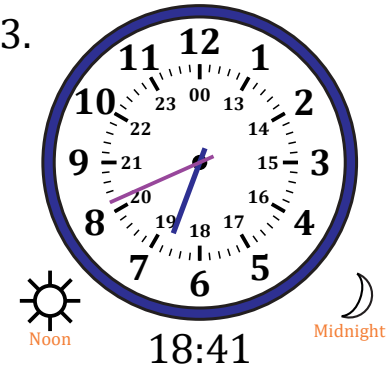

18:41

4. 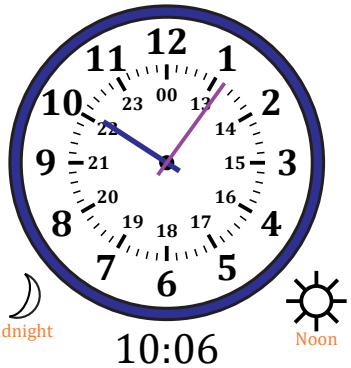

10:06

5. 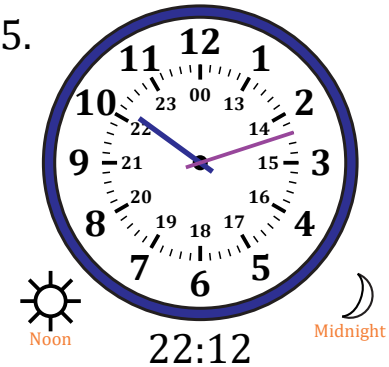

22:12

6. 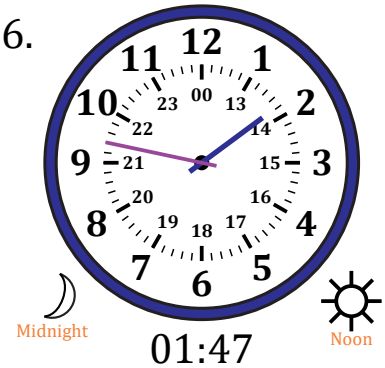

01:47

7. 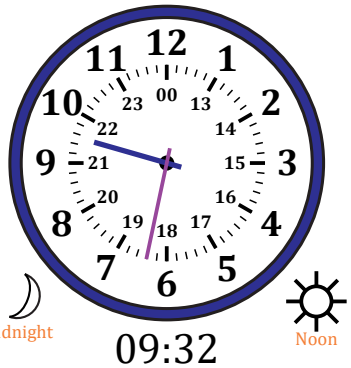

09:32

8. 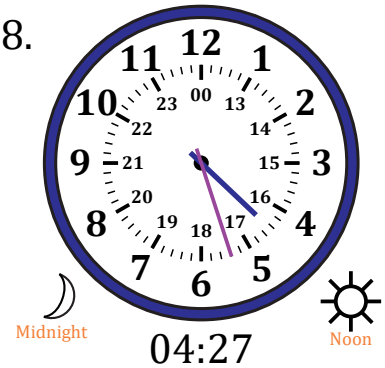

04:27

9. 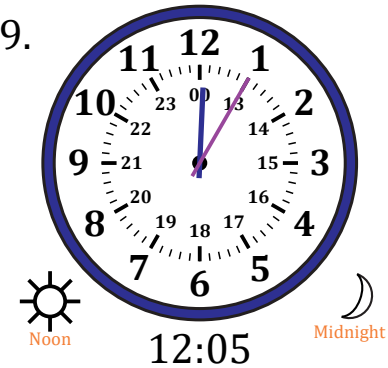

12:05

10. 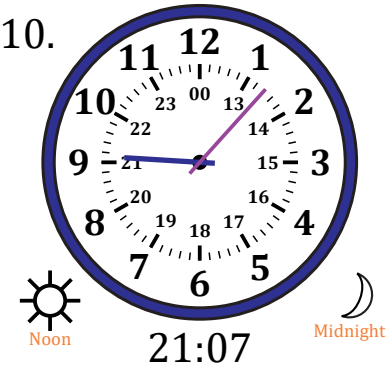

21:07

11. 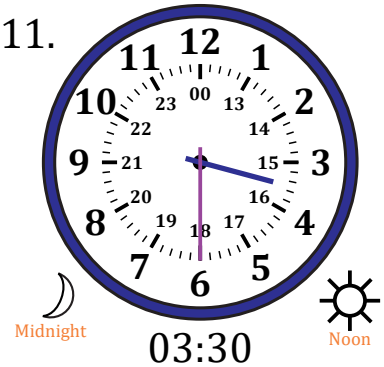

03:30

12. 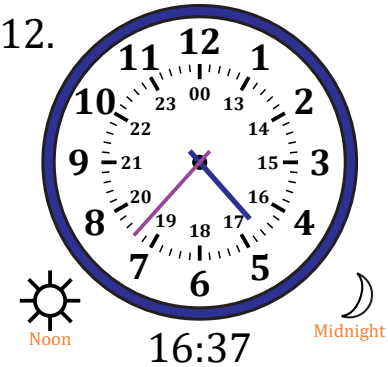

16:37

Sketching Time on Analog Clocks (B)

Name: _____ Date: _____

Sketch each time on the clock face above it.

1. 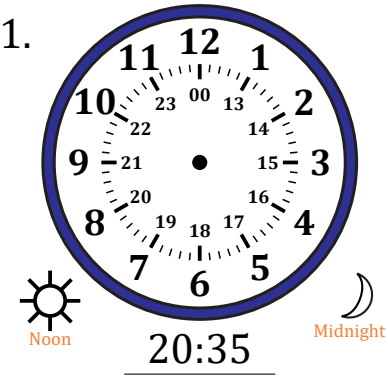

20:35

2. 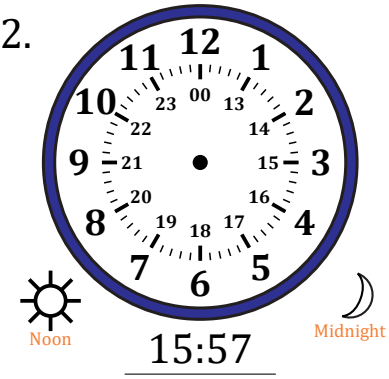

15:57

3. 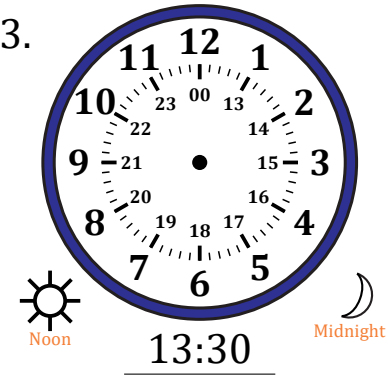

13:30

4. 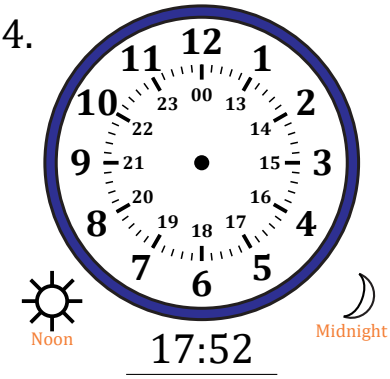

17:52

5. 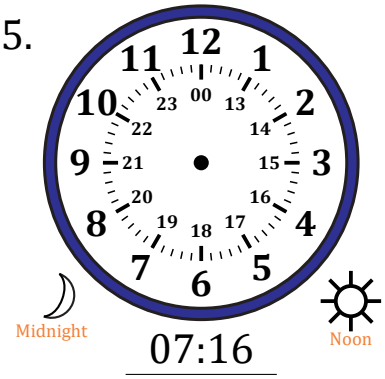

07:16

6. 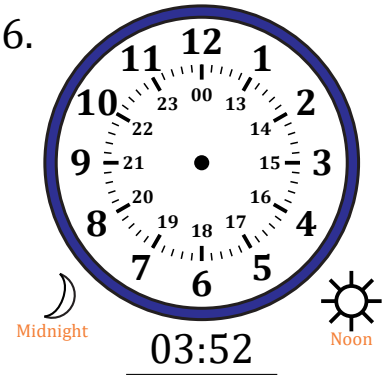

03:52

7. 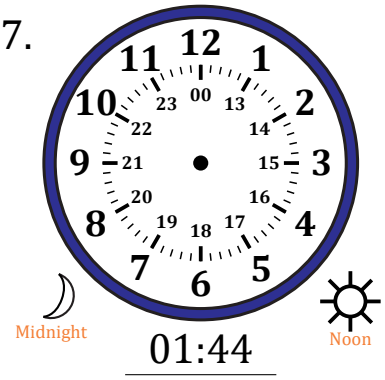

01:44

8. 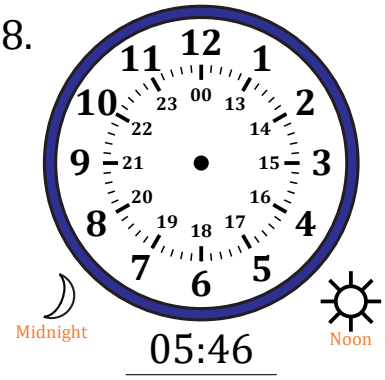

05:46

9. 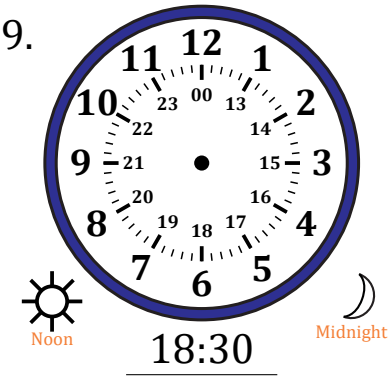

18:30

10. 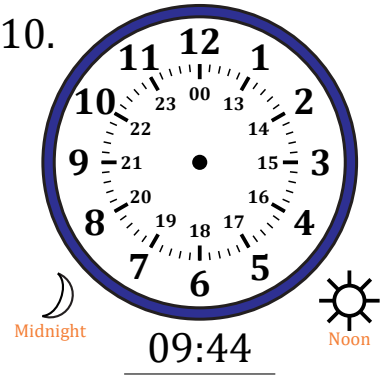

09:44

11. 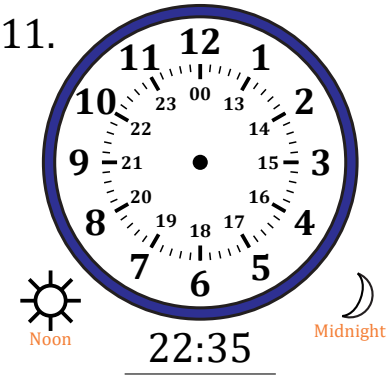

22:35

12. 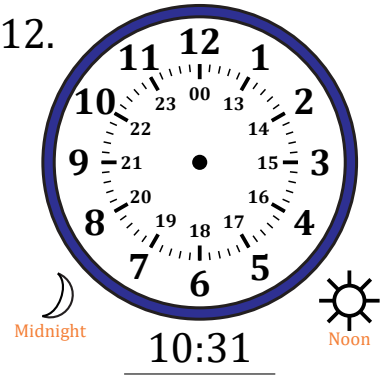

10:31

Sketching Time on Analog Clocks (B) Answers

Name: _____ Date: _____

Sketch each time on the clock face above it.

1. 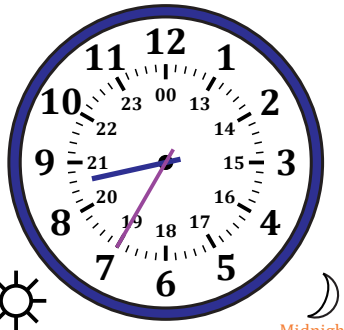

20:35

2. 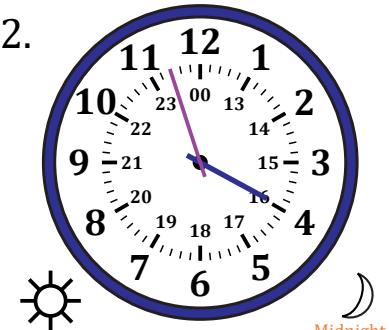

15:57

3. 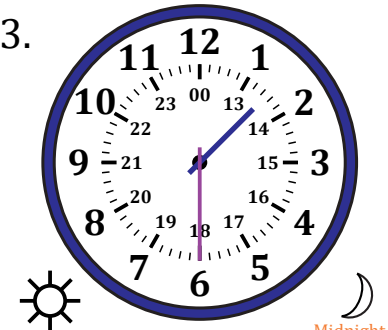

13:30

4. 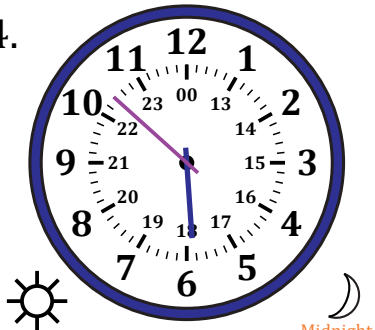

17:52

5. 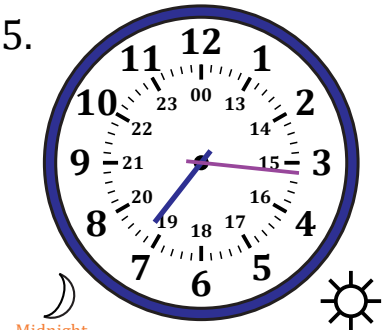

07:16

6. 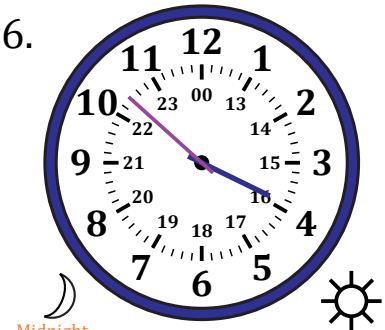

03:52

7. 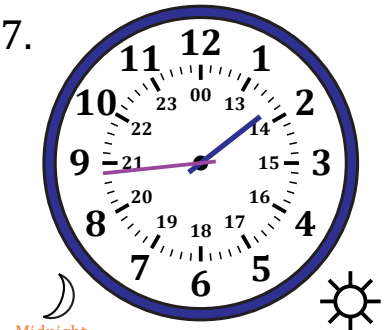

01:44

8. 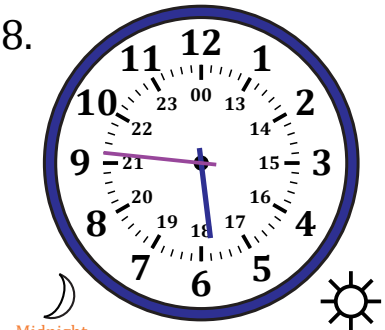

05:46

9. 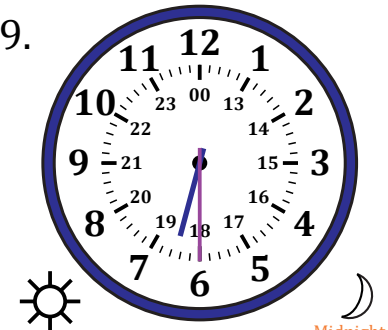

18:30

10. 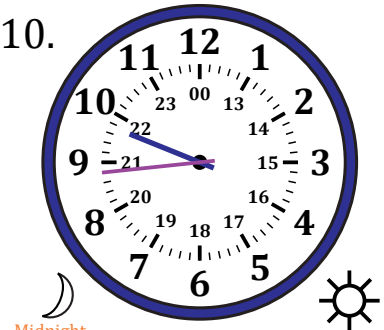

09:44

11. 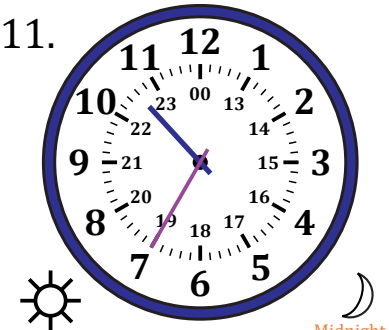

22:35

12. 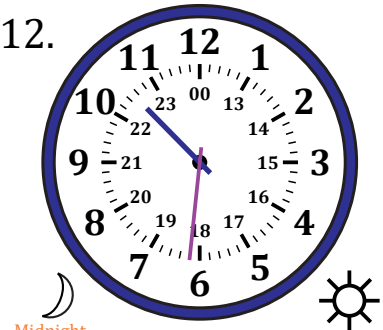

10:31

Sketching Time on Analog Clocks (C)

Name: _____ Date: _____

Sketch each time on the clock face above it.

1. 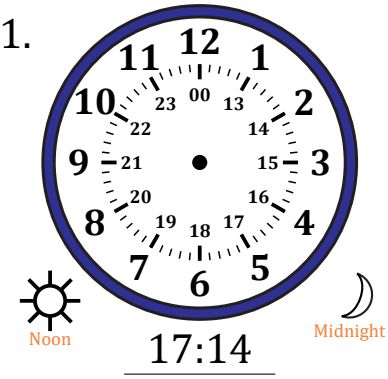

17:14

2. 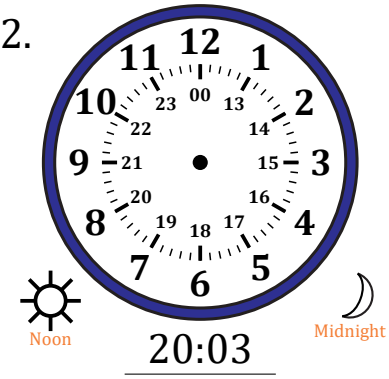

20:03

3. 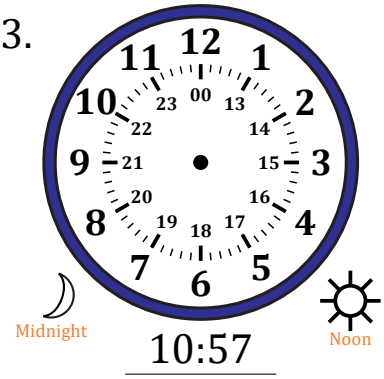

10:57

4. 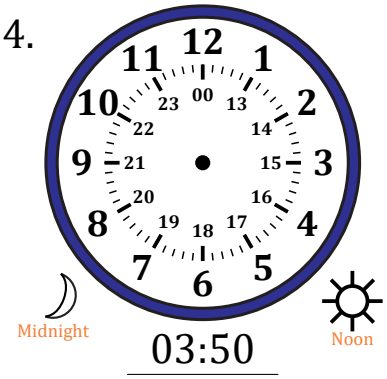

03:50

5. 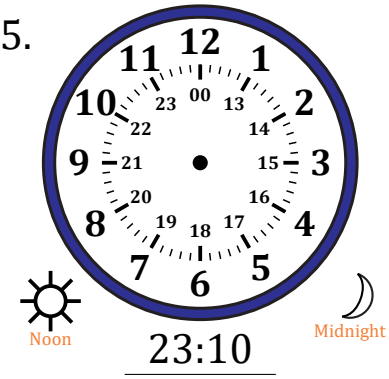

23:10

6. 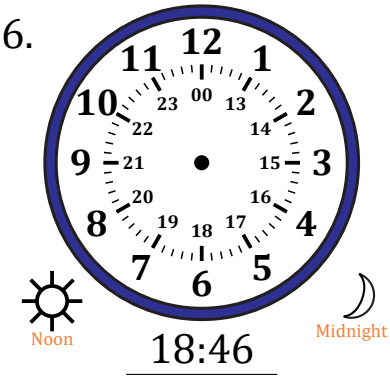

18:46

7. 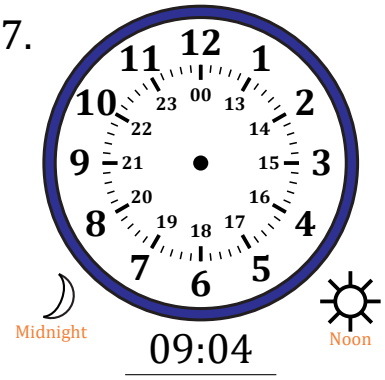

09:04

8. 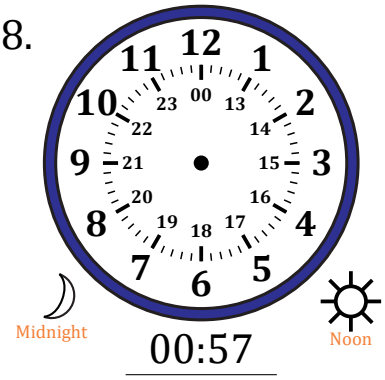

00:57

9. 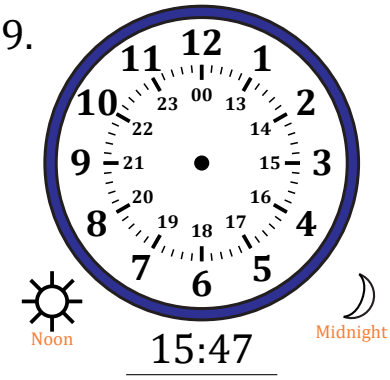

15:47

10. 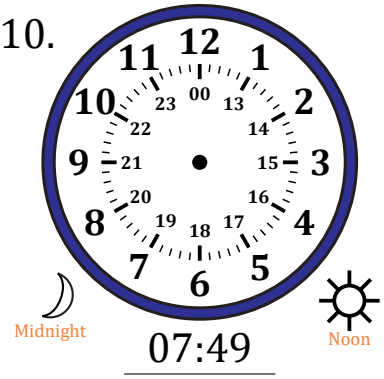

07:49

11. 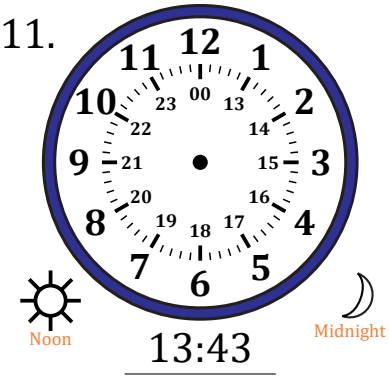

13:43

12. 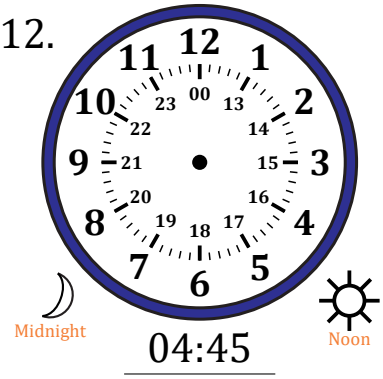

04:45

Sketching Time on Analog Clocks (C) Answers

Name: _____ Date: _____

Sketch each time on the clock face above it.

1. 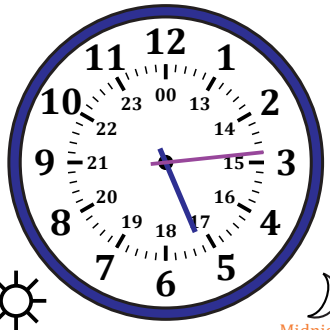

17:14

2. 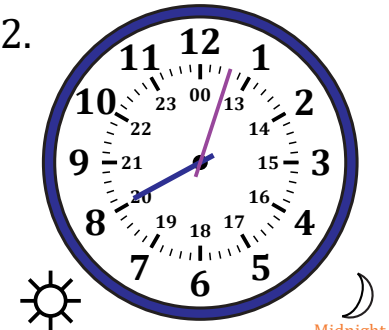

20:03

3. 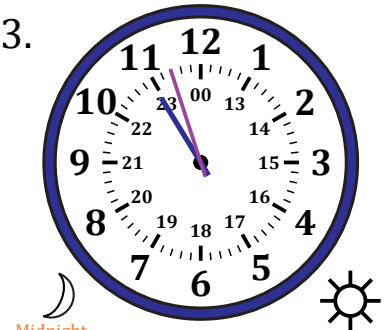

10:57

4. 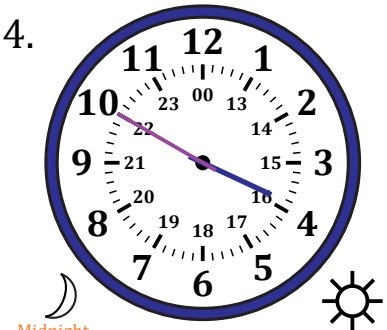

03:50

5. 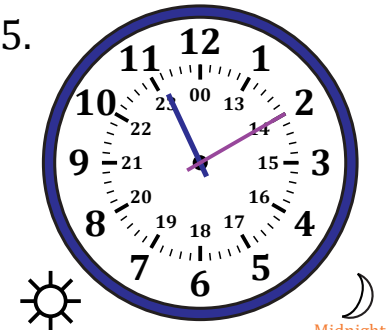

23:10

6. 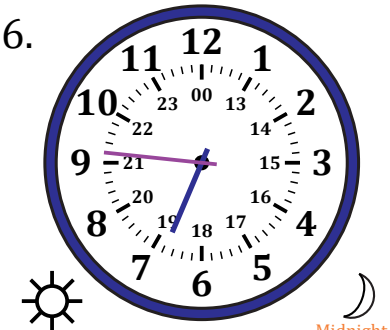

18:46

7. 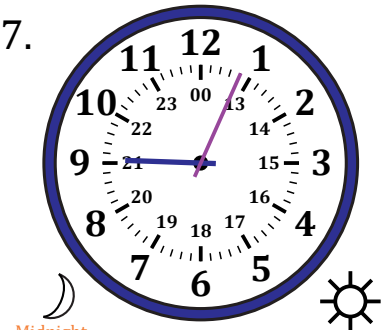

09:04

8. 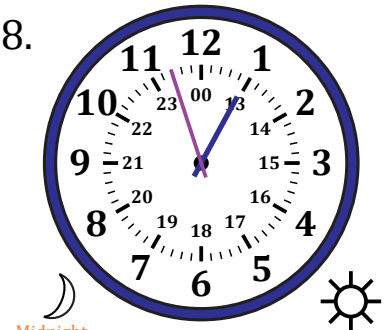

00:57

9. 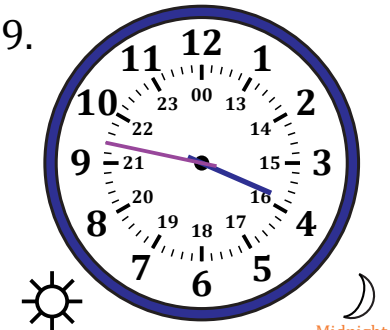

15:47

10. 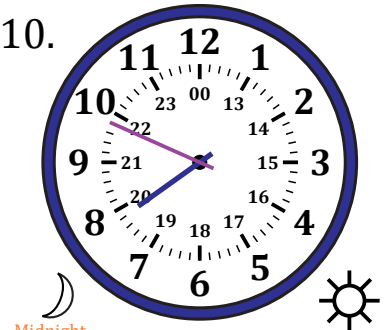

07:49

11. 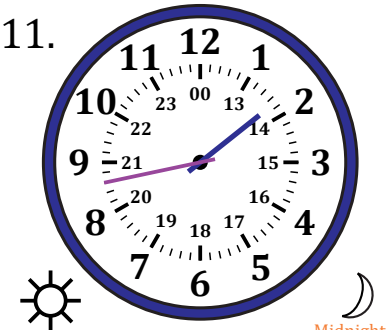

13:43

12. 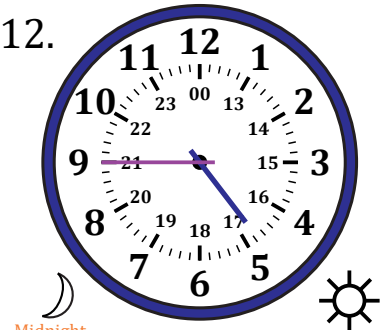

04:45

Sketching Time on Analog Clocks (D)

Name: _____ Date: _____

Sketch each time on the clock face above it.

1. 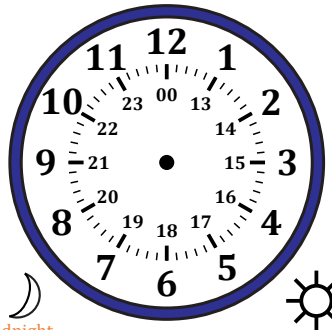

08:12

2. 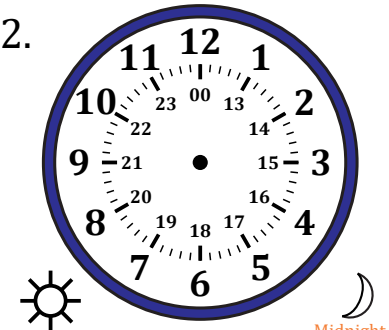

23:44

3. 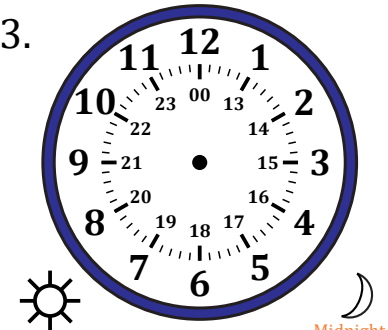

13:34

4. 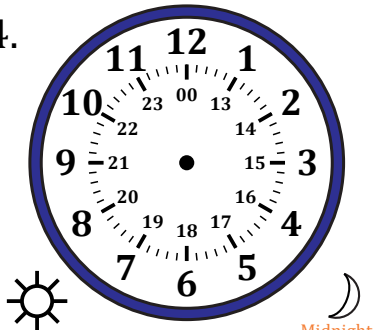

17:26

5. 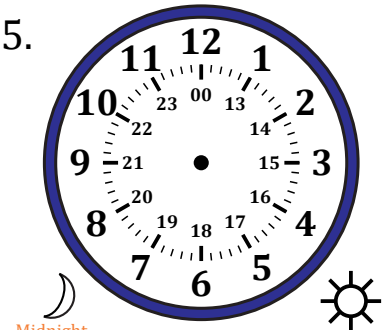

03:32

6. 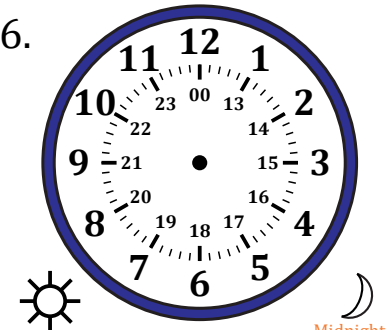

14:22

7. 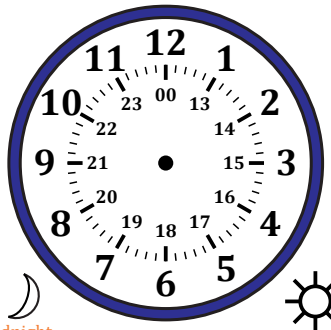

01:53

8. 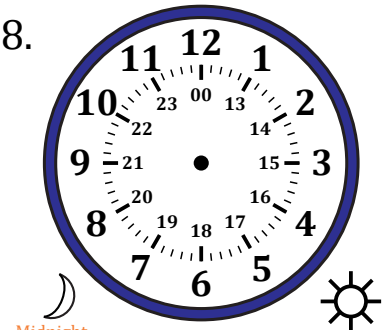

04:29

9. 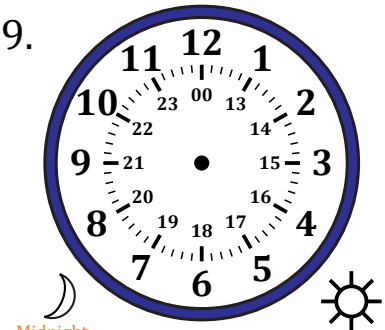

07:29

10. 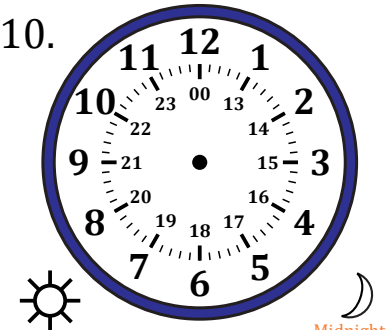

21:12

11. 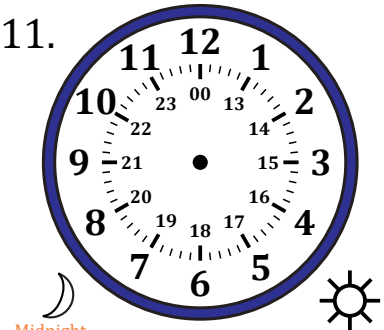

10:48

12. 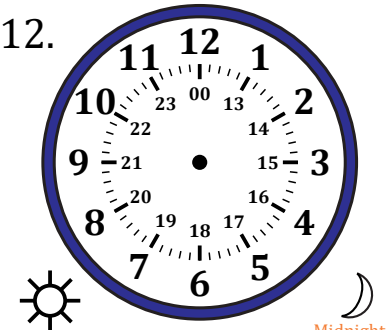

18:36

Sketching Time on Analog Clocks (D) Answers

Name: _____ Date: _____

Sketch each time on the clock face above it.

1. 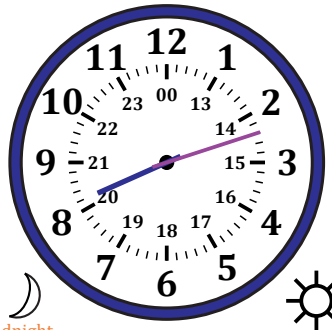

08:12

2. 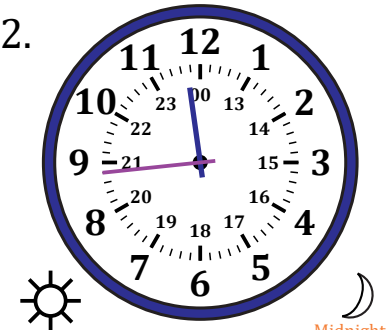

23:44

3. 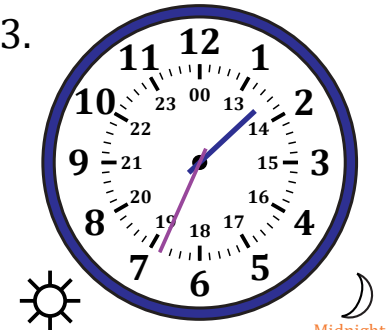

13:34

4. 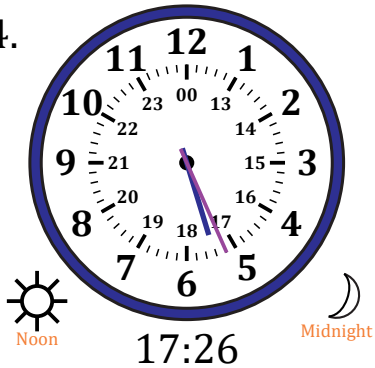

17:26

5. 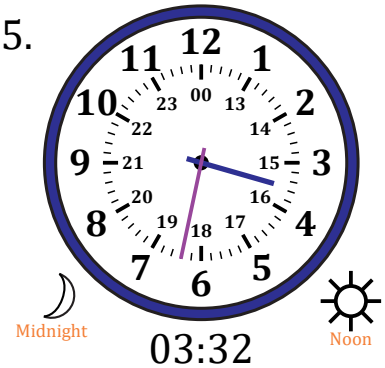

03:32

6. 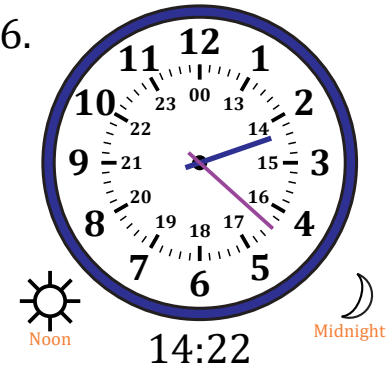

14:22

7. 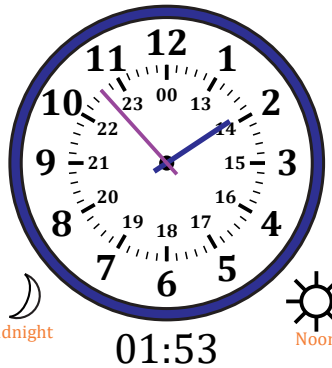

01:53

8. 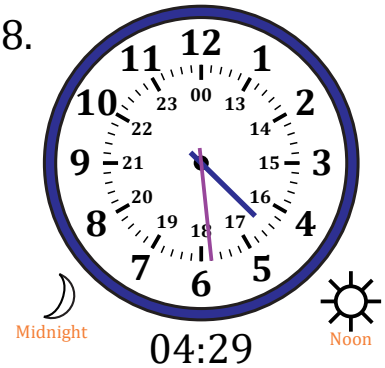

04:29

9. 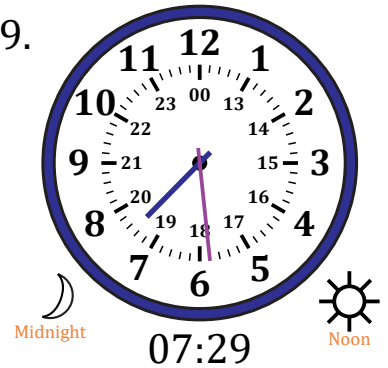

07:29

10. 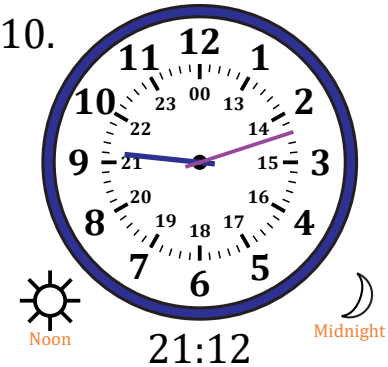

21:12

11. 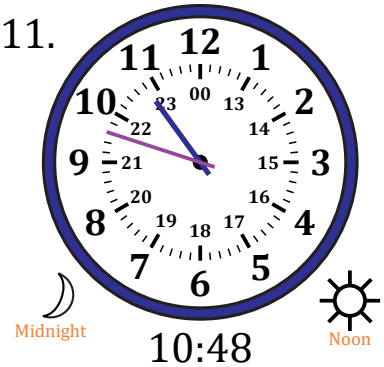

10:48

12. 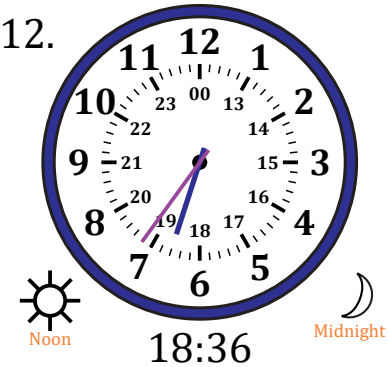

18:36

Sketching Time on Analog Clocks (E)

Name: _____ Date: _____

Sketch each time on the clock face above it.

1. 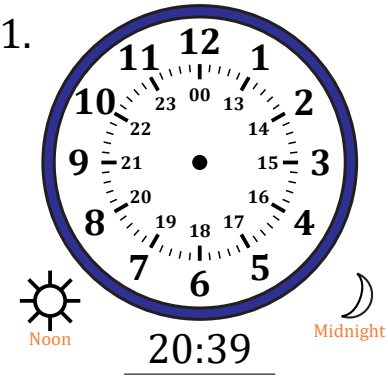

20:39

2. 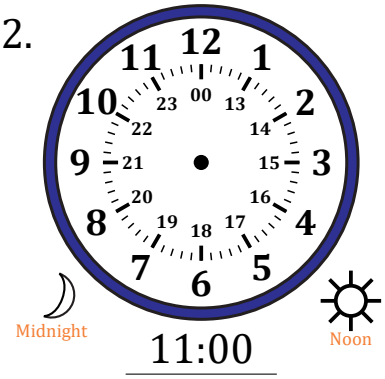

11:00

3. 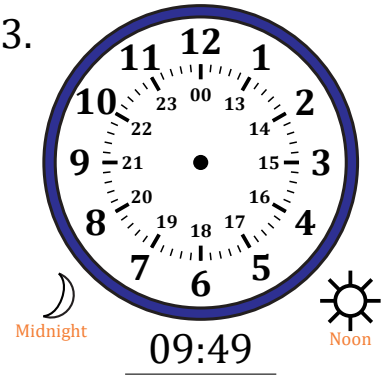

09:49

4. 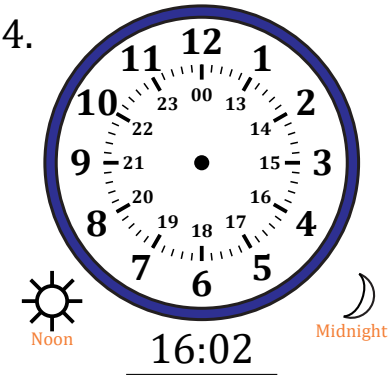

16:02

5. 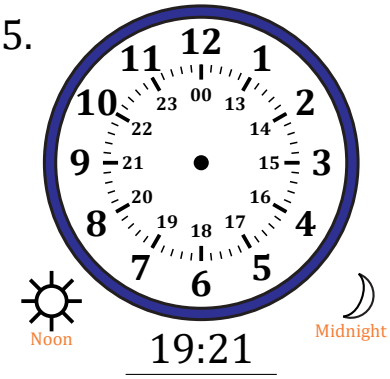

19:21

6. 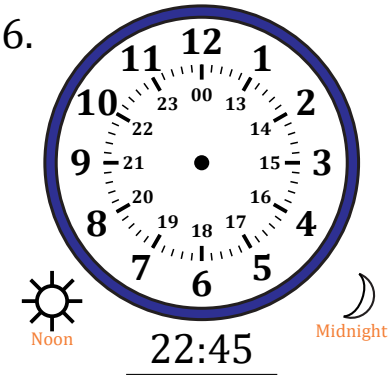

22:45

7. 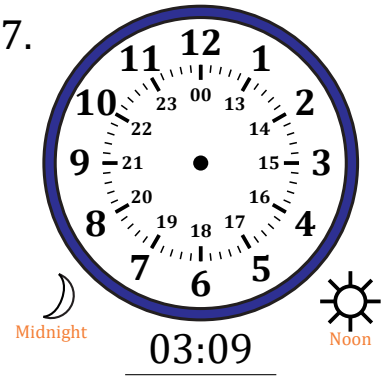

03:09

8. 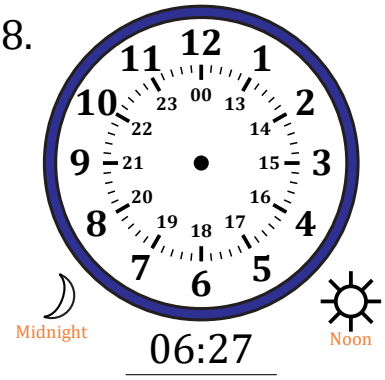

06:27

9. 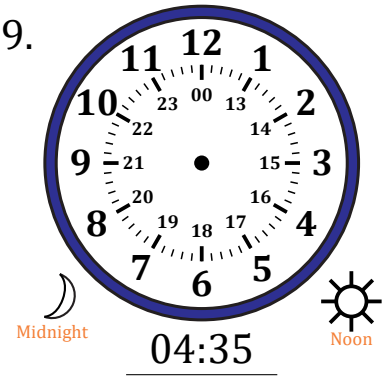

04:35

10. 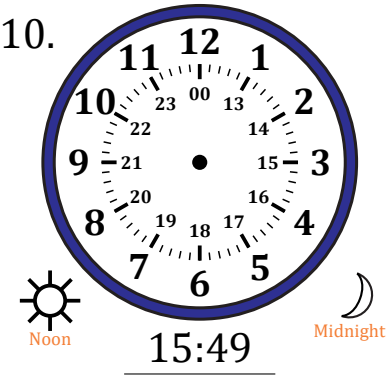

15:49

11. 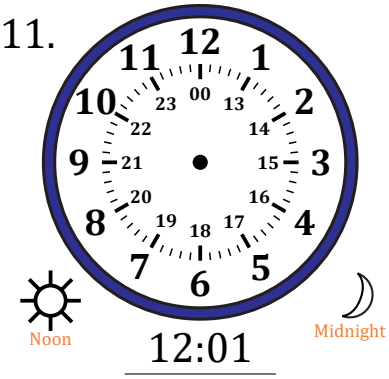

12:01

12. 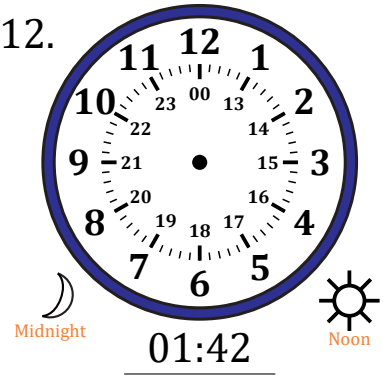

01:42

Sketching Time on Analog Clocks (E) Answers

Name: _____ Date: _____

Sketch each time on the clock face above it.

1. 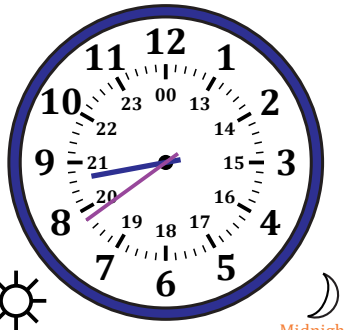

20:39

2. 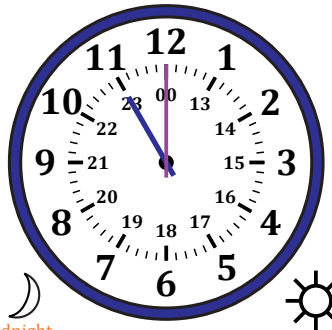

11:00

3. 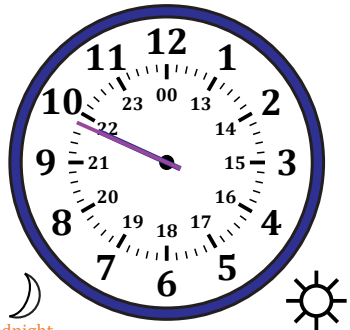

09:49

4. 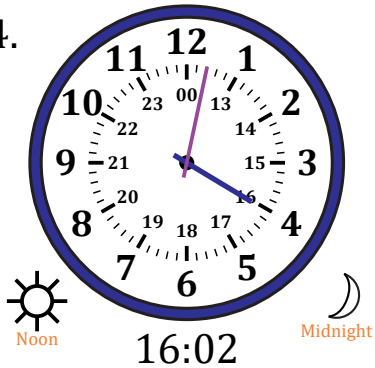

16:02

5. 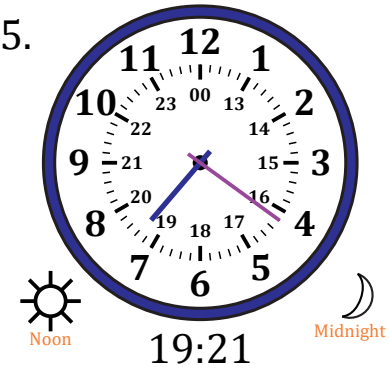

19:21

6. 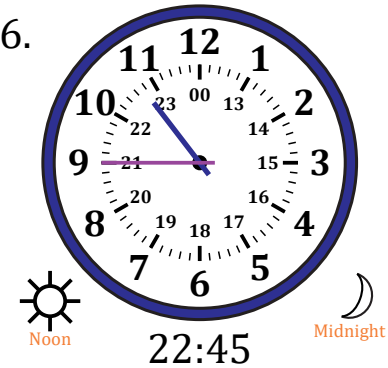

22:45

7. 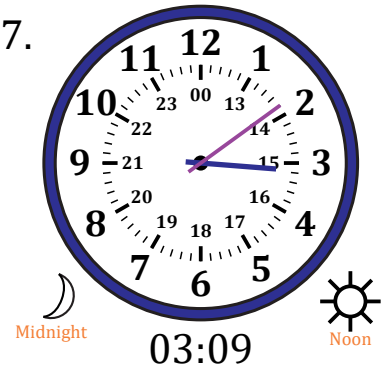

03:09

8. 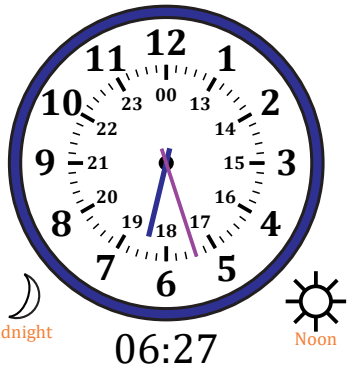

06:27

9. 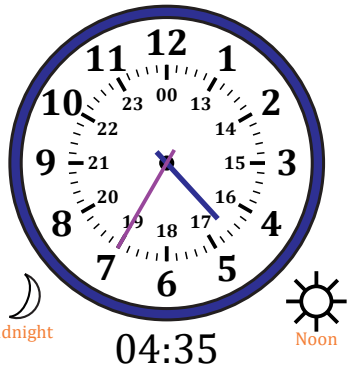

04:35

10. 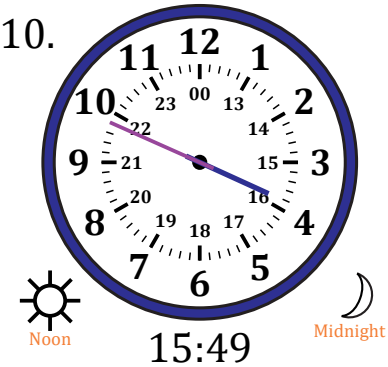

15:49

11. 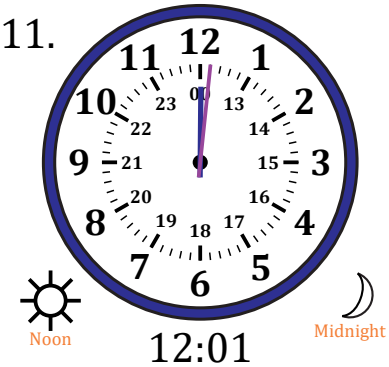

12:01

12. 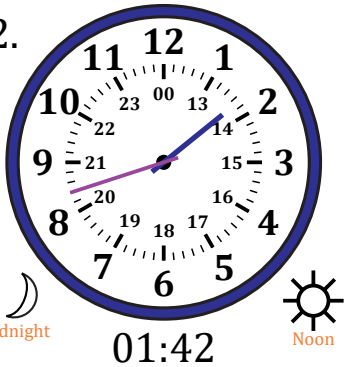

01:42

Sketching Time on Analog Clocks (F)

Name: _____ Date: _____

Sketch each time on the clock face above it.

1. 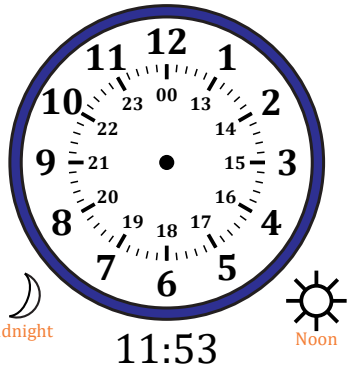

11:53

2. 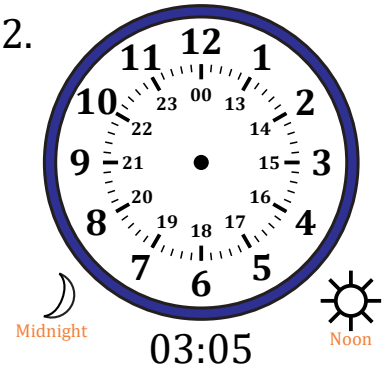

03:05

3. 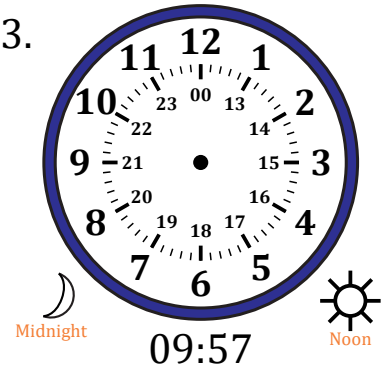

09:57

4. 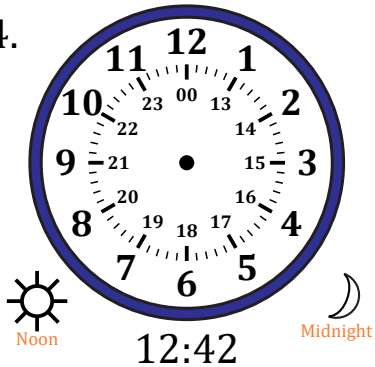

12:42

5. 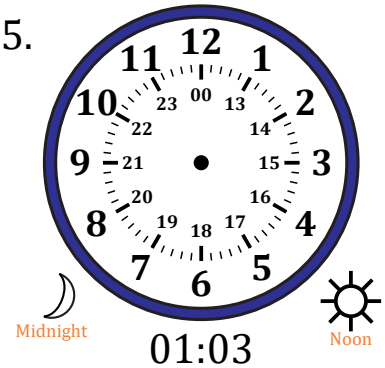

01:03

6. 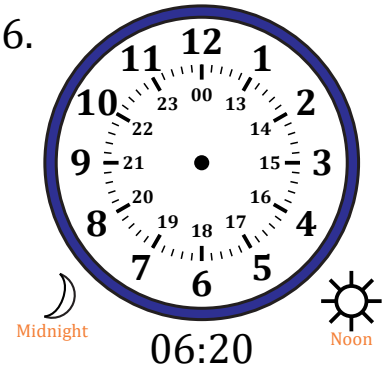

06:20

7. 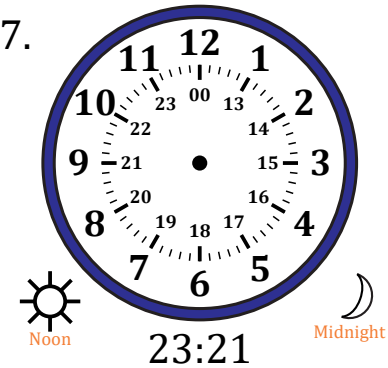

23:21

8. 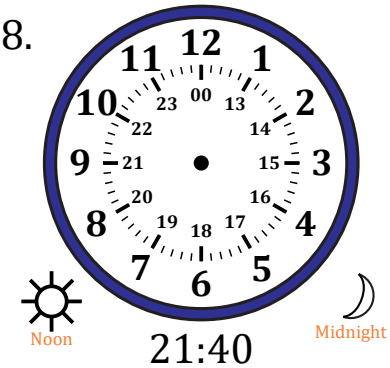

21:40

9. 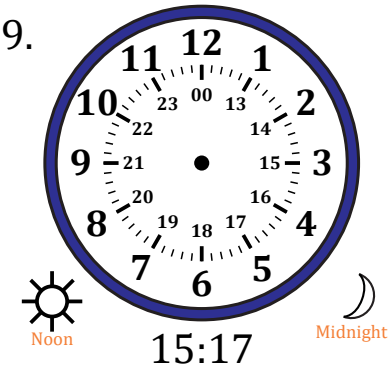

15:17

10. 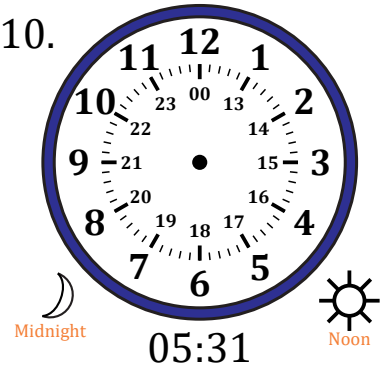

05:31

11. 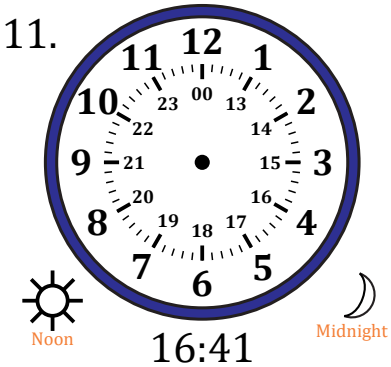

16:41

12. 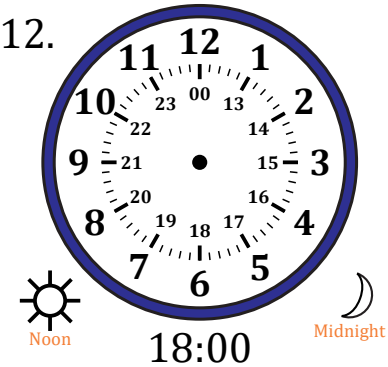

18:00

Sketching Time on Analog Clocks (F) Answers

Name: _____ Date: _____

Sketch each time on the clock face above it.

1. 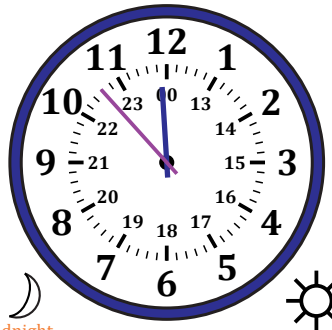

11:53

2. 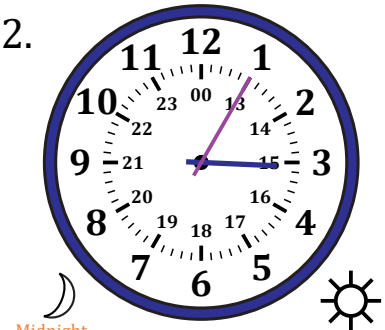

03:05

3. 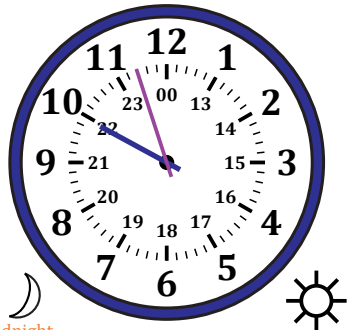

09:57

4. 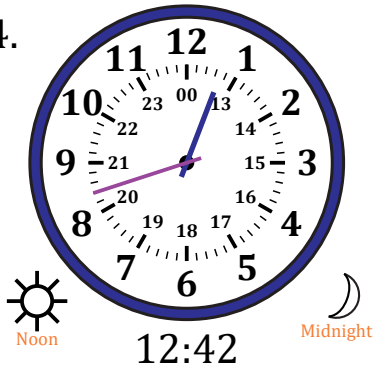

12:42

5. 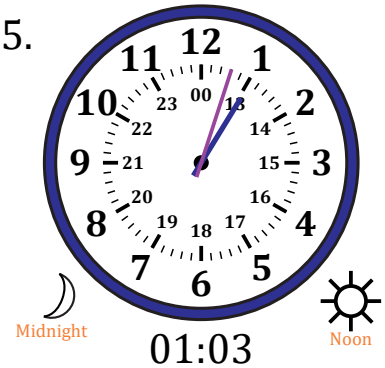

01:03

6. 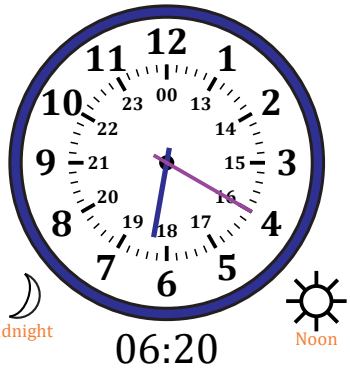

06:20

7. 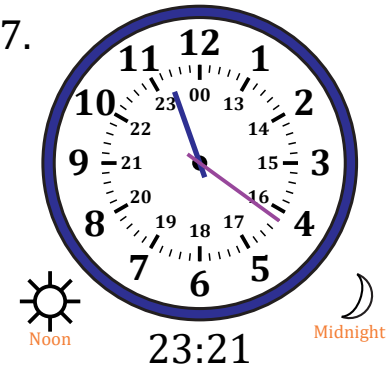

23:21

8. 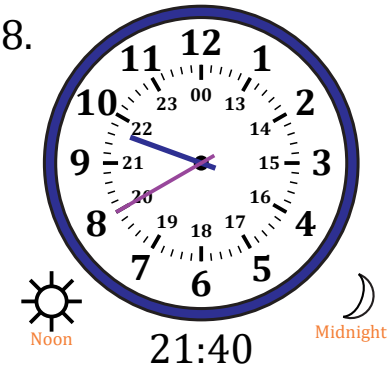

21:40

9. 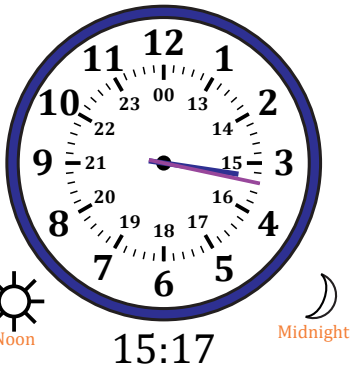

15:17

10. 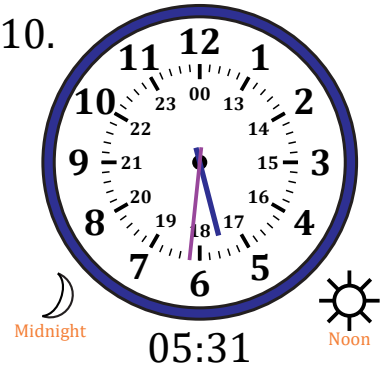

05:31

11. 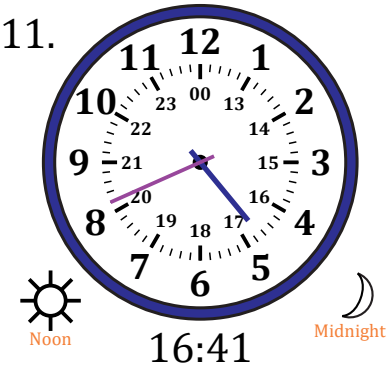

16:41

12. 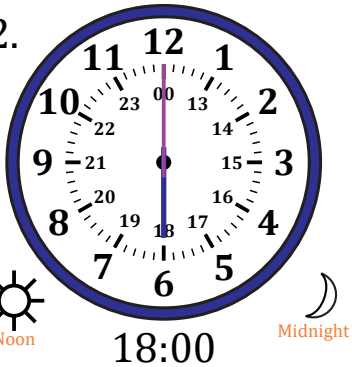

18:00

Sketching Time on Analog Clocks (G)

Name: _____ Date: _____

Sketch each time on the clock face above it.

1. 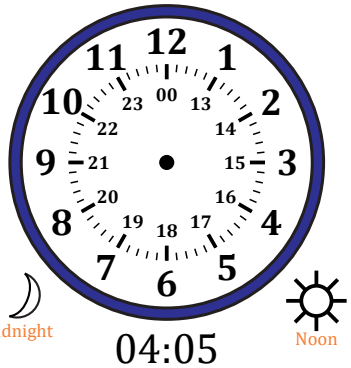

04:05

2. 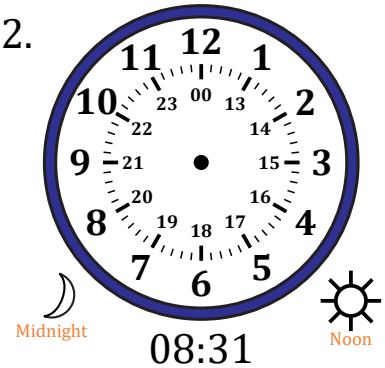

08:31

3. 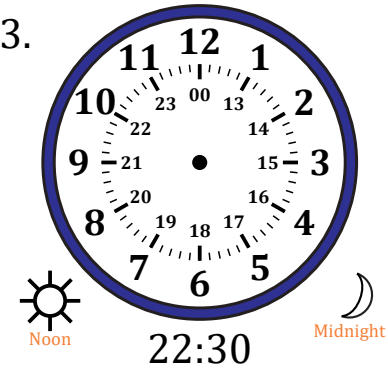

22:30

4. 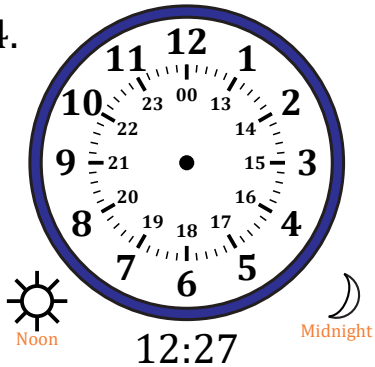

12:27

5. 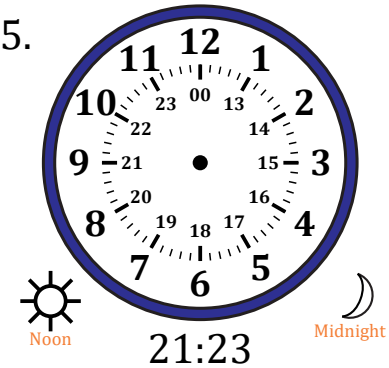

21:23

6. 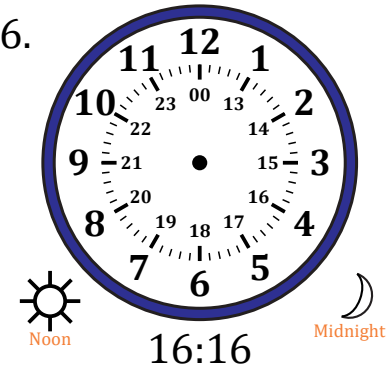

16:16

7. 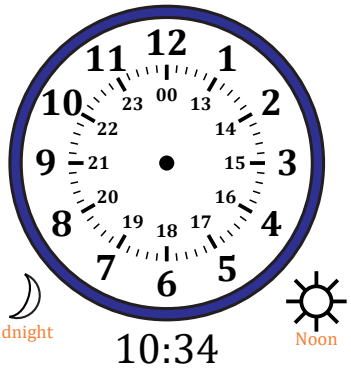

10:34

8. 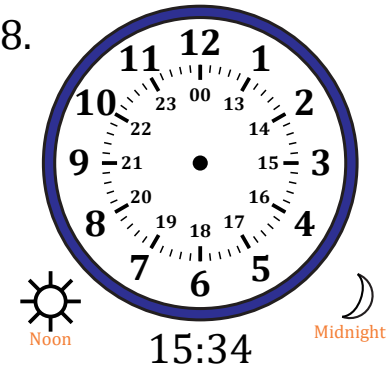

15:34

9. 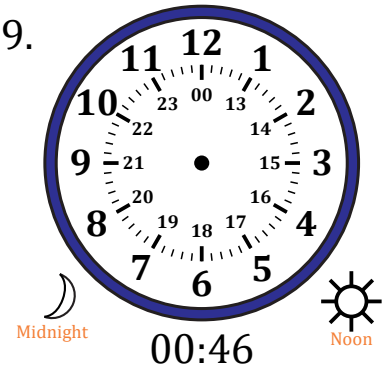

00:46

10. 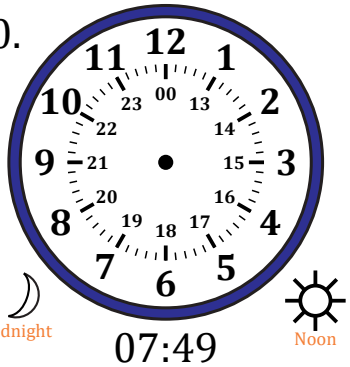

07:49

11. 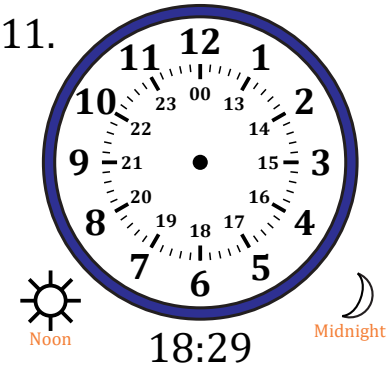

18:29

12. 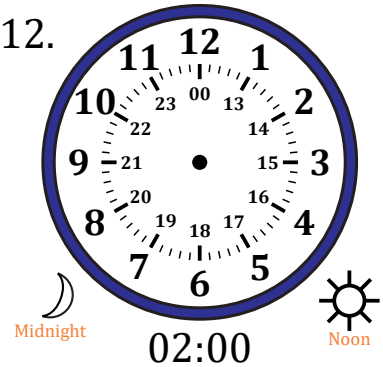

02:00

Sketching Time on Analog Clocks (G) Answers

Name: _____ Date: _____

Sketch each time on the clock face above it.

1. 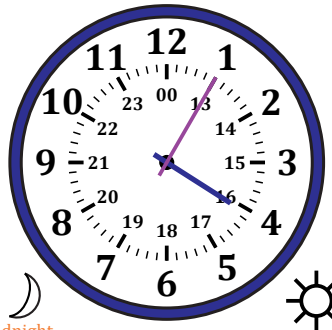

04:05

2. 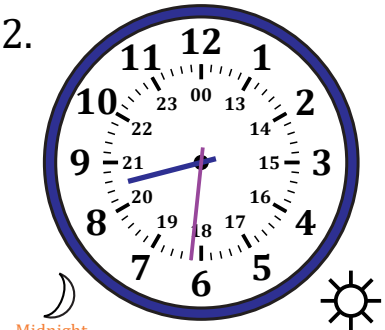

08:31

3. 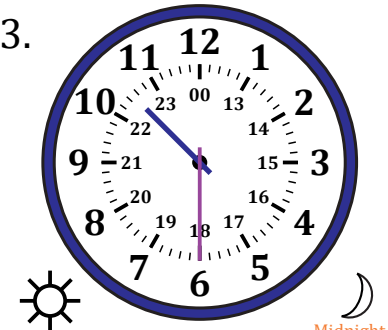

22:30

4. 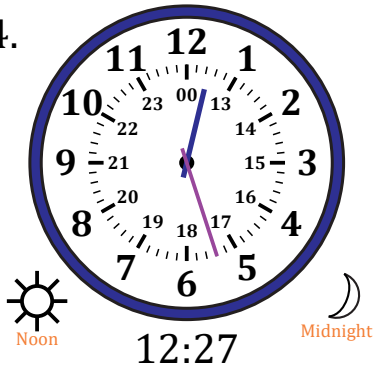

12:27

5. 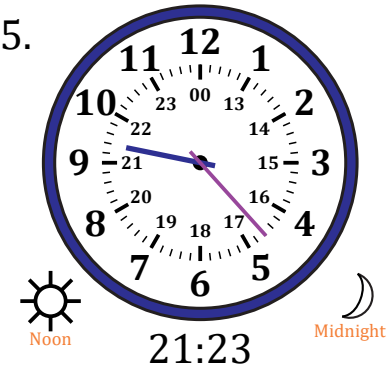

21:23

6. 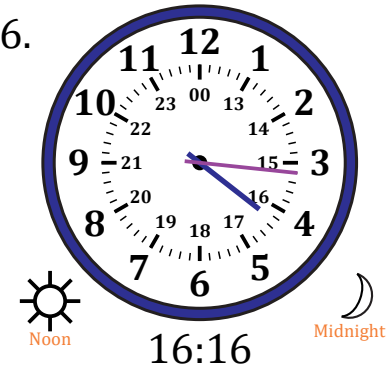

16:16

7. 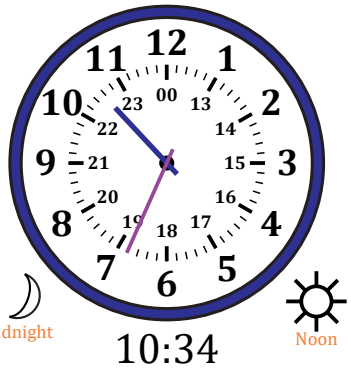

10:34

8. 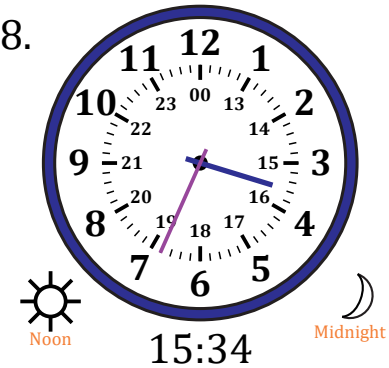

15:34

9. 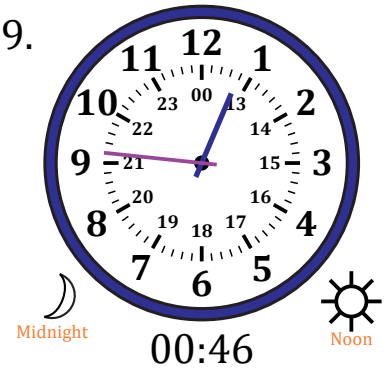

00:46

10. 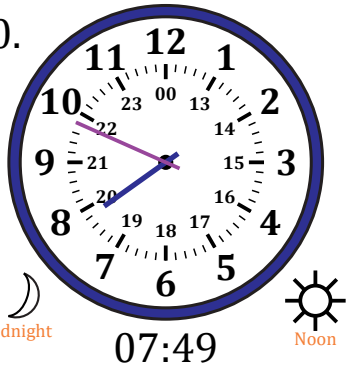

07:49

11. 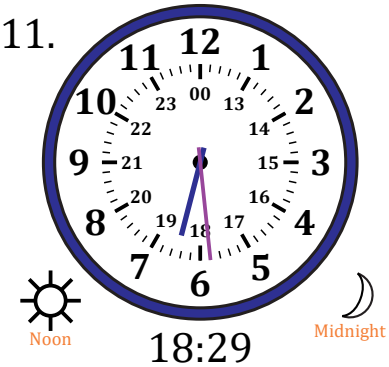

18:29

12. 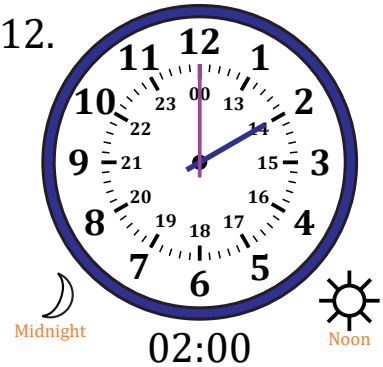

02:00

Sketching Time on Analog Clocks (H)

Name: _____ Date: _____

Sketch each time on the clock face above it.

1. 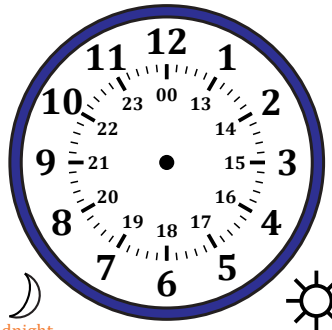

00:49

2. 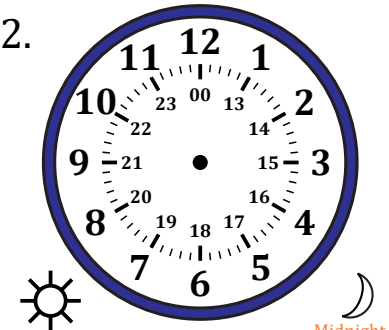

21:03

3. 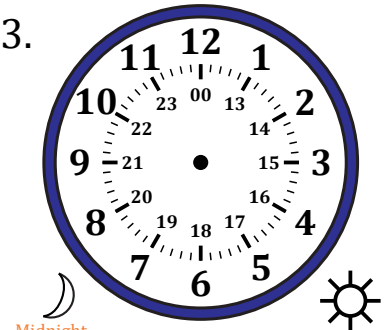

02:45

4. 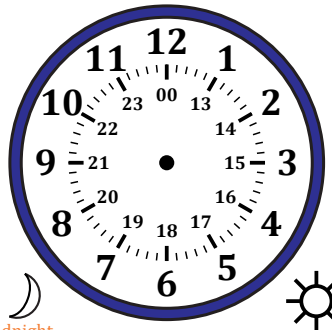

06:53

5. 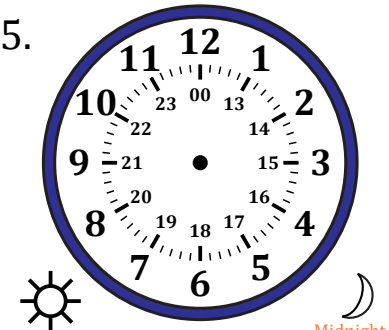

22:07

6. 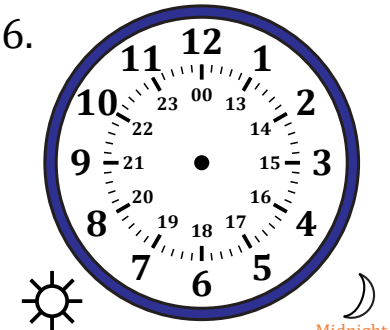

18:39

7. 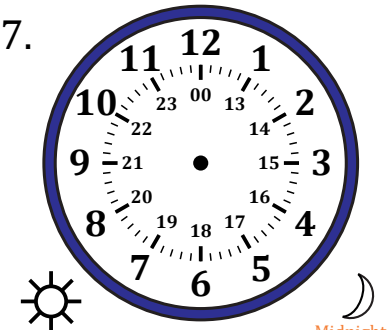

14:01

8. 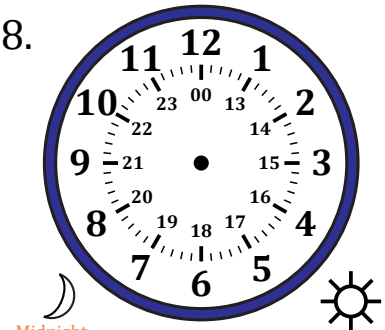

05:13

9. 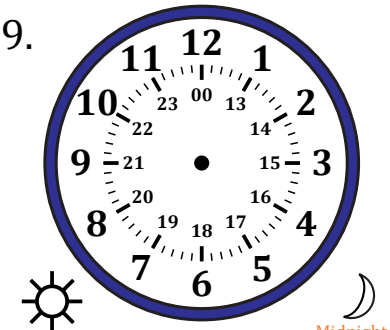

16:17

10. 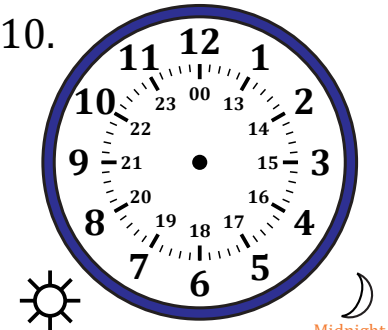

12:13

11. 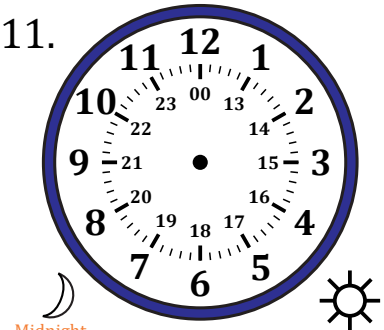

11:50

12. 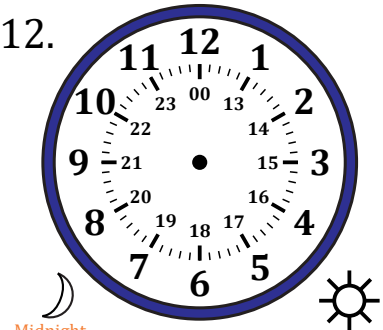

09:15

Sketching Time on Analog Clocks (H) Answers

Name: _____ Date: _____

Sketch each time on the clock face above it.

1. 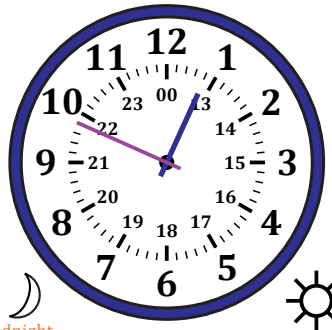

00:49

2. 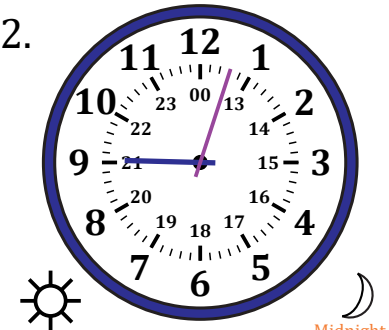

21:03

3. 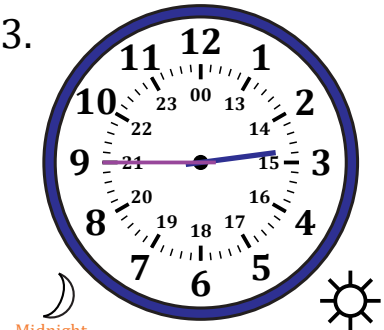

02:45

4. 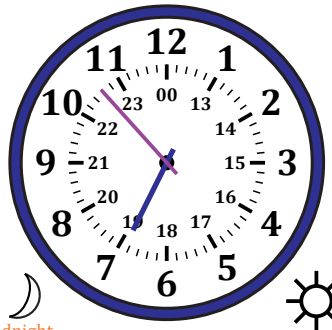

06:53

5. 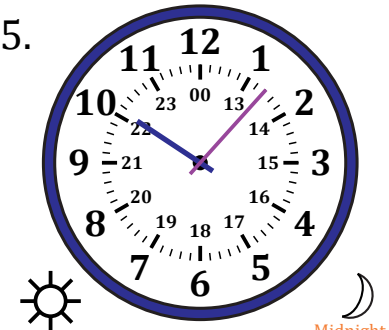

22:07

6. 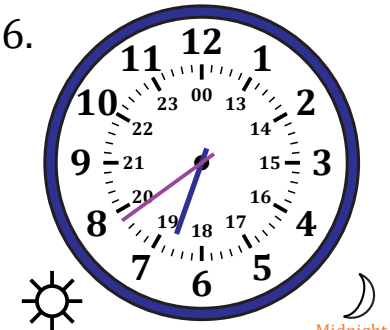

18:39

7. 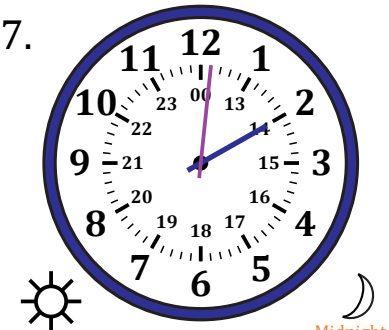

14:01

8. 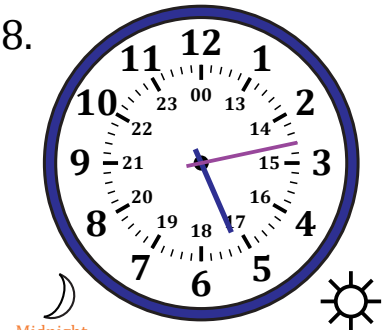

05:13

9. 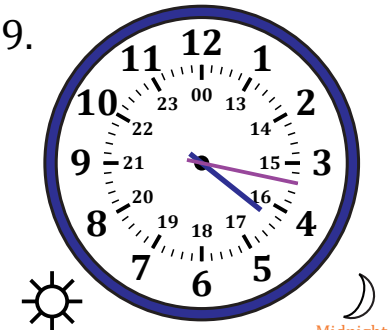

16:17

10. 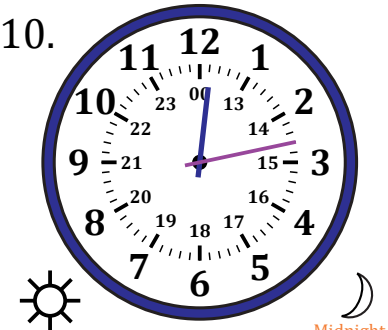

12:13

11. 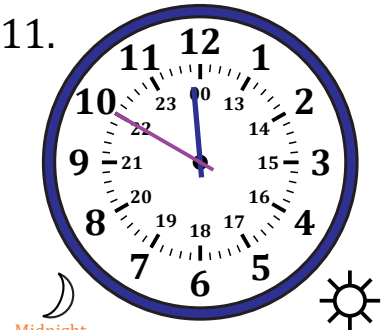

11:50

12. 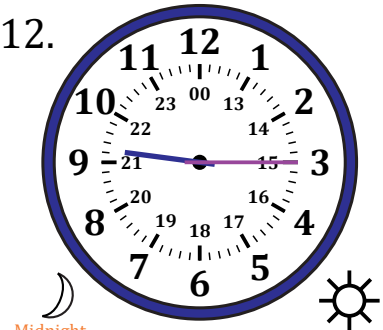

09:15

Sketching Time on Analog Clocks (I)

Name: _____ Date: _____

Sketch each time on the clock face above it.

1. 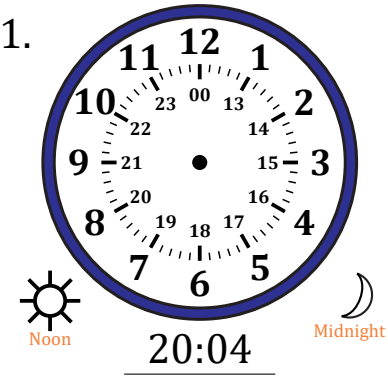

20:04

2. 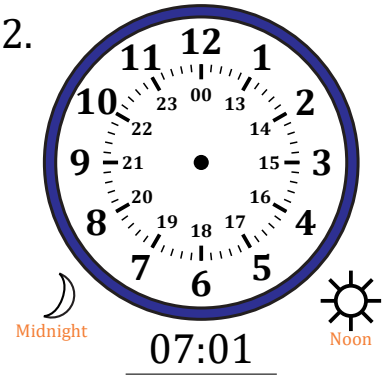

07:01

3. 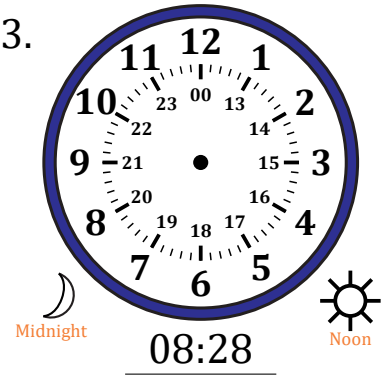

08:28

4. 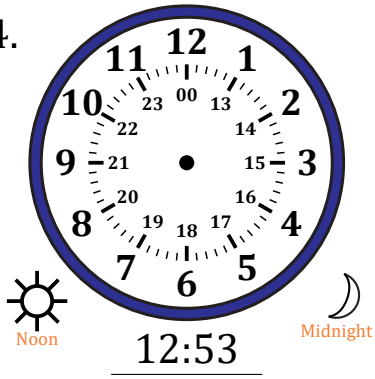

12:53

5. 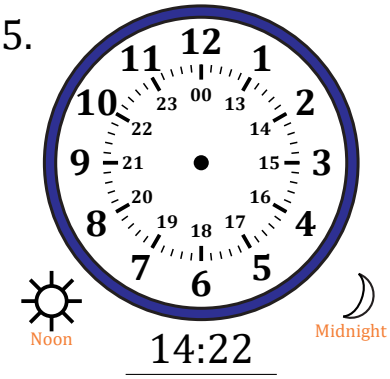

14:22

6. 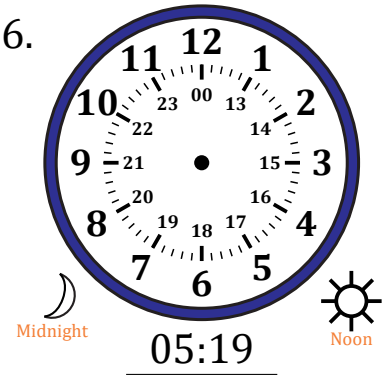

05:19

7. 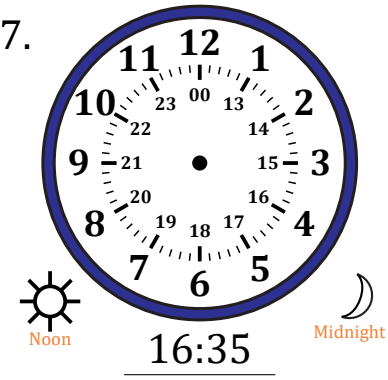

16:35

8. 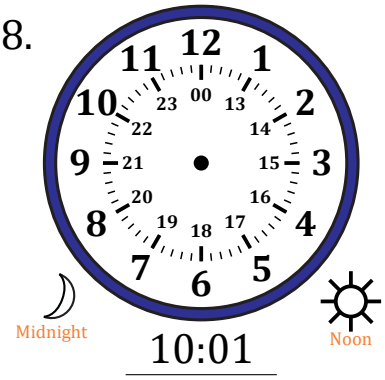

10:01

9. 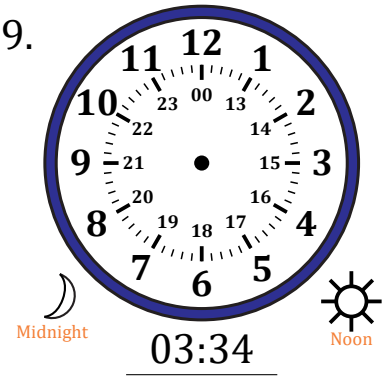

03:34

10. 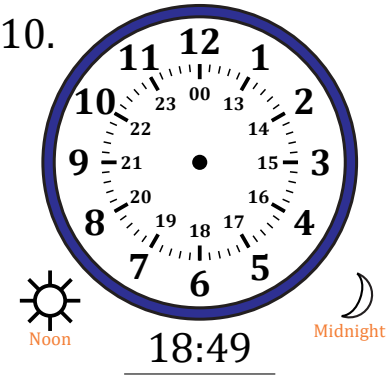

18:49

11. 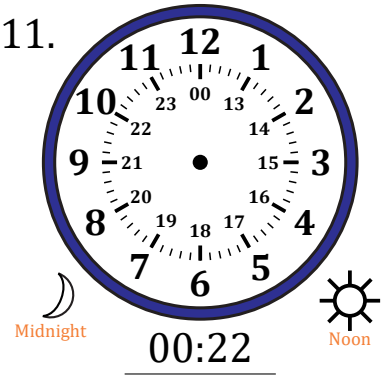

00:22

12. 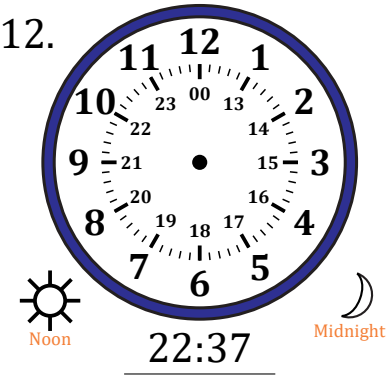

22:37

Sketching Time on Analog Clocks (I) Answers

Name: _____ Date: _____

Sketch each time on the clock face above it.

1. 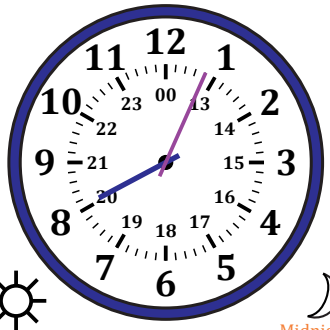

20:04

2. 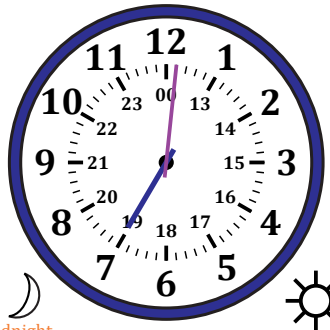

07:01

3. 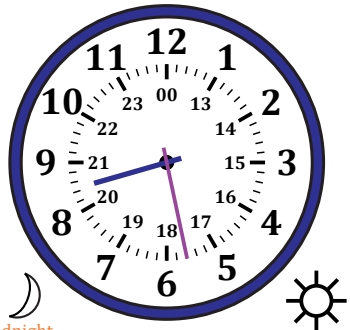

08:28

4. 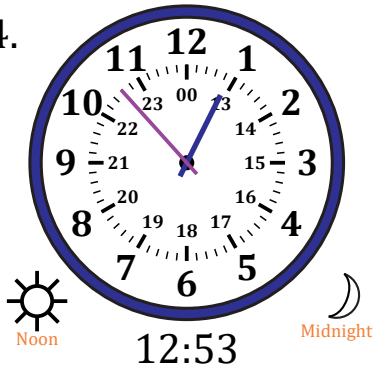

12:53

5. 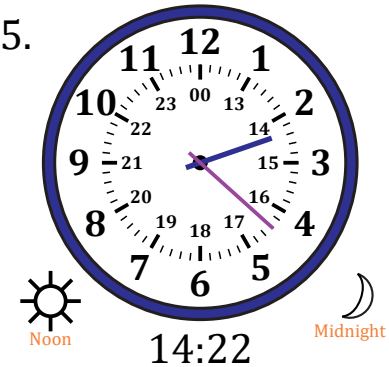

14:22

6. 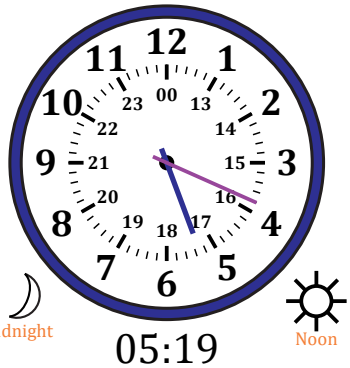

05:19

7. 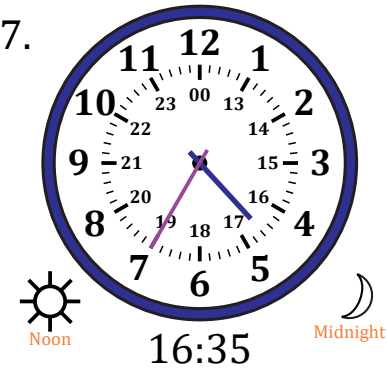

16:35

8. 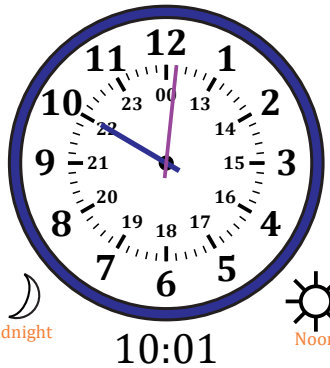

10:01

9. 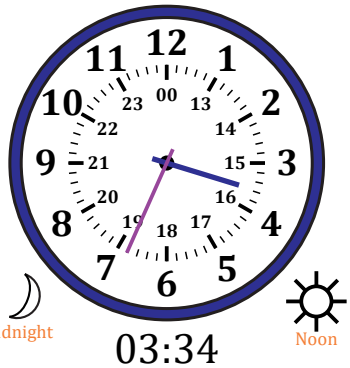

03:34

10. 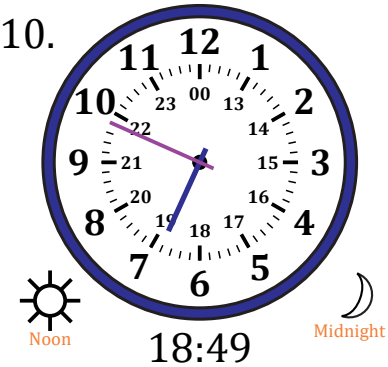

18:49

11. 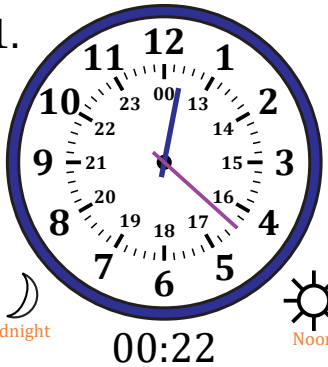

00:22

12. 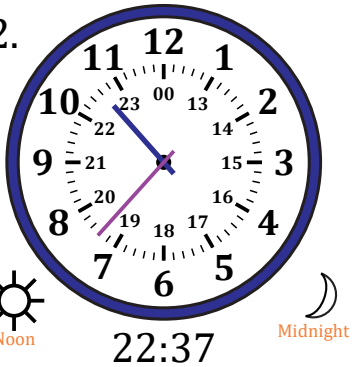

22:37

Sketching Time on Analog Clocks (J)

Name: _____ Date: _____

Sketch each time on the clock face above it.

1. 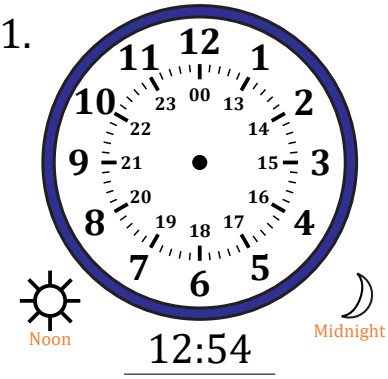

12:54

2. 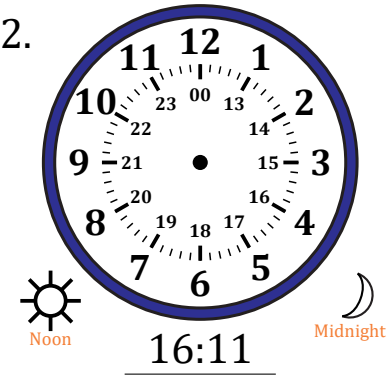

16:11

3. 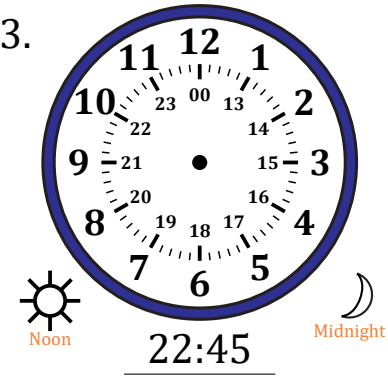

22:45

4. 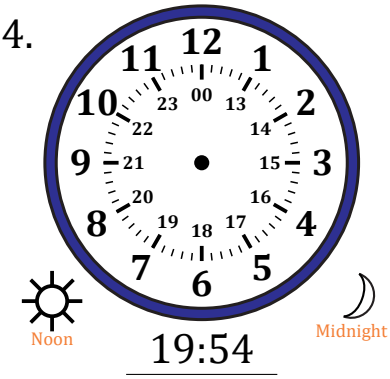

19:54

5. 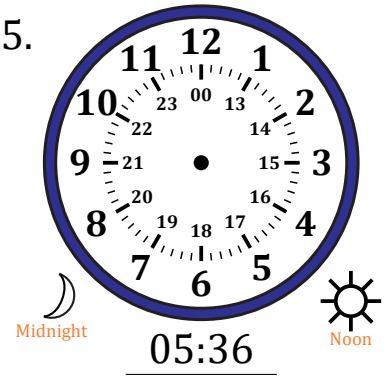

05:36

6. 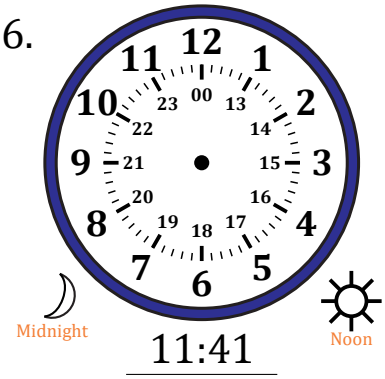

11:41

7. 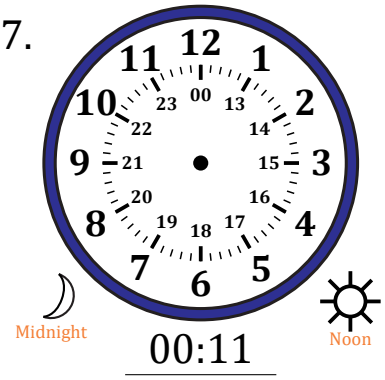

00:11

8. 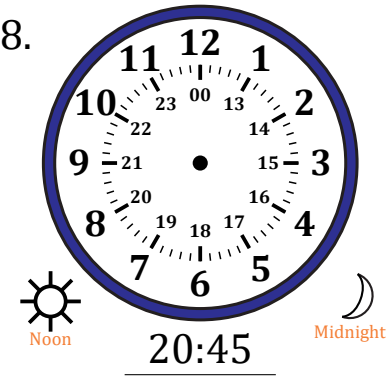

20:45

9. 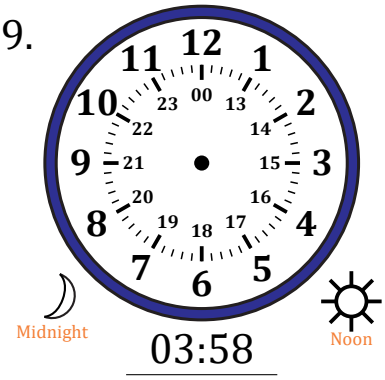

03:58

10. 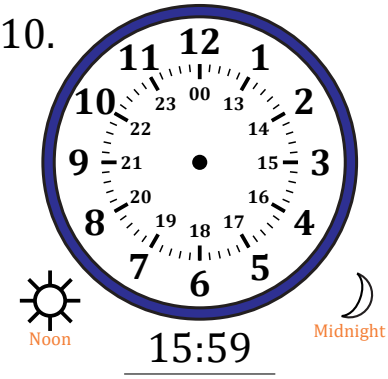

15:59

11. 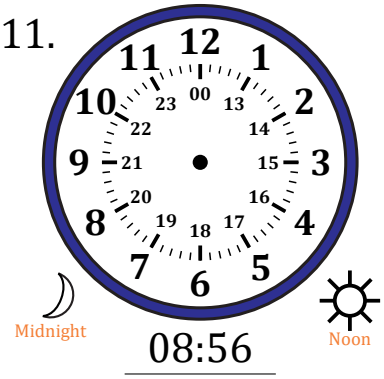

08:56

12. 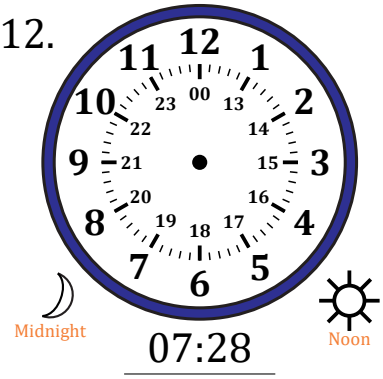

07:28

Sketching Time on Analog Clocks (J) Answers

Name: _____ Date: _____

Sketch each time on the clock face above it.

1.
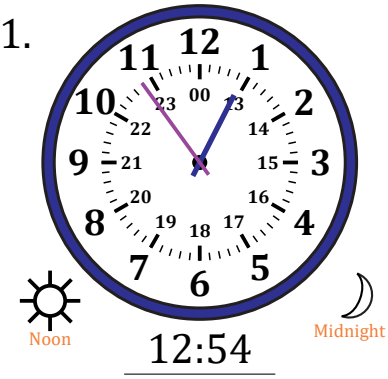

12:54

2.
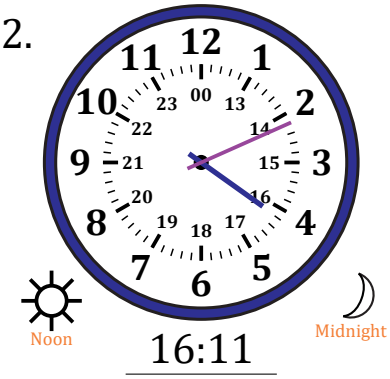

16:11

3.
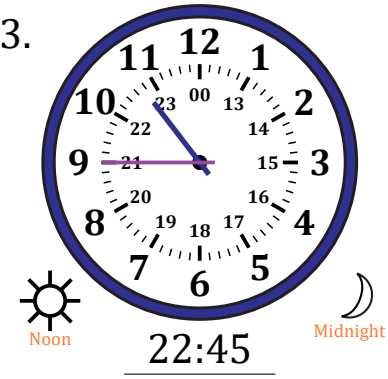

22:45

4.
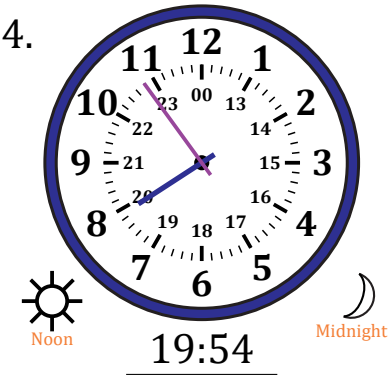

19:54

5.
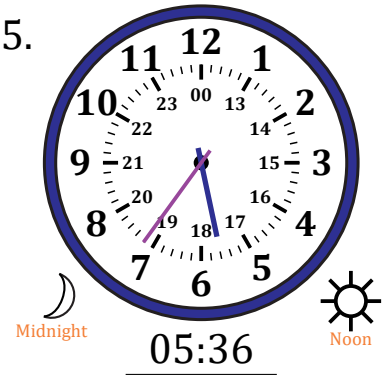

05:36

6.
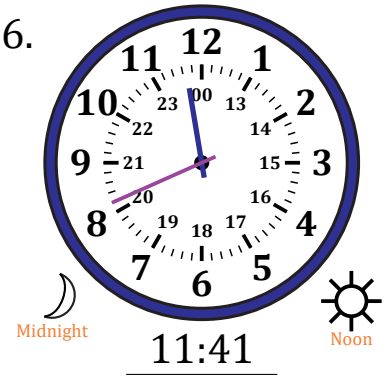

11:41

7.
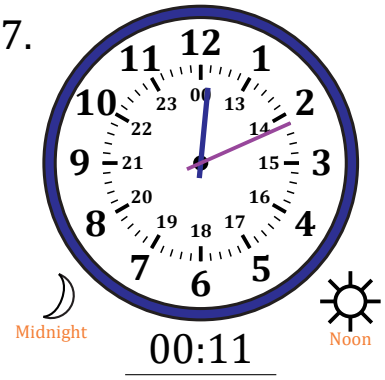

00:11

8.
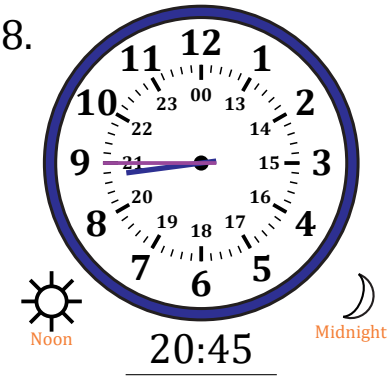

20:45

9.
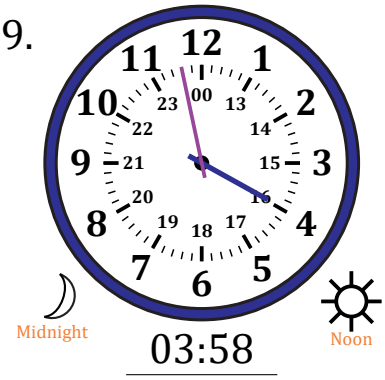

03:58

10.
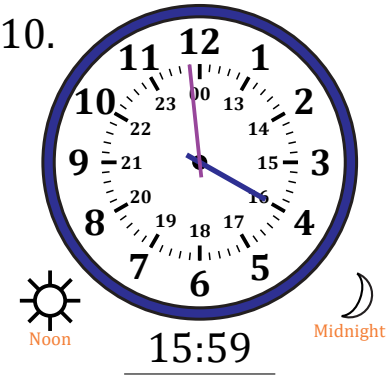

15:59

11.
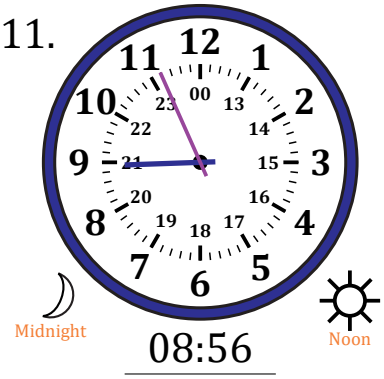

08:56

12.
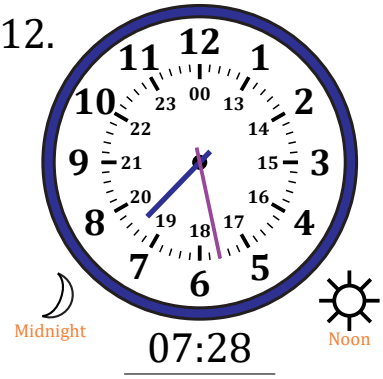

07:28