Sketching Time on Analog Clocks (E)

Name: _____ Date: _____

Sketch each time on the clock face above it.

1.

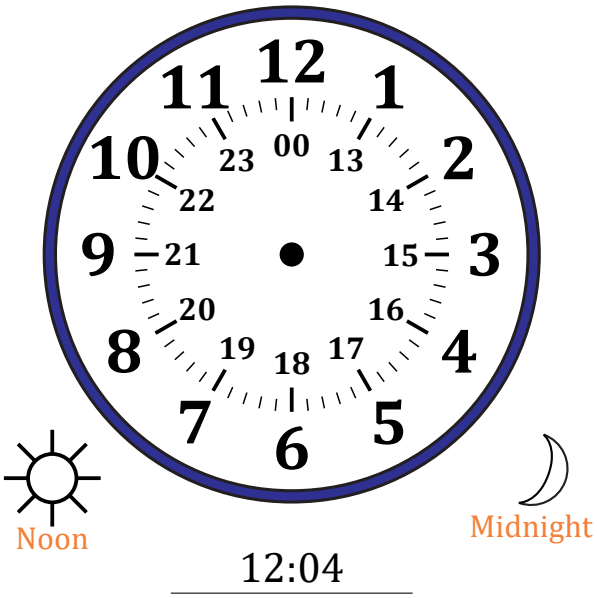

12:04

2.

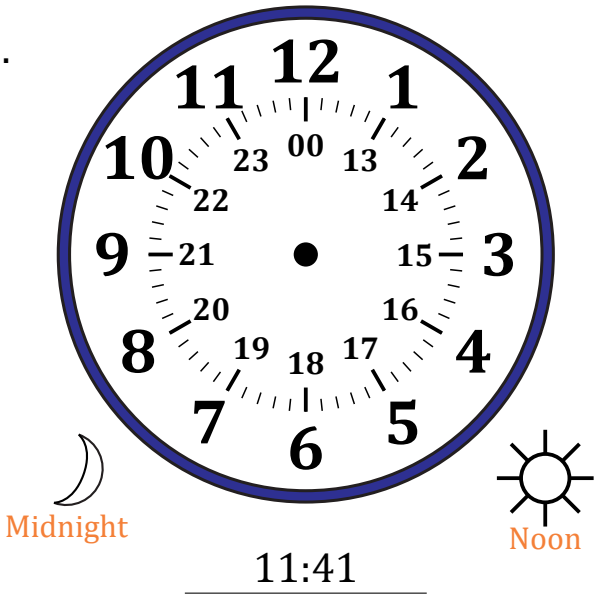

11:41

3.

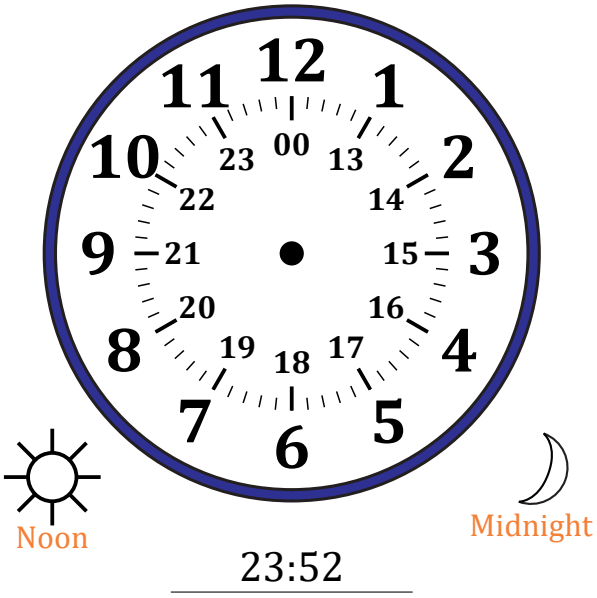

23:52

4.

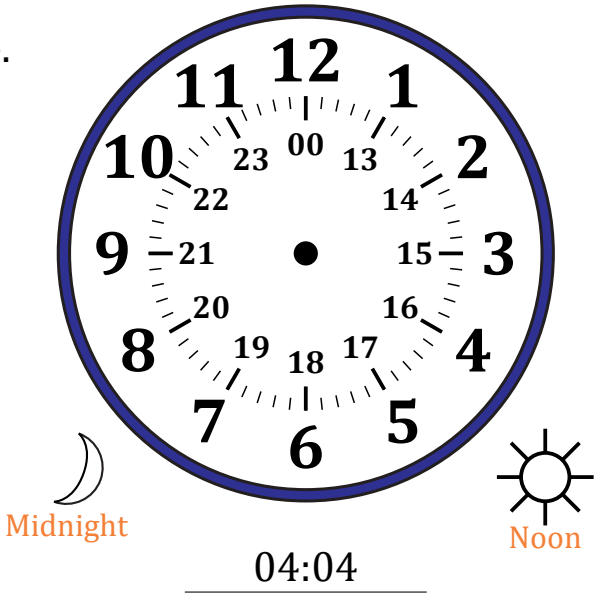

04:04

Sketching Time on Analog Clocks (E) Answers

Name: _____ Date: _____

Sketch each time on the clock face above it.

1.

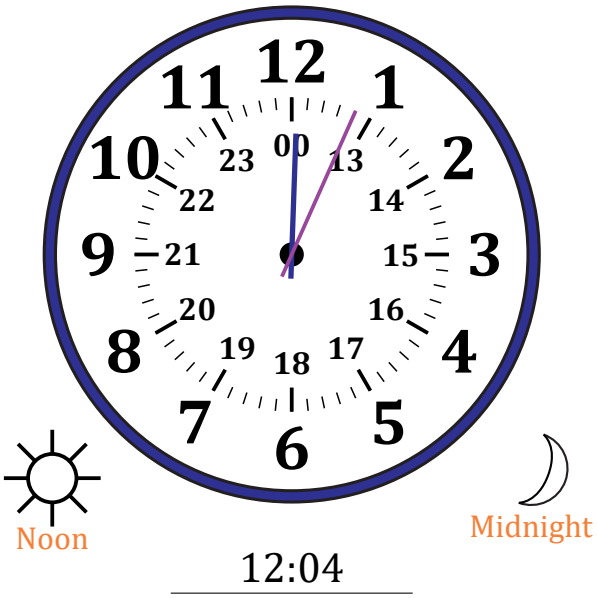

12:04

2.

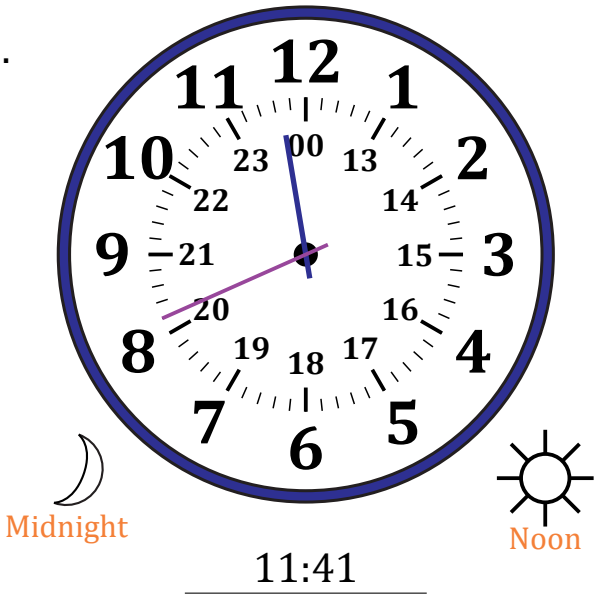

11:41

3.

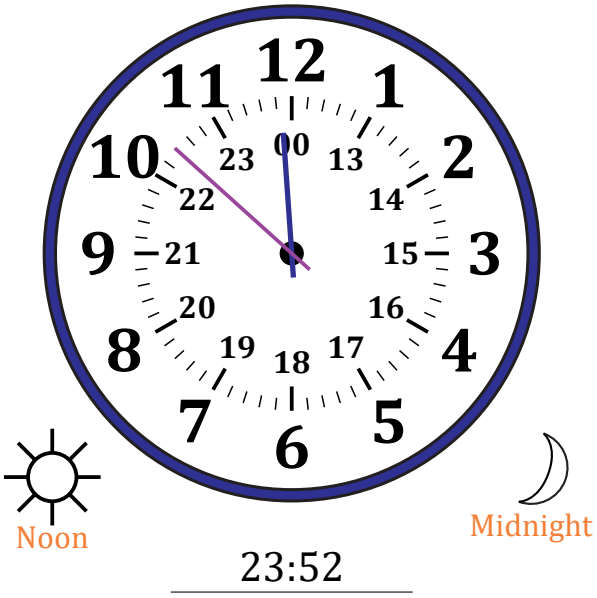

23:52

4.

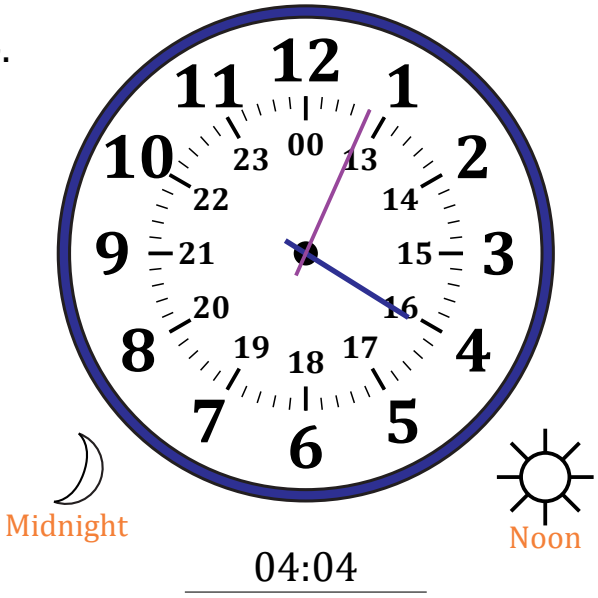

04:04