Sketching Time on Analog Clocks (G)

Name: _____ Date: _____

Sketch each time on the clock face above it.

1.

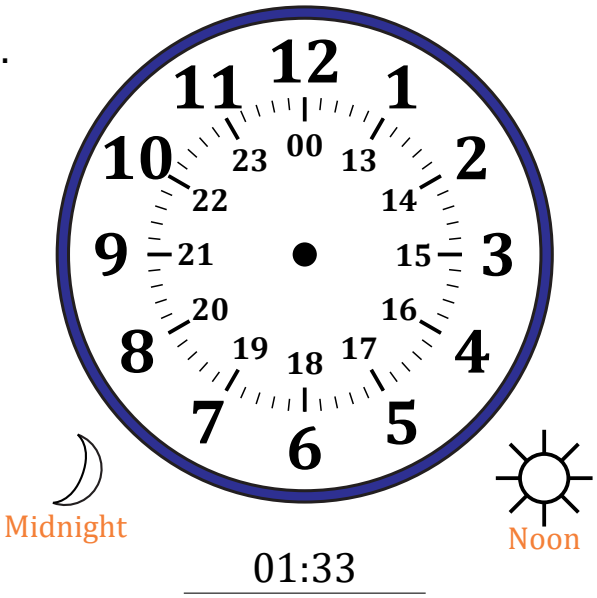

01:33

2.

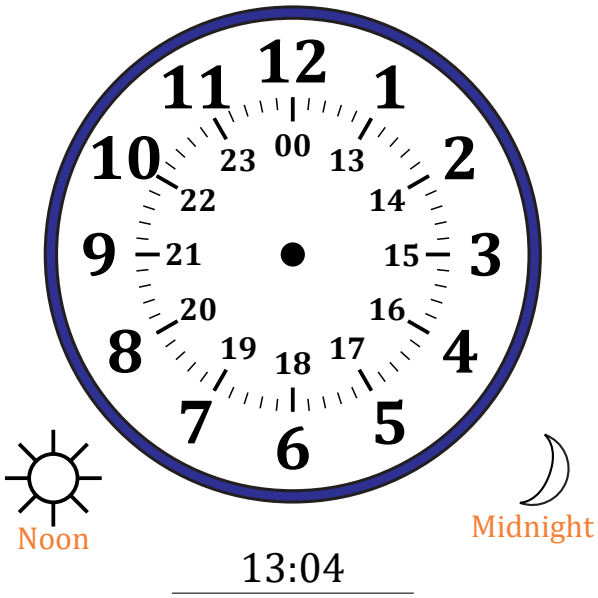

13:04

3.

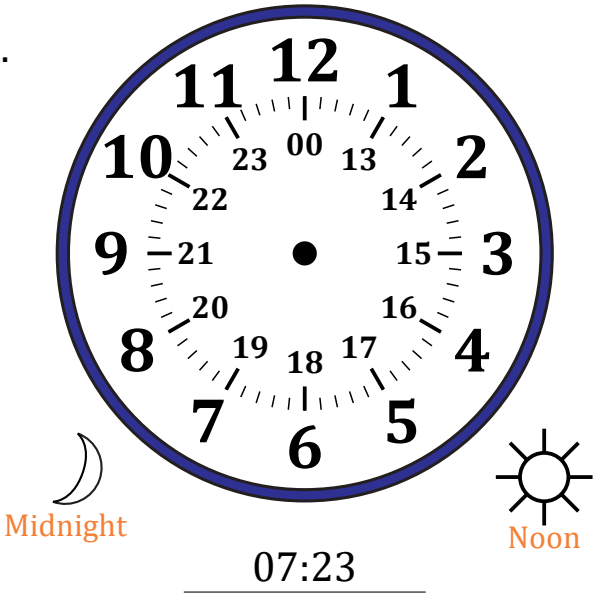

07:23

4.

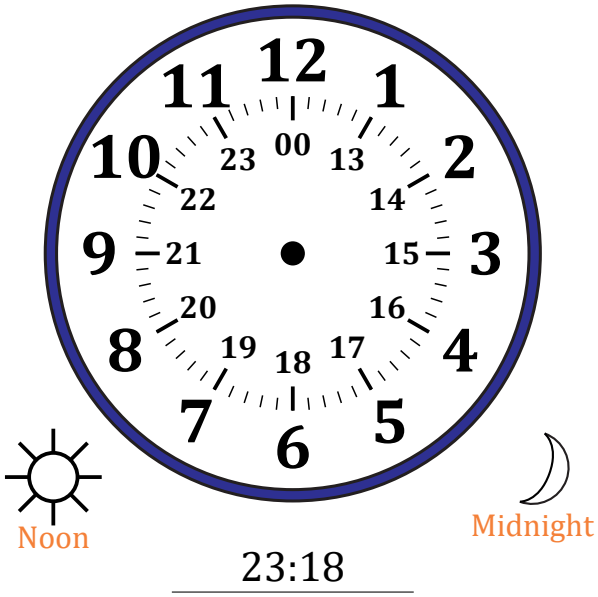

23:18

Sketching Time on Analog Clocks (G) Answers

Name: _____ Date: _____

Sketch each time on the clock face above it.

1.

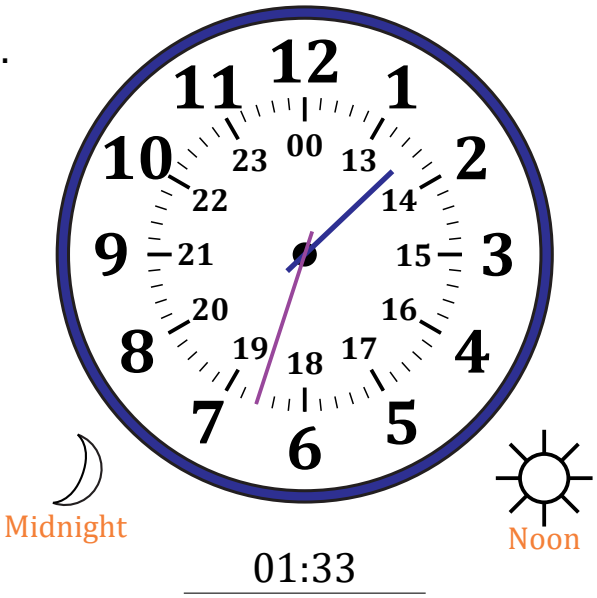

01:33

2.

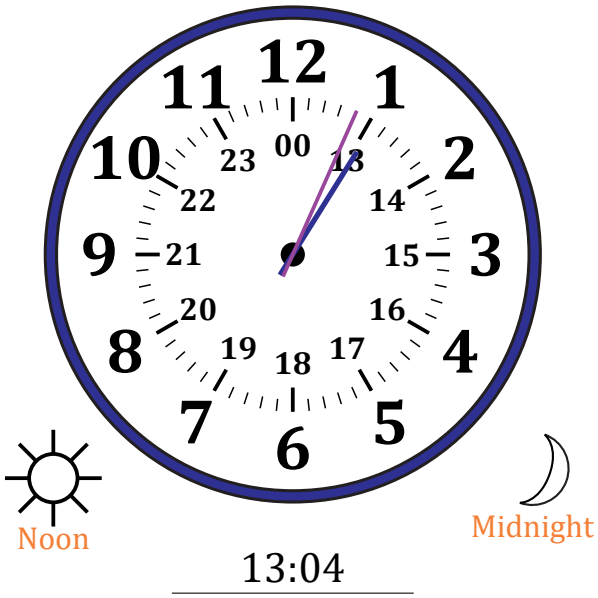

13:04

3.

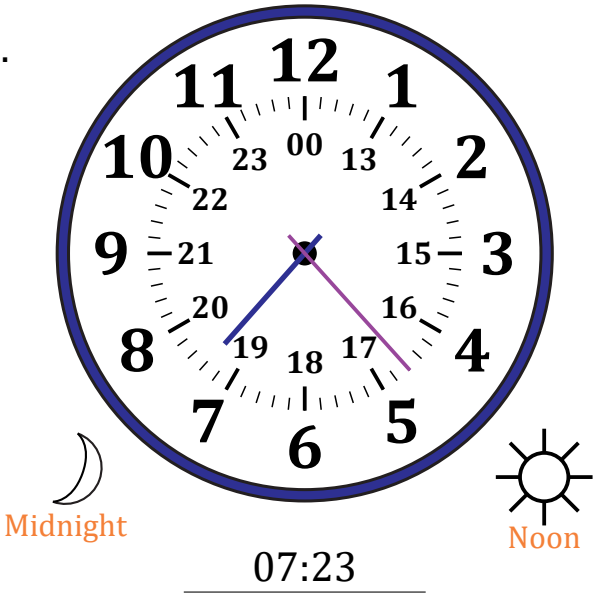

07:23

4.

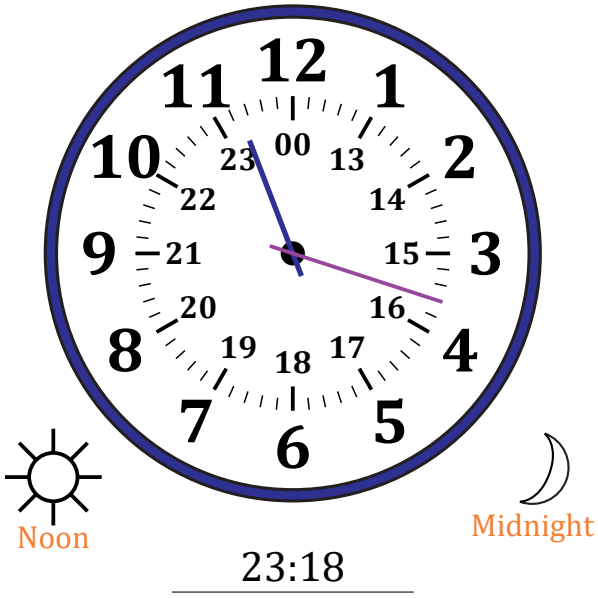

23:18