# Sketching Time on Analog Clocks (H)

Name: _____ Date: _____

Sketch each time on the clock face above it.

1.

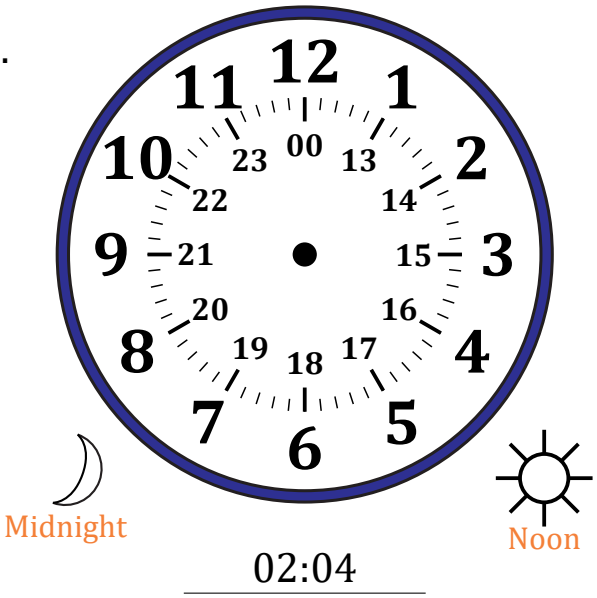


02:04

2.

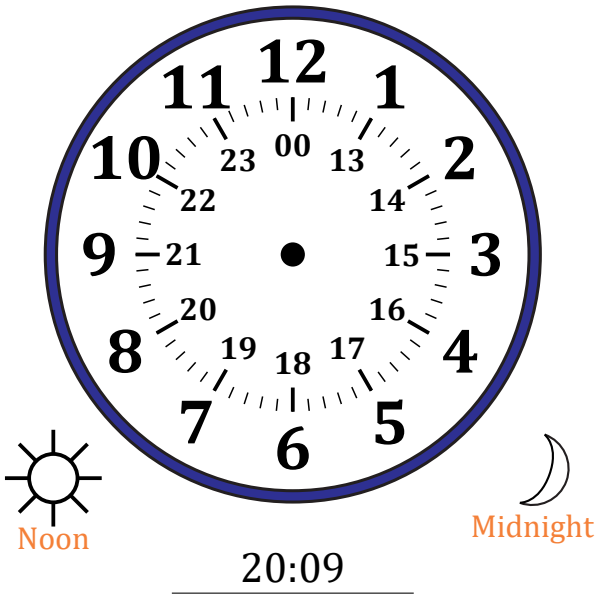


20:09

3.

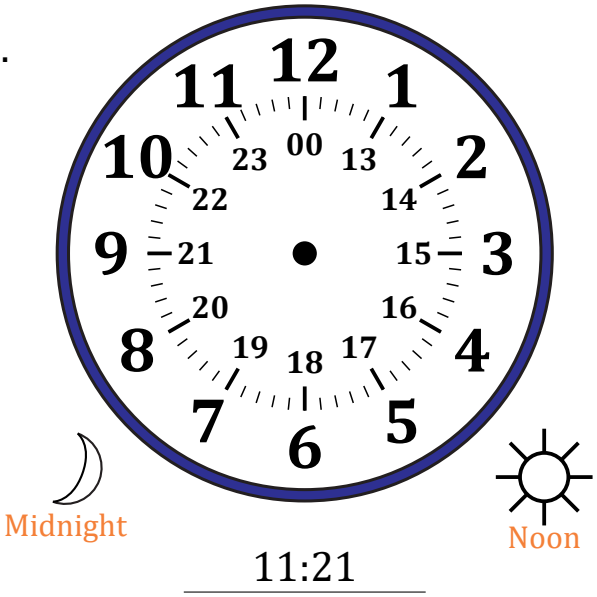


11:21

4.

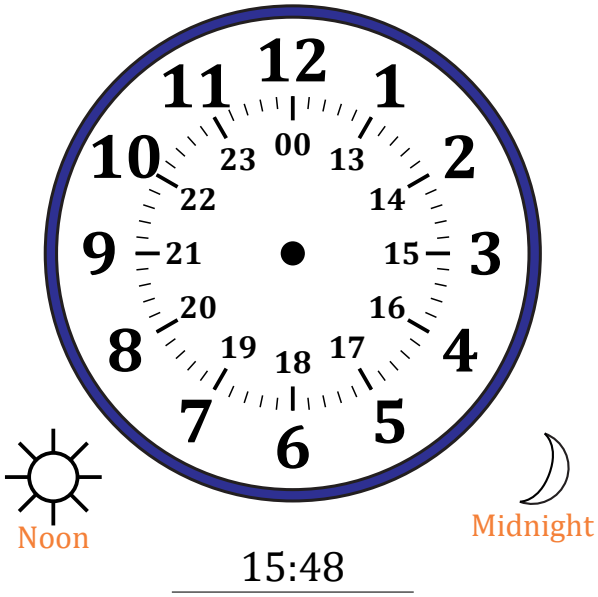


15:48

# Sketching Time on Analog Clocks (H) Answers

Name: _____ Date: _____

Sketch each time on the clock face above it.

1.

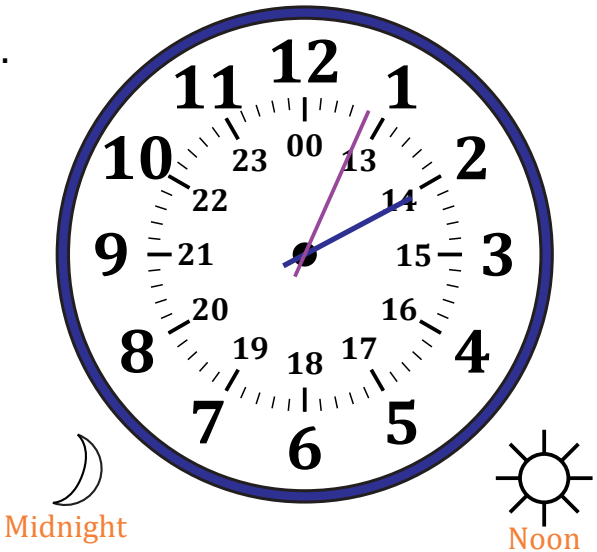


02:04

2.

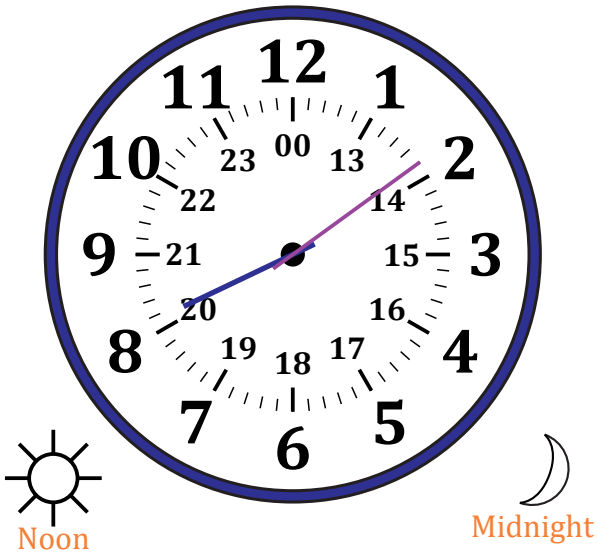


20:09

3.

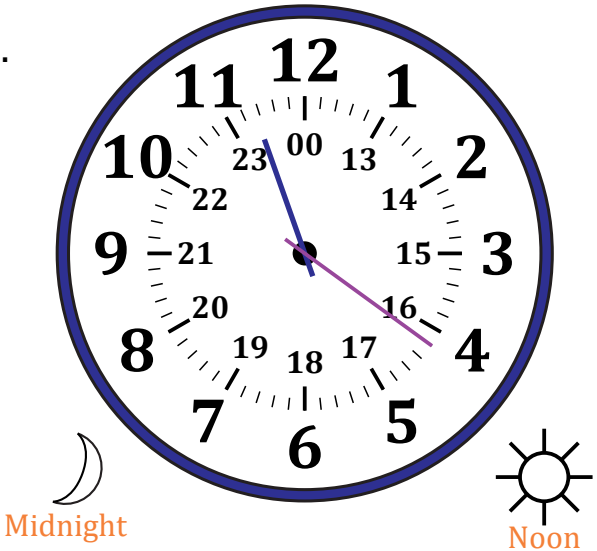


11:21

4.

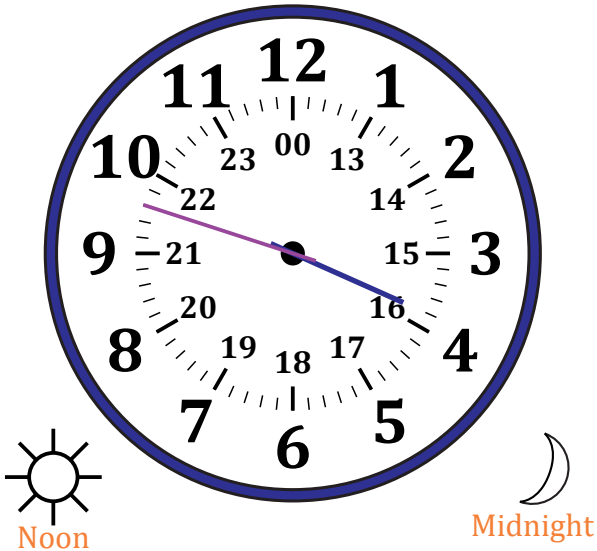


15:48