Sketching Time on Analog Clocks (I)

Name: _____ Date: _____

Sketch each time on the clock face above it.

1.

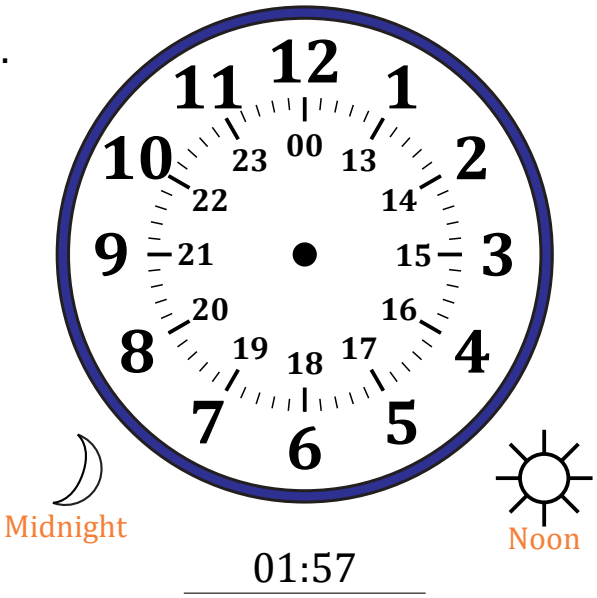

01:57

2.

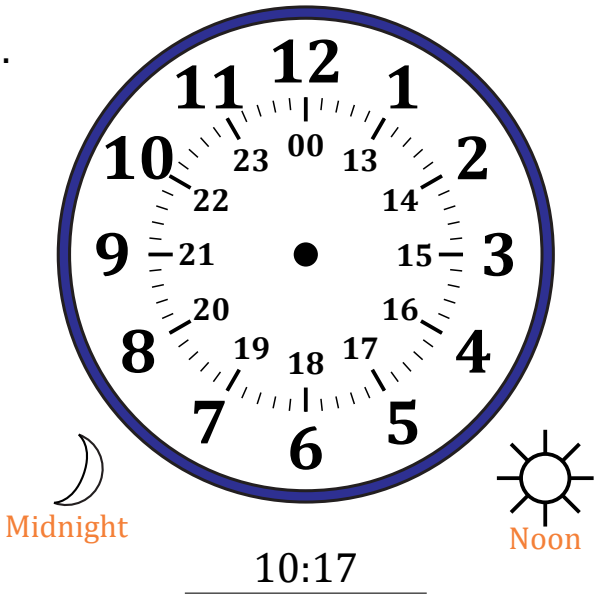

10:17

3.

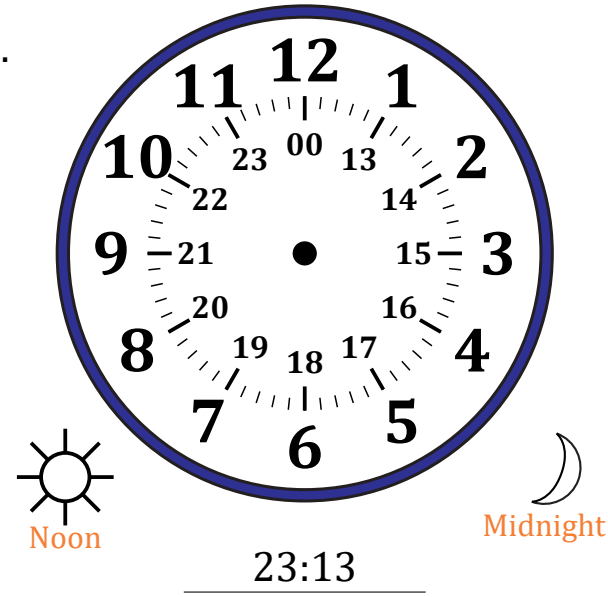

23:13

4.

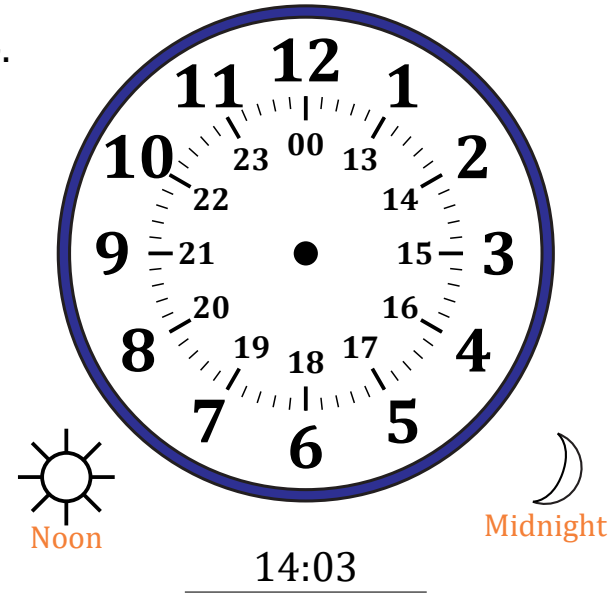

14:03

Sketching Time on Analog Clocks (I) Answers

Name: _____ Date: _____

Sketch each time on the clock face above it.

1.

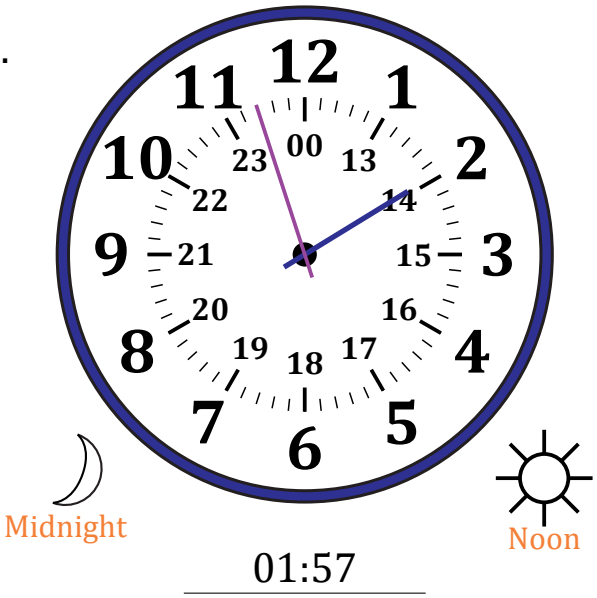

01:57

2.

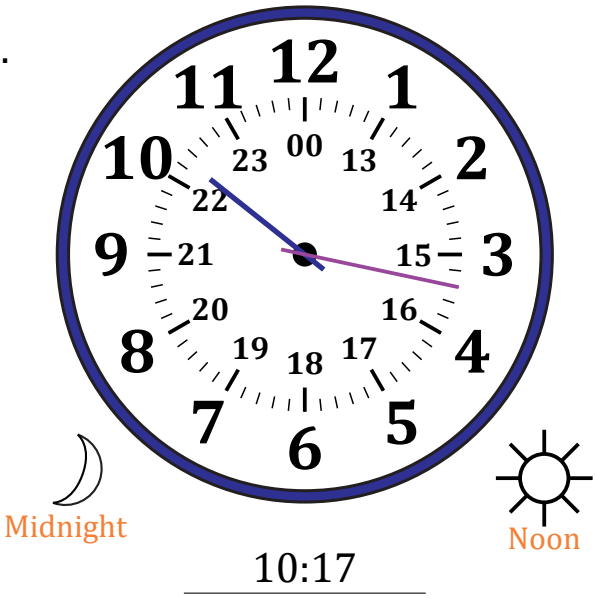

10:17

3.

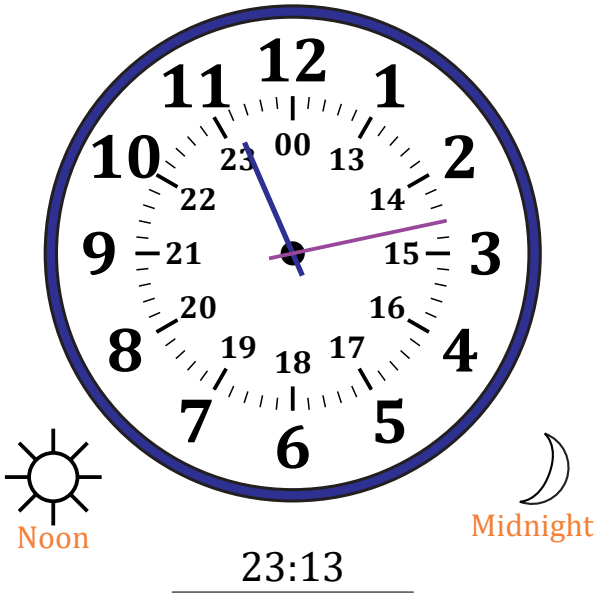

23:13

4.

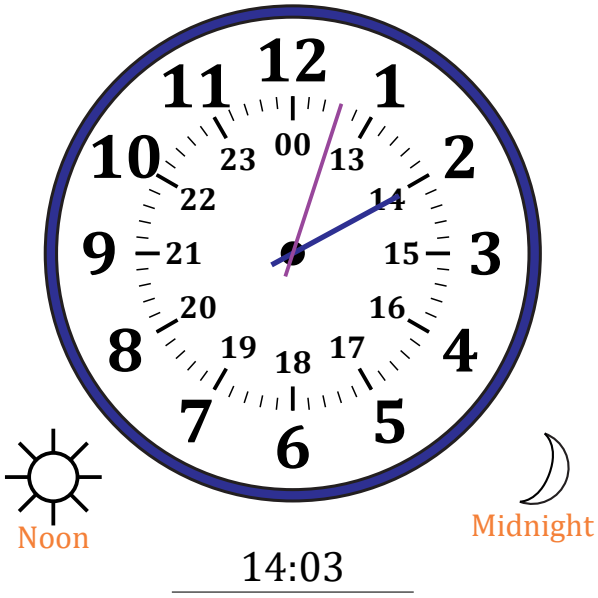

14:03