Sketching Time on Analog Clocks (J)

Name: _____ Date: _____

Sketch each time on the clock face above it.

1.

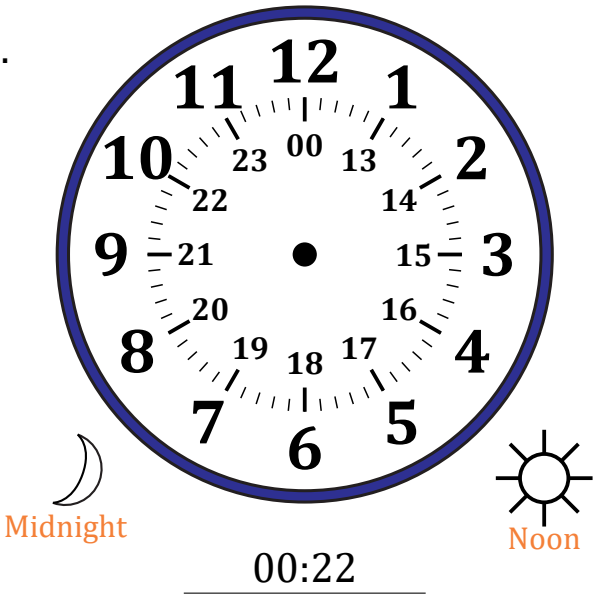

00:22

2.

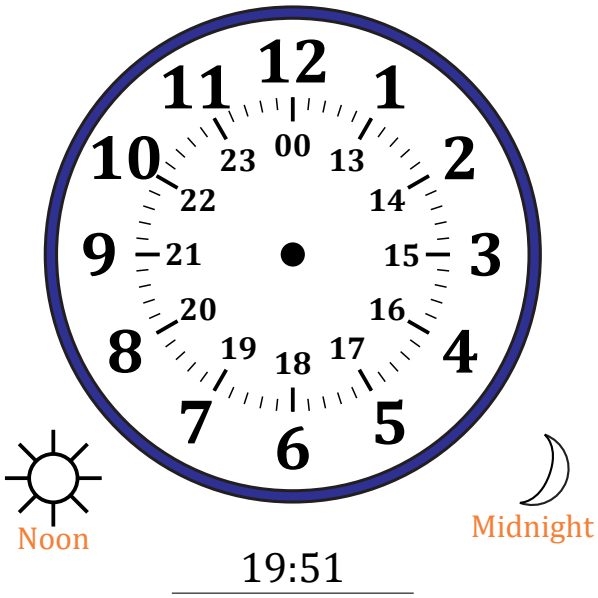

19:51

3.

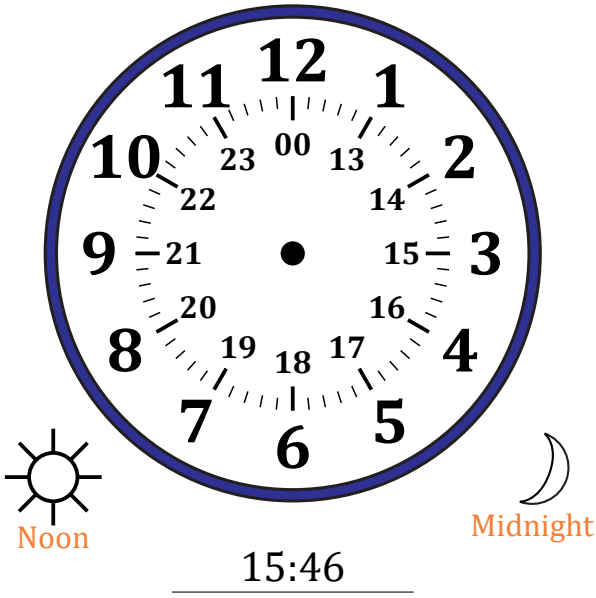

15:46

4.

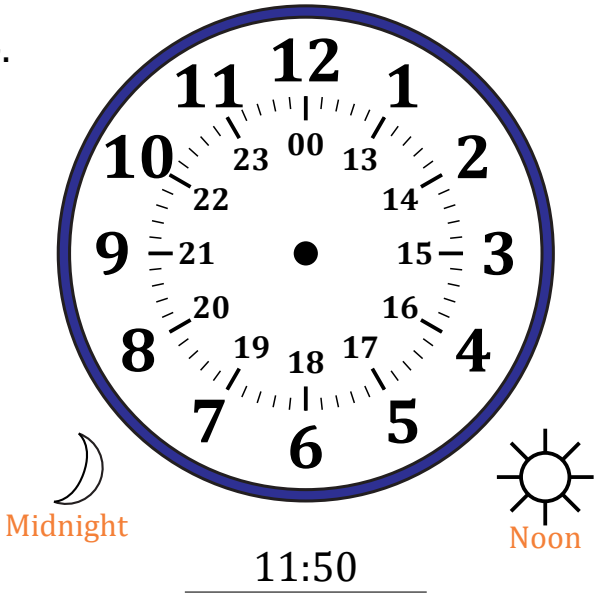

11:50

Sketching Time on Analog Clocks (J) Answers

Name: _____ Date: _____

Sketch each time on the clock face above it.

1.

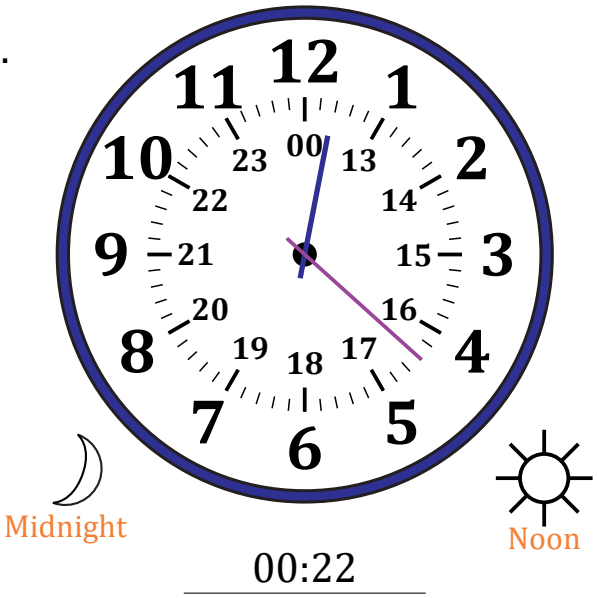

00:22

2.

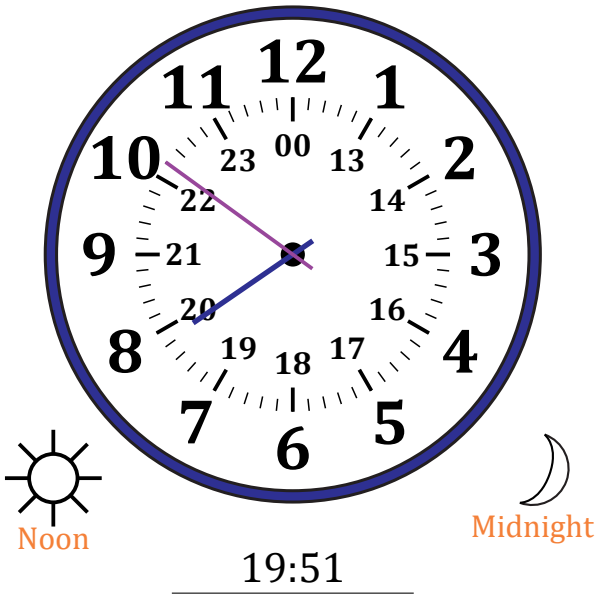

19:51

3.

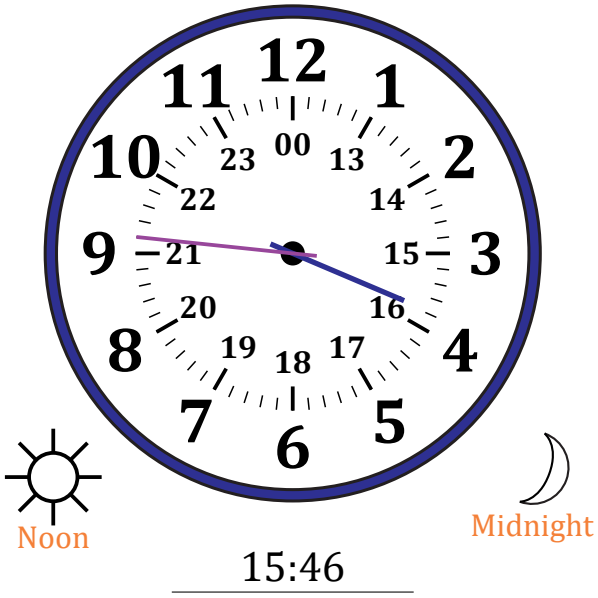

15:46

4.

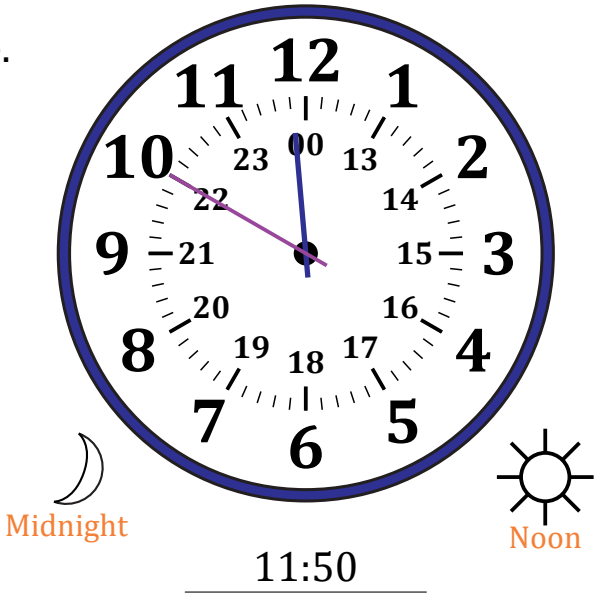

11:50