Sketching Time on Analog Clocks (A)

Name: _____ Date: _____

Sketch each time on the clock face above it.

1.

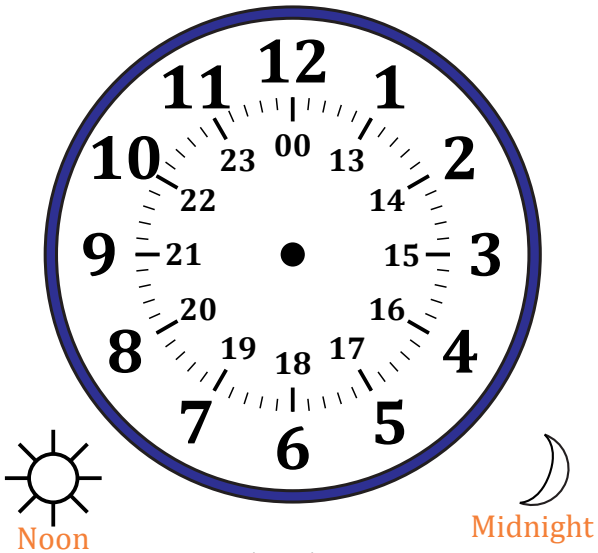

17:17

2.

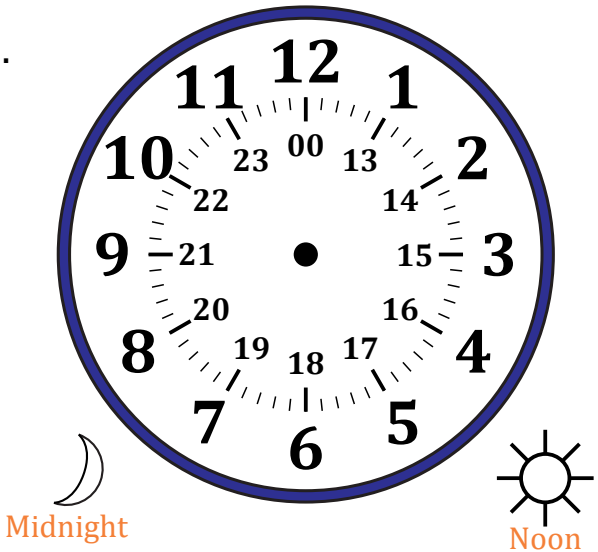

05:59

3.

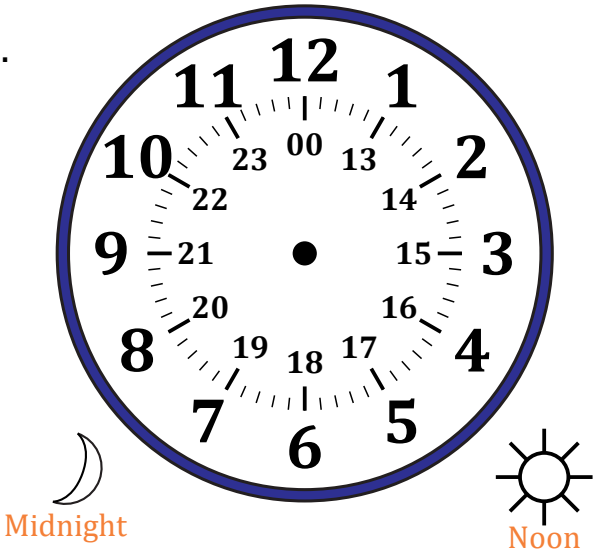

10:31

4.

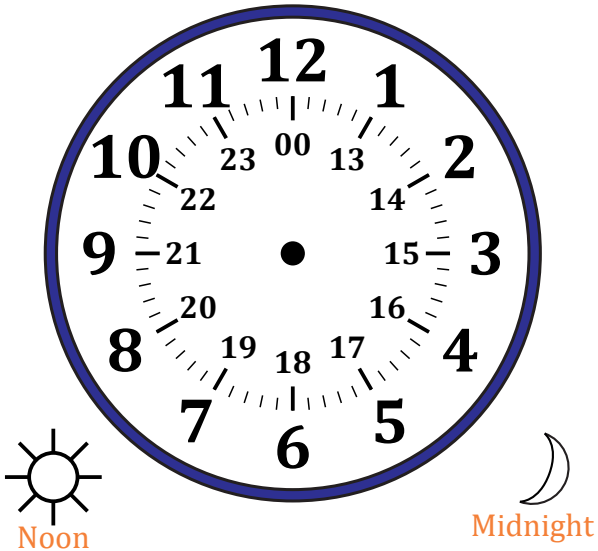

20:21

Sketching Time on Analog Clocks (A) Answers

Name: _____ Date: _____

Sketch each time on the clock face above it.

1.

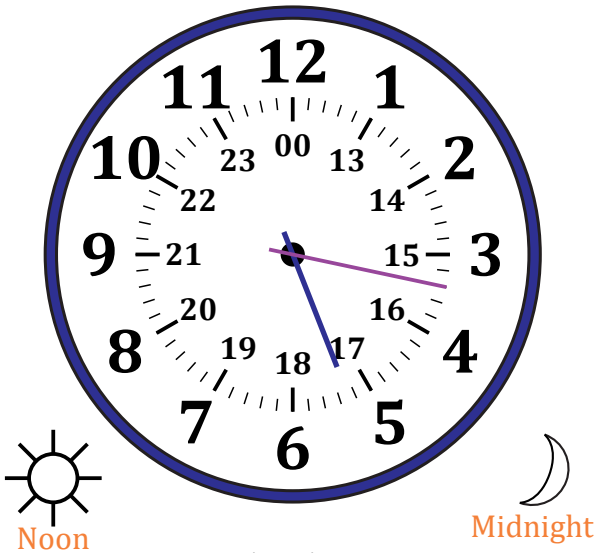

17:17

2.

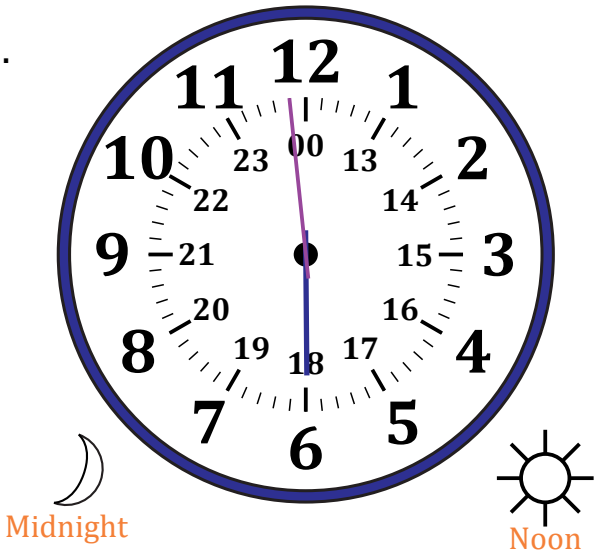

05:59

3.

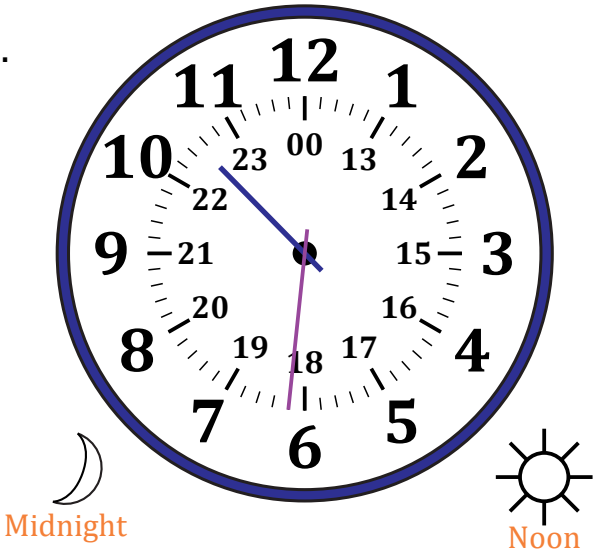

10:31

4.

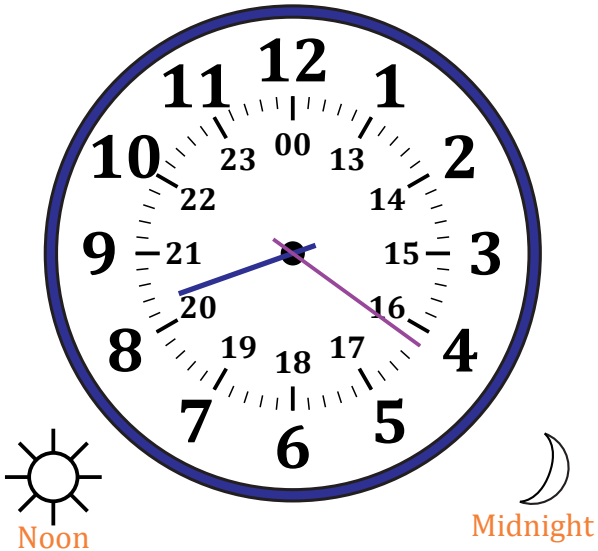

20:21

Sketching Time on Analog Clocks (B)

Name: _____ Date: _____

Sketch each time on the clock face above it.

1.

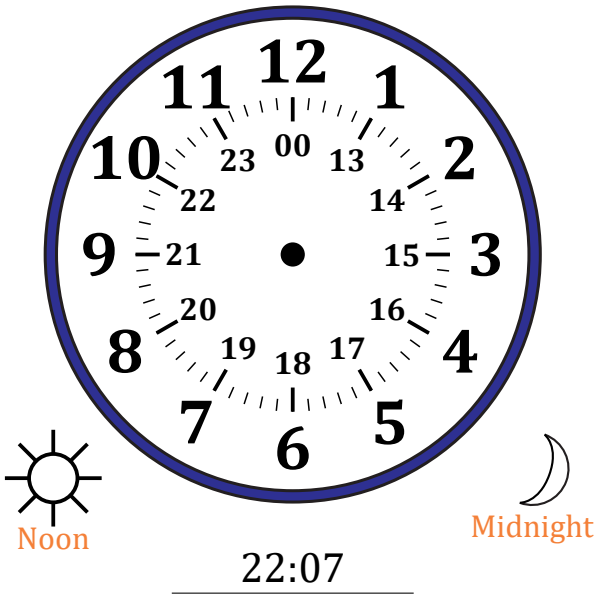

22:07

2.

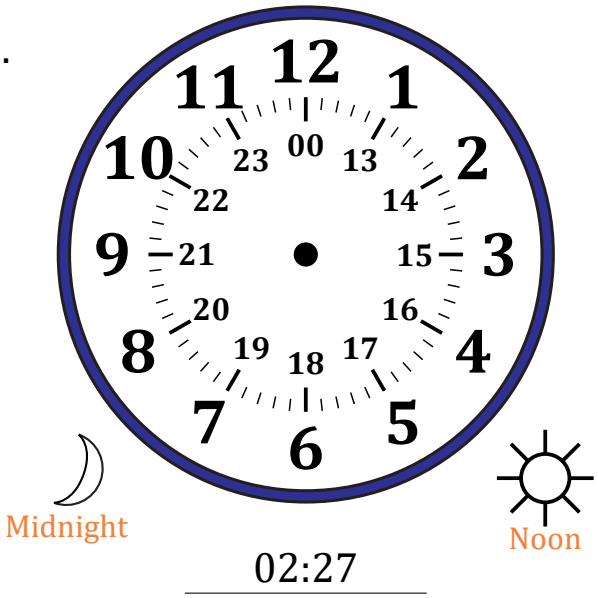

02:27

3.

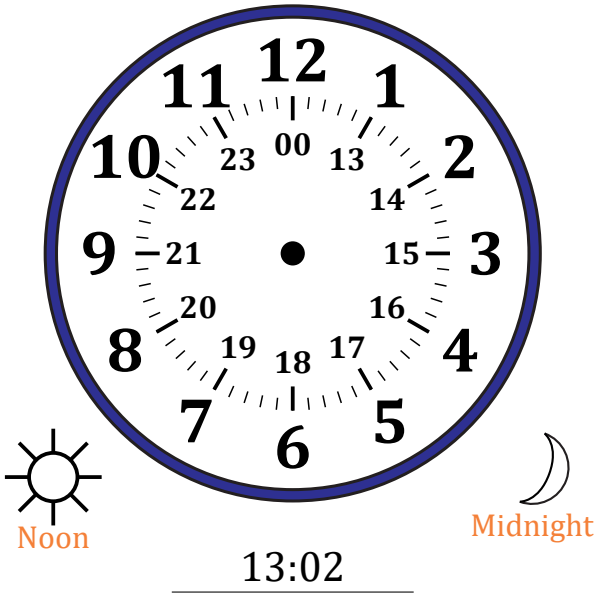

13:02

4.

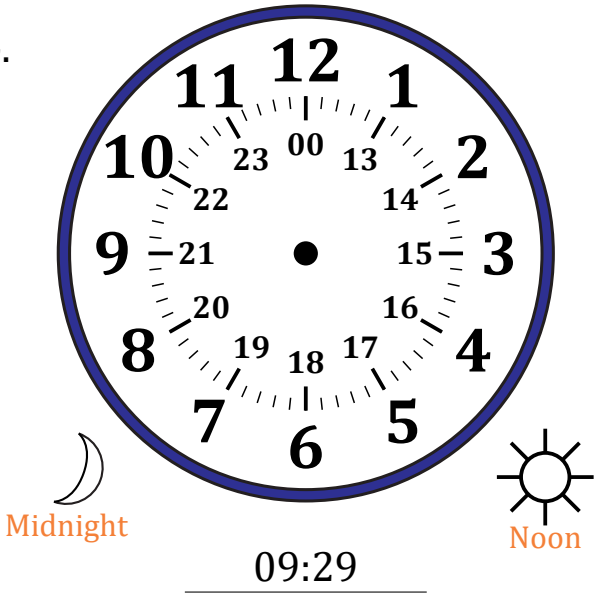

09:29

Sketching Time on Analog Clocks (B) Answers

Name: _____ Date: _____

Sketch each time on the clock face above it.

1.

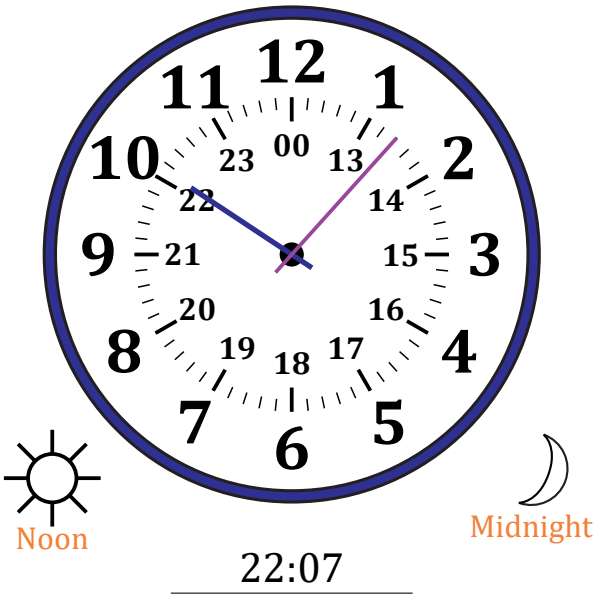

22:07

2.

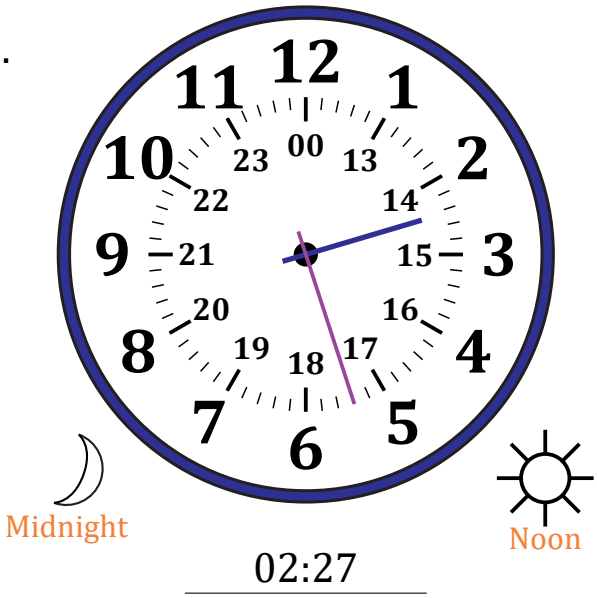

02:27

3.

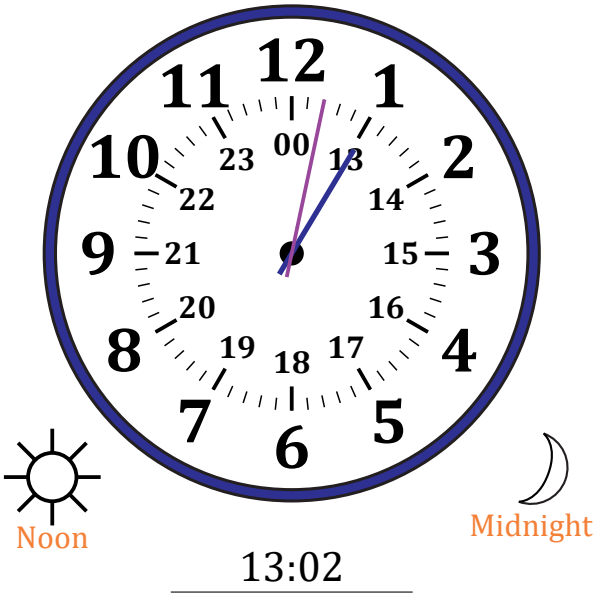

13:02

4.

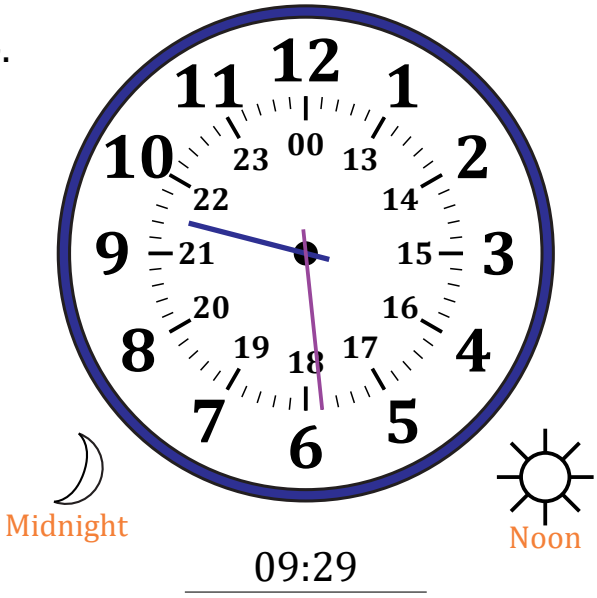

09:29

Sketching Time on Analog Clocks (C)

Name: _____ Date: _____

Sketch each time on the clock face above it.

1.

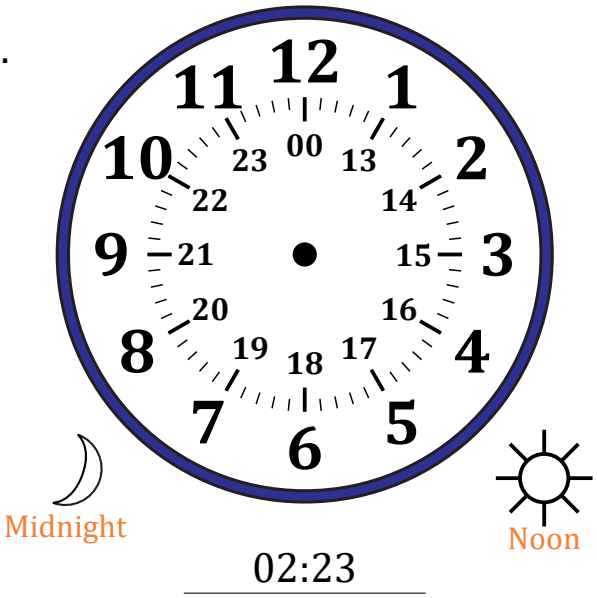

02:23

2.

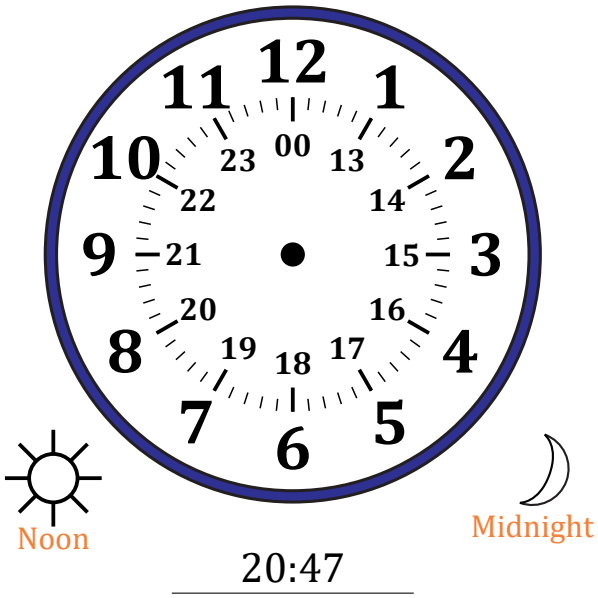

20:47

3.

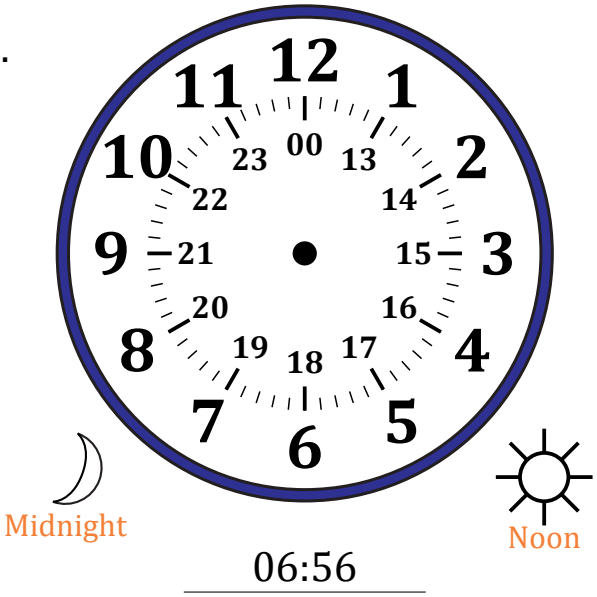

06:56

4.

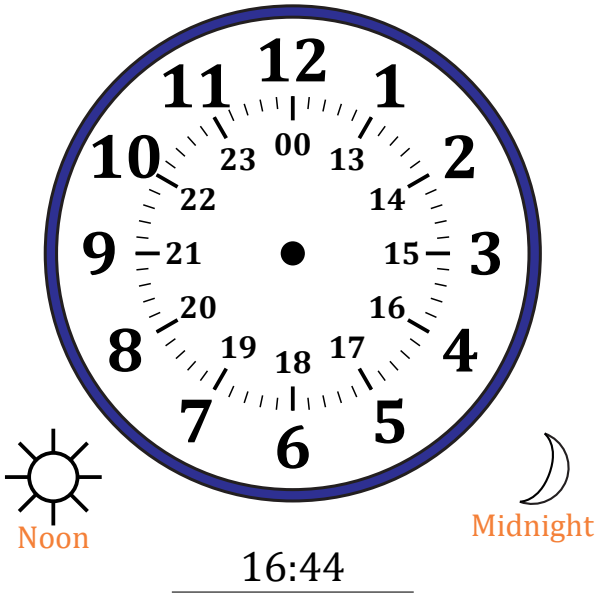

16:44

Sketching Time on Analog Clocks (C) Answers

Name: _____ Date: _____

Sketch each time on the clock face above it.

1.

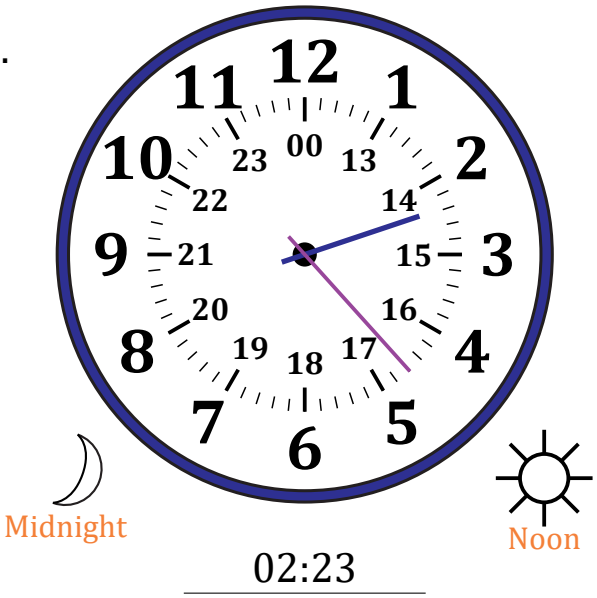

02:23

2.

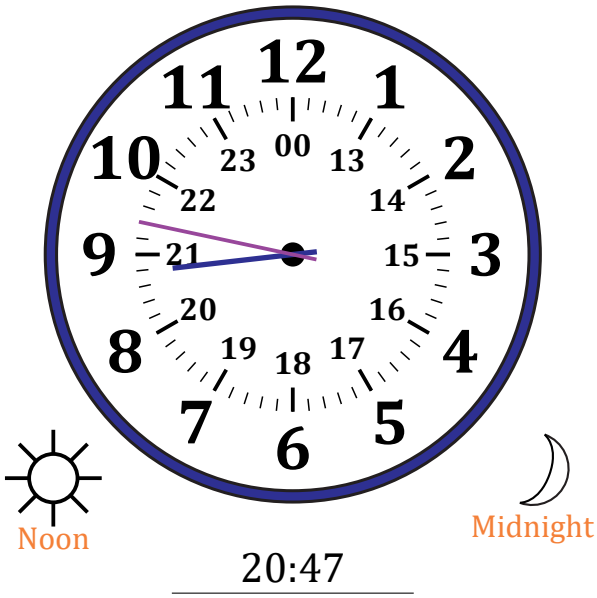

20:47

3.

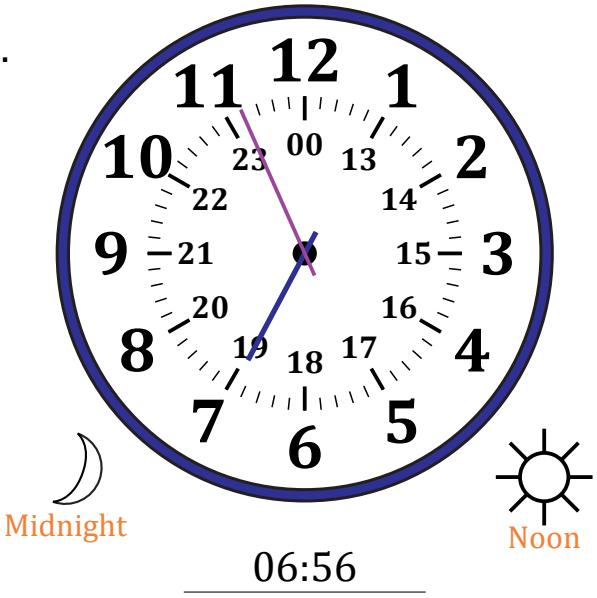

06:56

4.

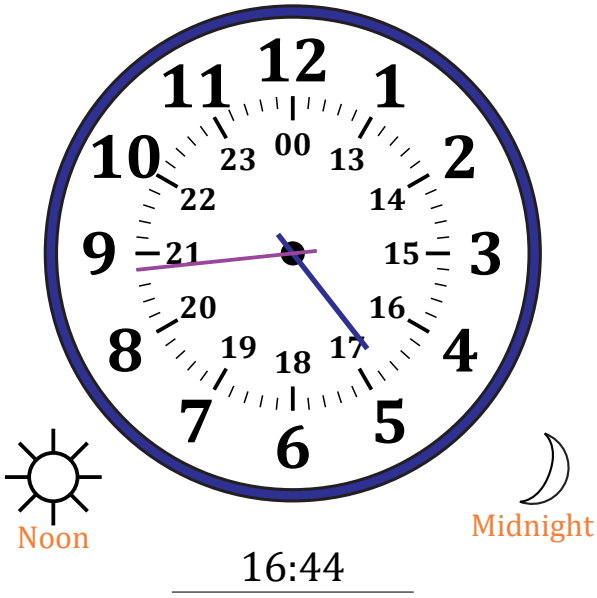

16:44

Sketching Time on Analog Clocks (D)

Name: _____ Date: _____

Sketch each time on the clock face above it.

1.

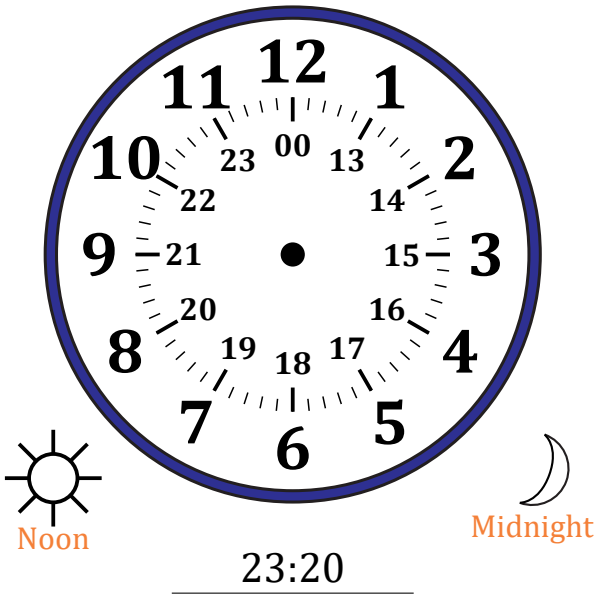

23:20

2.

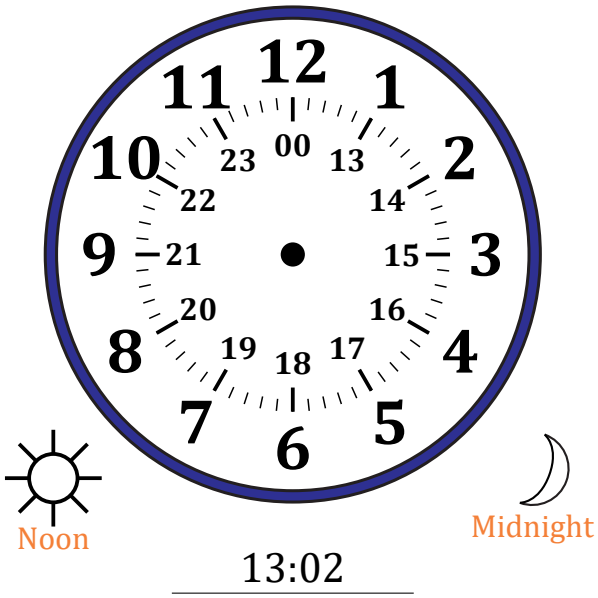

13:02

3.

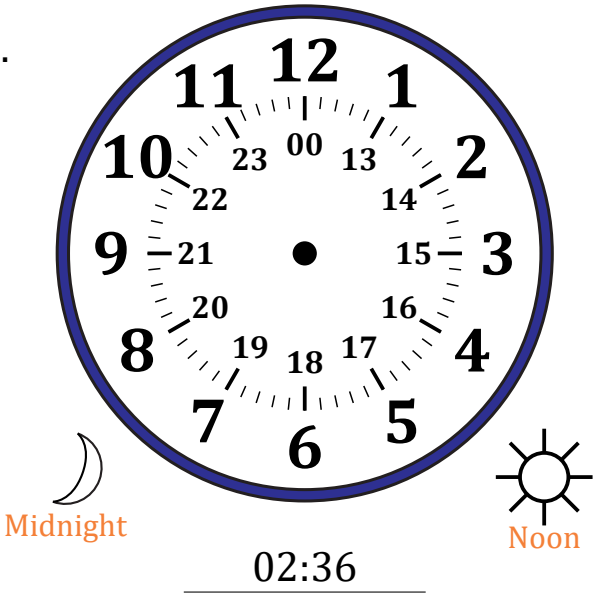

02:36

4.

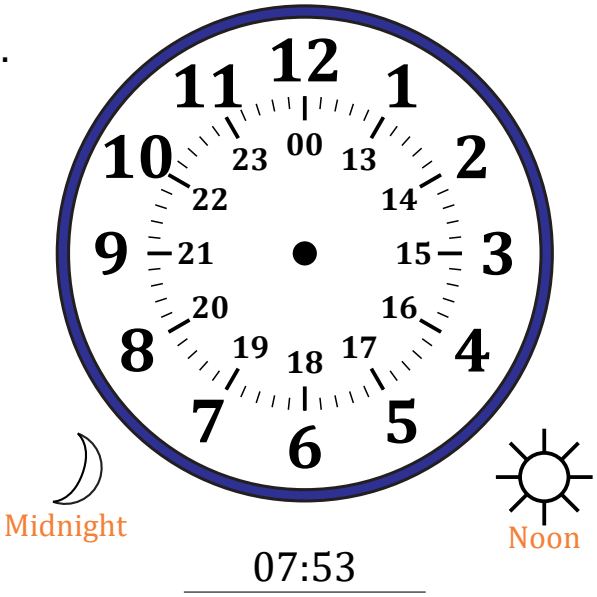

07:53

Sketching Time on Analog Clocks (D) Answers

Name: _____ Date: _____

Sketch each time on the clock face above it.

1.

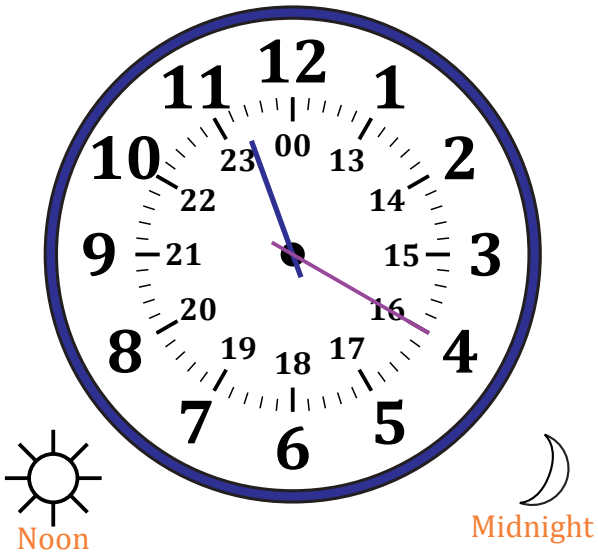

23:20

2.

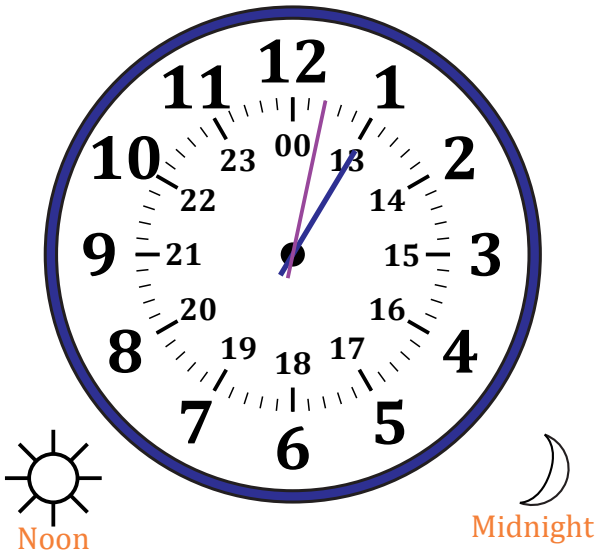

13:02

3.

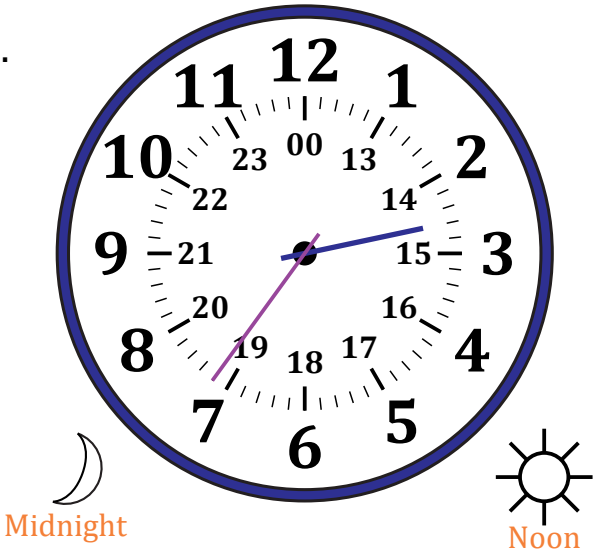

02:36

4.

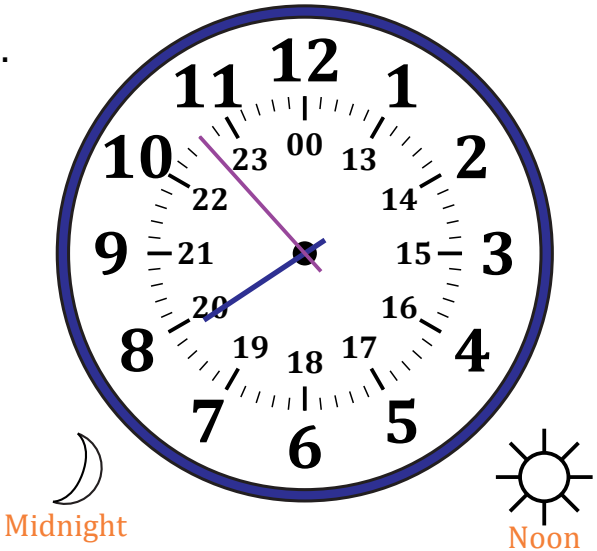

07:53

Sketching Time on Analog Clocks (E)

Name: _____ Date: _____

Sketch each time on the clock face above it.

1.

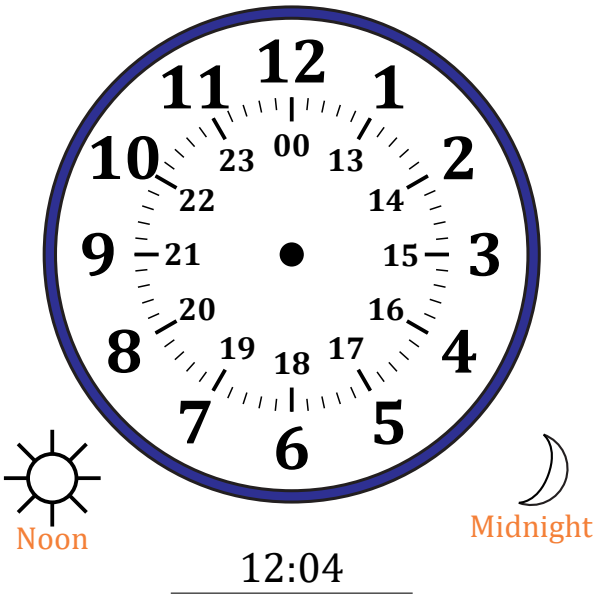

12:04

2.

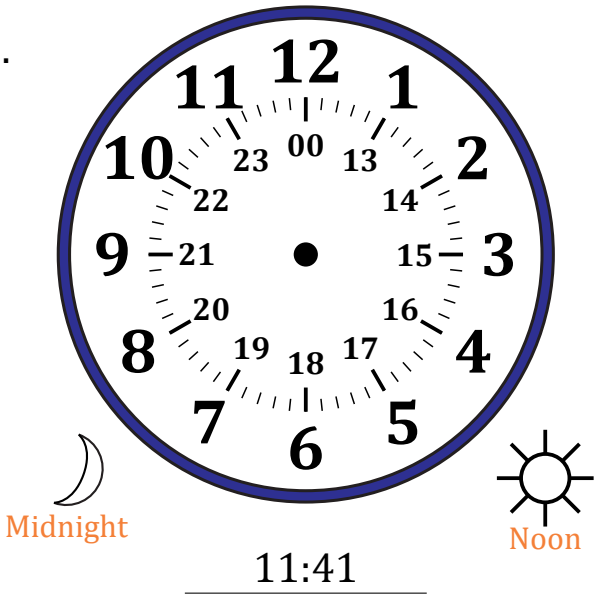

11:41

3.

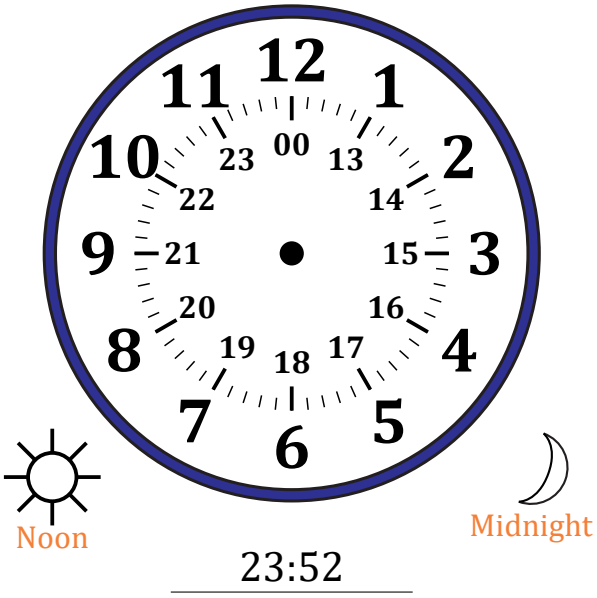

23:52

4.

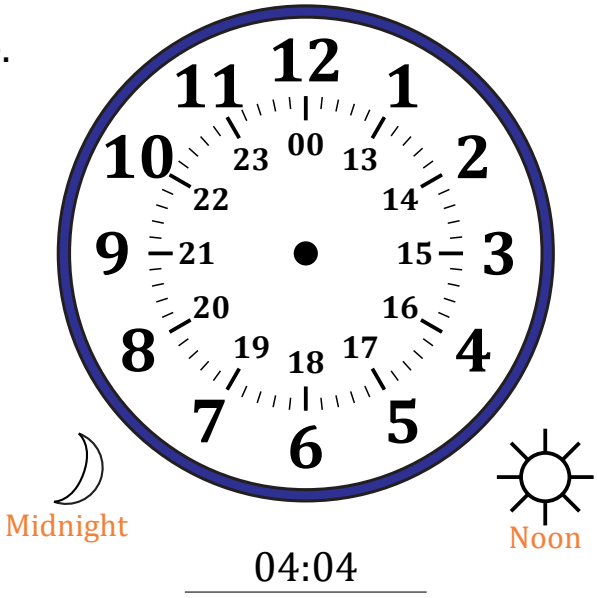

04:04

Sketching Time on Analog Clocks (E) Answers

Name: _____ Date: _____

Sketch each time on the clock face above it.

1.

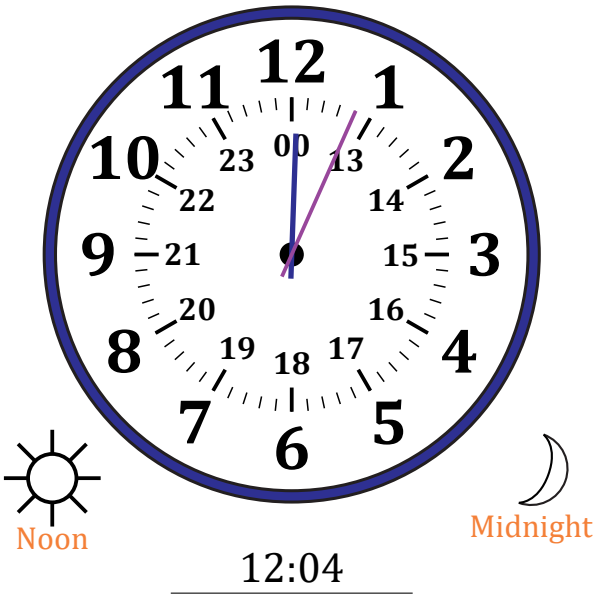

12:04

2.

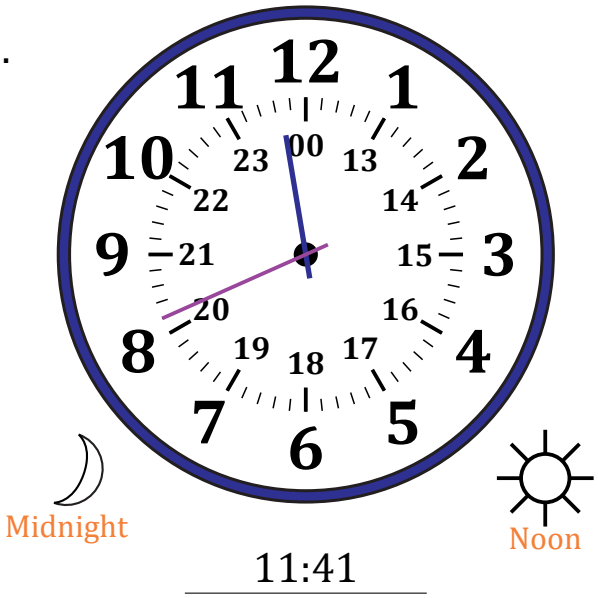

11:41

3.

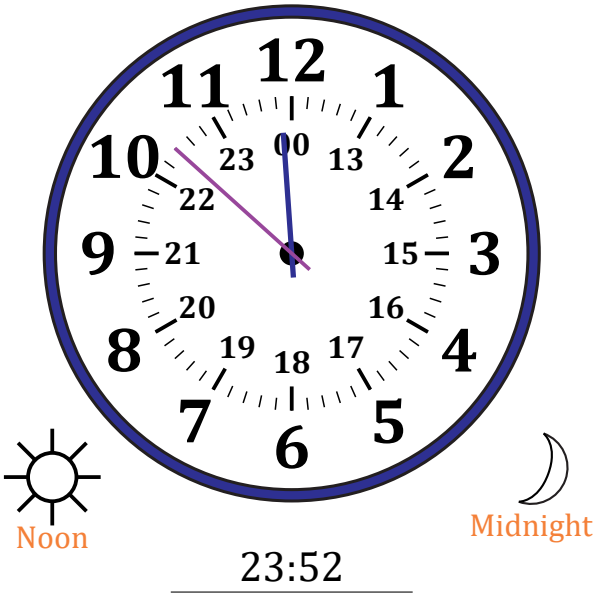

23:52

4.

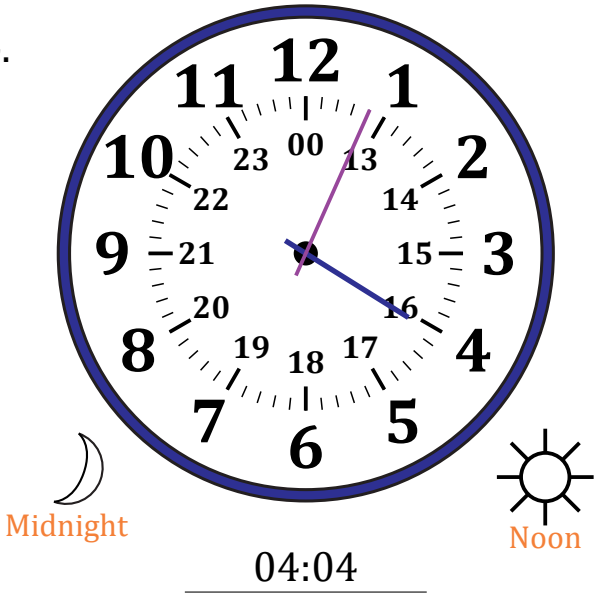

04:04

Sketching Time on Analog Clocks (F)

Name: _____ Date: _____

Sketch each time on the clock face above it.

1.

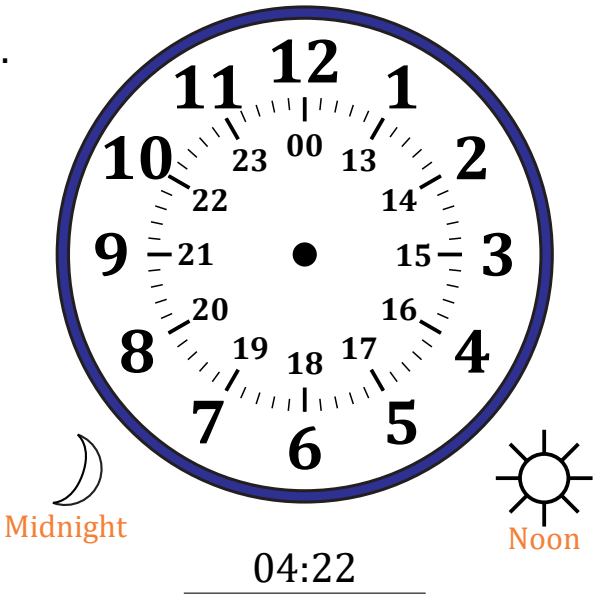

04:22

2.

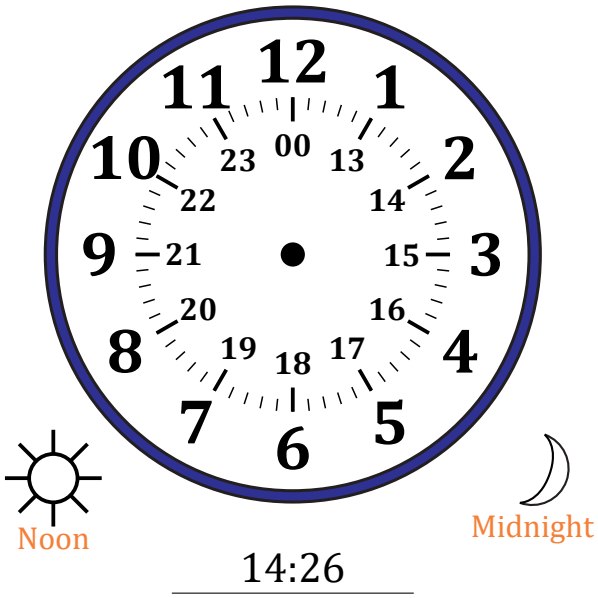

14:26

3.

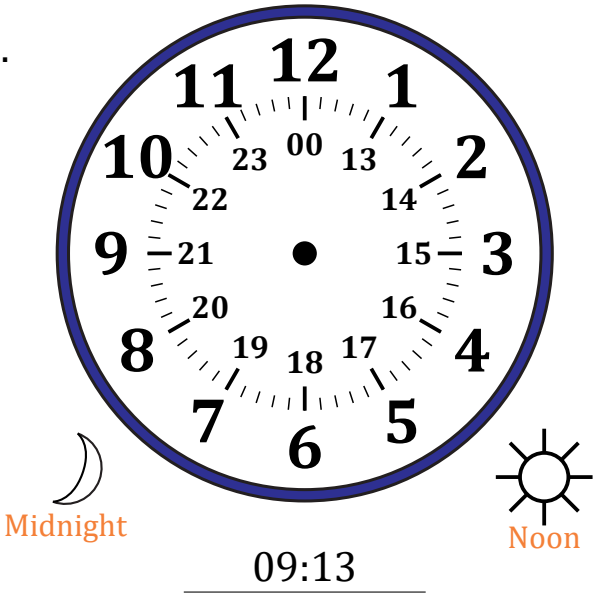

09:13

4.

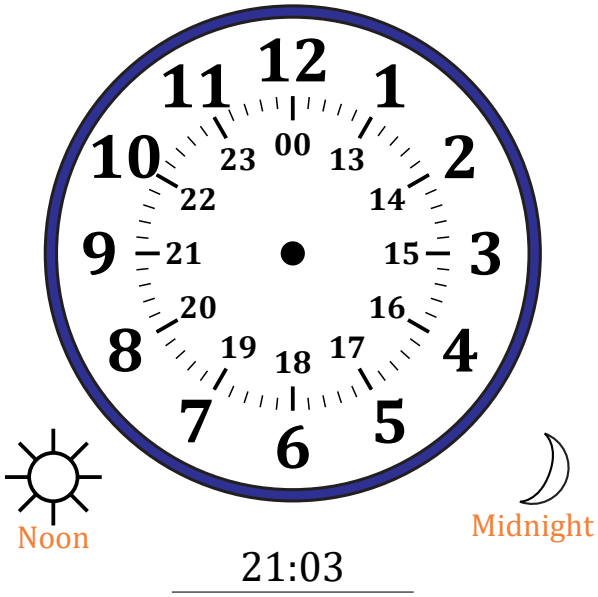

21:03

Sketching Time on Analog Clocks (F) Answers

Name: _____ Date: _____

Sketch each time on the clock face above it.

1.

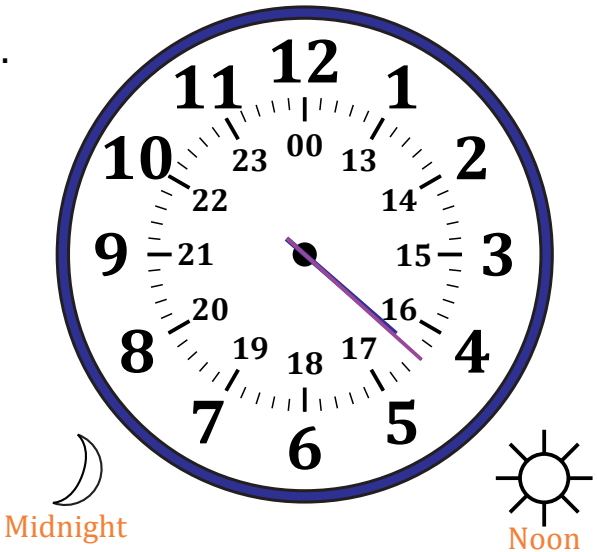

04:22

2.

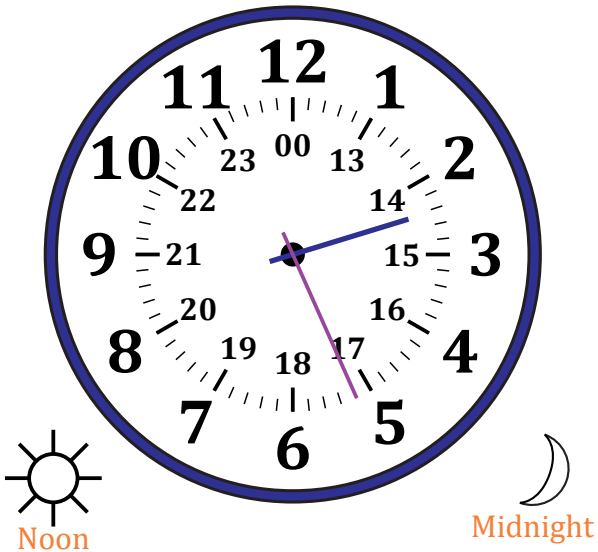

14:26

3.

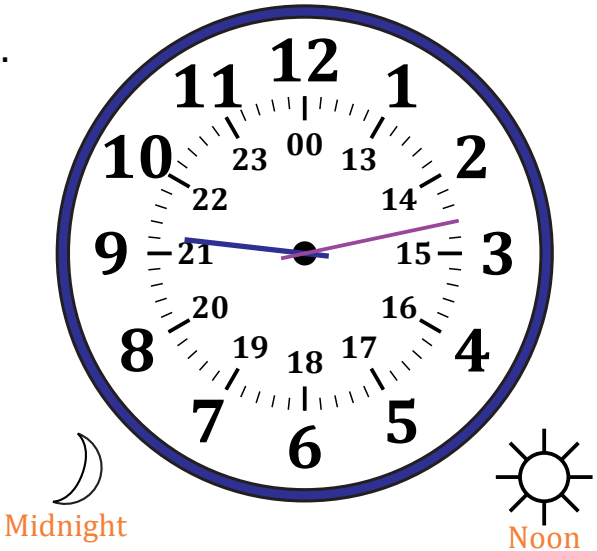

09:13

4.

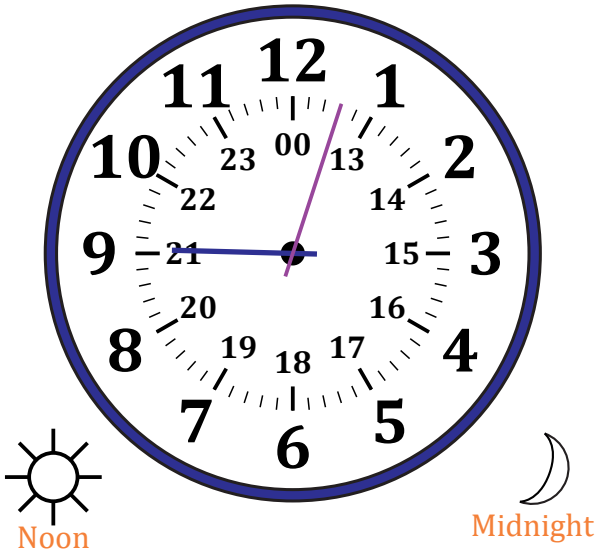

21:03

Sketching Time on Analog Clocks (G)

Name: _____ Date: _____

Sketch each time on the clock face above it.

1.

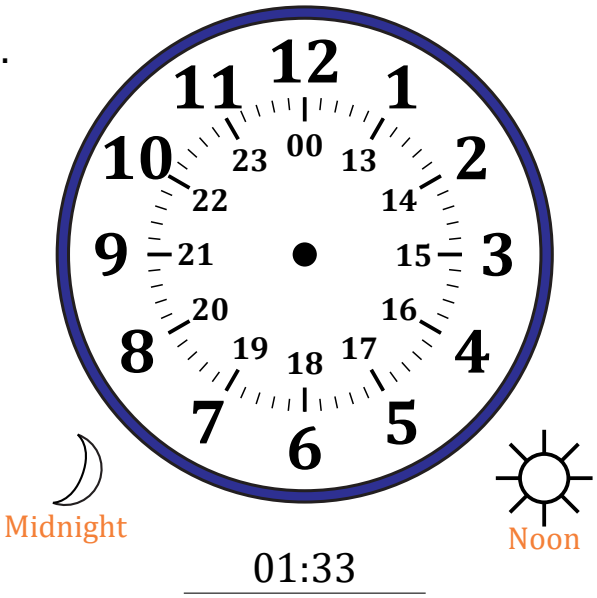

01:33

2.

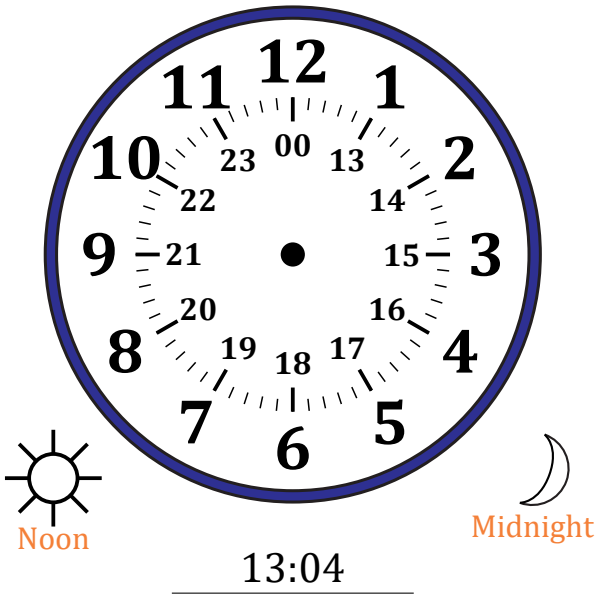

13:04

3.

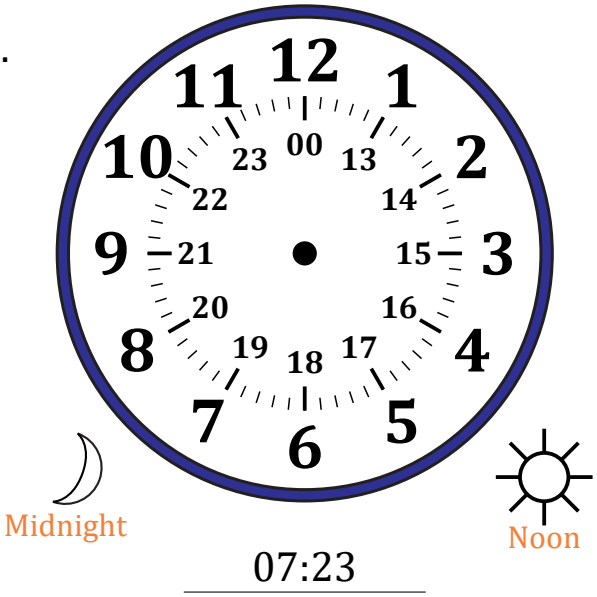

07:23

4.

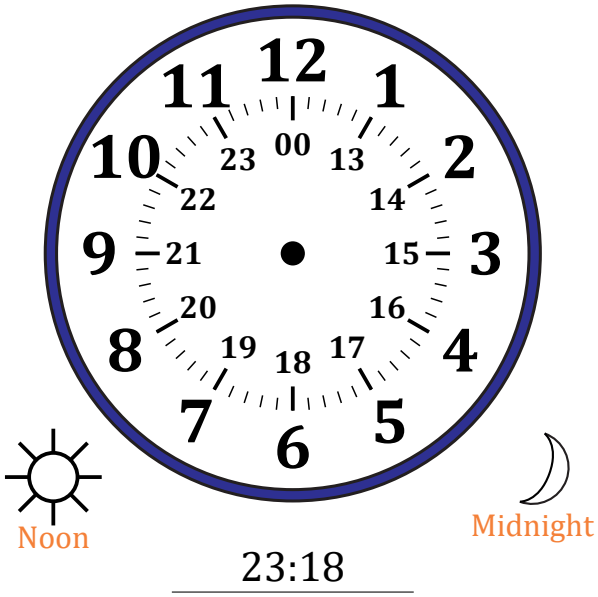

23:18

Sketching Time on Analog Clocks (G) Answers

Name: _____ Date: _____

Sketch each time on the clock face above it.

1.

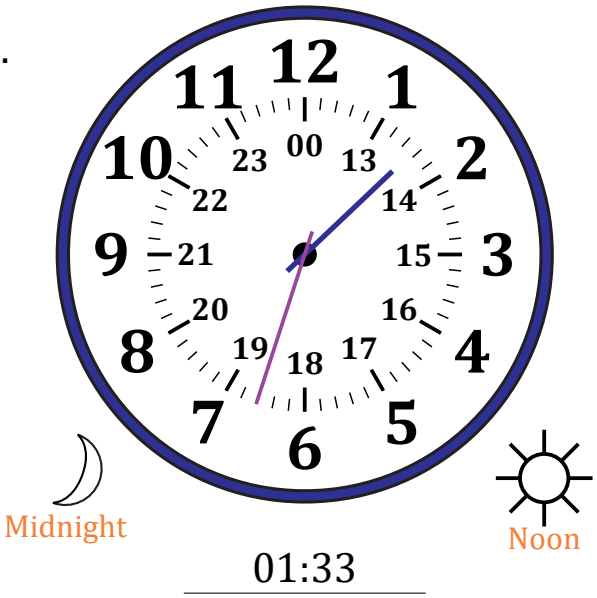

01:33

2.

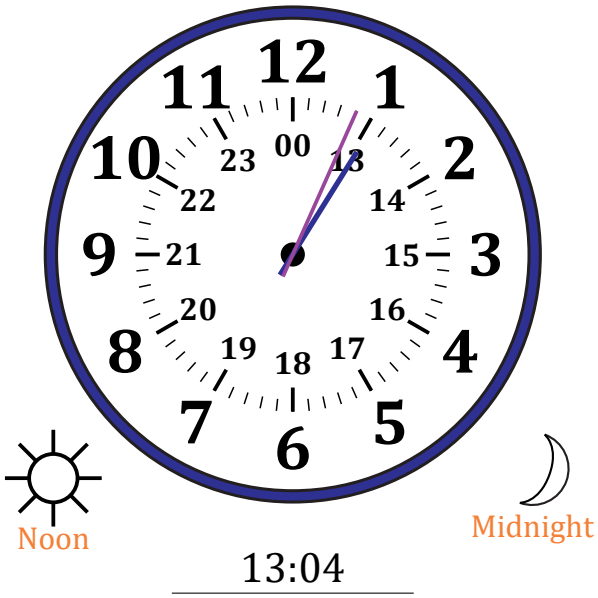

13:04

3.

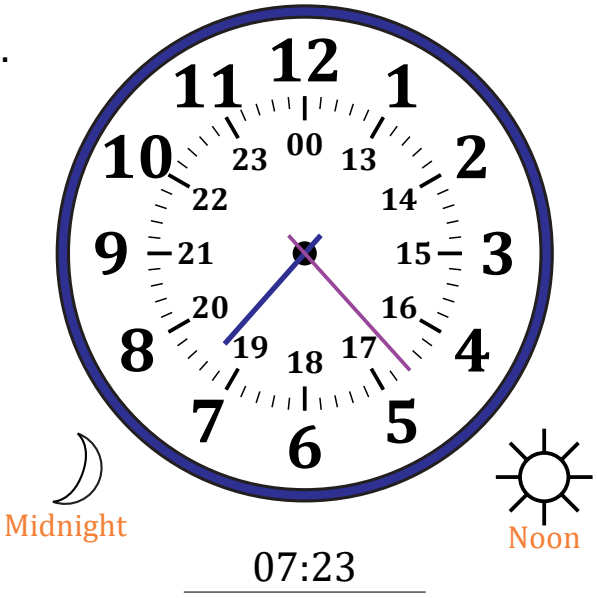

07:23

4.

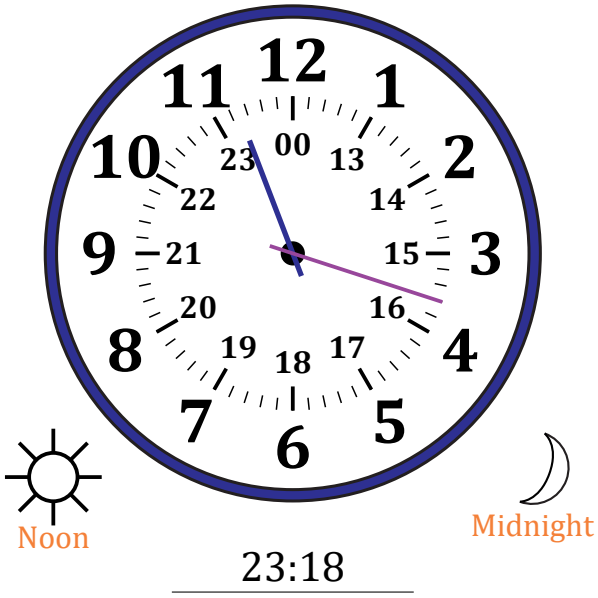

23:18

Sketching Time on Analog Clocks (H)

Name: _____ Date: _____

Sketch each time on the clock face above it.

1.

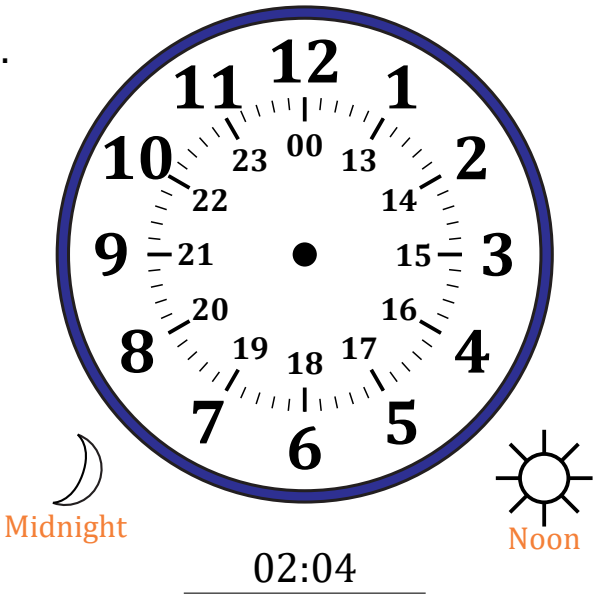

02:04

2.

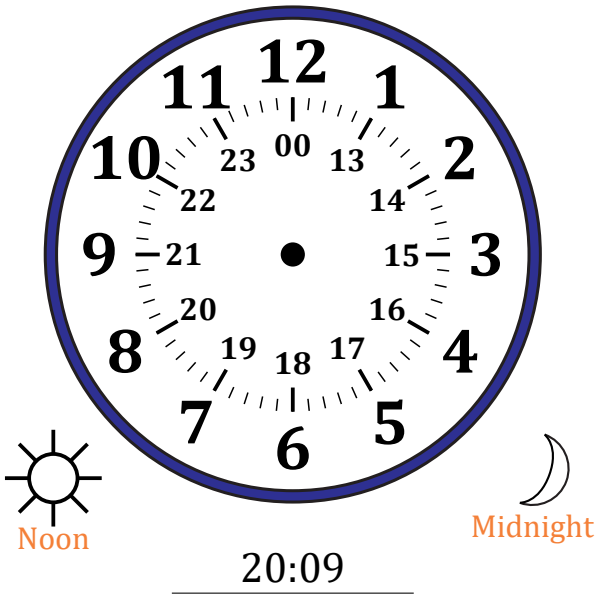

20:09

3.

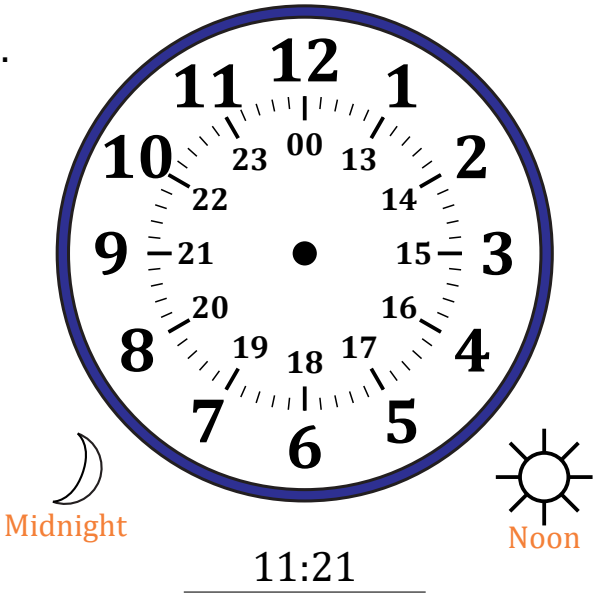

11:21

4.

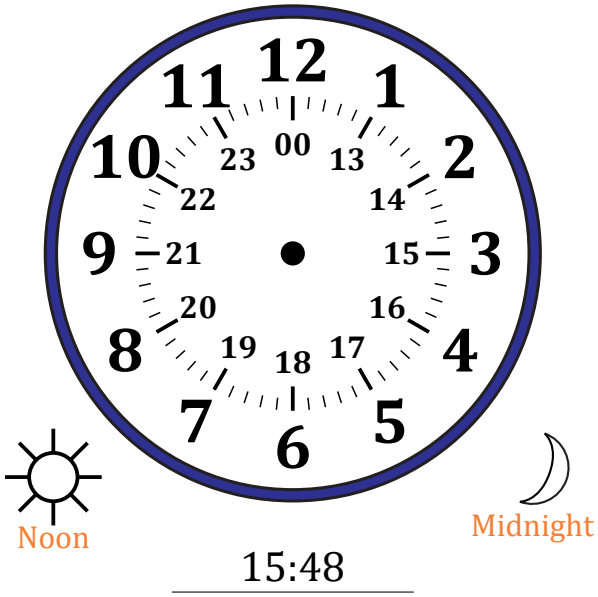

15:48

Sketching Time on Analog Clocks (H) Answers

Name: _____ Date: _____

Sketch each time on the clock face above it.

1.

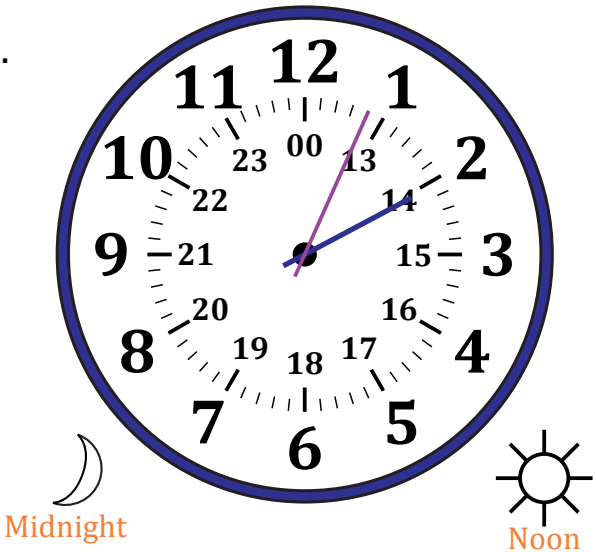

02:04

2.

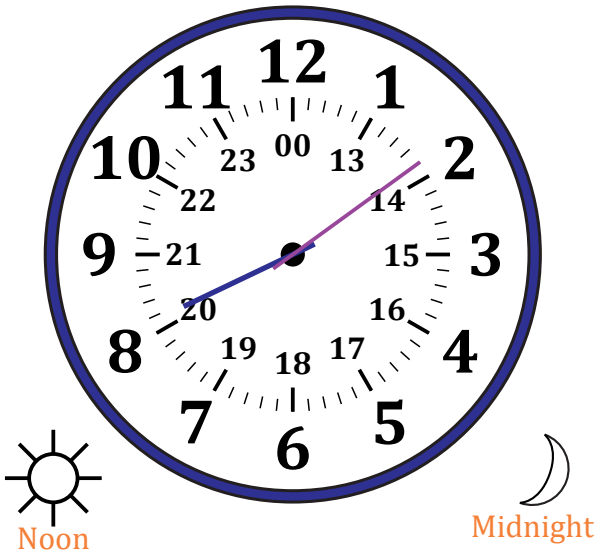

20:09

3.

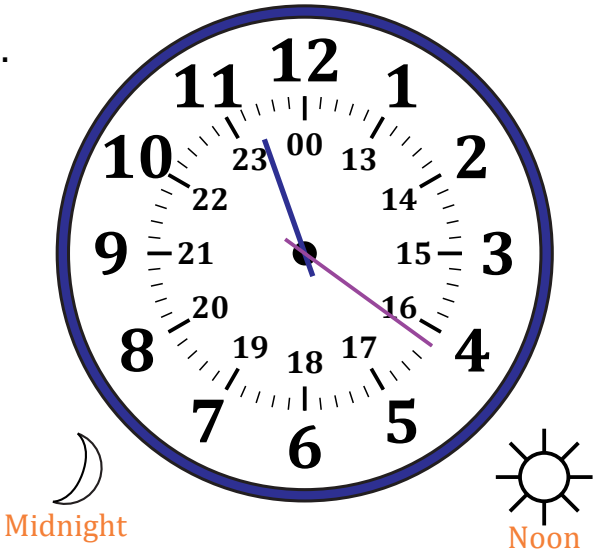

11:21

4.

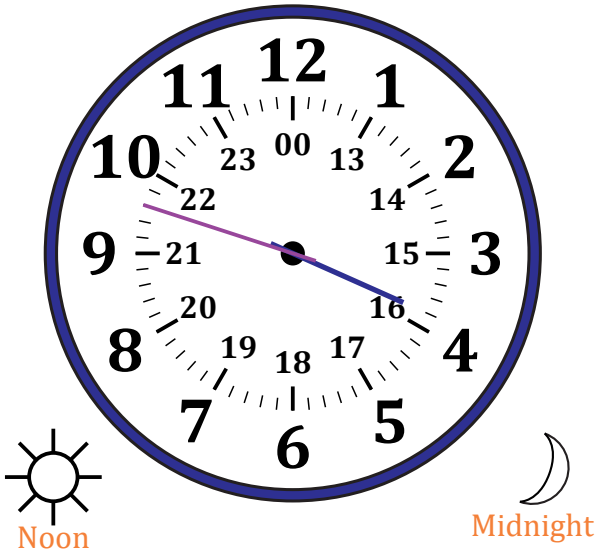

15:48

Sketching Time on Analog Clocks (I)

Name: _____ Date: _____

Sketch each time on the clock face above it.

1.

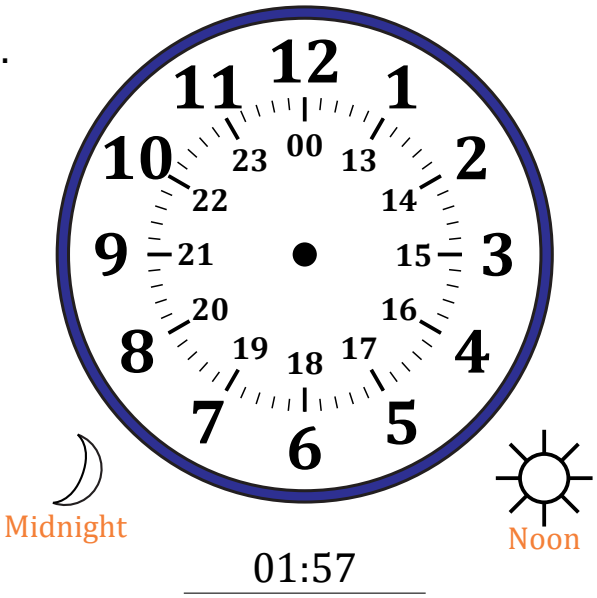

01:57

2.

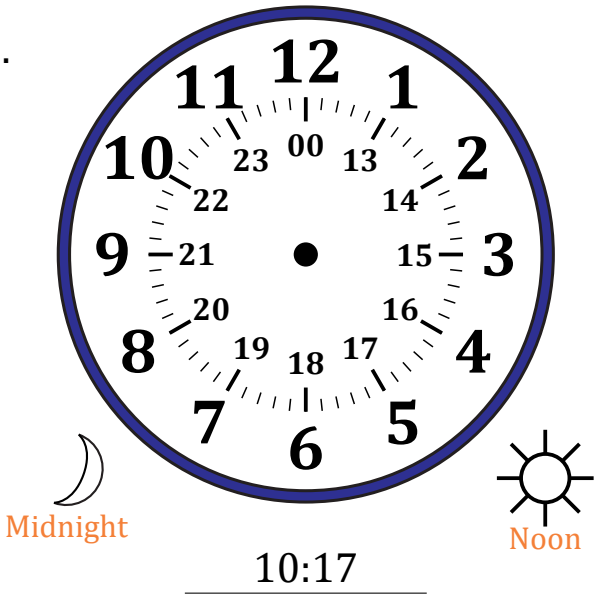

10:17

3.

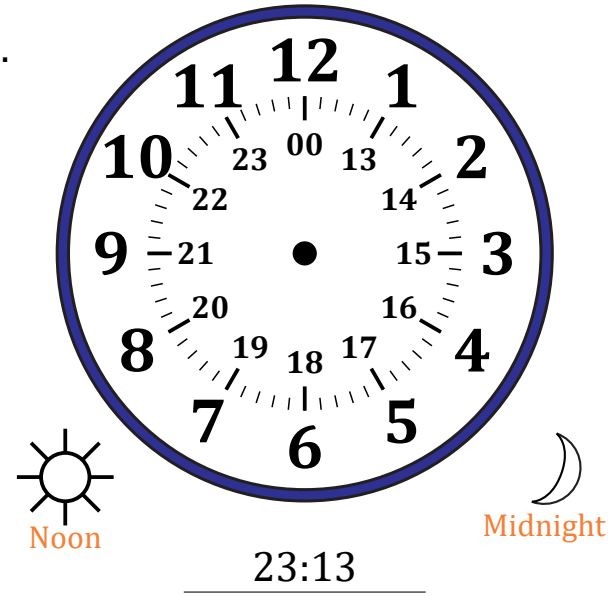

23:13

4.

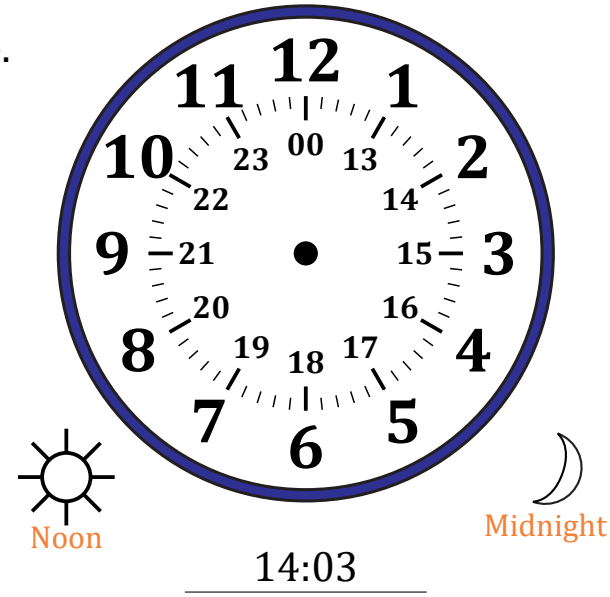

14:03

Sketching Time on Analog Clocks (I) Answers

Name: _____ Date: _____

Sketch each time on the clock face above it.

1.

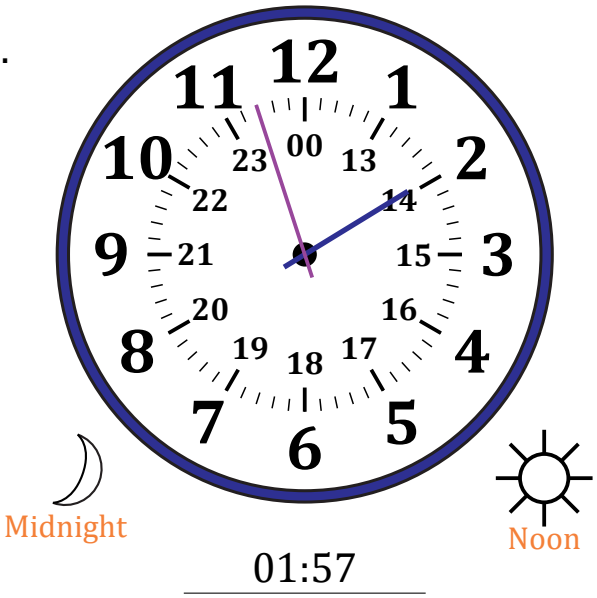

01:57

2.

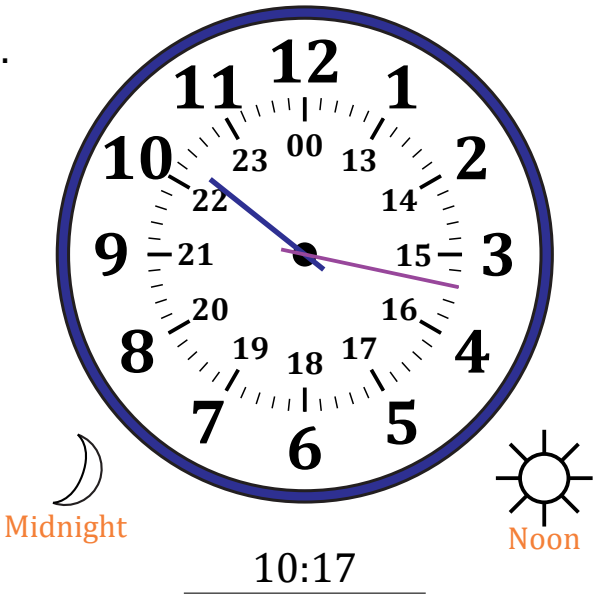

10:17

3.

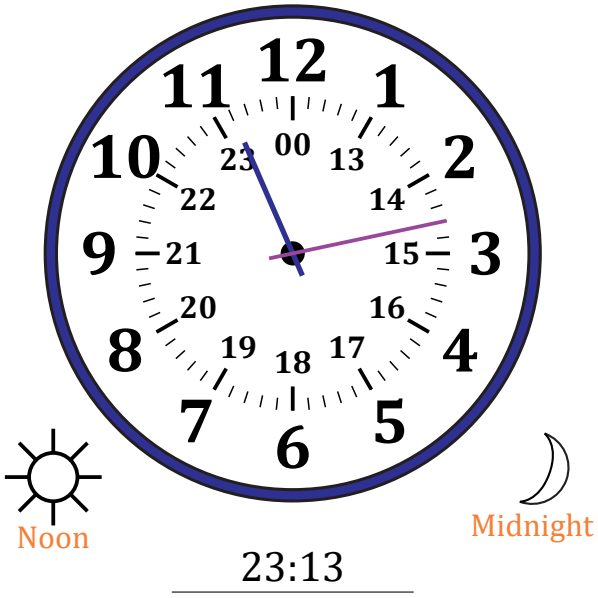

23:13

4.

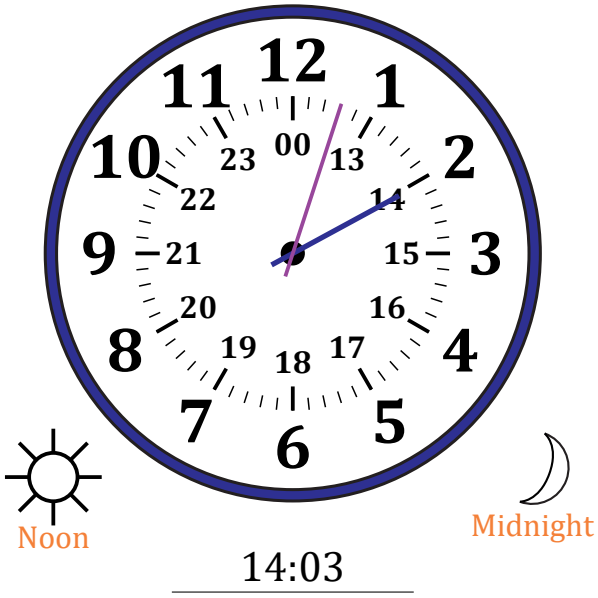

14:03

Sketching Time on Analog Clocks (J)

Name: _____ Date: _____

Sketch each time on the clock face above it.

1.

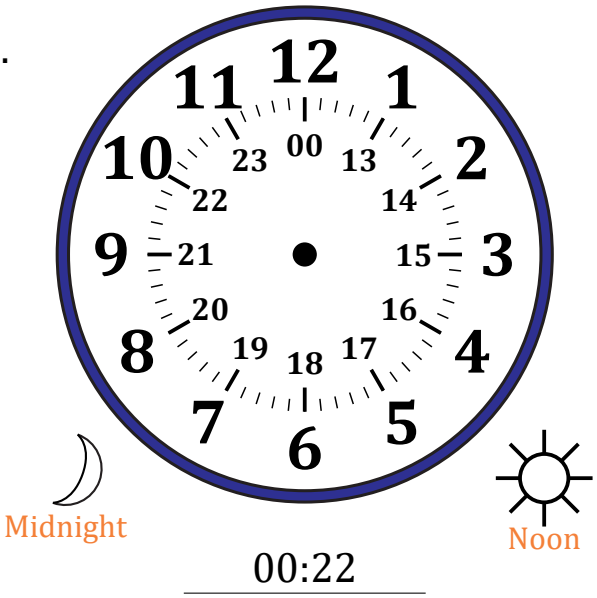

00:22

2.

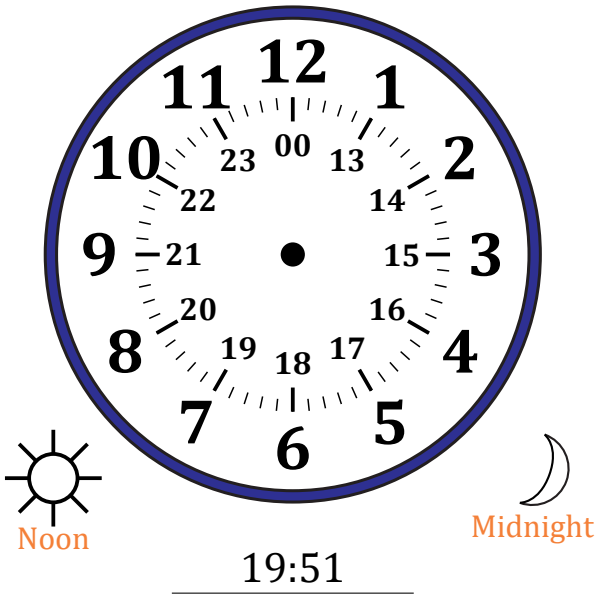

19:51

3.

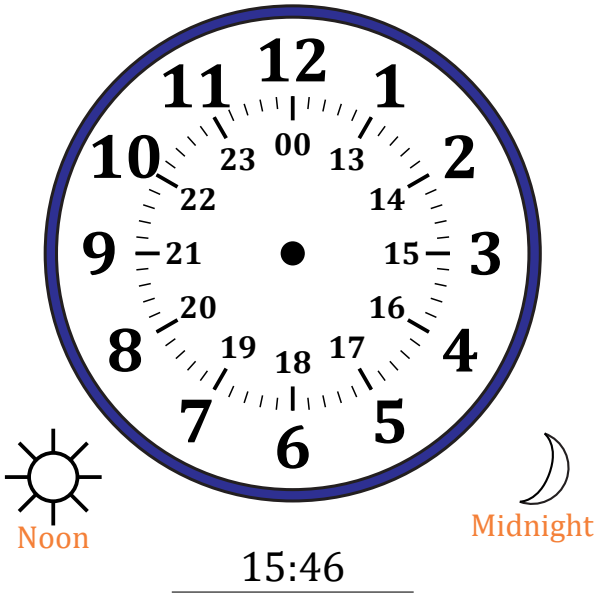

15:46

4.

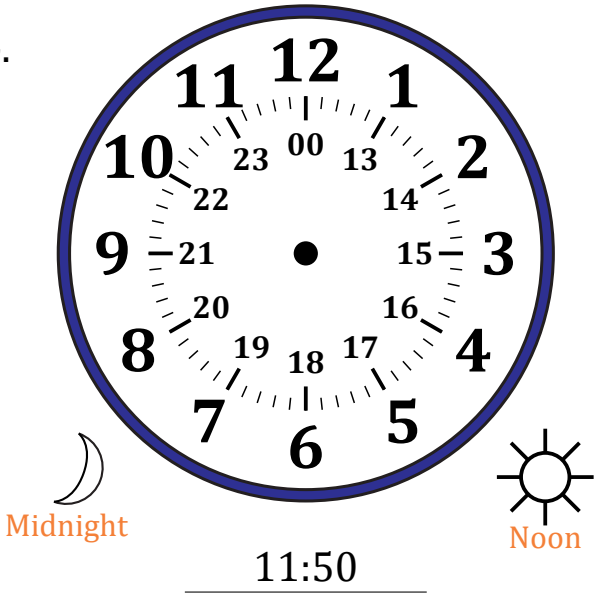

11:50

Sketching Time on Analog Clocks (J) Answers

Name: _____ Date: _____

Sketch each time on the clock face above it.

1.

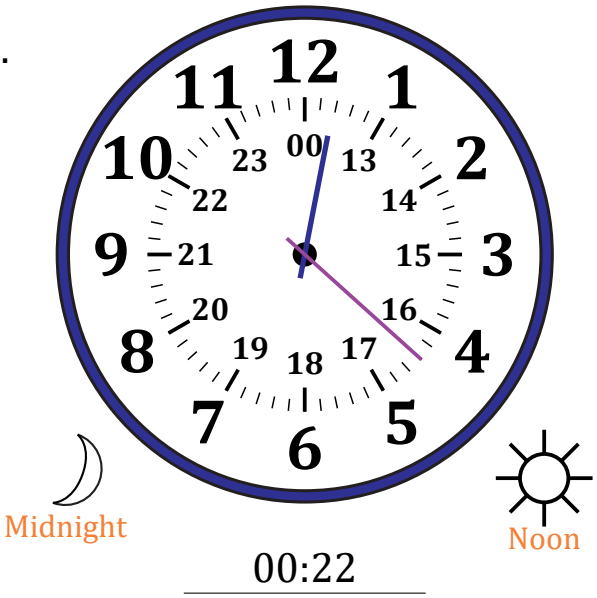

00:22

2.

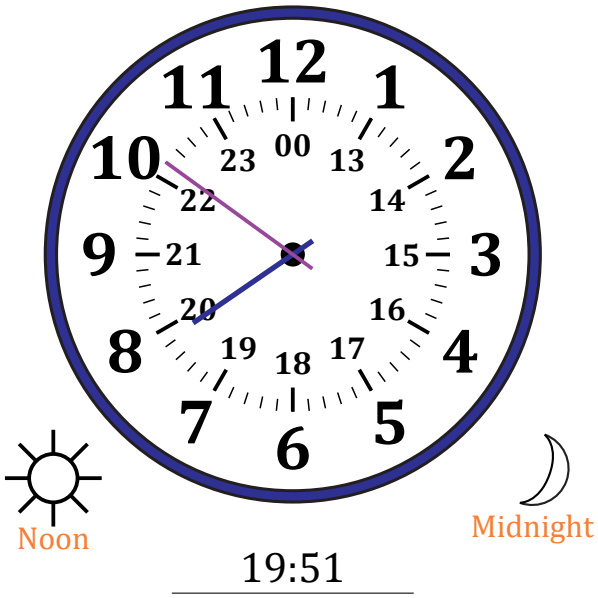

19:51

3.

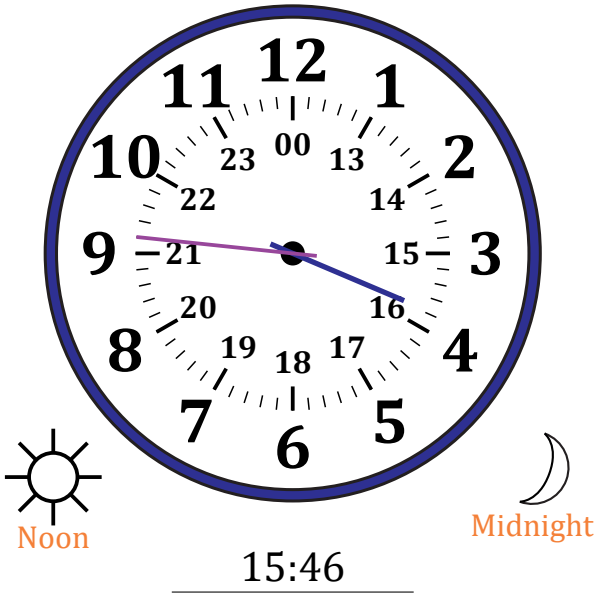

15:46

4.

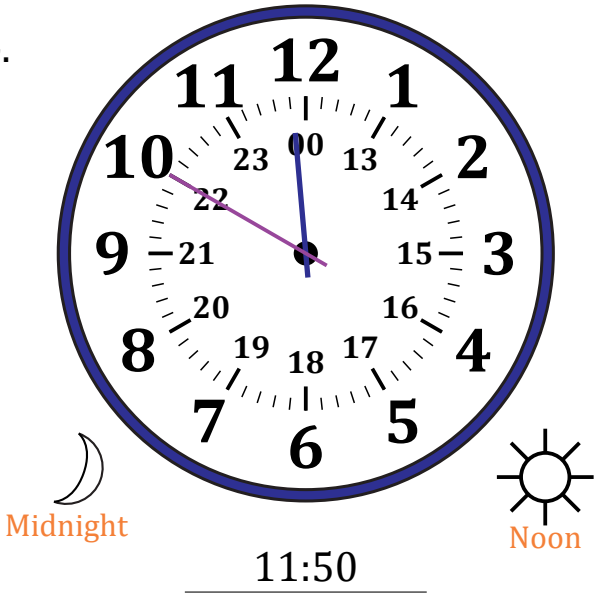

11:50