Sketching Time on Analog Clocks (B)

Name: _____ Date: _____

Sketch each time on the clock face above it.

1. 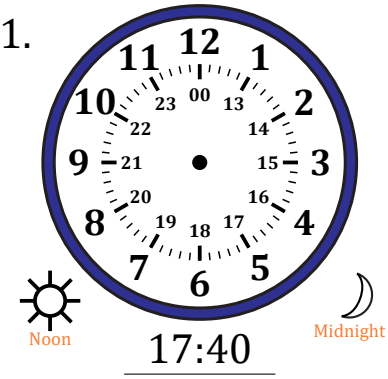

17:40

2. 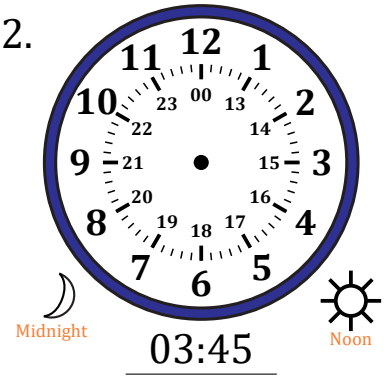

03:45

3. 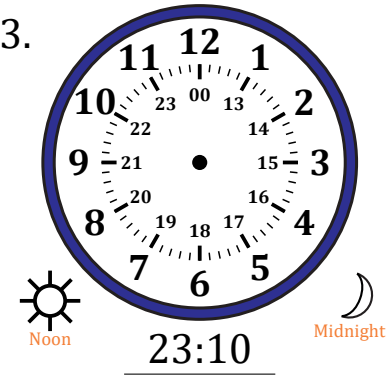

23:10

4. 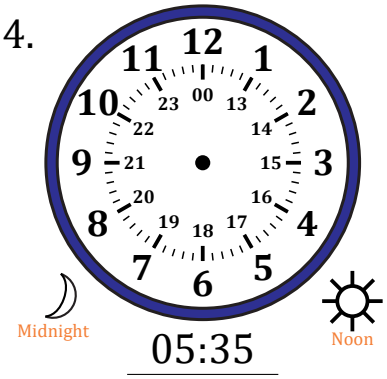

05:35

5. 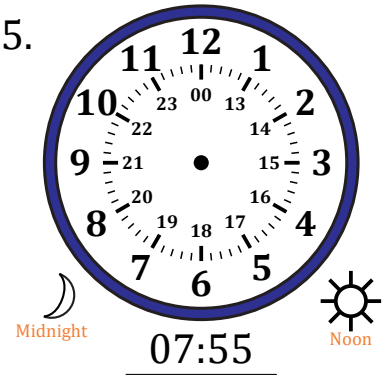

07:55

6. 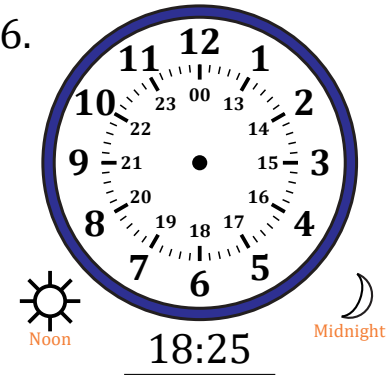

18:25

7. 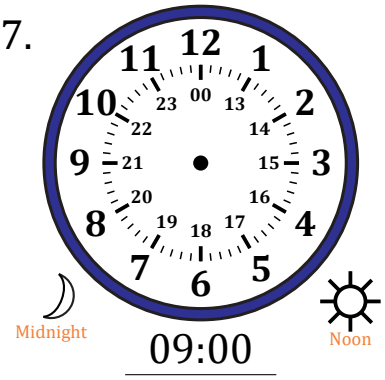

09:00

8. 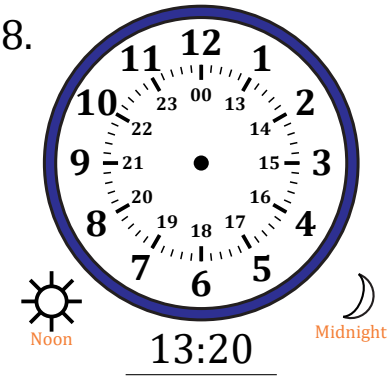

13:20

9. 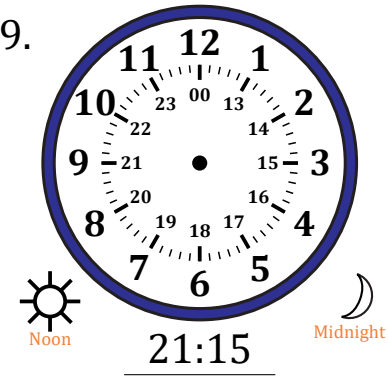

21:15

10. 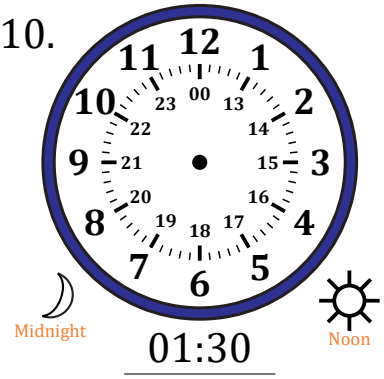

01:30

11. 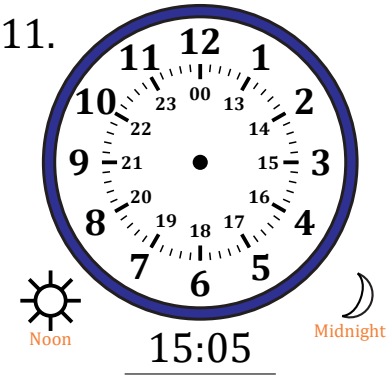

15:05

12. 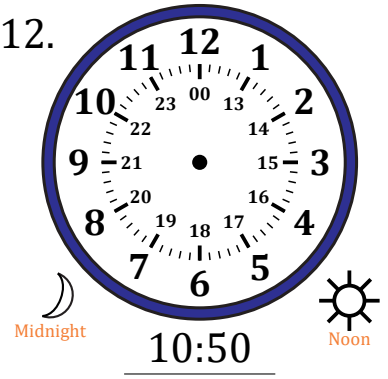

10:50

Sketching Time on Analog Clocks (B) Answers

Name: _____ Date: _____

Sketch each time on the clock face above it.

1. 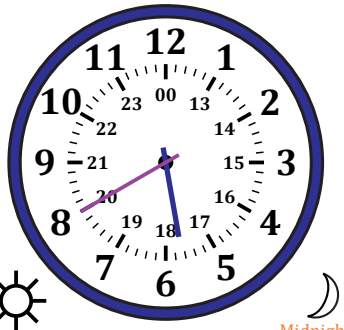

17:40

2. 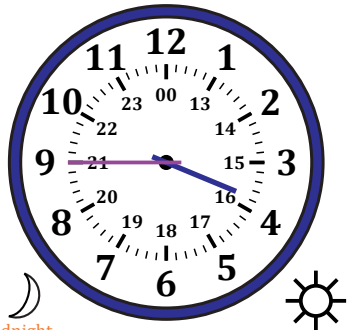

03:45

3. 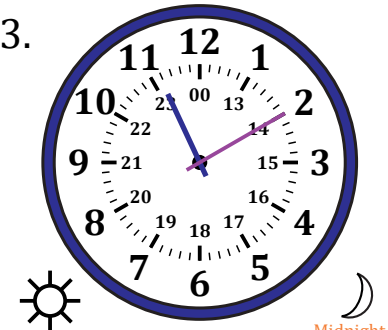

23:10

4. 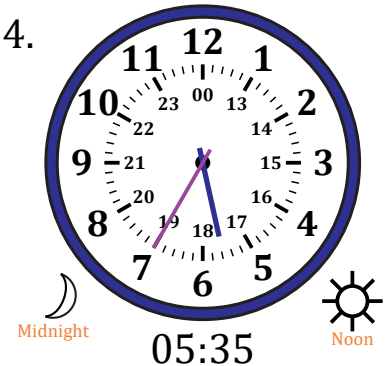

05:35

5. 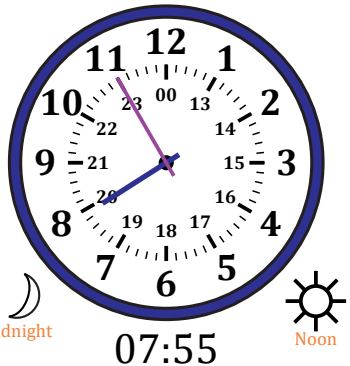

07:55

6. 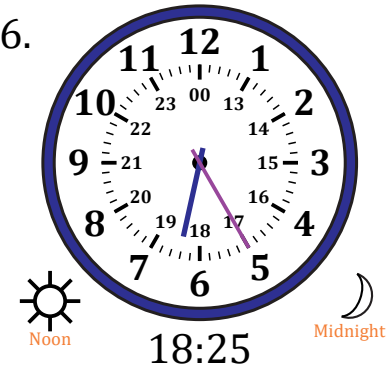

18:25

7. 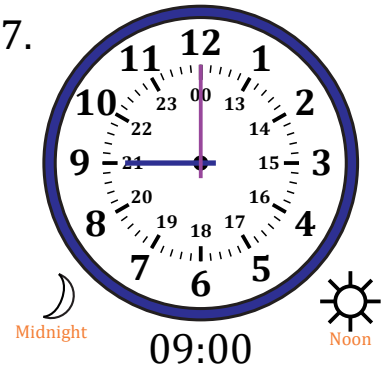

09:00

8. 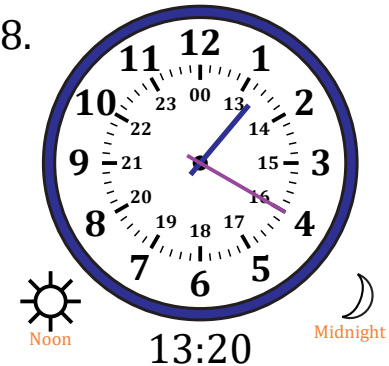

13:20

9. 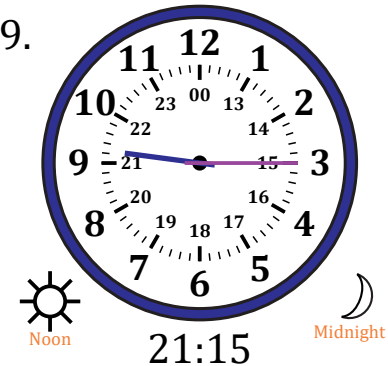

21:15

10. 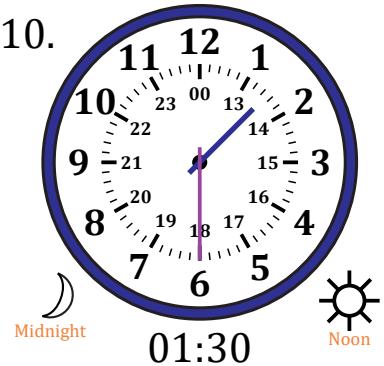

01:30

11. 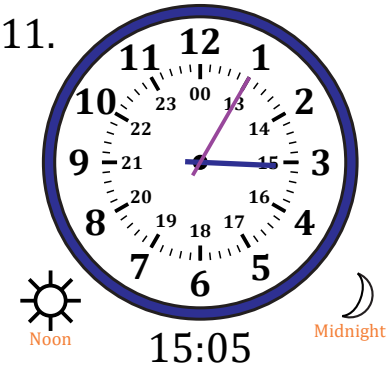

15:05

12. 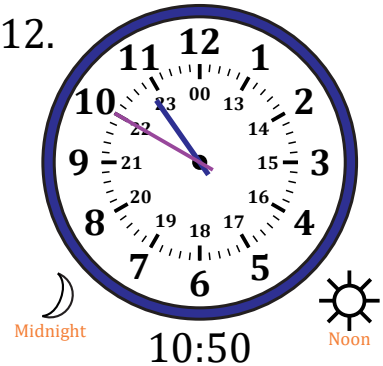

10:50