Sketching Time on Analog Clocks (D)

Name: _____ Date: _____

Sketch each time on the clock face above it.

1. 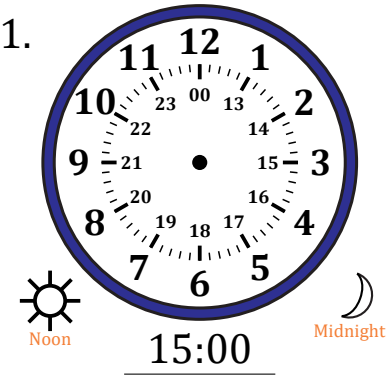

15:00

2. 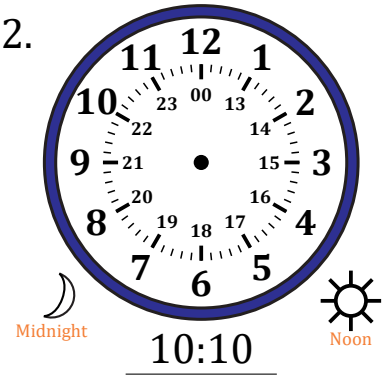

10:10

3. 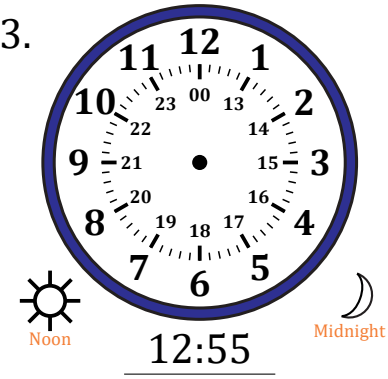

12:55

4. 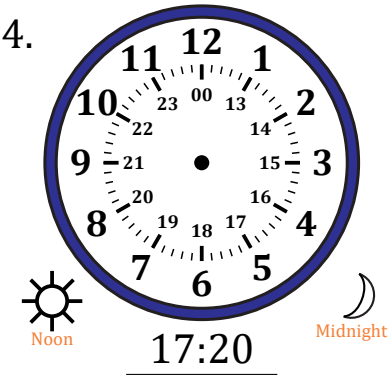

17:20

5. 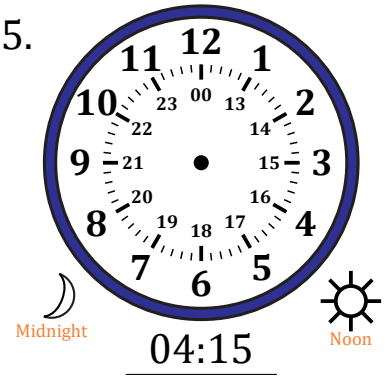

04:15

6. 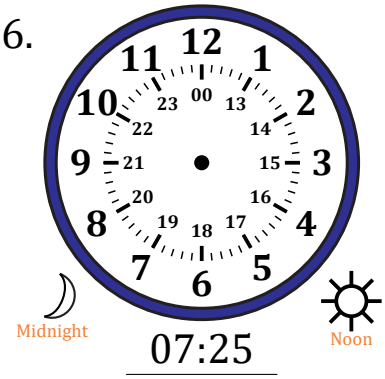

07:25

7. 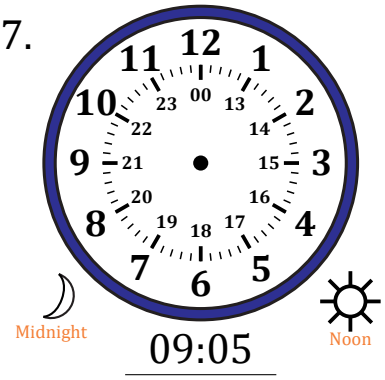

09:05

8. 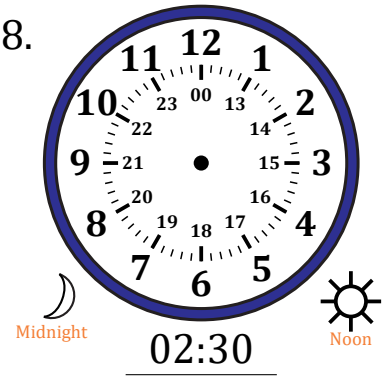

02:30

9. 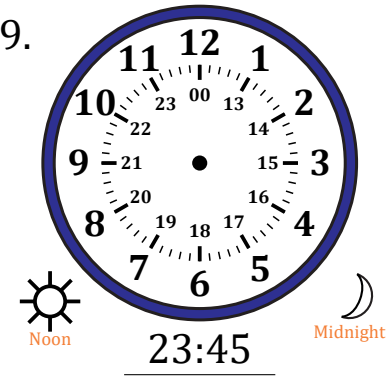

23:45

10. 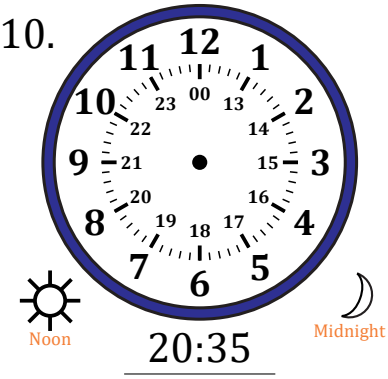

20:35

11. 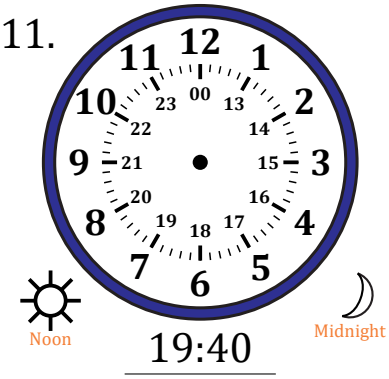

19:40

12. 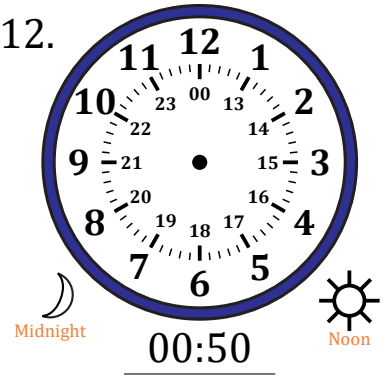

00:50

Sketching Time on Analog Clocks (D) Answers

Name: _____ Date: _____

Sketch each time on the clock face above it.

1. 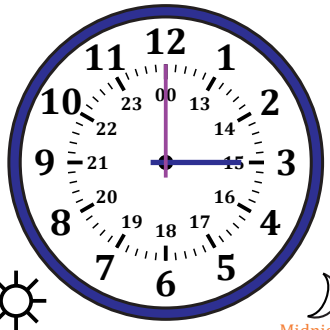

15:00

2. 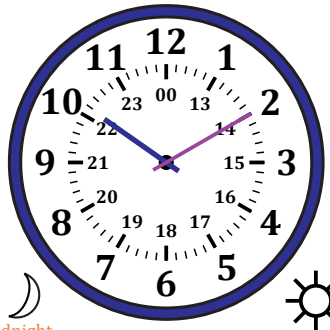

10:10

3. 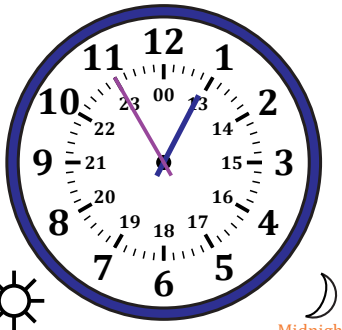

12:55

4. 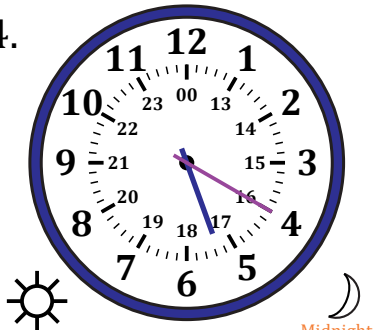

17:20

5. 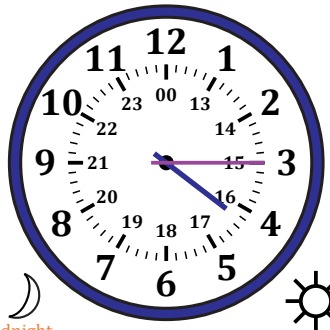

04:15

6. 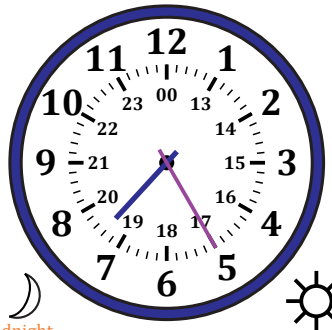

07:25

7. 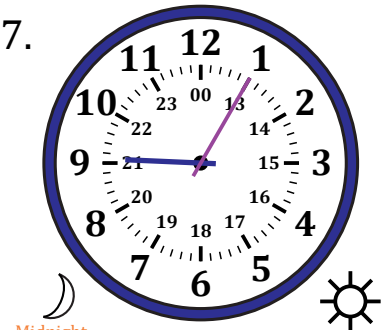

09:05

8. 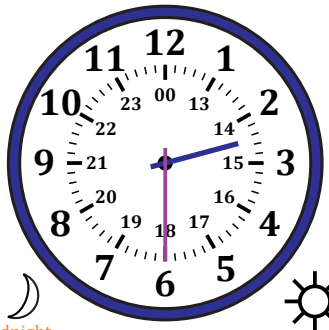

02:30

9. 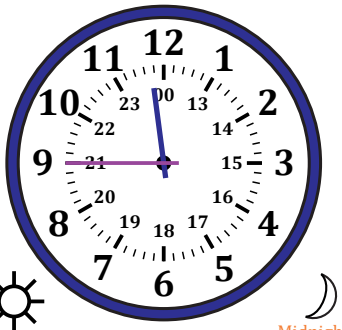

23:45

10. 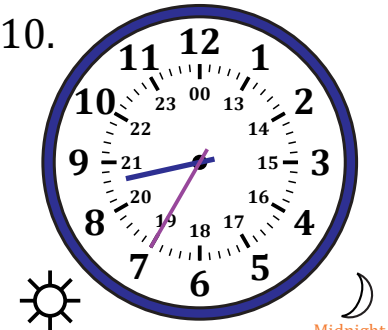

20:35

11. 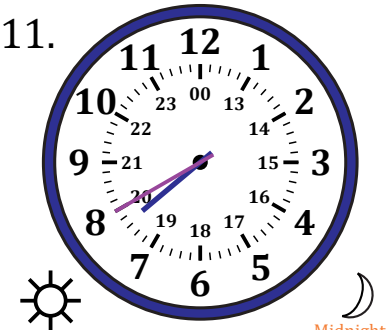

19:40

12. 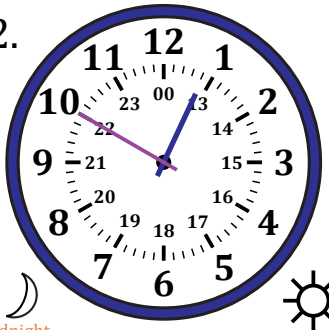

00:50