Sketching Time on Analog Clocks (F)

Name: _____ Date: _____

Sketch each time on the clock face above it.

1. 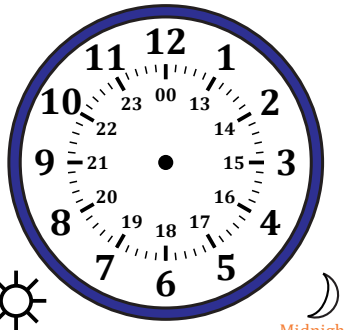

21:20

2. 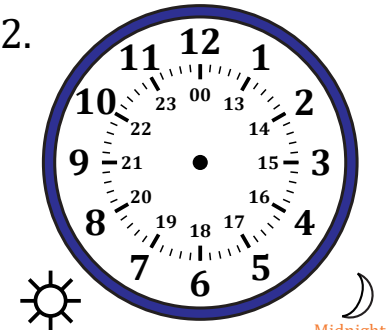

22:35

3. 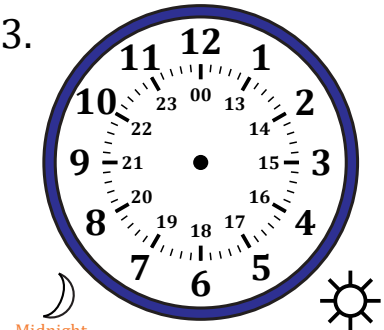

04:30

4. 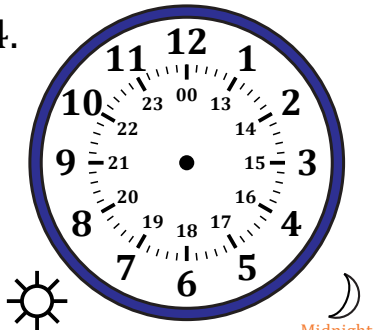

19:40

5. 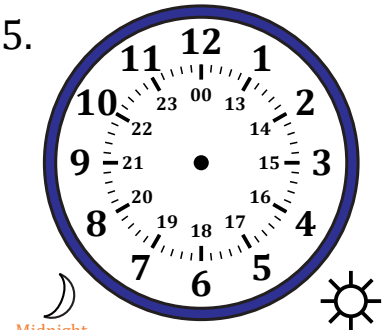

09:55

6. 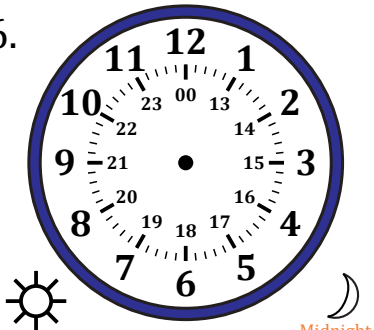

13:10

7. 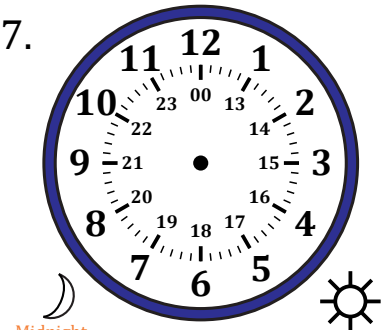

00:05

8. 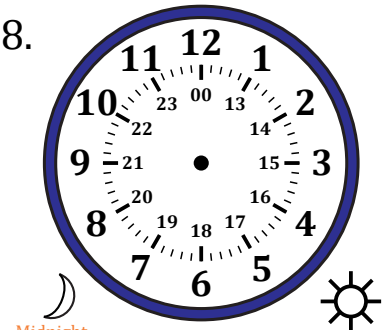

06:15

9. 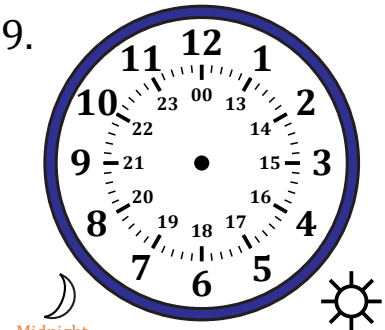

10:25

10. 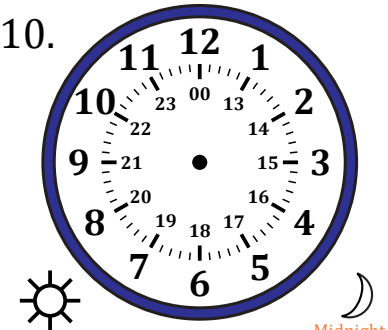

17:00

11. 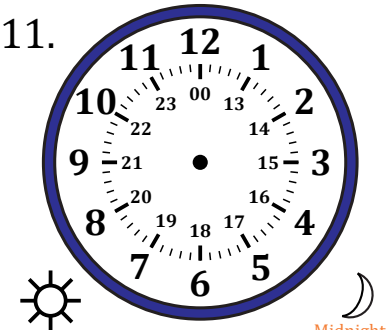

14:45

12. 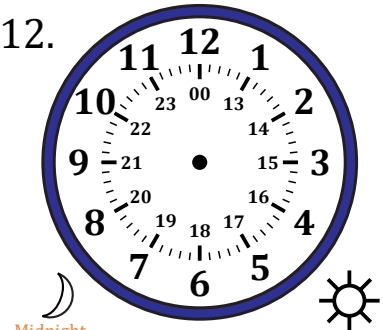

03:50