Sketching Time on Analog Clocks (G)

Name: _____ Date: _____

Sketch each time on the clock face above it.

1. 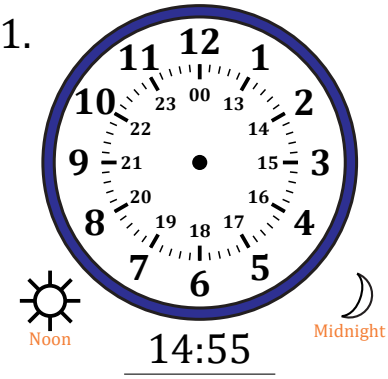

14:55

2. 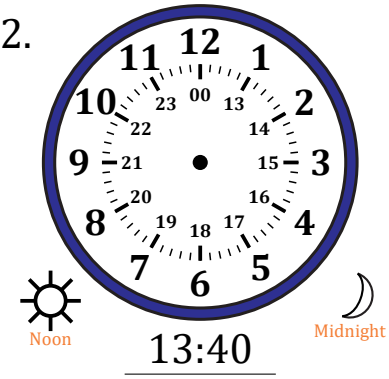

13:40

3. 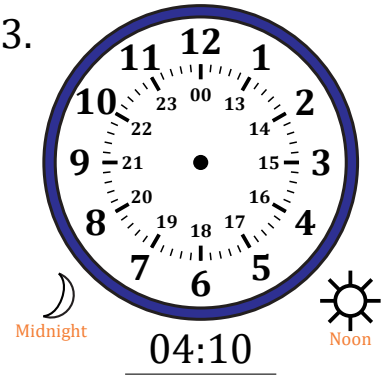

04:10

4. 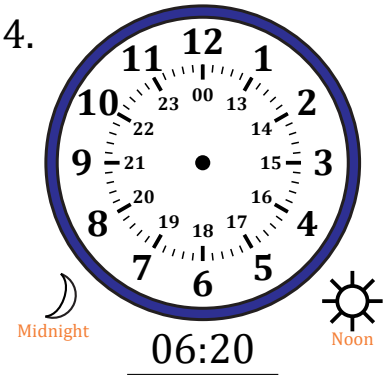

06:20

5. 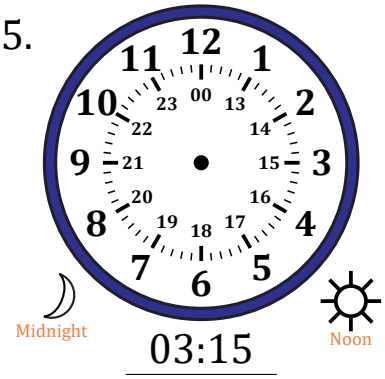

03:15

6. 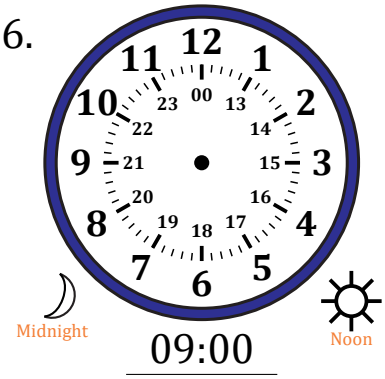

09:00

7. 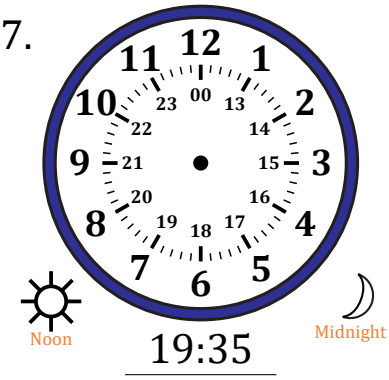

19:35

8. 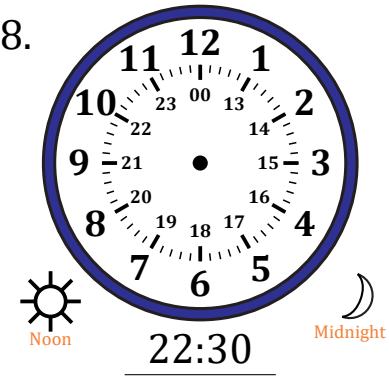

22:30

9. 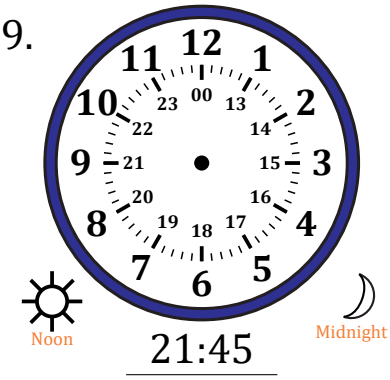

21:45

10. 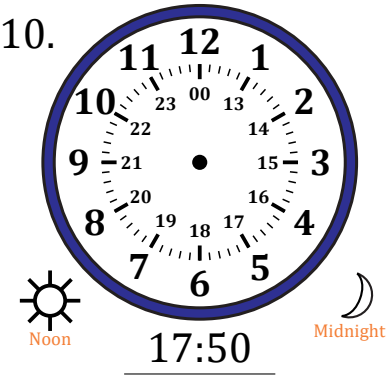

17:50

11. 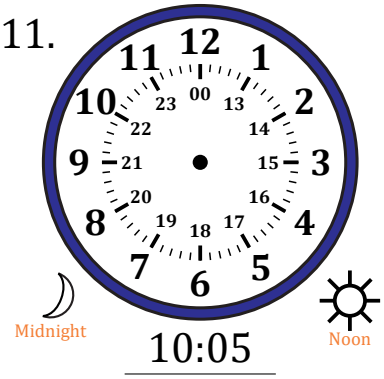

10:05

12. 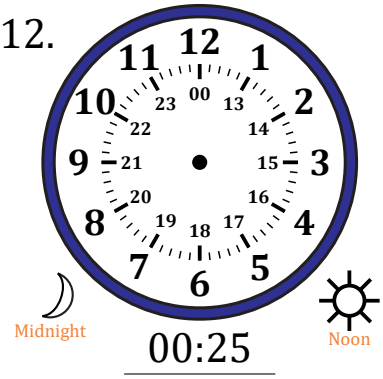

00:25