


Sketching Time on Analog Clocks (I)


Name: _____


Date: _____


Sketch each time on the clock face above it.


1. 
Noon
13:35
Midnight


2. 
Midnight
03:40
Noon


3. 
Midnight
10:50
Noon


4. 
Noon
22:20
Midnight


5. 
Noon
16:30
Midnight

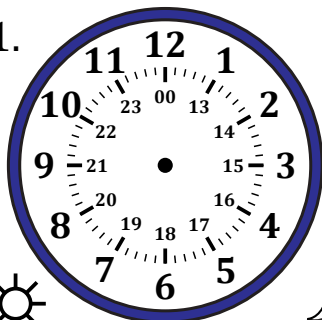
6. 
Noon
20:45
Midnight

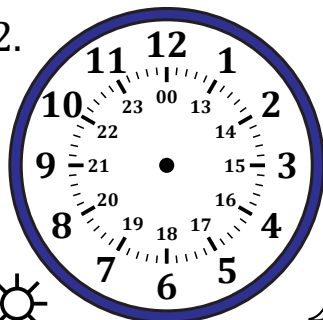
7. 
Midnight
01:05
Noon

8. 
Midnight
09:10
Noon

9. 
Midnight
05:00
Noon

10. 
Midnight
06:15
Noon

11. 
Noon
14:55
Midnight

12. 
Noon
19:25
Midnight