Sketching Time on Analog Clocks (A)

Name: _____ Date: _____

Sketch each time on the clock face above it.

1. 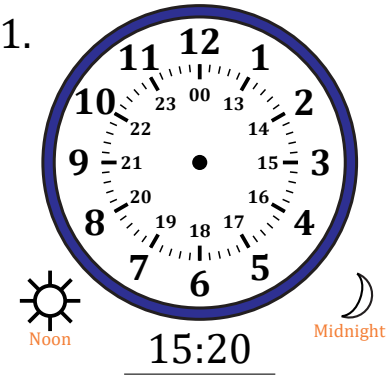

15:20

2. 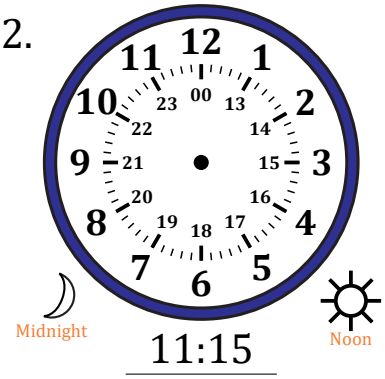

11:15

3. 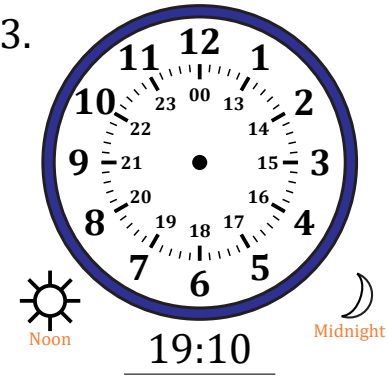

19:10

4. 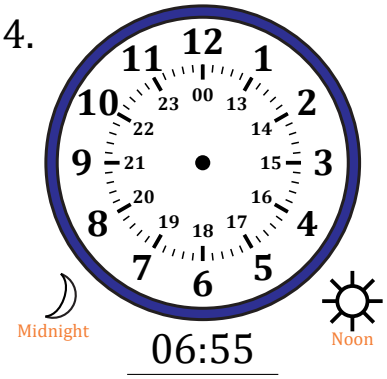

06:55

5. 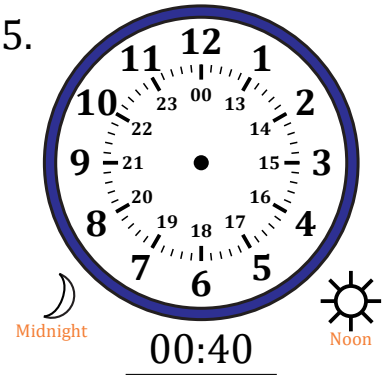

00:40

6. 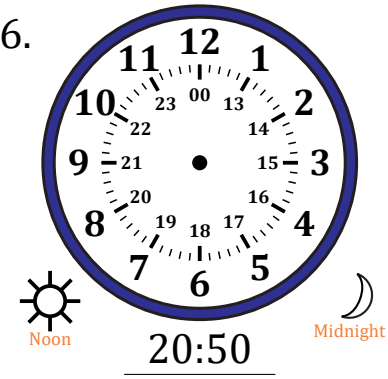

20:50

7. 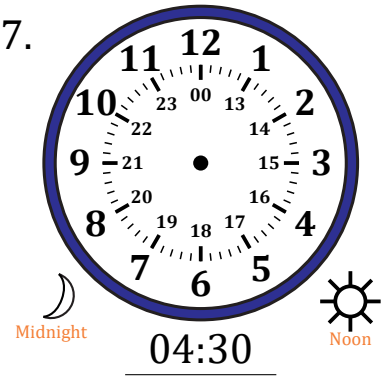

04:30

8. 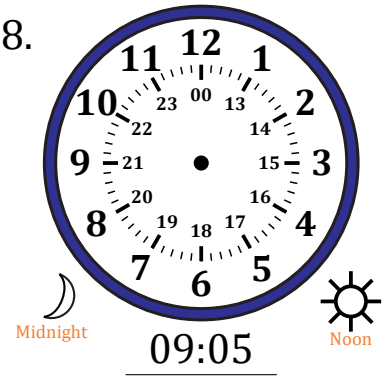

09:05

9. 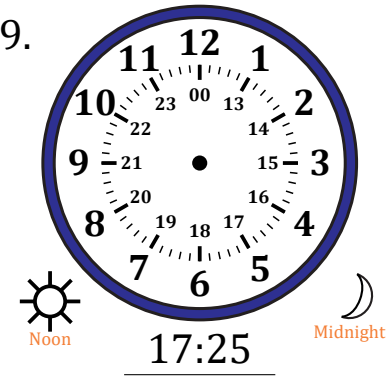

17:25

10. 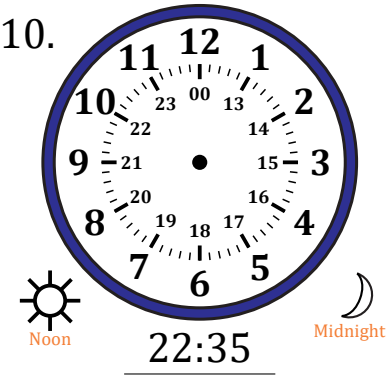

22:35

11. 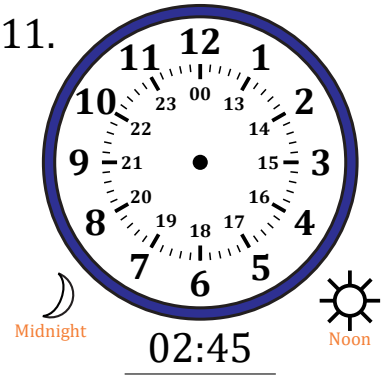

02:45

12. 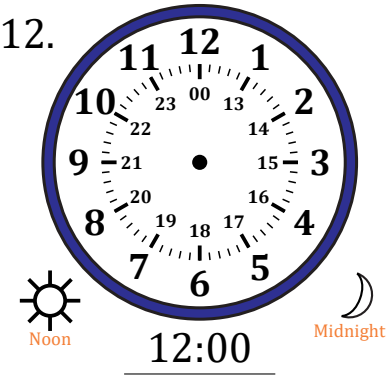

12:00

Sketching Time on Analog Clocks (A) Answers

Name: _____ Date: _____

Sketch each time on the clock face above it.

1. 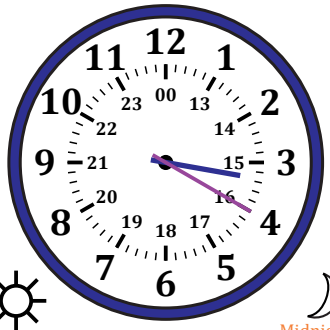

15:20

2. 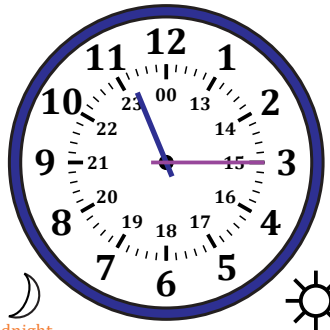

11:15

3. 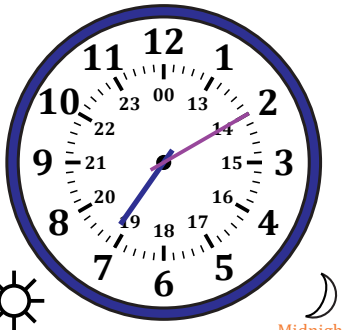

19:10

4. 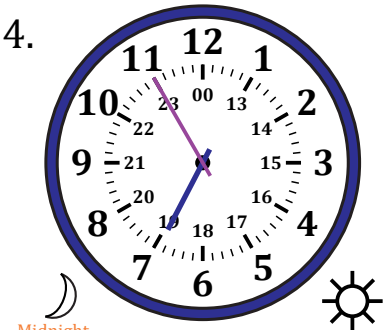

06:55

5. 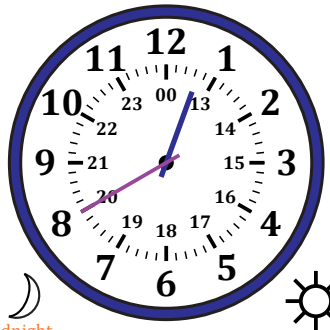

00:40

6. 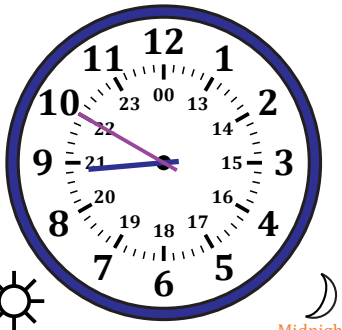

20:50

7. 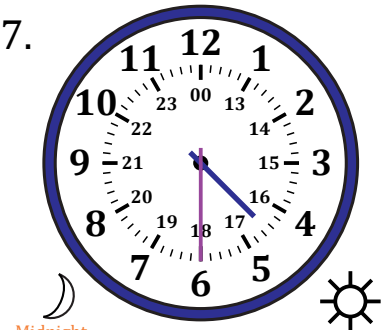

04:30

8. 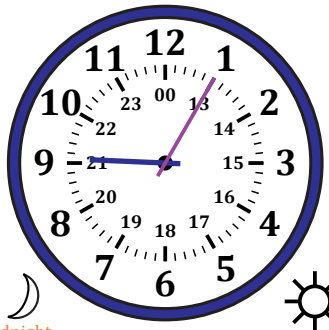

09:05

9. 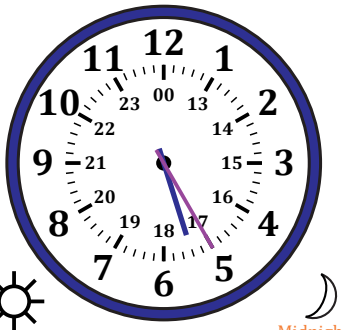

17:25

10. 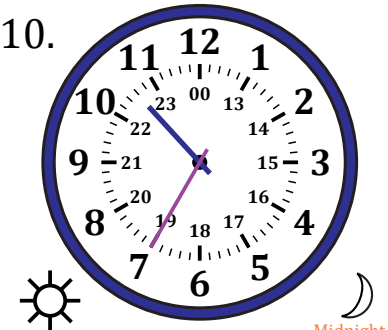

22:35

11. 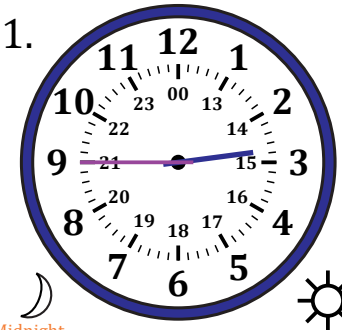

02:45

12. 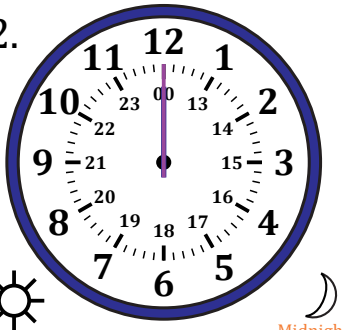

12:00

Sketching Time on Analog Clocks (B)

Name: _____ Date: _____

Sketch each time on the clock face above it.

1. 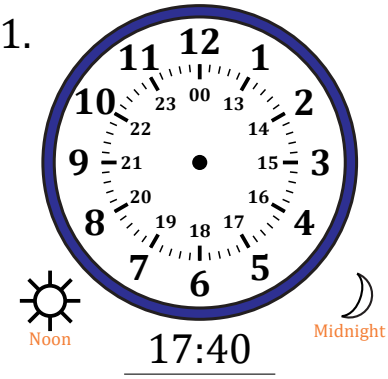

17:40

2. 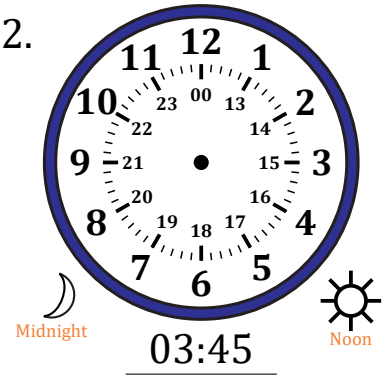

03:45

3. 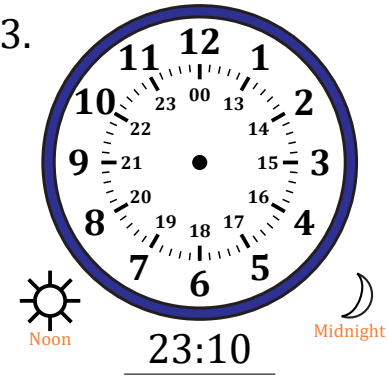

23:10

4. 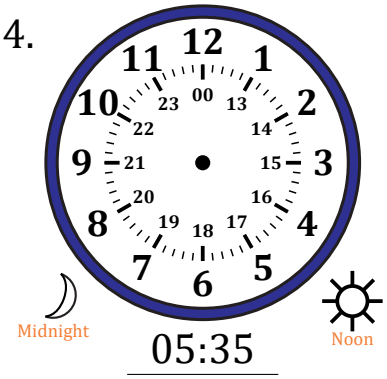

05:35

5. 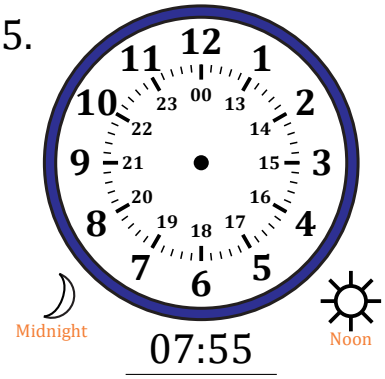

07:55

6. 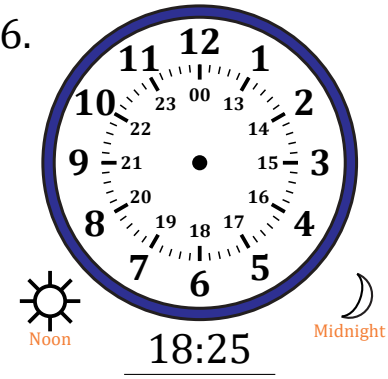

18:25

7. 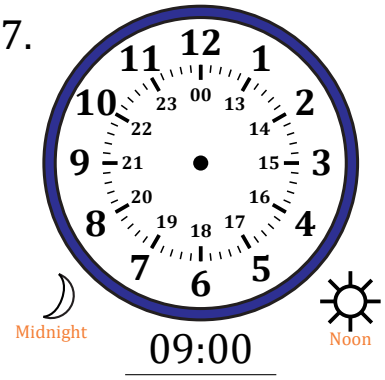

09:00

8. 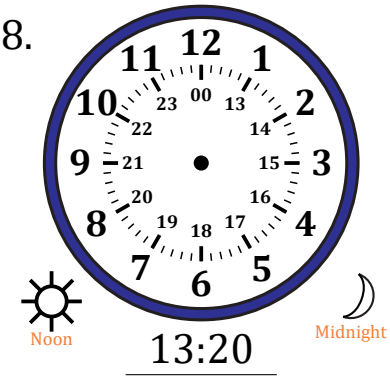

13:20

9. 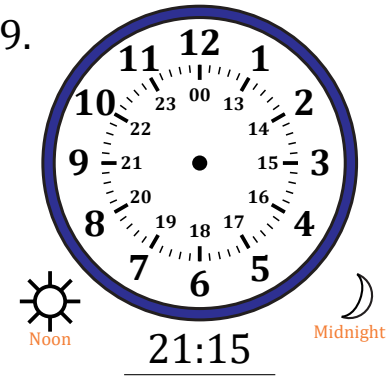

21:15

10. 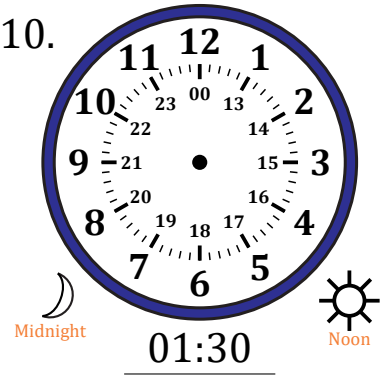

01:30

11. 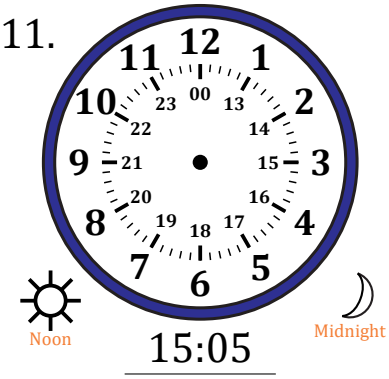

15:05

12. 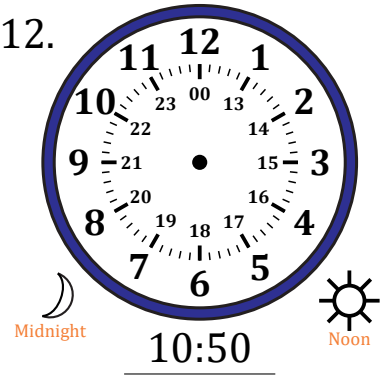

10:50

Sketching Time on Analog Clocks (B) Answers

Name: _____ Date: _____

Sketch each time on the clock face above it.

1. 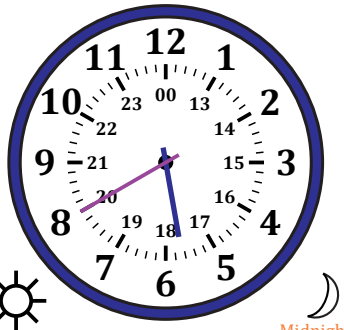

17:40

2. 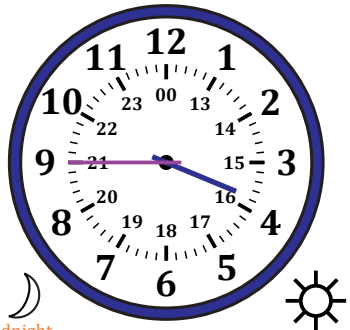

03:45

3. 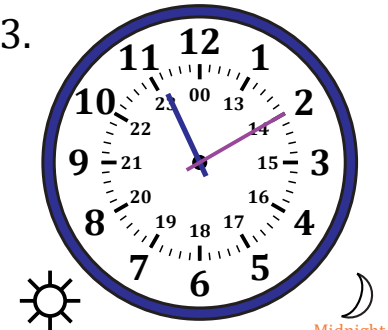

23:10

4. 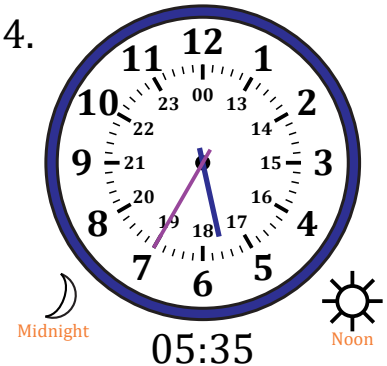

05:35

5. 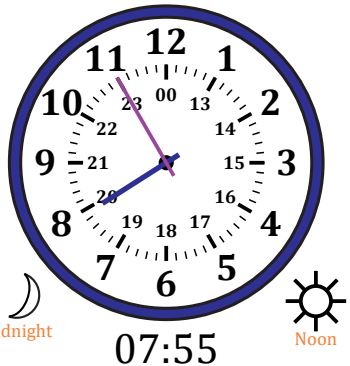

07:55

6. 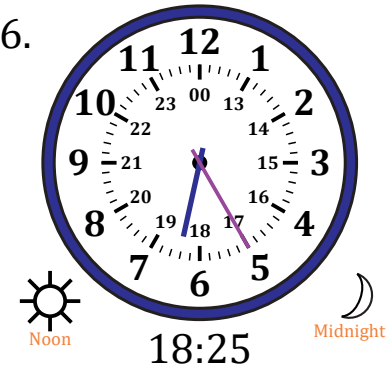

18:25

7. 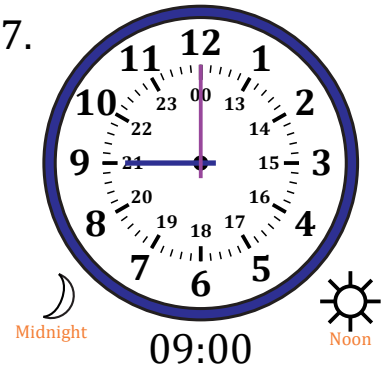

09:00

8. 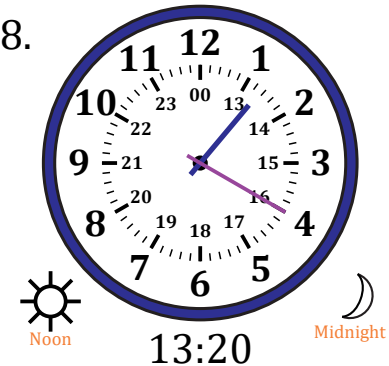

13:20

9. 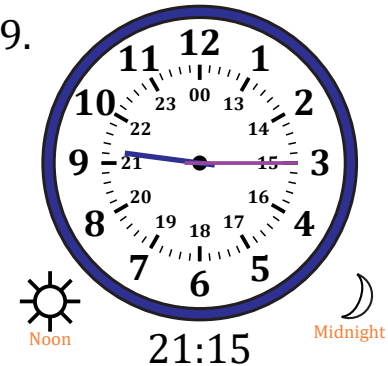

21:15

10. 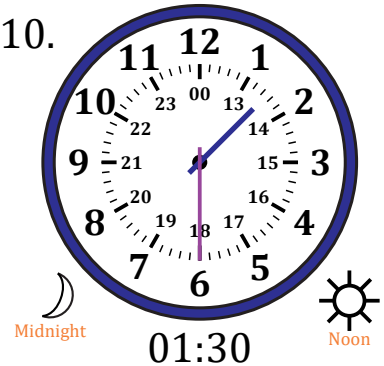

01:30

11. 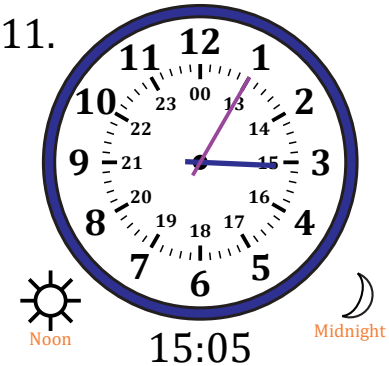

15:05

12. 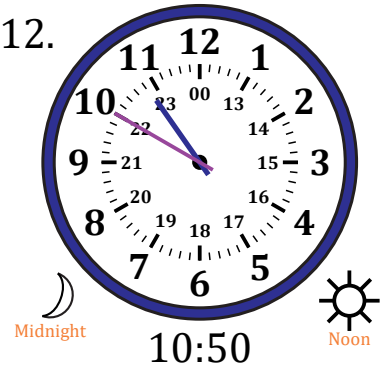

10:50

Sketching Time on Analog Clocks (C)

Name: _____ Date: _____

Sketch each time on the clock face above it.

1. 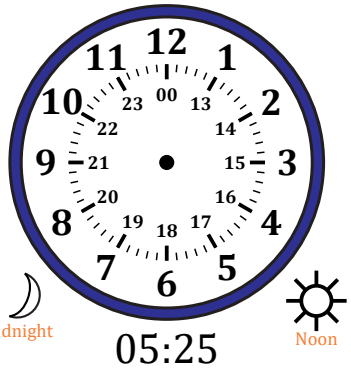

05:25

2. 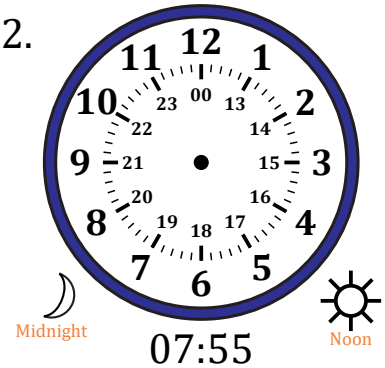

07:55

3. 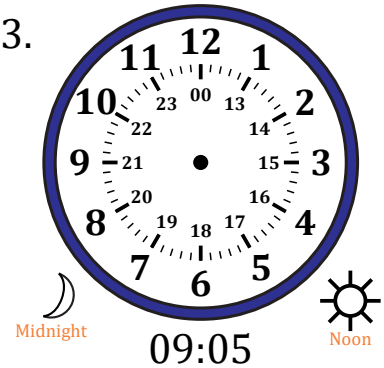

09:05

4. 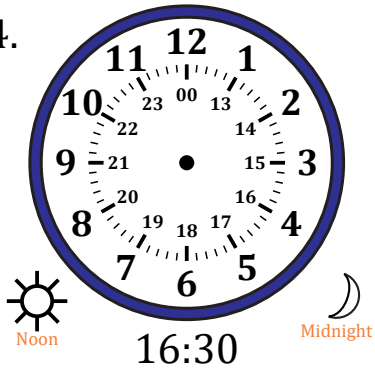

16:30

5. 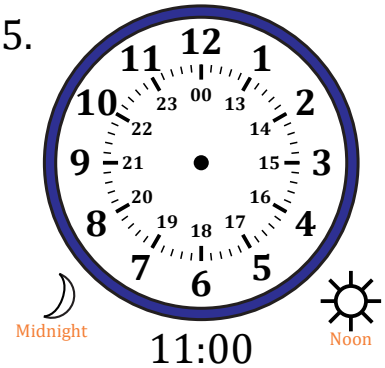

11:00

6. 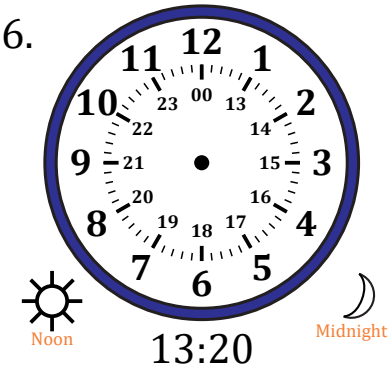

13:20

7. 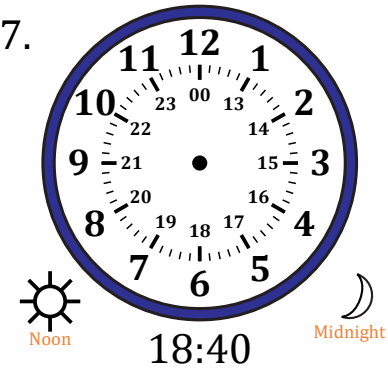

18:40

8. 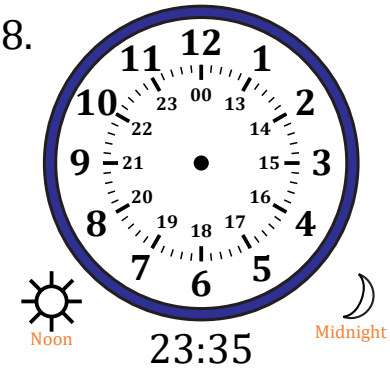

23:35

9. 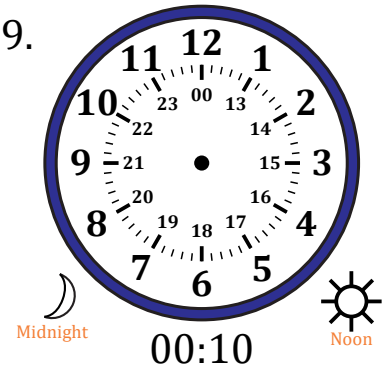

00:10

10. 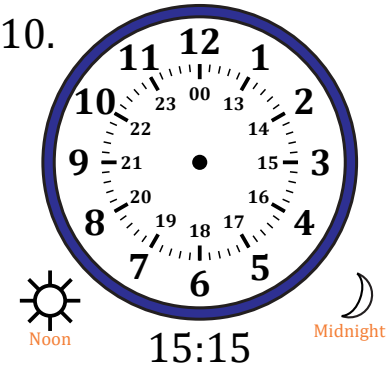

15:15

11. 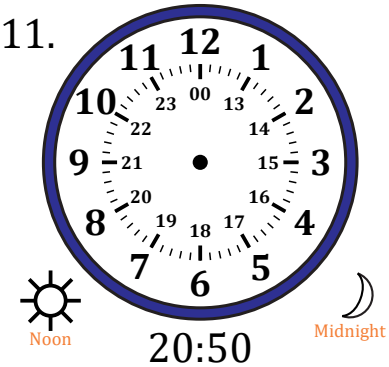

20:50

12. 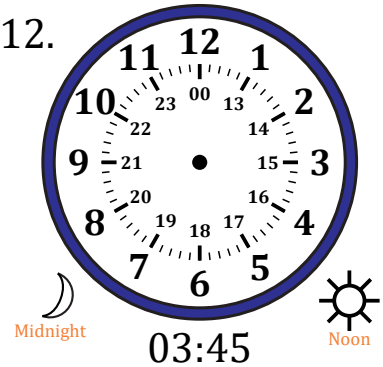

03:45

Sketching Time on Analog Clocks (C) Answers

Name: _____ Date: _____

Sketch each time on the clock face above it.

1. 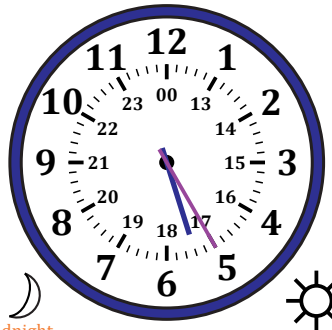

05:25

2. 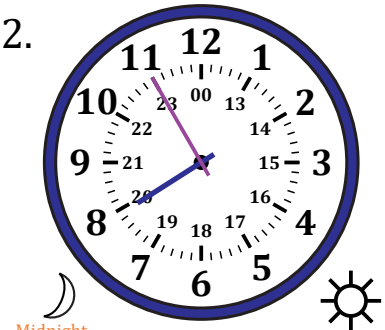

07:55

3. 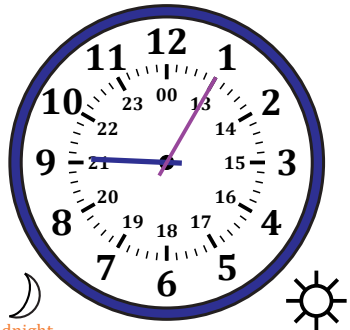

09:05

4. 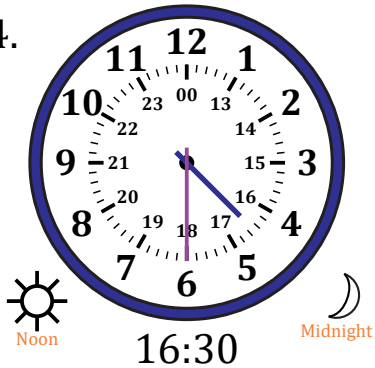

16:30

5. 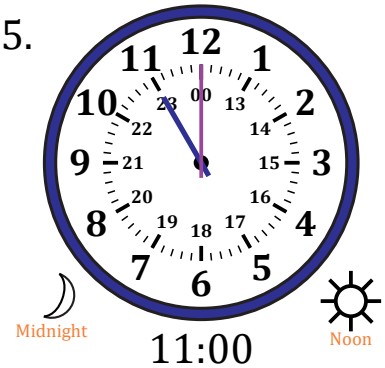

11:00

6. 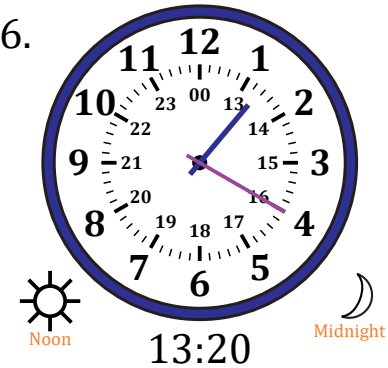

13:20

7. 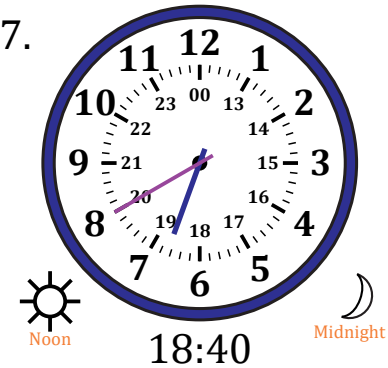

18:40

8. 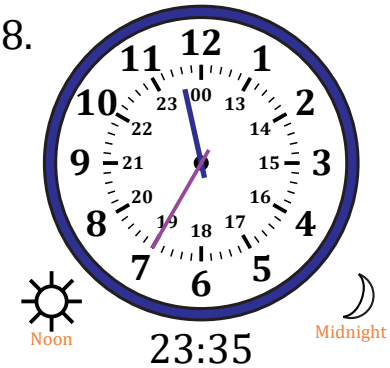

23:35

9. 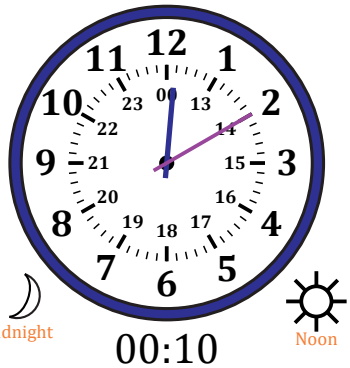

00:10

10. 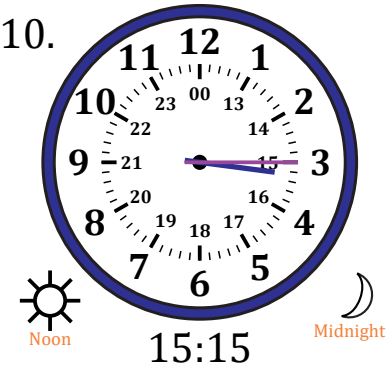

15:15

11. 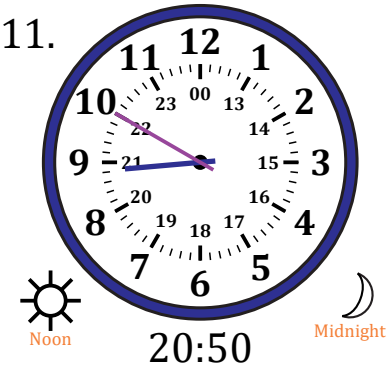

20:50

12. 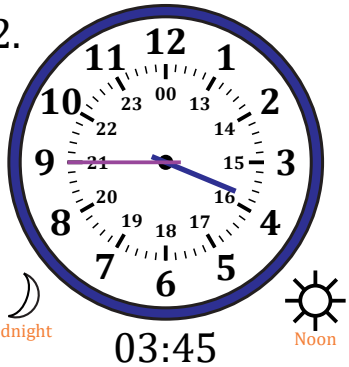

03:45

Sketching Time on Analog Clocks (D)

Name: _____ Date: _____

Sketch each time on the clock face above it.

1. 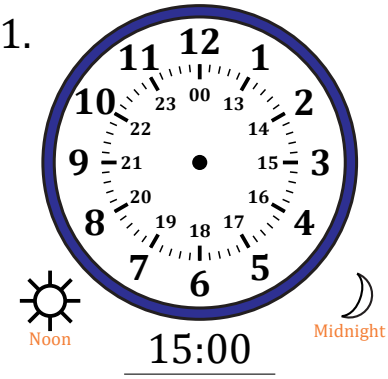

15:00

2. 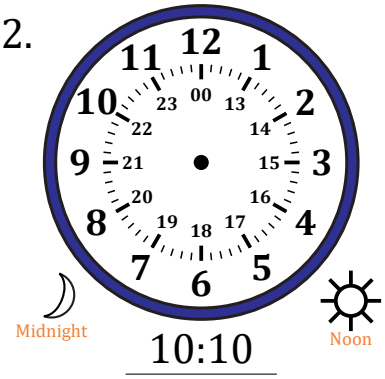

10:10

3. 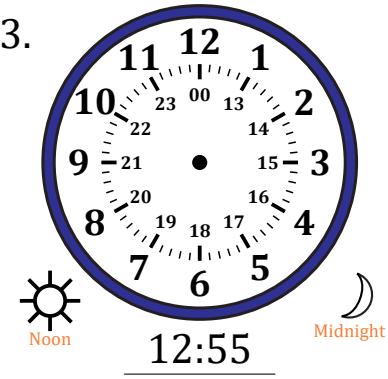

12:55

4. 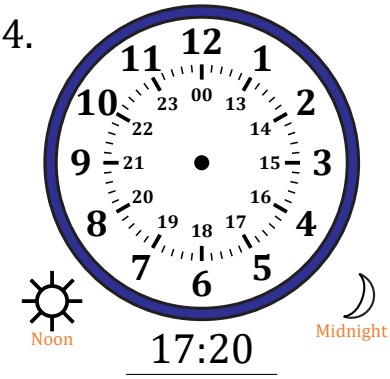

17:20

5. 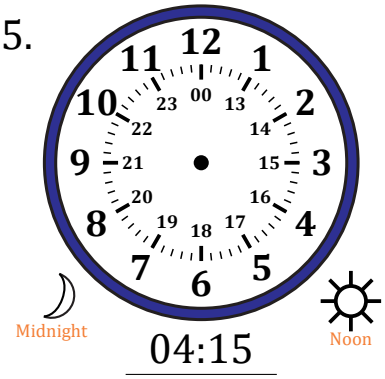

04:15

6. 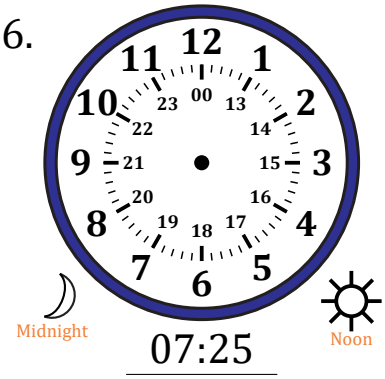

07:25

7. 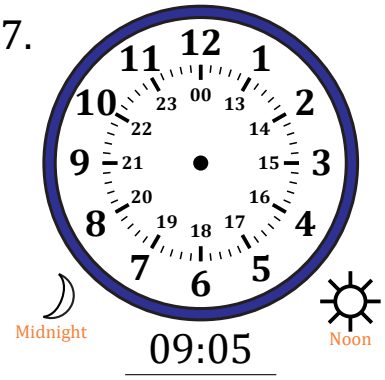

09:05

8. 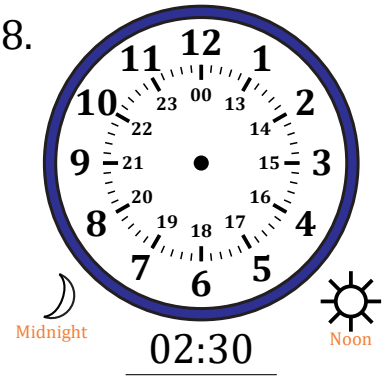

02:30

9. 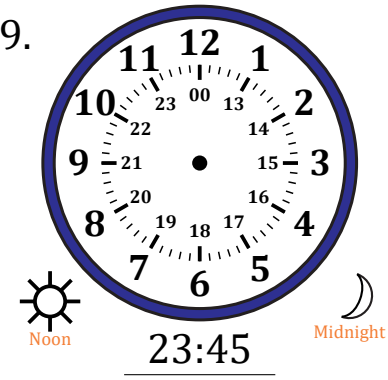

23:45

10. 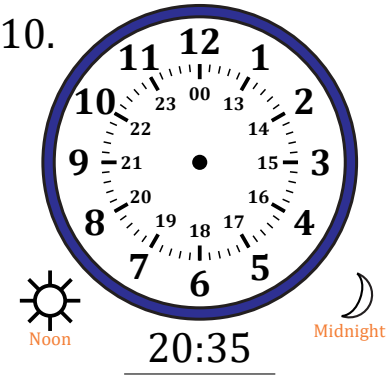

20:35

11. 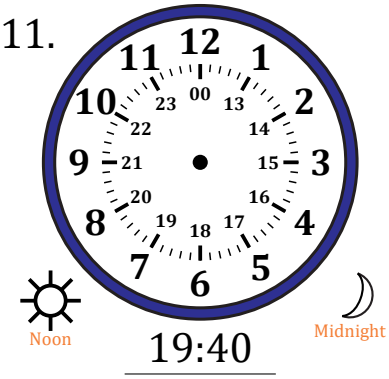

19:40

12. 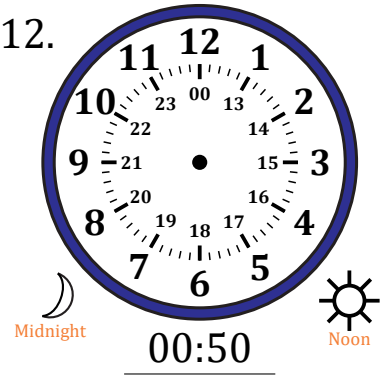

00:50

Sketching Time on Analog Clocks (D) Answers

Name: _____ Date: _____

Sketch each time on the clock face above it.

1. 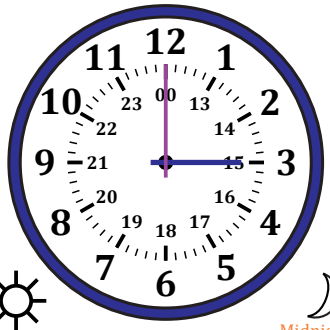

15:00

2. 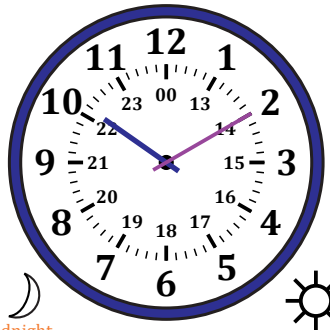

10:10

3. 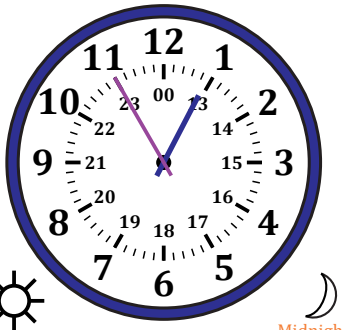

12:55

4. 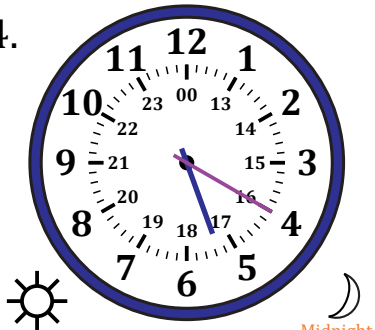

17:20

5. 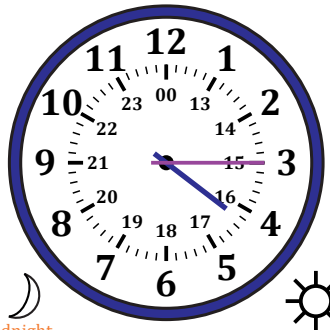

04:15

6. 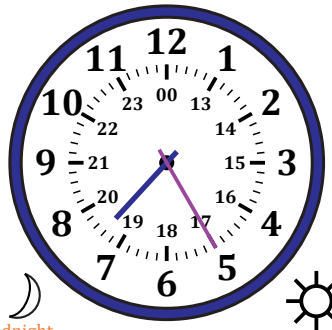

07:25

7. 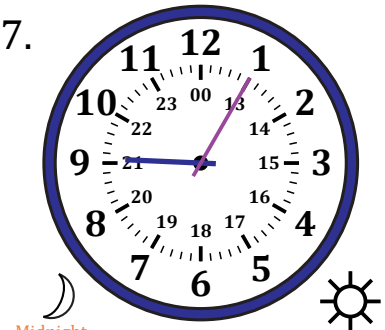

09:05

8. 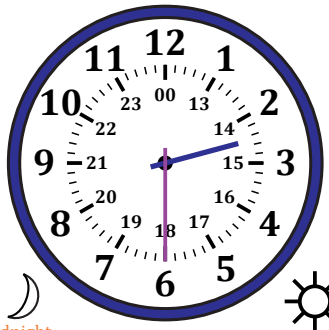

02:30

9. 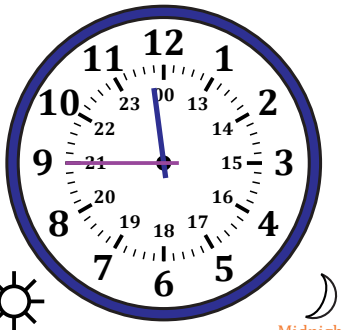

23:45

10. 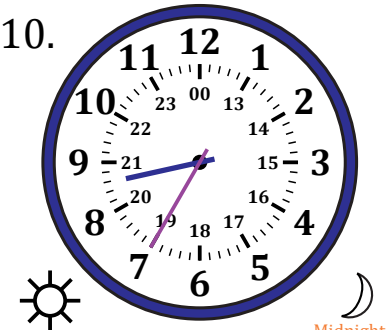

20:35

11. 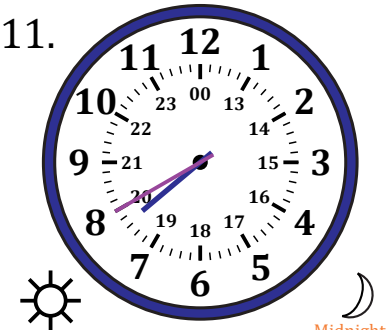

19:40

12. 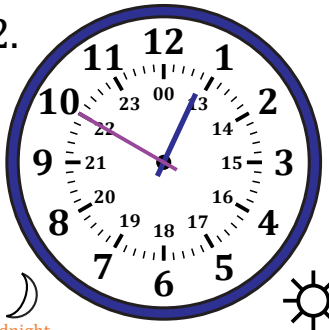

00:50

Sketching Time on Analog Clocks (E)

Name: _____ Date: _____

Sketch each time on the clock face above it.

1. 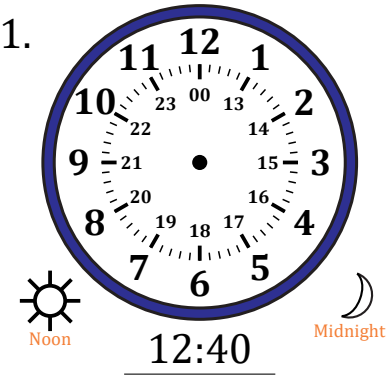

12:40

2. 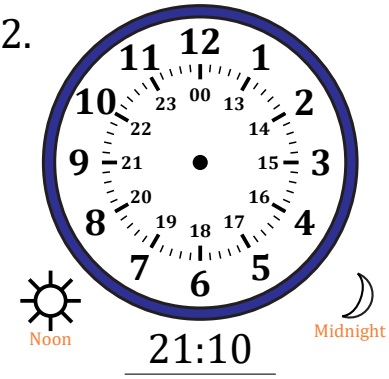

21:10

3. 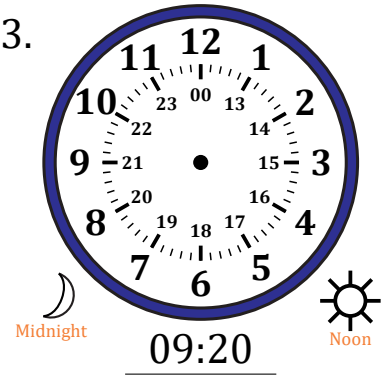

09:20

4. 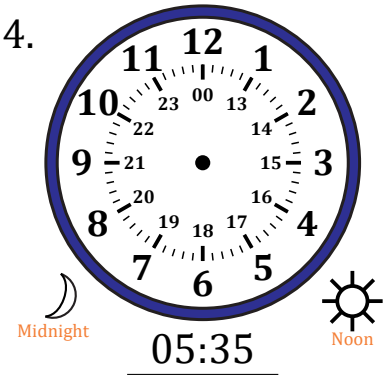

05:35

5. 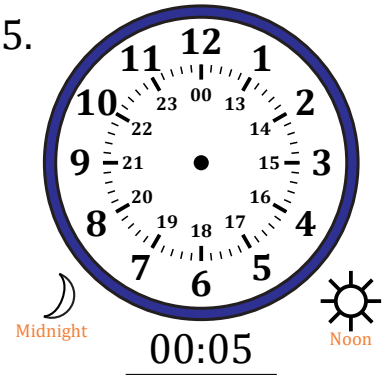

00:05

6. 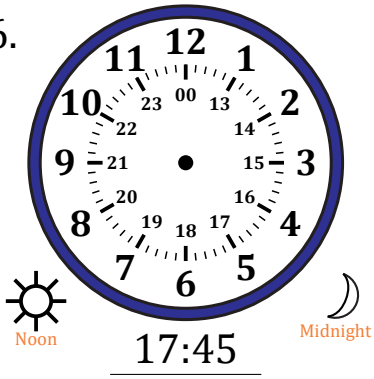

17:45

7. 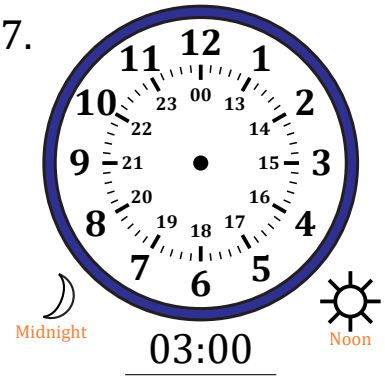

03:00

8. 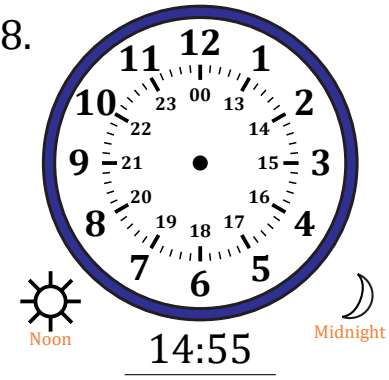

14:55

9. 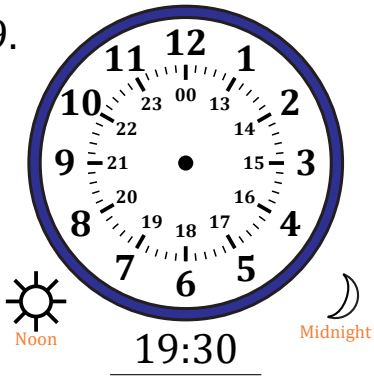

19:30

10. 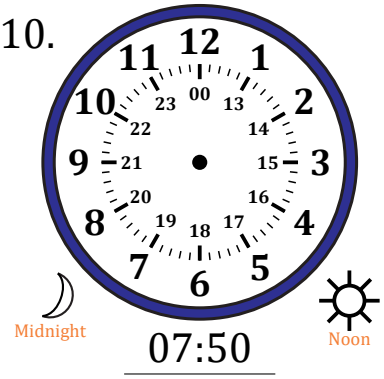

07:50

11. 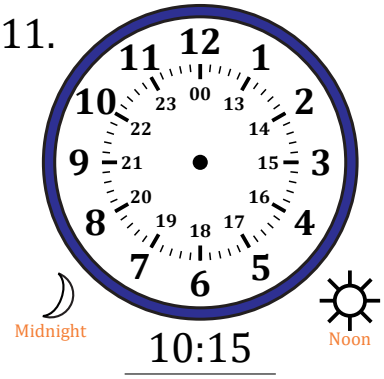

10:15

12. 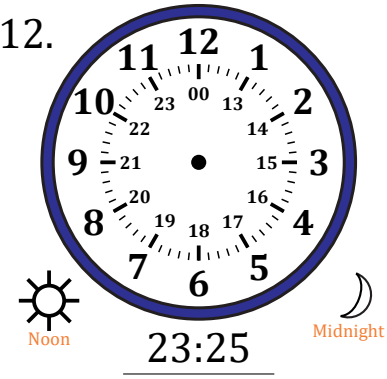

23:25

Sketching Time on Analog Clocks (E) Answers

Name: _____ Date: _____

Sketch each time on the clock face above it.

1.
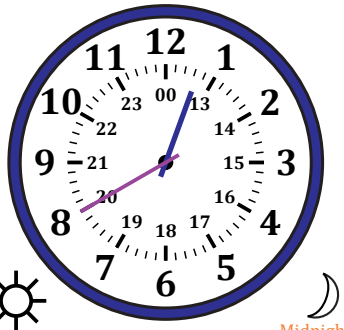

12:40

2.
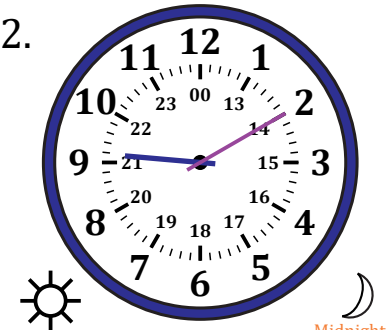

21:10

3.
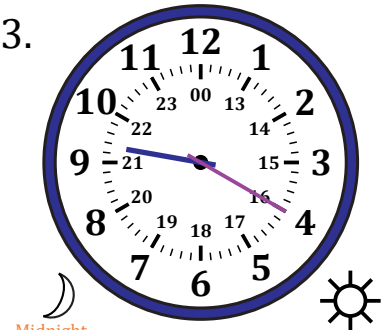

09:20

4.
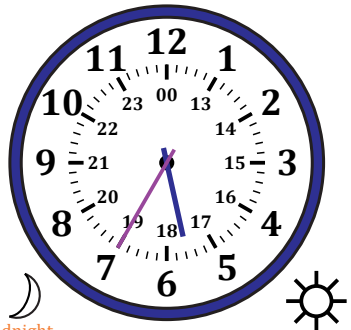

05:35

5.
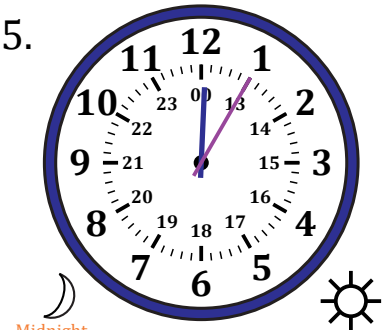

00:05

6.
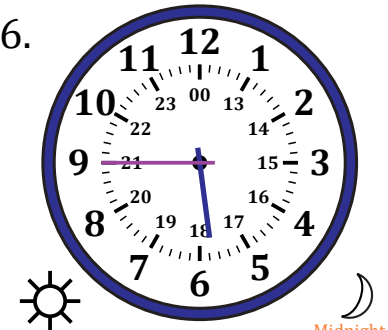

17:45

7.
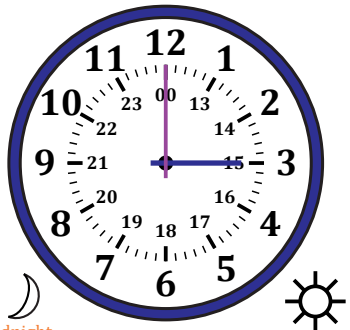

03:00

8.
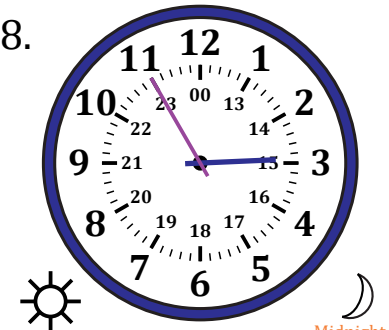

14:55

9.
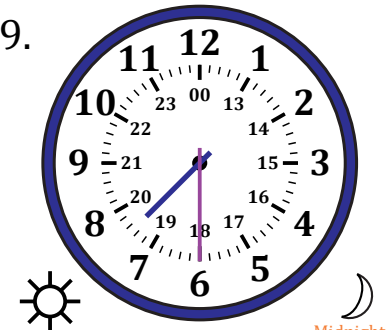

19:30

10.
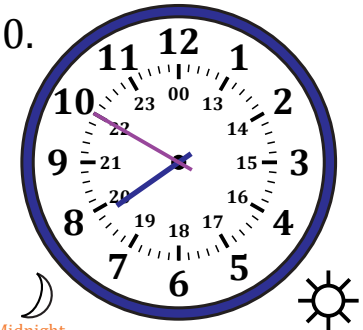

07:50

11.
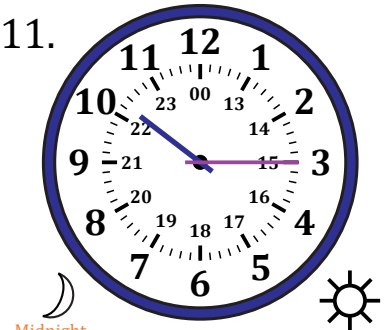

10:15

12.
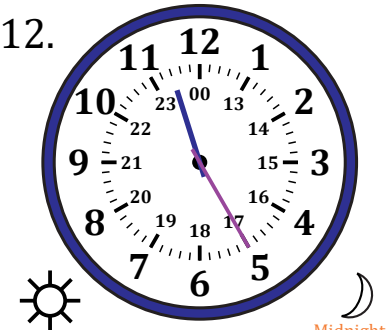

23:25

Sketching Time on Analog Clocks (F)

Name: _____ Date: _____

Sketch each time on the clock face above it.

1. 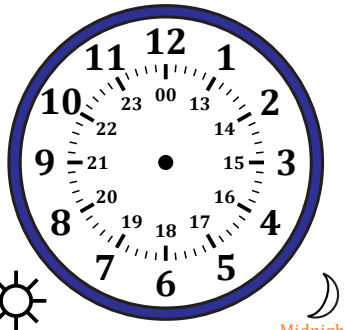

21:20

2. 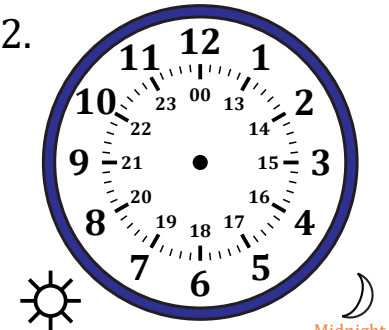

22:35

3. 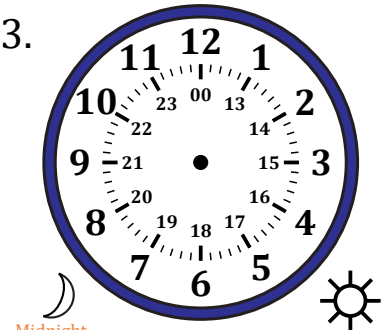

04:30

4. 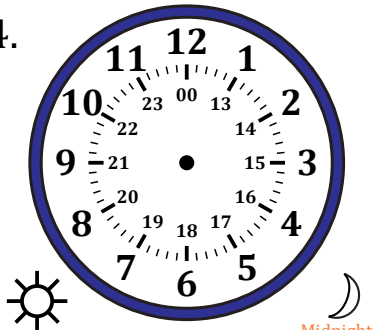

19:40

5. 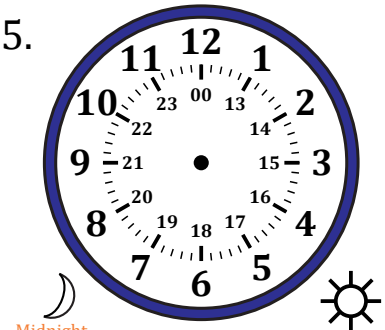

09:55

6. 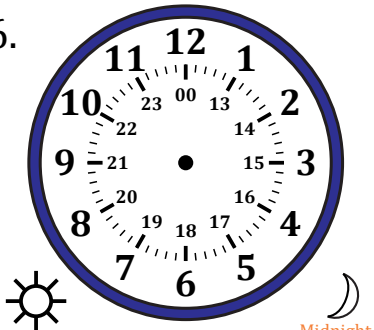

13:10

7. 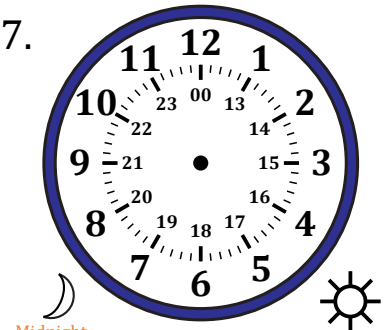

00:05

8. 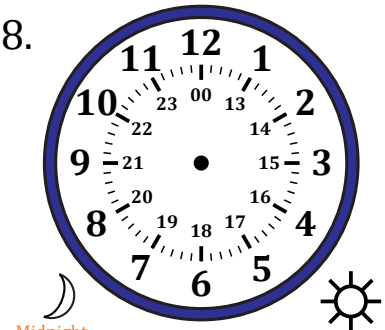

06:15

9. 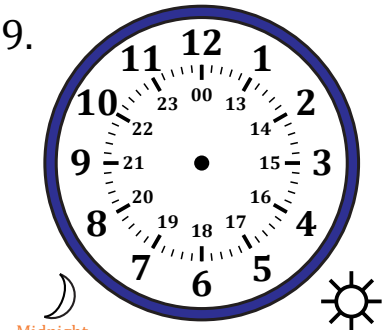

10:25

10. 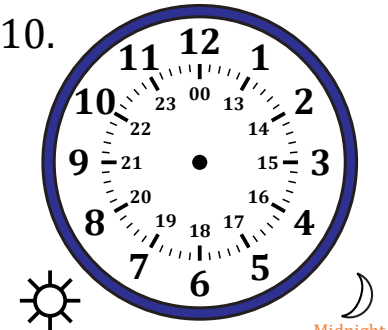

17:00

11. 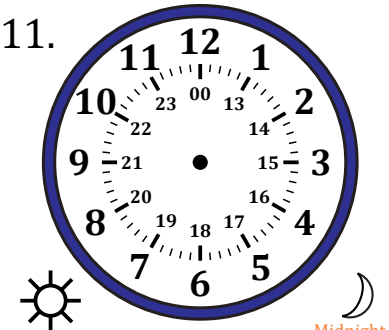

14:45

12. 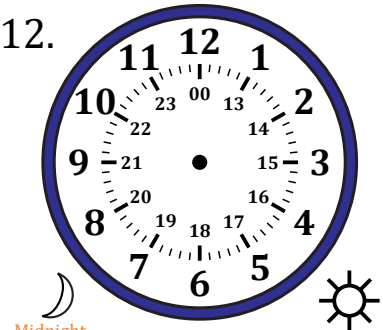

03:50

Sketching Time on Analog Clocks (F) Answers

Name: _____ Date: _____

Sketch each time on the clock face above it.

1. 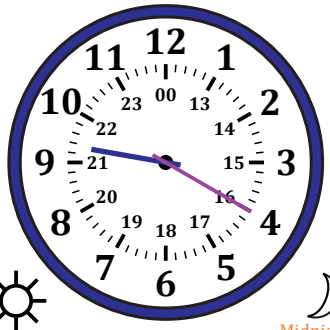

21:20

2. 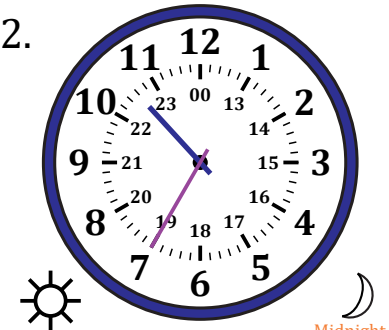

22:35

3. 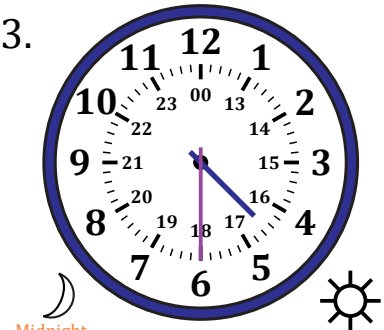

04:30

4. 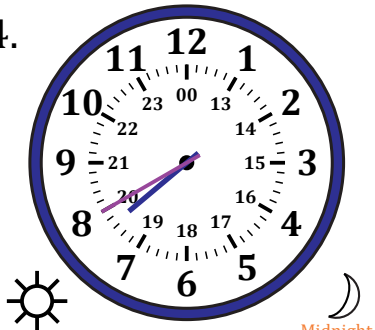

19:40

5. 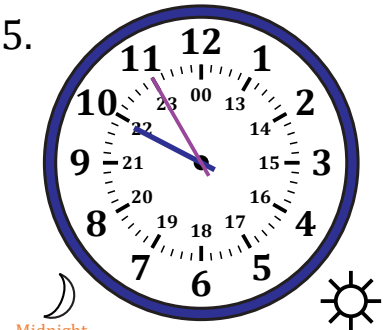

09:55

6. 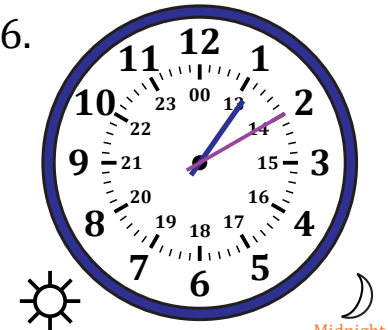

13:10

7. 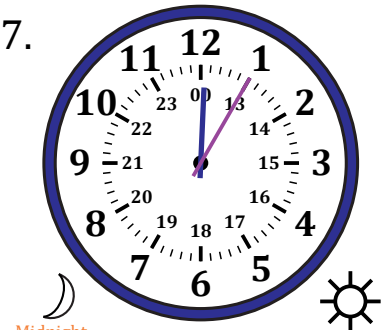

00:05

8. 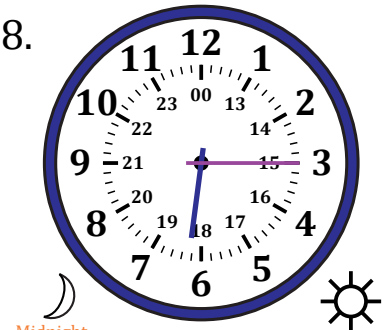

06:15

9. 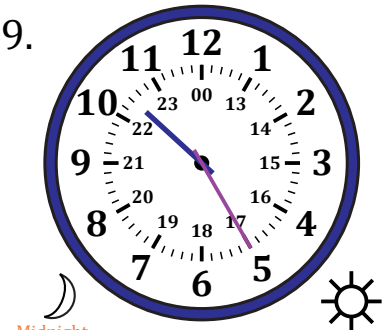

10:25

10. 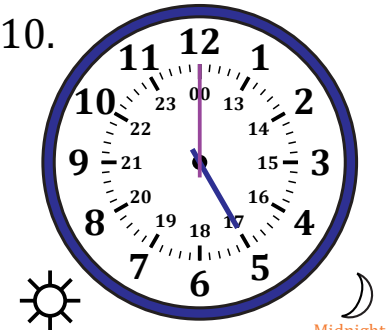

17:00

11. 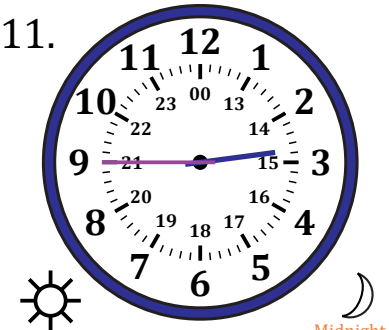

14:45

12. 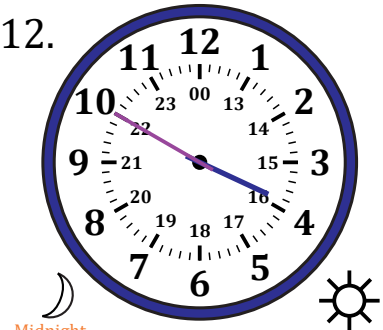

03:50

Sketching Time on Analog Clocks (G)

Name: _____ Date: _____

Sketch each time on the clock face above it.

1. 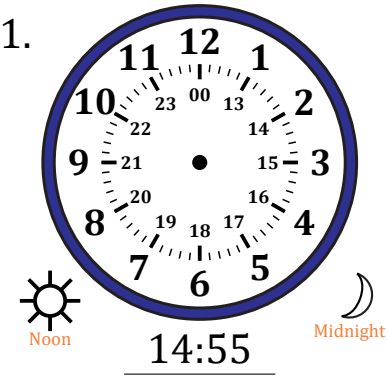

14:55

2. 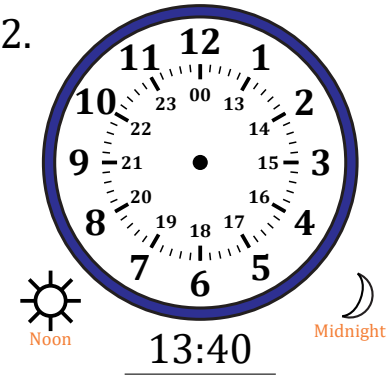

13:40

3. 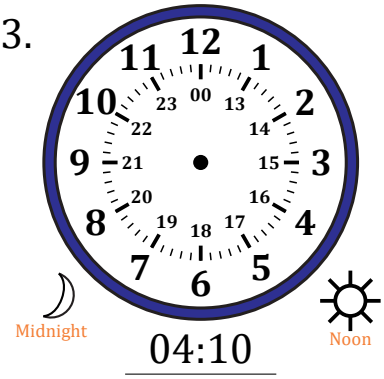

04:10

4. 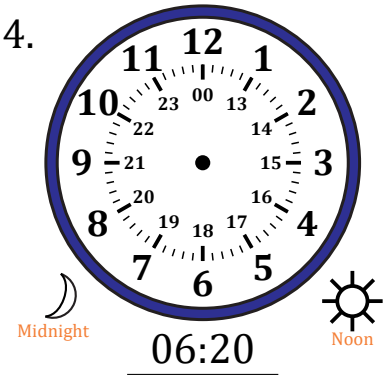

06:20

5. 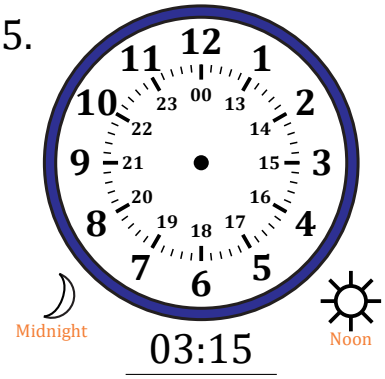

03:15

6. 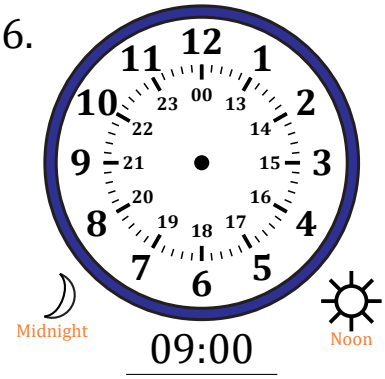

09:00

7. 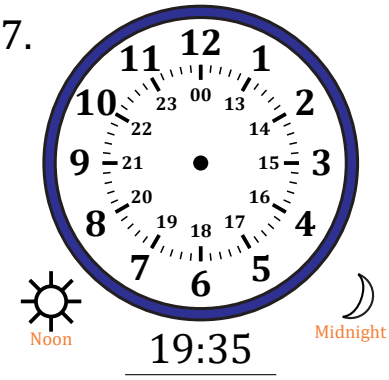

19:35

8. 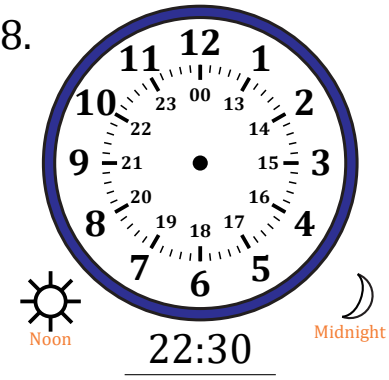

22:30

9. 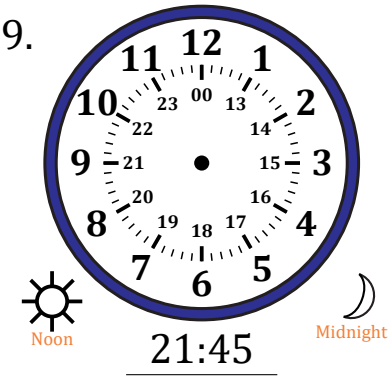

21:45

10. 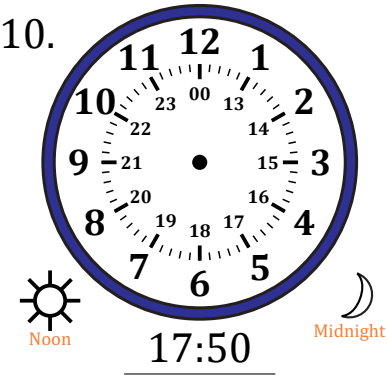

17:50

11. 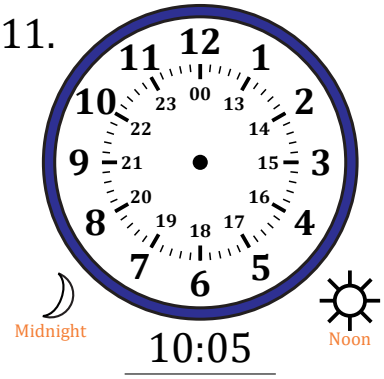

10:05

12. 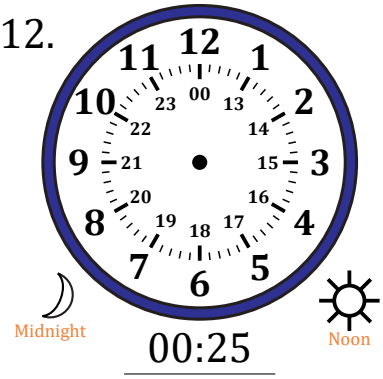

00:25

Sketching Time on Analog Clocks (G) Answers

Name: _____ Date: _____

Sketch each time on the clock face above it.

1. 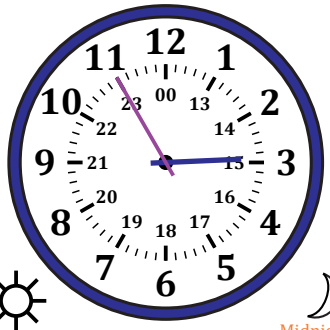

14:55

2. 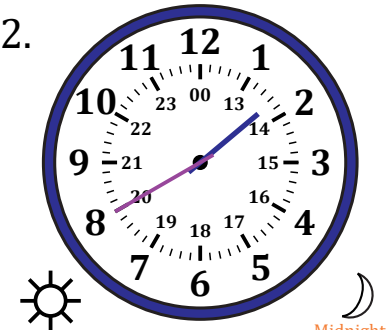

13:40

3. 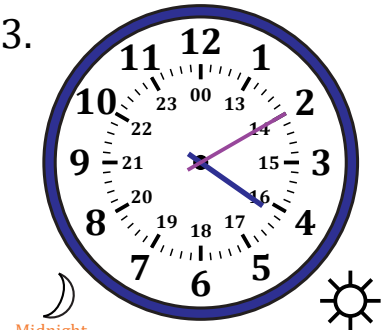

04:10

4. 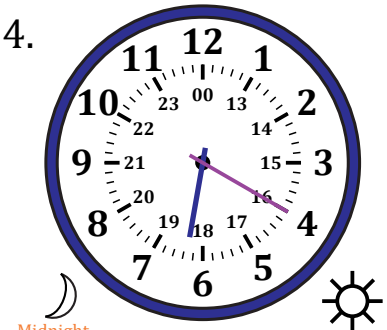

06:20

5. 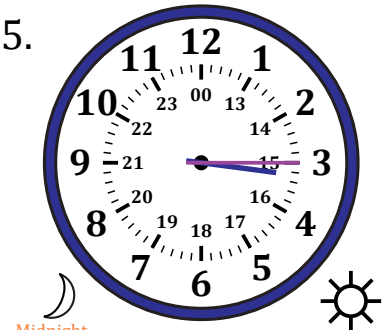

03:15

6. 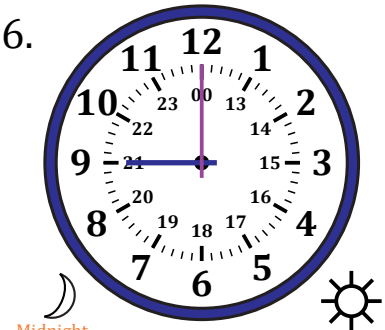

09:00

7. 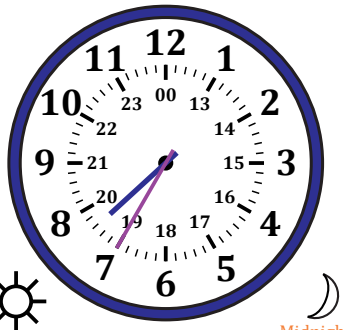

19:35

8. 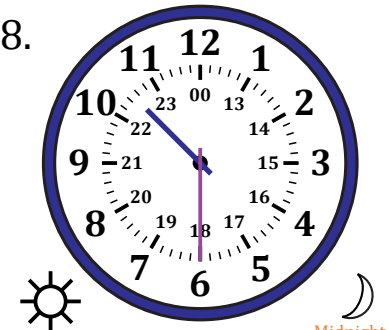

22:30

9. 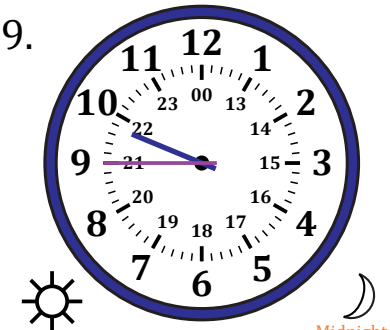

21:45

10. 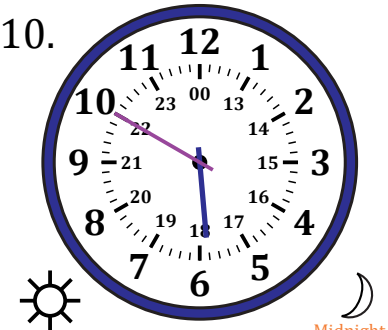

17:50

11. 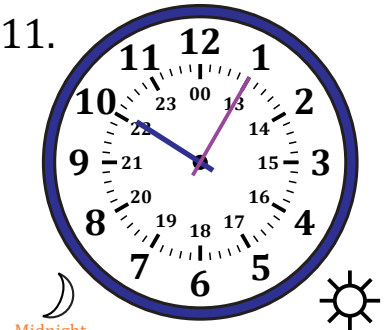

10:05

12. 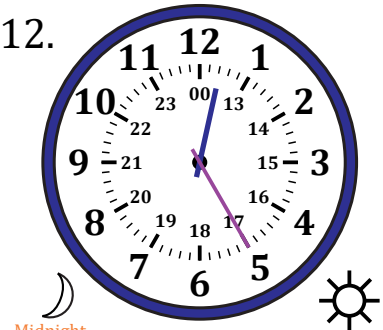

00:25

Sketching Time on Analog Clocks (H)

Name: _____ Date: _____

Sketch each time on the clock face above it.

1. 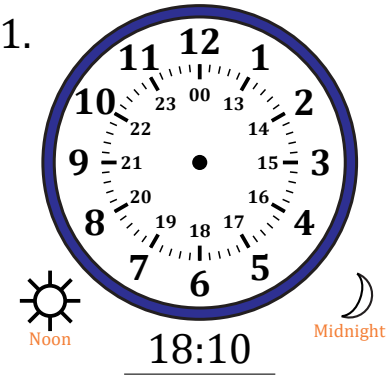

18:10

2. 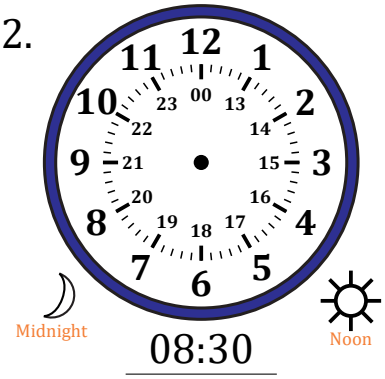

08:30

3. 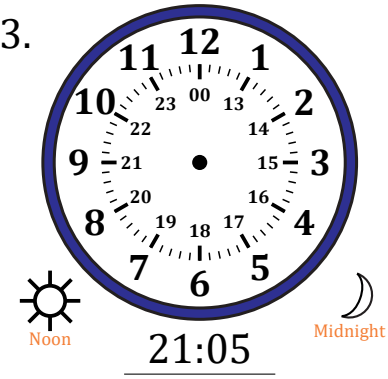

21:05

4. 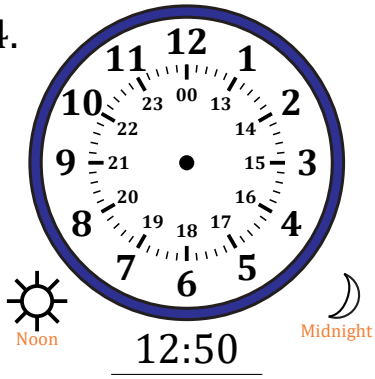

12:50

5. 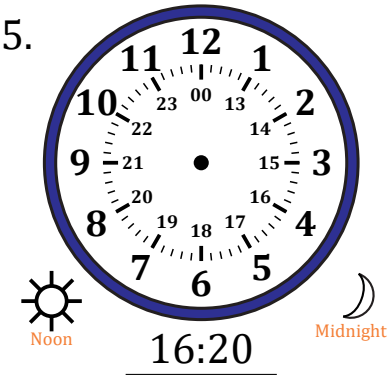

16:20

6. 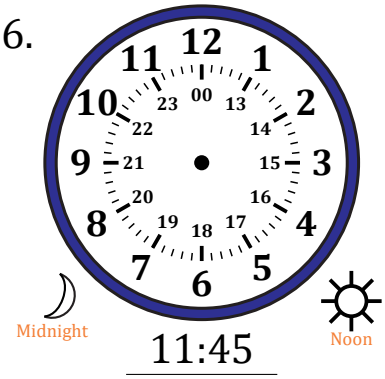

11:45

7. 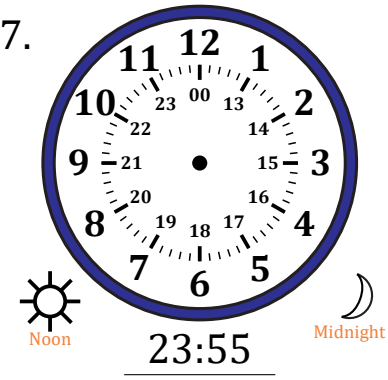

23:55

8. 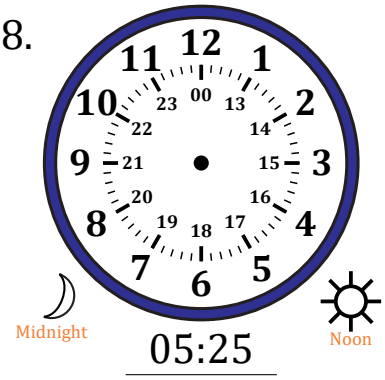

05:25

9. 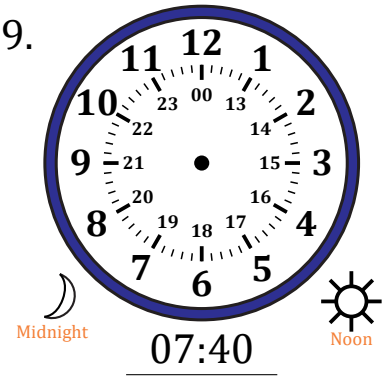

07:40

10. 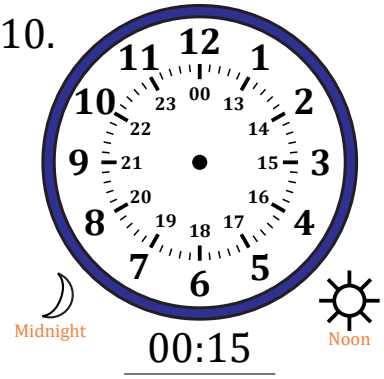

00:15

11. 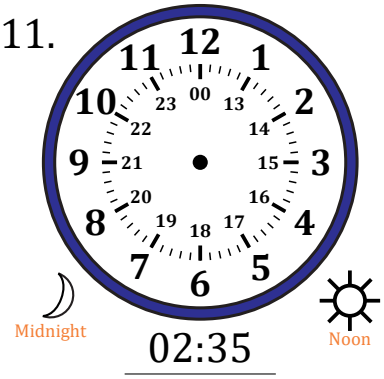

02:35

12. 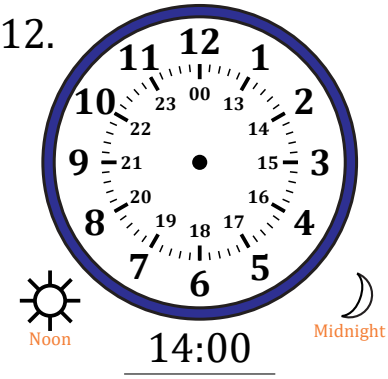

14:00

Sketching Time on Analog Clocks (H) Answers

Name: _____ Date: _____

Sketch each time on the clock face above it.

1. 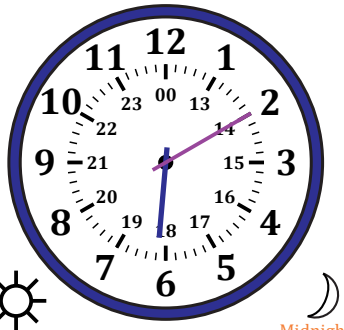

18:10

2. 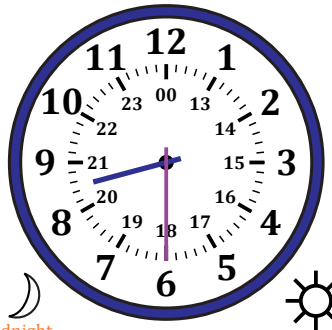

08:30

3. 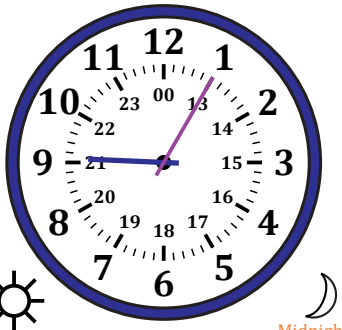

21:05

4. 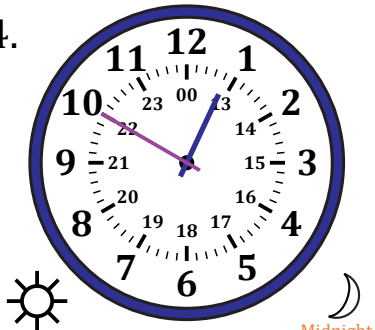

12:50

5. 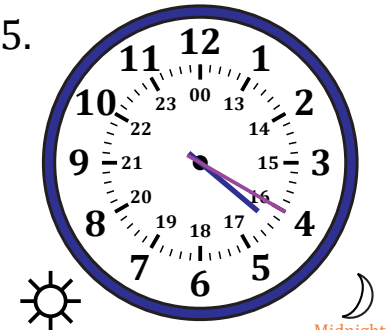

16:20

6. 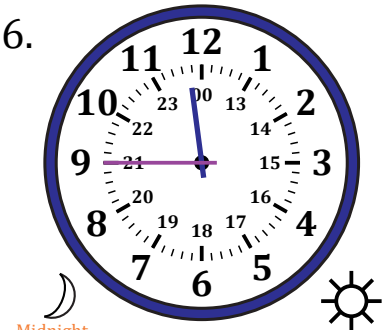

11:45

7. 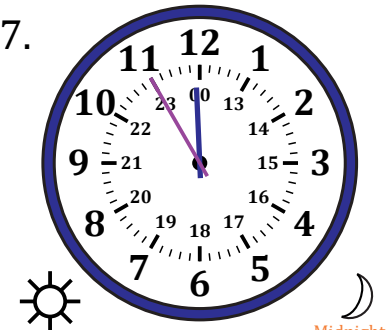

23:55

8. 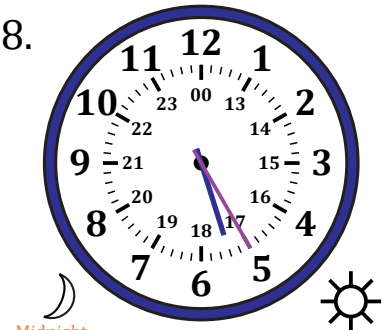

05:25

9. 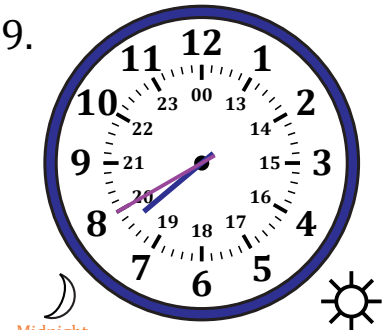

07:40

10. 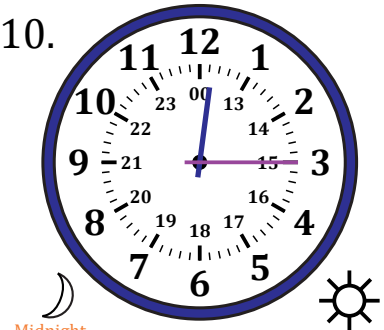

00:15

11. 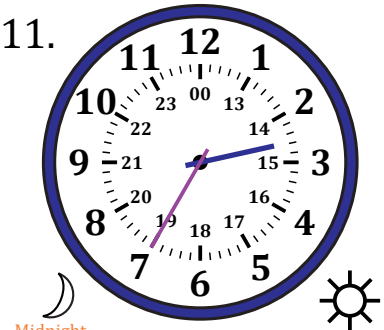

02:35

12. 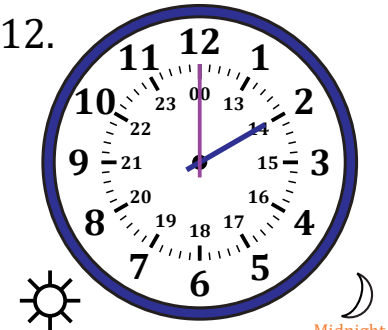

14:00

Sketching Time on Analog Clocks (I)

Name: _____ Date: _____

Sketch each time on the clock face above it.

1. 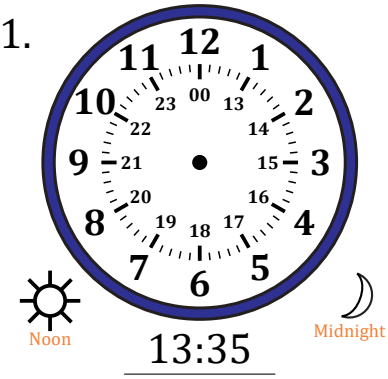

13:35

2. 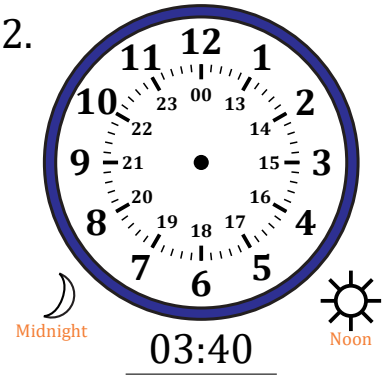

03:40

3. 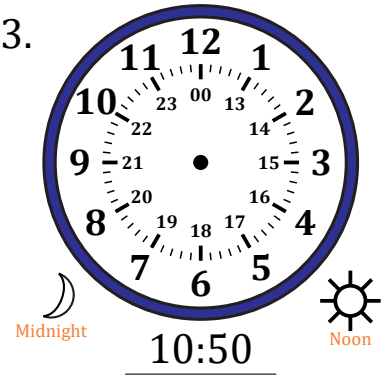

10:50

4. 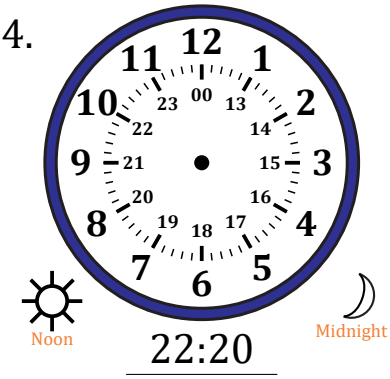

22:20

5. 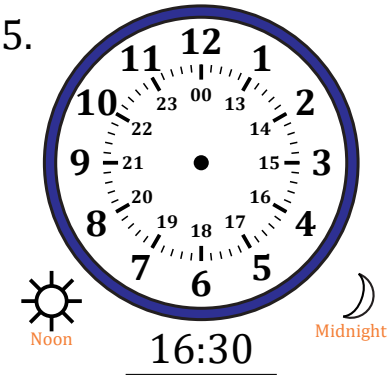

16:30

6. 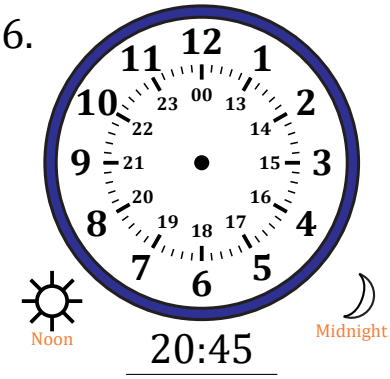

20:45

7. 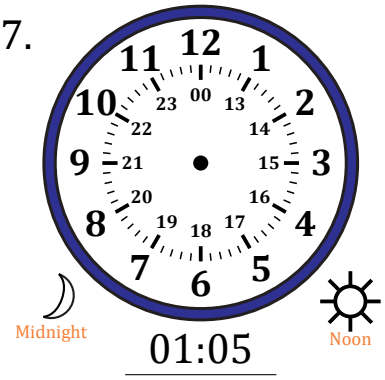

01:05

8. 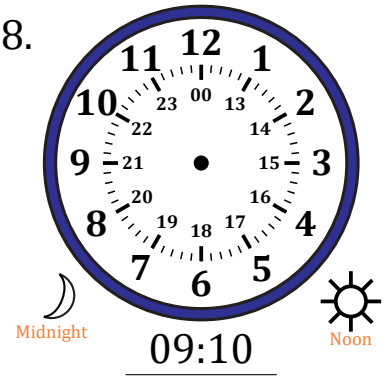

09:10

9. 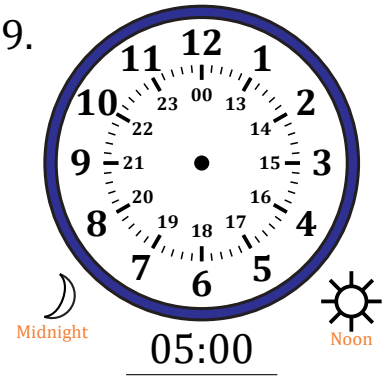

05:00

10. 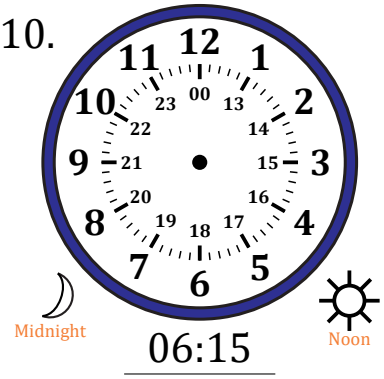

06:15

11. 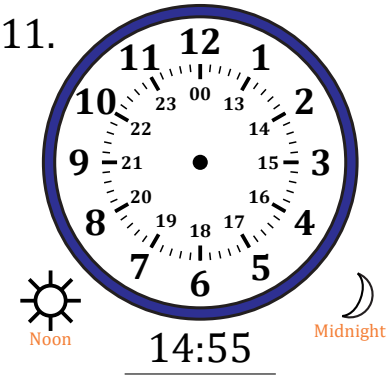

14:55

12. 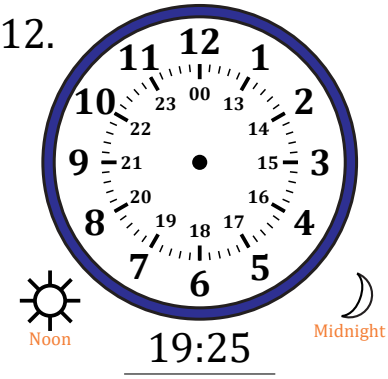

19:25

Sketching Time on Analog Clocks (I) Answers

Name: _____ Date: _____

Sketch each time on the clock face above it.

1. 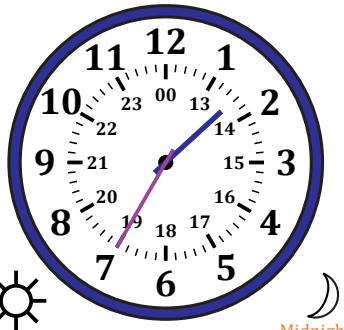

13:35

2. 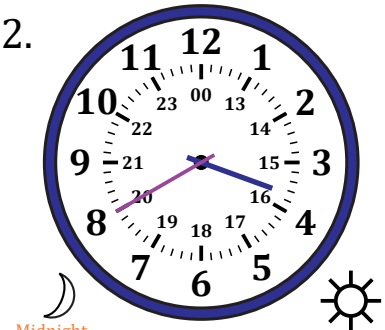

03:40

3. 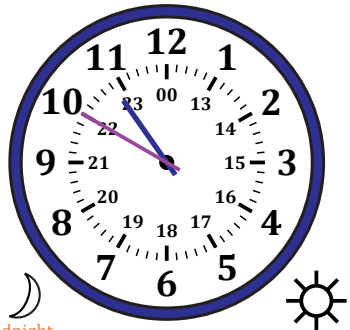

10:50

4. 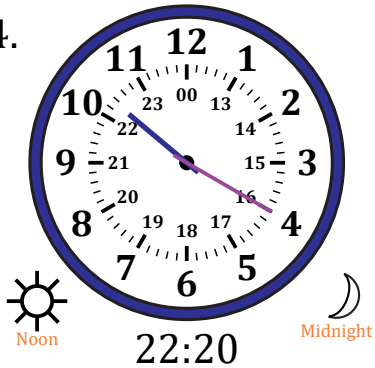

22:20

5. 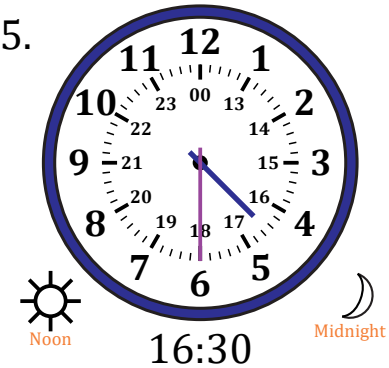

16:30

6. 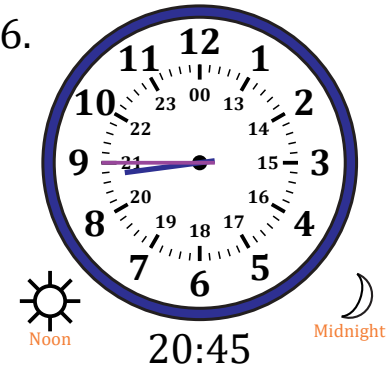

20:45

7. 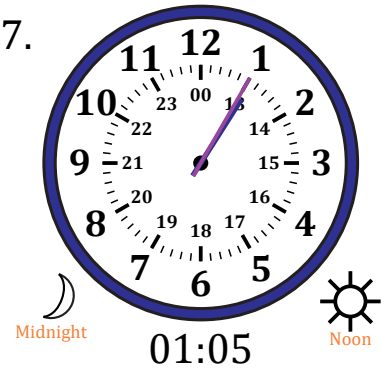

01:05

8. 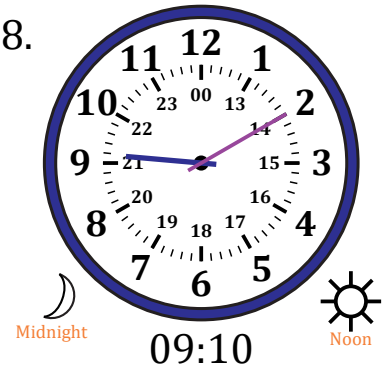

09:10

9. 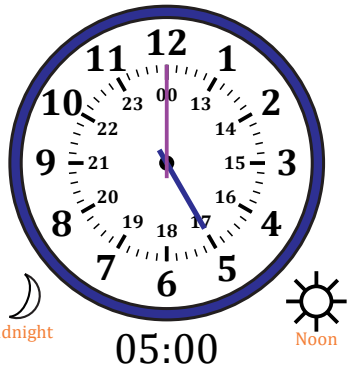

05:00

10. 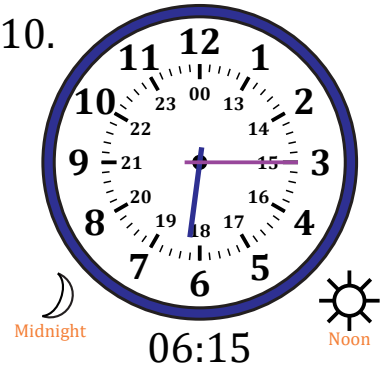

06:15

11. 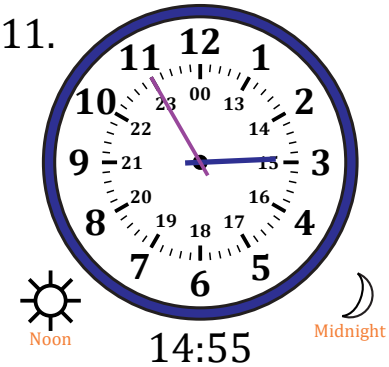

14:55

12. 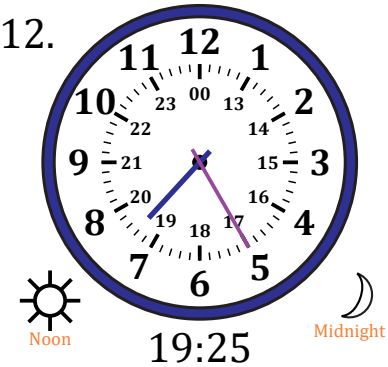

19:25

Sketching Time on Analog Clocks (J)

Name: _____ Date: _____

Sketch each time on the clock face above it.

1. 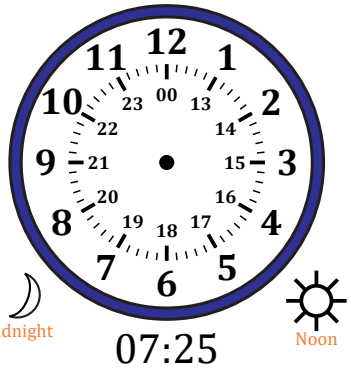

07:25

2. 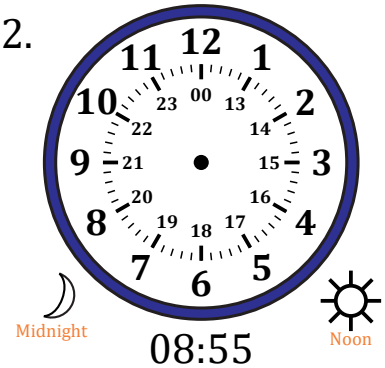

08:55

3. 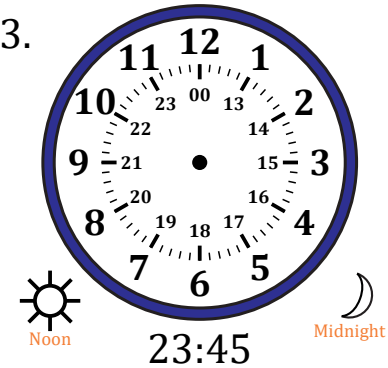

23:45

4. 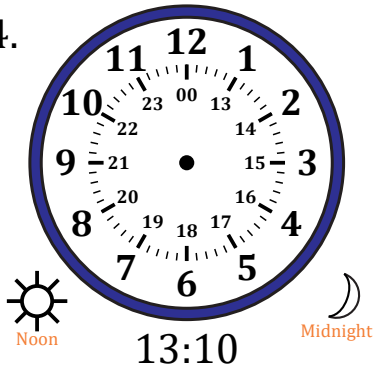

13:10

5. 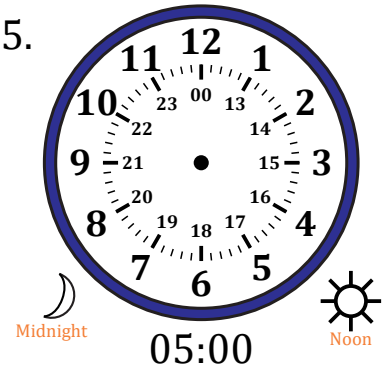

05:00

6. 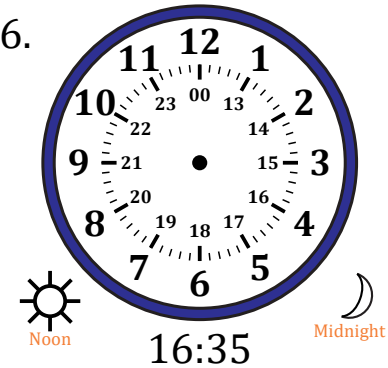

16:35

7. 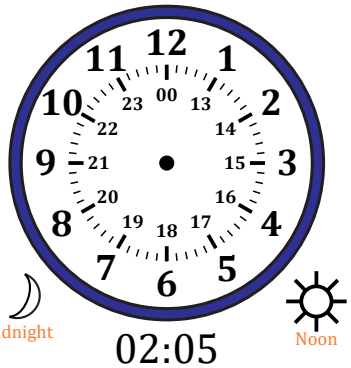

02:05

8. 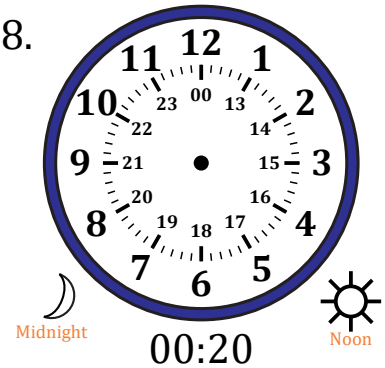

00:20

9. 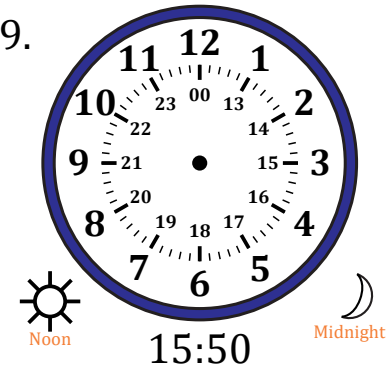

15:50

10. 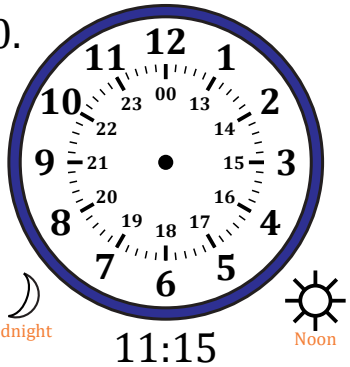

11:15

11. 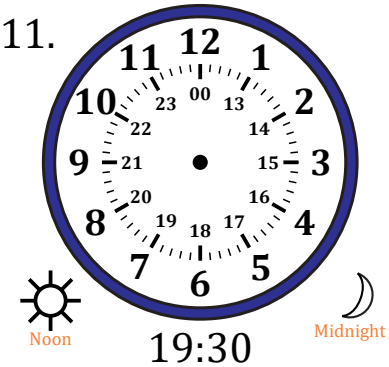

19:30

12. 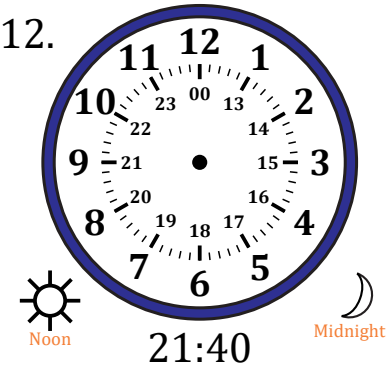

21:40

Sketching Time on Analog Clocks (J) Answers

Name: _____ Date: _____

Sketch each time on the clock face above it.

1. 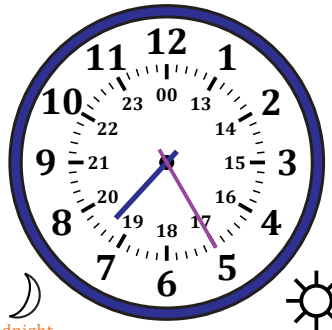

07:25

2. 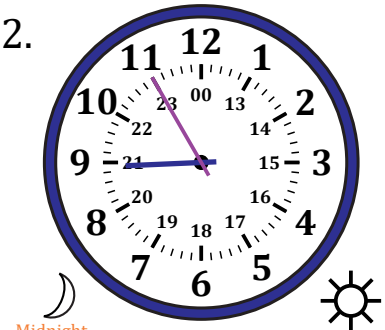

08:55

3. 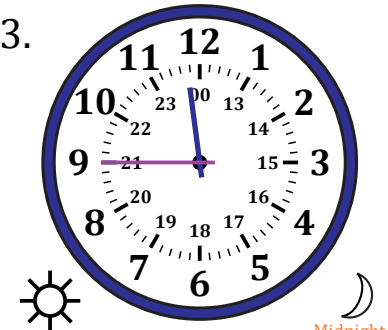

23:45

4. 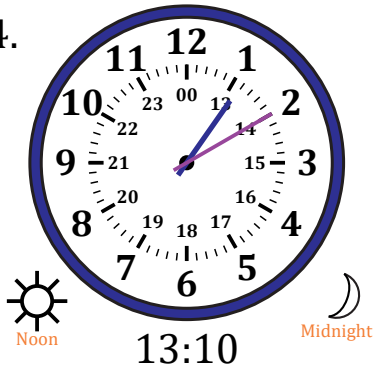

13:10

5. 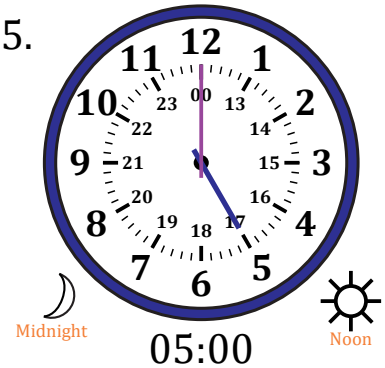

05:00

6. 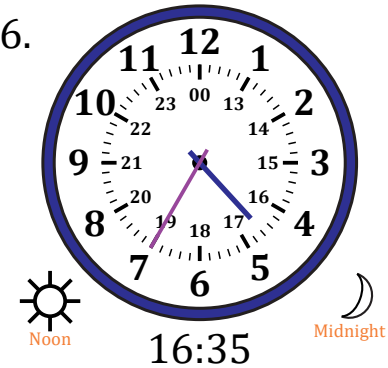

16:35

7. 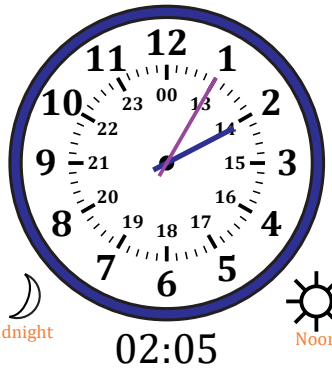

02:05

8. 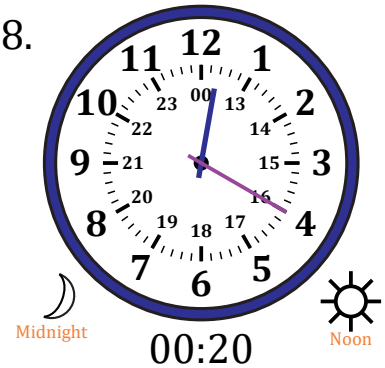

00:20

9. 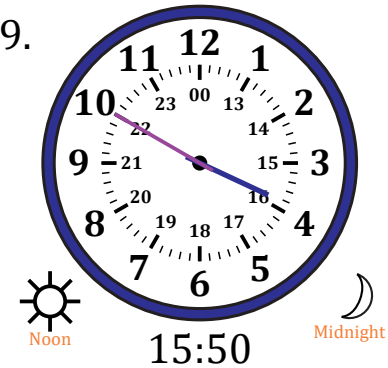

15:50

10. 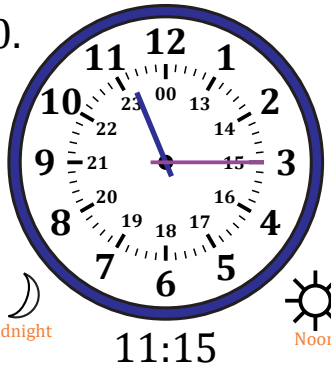

11:15

11. 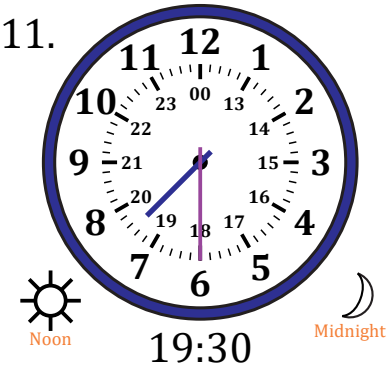

19:30

12. 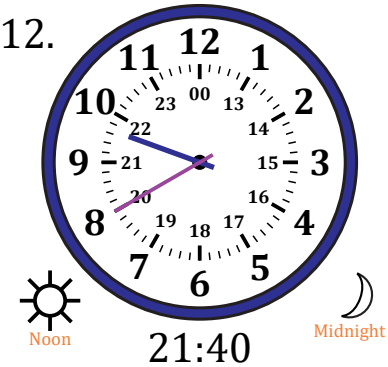

21:40