Sketching Time on Analog Clocks (D)

Name: _____ Date: _____

Sketch each time on the clock face above it.

1. 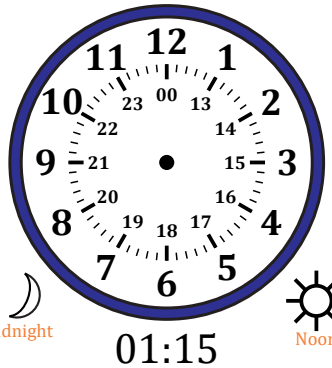

01:15

2. 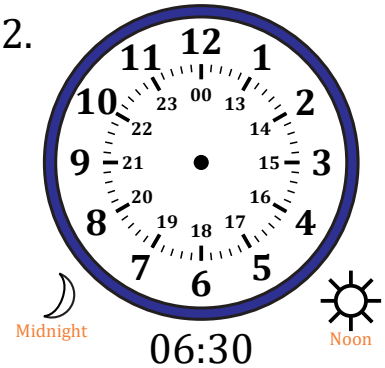

06:30

3. 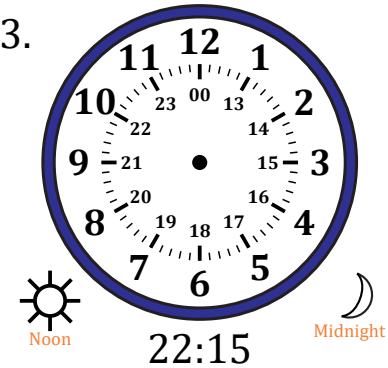

22:15

4. 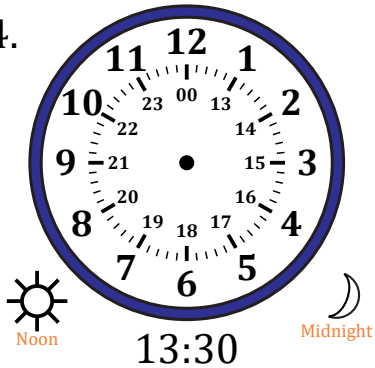

13:30

5. 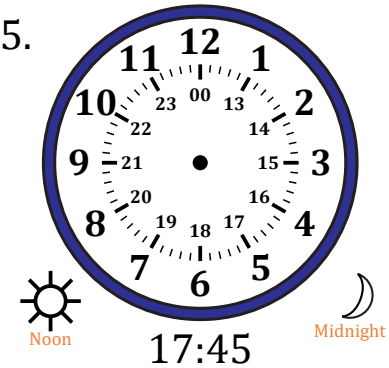

17:45

6. 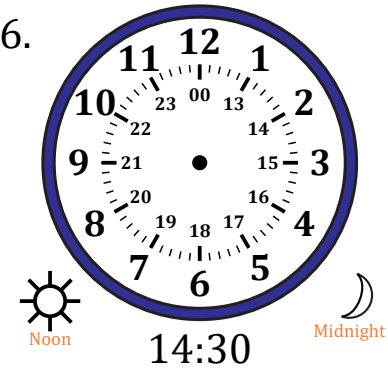

14:30

7. 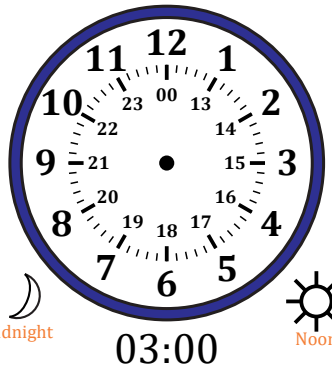

03:00

8. 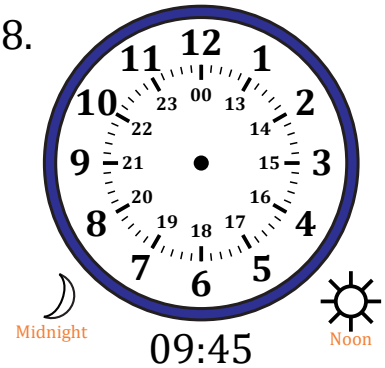

09:45

9. 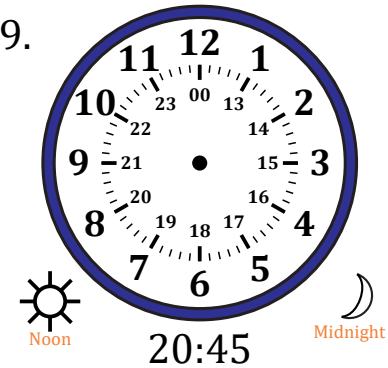

20:45

10. 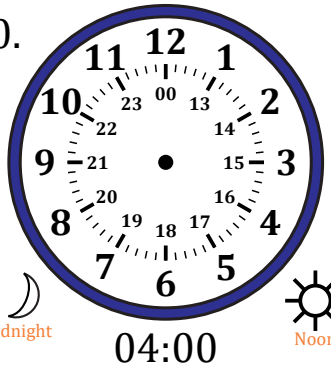

04:00

11. 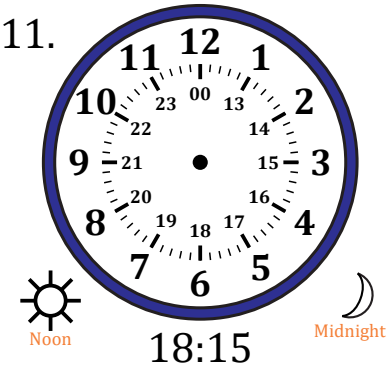

18:15

12. 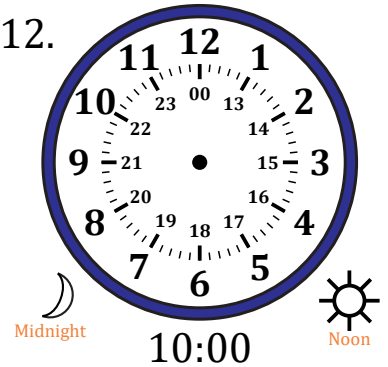

10:00