Sketching Time on Analog Clocks (F)

Name: _____ Date: _____

Sketch each time on the clock face above it.

1. 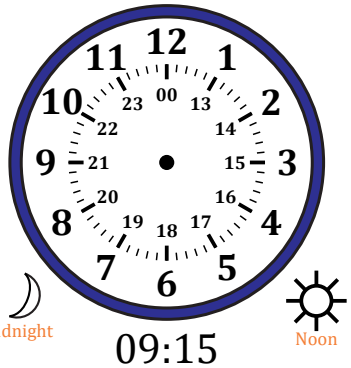

09:15

2. 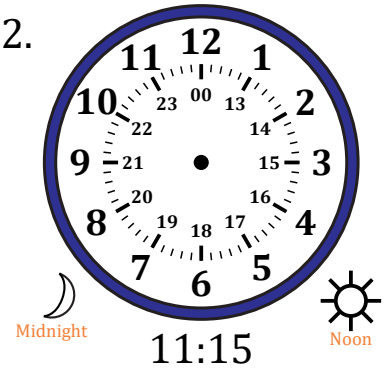

11:15

3. 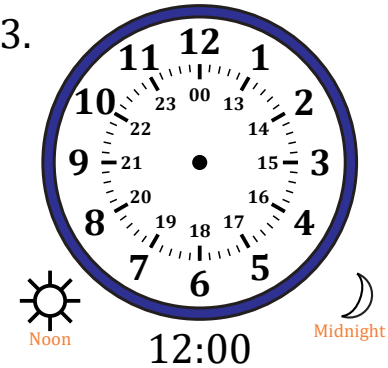

12:00

4. 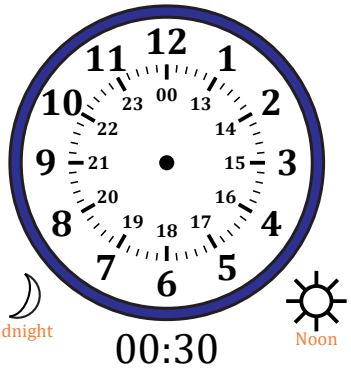

00:30

5. 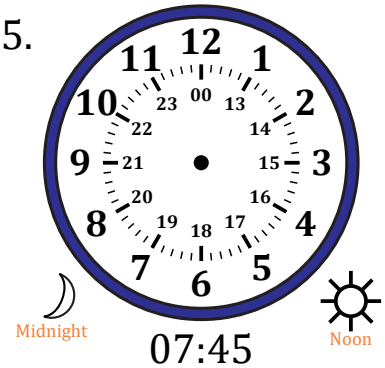

07:45

6. 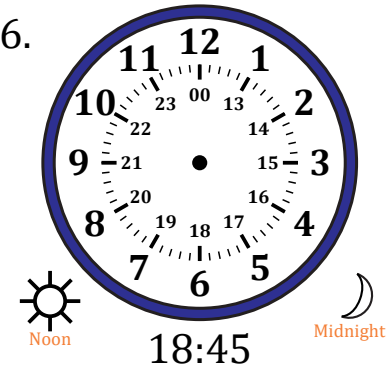

18:45

7. 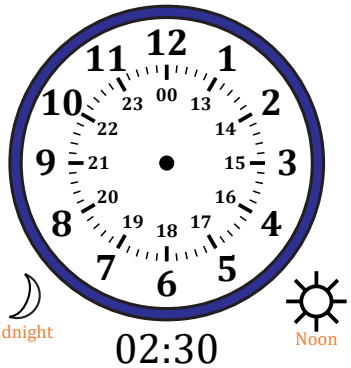

02:30

8. 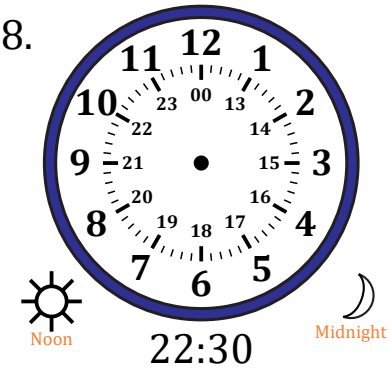

22:30

9. 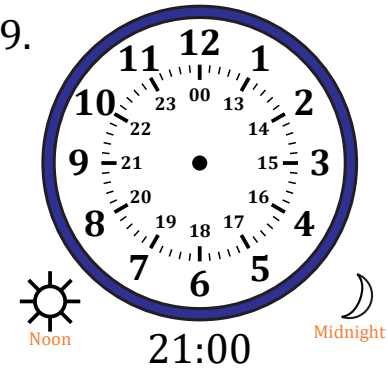

21:00

10. 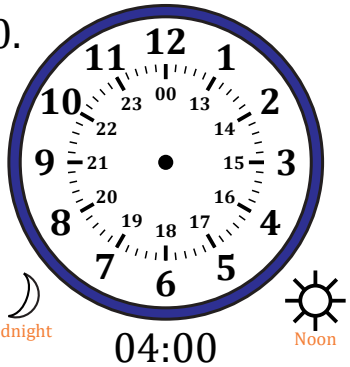

04:00

11. 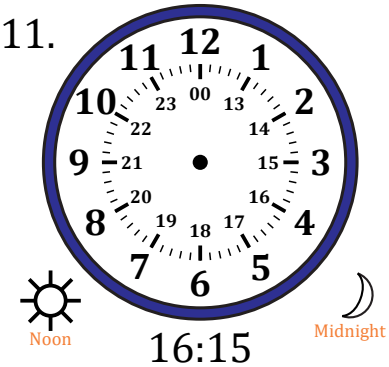

16:15

12. 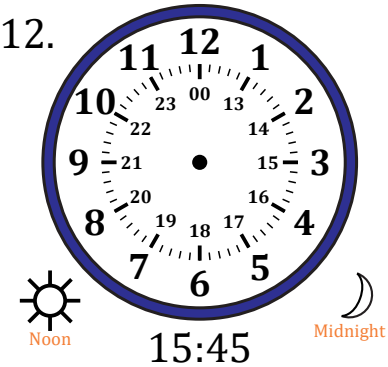

15:45

Sketching Time on Analog Clocks (F) Answers

Name: _____ Date: _____

Sketch each time on the clock face above it.

1. 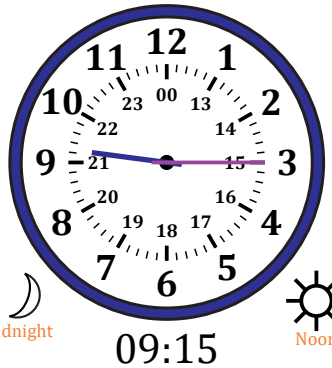

09:15

2. 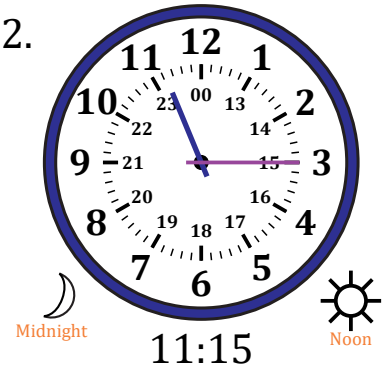

11:15

3. 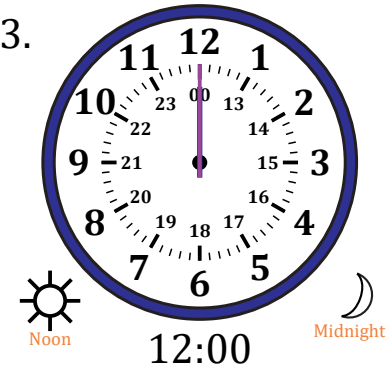

12:00

4. 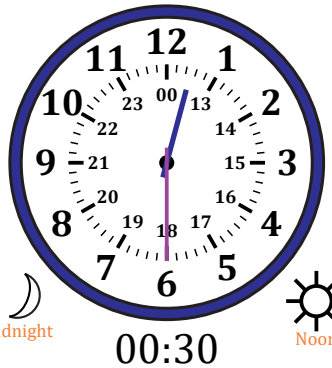

00:30

5. 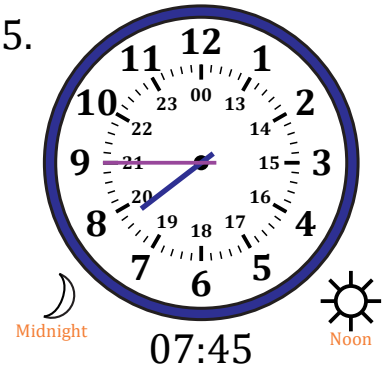

07:45

6. 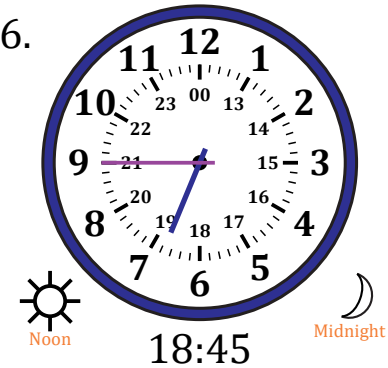

18:45

7. 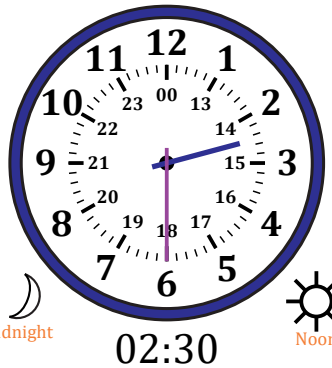

02:30

8. 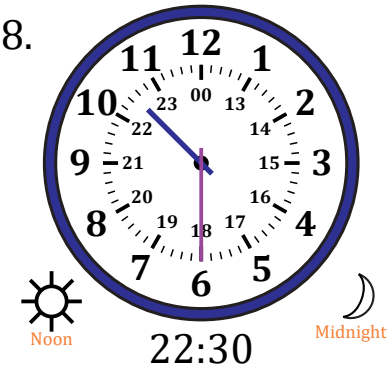

22:30

9. 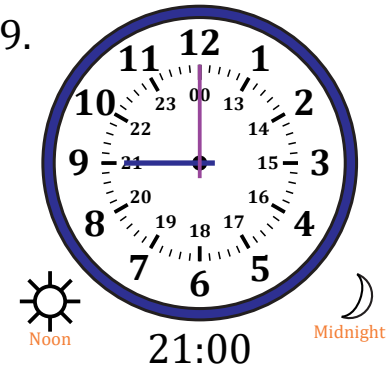

21:00

10. 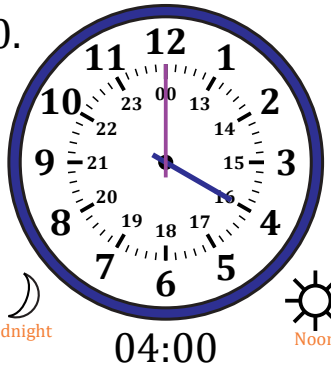

04:00

11. 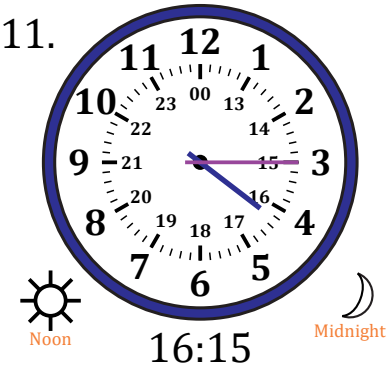

16:15

12. 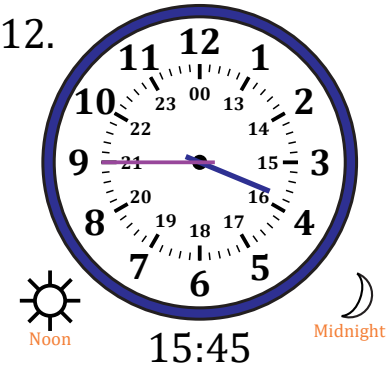

15:45