Sketching Time on Analog Clocks (I)

Name: _____ Date: _____

Sketch each time on the clock face above it.

1. 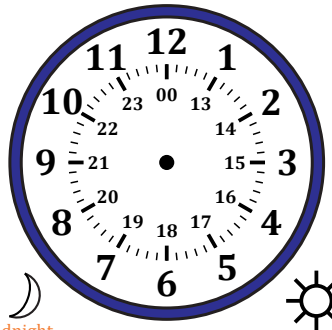

01:45

2. 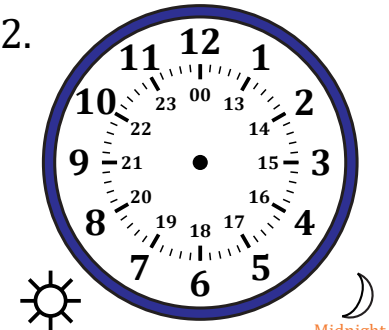

17:15

3. 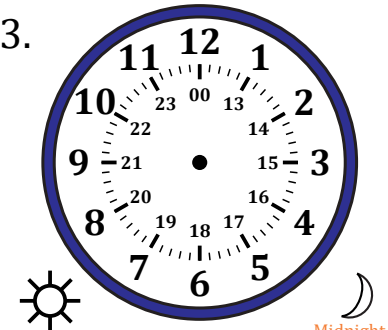

12:15

4. 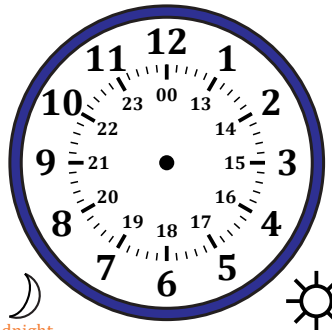

06:30

5. 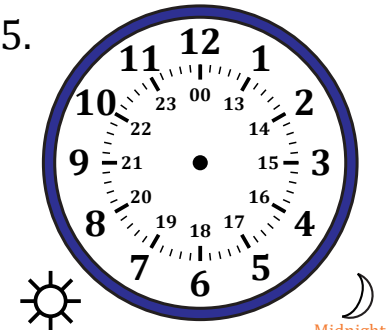

21:00

6. 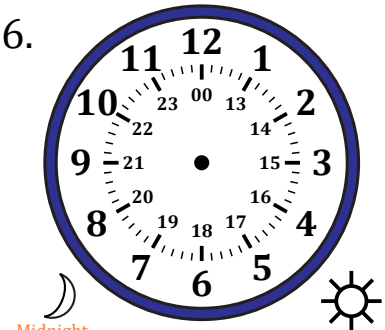

04:30

7. 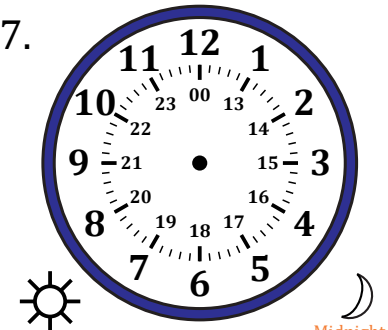

23:30

8. 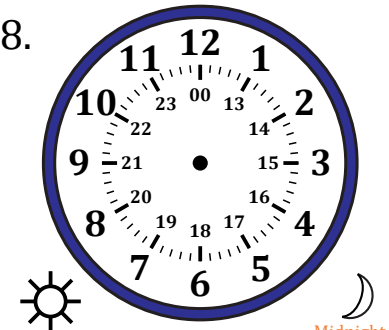

15:00

9. 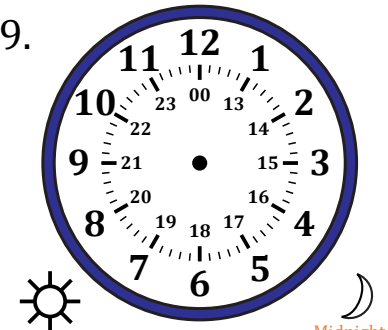

19:00

10. 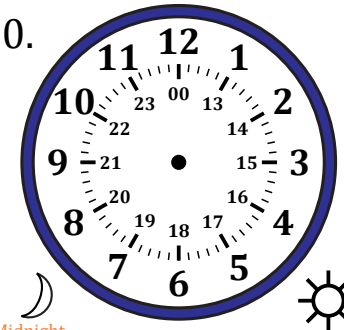

11:15

11. 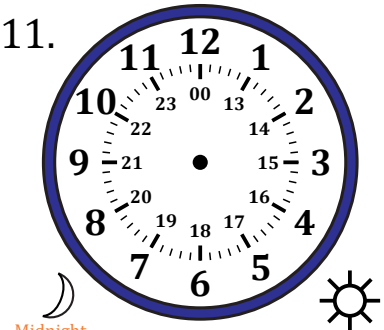

03:45

12. 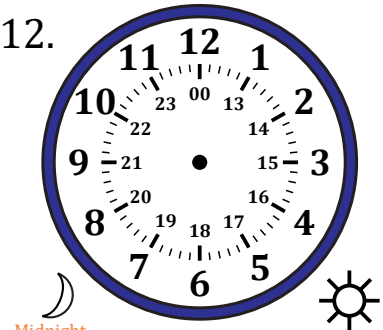

08:45

Sketching Time on Analog Clocks (I) Answers

Name: _____ Date: _____

Sketch each time on the clock face above it.

1. 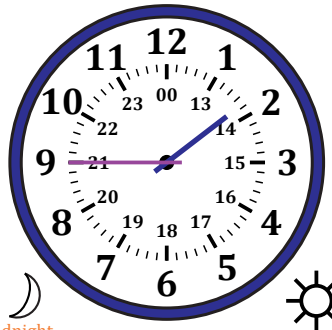

01:45

2. 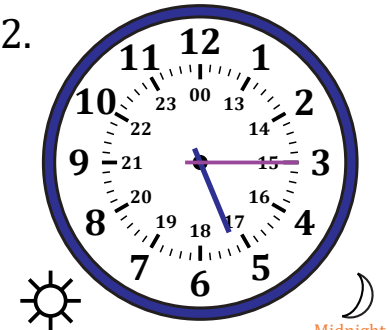

17:15

3. 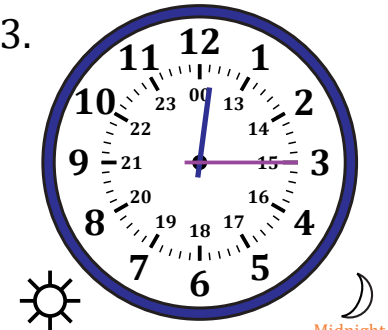

12:15

4. 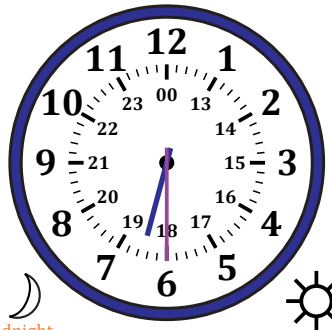

06:30

5. 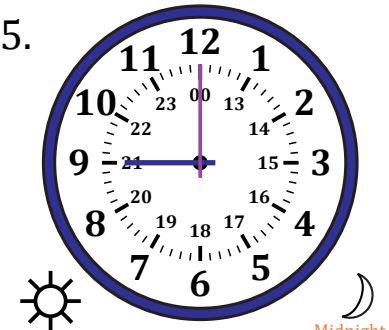

21:00

6. 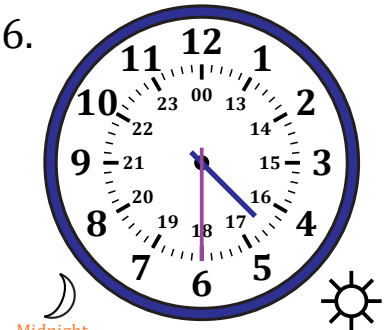

04:30

7. 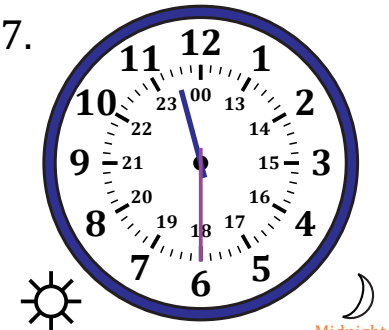

23:30

8. 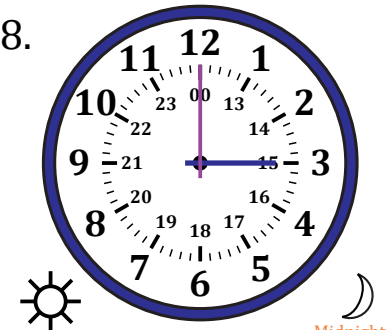

15:00

9. 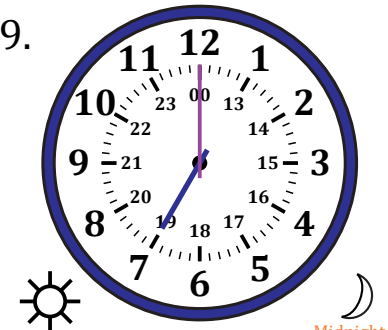

19:00

10. 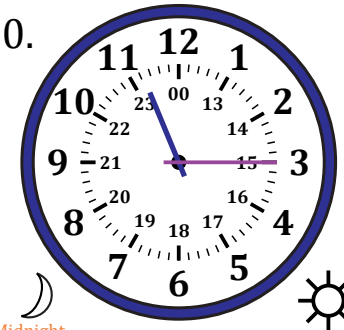

11:15

11. 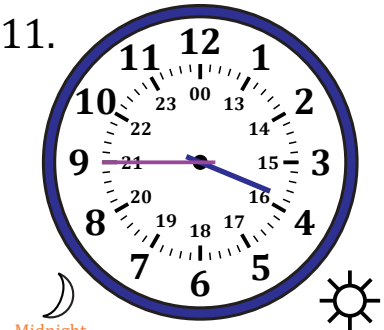

03:45

12. 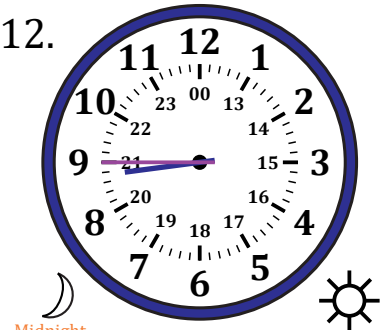

08:45