Sketching Time on Analog Clocks (E)

Name: _____ Date: _____

Sketch each time on the clock face above it.

1.

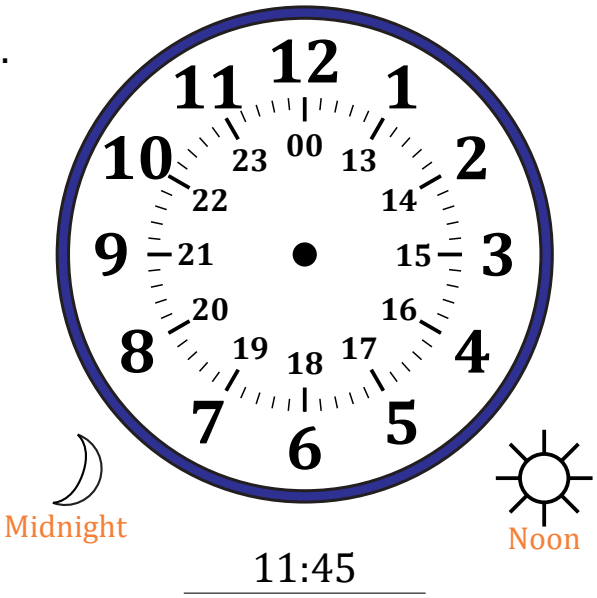

11:45

2.

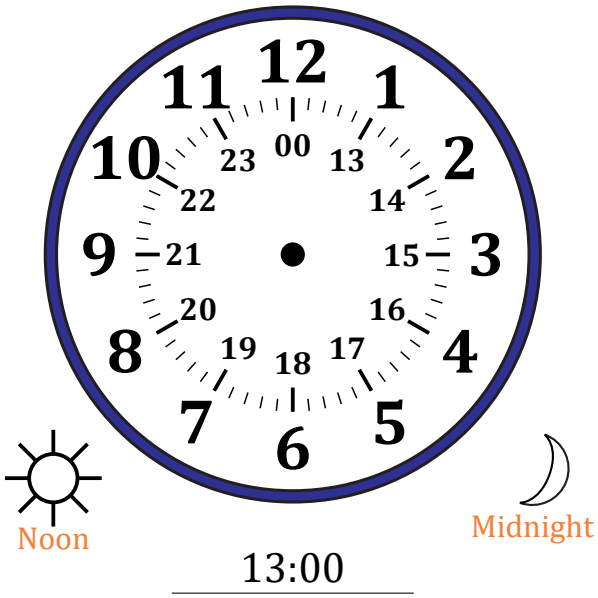

13:00

3.

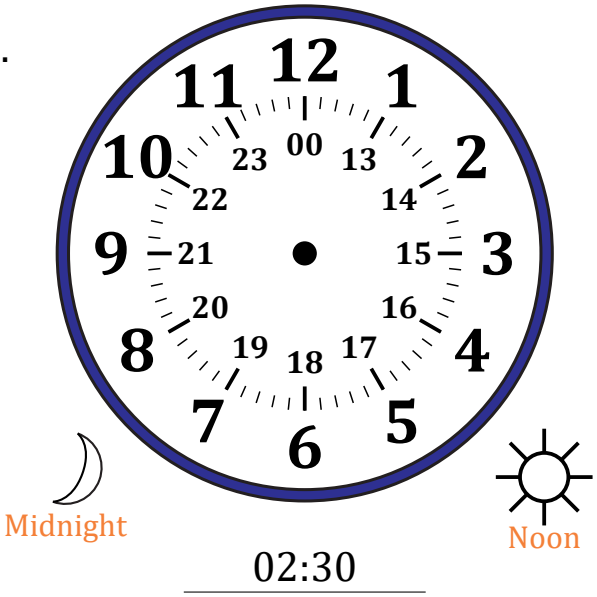

02:30

4.

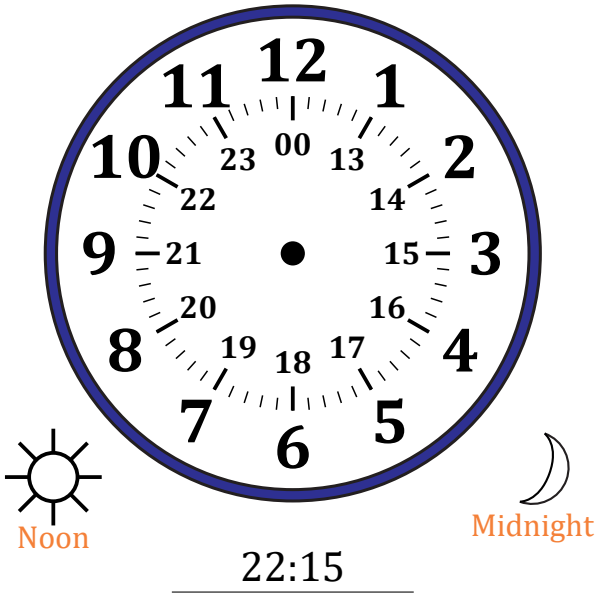

22:15

Sketching Time on Analog Clocks (E) Answers

Name: _____ Date: _____

Sketch each time on the clock face above it.

1.

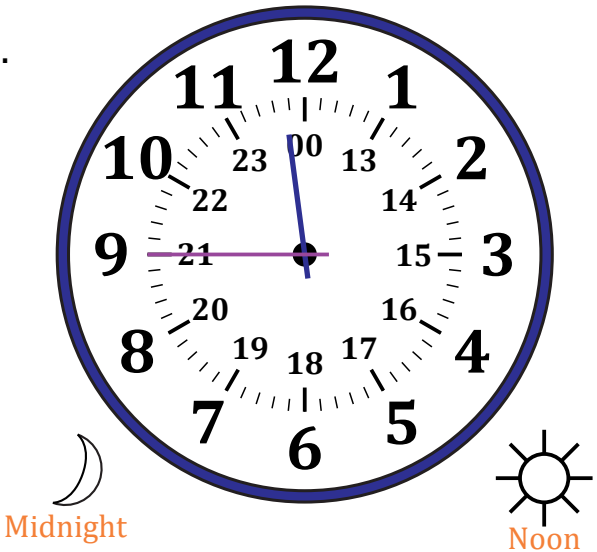

11:45

2.

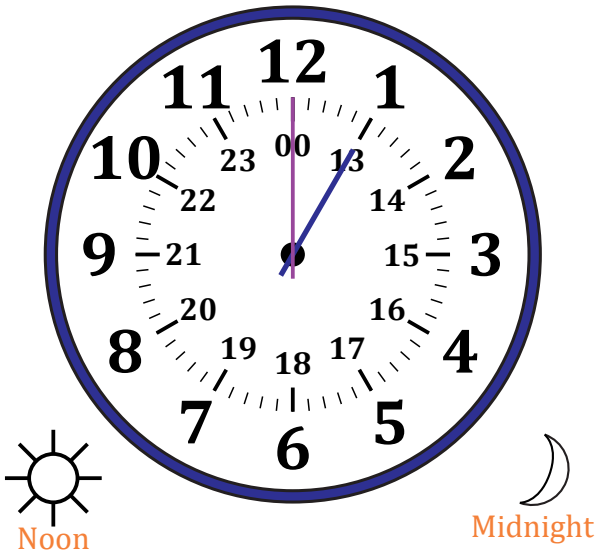

13:00

3.

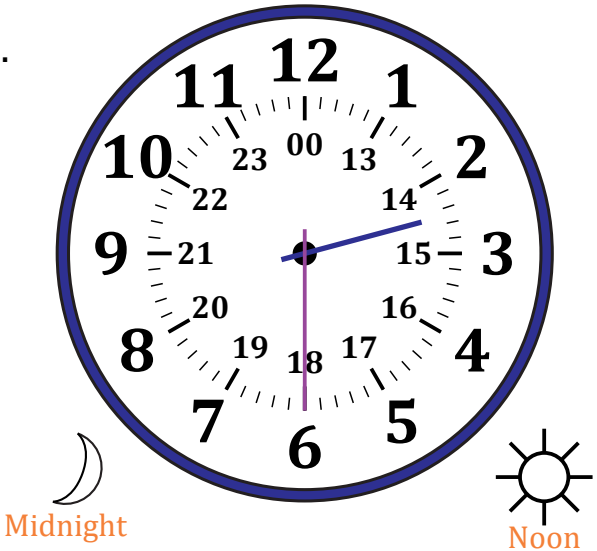

02:30

4.

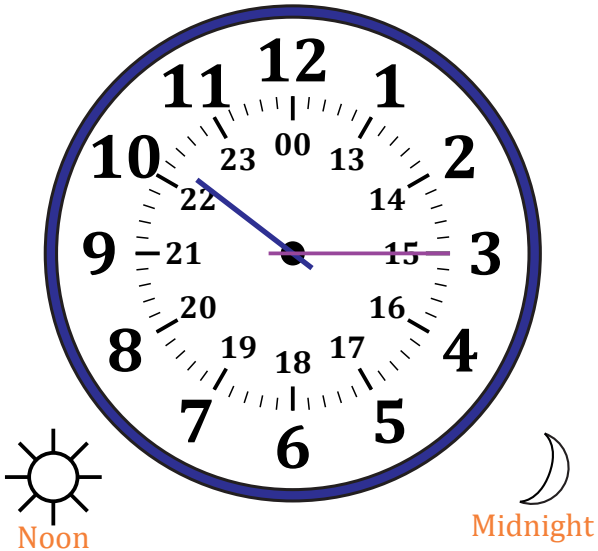

22:15