Sketching Time on Analog Clocks (G)

Name: _____ Date: _____

Sketch each time on the clock face above it.

1.

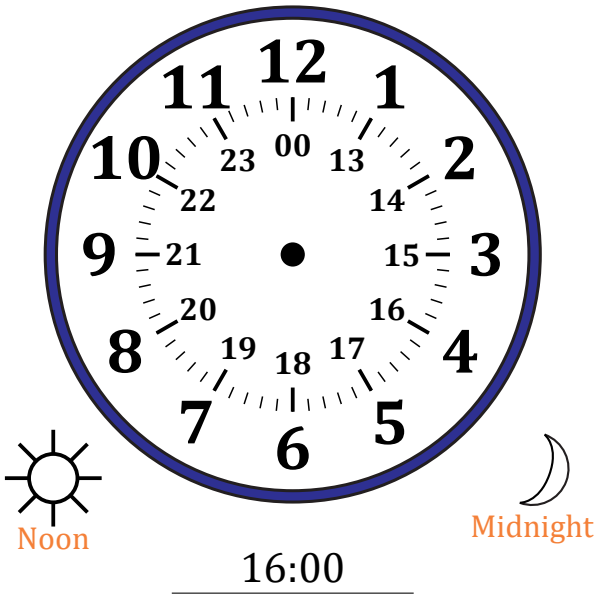

16:00

2.

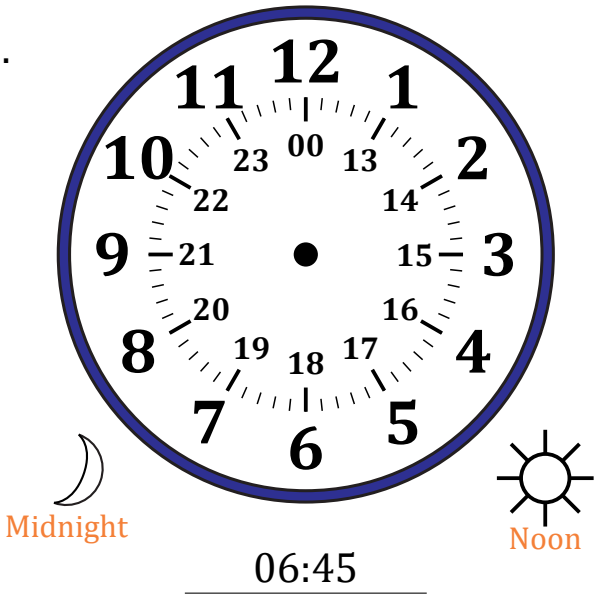

06:45

3.

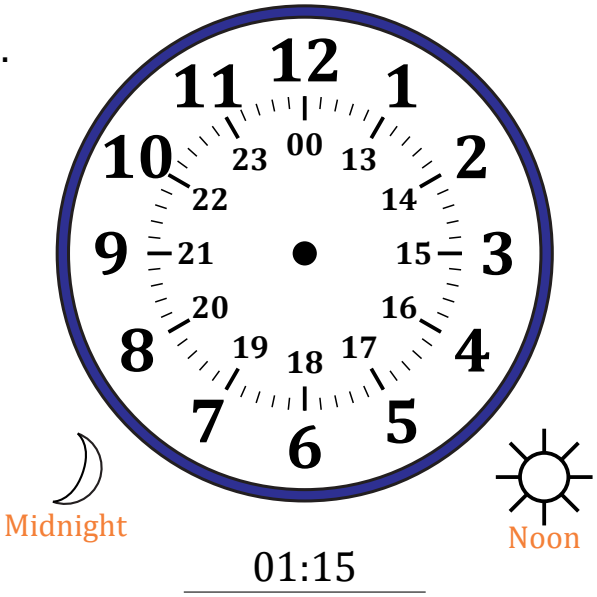

01:15

4.

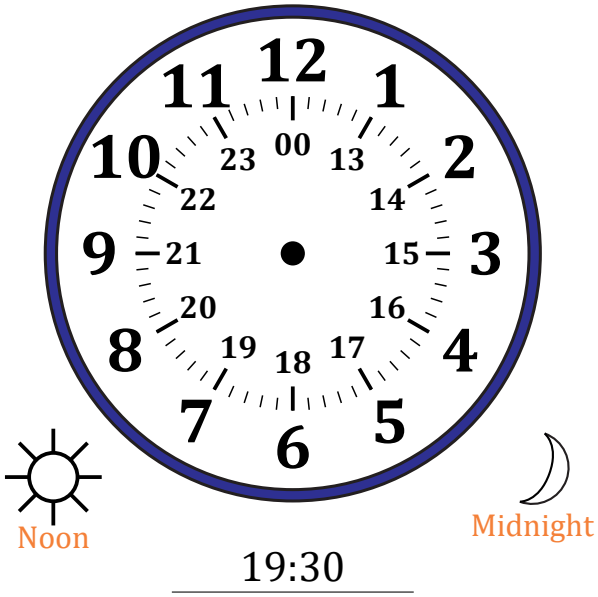

19:30