Sketching Time on Analog Clocks (I)

Name: _____ Date: _____

Sketch each time on the clock face above it.

1.

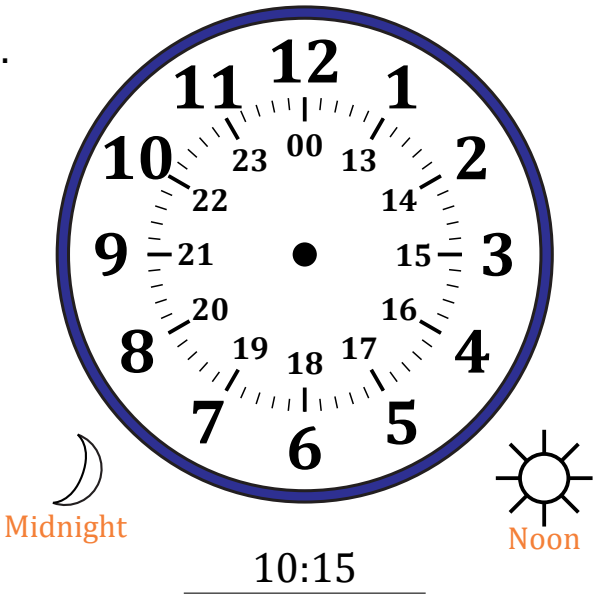

10:15

2.

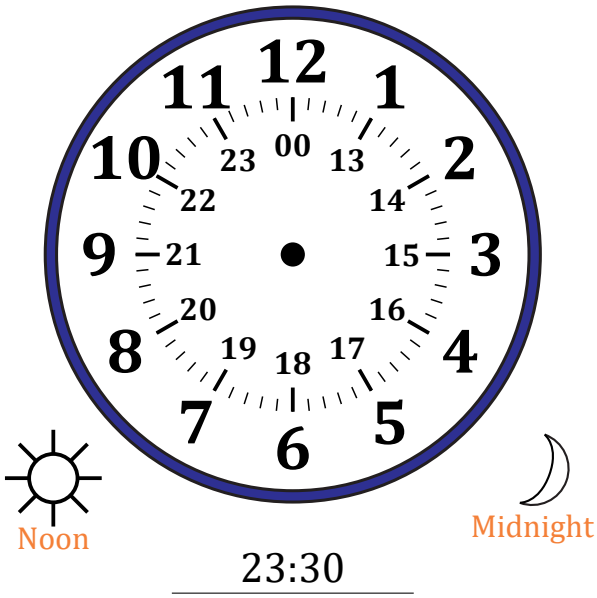

23:30

3.

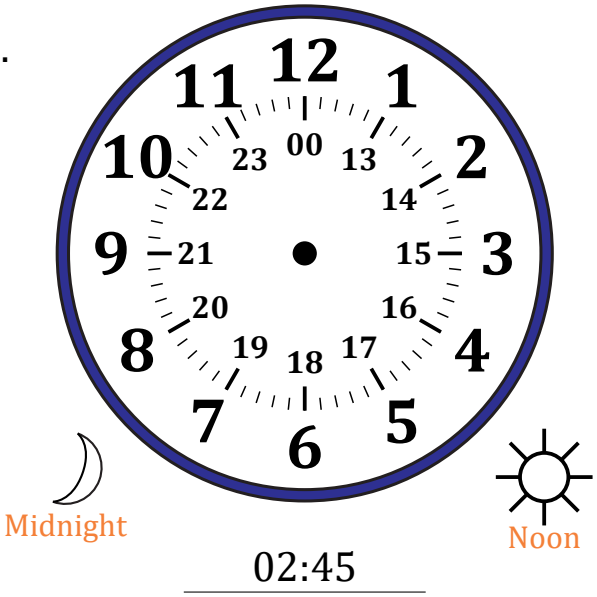

02:45

4.

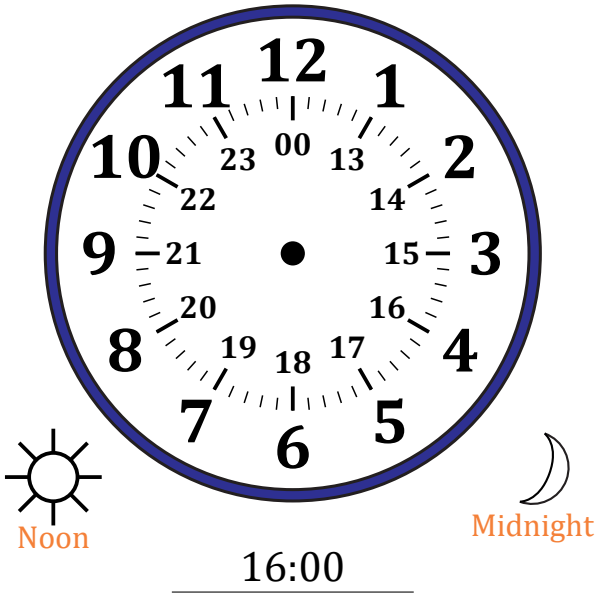

16:00

Sketching Time on Analog Clocks (I) Answers

Name: _____ Date: _____

Sketch each time on the clock face above it.

1.

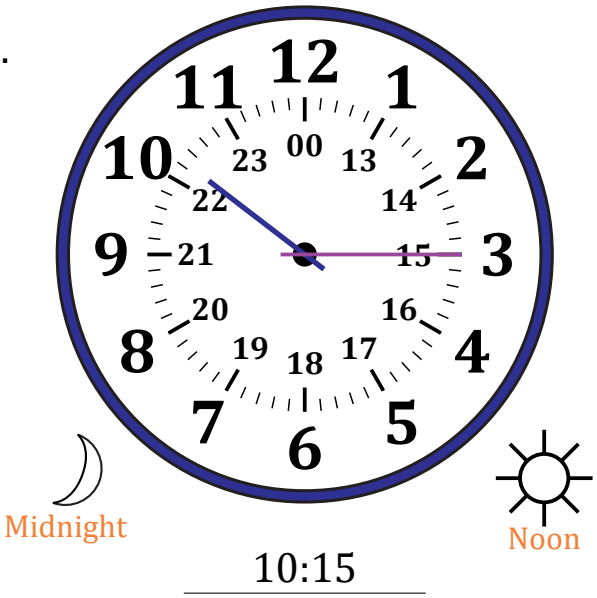

10:15

2.

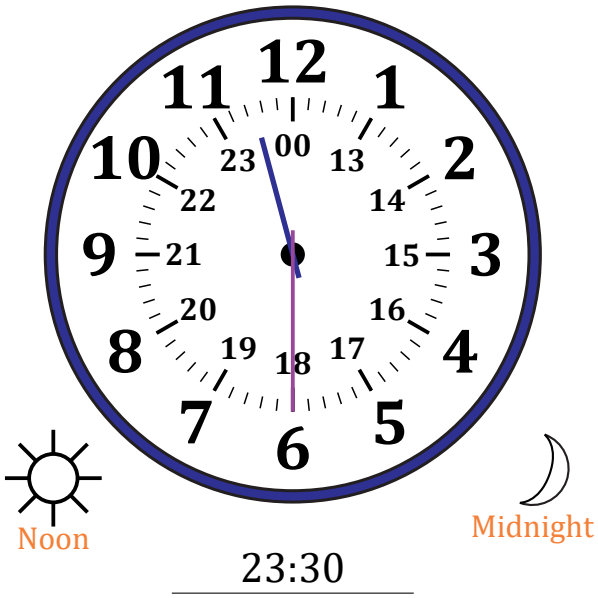

23:30

3.

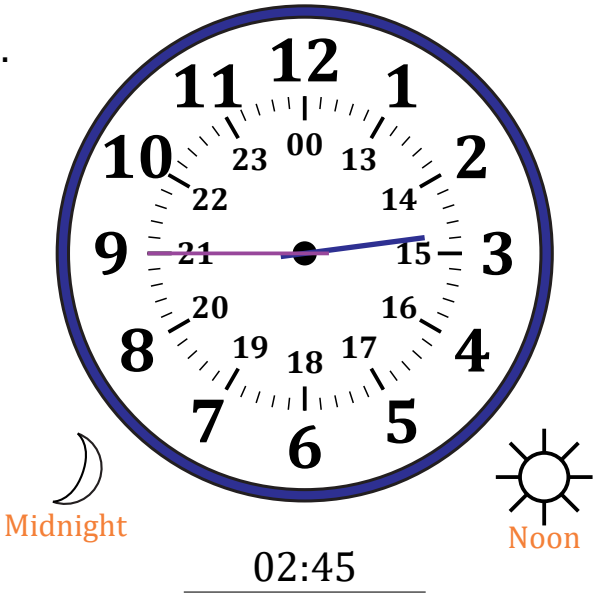

02:45

4.

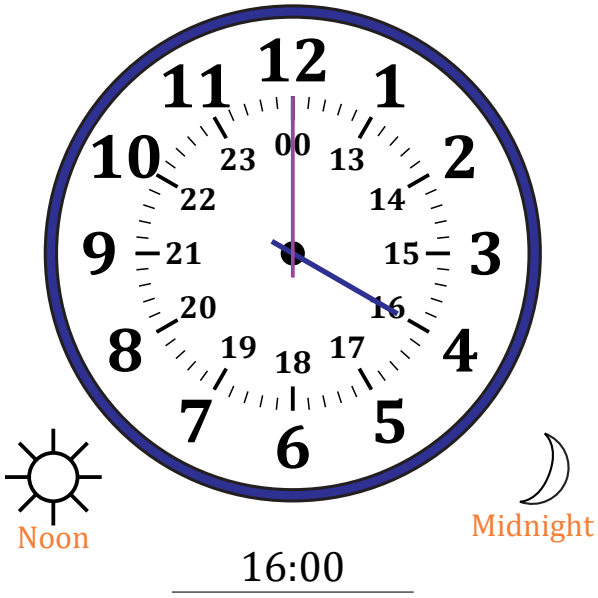

16:00