Sketching Time on Analog Clocks (D)

Name: _____ Date: _____

Sketch each time on the clock face above it.

1. 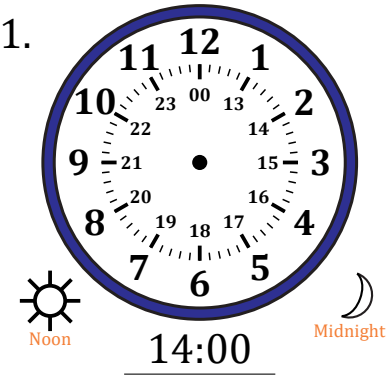

14:00

2. 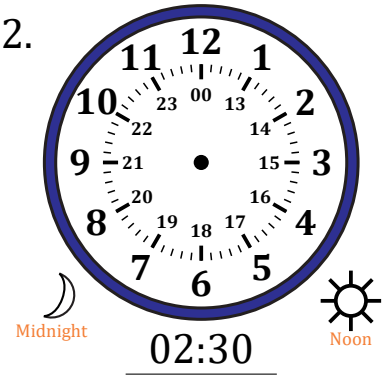

02:30

3. 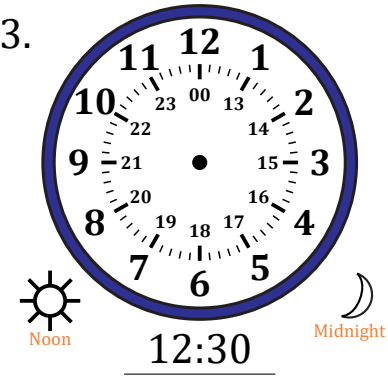

12:30

4. 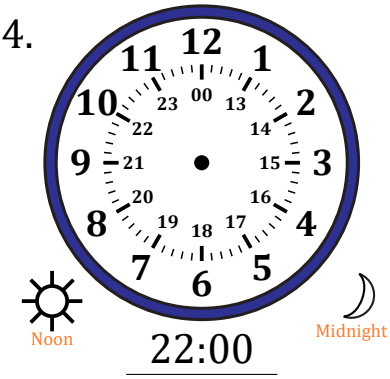

22:00

5. 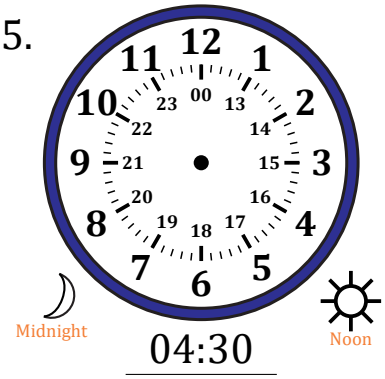

04:30

6. 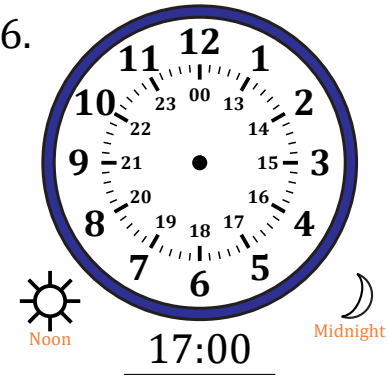

17:00

7. 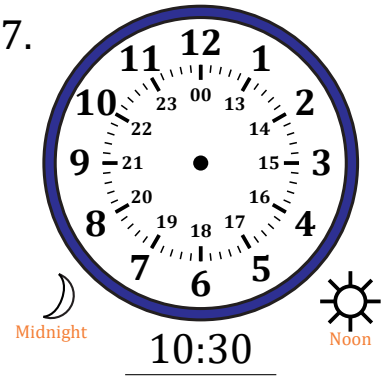

10:30

8. 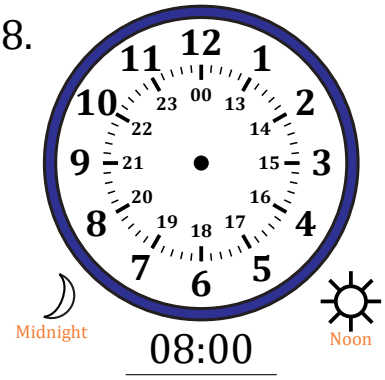

08:00

9. 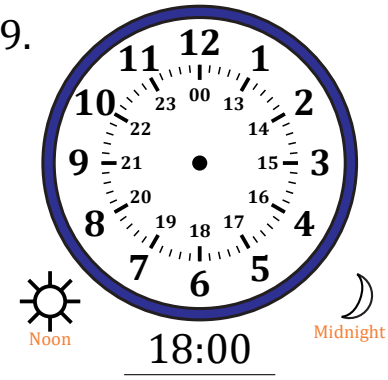

18:00

10. 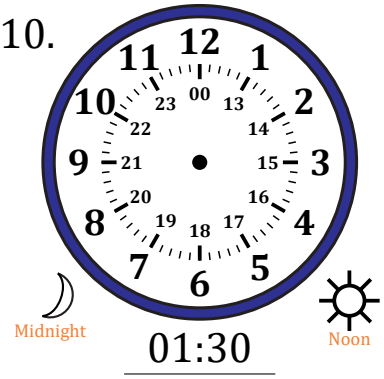

01:30

11. 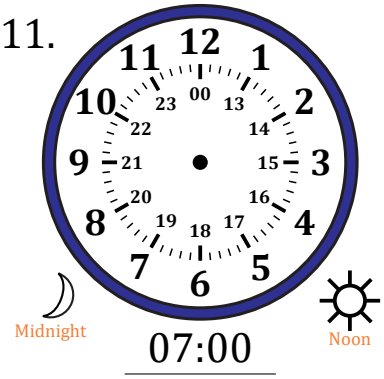

07:00

12. 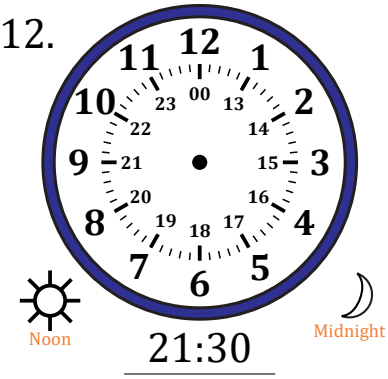

21:30