# Sketching Time on Analog Clocks (G)

Name: _____ Date: _____

Sketch each time on the clock face above it.

1. 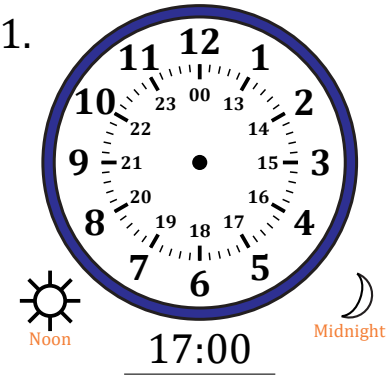

17:00

2. 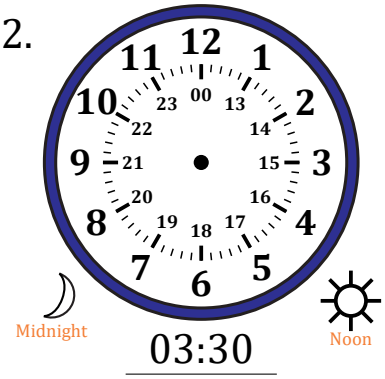

03:30

3. 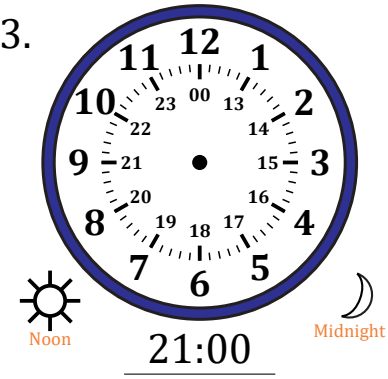

21:00

4. 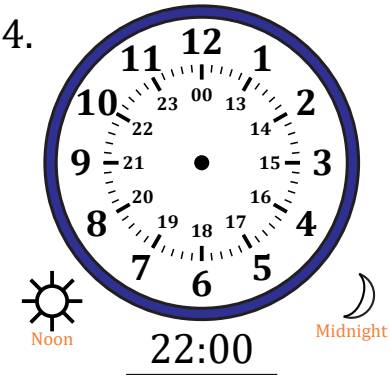

22:00

5. 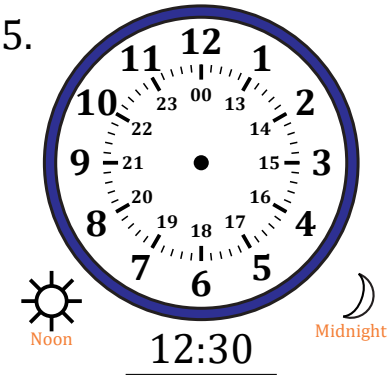

12:30

6. 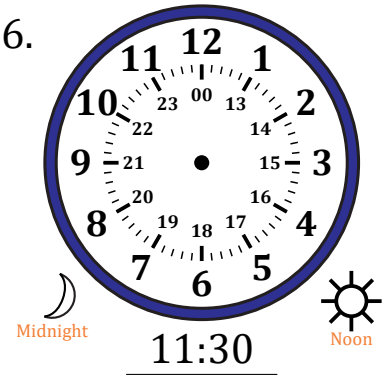

11:30

7. 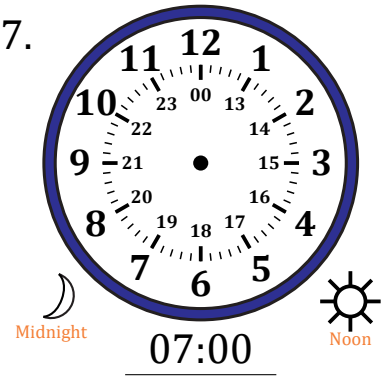

07:00

8. 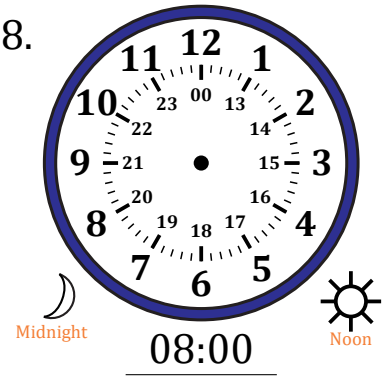

08:00

9. 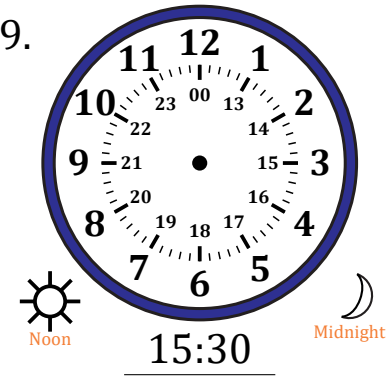

15:30

10. 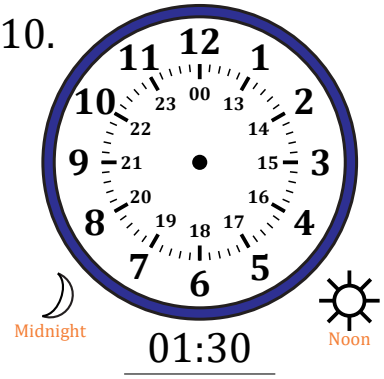

01:30

11. 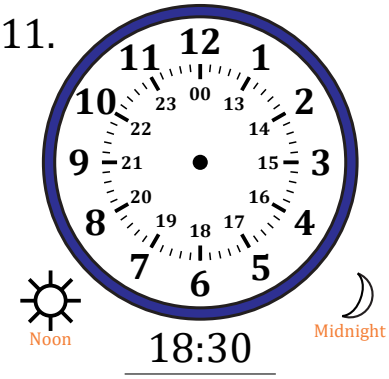

18:30

12. 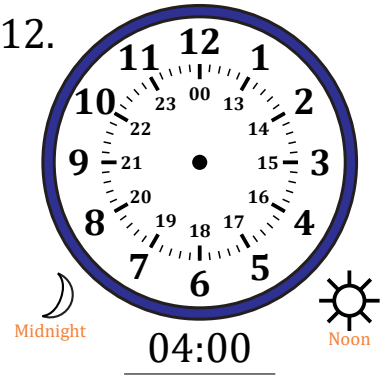

04:00

# Sketching Time on Analog Clocks (G) Answers

Name: _____ Date: _____

Sketch each time on the clock face above it.

1. 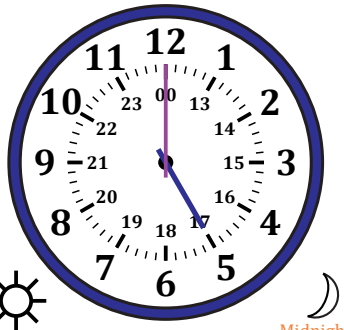

17:00

2. 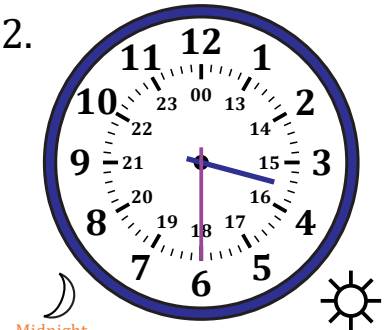

03:30

3. 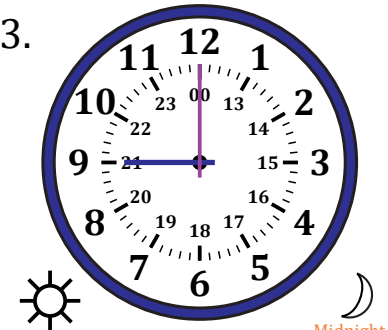

21:00

4. 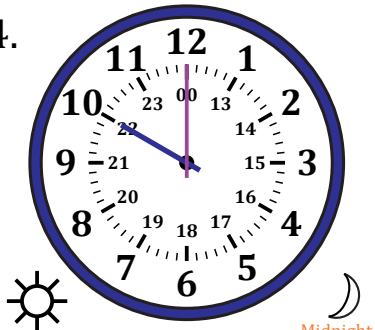

22:00

5. 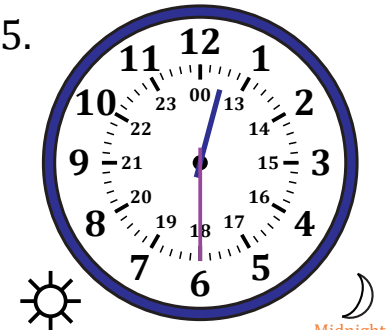

12:30

6. 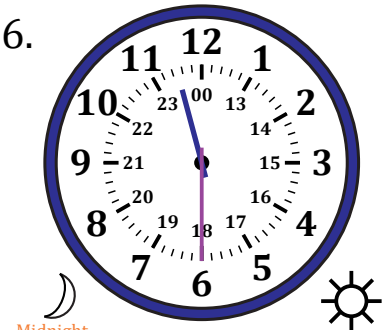

11:30

7. 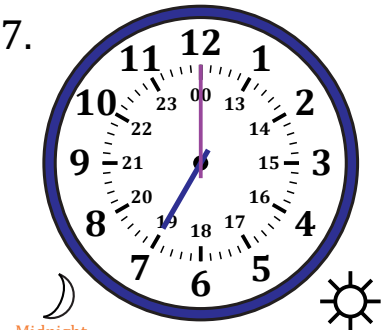

07:00

8. 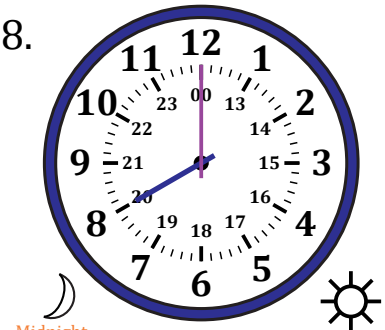

08:00

9. 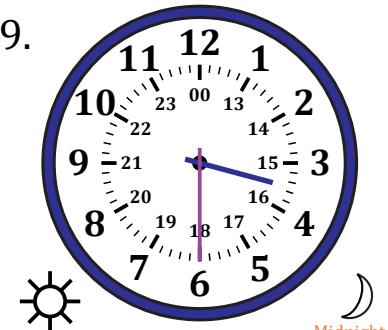

15:30

10. 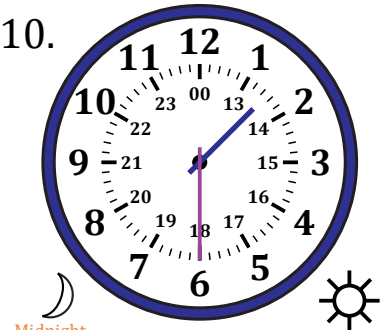

01:30

11. 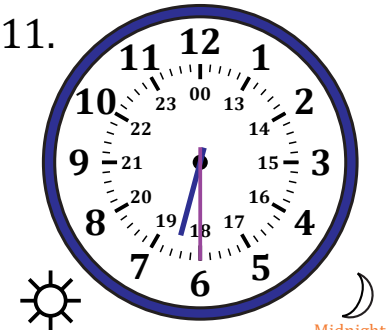

18:30

12. 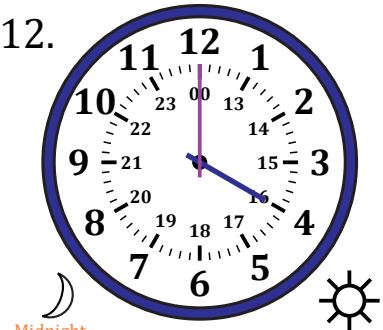

04:00