Sketching Time on Analog Clocks (H)

Name: _____ Date: _____

Sketch each time on the clock face above it.

1. 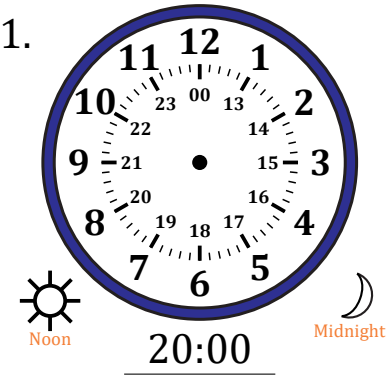

20:00

2. 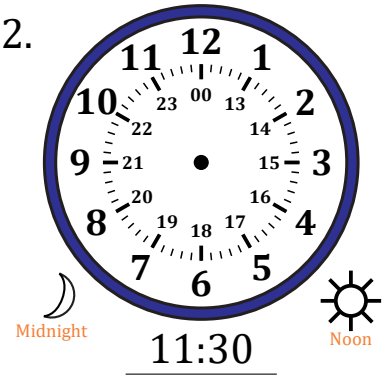

11:30

3. 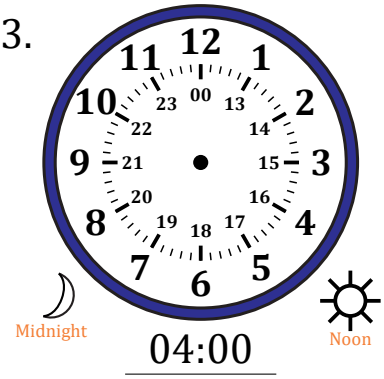

04:00

4. 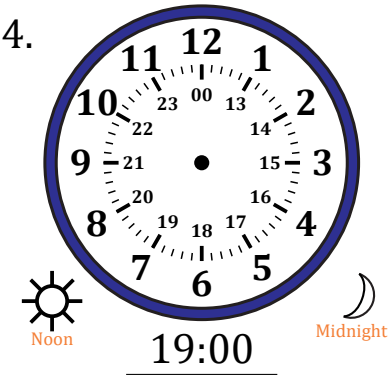

19:00

5. 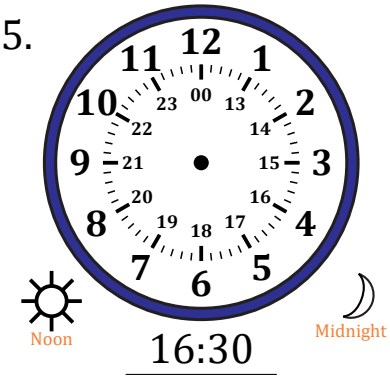

16:30

6. 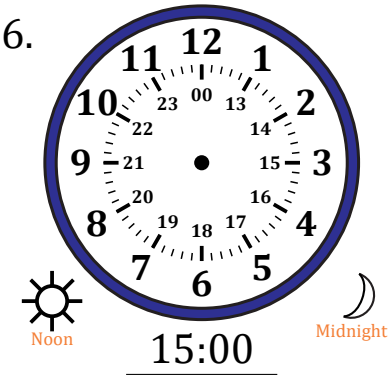

15:00

7. 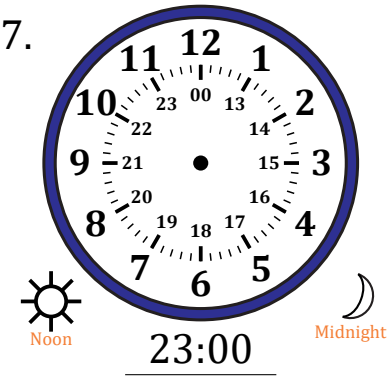

23:00

8. 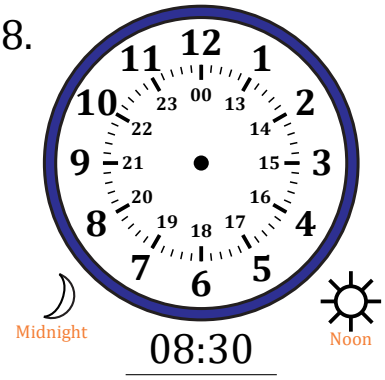

08:30

9. 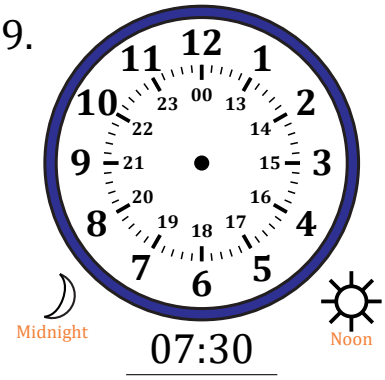

07:30

10. 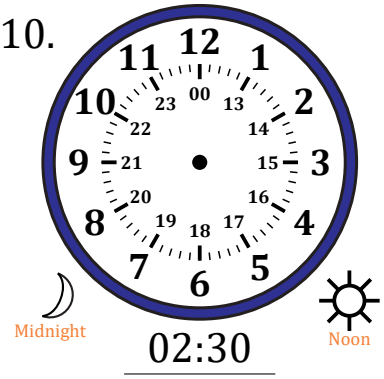

02:30

11. 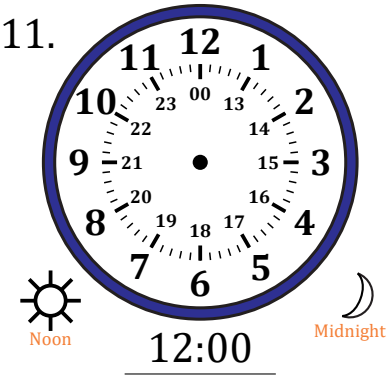

12:00

12. 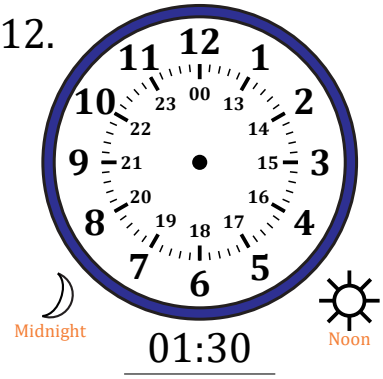

01:30

Sketching Time on Analog Clocks (H) Answers

Name: _____ Date: _____

Sketch each time on the clock face above it.

1. 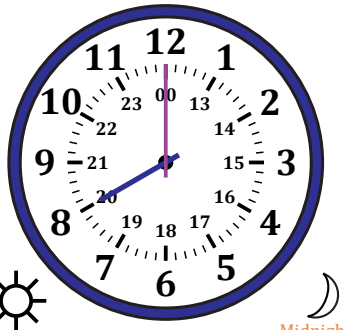

20:00

2. 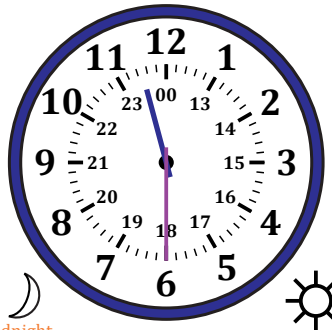

11:30

3. 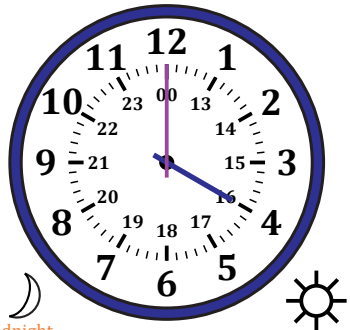

04:00

4. 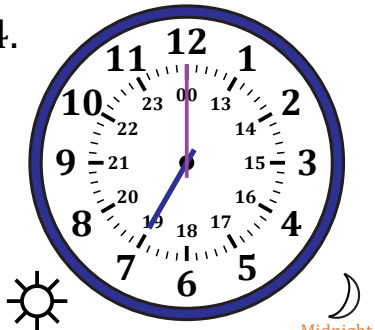

19:00

5. 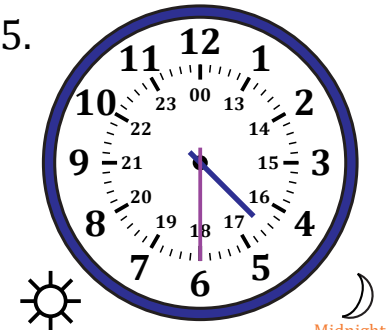

16:30

6. 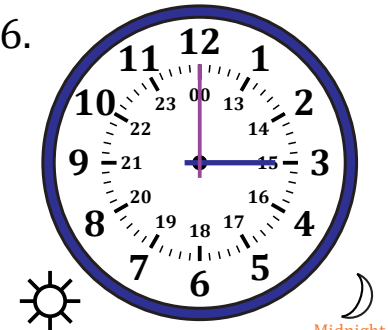

15:00

7. 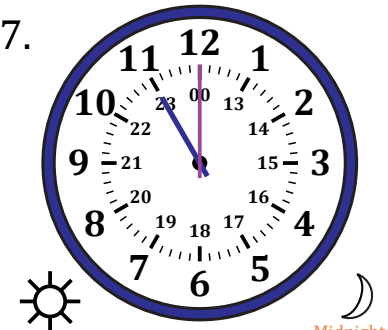

23:00

8. 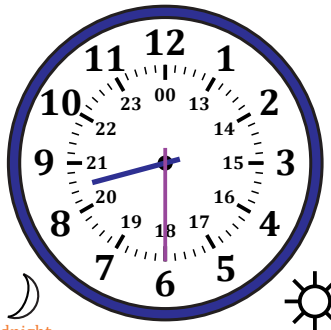

08:30

9. 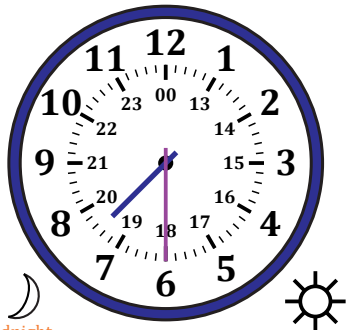

07:30

10. 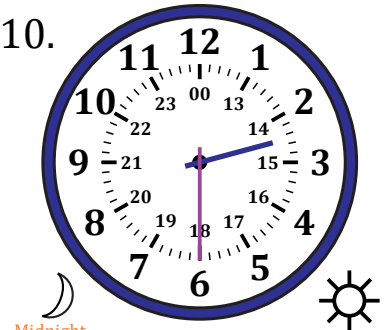

02:30

11. 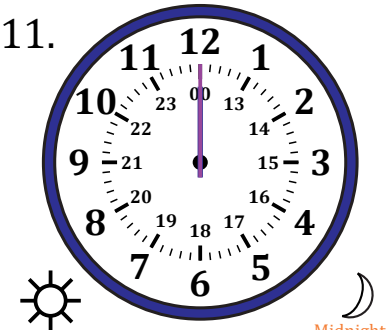

12:00

12. 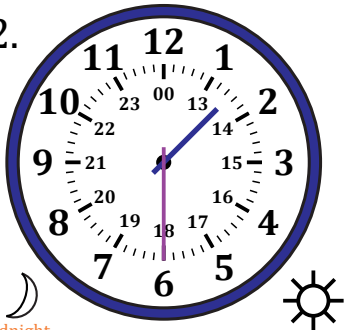

01:30