Sketching Time on Analog Clocks (I)

Name: _____ Date: _____

Sketch each time on the clock face above it.

1. 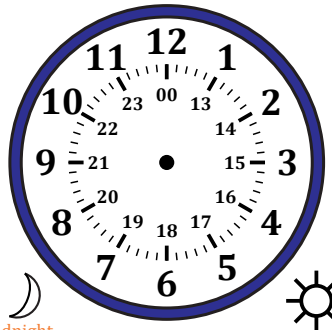

03:30

2. 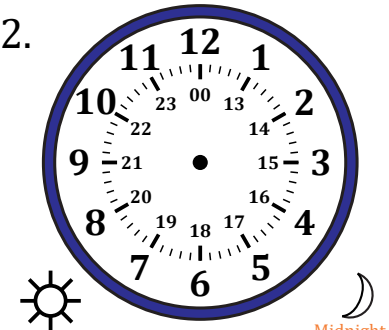

23:00

3. 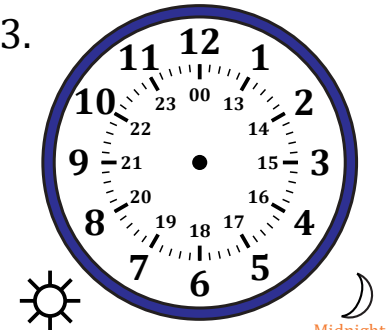

12:00

4. 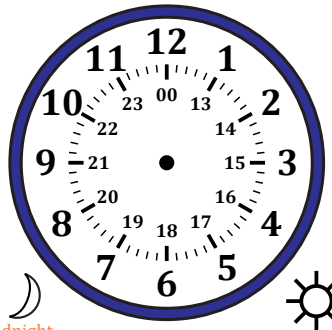

09:30

5. 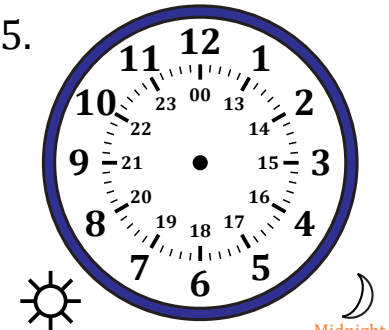

19:30

6. 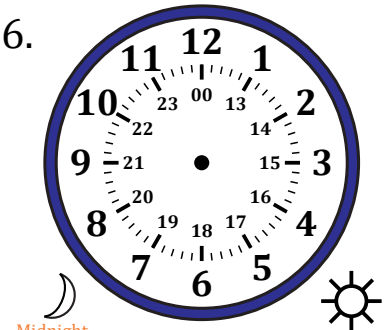

11:00

7. 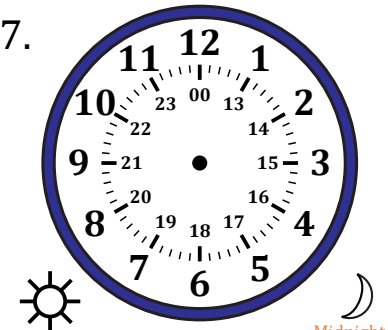

17:30

8. 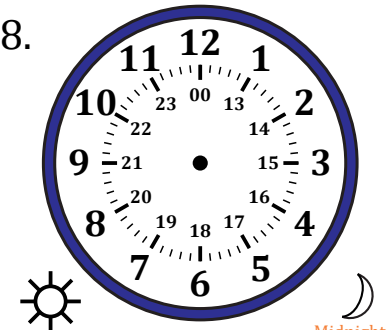

15:00

9. 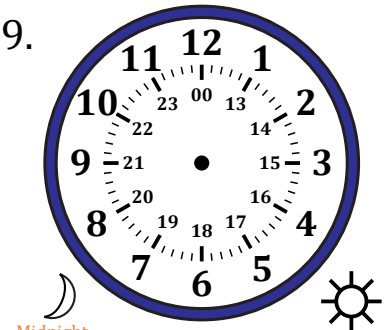

05:30

10. 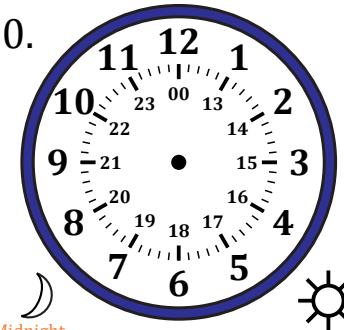

00:00

11. 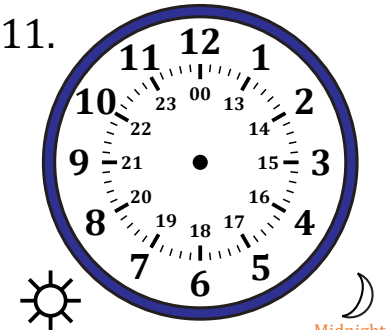

21:00

12. 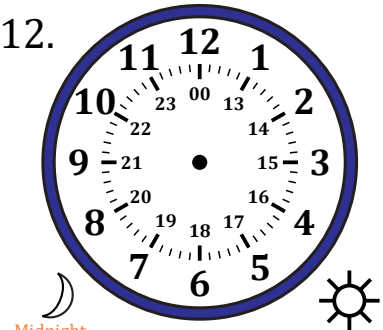

06:30

Sketching Time on Analog Clocks (I) Answers

Name: _____ Date: _____

Sketch each time on the clock face above it.

1. 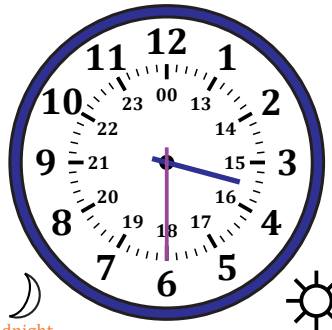

03:30

2. 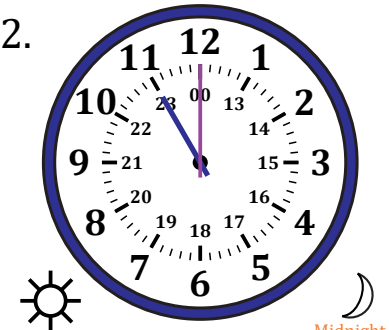

23:00

3. 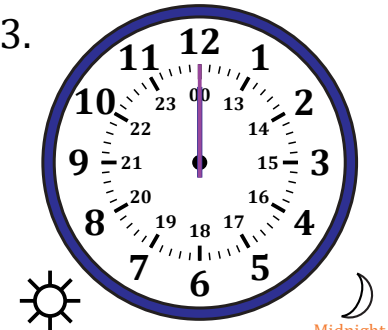

12:00

4. 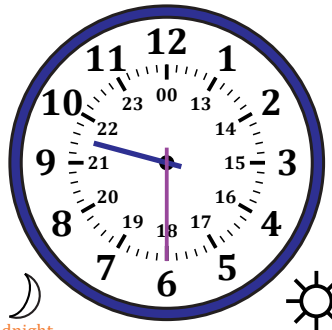

09:30

5. 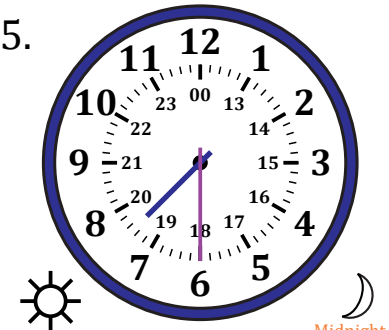

19:30

6. 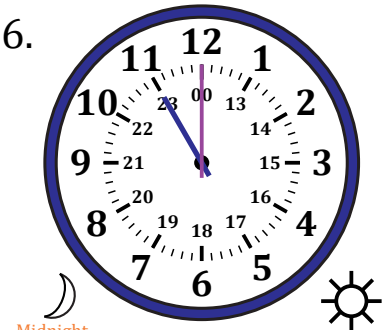

11:00

7. 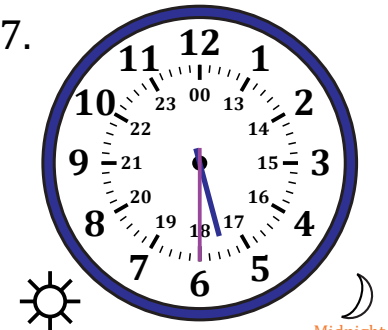

17:30

8. 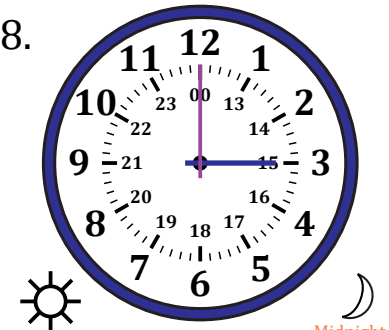

15:00

9. 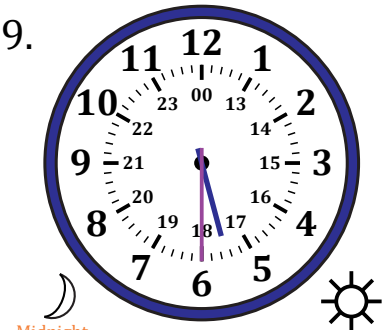

05:30

10. 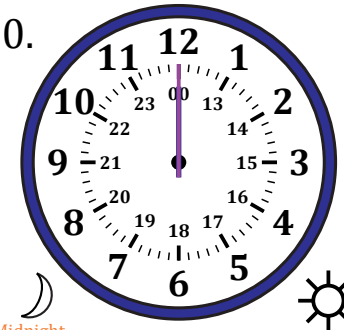

00:00

11. 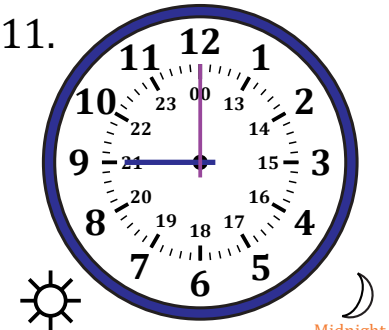

21:00

12. 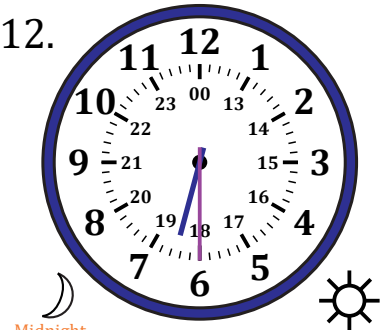

06:30